doubtnut
India's Number 1 Education App

BIOLOGY

BOOKS - SURA BIOLOGY (TAMIL ENGLISH)

HALF YEARLY MODEL QUESTION PAPER

Mcqs

1. Mammals are _____ animals

A. Cold blooded

B. Warm blooded

C. Poikilothermic

D. all the above

Answer:

Watch Video Solution

2. ___ is the longest cell in our body .

A. Neuron

B. Neuroglia

C. Nerve fibres

D. Cyton

Answer:

Watch Video Solution

3. The essential parts of a flower are ____.

A. Calyx and Corolla

B. Calyx and Androecium

C. Corolla and Gynoecium

D. Androecium and Gynoecium

Answer:

Watch Video Solution

4. _____ help reduce blood sugar levels.

A. Sweety potato

B. Tomato

C. Beet root

D. Cane sugar

Answer:

Watch Video Solution

5. The eye defect 'presbyopia ' can be corrected by

A. convex lens

B. concave lens

C. convex mirror

D. Bi focal lenses

Answer:

Watch Video Solution

6. Syngamy results in the formation of _____.

A. Zoospores

B. Conidia

C. Zygote

D. Chlamydospores

Answer:

Watch Video Solution

7. Which of the following is used to produce product useful to humans by biotechnology techniques ?

A. enzyme from organism

B. live organism

C. vitamins

D. both a and b

Answer:

Watch Video Solution

Subjective Questions

1. An athlete runs a certain distance before taking a long jump . Why ?

Watch Video Solution

2. What are psychotropic drugs ?

Watch Video Solution

3. How are e-wastes generated?

Watch Video Solution

4. A plant hormone was first discovered in Japan when rice plant were sufferring from Bakanae disease caused by Gibberella fujikoroi.

Based on this information answer the following questions.

(i) Identify the hormone involved in this process.

(ii) Which property of this hormone causes the disease?

(iii) Give two functions of this hormone.

Watch Video Solution

5. A pure tall plant (TT)is crossed with pure dwarf plant (tt),What would be the F_1 and F_2

generations?Explain.

Watch Video Solution

6. (i) Arun playing in the garden. Suddenly he saw a dragon fly sitting on a plant. He observed the wings of it. He though it looked similar to a wing of a crow. Is he correct? Give reason for your answer.

(ii) A breeder wishes to incorporate disirable characters into the crop plants. prepare a list of characters he will incorporate.

Watch Video Solution

7. (i) What are the concepts prepared by Galileo?

(ii) List any five properties of light.

Watch Video Solution

8. (i) What is Transpiration? Give the importance of transpiration.

(ii) How do you differentiate homologous organs from analogous organs?

Watch Video Solution

9. Illustrate the structure and functions of brain.

Watch Video Solution

10. While catching a cricket ball the fielder lowers his hands backwards. Why?

Watch Video Solution

11. What is a neurotransmitter?

Watch Video Solution

12. Why did Mendel select pea plant for this experiments?

Watch Video Solution

13. What are transgenic organisms?

Watch Video Solution

14. Explain the construction of Simple Microscope.

Watch Video Solution

15. (i) Write characteristic features of heat energy transfer.

(ii) What is LED bulb?

Watch Video Solution

16. (i) Measurement of atomic mass of an element is very difficult? Give reason.

(ii) (i) Identify the bond betweenn H and F in HFF molecule. (ii) what properrty forms the basis of identification?

Watch Video Solution

17. (i) Give an example each (i) gas in liquid, (ii) liquid, (iii) solid in solid, (iv) gas in gas

(ii) explain the types of double displacement reactions with examples.

Watch Video Solution

18. Write the differences between endocrine and exocrine gland.

Watch Video Solution

19. (i) Write a note on euploidy.

(ii) What would happen if the habitat of wild animals is disturbed?

Watch Video Solution

20. (i) What is metastasis?

(ii) Solar energy is renewable energy. How?

Watch Video Solution

21. Write the physiological effects of gibberellins.

Watch Video Solution

22. At $10^{\circ}C$, how for away is a reflecting surface if you hear an echo in 0.274s? (speed of sound in air at $0^{\circ}C$ is $331.3ms^{-1}$).

Watch Video Solution

23. (i) State the universal law of gravitation and derive its mathematical expression.

(ii) Define one calorie.

Watch Video Solution

24. (i) State Joule's law off heating.

(ii) An alloy of nickel and chromium is used as the heating element. Why?

(iii) How does a fuse wire protect electrical appliances?

Watch Video Solution

25. How are magnetic ores separated from non magnetic impurities ? Explain .

Watch Video Solution

26. (i) What is a chemical equilibrium? What are its characteristics?

(ii) Write the characteristics of hydrocarbons.

Watch Video Solution

27. (i) What are the conditions which occur due to lack of ADH and insulin? How are the conditions different from one another?

(ii) Write the events involved in the sexual

reproduction of a flowering plant. Discuss the first event and write the types.

Watch Video Solution

28. (i) Differentiate between outbreeding and inbreeding.

(ii) Eating junk food and consuming soft drinks results in health problems like obesity, still children prefer. What are the suggestions you would give to avoid children eating junk food/ consumption of soft drinks?

Watch Video Solution