doubtnut
India's Number 1 Education App

PHYSICS

BOOKS - SURA PHYSICS (TAMIL ENGLISH)

SUMMATIVE ASSESMENT

Exercise

1. The unit of heat is

A. Newton

B. Joule

C. Volt

D. Celsius

Answer:

Watch Video Solution

2. Formation of curd from milk is _____.

A. an irreversible change

B. a fast change

C. an irreversible change

D. a desirable change

Answer:

Watch Video Solution

3. ___is the percentage of nitrogen in air

A. 0.78

B. 0.21

C. 0.0003

D. 0.01

Answer:

Watch Video Solution

4. Secondary storage devices are also called as ___ devices.

A. temporary memory

B. memory

C. auxiliary memory

D. main memory

Answer: c

Watch Video Solution

5. Pendrive is _____ device.

A. output

B. input

C. storage

D. connecting cable

Answer:

Watch Video Solution

6. SI unit of temperature is

Watch Video Solution

7. ___ are the materials which allow electric current to pass through them.

Watch Video Solution

8. Magnet attracts iron needle. This is_____change .[a reversible/an irreversible].

Watch Video Solution

9. The part of the skeleton that protects the brain is_____.

Watch Video Solution

10. True or False - if false give the correct statement. Nitrogen gas turns lime water milky.

Watch Video Solution

11. Match the following.

Temperature	-	No heat flow
Thermal Equilibrium	-	Chloroplasts
Ice cube	-	Kelvin
Food producer	-	Nucleus
Control center	-	0°C

Watch Video Solution

12. Say true or false:

Steam is formed when heat is released from water.

Watch Video Solution

13. True or False. The unit of heat and temperature are the same.

Watch Video Solution

14. Complete the given analogy:

Heat : Joule :: Temperature____>

Watch Video Solution

15. Complete the given analogy:

Icecube :$0^{\circ} C$ :: Boiling water_____.

Watch Video Solution

16. Make a list of electrical equipments at home which we get heat from.

Watch Video Solution

17. Arrange the sequence:

A CELL | A DEVICE | ELECTRICAL | ENERGY | IS CALLED | IN TO | CHEMICAL | ENERGY | THAT CONVERTS

Watch Video Solution

18. Circle the odd one out:

Switch , Bulb, Battery, Generator.

Watch Video Solution

19. Draw the circuit diagram for series connection

Watch Video Solution

20. Complete the given analogy.

Dissolution of glucose: reversible change:

Digestion of food: ____change.

Watch Video Solution

21. Circle the odd one out.Give reason for your chice. Growth of a child,Blinking of eye , Rusting,Germination of a seed

Watch Video Solution

22. Circle the odd one out:

Glowing of a bulb, lighting of a candle, breaking of a coffee mug, curdling of milk.

Watch Video Solution

23. What is a solution?

Watch Video Solution

24. Say true or false.

Inhaled air contains a large amount of a carbon di- oxide.

Watch Video Solution

25. True or false .If False , give the correct statement: Whales come up to the water surface to breathe in oxygen.

Watch Video Solution

26. What is atmosphere?

Watch Video Solution

27. Which of the following groups consist of only input devices?

A. Mouse, Keyboard, Scanner

B. Mouse, Keyboard, plotter

C. Mouse, Keyboard, printer

D. Mouse, Keyboard, monitor

Answer: a

Watch Video Solution

28. CD stands for

A. Compare Disc

B. Compose Disc

C. Compact Disc

D. All of these

Answer:

Watch Video Solution

29. Arrange in correct sequence:

Elephant, cow, bacteria, Mango, Rose plant.

Watch Video Solution

30. Arrange in a correct sequence: Hen egg,Ostrich egg, Insect egg,

Watch Video Solution

31. Give any three examples of eukaryotic cell.

Watch Video Solution

32. A scanner scans ____

A. text

B. picture

C. both picture and texts

D. neither picture and texts

Answer:

Watch Video Solution

33. _____ is a windows utility program that locates and eliminates unnecessary fragments and rearranges files and unused to disk space to optimise operations.

A. Disk defragmente

B. restore

C. backup

D. disk cleanup

Answer: a

Watch Video Solution

34. A trackball is manipulated by

A. Sound and sense

B. Fingers and eyes

C. Foot and chicks

D. Palm and fingers

Answer: d

Watch Video Solution

35. Tabulate the different components of an electric circuit and their respective symbols.

Watch Video Solution

36. Give one example for each case that happens around you.

Slow and fast change.

Watch Video Solution

37. The smallest dot that can be displayed is called a ___

A. resolution

B. pixels

C. dotmatrix

D. element

Answer: b

Watch Video Solution

38. Give one example for each case that happens around you.

Reversible and irreversible change.

Watch Video Solution

39. ____ is the most common type of memory found in the modern computers.

A. RAM

B. ROM

C. PRAM

D. PROM

Answer:

Watch Video Solution

40. The first generation computers were used between ____

A. 1940 – 1955

B. 1940 – 1956

C. 1942 – 1959

D. 1940 – 1953

Answer: b

Watch Video Solution

41. Answer the given question

Which organ removes extra salts and water from the blood?

Watch Video Solution

42. Answer the given question

Where is the urine stored?

Watch Video Solution

43. In first generation computers inputs are based on ___ and ____

A. tapes discs

B. cards, tapes

C. punched cards, paper tapes

D. punched tapes, paper cards

Answer:

Watch Video Solution

44. A central computer that holds collections programs for many PCs, workstations computers is a(n)

A. laptop

B. server

C. mincomputer

D. super computer

Answer: b

Watch Video Solution