doubtnut
India's Number 1 Education App

GEOGRAPHY

BOOKS - FULL MARKS GEOGRAPHY (HINGLISH)

WORLD CLIMATE AND CLIMATE CHANGE

Ncert Textbook Questions With Answers

1. Which one of the following is suitable for Koeppen's "A" type of climate?

A. High rainfall in all the months

B. Mean monthly temperature of the coldest month more than freezing point

C. Mean monthly temperature of all the months more than 18°C

D. Average temperature for all the months below 10° C

Answer: A

View Text Solution

2. Koeppen's system of classification of climates can be termed as:

A. Applied

B. Systematic

C. Genetic

D. Empirical

Answer: D

View Text Solution

3. Most of the Indian Peninsula will be grouped according to Koeppen's system under:

A. "Af"

B. "BSh"

C. "Cfb"

D. "Am"

Answer: D

View Text Solution

4. Which one of the following years is supposed to have recorded the warmest temperature the world over?

A. 1990

B. 1998

C. 1885

D. 1950

Answer: B

Watch Video Solution

5. Which one of the following groups of four climates represents humid conditions?

A. A-B-C-E

B. A-C-D-E

C. B-C-D-E

D. A-C-D-F

Answer: B

View Text Solution

6. Which two climatic variables are used by Koeppen for classification of the climate?

View Text Solution

7. How is the "genetic" system of classification different from the "empirical one"?

View Text Solution

8. Which types of climates have very low range of temperature?

View Text Solution

9. What type of climatic conditions would prevail if the sun spots increase?

View Text Solution

10. Make a comparison of the climatic conditions between the "A" and "B" types of climate.

View Text Solution

11. What type of vegetation would you find in the "C" and "A" type(s) of climate?

View Text Solution

12. What do you understand by the term "Greenhouse Gases"? Make a list of greenhouse gases.

Watch Video Solution

13. Collect information about Kyoto declaration related to global climate changes.

View Text Solution

Additional Questions With Answers I Multiple Choice Questions

1. What kind of climate is expressed by the letter code- BSh?

A. Tropical Dry

B. Tropical Monsoon

C. Subtropical Dry Steppe

D. Mid Latitude Climate

Answer: C

View Text Solution

2. What kind of climate is expressed by the letter code- ET?

A. Humid subtropical

B. Mediterranean(Cs)

C. Marine west coast

D. Tundra

Answer: D

Watch Video Solution

3. According to Koeppen, what is the average temperature of dry tropical climate?

A. More than 20°C

B. More than 18°C

C. More than 40°C

D. More than 10°C

Answer: B

View Text Solution

4. During the 1930s, severe drought occurred in southwestern Great Plains of the United States. What is it called?

A. Famine area

B. Barren area

C. Dust bowl

D. Dust flower

Answer: C

Watch Video Solution

5. Which of the following area come under tropical wet climate?

A. Amazon Basin in South America

B. Western equatorial Africa

C. Islands of East Indies.

D. All of the above

Answer: D

View Text Solution

6. Which protocol was held for reducing the emission of GHGs into the atmosphere in 1997?

A. Reid Jenero Earth Summit

B. Johnsonburg meet

C. Kyoto Protocol

D. Copenhagen Meet

Answer: C

Watch Video Solution

7. In 8000 BC how was the climate of Rajasthan?

A. Humid and cold

B. Dry and warm

C. Dry and cold

D. Humid and warm

Answer: A

Watch Video Solution

8. In the geological past, how was the earth's climate about 500-300 million years ago, through the Cambrian, Ordovician and Silurian periods?

A. Humid

B. Warm

C. Cold

D. Dry

Answer: B

View Text Solution

View Text Solution

9. Which of the following is not a greenhouse gas?

A. Carbon dioxide

B. Chlorofluorocarbons

C. Methane

D. Oxygen

Answer: D

Watch Video Solution

10. What absorbs ultra-violet rays in stratosphere?

A. Ozone

B. Ions

C. Methane

D. Nitrogen

Answer: A

Watch Video Solution

11. Europe witnessed what kind of experiences from 1550 to about 1850?

A. Excess summer season

B. Little Ice age

C. Long dry age

D. Long humid age

Answer: B

View Text Solution

12. What is thrown in atmosphere by volcanic eruptions?

A. Aerosols

B. Solid waste

C. Alcohol

D. Carbon monoxide

Answer: A

Watch Video Solution

13. Which type of climate exist in Plateau Station , Antarctica , 79°S according to Koeppen?

A. Tundra climate

B. Ice cap climate

C. Taiga climate

D. Cold climate with roots

Answer: B

View Text Solution

14. The most important anthropogenic effect on the climate is the increasing trend in the concentration of greenhouse gases in the atmosphere. What can happen because of it?

A. Global warming

B. Air pollution

C. Water pollution

D. Land degradation

Answer: A

View Text Solution

15. At which place the highest shade temperature of 58° C was recorded in Libya on 13 September 1922?

A. Tripoli

B. Al Aziziyah

C. Taiwan

D. Tikari

Answer: B

Watch Video Solution

Additional Questions With Answers Ii Table Based Question

1. Complete the following table by writing appropriate answer:

View Text Solution

Additional Questions With Answers Iii Very Short Answer Type Questions

1. In how many categories can we classify type-A climate according to Koeppen?

View Text Solution

2. In how many groups has Koeppen classified the climate?

Watch Video Solution

3. In which areas is tropical climate found? What are its features?

View Text Solution

4. What is the astronomical theory of Millankovitch oscillations?

View Text Solution

5. How does volcano affect the climate?

Watch Video Solution

6. Explain about tundra climate.

View Text Solution

7. Explain about humid subtropical climate.

View Text Solution

8. What is Kyoto Protocol?

Watch Video Solution

9. In how many groups has warm temperate climates been divided?

View Text Solution

Additional Questions With Answers Iv Short Answer Type Questions

1. In which areas do we find tropical humid (Af) climate? What are its features?

View Text Solution

2. Explain about tropical wet and dry climate (Aw).

View Text Solution

3. Explain about Mediterranean Climate (Cs).

View Text Solution

4. Explain about humid sub tropical climate (Cfa).

View Text Solution

5. In which areas do we find Marine west coast climate? Explain about the features of this climate?

View Text Solution

Additional Questions With Answers V Long Answer Type Questions

1. Explain the major climate categories by Koeppen.

Watch Video Solution

2. Explain the climatic changes that has taken place since ancient times. Also explain its causes.

View Text Solution

3. Explain about Polar climate (E).

View Text Solution

4. Explain about Cold snow forest climates (D).

View Text Solution

5. Write a detailed note on Tropical monsoon climate (Am).

View Text Solution

Additional Questions With Answers Vi Hots Questions

1. Explain about that region where there is no permanent settlements for human beings.

View Text Solution

2. Give the letter codes used by Koeppen for following types of climates.

(i) Tropical Wet

(ii) Sub tropical steppe

(iii) Humid Subtropical

(iv) Humid Continental

(v) Polar Ice cap

(vi) Mid Latitude desert

(vii) Subarctic

(viii) Highlands with snow cover

Watch Video Solution

3. Which letter code did Koeppen use for following temperature ranges?

(i) Average temperaiu1·e of the coldest month is 18° or higher.

(ii) Average temperature for all months is below 10° C.

(iii) Average temperature of the coldest month is -3° or lower.

(iv) Average temperature of the coldest month is higher than -3° but less than 18°.

View Text Solution

Additional Questions With Answers Vii Map Skill

1. Show all climatic zones on a physical map of world.

View Text Solution

Test Assignment

1. What do you understand by greenhouse effect ?

Watch Video Solution

2. What do you mean by global warming?

Watch Video Solution

3. Answer the following questions in 30 words.

Name two areas of Ice cap climate.

Watch Video Solution