doubtnut
India's Number 1 Education App

GEOGRAPHY

BOOKS - FULL MARKS GEOGRAPHY (HINGLISH)

MANUFACTURING INDUSTRIES

Ncert Textbook Questions Solved Choose The Right Answer

1. Which is not a factor of industrial location?

A. 1. Market

B. 2 Capital

C. 3. Population Density

D. 4. Power

Answer:

Watch Video Solution

2. The earliest Iron and Steel Company to be established in India was:

A. 1.IISCO

B. 2. TISCO

C. 3. Visvesvaraiya Iron and Steel Works

D. 4. Mysore Iron and Steel Works

Answer:

Watch Video Solution

3. The first modern cotton mill was established in Mumbai because:

A. 1.Mumbai is a port

B. 2. It is located near cotton growing area

C. 3. Mumbai was the financial centre

D. 4. All of the above.

Answer:

Watch Video Solution

4. The nucleus of the Hugli Industrial Region is:

A. 1. Kolkata-Haora (Howrah)

B. 2. Kolkata Rishra

C. 3. Kolkata-Medinipur

D. 4. Kolkata-Konnagar

Answer:

Watch Video Solution

5. Which one of the following is the second largest producer of sugar:

A. 1. Maharashtra

B. 2. Uttar Pradesh

C. 3. Punjab

D. 4. Tamil Nadu

Answer:

Watch Video Solution

Ncert Textbook Questions Solved Answer The Following Questions In About 50 Words

1. 1. Why do you think that the iron and steel industry is basic to the industrial development of any country?

Watch Video Solution

2. Name the two sectors of the cottage textile industries. How are they different?

View Text Solution

3. Why is the sugar industry a seasonal industry?

Watch Video Solution

4. What is the raw material base for the petrochemical industry?Name some of the products of this industry.

Watch Video Solution

5. What is the major impact of Information Technology (IT) revolution in India?

View Text Solution

Ncert Textbook Questions Solved Answer The Following Questions In About 150 Words

1. How did the Swadeshi movement give a major impetus to the cotton textiles industry?

Watch Video Solution

2. What do you understand by liberalisation, privatisation and globalisation? How have they helped industrial development in India?

Watch Video Solution

Additional Questions Solved Very Short Answer Type Questions

1. Why manufacturing is significant?

Watch Video Solution

2. For which industries market plays an important role for their location.

Watch Video Solution

3. Which state has the largest number of cotton mills?

Watch Video Solution

4. Where and when was the first cotton mill set up?

Watch Video Solution

5. Which is the 2nd most important agro-based industry in India?

Watch Video Solution

6. Which state is the largest producer of sugar?

Watch Video Solution

7. What is the contribution of IT industry towards India's GDP?

View Text Solution

8. When was the new Industrial policy undertaken?

Watch Video Solution

9. 1. How many Major Industrial Region are there?

Watch Video Solution

10. 1. Name the important industrial regions of India.

Watch Video Solution

11. Chhotanagpur Industrial belt primarily occupies which states?

Watch Video Solution

12. What is manufacturing?

Watch Video Solution

13. Classify industries on the basis of size.

Watch Video Solution

14. Classify industries on the basis of ownership .

View Text Solution

15. Classify industries on the basis of product.

View Text Solution

16. Classify industries on the basis of the use of their products.

View Text Solution

17. 1. When and with whose collaboration was Rourkela Steel Plant established?

Watch Video Solution

18. 1. When and with whose collaboration was Bhilai Steel Plant established?

Watch Video Solution

19. 1.Which industries are included in traditional industries?

Watch Video Solution

20. 1.Why are petrochemical industries and IT industry considered as modern industries?

Watch Video Solution

21. Who started the first naphtha based chemical industry?

Watch Video Solution

22. Name the first Naptha based chemical industries.

Watch Video Solution

23. What was the impact of the policy of dereservation in 1991?

Watch Video Solution

24. 1.Which sectors have received the highest FDI in India?

Watch Video Solution

25. Name the raw materials essential for iron and steel industry. Why should they be located near the source of its raw materials?

Watch Video Solution

26. Iron and steel industry is only in public sector. Why?

Watch Video Solution

27. What does TISCO stand for?

Watch Video Solution

28. What does IISCO stand for?

Watch Video Solution

29. 1.Name the new steel plants that were set up in fourth plan period. How are they different from earlier ones?

Watch Video Solution

30. Which city is referred to as the petrochemical industry?

Watch Video Solution

31. Name the important petrochemical centres of India.

Watch Video Solution

32. What are polymers made from?

Watch Video Solution

33. Name the important minor industrial regions of India.

Watch Video Solution

34. Name the important industrial regions of India.

Watch Video Solution

Additional Questions Solved Short Answer Type Questions

1. List the significance of the secondary sector.

Watch Video Solution

2. Why are synthetic fibres gaining importance? Name some locations where they are located.

Watch Video Solution

3. What is knowledge based industry? Why is it gaining importance?

Watch Video Solution

4. What is the impact of globalisation in India?

Watch Video Solution

5. What do you mean by globalisation in Indian context?

Watch Video Solution

6. Why there is spatial variation in FDI in India?

Watch Video Solution

7. How are industrial regions distributed in our country? List the indices used to identify them.

View Text Solution

8. Give a brief description of IISCO.

View Text Solution

9. 1. Why are most of sugar mills established in sugarcane producing areas?

Watch Video Solution

10. 1.Why are the sugarcane industries located within the cane producing areas?

Watch Video Solution

11. 1. Why iron and steel industry is located in peninsular plateau?

Watch Video Solution

12. What are the factors affecting cotton textile industry?

Watch Video Solution

13. What favourable conditions are present in India for development of cotton industry?

Watch Video Solution

14. Give reasons for the development of cotton textile industries in India.

Watch Video Solution

15. Why did the development of cotton textile industries occur in and around Mumbai?

Watch Video Solution

16. 1.Give a brief account of cotton textile industry in India.

Watch Video Solution

17. 1. Cotton textile has been facing problem.Discuss.

Watch Video Solution

18. State the importance of sugar industry in India.

Watch Video Solution

19. What are petrochemical industries?

Watch Video Solution

20. Define petrochemical industries. Name four sub-groups of the products of these industries.

Watch Video Solution

21. Name the three organisations working in petrochemical under the administration

control of the department of chemical and petrochemicals.

Watch Video Solution

22. What is the major impact of IT revolution in India?

Watch Video Solution

23. Give one difference textile and steel industries.

Watch Video Solution

24. What role do manufacturing industries play in development of an economy?

Watch Video Solution

25. Classify industries on the basis of the nature of manufactured products.

Watch Video Solution

26. What do you mean by Foot Loose industries? Give its features.

Watch Video Solution

27. 1. Name some integrated steel plants of India.

Watch Video Solution

28. Name some other steel plants of India other than integrated

steel plants.

Watch Video Solution

29. Name the steel plants of India established in collaboration with a foreign country.

Watch Video Solution

Additional Questions Solved Long Answer Type Questions

1. Why most of the iron and steel industries are located in the Chhotanagpur plateau?

Watch Video Solution

2. Explain different phases of development of cotton industry in India.

Watch Video Solution

3. Explain different phases of development of petrochemical industry in India.

Watch Video Solution

4. Write a detailed note on Hugli industrial area.

Watch Video Solution

5. What were the policies adopted under New Industrial Policy 1991? What were its objectives?

Watch Video Solution

6. Explain the objectives and measures initiated under new industrial policy announced in 1991.

Watch Video Solution

7. Name the major areas where sugar industries are located?

Watch Video Solution

8. Name the major leading producing areas of sugar in India.

Watch Video Solution

9. Distinguish between textile industry & Steel industry.

Watch Video Solution

Additional Questions Solved Higher Order Thinking Skills Hots

1. Globalisation has widened the gap between the developed and developing states of India. Justify the statement.

Watch Video Solution

2. How does FDI benefit the economy?

Watch Video Solution

3. "Iron and Steel industry is called a basic and heavy and industry". Why? Explain.

Watch Video Solution

4. Discuss the various locational advantages of iron and steel industry in Jamshedpur.

Watch Video Solution

5. Availability of labour is the biggest cause for development of Hugli industrial region. Justify

View Text Solution

Additional Questions Solved Map Based Questions

1. Label and locate the following on physical map of India.

Iron and steel plants - Bhadravati, Bhilai, Bokaro, Durgapur Rourkela and Jamshedpur.

View Text Solution

2. Label and locate the following on physical map of India

Cotton textiles centre - Ahmedabad, Surat ,

Gwalior, Varanasi, Murshidabad, Pune, Nagpur , Solapur and Mysore.

Watch Video Solution

3. Label and locate the following on physical map of India.

Software technology park- Gandhinagar , Srinagar , Mohali , Shimla, Delhi, Noida, Kanpur , Indore , Hyderabad , Bhubaneshwar.

View Text Solution

4. Label and locate the following on physical map of India.

Important industrial regions- Gurgaon - Delhi-Meerut region, Chhotanagpur region, Mumbai -Pune Region , Bangolare- Tamil Nadu region, Gujarat region , Hugli region, Kollam Thiruvananthapuram region. Vishakhapatnam Guntur.

Watch Video Solution

Previous Years Board Questions Solved Very Short Answer Type Questions

1. What was the main reason for establishing the first cotton textile mill in Mumbai?

Watch Video Solution

2. 1. Name the iron and steel plant located in Chhattisgarh.

Watch Video Solution

3. 1. Which is the largest sugar producing state of India?

Watch Video Solution

4. 1. Which state of India has the largest number of cotton mills?

Watch Video Solution

5. Name the two rivers that provide water to Tata Iron and Steel Company (TISCO).

Watch Video Solution

6. "Why is the large integrated steel industry located close to the source of raw material?"

Watch Video Solution

7. Explain one reason for the import of petroleum and its products is large quantities in India.

Watch Video Solution

8. Mention any two factors responsible for the establishment of cotton textile mills in Mumbai.

Watch Video Solution

Previous Years Board Questions Solved Short Answer Type Questions

1. Name the three leading cotton textile producing states of India and also state the most important centre of this industry in each of these states.

Watch Video Solution

2. Explain three main factors responsible for dispersal of cotton textile industry in India.

Watch Video Solution

3. Explain any three factors which have contributed to industrial development of hugly industrial region.

Watch Video Solution

4. Analyse any three locational factors which helped in the development of 'Hugli Industrial Region'.

Watch Video Solution

5. State any six major liberalization measures announced by the government of India under the new industrial policy.

Watch Video Solution

6. On the basis of ownership classify industry of the world into three groups. Explain the main features of these groups.

Watch Video Solution

7. Explain any three major objectives of the 'New Industrial Policy' of India, which was announced in 1991.

Watch Video Solution

8. Why do you think that the iron and steel industry is basic to the industrial development of any company?

Watch Video Solution

9. Explain the role of 'Market' and 'Transport' in the location of industries

in India.

Watch Video Solution

10. Explain the role of 'power' and 'raw material' in the location of heavy industries in India.

Watch Video Solution

11. Explain any three locational factors which helped in the development of 'Gujarat Industrial Region'.

Watch Video Solution

12.

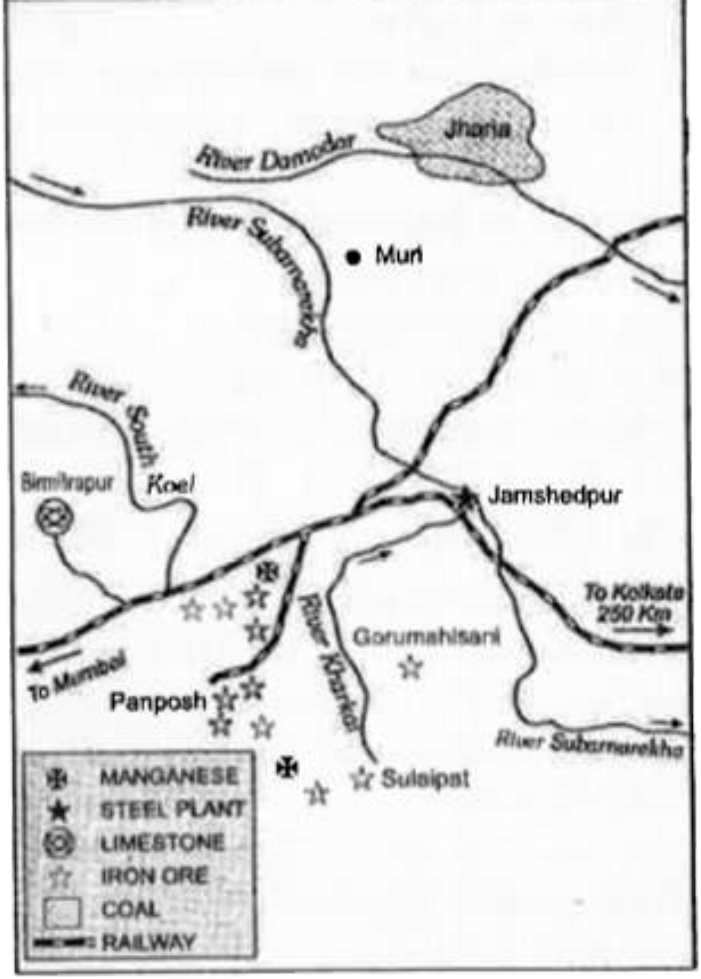

Study the following diagram and answer the questions that follow:

(i) Identify and name the steel plant shown in this diagram.

(ii) Name the mining fields which supply coal

and limestone to this plant.

(iii) Mention the source of water for this plant.

Watch Video Solution

13.

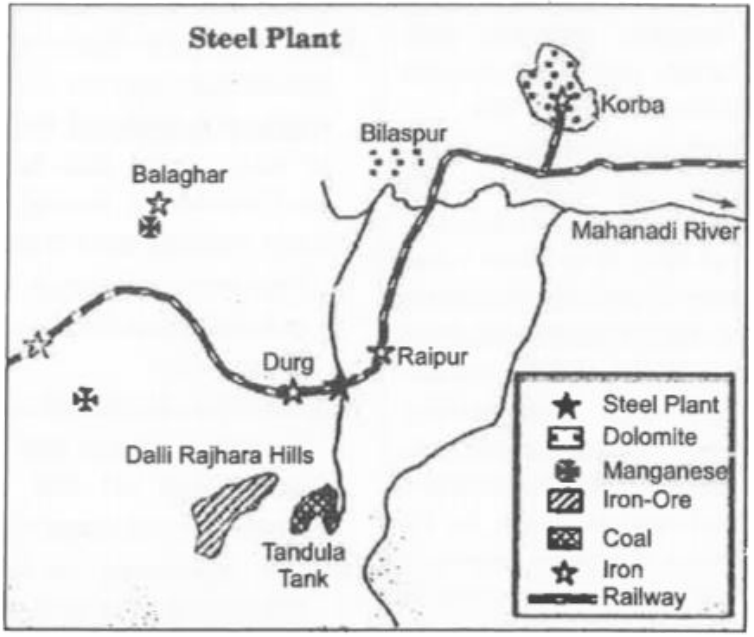

Study the diagram given below and answer the questions that follow:

(i) Identify and name the steel plant given above. In which State is this plant located?

(ii) Which is the main source of power for this steel plant? Which rail route provides transport facilities to this plant?

What are the major sources of iron-ore and water for this steel plant?

View Text Solution

Previous Years Board Questions Solved Long Answer Type Questions

1. Explain with examples any five geographical factors that affect localisation of an industry at a particular place in India.

Watch Video Solution

2. Describe briefly why are the iron and steel industry located in the peninsular India?

Watch Video Solution

3. State five features each of Gujarat industrial region and chhotanagpur industrial region.

Watch Video Solution

4. Why do large scale industries choose different locations? Explain any four factors which influence the industrial location.

Watch Video Solution

5. Mention major objectives of the New Industrial Policy, 1991 of India. Describe the role of globalisation in achieving these objectives.

Watch Video Solution

Worksheet

1. Classify industries on the basis of ownership.

Watch Video Solution

2. List the types of industries on the basis of source of raw materials.

Watch Video Solution

3. What are the types of industries based on the nature of manufactured goods?

Watch Video Solution

4. Give two examples of weight losing industries.

Watch Video Solution

5. Where and why was the first cotton textile mill set up?

Watch Video Solution

6. Name the places under the Kollam-Thiruvananthapuram industrial region.

Watch Video Solution

7. Give two areas where jute industry is concentrated.

Watch Video Solution

8. List the important products of Mumbai-Pune industrial region.

Watch Video Solution

9. List two industrial sectors which are still under public sector.

Watch Video Solution

10. What is the share of IT sector in India's GDP?

Watch Video Solution

11. Give the mines from where Bhilai, Rourkela and IISCO get their supply of raw materials, power and water supply.

Watch Video Solution

12. What factors decide the location of cotton textile industry in India?

Watch Video Solution

13. Which is the 2nd most important agro based industry in India?

Watch Video Solution

14. Which factors affect industry location?

Watch Video Solution

15. List the uses of the petro chemical Industry.

Watch Video Solution

16. What is the significance of the IT sector in India?

Watch Video Solution

17. Give three indices to identify industrial clusters.

Watch Video Solution

18. Give the significance of cotton textile industry in India.

Watch Video Solution

19. Observe the map and answer the questions that follow:

Identify the industrial region marked * (Bangalore -Chennai region). Give four important facts of the region.

Watch Video Solution

20. Elaborate the factors of production for the location of industry with the example of iron and steel industry.

Watch Video Solution

21. Write a note on the New Industrial Policy of India.

Watch Video Solution