doubtnut
India's Number 1 Education App

GEOGRAPHY

BOOKS - FULL MARKS GEOGRAPHY (HINGLISH)

POPULATION : DISTRIBUTION , DENSITY , GROWTH & COMPOSITION

Ncert Textbook Questions Solved Choose The Right Answers Of The Followings From The Given Options

1. India's population as per 2001 census is:

A. 1. 1027 million

B. 2. 3182 million

C. 3. 3287 million

D. 4. 20 million

Answer: A

Watch Video Solution

2. According to Census 2011, which of the following states has the highest density of population in India?

A. Bihar

B. Kerala

C. Uttar Pradesh

D. Punjab

Answer: A

Watch Video Solution

3. Which one of the following states has the highest proportion of urban population in India according to 2001 Census?

A. 1. Tamil Nadu

B. 2. Maharashtra

C. 3. Kerala

D. 4. Gujarat

Answer: B

Watch Video Solution

4. Which one of the following is the largest linguistic group of India?

A. Sino - Tibetan

B. Indo-Aryan

C. Austric

D. Dravidian

Answer: B

Watch Video Solution

Ncert Textbook Questions Solved Answer The Followingk Questions In About 30 Words

1. Very hot and dry and very cold and wet regions of India have low density of population. In this light, explain the role of climate on the distribution of population.

Watch Video Solution

2. 1. Which states have large rural population in India?

Watch Video Solution

3. Why do some states of India have higher rates of work participation than others?

Watch Video Solution

4. 1. The agricultural sector has the largest share of Indian workers.' - Explain ?

Watch Video Solution

5. Give an account of the occupational structure of India's population.

Watch Video Solution

Ncert Textbook Questions Solved Answer The Followingk Questions In About 150 Words

1. Discuss the spatial pattern of density of population in India.

Watch Video Solution

Additonal Questions Solved I Very Short Answer Type Questions

1. What are the sources of population data in India? When was the first complete data collection completed/conducted?

Watch Video Solution

2. What is population density?

Watch Video Solution

3. Which is the most densely populated country of Asia?

Watch Video Solution

4. Define: Physiological density, Agricultural density, Agricultural population,

Watch Video Solution

5. What is population doubling time?

Watch Video Solution

6. Which decade had experienced negative growth in population in India?

Watch Video Solution

7. Categorise population based on their place of residence.

Watch Video Solution

8. What are the two components of population growth?

Watch Video Solution

9. Define population composition.

Watch Video Solution

10. What are the major occupation categories as per the census of India, 2011?

Watch Video Solution

11. When was the latest census survey conducted? When was the last day and time of census survey?

Watch Video Solution

12. What is the total population of India as per the latest survey? Also tell rural and urban population of India as per this survey.

Watch Video Solution

13. India has 7th position in the world in terms of land area and 2nd position in terms of population. Substantiate.

Watch Video Solution

14. Why is the average annual growth rate of population less in 1951 as compared to 1941?

Watch Video Solution

15. Describe the regional variations in population growth of India

Watch Video Solution

16. How much percentage of population lives in rural and urban areas?

Watch Video Solution

17. What does the increase in the participation rate of secondary

and tertiary sectors signify?

Watch Video Solution

18. Which religious community holds the most dominant position in

India?

Watch Video Solution

19. 1. Name the largest spoken language of India. Name any four states where they are spoken.?

Watch Video Solution

20. 1. Which are the least spoken language of india ?

Watch Video Solution

21. 1. Name the states which have less population in comparison to their land area ?

Watch Video Solution

22. 1.Which of the Union Territories has highest and lowest population density?

Watch Video Solution

23. Which states and the UTs of India exhibit less than 10% population growth rate and which of them have negative growth rate?

Watch Video Solution

24. 1. Which states have large rural population in India?

Watch Video Solution

25. Which state of India is the most urbanised state ?

Watch Video Solution

26. How many Schedules are there in the Indian Constitution?

Watch Video Solution

27. 1.Who is a main worker?

Watch Video Solution

28. In how many groups is Indian population divided from economic perspective?

Watch Video Solution

29. 1. In how many categories is working population of India divided?

Watch Video Solution

30. What does World Development Report say about present rate of growth of India's population?

Watch Video Solution

Additonal Questions Solved Ii Short Answer Type Questions

1. 1. write the factors that affect population distribution in India.

Watch Video Solution

2. Why does rural/urban distribution of population vary in India?

Watch Video Solution

3. What does the 'sectoral workforce' of population in India signify?

Watch Video Solution

4. Some places in India are densely populated while others are sparsely populated. Substantiate.

Watch Video Solution

5. What do you mean by population growth? Explain how is it estimated?

Watch Video Solution

6. India is a secular country. Substantiate the statement with statistical facts.

Watch Video Solution

7. Analyse the linguistic composition of India.

Watch Video Solution

8. 1.What are the salient features of population of India?

Watch Video Solution

9. Name four Indian Linguistic families and give four examples of each family.

Watch Video Solution

10. "Socio-economic factors influence high density of population". Give reasons with examples.

Watch Video Solution

11. Why is there a decline in the number of workers in agricultural sector?

Watch Video Solution

12. 1. "Female participation rate is low in India" Why?

Watch Video Solution

Additonal Questions Solved Iii Long Answer Type Questions

1. Describe India's population growth over the years.

Watch Video Solution

2. Write a note on the adolescent population in India.

Watch Video Solution

3. To which families do the major Indian languages belong? Give details of their sub-family and areas.

Watch Video Solution

4. What is the occupational composition of Indian's population? Give a detailed report.

Watch Video Solution

5. What are the challenges before adolescents? What steps have been taken by government to overcome these challenges?

Watch Video Solution

6. Explain the variations in the proportion of working population in India.

Watch Video Solution

7. Locate and label the following on the given political map of India with appropriate symbols.

State with low percentage of urban population.

Watch Video Solution

8. Locate and label the following on the given political map of India with appropriate symbols.

State with high percentage of urban population.

Watch Video Solution

9. Locate and label the following on the given political map of India with appropriate

symbols.

State with highest urban population.

Watch Video Solution

10. Locate and label the following on the given political map of India with appropriate symbols.

State with highest rural population.

Watch Video Solution

11. State having lowest rural and urban population

Watch Video Solution

Additonal Questions Solved Iv Differentiate Between

1. Differentitate between marginal worker and main worker .

Watch Video Solution

Additonal Questions Solved V Map Based Questions

1. Locate and label the following on the given political map of India with appropriate symbols.

(i) Highest density state (ii) Lowest density state

Watch Video Solution

Previous Years Board Questions Solved I Very Short Answer Type Questions

1. Name the state of India having the highest density of population

and also mention its density.

Watch Video Solution

2. Define the term Positive Growth of Population.

Watch Video Solution

3. Define Population Growth.

Watch Video Solution

4. 1.Mention any two causes of the negative growth rate of population in India during 1901-1921?

Watch Video Solution

5. Define the term ' population distribution.'

Watch Video Solution

6. How is density of population of a region calculated?

Watch Video Solution

7. 1.What is the main thrust of the National Youth Policy of Government of India, 2003?

Watch Video Solution

8. 1.Name the state of India with largest area?

Watch Video Solution

9. 1.Name the union territory of India having lowest density of population as per 2011 census ?

Watch Video Solution

10. 1.Name the state of India having the least share of population according to the Census 2011?

Watch Video Solution

Previous Years Board Questions Solved Ii Short Answer Type Questions

1. Which are two components of population growth in India? Describe the main feature of each component.

Watch Video Solution

2. Why is the growth rate of population in phase IV, slowing down in India? Give three reasons.

Watch Video Solution

3. Explain with examples the regional variations of populations growth in India.

Watch Video Solution

4. The distribution of rural population is not uniform throughout India. Support this statement with three suitable examples.

Watch Video Solution

5. The decades 1951-1981 are referred as the period of population explosion in India." Explain the statement by giving any three reasons.

Watch Video Solution

6. Explain with examples the occupational structure of India's population.

Watch Video Solution

7. Explain with examples any five factors that affect the population distribution in India.

Watch Video Solution

8. How are physical and economic factors responsible for uneven distribution of population in India?

Watch Video Solution

9. The spatial distribution of religious communities in India is quite uneven. Support the statement with examples of different religions.

Watch Video Solution

10. The decaded 1921-1951 are referred to as the period of steady growth of population whereas the decaded 1951-1981 are referred to as the period of population explosion in India. Explain giving reasons.

Watch Video Solution

11. Define the term Growth of population. Describe the third phase of growth of population in India.

Watch Video Solution

12. What is population doubling time? Explain the characteristics of the growth of population in India in Phase I and II.

Watch Video Solution

13. Locate and label the following on the given political map of India with appropriate

symbols.

The State having largest area.

Watch Video Solution

14. Locate and label the following on the given political map of India with appropriate symbols.

State having highest density of population.

Watch Video Solution

15. Locate and label the following on the given map of India with appropriate symbols.

State having lowest density of population.

Watch Video Solution

16. What is density of population? Describe the spatial variation of population density in India.

Watch Video Solution

17. What is the source of population data in India? Explain the distribution of population in India.

Watch Video Solution

18. " An uneven distribution of population suggest a close relationship beween population and physical and socio-economic factors." Support the statement with suitable examples.

Watch Video Solution

19. The decadal and annual growth rates of population in India are both very high and steadily increasing over time." Substantiate the statement.

Watch Video Solution

Previous Years Board Questions Solved Iii Long Answer Type Questions

1. What is density of population? Explain with examples the physical and economic factors which affect the population distribution in India.

Watch Video Solution

Worksheet

1. 1.What is the best source of population data?

Watch Video Solution

2. What is India's total population? What is its rank in the world?

Watch Video Solution

3. Why do some large states have small share of India's population?

Watch Video Solution

4. Which is the most densely populated country in the world? What is India's density of population?

Watch Video Solution

5. 1.Which state has the highest & lowest density in India?

Watch Video Solution

6. Define 'population doubling time'.

Watch Video Solution

7. What is the annual growth rate of India's population?

Watch Video Solution

8. Define population composition.

Watch Video Solution

9. What is the percentage of urban population in India?

Watch Video Solution

10. List two reasons for the increasing growth rate of urban population.

Watch Video Solution

11. List the highest & smallest scheduled language groups.

Watch Video Solution

12. List the areas of Jain concentration.

Watch Video Solution

13. Name the main family of Indian language. Name its groups.

Watch Video Solution

14. Where is the Christian population of the country distributed? Why?

Watch Video Solution

15. List the phases of population growth in India.

Watch Video Solution

16. Distinguish between physiological and agricultural density. How are they different from the density of a country?

Watch Video Solution

17. Define population growth. Which decade saw a negative growth rate in India? Why?

Watch Video Solution

18. Make a table to show the classification of modern Indian languages.

Watch Video Solution

19. Classify the population on the basis of their economic status & give their distribution in brief.

Watch Video Solution

20. Give three examples to show that there is a spatial variation in the work participation rate of different sectors.

Watch Video Solution

21. What is the significance of the growth of adolescent population in India? Give your views.

Watch Video Solution