doubtnut
India's Number 1 Education App

MATHS

NCERT - NCERT MATHEMATICS (ENGLISH)

PERMUTATIONS AND COMBINATIONS

Solved Examples

1. In how many ways can 4 red, 3 yellow and 2 green discs be arranged in a row if the discs of the same colour are indistinguishable?

A. $\frac{9!}{4!3!2!}$

B. $\frac{10!}{4!3!2!}$

C. $(9!)$

D. None of these

Answer: A

Watch Video Solution

2. Find the number of different 8-letter arrangements that can be made from the letters of the word DAUGHTER so that(i) all vowels occur together (ii) all vowels do not occur together.

Watch Video Solution

3. If $\hat{}\ nC_9 =^n C_8$, find $\hat{}\ nC_{17}$

A. 17

B. 1

C. 17!

D. None of these

Answer: A

Watch Video Solution

4. Find the number of arrangements of the letters of the INDEPENDENCE. In how many of these arrangements, (i) do the words start with P (ii) do all the vowels always occur together (iii) do the vowels never occur together (iv) do the words begin wit

Watch Video Solution

5. How many numbers lying between 100 and 1000 can be formed with the digits 0, 1, 2, 3, 4, 5, if the repetition of the digits is not allowed?

Watch Video Solution

6. How many 4-digit numbers can be formed by using the digits 1 to 9 if repetition of digits is not allowed?

A. 3024

B. 3000

C. 9*9*9

D. None of these

Answer: A

Watch Video Solution

7. Find r, if $5^4 P_r = 6^5 P_{r-1}$.

Watch Video Solution

8. Find the value of n such that

(i) ${}^nP_5 = 42 \times {}^nP_3, n > 4$ (ii) $\frac{{}^nP_4}{{}^{n-1}P_4} = \frac{5}{3}, n > 4.$

Watch Video Solution

9. What is the number of ways of choosing 4 cards from a pack of 52 playing cards? In how many of these(i) four

cards are of the same suit,(ii) four cards belong to four different suits,(iii) are face cards,(iv) two are red cards and two are black cards,(v) cards are of the same colour?

Watch Video Solution

10. A committee of 3 persons is to be constituted from a group of 2 men and 3 women. In how many ways can this be done? How many of these committees would consist of 1 man and 2 women?

A. 10,10

B. 10,6

C. 6,6

D. 6,10

Answer: B

Watch Video Solution

11. A group consists of 4 girls and 7 boys. In how many ways can a team of 5 members be selected if the team has (i) no girl ? (ii) at least one boy and one girl ?(iii) at least 3 girls ?

Watch Video Solution

12. In how many ways can 5 girls and 3 boys be seated in a row so that no two boys are together?

Watch Video Solution

13. If $\frac{1}{8!}+\frac{1}{9!}=\frac{x}{10!}$, find x

Watch Video Solution

14. Find the number of permutations of the letters of the word ALLAHABAD.

Watch Video Solution

15. Given 4 flags of different colours, how many different signals can be generated, if a signal requires the use of 2 flags one below the other?

Watch Video Solution

16. How many 2 digit even numbers can be formed from the digits 1, 2, 3, 4; 5 if the digits can be repeated?

Watch Video Solution

17. Find the number of 4 letter words, with or without meaning, which can be formed out of the letters of the word ROSE, where the repetition of the letters is not allowed.

A. 6

B. 24

C. 120

D. 256

Answer: B

Watch Video Solution

18. Compute (i) $\frac{7!}{5!}$ (ii) $\frac{12!}{(10!)(2!)}$

Watch Video Solution

19. Evaluate $\frac{n!}{r!(n-r)!}$, when n = 5, r = 2.

Watch Video Solution

20. Find the number of different signals that can be generated by arranging at least 2 flags in order (one below the other) on a vertical staff, if five different flags are available.

Watch Video Solution

21. Evaluate (i) 5! (ii) 7! (iii) 7! – 5!

Watch Video Solution

22. Find the number of words with or without meaning which can be made using all the letters of the word AGAIN. If these words are written as in a dictionary , what will be the 50th word ?

Watch Video Solution

23. How many numbers greater than 1000000 can be formed by using the digits 1,2,0,2,4,2,4?

Watch Video Solution

24. How many words, with or without meaning, each of 3 vowels and 2 consonants can be formed from the letters of the word INVOLUTE?

Watch Video Solution

Miscellaneous Exercise

1. The English alphabet has 5 vowels and 21 consonants. How many words with two different vowels and 2 different consonants can be formed from the alphabet?

Watch Video Solution

2. From a class of 25 students, 10 are to be chosen for an excursion party. There are 3 students who decide that either all of them will join or none of them will join. In how many ways can the excursion party be chosen?

Watch Video Solution

3. In how many ways can the letters of the word ASSASSINATION be arranged so that all the S's are together ?

Watch Video Solution

4. Determine the number of 5-card combinations out of a deck of 52 cards if each selection of 5 cards has exactly one king.

Watch Video Solution

5. A committee of 7 has to be formed from 9 boys and 4 girls. In how many ways can this be done when the committee consists of: (i) exactly 3 girls (ii) atleast 3 girls (iii) atmost 3 girls

Watch Video Solution

6. How many words, with or without meaning, each of 2 vowels and 3 consonants can be formed from the letters of the word DAUGHTER ?

A. 30

B. 3000

C. 36

D. 3600

Answer: D

Watch Video Solution

7. In an examination, a question pater consists of 12 questions divided into two parts i.e., Part I and Part II,

containing 5 and 7 questions, respectively. A student is required to attempt 8 questions in all, selecting at least 3 from each part. In how many ways can a students select the questions ?

Watch Video Solution

8. How many 6-digit numbers can be formed from the digits 0, 1, 3, 5, 7 and 9 which are divisible by 10 and no digit is repeated ?

A. 24

B. 120

C. 720

D. None of these

Answer: B

Watch Video Solution

9. If the different permutations of all the letter of the word EXAMINATION are listed as in a dictionary; how many words are there in this list before the first word starting with E?

Watch Video Solution

10. It is required to seat 5 men and 4 women in a row so that the women occupy the even places. How many such arrangements are possible ?

Watch Video Solution

11. How many words, with or without meaning, can be formed using all the letters of the word EQUATION at a time so that the vowels and consonants occur together?

Watch Video Solution

Exercise 7 4

1. In how many ways can a team of 3 boys and 3 girls be selected from 5 boys and 4 girls?

A. $.^{9}C_{6}$

B. $.^{3}C_{3} \cdot .^{5}C_{3}$

C. $.^{3}C_{5} \cdot .^{3}C_{4}$

D. $.^5 C_3 \cdot .^4 C_3$

Answer: D

Watch Video Solution

2. Find the number of ways of selecting 9 balls from 6 red balls, 5 white balls and 5 blue balls if each selection consists of 3 balls of each colour.

A. 1000

B. 2000

C. 3000

D. 4000

Answer: B

Watch Video Solution

3. Determine n if

(i) ${}^{2n}C_3 : {}^{n}C_3 = 12:1$

(ii) ${}^{2n}C_3 : {}^{n}C_3 = 11:1$

Watch Video Solution

4. How many chords can be drawn through 21 points on a circle?

Watch Video Solution

5. If ${}^{n}C_8 = {}^{n}C_2,$ Solve ${}^{n}C_2$

Watch Video Solution

6. Determine the number of 5 card combinations out of a deck of 52 cards if there is exactly one ace in each combination.

Watch Video Solution

7. In how many ways can one select a cricket team of eleven from 17 players in which only 5 players can bowl if each cricket team of 11 must include exactly 4 bowlers?

Watch Video Solution

8. In how many ways can a student choose a programme of 5 courses if 9 courses are available and 2 specific courses are compulsory for every student?

Watch Video Solution

9. A bag contains 5 black and 6 red balls. Determine the number of ways in which 2 black and 3 red balls can be selected.

Watch Video Solution

Exercise 7 3

1. Find r if

(i) ${}^{5}P_{r} = 2{}^{6}P_{r-1}$

(ii) ${}^{5}P_{r} = {}^{6}P_{r-1}$

Watch Video Solution

2. Find n if ${}^{n-1}P_{3} : {}^{n}P_{4} = 1:9.$

Watch Video Solution

3. Find the number of 4-digit numbers that can be formed using the digits 1, 2, 3, 4, 5 if no digit is repeated. How many of these will be even?

Watch Video Solution

4. How many 3-digit even numbers can be made using the digits 1, 2, 3, 4, 6, 7, if no digit is repeated?

Watch Video Solution

5. How many 4-digit numbers are there with no digit repeated?

A. $= 9 \cdot 9 \cdot 8 \cdot 7$

B. $= 10 \cdot 9 \cdot 8 \cdot 7$

C. $= 9 \cdot 8 \cdot 7$

D. None of these

Answer: A

Watch Video Solution

6. How many 3-digit numbers can be formed by using the digits 1 to 9 if no digit is repeated?

A. 10*10*10

B. 9*9*9

C. 9*8*7

D. None of these

Answer: C

Watch Video Solution

7. How many words, with or without meaning can be made from the letters of the word MONDAY, assuming that no letter is repeated, if.

(i) 4 letters are used at a time,

(ii) all letters are used at a time,

(iii) all letters are used but first letter is a vowel?

Watch Video Solution

8. How many words, with or without meaning, can be formed using all the letters of the word EQUATION, using each letter exactly once?

Watch Video Solution

9. How many different words can be formed with the letters o the word MISSISSIPPI? In how many of these permutations four Is do not come together?

Watch Video Solution

10. In how many ways can the letters of the word PERMUTATIONS be arranged if the (i) words start with P and end with S, (ii) vowels are all together, (iii) there are always 4 letters between P and S?

Watch Video Solution

11. From a committee of 8 persons, in how many ways can we choose a chairman and a vice chairman assuming one

person cannot hold more than one position?

Watch Video Solution

Exercise 7 2

1. Compute $\frac{8!}{6! \times 2!}$

A. 7

B. 14

C. 31

D. 28

Answer: D

Watch Video Solution

2. Find x in each of the following: $\frac{1}{6!}+\frac{1}{7!}=\frac{x}{8!}$

Watch Video Solution

3. Evaluate

(i) $8!$

(ii) $4!3!$

Watch Video Solution

4. Evaluate $\frac{n!}{(n-r)!}$, when

(i) $n=6, r=2$

(ii) $n=9, r=5$

Watch Video Solution

Watch Video Solution

5. Is $3! + 4! = 7!$?

A. yes

B. No

C. may or may not

D. None of these

Answer: B

Watch Video Solution

Exercise 7 1

1. How many 3-digit numbers can be formed from the digits 1, 2, 3, 4 and 5 assuming that

(i) repetition of the digits is allowed?

(ii) repetition of the digits is not allowed?

Watch Video Solution

2. How many 4-letter code can be formed using the first 10 letters of the English alphabet, if no letter can be repeated?

Watch Video Solution

3. How many 3 -digit even numbers can be formed from the digits 1, 2, 3, 4, 5, 6 if the digits can be repeated?

Watch Video Solution

4. A coin is tossed 3 times and the outcomes are recorded. How many possible outcomes are there?

Watch Video Solution

5. How many 5-digit telephone numbers can be constructed using the digits 0 to 9 if each number starts with 67 and no digit appears more than once?

Watch Video Solution

6. Given 5 flags of different colours, how many different signals can be generated if each signal requires the use of 2

flags, one below the other?

Watch Video Solution