doubtnut
India's Number 1 Education App

# MATHS

## NCERT - NCERT MATHEMATICS(HINGLISH)

## COORDINATE GEOMETRY

### Exercise 3 3

**1.** In which quadrant or on which axis do each of the points $(2,\ 4),\ (3,\ 1),\ (1,\ 0), (1, 2)\ and\ (3, 5)$lie? Verify your answer by locating them on the Cartesian plane.

Watch Video Solution

**2.** Plot the points given in the following table on the plane, choosing suitable units of distance on the axes.

| $x$ | $-2$ | $-1$ | $0$ | $1$ | $3$ |
|---|---|---|---|---|---|
| $y$ | $8$ | $7$ | $-1.25$ | $3$ | $-1$ |

Watch Video Solution

## Solved Examples

**1.** See Fig. 3.11 and complete the following statements:(i) The abscissa and the ordinate of the point B are _and _ Hence, the coordinates of B are (__,__).(ii) The x–coordinate and the y–coordinate of the point M are _ and _ respectively. Hence, the coordinates of M are (__,__).(iii) The x–coordinate and the y–coordinate of the point L are _ and _ respectively. Hence, the coordinates of L are (__,__).(iv) The .r–coordinate and the y–

coordinate of the point S are _ and _ respectively. Hence, the coordinates of S are (__,__).

Watch Video Solution

**2.**

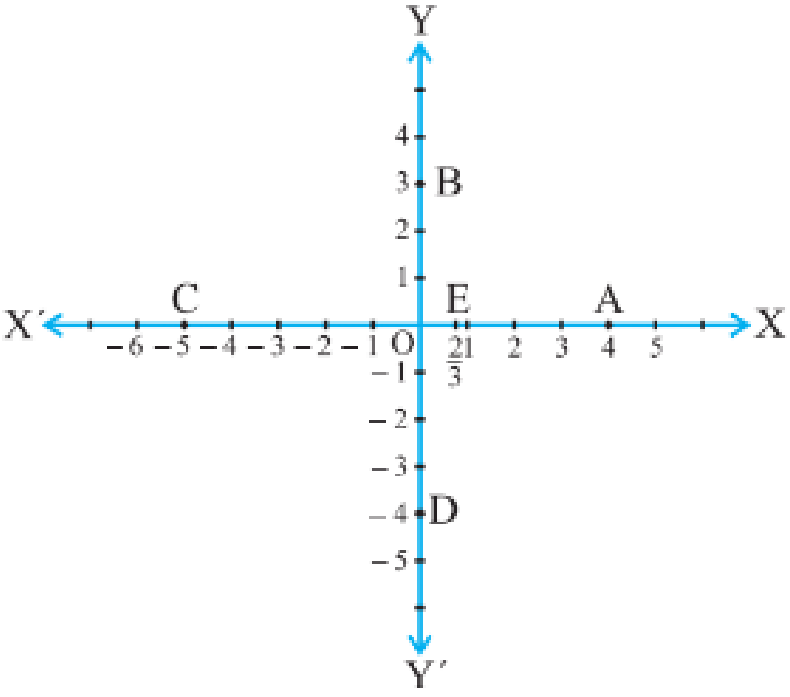

Write the coordinates of the points marked on the axes in Fig. 3.12.

Watch Video Solution

**3.** Locate the points $(5, 0), (0, 5), (2, 5), (5, 2), (-3., 5), (-3, -5), (5, -3) and (6, 1)$ in the Cartesian plane.

Watch Video Solution

**4.** Plot the following ordered pairs of number $(x, y)$ as points in the Cartesian plane. Use the scale $1cm = 1unit$ on the axes.

$$\begin{cases} x & -3 & 0 & -1 & 4 & 2 \\ y & 7 & -3.5 & -3 & 4 & -3 \end{cases}$$

Watch Video Solution

## Exercise 3 1

**1.** (Street Plan): A city has two main roads which cross each other at the centre of the city. These two roads are along the North–South

direction and East–West direction. All the other streets of the city run parallel to these roads and are 200 m apart. There are about 5 streets in each direction. Using 1 cm = 200 m, draw a model of the city on your notebook. Represent the roads/streets by single lines. There are many cross– streets in your model. A particular cross–street is made by two streets, one running in the North – South direction and another in the East – West direction. Each cross street is referred to in the following maimer : If the 2nd street running in the North – South direction and 5th in the East – West direction meet at some crossing, then we will call this cross–street (2. 5). Using this convention, find:(i) how many cross – streets can be referred to as (4, 3).(ii) how many cross – streets can be referred to as (3, 4).

Watch Video Solution

**2.** How will you describe the position of a table lamp on your study table to another person?

Watch Video Solution

## Exercise 3 2

**1.** See Fig.3.14. and write the following:(i) The coordinates of B.(ii) The coordinates of C.(iii) The point identified by the coordinates $(3,\ 5)$.(iv) The point identified by the coordinates $(2,\ 4)$. (v) The abscissa of the point D. (vi) The ordinate of the points H. (vii) The coordinates of the points L. (viii) The coordinates of the point M.

Watch Video Solution

**2.** Write the answer of each of the following questions:(i) What is the name of horizontal and the vertical lines drawn to determine the position of any point in the Cartesian plane? (ii) What is the name of each part of the plane formed by these two lines?(iii) Write the name of the point where these two lines intersect.

Watch Video Solution