doubtnut
India's Number 1 Education App

MATHS

BOOKS - RD SHARMA MATHS (HINGLISH)

GEOMETRIC PROGRESSIONS

Solved Examples And Exercises

1. Find the sum of $2n$ terms of the series whose every even term is $'a'$ times the term before it and every odd term is $'c'$ times the term before it, the first term being unity.

Watch Video Solution

2. Let a_n be the nth term of a G.P. of positive numbers. Let $\sum_{n=1}^{100} a_{2n} = \alpha$ and $\sum_{n=1}^{100} a_{2n-1} = \beta$, such that $\alpha \neq \beta$, then the common ratio is α/β b.

β/α c. $\sqrt{\alpha/\beta}$ d. $\sqrt{\beta/\alpha}$

Watch Video Solution

3. The fifth term of a G.P. is 81 whereas its second term is 24. Find the series and sum of its first eight terms.

Watch Video Solution

4. Find the sum: $\sum_{n=1}^{10}\left\{\left(\frac{1}{2}\right)^{n-1}+\left(\frac{1}{5}\right)^{n+1}\right\}.$

Watch Video Solution

5. If $S_1, S_2, , S_n$ are the sum of n term of n G.P., whose first term is 1 in each and common ratios are $1, 2, 3, \ldots, n$ respectively, then prove that $S_1+S_2+2S_3+3S_4+(n-1)S_n=1^n+2^n+3^n++n^n.$

Watch Video Solution

6. If S_1, S_2, S_3 be respectively the sums of $n, 2n, 3n$ terms of a G.P., then prove that $(S_1)^2 + (S_2)^2 = S_1(S_2 + S_3)$.

Watch Video Solution

7. Find the least value of n for which the sum $1 + 3 + 3^2 + \rightarrow n$ terms is greater than 7000.

Watch Video Solution

8. Prove that the sum of n terms of the series: $11 + 103 + 1005 + is \frac{10}{9}(10^n - 1) + n^2.$

Watch Video Solution

9. How many terms of the sequence $\sqrt{3}, 3, 3\sqrt{3}$ must be taken to make the sum $39 + 13\sqrt{3}$?

A. 3

B. 6

C. 9

D. not possible

Answer: B

Watch Video Solution

10. How many terms of the G.P. $3, 3/2, 3/4,$ be taken together to make $\frac{3069}{512}$?

Watch Video Solution

11. If a, b, c, d are in A.P. and x, y, z are in G.P., then show that $x^{b-c} \cdot y^{c-a} \cdot z^{a-b} = 1.$

Watch Video Solution

12. If a, b, c, d are in G.P., prove that $a+b, b+c, c+d$ are also in G.P.

Watch Video Solution

13. If a, b, c are in G.P., then prove that $\log a^n, \log b^n, \log c^n$ are in A.P.

Watch Video Solution

14. If p, q, r are in A.P., show that the pth, qth and rth terms of any G.P. are in G.P.

Watch Video Solution

15. If S denotes the sum of an infinite G.P. adn S_1 denotes the sum of the squares of its terms, then prove that the first term and common ratio are respectively $\frac{2SS_1}{s^2+S_1} and \frac{S^2-S_1}{S^2+S_1}$.

Watch Video Solution

16. The sum of first two terms of an infinite G.P. is 5 and each term is three times the sum of the succeeding terms. Find the G.P.

Watch Video Solution

17. One side of an equilateral triangle is 18 cm. The mid-point of its sides are joined to form another triangle whose mid-points, in turn, are joined to form still another triangle. The process is continued indefinitely. Find the sum of the (i) perimeters of all the triangles. (ii) areas of all triangles.

Watch Video Solution

18. If S_p denotes the sum of the series $1 + r^p + r^{2p} + \ \rightarrow \infty$and S_{2p} the sum of the series $1 - r^p + r^{2p} - \ \rightarrow \infty,$ prove that $S_+ S_{2p} = 2S_{2p}.$

Watch Video Solution

19. If each term of an infinite G.P. is twice the sum of the terms following it, then find the common ratio of the G.P.

Watch Video Solution

20. If $|x| < 1 and |y| < 1,$ find the sum of infinity of the following series:

$(x+y)+(x^2+xy+y^2)+(x^3+x^2y+xy^2+y^3)+\ldots\ldots\ldots\ldots\ldots\ldots$

Watch Video Solution

21. Find the sum of n terms of the sequence $\left(x+\frac{1}{x}\right)^2, \left(x^2+\frac{1}{x^2}\right)^2, \left(x^3+\frac{1}{x^3}\right)^2,$

Watch Video Solution

22. Find the sum to n terms of the sequence given by $a_n = \sum 2^n, n \in N.$

Watch Video Solution

23. Sum the series : $x(x+y)+x^2(x^2+y^2)+x^3(x^3+y^3+\ \rightarrow n$ terms.

Watch Video Solution

24. Find the sum of the following series : $0.7+0.77+0.777+\ \rightarrow n$ terms

Watch Video Solution

25. The product of three numbers in G.P. is 216. If 2, 8, 6, be added to them, the results are in A.P. find the numbers.

Watch Video Solution

26. Find the sum of 10 terms of the G.P. 3, 6, 12,...

Watch Video Solution

27. In an increasing G.P. , the sum of the first and the last term is 66, the product of the second and the last but one is 128 and the sum of the terms is 126. How many terms are there in the progression?

Watch Video Solution

28. If S_1, $S_2 and S_3$ be respectively the sum of n, 2n and 3n terms of a G.P., prove that $S_1(S_3 - S_2) = (S_2 - S_1)^2$

Watch Video Solution

29. Determine the number of terms in G.P. if $a_1 = 3, a_n = 96$ and $S_n = 189.$

Watch Video Solution

30. How many terms of the geometric series $1+4+16+64+$ will make the sum 5461 ?

Watch Video Solution

31. Find the sum of an infinitely decreasing G.P. whose first term is equal to $b+2$ and the common ratio to $2/c,$ where b is the least of the product of the roots of the equation $(m^2+1)x^2-3x+(m^2+1)^2=0$ and c is the greatest value of the sum of its roots.

Watch Video Solution

32. If

`x=sum_(n=0)^oocos^(2n)theta,y=sum_(n=0)^oosin^(2n)varphi,z=sum_(n=0)^oo

h e r e0

Watch Video Solution

33. The sum of an infinite G.P. is 57 and the sum of their cubes is 9457, find the G.P.

Watch Video Solution

34. Which is the rational number having the decimal expansion $0.3\overline{56}$?

Watch Video Solution

35. A square is drawn by joining the mid-points of the sides of a square. A third square is drawn inside the second square in the same way and the processes continued indefinitely. If the side of the square is $10cm$, find the sum of the areas of all the squares so formed.

Watch Video Solution

36. After striking a floor a certain ball rebounds $\left(\frac{4}{5}\right)^{th}$ of the height from which it has fallen. Find the total distance that it travels before coming to rest, if it is gently dropped from a height of $120 metres$.

Watch Video Solution

37. Sum the following geometric series to infinity:

$(a)\left(\sqrt{2}+1\right)+1+\left(\sqrt{2}-1\right)\ldots\ldots\ldots\ldots+\infty$

$(b)\frac{1}{2}+\frac{1}{3^3}+\frac{1}{2^3}+\frac{1}{3^4}+\frac{1}{2^5}+\frac{1}{3^6}\ldots\ldots\ldots\ldots+\infty$

Watch Video Solution

38. If

$x=a+\frac{a}{r}+\frac{a}{r^2}+\infty, y=b-\frac{b}{r}+\frac{b}{r^2}+\infty, and z=c+\frac{c}{r^2}+\frac{c}{r^4}+\infty$

prove that $\frac{xy}{z}=\frac{ab}{\cdot}$

Watch Video Solution

39. If

$x = 1 + a + a^2 + \infty, where|a| < 1 and y = 1 + b + b^2 + \infty, where|b| < 1$

prove that: $1 + ab + a^2b^2 + \infty = \dfrac{xy}{x + y - 1}$

Watch Video Solution

40. If $A = 1 + r^a + r^{2a} +$ to $\infty and B = 1 + r^b + r^{2b} + \infty$, prove that

$r = \left(\dfrac{A-1}{A}\right)^{1/a} = \left(\dfrac{B-1}{B}\right)^{1/b}$

Watch Video Solution

41. Prove that the product n geometric means between two quantities is equal to the nth power of a geometric mean of those two quantities.

Watch Video Solution

42. If a, b, c, d are four distinct positive numbers in G.P. then show that $a + d > b + c$.

Watch Video Solution

43. Find the value of n so that $\frac{a^{n+1} + b^{n+1}}{a^n + b^n}$ may be the geometric mean between a and b.

Watch Video Solution

44. Insert 5 geometric means between 576 and 9.

Watch Video Solution

45. Let x be the arithmetic mean and y, z be tow geometric means between any two positive numbers. Then, prove that $\frac{y^3 + z^3}{xyz} = 2.$

Watch Video Solution

46. Find two positive numbers whose difference is 12 an whose A.M. exceeds the G.M. by 2.

Watch Video Solution

47. If one geometric mean G and two arithmetic means $A_1 and A_2$ be inserted between two given quantities, prove that $G^2 = (2A_1 - A_2)(2A_2 - A_1)$.

Watch Video Solution

48. If a is the A.M. of $b and c$ and the two geometric means are $G_1 and G_2$, then prove that $G_1^3 + G_2^3 = 2abc$

Watch Video Solution

49. If $x \in R$, find the minimum value of the expression $3^x + 3^{1-x}$.

Watch Video Solution

50. If x, y, z are distinct positive numbers, then prove that $(x+y)(y+z)(z+x) > 8xyz$.

Watch Video Solution

51. If a, b, c are in G.P. then prove that $\frac{a^2+ab+b^2}{bc+ca+ab} = \frac{b+a}{c+b}$

Watch Video Solution

52. If $\frac{1}{a+b}, \frac{1}{2b}, \frac{1}{b+c}$ are three consecutive terms of an A.P., prove that a, b, c are the three consecutive terms of a G.P.

Watch Video Solution

53. If a, b, c, d are in G.P. prove that: $\frac{ab - cd}{b^2 - c^2} = \frac{a + c}{b}$

Watch Video Solution

54. If a, b, c, d are in G.P. prove that: $(a^2 + b^2), (b^2 + c^2), (c^2 + d^2)$ are in G.P. $(a^2 - b^2), (b^2 - c^2), (c^2 - d^2)$ are in G.P. $\frac{1}{a^2 + b^2}, \frac{1}{b^2 + c^2}, \frac{1}{c^2 + d^2}$ are in G.P. $(a^2 + b^2 + c^2), (ab + bc + cd), (b^2 + c^2 + d^2)$

Watch Video Solution

55. The sum of three numbers a, b, c in A.P. is 18 . If a and b are each increased by $4 and c$ is increased by $36,$ the new numbers form a G.P. Find a ,b ,c

Watch Video Solution

56. If a, b, c are in G.P., prove that: 1) $a(b^2+c^2) = c(a^2+b^2)$

, 2) $A^2b^2c^2\left(\frac{1}{a^3}+\frac{1}{b^3}+\frac{1}{c^3}\right) = a^3+b^3+c^3$

, 3) $\frac{(a+b+c)^2}{a^2+b^2+c^2} = \frac{a+b+c}{a-b+c}$

, 4) $\frac{1}{a^2-b^2}+\frac{1}{b^2} = \frac{1}{b^2-c^2}$

,5) $(a+2b=2c)(a-2b+2c) = a^2+4c^2.$

Watch Video Solution

57. If mth, nth and pth terms of a G.P. form three consecutive terms of a G.P. Prove that $m, n,$ and p form three consecutive terms of an arithmetic system.

Watch Video Solution

58. If a, b, c are in G.P. and x, y are the arithmetic means of $a, bandb, c$ respectively, then prove that $\frac{a}{x}+\frac{c}{y} = 2and\frac{1}{x}+\frac{1}{y} = \frac{2}{b}$

Watch Video Solution

59. If $x^a = x^{b/2}z^{b/2} = z^c$, then prove that $\frac{1}{a}, \frac{1}{b}, \frac{1}{c}$ are in A.P.

Watch Video Solution

60. If a, b, c are three distinct real numbers in G.P. and $a + b + c = xb$, then prove that either x < -1 or x > 3

Watch Video Solution

61. If the sum of three numbers in G.P. is 38 and their product is 1728, find them.

Watch Video Solution

62. If the pth and q^{th} terms of a G.P. are q and p respectively, show that $(p+q)^{th}$ term is $\left(\frac{q^p}{p^q}\right)^{\frac{1}{p-q}}$.

Watch Video Solution

63. In a finite G.P. the product of the terms equidistant from the beginning and the end is always same and equal to the product of first and last term.

Watch Video Solution

64. The product of first three terms of a G.P. is 1000. If 6 added to its second term and 7 added to its third term, the terms become in A.P. Find the G.P.

Watch Video Solution

65. Find three numbers in G.P. whose sum is 52 and the sum of whose products pairs is 624.

A. 2, 12, 32

B. 2,12, 72

C. 4, 12, 36

D. None of these

Answer: C

Watch Video Solution

66. Three numbers are in G.P. whose sum is 70. If the extremes be each multiplied by 4 and the means by 5, they will be in A.P. Find the numbers.

Watch Video Solution

67. If the continued product of three numbers in G.P. is 216 and the sum of their products in pairs is 156, find the numbers.

Watch Video Solution

68. Find four numbers in G.P. whose sum is 85 and product is 4096.

Watch Video Solution

69. Find three numbers in G.P. whose sum is 13 and the sum of whose squares is 91.

Watch Video Solution

70. Find $4th$ term from the end of the G.P. $3, 6, 12, 24, , 3072.$

Watch Video Solution

71. Which term of the G.P. $2, \frac{1}{2}, \frac{1}{4}, is \frac{1}{128}$?

Watch Video Solution

72. Which term of the G.P. $5, 10, 20, 40, is 5120?$

Watch Video Solution

73. The fourth, seventh and the last term of a G.P. are $10, 80 and 2560$ respectively. Find the first term and the number in the G.P.

Watch Video Solution

74. If a, b, c are respectively the $p^{th}, q^{th} and r^{th}$ terms of a G.P. show that $(q-r)\log a + (r-p)\log b + (p-q)\log c = 0.$

Watch Video Solution

75. In a G.P. of positive terms if any terms is equal to the sum of next tow terms, find the common ratio of the G.P.

Watch Video Solution

76. The $(m+n)thand(m-n)th$ terms fa G.P. ae $pandq$ respectively. Show that the mth and nth terms are $\sqrt{pq}andp\left(\frac{q}{p}\right)^{m/2n}$ respectively.

Watch Video Solution

77. If the pth ,q^{th} and r^{th} terms of a GP are a, b and c, respectively. Prove that $a^{q-r}b^{r-p}c^{p-q}=1$.

Watch Video Solution

78. Find all sequences which are simultaneously A.P. and G.P.

Watch Video Solution

79. Let S be the sum, P be the product and R be the sum of the reciprocals of 3 terms of a G.P. then $P^2R^3:S^3$ is equal to

(a)$1:1$

(b) $(\text{common ratio})^n:1$

(c)$(\text{First term})^2(\text{common ratio})^2$

(d) None of these

Watch Video Solution

80. If the A.M. of two positive numbers $aandb(a>b)$ is twice their geometric mean. Prove that : $a:b=\left(2+\sqrt{3}\right):\left(2-\sqrt{3}\right)$.

Watch Video Solution

81. If one A.M., A and tow geometric means G_1andG_2 inserted between any two positive numbers, show that $\frac{G12}{G_2}+\frac{G22}{G_1}=2A$.

Watch Video Solution

82. If a, b, c are in G.P. and $a^{1/x} = b^{1/y} = c^{1/z}$, then xyz are in AP (b) GP (c) HP (d) none of these

Watch Video Solution

83. If A be one A.M. and p, q be two G.M. $'s$ between two numbers, then $2A$ is equal to (a) $\frac{p^3 + q^3}{pq}$ (b) $\frac{p^3 - q^3}{pq}$ (c) $\frac{p^2 + q^2}{2}$ (d) $\frac{pq}{2}$

Watch Video Solution

84. If p, q be two A.M. $'s$ and G be one G.M. between two numbers, then $G^2 =$ a)$(2p - q)(p - 2q)$ (b) $(2p - q)(2q - p)$ c)$(2p - q)(p + 2q)$ (d) none of these

Watch Video Solution

85. If x is positive, the sum to infinity of the series $\frac{1}{1+x}-\frac{1-x}{(1+x)^2}+\frac{(1-x)^2}{(1+x)^3}-\frac{(1-x)^3}{(1+x)^4}+is$ 1/2 (b) 3/4 (c) 1 (d) none of these

Watch Video Solution

86. If $(4^3)(4^6)(4^9)(4^{12})(4^{3x})=(0.0625)^{-54}$, the value of x is 7 (b) 8 (c) 9 (d) 10

Watch Video Solution

87. The sequence 4,12,36,108, is a G.P., because $\frac{12}{4}=\frac{36}{12}=\frac{108}{36}==3,$ which is constant.

Watch Video Solution

88. The sequence $\frac{1}{3}, -\frac{1}{2}, \frac{3}{4}, -\frac{9}{8}$ is a G.P. with first term $\frac{1}{3}$ and common ratio equal to $\left(-\frac{1}{2}\right) \div \left(\frac{1}{3} = -\frac{3}{2}\right)$.

Watch Video Solution

89. Show that the sequence given by $a_n = 3\left(2^n\right)$, for all $n \in N$, is a G.P. Also find its common ratio.

Watch Video Solution

90. Find the 9th term and the general term of the progressions: $\frac{1}{4}, -\frac{1}{2}, 1, -2$

Watch Video Solution

91. Find the 5th term of the progression $1, \frac{\left(\sqrt{2}-1\right)}{2\sqrt{3}}, \left(\frac{3-2\sqrt{2}}{12}\right), \left(\frac{5\sqrt{2}-7}{24\sqrt{3}}\right), ..$

Watch Video Solution

92. Which term of the G.P. $5, 10, 20, 40, is5120$` ?

Watch Video Solution

93. The first term of a G.P. is 1. The sum of the third and fifth terms is 90. Find the common ratio of the G.P.

Watch Video Solution

94. If the 4th and 9th terms of a G.P. be 54 and 13122 respectively, find the G.P.

Watch Video Solution

95. Find a G.P. for which sum of the first two terms is -4 and the fifth term is 4 times the third term.

Watch Video Solution

96. (ii)If the third term of G.P.is 4, then find the product of first five terms

Watch Video Solution

97. If the $pth,\ qth\ and\ rth$ terms of a G.P. are $a,\ b,\ c$ respectively, prove that: $a^{q-r}.\ b^{r-p}.\ c^{p-q} = 1$

Watch Video Solution

98. Find four numbers forming a geometric progression in which the third term is greater than the first terms by 9, and second term is greater than the 4th by 18.

Watch Video Solution

99. The number of bacteria in a certain culture doubles every hour. If there were 30 bacteria present in the culture originally, how many bacteria will be present at the end of 2nd hour, 4th hour and nth hour?

Watch Video Solution

100. What will Rs. 500 amounts to in 10 years after its deposit in a bank which pays annual interest are 10% compounded annually?

Watch Video Solution

101. A manufacturer reckons that the value of a machine, which costs him Rs. 15625, will depreciate each year by 20%. Find the estimated value at the end of 5 years.

Watch Video Solution

102. If the first and the nth terms of a G.P., are $aandb,$ respectively, and if P is hte product of the first n terms prove that $P^2 = (ab)^n.$

Watch Video Solution

103. Show that the products of the corresponding terms o the sequences $a,\ ar,\ ar^2, ;^{\cdot}\ ar^{n-1}\ and\ A,\ AR,\ AR^2,\ ,\ AR^{n-1}$ form a G.P. and find the common ratio.

Watch Video Solution

104. If $p^{th},\ q^{th},\ r^{th} and\ s^{th}$ terms of an A.P. are in G.P., then show that $(p-q),\ (q-r),\ (r-s)$ are also in G.P.

Watch Video Solution

105. Show that each of one of the following progression is a G.P. Also, find the common ratio in each case: $4, \ -2, \ 1, \ -1/2$

Watch Video Solution

106. Show that each of one of the following progression is a G.P. Also, find the common ratio in each case: $a, \ \frac{3a^2}{4}, \ \frac{9a^3}{16}, \ ,$

Watch Video Solution

107. Show that each of one of the following progression is a G.P. Also, find the common ratio in each case: $-2/3 - 6, \ -54.$

Watch Video Solution

108. Show that each of one of the following progression is a G.P. Also, find the common ratio in each case: $1/2, \ 1/3, \ 2/9, \ 4/27.$

Watch Video Solution

109. Show that the sequence defined by $a_n = \frac{2}{3^n}, \ n \in N$ is a G.P.

Watch Video Solution

110. Find: the ninth term of the G.P. 1,4,16,64,.....

Watch Video Solution

111. Find: the 10th term of the G.P. $-\frac{3}{4}, \frac{1}{2}, \ -\frac{1}{3}, \frac{2}{9}, \cdot$

Watch Video Solution

112. Find: the 8th term of the G.P. $0.\ 03, 0.06, 0.012,$

Watch Video Solution

113. Find: the 12th term of the G.P. $\frac{1}{a^3x^3}, \ ax, \ a^5x^5, \ \cdot$

Watch Video Solution

114. Find: n th term of the G.P. $\sqrt{3}, \frac{1}{\sqrt{3}}, \frac{1}{3\sqrt{3}},$

Watch Video Solution

115. Find: the 10th term of the G.P. $\sqrt{2}, \frac{1}{\sqrt{2}}, \frac{1}{2\sqrt{2}},$

Watch Video Solution

116. Find the 4th term from the end of the G.P. $\frac{2}{27}, \frac{2}{9}, \frac{2}{3}, , , , , , , , 162.$

Watch Video Solution

117. Which term of the progression 0.004,0.02,0.1,... is 12.5.?

Watch Video Solution

118. Which term of the G.P.: $\sqrt{2}, \frac{1}{\sqrt{2}}, \frac{1}{2\sqrt{2}}, \frac{1}{4\sqrt{2}}, is \frac{1}{512\sqrt{2}}?$

Watch Video Solution

119. Which term of the G.P.: $2, \ 2\sqrt{2}, \ 4, \ \dot{i}s \ 128?$

Watch Video Solution

120. Which term of the G.P.: $\sqrt{3}, 3, 3\sqrt{3}, is \ 729?$

Watch Video Solution

121. Which term of the G.P.: $\frac{1}{3}, \frac{1}{9}, \frac{1}{27} is \frac{1}{19683}?$

Watch Video Solution

122. Find the 4th term from the end of the G.P. $\frac{1}{2}, \frac{1}{6}, \frac{1}{18}, \frac{1}{54}, , \frac{1}{4374}$

Watch Video Solution

123. The fourth term of a G.P. is 27 and the 7th term is 729, find the G.P.

Watch Video Solution

124. The 7th term of a G.P. is 8 times the 4th term and the 5th term is 48. Find the G.P.

Watch Video Solution

125. If the G.Ps 5 , 10, 20, and 1280, 640, 320 have their nth terms equal, find the value of n.

Watch Video Solution

126. The 5th, 8th and 11th terms of a G.P. are p, q and s, respectively. Show that $q^2 = ps$.

Watch Video Solution

127. The 4th term of a G.P. is square of its second term and the first term is -3. Find its 7th term.

Watch Video Solution

128. In a GP the 3rd term is 24 and the 6th term is 192. Find the 10th term.

Watch Video Solution

129. If $a,\ b,\ c,\ d\ and\ p$ are different real numbers such that: $(a^2+b^2+c^2)p^2-2(ab+bc+cd)p+(b^2+c^2+d^2)\leq 0$, then show that $a,\ b,\ c$ and d are in G.P.

Watch Video Solution

Watch Video Solution

130. If $\frac{a+bx}{a-bx}=\frac{b+cx}{b-cx}=\frac{c+dx}{c-dx}(x\neq 0)$, then show that $a,\ b,\ c\ and\ d$ are in G.P.

Watch Video Solution

131. the sum of three numbers in G.P. is 56. If we subtract 1,7,21 from these numbers in that order then we obtain an A.P. the three numbers is

Watch Video Solution

132. Find three numbers in G.P. whose sum is 65 and whose product is 3375.

Watch Video Solution

133. If the sum of three numbers in G.P. is 38 and their product is 1728, find them.

Watch Video Solution

134. The sum of first three terms of a G.P. is 13/12 and their product is -1. Find the G.P.

Watch Video Solution

135. The product of the three numbers in G.P. is 125 and sum of their product taken in pairs is $\frac{175}{2}$. Find them.

Watch Video Solution

136. The sum of first three terms of a G.P. is $\frac{39}{10}$ and their product is 1. Find the common ratio and the terms.

Watch Video Solution

137. The sum of three numbers in G.P. is 14. If the first two terms are each increased by 1 and the third term decreased by 1, the resulting numbers are in A.P. find the numbers.

Watch Video Solution

138. Find three numbers in G.P. whose product is 729 and the sum of their products in pairs is 819.

Watch Video Solution

139. The sum of three numbers in G.P. is 21 and the sum of their squares is 189. Find the numbers.

Watch Video Solution

140. Find the sum of 7 terms of the G.P. 3,6,12...

Watch Video Solution

141. Find the sum of 7 terms of the sequence $\left(\frac{1}{5}+\frac{2}{5^2}+\frac{3}{5^3}\right), \left(\frac{1}{5^4}+\frac{2}{565}+\frac{3}{5^6}\right), \left(\frac{1}{5^7}+\frac{2}{5^8}+\frac{3}{5^9}\right), ,$

Watch Video Solution

142. Find the sum of the series $2+6+18+\ +4374$

Watch Video Solution

143. The sum of first three terms of a G.P is 16 and the sum of the next three terms is 128. Determine the first term, the common ratio and the sum to n terms of the G.P.

Watch Video Solution

144. Find a G.P. for which sum of the first two terms is -4 and the fifth term is 4 times the third term.

Watch Video Solution

145. The sum of some terms of a G.P. is 315 whose first term and the common ratio are 5 and 2, respectively. Find the last term and the number of terms.

Watch Video Solution

146. Find the sum of the products of the corresponding terms of the sequences $2, 4, 8, 16, 32\ and\ 128, 32, 8, 2, \frac{1}{2}$.

Watch Video Solution

147. if S is the sum , P the product and R the sum of reciprocals of n terms in $G.P.$ prove that $P^2R^n = S^n$

Watch Video Solution

148. A person writes a letter to four of his friends. He asks each one of them to copy the letter and mail to four different persons with instruction that they move the chain similarly. Assuming that the chain is not broken and that it costs 50 paise to mail one letter. Find the amount spend on the postage when 8th set of letter is mailed.

Watch Video Solution

149. If f is a function satisfying $f(x+y) = f(x) \times f(y)$ for all $x, y \in N$ such that $f(1) = 3$ and $\sum_{x=1}^{n} f(x) = 120,$ find the value of n .

Watch Video Solution

150. Find the natural number a for which $\sum_{k=1}^{n} f(a+k) = 16(2^n - 1)$, where the function f satisfies the relation $f(x+y) = f(x)f(y)$ for all natural number $x, yand, further, f(1) = 2.$

Watch Video Solution

151. Find the sum of the following geometric progression: 2,6,18... to 7 terms

Watch Video Solution

152. Find the sum of the following geometric progression: 1,3,9,27,... to 8 terms.

Watch Video Solution

153. Find the sum of the following geometric progression: $1, \ -1/2, \ 1/4, \ -1/8.$

Watch Video Solution

154. Find the sum of the following geometric progression: $(a^2 - b^2), \ (a - b), \ \left(\frac{a-b}{a+b}\right), \ \rightarrow \ n$ terms.

Watch Video Solution

155. Find the sum of the following geometric progression: $4, 2, 1, 1/2, \ldots.$. 10 terms.

Watch Video Solution

156. Find the sum of the following geometric series: 0. 15+0. 015+0. 0015+ to..... 8 t e r m s

Watch Video Solution

157. Find the sum of the following geometric series: $\sqrt{2} - \frac{1}{\sqrt{2}} + \frac{1}{2\sqrt{2}} - \rightarrow 8\, terms;$

Watch Video Solution

158. Find the sum of the following geometric series:2/9-1/3+1/2-3/4+ to 5 terms.

Watch Video Solution

159. Find the sum of n terms of series $(x+y) + (x^2 + xy + y^2) + (x^3 + x^2y + xy^2 + y^3) + \ldots\ldots\ldots\ldots\ldots\ldots$

Watch Video Solution

160. Find the sum of the series upto infinite terms $\frac{3}{4}-\frac{5}{4^2}+\frac{3}{4^3}-\frac{5}{4^4}+\ldots$

Watch Video Solution

161. Find the sum of the following geometric series: $\frac{a}{1+i}+\frac{a}{(1+i)^2}+\frac{a}{(1+i)^3}+\ldots+\frac{a}{(1+i)^n}.$

Watch Video Solution

162. Find the sum of the following geometric series: $1,\ -a,\ a^2,\ -a^3,\ \rightarrow\ n$ terms $(a \neq 1)$

Watch Video Solution

163. Find the sum of the following geometric series: $x^3, x^5, x^7,\ \rightarrow\ n$ terms

Watch Video Solution

164. Find the sum of the following geometric series: $\sqrt{7}, \sqrt{21}, 3\sqrt{7}, \quad \rightarrow \quad n$ terms.

Watch Video Solution

165. Evaluate the following: $\sum_{n=1}^{11} (2+3^n)$

Watch Video Solution

166. Evaluate the following: $\sum_{n=2}^{10} 4^n$

Watch Video Solution

167. Find the sum of the following series: $5+55+555+ \quad \rightarrow \quad n\, terms.$

Watch Video Solution

168. Find the sum of the following series : $0.7 + 0.77 + 0.777 + \rightarrow n$ terms

Watch Video Solution

169. Find the sum of the following series: $9 + 99 + 999 + \rightarrow n\,terms$

Watch Video Solution

170. Find the sum of the following series: $0.5 + 0.55 + 0.555 + \rightarrow n\,terms$

Watch Video Solution

171. Find the sum of the following series: $0.5 + 0.55 + 0.555 \rightarrow n\,terms$

Watch Video Solution

172. How many terms of the series 3,6,12,.. having sum 381?

Watch Video Solution

173. .Find the G.P., if the common ratio of G.P. is 3, nth term is 486 and sum of first n terms is 728.

Watch Video Solution

174. The ratio of the sum of first three terms is to that of first 6 terms of a G.P. is 125:152. Find the common ratio.

Watch Video Solution

175. The 4th and 7th terms of a G.P. are $\frac{1}{27} and \frac{1}{729}$ respectively. Find the sum of n terms of the G.P.

Watch Video Solution

176. Show that the ratio of the sum of first n terms of a G.P. to the sum of terms from $(n+1)^{th}$ to $(2n)^{th}$ term is $\frac{1}{r^n}$

Watch Video Solution

177. If $a\ and\ b$ are the roots of $x^2 - 3x + p = 0\ and\ c,\ d$ are the roots $x^2 - 12x + q = 0$ where a, b, c, d form a G.P. Prove that $(q+p):(q-p) = 17:15.$

Watch Video Solution

178. How many terms of the G.P. $3, 3/2, 3/4,$ be taken together to make $\frac{3069}{512}$?

Watch Video Solution

179. A person has 2 parents, 4 grandparents, 8 great grand parents, and so on. Find the number of his ancestors during the ten generations preceding his one.

A. 1023

B. 1024

C. 2046

D. None of the above

Answer: C

Watch Video Solution

180. A. G.P. consists of an even number of terms. If the sum of all the terms is 5 times the sum of the terms occupying the odd places. Find the common ratio of the G.P.

Watch Video Solution

181. Find the sum to infinity of GP $-\frac{5}{4}, \frac{5}{16}, -\frac{5}{64}.....$

Watch Video Solution

182. Prove that $6^{1/2} \times 6^{1/4} \times 6^{1/8}...\infty = 6.$

Watch Video Solution

183. If $b = a + a^2 + a^3 + \dot{\infty}$ prove that $a = \frac{b}{1+b.}$

Watch Video Solution

184. The first term of G.P. is 2 and the sum to infinity is 6. Find the common ratio.

Watch Video Solution

185. The sum of an infinite G.P. is 57 and the sum of their cubes is 9747, then the common ratio of the G.P. is

A. 1//2`

B. $2/3$

C. $1/6$

D. none of these

Answer: null

Watch Video Solution

186. Use geometric series to express $0.555... = 0.\bar{5}$ as a rational number

Watch Video Solution

187. The inventor of the chess board suggested a reward of one grain of wheat for the first square, 2 grains for the second, 4 grains for the third and so on, doubling the number of the grains for subsequent squares. How many grains would have to be given to inventor? (There are 64 square in the chess board).

Watch Video Solution

188. The sum of an infinite geometric series is 15 and the sum of the squares of these terms is 45. Find the series.

Watch Video Solution

189. Find the sum of the following series to infinity: $1-\frac{1}{3}+\frac{1}{3^2}-\frac{1}{3^3}+\frac{1}{3^4}+\infty$

Watch Video Solution

Watch Video Solution

190. Find the sum of the following series to infinity: $2/5+3/5^2+2/5^3+3/5^4+\infty$

Watch Video Solution

191. Find the sum of the following series to infinity: $\frac{1}{3}+\frac{1}{5^2}+\frac{1}{3^3}+\frac{1}{5^4}+\frac{1}{3^5}+\frac{1}{5^6}+\infty$

Watch Video Solution

192. Find the sum of the following series to infinity: $8+4\sqrt{2}+4+\infty$

Watch Video Solution

193. Find the sum of the following series to infinity: $10-9+8.1-7.29+\infty$

Watch Video Solution

194. Find the value of $9^{\frac{1}{3}}.\ 9^{\frac{1}{9}}.\ 9^{\frac{1}{27}}...up$ to ∞.

Watch Video Solution

195. Prove that: $2^{\frac{1}{4}}.4^{\frac{1}{8}},\ 8^{\frac{1}{16}}.\ 16^{\frac{1}{32}}.....\infty = 2.$

Watch Video Solution

196. The terms of an infinitely decreasing $G.\ P.$ in which all the terms are positive, the first term is 4 and the difference between the third and fifth term is $\frac{81}{32}$, then find the common ratio.

Watch Video Solution

197. Express the recurring decimal $0.125125125...$ as a rational number.

Watch Video Solution

198. Find the rational numbers having the following decimal expansion:

$0.\overline{231}$

Watch Video Solution

199. Find the rational numbers shaving the following decimal expansion:

$3.5\bar{2}$

Watch Video Solution

200. Find the rational numbers having the following decimal expansion:

0.231

Watch Video Solution

201. Find an infinite G.P. whose first term is 1 and each term is the sum of all the terms which follow it.

Watch Video Solution

202. Show that in an infinite G.P. with common ratio $r(|r| < 1)$, each term bears a constant ratio to the sum of all terms that follow it.

Watch Video Solution

203. Three numbers whose sum is 15 are in A.P. If they are added by 1,4 and 19 respectively, they are in GP. The numbers are

Watch Video Solution

204. If a, b, c, d are in G.P, then $(b-c)^2 + (c-a)^2 + (d-b)^2$ is equal to

A. $(a-d)^2$

B. $(ad)^2$

C. $(a+d)^2$

D. $(a/d)^2$

Answer: A

Watch Video Solution

205. If a, b, c, d are in G.P., show that: $(ab+bc+cd)^2 = (a^2+b^2+c^2)(b^2+c^2+d^2)$

Watch Video Solution

206. If a, b, c, d are in G.P. prove that $(a^n+b^n), (b^n+c^n), (c^n+d^n)$ are in G.P.

Watch Video Solution

207. If a, b, c are in $G.P.$ and $a^{\frac{1}{x}} = b^{\frac{1}{y}} = c^{\frac{1}{z}}$ prove that x, y, z are in $A.P.$

Watch Video Solution

208. If $a^2 + b^2$, $ab + bc$ and $b^2 + c^2$ are in G.P., then a, b, c are in

A. A.P.

B. G.P.

C. H.P.

D. None of these

Answer: B

Watch Video Solution

209. If a, b, c are in G.P. prove that $\log a, \log b, \log c$ are in A.P.

Watch Video Solution

Watch Video Solution

210. If $a,\ b,\ c$ are in G.P. prove that $\frac{1}{(\log)_a m}, \frac{1}{(\log)_b m}, \frac{1}{(\log)_c m}$ are in A.P.

Watch Video Solution

211. Find k such that $k+9, k-6$ and 4 from three consecutive terms of a G.P.

Watch Video Solution

212. Three numbers are in A.P. and their sum is 15. If $1, 3, 9$ be added to them respectively they form a G.P. Find the numbers.

Watch Video Solution

213. The sum of three numbers which are consecutive terms of an A.P. is 21. If the second number is reduced by 1 and the third is increased by 1 we obtain three consecutive terms of a G.P. Find the numbers.

Watch Video Solution

214. The sum of three numbers in G.P. is 56. If we subtract $1, 7, 21$ from these numbers in that order then we obtain an A.P. the three numbers is

Watch Video Solution

215. If $a,\ b\ c$ are in G.P., prove that the following are also in G.P.: a^2, b^2, c^2

Watch Video Solution

216. If a, b, c are in G.P., prove that the following are also in G.P.: a^3, b^3, c^3

Watch Video Solution

217. If a, b, c are in $G.P.$, prove that $a^2+b^2, ab+bc, b^2+c^2$ are also in $G.P$

Watch Video Solution

218. If $(a-b), (b-c), (c-a)$ are in G.P. then prove that $(a+b+c)^2 = 3(ab+bc+ca)$

Watch Video Solution

219. If the $4th$, $10th$ and $16th$ terms of a G.P. are $x, y,$ and z respectively. Prove that x, y, z are in G.P.

Watch Video Solution

220. If a, b, c are in $A.P$ and a, b, d are in $G.P$, prove that $a, a-b, d-c$ are in $G.P$.

Watch Video Solution

221. If the pth, qth, rth, and sth terms of an A.P. are in G.P., then $p-q, q-r, r-s$ are in

A. A.P.

B. G.P.

C. H.P.

D. None of these

Answer: null

Watch Video Solution

222. If $a,\ b,\ c$ are in A.P. $b,\ c,\ d$ are in G.P. and $\frac{1}{c}, \frac{1}{d}, \frac{1}{e}$ are in A.P. prove that $a,\ c,\ e$ are in G.P.?

Watch Video Solution

223. If a, b, c are in $A.P$ and a, b, d are in $G.P$, prove that $a, a-b, d-c$ are in $G.P$.

Watch Video Solution

224. If $p^{th},\ q^{th},\ and\ r^{th}$ terms of an A.P. and G.P. are both $a,\ b\ and\ c$ respectively show that $a^{b-c}b^{c-a}c^{a-b} = 1$.

Watch Video Solution

225. Find two numbers whose arithmetic mean is 34 and the geometric mean is 16.

Watch Video Solution

226. If A.M. and G.M. between two numbers is in the ratio $m:n$ then prove that the numbers are in the ratio $\left(m+\sqrt{m^2-n^2}\right):\left(m-\sqrt{m^2-n^2}\right)$

Watch Video Solution

227. a, b, c are positive real numbers forming a G.P. If $ax^2+2bx+c=0$ and $x^2+2ex+f=0$ have a common root, then prove that $\frac{d}{a}, \frac{e}{b}, \frac{f}{c}$ are in A.P.

Watch Video Solution

228. If a, b, c and d are distinct positive no in AP. then

A. (a) $ad<bc$

B. (b) $a+c=b+d$

C. (c) $a + d = 2(b + c)$

D. (D) $a + d = 3(b + c)$

Answer: (b) $a + c = b + d$

Watch Video Solution

229. Insert 6 geometric means between 27 and $\frac{1}{81}$

Watch Video Solution

230. Insert 5 geometric means between 16 and $\frac{1}{4}$

Watch Video Solution

231. Insert 5 geometric means between $\frac{32}{9}$ and $\frac{81}{2}$

Watch Video Solution

232. Find the geometric means of the following pairs of number: 2 and 8.

Watch Video Solution

233. Find the geometric means of the following pairs of number: a^3b and ab^3

Watch Video Solution

234. Find the geometric means of the following pairs of number: -8 and -2.

Watch Video Solution

235. If a is the G.M. of 2 and $\frac{1}{4}$, find a

Watch Video Solution

236. Find the two numbers whose A.M. is 25 and GM is 20.

Watch Video Solution

237. If A and G are respectively arithmetic and geometric mean between positive no. a and b ; then the quadratic equation having a,b as its roots is $x^2 - 2Ax + G^2 = 0$.

Watch Video Solution

238. The sum of two numbers is 6 times their geometric mean, show that numbers are in the ratio $\left(3 + 2\sqrt{2}\right) : \left(3 - 2\sqrt{2}\right)$.

Watch Video Solution

239. If A.M. and GM. of roots of a quadratic equation are 8 and 5, respectively, then obtain the quadratic equation.

Watch Video Solution

240. If AM and GM of two positive numbers a and b are 10 and 8 respectively, find the numbers.

Watch Video Solution

241. If the fifth term of a G.P. is 2, then write the product of its 9 terms.

Watch Video Solution

242. If $(p+q)^{th}$ and $(p-q)^{th}$ terms of a G.P. re m and n respectively, then write it p^{th} term.

Watch Video Solution

243. If $(\log)_x a$, $a^{x/2}$ and $(\log)_b x$ are in G.P., then write the value of x

(a)$\log a(\log_b a)$

(b) $\log a(\log_e a) - \log a(\log_e b)$

(c) $-\log a(\log_a b)$

(d) none of these

Watch Video Solution

244. If the sum of an infinite decreasing G.P. is 3 and the sum of the squares of its term is $\frac{9}{2}$, then write its first term and common difference.

Watch Video Solution

245. If p^{th}, q^{th} and r^{th} terms of G.P. are x, y, x respectively then write the value of $x^{q-r}y^{r-p}z^{p-q}$.

Watch Video Solution

246. If A_1 and A_2 are two A.M.s between a and b and G_1 and G_2 are two G.M between the same numbers then what is the value of $\frac{A_1 + A_2}{G_1 G_2}$

Watch Video Solution

247. If second, third and sixth terms of an A.P. are consecutive terms of a G.P. write the common ratio of the G.P.

Watch Video Solution

248. If A and G are respectively arithmetic and geometric mean between positive no. a and b ; then the quadratic equation having a,b as its roots is $x^2 - 2Ax + G^2 = 0$.

Watch Video Solution

249. If n geometric means are inserted between two quantities ; then the product of n geometric means is the nth power of the single geometric mean between two quantities.

Watch Video Solution

250. If $a = 1 + b + b^2 + b^3 + \ \to \infty$, then write b in terms of a given that $|b| < 1$.

Watch Video Solution

251. If in an infinite G.P., first term is equal to 10 times the sum of all successive terms then its common ratio is

a.$1/10$

b. $1/11$

c. $1/9$

d. $1/20$

Watch Video Solution

252. If the first term of a G.P. $a_1, a_2, a_3, \ldots$ is unity such that $4a_2 + 5a_3$ is least then the common ratio of G.P. is

a. $-2/5$

b. $-3/5$

c. $2/5$

d. none of these

Watch Video Solution

253. If a, b, c are in A.P. and x, y, z are in G.P., then show that $x^{b-c} \cdot y^{c-a} \cdot z^{a-b} = 1.$

Watch Video Solution

254. The first three of four given numbers are in G.P. and their last three are in A.P. with common difference 6. If first and fourth numbers are equal, then the first number is

a. 2

b. 4

c. 6

d. 8

Watch Video Solution

255. If S be the sum P the product and R be the sum of the reciprocals of n terms of a GP then p^2 is equal to

(a).S/R

(b). R/S

(c). $(R/S)^n$

(d). $(S/R)^n$

Watch Video Solution