doubtnut
India's Number 1 Education App

# MATHS

## BOOKS - X BOARDS

## CBSE BOARDS 2020

### Section A

**1.** For the following frequency distibution .

| Class | 0 – 5 | 5 – 10 | 10 – 15 | 15 – 20 | 20 – 25 |
|---|---|---|---|---|---|
| Frequency | 8 | 10 | 19 | 25 | 8 |

A. 15

B. 10

C. 20

D. 25

**Answer:**

Watch Video Solution

**2.** What is the probability of an impossible event?

A. 1

B. $\frac{1}{}$

C. wt difined

D. 0

**Answer:**

Watch Video Solution

**3.** If $(3, -6)$ is the mid-poiint of the line segment joing $(0, 0)$ and $(x, y)$, then the point $(x, y)$ is

A. $(-3, 6)$

B. $(6, 6)$

C. $(6, -12)$

D. $\left(\frac{3}{2}, -3\right)$

**Answer: C**

Watch Video Solution

**4.** The discriminant of the quadratic equation $4x^2 - 6x + 3 = 0$ is

A. 12

B. 84

C. $2\sqrt{3}$

D. $-12$

**Answer:**

Watch Video Solution

**5.**

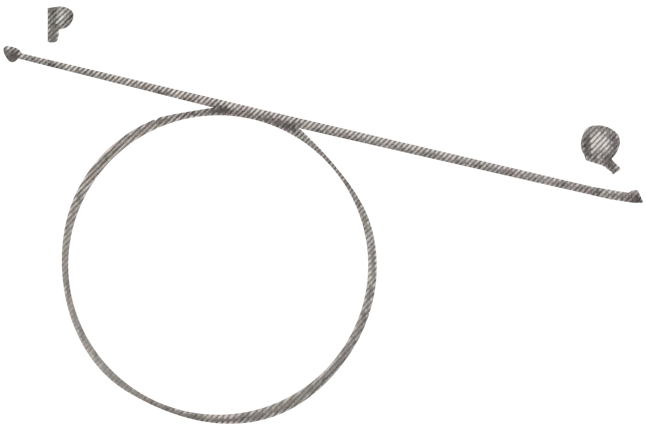

In the given circle if Figure-1, number of tangents parallel to tangents PQ is

Watch Video Solution

**6.** $8\cot^2 A - 8\cos ec^2 A$ is equal to

A. 8

B. $\frac{1}{8}$

C. $-8$

D. $-\frac{1}{8}$

**Answer: C**

Watch Video Solution

**7.** The point on x-axis which divides the line segment joining $(2, 3)$ and $(6, -9)$ in the ratio $1:3$ is

A. $(4, -3)$

B. $(6, 0)$

C. $(3, 0)$

D. $(0, 3)$

**Answer: C**

Watch Video Solution

**8.** If a pair of linear equations is consistent then the lines represented by then are

A. parallel

B. intersecting or coincident

C. always councident

D. always intersecting.

**Answer: B**

Watch Video Solution

**9.** The total surface area of a frustum-shaped glass nuber is $(r_1 > r_2)$

A. $\pi r_1 l + \pi r_2 l$

B. $\pi l(r_1 + r_2) + \pi r_2^2$

C. $\frac{1}{3}\pi h r_1^2 + r_2^2 + r_1 r_2$

D. $\sqrt{h^2 + (r_1 - r_2^2)}$

**Answer:**

Watch Video Solution

**10.** $120$ can be expressed as a product of its prime factors as

A. $5 \times 8 \times 3$

B. $15 \times 2^3$

C. $10 \times 10^2 \times 3$

D. $5 \times 2^3 \times 3$

**Answer:**

Watch Video Solution

**11.** Area of quadrilateral ABCD =Area of $\Delta ABC +$ area of _____

Watch Video Solution

**12.** if the radii of two spheres are in the ratio $2:3$, then the ratio of their respective volumes is ----------.

Watch Video Solution

**13.** If 2 is a zero of the polynomial $ax^2 - 2x$, then the value of $a$ is _____

Watch Video Solution

**14.** A line intersecting a sirrcle in two points is called a _____

Watch Video Solution

**15.** All squares are

A. congurent

B. similar

C. no similar and no congurent

D. none of these

**Answer: B**

Watch Video Solution

**16.** A dice is thrown once, If getting a six, is a success, then find the probability of a failure.

Watch Video Solution

**17.** Find the value of x so that $-6, x, 8$ are in AP

A. -2

B. -1

C. 2

D. 1

**Answer: D**

Watch Video Solution

**18.** Find the $11^{th}$ term of the A.P. $-27, \ -22, \ -17, \ -12, \ldots$

A. 24

B. 34

C. 23

D. 56

**Answer: C**

Watch Video Solution

**19.**

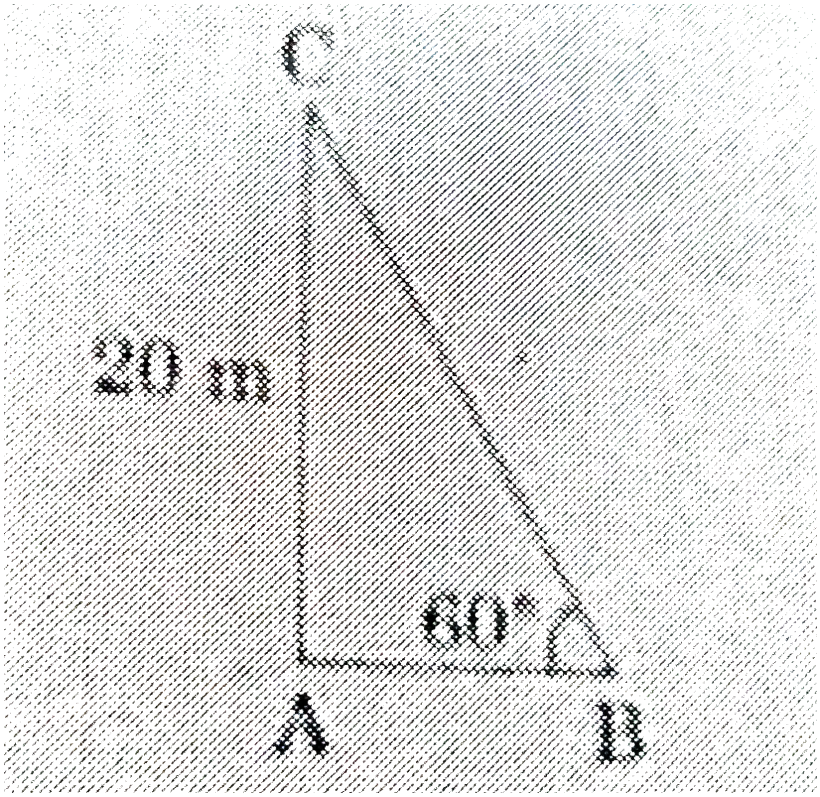

In the figure-2, the angle of elevation of the top of tower AC from a point B on the ground is $60^{\circ}$ . If the height of the tower is 20 m. find the

distance of the point from the foot of the tower.

Watch Video Solution

**20.** Evaluate :

$\tan 40^\circ \times \tan 50^\circ$

Watch Video Solution

**21.** If $\cos A = \sin 42^\circ$, then find the value of A.

Watch Video Solution

**22.** Find the height of a cone of radius 5 cm and slant height 13 cm.

Watch Video Solution

**23.** The value(s) of k for which the qudratic equation $2x^2 + kx + 2 = 0$ has equal roots, is

A. 4

B. $\pm 4$

C. $-4$

D. 0

**Answer:**

Watch Video Solution

**24.** Which of the followig is not an A.P?

A. $-1 \cdot 2, 0 \cdot 8, 2 \cdot 8, ..$

B. $3, 3+\sqrt{2}, 3+2\sqrt{2}, 3+3\sqrt{2}, ...$

C. $\frac{4}{3}, \frac{7}{3}, \frac{9}{3}, \frac{12}{3}, ...$

D. $\frac{-1}{5}, \frac{-2}{5}, \frac{-3}{5}, ...$

**Answer:**

Watch Video Solution

**25.** The radius of a sphere (in cm) whose volume is $12\pi\ cm^3$, is

(A) 3

(B) 3 $\sqrt{3}$

(C) $\frac{3^2}{3}$

(D) $\frac{3^1}{3}$

A. 3

B. $3\sqrt{3}$

C. $3^{2/3}$

D. $3^{1/3}$

**Answer:**

Watch Video Solution

**26.** The distance between the points (m,-n) and (-m,n) is

A. $\sqrt{m^2+n^2}$

B. $m+n$

C. $2\sqrt{m^2+n^2}$

D. $\sqrt{2m^2+2n^2}$

**Answer:**

Watch Video Solution

**27.**

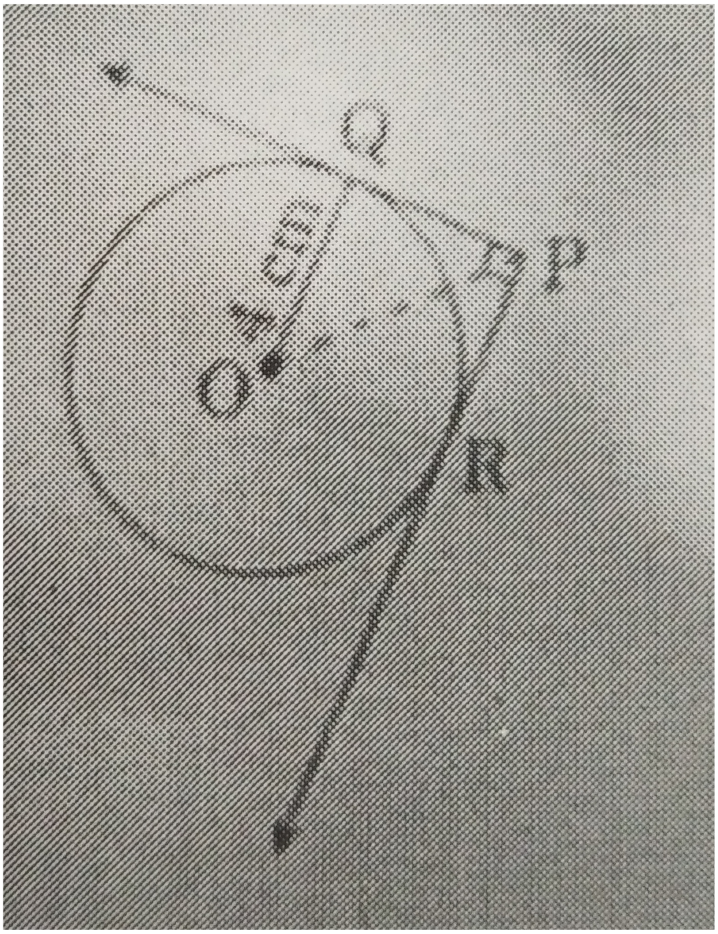

If Figure-1, from an external point P, two tangents PQ and PR are drawn to a circle of radius 4 cm with centre O. if $\angle QPR = 90^\circ$, then length of PQ is

A. $3$ cm

B. $4$ cm

C. $2$ cm

D. $2\sqrt{2}$ cm

**Answer:**

Watch Video Solution

**28.** On dividing a polynomial p(x) by $x^2$- 4, quotient and remainder are found to be x and 3 respectively. The polynomial p(x) is

A. $3x^2 + x - 12$

B. $x^3 - 4x + 3$

C. $x^2 + 3x - 4$

D. $x^3 - 4x - 3$

**Answer:**

Watch Video Solution

**29.** In figure-2, $DE \mid \mid BC$. If $\frac{AD}{DB} = \frac{3}{2}$ and $AE = 2.7$ cm then $EC$ is equal to

A. 2.0 cm

B. 1.8 cm

C. 4.0 cm

D. 2.7 cm

**Answer: B**

Watch Video Solution

**30.** The point on the axis which is equidistant from (-4,0) and (10,0) is ,

a) (7,0)

(b) (5,0)

c) (0,0)

d) (3,0)

A. (7,0)

B. (5,0)

C. (0,0)

D. (3,0)

**Answer:**

Watch Video Solution

**31.** The centre of a circle whose end points of a diameter are (-6,3) and (6,4)

a) (8,-1)

b) (4,7)

c) $(0,\frac{7}{2})$

d) $(4,\frac{7}{2})$

A. (8,-1)

B. (4,7)

C. $\left(0, \frac{7}{2}\right)$

D. $\left(4, \frac{7}{2}\right)$

**Answer:**

Watch Video Solution

**32.** the pair of linear equations

3x/2+5y/3 =7 and 9x + 10y =14 is

(a) consistent

(b) inconsistent

(c) consistent with one solution

(d) consistent with many solutions

A. consistent

B. inconsistent

C. consistent with one solution

D. consistent with many solutions

**Answer:**

Watch Video Solution

**33.**

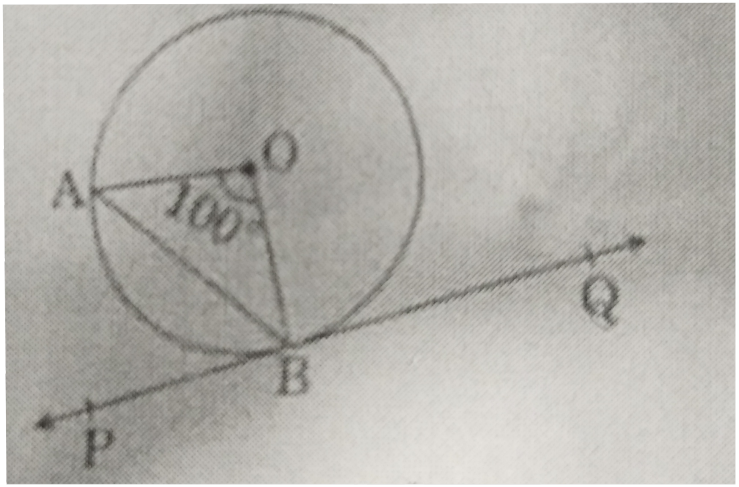

In figure-3, PQ is tangent to the circle with centre at O, at the point B.

if $\angle AOB = 100^\circ$, then $\angle ABP$ is equal to

A. $50^\circ$

B. $40^\circ$

C. $60^\circ$

D. $80^\circ$

**Answer:**

Watch Video Solution

**34.** Simplest form of (1+ $\tan^2$A)/(1+`cot^2'A) IS

Watch Video Solution

**35.** If the probability of an event E happening is 0.023, then $P(\overline{E})$=_____

Watch Video Solution

**36.** All concentric circles are..... to each other.

Watch Video Solution

**37.** The probability of an event that is sure to happen, is____

Watch Video Solution

**38.** AOBC is a rectangle whose three vertices are A(0,-3), O(0,0) and B (4,0). The length of its diagonal is__

Watch Video Solution

**39.** Write the value of $\sin^2 30^\circ + \cos^2 60^\circ$.

Watch Video Solution

**40.** Find a quadratic polynomial, the sum and product of whose zeroes are $-3$ and $2$, respectively.

Watch Video Solution

**41.** Can $(x^2 - 1)$ be a remainder while dividing $x^4 - 3x^2 + 5x - 9by$x^2 + 3`justify your amswer with reasons.

Watch Video Solution

**42.** Find the sum of the first 100 natural numbers.

Watch Video Solution

**43.** The LCM of two numbers is $182$ and their HCF is $13$. If one of the numbers is $26$, find the other.

Watch Video Solution

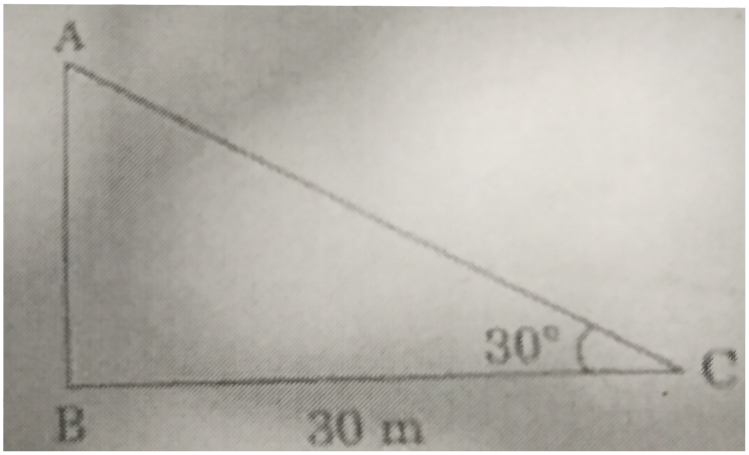


**44.**

If figure, the angle of elevation of the top of a tower from a point C on the ground which is 30 m away from the foot of the tower, is $30^\circ$. Find th height of the tower.

Watch Video Solution

## Section B

**1.**

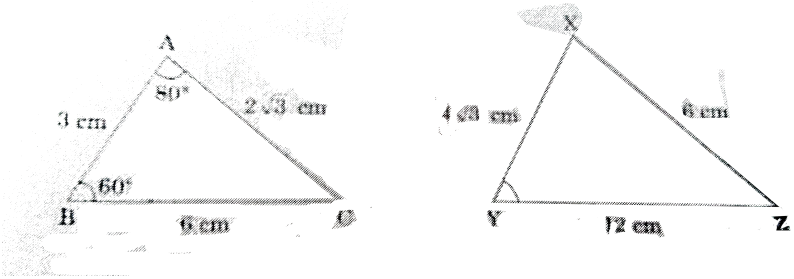

In Figure $3, \Delta ABC$ and $\Delta XYZ$ are show. If $AB = 3cm, BC = 6cm, AC = 2\sqrt{3}cm, \angle A = 80^\circ, \angle B = 60^\circ, XY = 4\sqrt{3}$

then find the value of $\angle Y$.

Watch Video Solution

**2.** Find the mean for the following distribution :

| Classes : | 5 – 15 | 15 – 25 | 25 – 35 | 35 – 45 |
|---|---|---|---|---|
| Frequency : | 2 | 4 | 3 | 1 |

Watch Video Solution

**3.** The following distribution shows the transport expenditure of 100 empolyess :

| Expenditure in ₹ : | 200 – 400 | 400 – 600 | 600 – 800 | 800 – 1000 | 1000 – 1200 |
|---|---|---|---|---|---|
| Number of employees : | 21 | 25 | 19 | 23 | 12 |

Watch Video Solution

**4.** Solve for $x: 2x^2 + 5\sqrt{5}x - 15 = 0$

Watch Video Solution

**5.** Check whether $6^n$ can end with the digit $0$ (zero) for any natural number $n$ .

Watch Video Solution

**6.** If $5\tan\theta = 4$ , show that $\frac{5\sin\theta - 3\cos\theta}{5\sin\theta + 3\cos\theta} = \frac{1}{7}$

Watch Video Solution

**7.** 14 defective bulbs are accidentally mixed with 98 good ones. It is not possible to just look at the bulb and tell whether it is defective or not.

One bulb is taken out at random from this lot. Determine the probability that the bulb taken out is a good one.

Watch Video Solution

**8.** if $\tan(A+B)=\sqrt{3}$ and $\tan(A-B)=\frac{1}{\sqrt{3}}$ , $0(<)A+B(\leq)90^{\circ}, A(>)B$ , then find the values of A and B.

Watch Video Solution

**9.** If a letter is chosen at random from the English alphabet, find the probability that the letter chosen is (i) a vowel, and (ii) a cansonant.

Watch Video Solution

**10.** Solve for x :

$\sqrt{3}x^2+14x-5\sqrt{3}=0$

Watch Video Solution

**11.** Find the mean for the following distribution :

| Classes : | 5 – 15 | 15 – 25 | 25 – 35 | 35 – 45 |
|---|---|---|---|---|
| Frequency : | 2 | 4 | 3 | 1 |

Watch Video Solution

**12.** The following distribution shows the transport expenditure of 100 exployees :

| Expenditure (in ₹) : | 200 – 400 | 400 – 600 | 600 – 800 | 800 – 1000 | 1000 – 1200 |
|---|---|---|---|---|---|
| Number of employees : | 21 | 25 | 19 | 23 | 12 |

Find the mode of the distribution.

Watch Video Solution

**13.** Check whether $6^n$ can end with the digit 0 for any natural number $n$ .

Watch Video Solution

**14.** Find the LCM of $150$ and $200$.

Watch Video Solution

**15.**

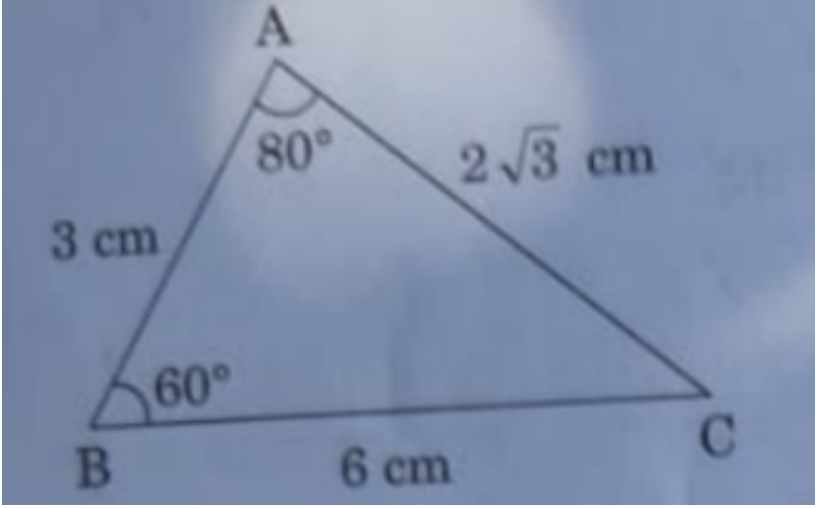

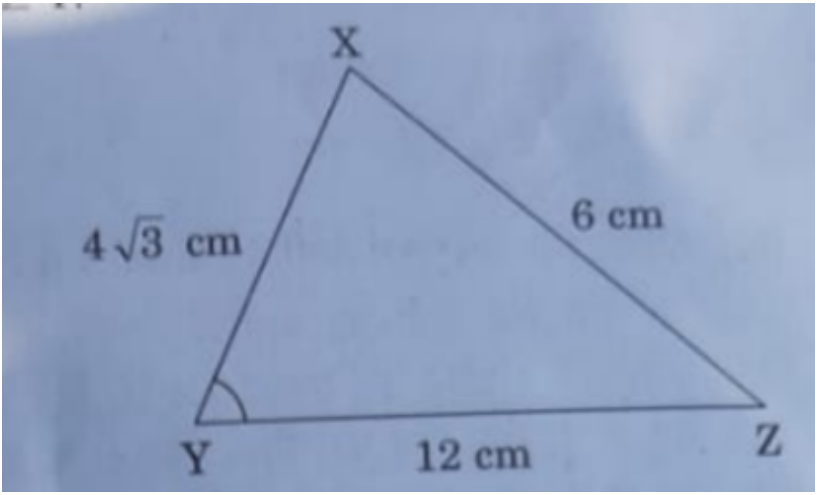

In figure - 3, $\triangle ABC$ and $\triangle XYZ$ are shown. if AB = 3 CM, BC = 6 cm, AC = $2\sqrt{3}$ cm , $\angle A$ = $80^\circ$, $\angle B$ = $60^\circ$ , XY = $4\sqrt{3}$ cm , YZ = 12 CM and XZ= 6 cm, then find the value of $\angle Y$

Watch Video Solution

**16.** A cone and a cylinder have the same radii but the height of the cone is 3 times that of the cylinder. Find the ratio of their volumes.

Watch Video Solution

Watch Video Solution

**17.**

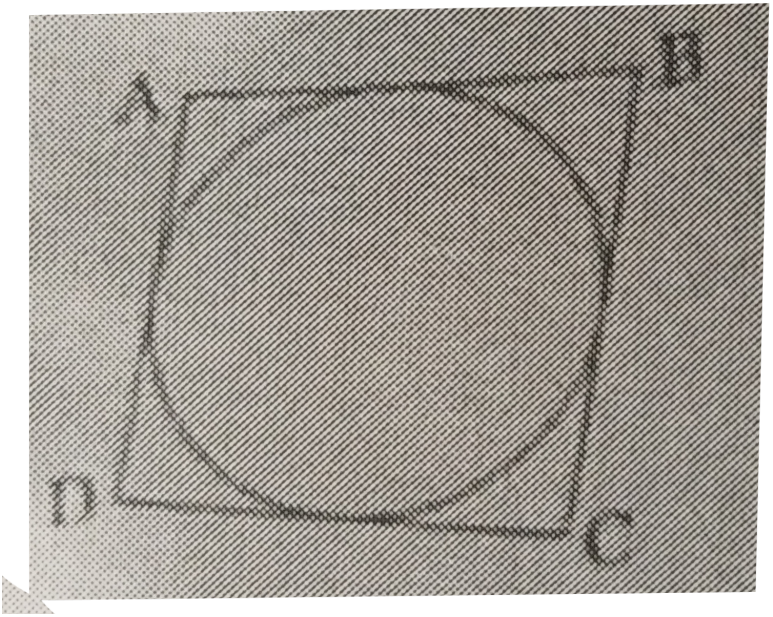

In Figure, a quadrilateral ABCD is drawn to circumscribe a circle .

Prove that

$$AB + CD = BC + AD$$

Watch Video Solution

**18.**

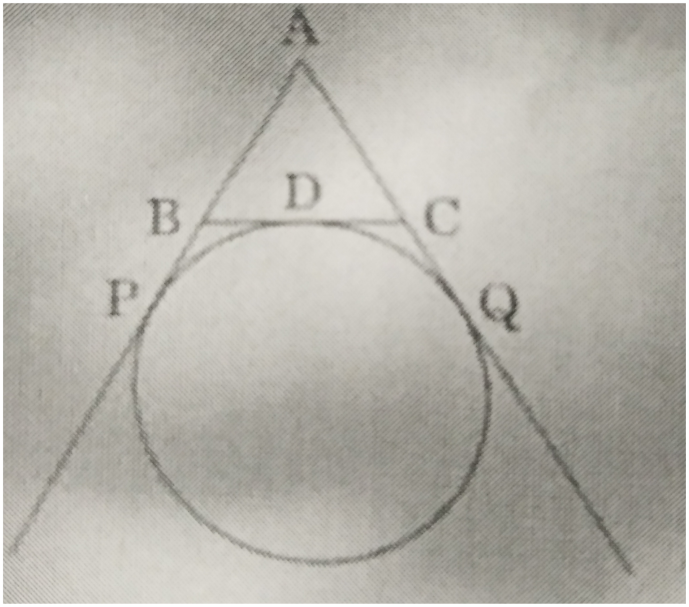

In Figure , find the perimeter of $\Delta ABC$. If AP = 12 cm.

Watch Video Solution

**19.** Find the mode of the following distribution :

| Marks : | 0 – 10 | 10 – 20 | 20 – 30 | 30 – 40 | 40 – 50 | 50 – 60 |
|---|---|---|---|---|---|---|
| Number of Students : | 4 | 6 | 7 | 12 | 5 | 6 |

Watch Video Solution

**20.**

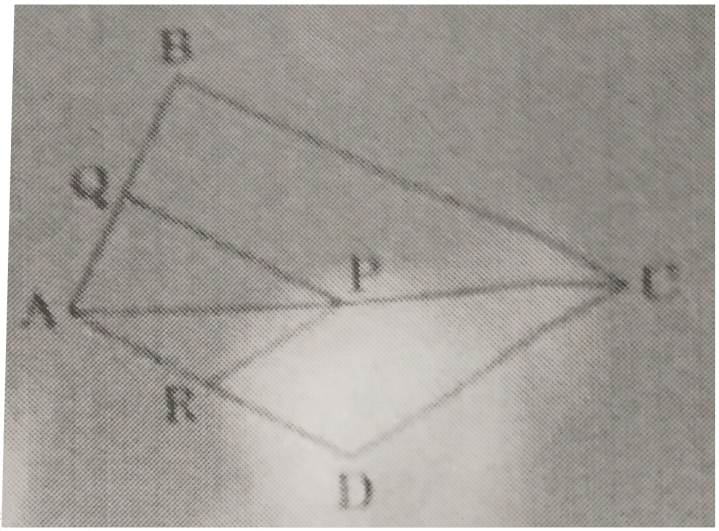

In Figure , If PQ || BC and PR || CD, prove that $\frac{QB}{AQ} = \frac{DR}{AR}$.

Watch Video Solution

**21.** Show that 5+2$\sqrt{7}$ is an irrational number, where $\sqrt{7}$ is given to be an irrational number.

Watch Video Solution

**22.** Check whether $12^n$ can end with the digit 0 for any natural number n.

Watch Video Solution

Watch video solution

## Section C

**1.**

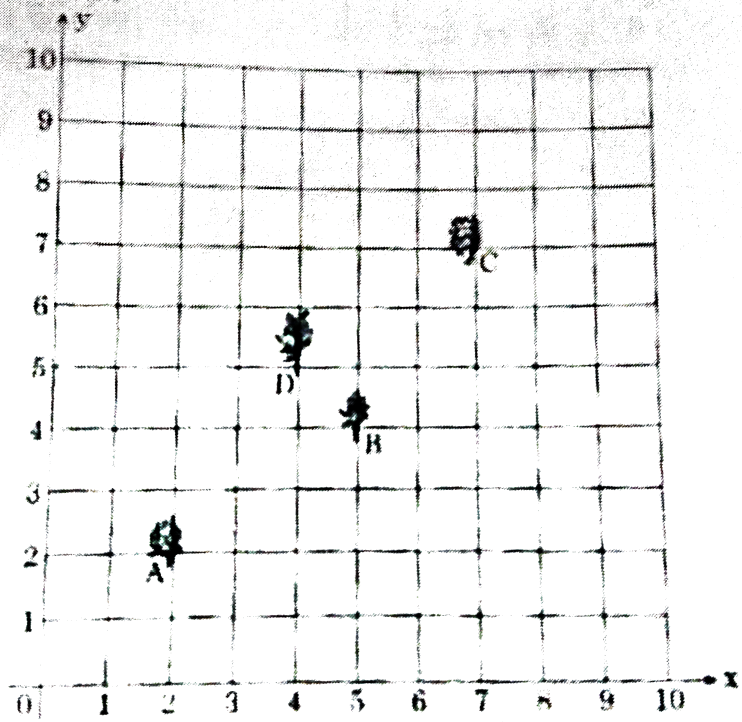

krishna has an apple orchard which has a $10m \times 10m$ sized kitchen garden attached to it . She divides it into a $10 \times 10$ grid and puts soil and manure into it She growns a lemon plants at . A a coriander plants at B , an onion plants at C and a tamato plants at D. Her bushand Ram prasied her kitchen graden and points out that on joining A, B, C, and D they may form a paralleleogram Look at the below. figure carefully and answer the following question.

(i) Write the coordinates of the points A,B, C and D using the $10 \times 10$ grid as coordinate axes.

(ii) Find whether ABCD is a paralleogram or not .

Watch Video Solution

**2.** Prove that $\sqrt{3}$ is an irrational number.

Watch Video Solution

**3.** Prove that :

$$\frac{\tan\theta}{1-\cot\theta}+\frac{\cot\theta}{1-\tan\theta}=1+\cos\theta\cos ec\theta$$

Watch Video Solution

**4.** दो सकेंद्रीय वृत्तों की त्रिज्याएँ 5 cm तथा 3 cm दूरी पर है, बड़े वृत्त की उस जीवा की लंबाई ज्ञात कीजिए जो छोटे वृत्त को स्पर्श करती हो ।

Watch Video Solution

**5.** The difference between two numbers is 26 and the larger number exceeds thrice of the smaller number by 4. Find the numbers.

A. 38,12

B. 40,14

C. 37,11

D. none of these

**Answer: C**

Watch Video Solution

**6.** Solve for $x$ and $y$:

$$\frac{2}{x}+\frac{3}{y}=13, \frac{5}{x}-\frac{4}{y}=-2(x \neq 0 \text{ and } y \neq 0)$$

A. $(2, 3)$

B. $\left(\frac{1}{2}, \frac{1}{3}\right)$

C. $(4, 6)$

D. $\left(\frac{1}{4}, \frac{1}{6}\right)$

**Answer: B**

Watch Video Solution

**7.**

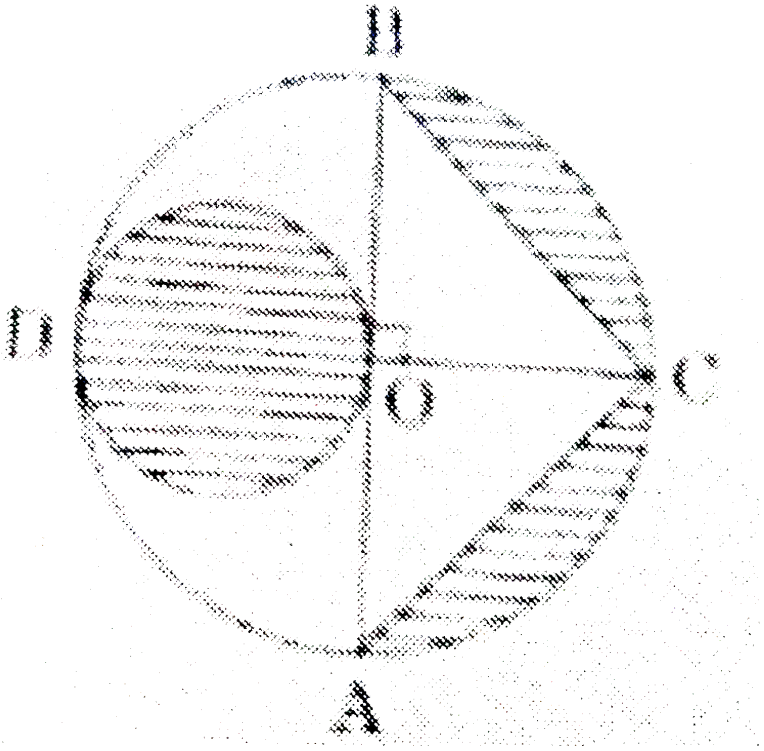

In Figure -4 AB, and CD are two diameters of a circle with centre O perpendiclualr to each other and OD is the diameter of the circle . If OA =

7 cm , then find the carea of the shaded region .

Watch Video Solution

**8.**

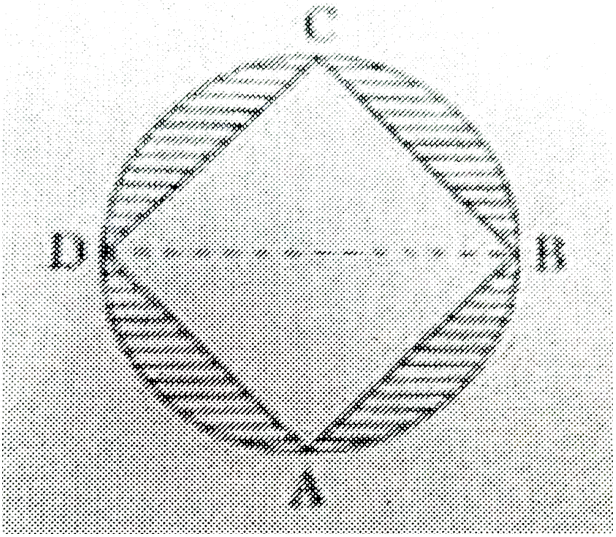

In Figure $ABCD$ is a square with side $7$ cm. A circle is drawn circumscribing the square . Find the area of the shaded region .

Watch Video Solution

**9.** Construct a trinagle with its side 4 cm 5 cm and 6 cm . Then construct a triangle similar to it whose sides are $\frac{2}{3}$ of the correspoding sides of the first trinagle .

Watch Video Solution

**10.** Draw a circle of radius 2.5cm. Take a point P at a distance of 8 cm from its centre. Construct a pair of tangents from the point P to the circle.

Watch Video Solution

**11.** If the sum of first 7 terms of an AP is 49 and that of 17 terms is 289, find the sum of first n terms.

A. $n^2$

B. $n^3$

C. $n^2 + 1$

D. $n^3 - 1$

**Answer: A**

Watch Video Solution

**12.** Construct a triangle of sides 4 cm, 5 cm and 6 cm and then a triangle similar to it where sides are $\frac{2}{3}$of the corresponding sides of the first triangle.

Watch Video Solution

**13.** Draw a circle of radius 2.5cm. Take a point P at a distance of 8 cm from its centre. Construct a pair of tangents from the point P to the circle.

Watch Video Solution

**14.** If the $n^{\text{th}}$ terms of two A.P.s 23, 25, 27, ..... And 5, 8, 11, 14, ....are equal, then find the value of n.

Watch Video Solution

**15.**

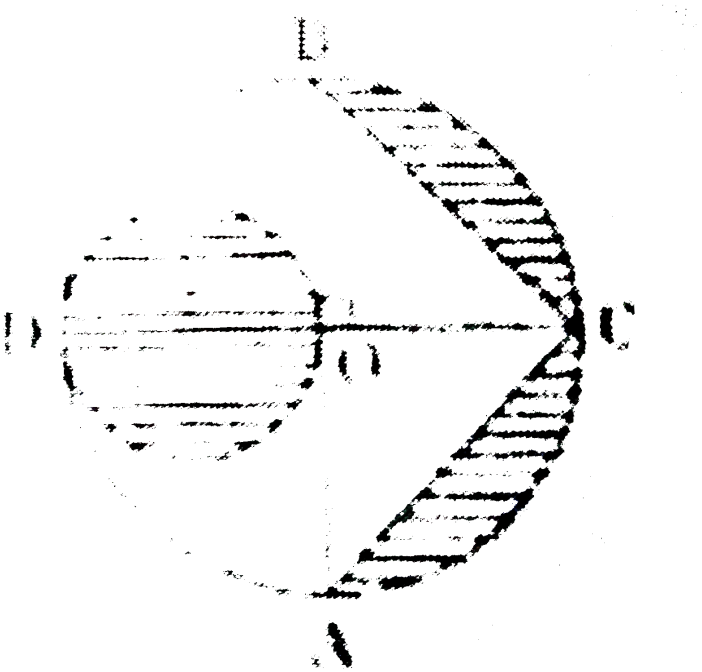

If Figure - 4, AB and CD are two diameter of a circle (with centre O) perpendicular to each other and OD is the diameter of the smaller circle.

IF OA = 7 cm, then find the area of the shaded region.

Watch Video Solution

**16.**

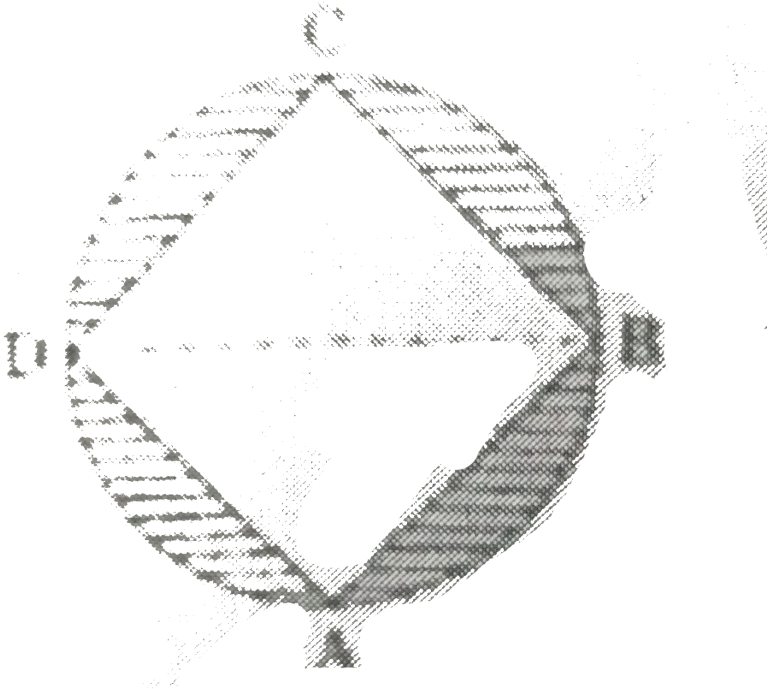

In Figure - 5, ABCD is a square with side 7 cm A circle is drawn circumscribing the square. Find the area of the shaded region.

Watch Video Solution

**17.** Prove that opposite sides of a quadrilateral circumscribing a circle subtend supplementary angles at the centre of the circle.

Watch Video Solution

**18.**

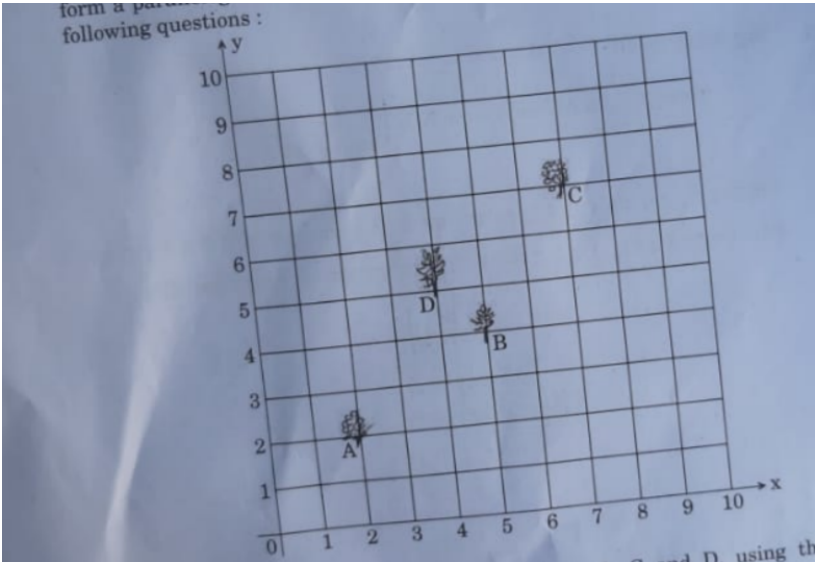

Krishna has an apple orchard which has a $10m \times 10m$ sized kitchen garden attached to it. she divides it into a $10 \times 10$ grid and puts soil and manure into it. she grows a lemon plant at A, a coriander plant at B, an onion plant at C and a tomato plant at D. Her husband Ram praised her kitchen garden and points out that on joining A,B,C and D they may form a parallelogram. look at the below figure carefully and answer the following questions: (i) write the coordinates of the points A,B,C and D using the $10 \times 10$ grid as coordinate axes. (ii) find whether ABCD is a parallelogram or not.

Watch Video Solution

**19.** निम्नलिखित सर्वसमिकाओ को सिद्ध कीजिए:

$$\frac{\cos A}{1+\sin A}+\frac{1+\sin A}{\cos A}=2\sec A.$$

Watch Video Solution

**20.** Prove that $\sqrt{3}$ is an irrational number.

Watch Video Solution

**21.** The difference between two numbers is 26 and the larger number exceeds thrice of the smaller number by 4. Find the numbers.

Watch Video Solution

**22.** Solve for $x$ and $y$:

$$\frac{2}{x}+\frac{3}{y}=13, \frac{5}{x}-\frac{4}{y}=-2(x\neq 0 \text{ and } y\neq 0)$$

Watch Video Solution

**23.** if A, B and C are interior angles of a $\triangle$ ABC, then show that $\cos\left(\frac{B+C}{2}\right) = \sin\left(\frac{A}{2}\right)$

Watch Video Solution

**24.** Prove that :

$$\left(\sin^4\theta - \cos^4\theta + 1\right)\operatorname{cosec}^2\theta = 2$$

Watch Video Solution

**25.** Find the sum :

$$(-5) + (-8) + (-11) + \ldots. + (-230)$$

Watch Video Solution

**26.** Construct a $\Delta ABC$ with sides BC = 6 cm, AB = 5 cm and $\angle ABC = 60^\circ$. Then construct a triangle whose sides are $\frac{3}{4}$ of the corresponding sides of $\Delta ABC$.

Watch Video Solution

**27.** Draw a circle of radius 3.5 cm. Take a point P outside the circle at a distance of 7 cm from the centre of the circle and construct a pair of tangents to the circle from the point.

Watch Video Solution

**28.**

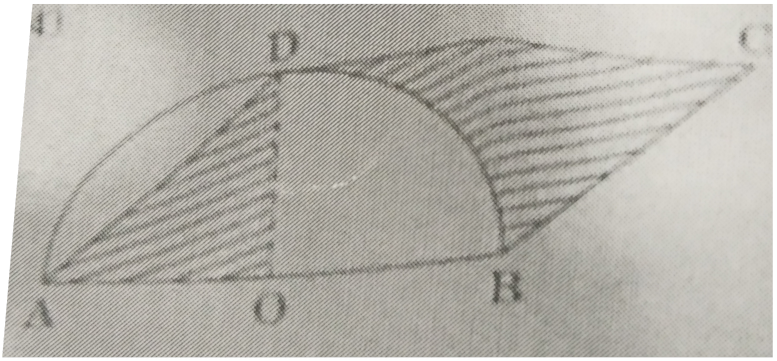

In Figure , ABCD is a prallelogram. A semicircle with centre O and the diameter AB has been drawn and it passes through D. If AB = 12 cm and

OD $\perp$ AB. Then find the area of the shaded region. (Use $\pi = 3.14$)

Watch Video Solution

**29.**

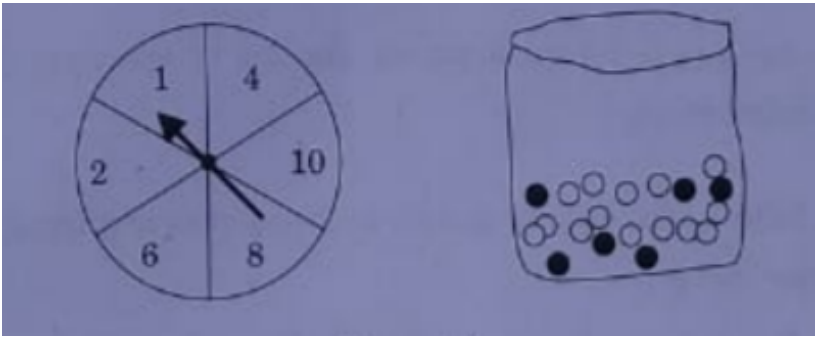

Read the following passage and answer the questions given at the end :

DIWALI FAIR

A game in a booth at Diwali Fair involves using a spinner first. Then, If spinner stops on an Even Number, the player is allowed to pick a marble from the bag. The spinner and Marbles are represented in Figure. Prizes are given when a black marble is picked. Shweta played the game once.

(i) what is the probability that she will be allowed to pick a marble from the bag.

(ii) Suppose she is allowed to pick a marble from the bag. what is the probability of getting a prize, when it is given bag contains 20 balls out of which 6 are black.

Watch Video Solution

**30.** A fraction becomes $\frac{1}{3}$ when 1 is subtracted from the numerator and it becomes $\frac{1}{4}$ when 8 is added to its denominator. Find the fraction.

Watch Video Solution

**31.** The present age of a woman is 3 years more than three times the age of her daughter. Three years hence, the womans age will be 10 years, more than twice the age of her daughter. Find their present ages.

Watch Video Solution

**32.** Find the ratio in which the y-axis divides the line segment joining the points (6, -4) and (-2, -7). Also find the point of intersection.

Watch Video Solution

**33.** Show that the points A(7, 10), B(-2, 5) and C(3, -4) are the vertices of an isosceles right-angled triangle.

Watch Video Solution

**34.** Use Euclid's division lemma to show that the square of any positive integer is either of the form $3m$ or $3m + 1$for some integer $m$.

Watch Video Solution

## Section D

**1.** Two water taps together can fill a tank in $9\frac{3}{8}$hours. The tap of larger diameter takes 10 hours less than the smaller one to fill the tank separately. Find the time in which each tap can separately fill the tank.

Watch Video Solution

**2.** A rectangular park is to be designed whose breadth is 3 m less than its length. Its area is to be 4 square metres more than the area of a park that has already been made in the shape of an isosceles triangle with its base as the breadth of the

Watch Video Solution

**3.** Find the curved surface area of frustum of a cone of height 12 cm and radii of circular ends are 9 cm and 4 cm.

Watch Video Solution

**4.** Draw a less than ogive for the following frequency distribution.

Watch Video Solution

**5.** `If a line is drawn to one side of a triangle to intersect the other two sides in distinct points, prove that the other two sides are divided in the same ratio.

Watch Video Solution

**6.**

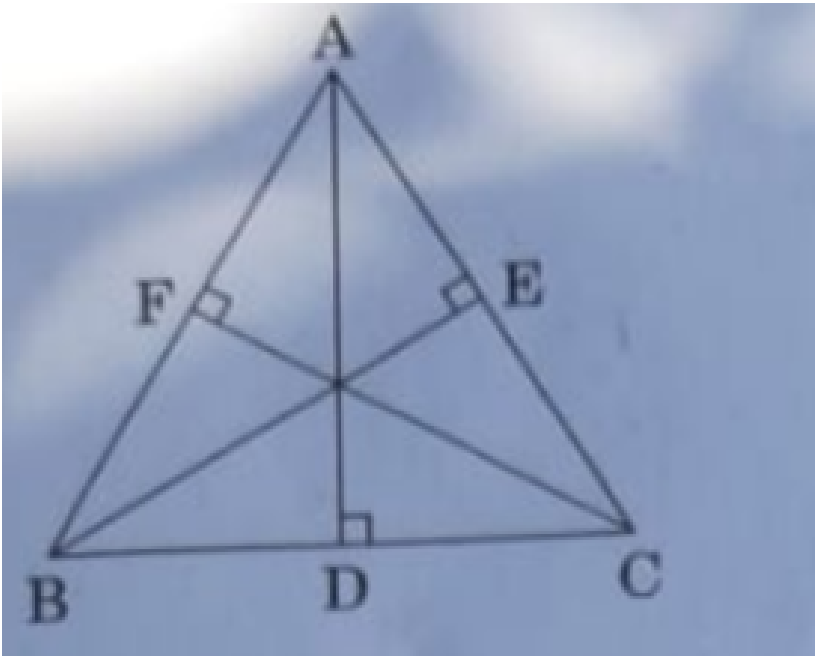

In Figure -6 , in an equilateral triangle ABC, AD is perpendicular to BC , BE is perpendicular to AC and CF is perpendicular to AB . Prove that

$4(AD^2 + BE^2 + CF^2) = 9AB^2$

Watch Video Solution

**7.** Find other zeroes of the polynomial $p(x) = 3x^4 - 4x^3 - 10x^2 + 8x + 8$, if two its zeros are $\sqrt{2}$ and $-\sqrt{2}$.

Watch Video Solution

**8.** Divide the polynomial $g(x) = x^3 - 3x^2 + x + 2$ by the polynomial $x^2 - 2x + 1$ and verify the division algorithm.

Watch Video Solution

**9.** A TV-tower stands vertically on a bank of a canal. From a point on the other bank directly opposite the tower, the angle of elevation of the top of the tower is $60^\circ$. From another point 20 m away from this point on the line joining this point to the foot of the tower, the angle of elevation of the top of tower is $30^\circ$ (see fig.) . FInd the height of the tower and the width of the canal.

Watch Video Solution

**10.** दो पानी के नल एक साथ एक हौज को $9\frac{3}{8}$ घंटो में भर सकते है । बड़े व्यास वाला नल हौज को भरने में , कम व्यास वाले नल से 10 घंटे कम समय लेता है । प्रत्येक द्वारा अलग से हौज को भरने के समय ज्ञात कीजिए ।

Watch Video Solution

Watch Video Solution

**11.** A rectangular park is to be designed whose breadth is 3 m less than its length. Its area is to be 4 square metres more than the area of a park that has already been made in the shape of an isosceles triangle with its base as the breadth of the

Watch Video Solution

**12.** A cylindrical bucket, 32 cm high and with radius of base 18 cm, is filled with sand. This bucket is emptied out on the ground and a conical heap of sand is formed. If the height of the conical heap is 24 cm, find the radius and slant height of the heap.

Watch Video Solution

**13.** From a point of a bridge across a riuver, the angles of depression of the banks on opposite sides of the river are $30^\circ$ and $45^\circ$, respectively. IF

the bridge is at a height of 10 m from the banks, then find the width of the river. (Use $\sqrt{3} = 1.73$)

Watch Video Solution

**14.** `If a line is drawn to one side of a triangle to intersect the other two sides in distinct points, prove that the other two sides are divided in the same ratio.

Watch Video Solution

**15.**

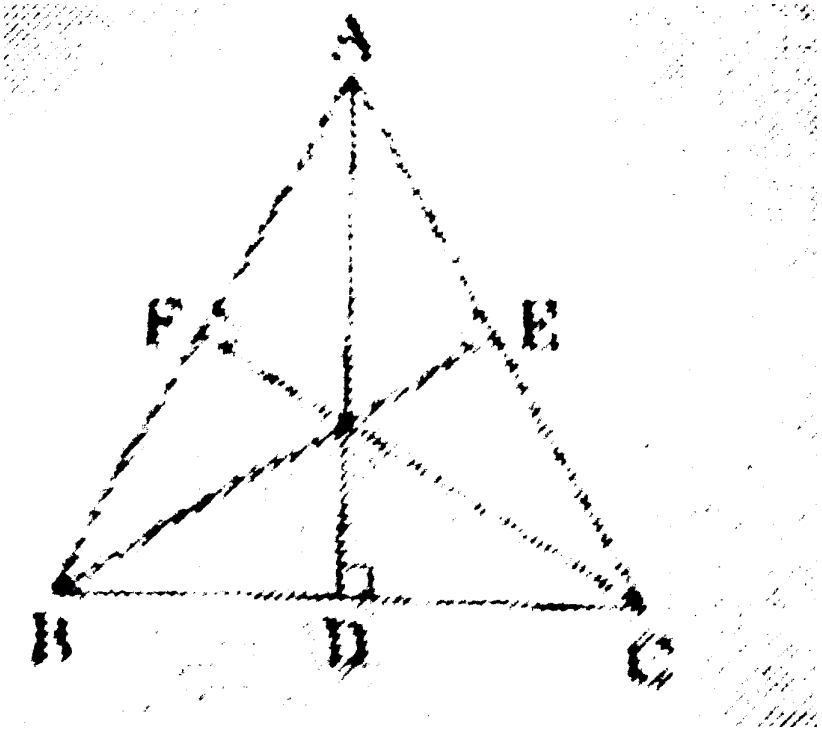

In figure - 6 in an equilateral triangle ABC, $AD \perp BC, BE \perp AC$ and $CF \perp AB$. Prove that

$4(AD^2 + BE^2 + CF^2) = 9AB^2$

Watch Video Solution

**16.** Find other zeros of the polynomial

$p(x) = 3x^4 - 4x^3 - 10x^2 + 8x + 8$

if two of its zeroses are $\sqrt{2}$ and $-\sqrt{2}$

Watch Video Solution

**17.** Divide the polynomial $g(x) = x^3 - 3x^2 + x + 2$ by the polynomial $x^2 - 2x + 1$ and verify the division algorithm.

Watch Video Solution

**18.** Sum of the areas of two squares is $544m^2$. If the difference of their perimeters is 32 m. find the sides of two squares.

Watch Video Solution

**19.** A motor boat whose speed is 18 km/h m still water takes 1 hour more to go 24 km upstream than to return downstream to the same spot. Find the speed of the stream.

Watch Video Solution

**20.** The distribution given below shows the number of wickets taken by bowlers in one-day cricket matches . Find the mean and the median of the

number of wickets taken

| Number of wickets : | 20 – 60 | 60 – 100 | 100 – 140 | 140 – 180 | 180 – 220 | 220 – 260 |
|---|---|---|---|---|---|---|
| Number of bowlers : | 7 | 5 | 16 | 12 | 2 | 3 |

Watch Video Solution

**21.** A statue $1.46m$ tall, stands on the top of the a padestal. From a point on the ground the angle of the elevation of the top of the statue is $60^\circ$ and from the same point, the angleo elevation of the top of the pedestal is $45^\circ$. Find so the height of the pedestal. [Use $\sqrt{3} = 1.73$.]

Watch Video Solution

**22.** Obtain other zeroes of the polynomial $p(x) = 2x^4 - x^3 - 11x^2 + 5x + 5$ if two of its zeroes are $\sqrt{5}$ and $-\sqrt{5}$.

Watch Video Solution

**23.** What minimum must be added to $2x^3 - 3x^2 + 6x + 7$ so that the resulting polynomial will be divisible by $x^2 - 4x + 8$?

Watch Video Solution

**24.** In a cylindrical vessel of radius 10 cm, containing some water, 9000 small spherical balls are dropped which are completely immersed in water which raises the water level. If wach spherical ball is radius 0.5 cm , then find the rise in the level of water in the vessel.

Watch Video Solution

**25.** `If a line is drawn to one side of a triangle to intersect the other two sides in distinct points, prove that the other two sides are divided in the same ratio.

Watch Video Solution

## Section A

**1.** If (-3,-6) is the mid point of the line segment joining (0,0) and (x,y), then the point (x,y) is

(A) (-3,6)

(B) (6,-6)

(C) (6,-12)

(D) (3/2,-3)

A. (-3,6)

B. (6,-6)

C. (-6,12)

D. $\left(\frac{3}{2}, -3\right)$

**Answer:**

Watch Video Solution

**2.**

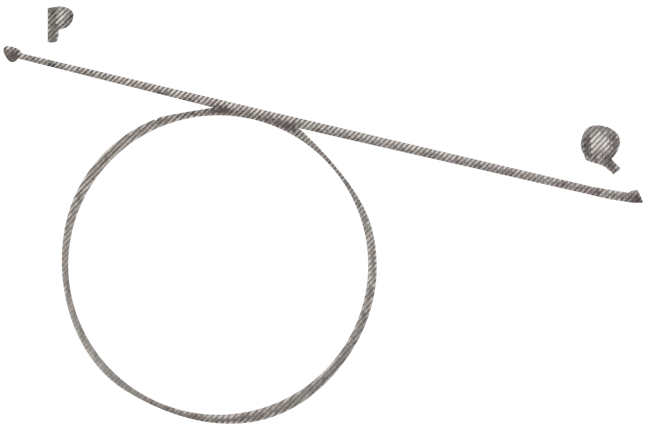

In the given circle if Figure-1, number of tangents parallel to tangents PQ is

A. 0

B. many

C. 2

D. 1

**Answer:**

Watch Video Solution

**3.** The discriminant of the quadratic equation $4x^2 - 6x + 3 = 0$ is (A) 12 (B) 84 (C) $2\sqrt{3}$ (D) -12

A. $12$

B. 84

C. $2\sqrt{3}$

D. $-12$

**Answer:**

Watch Video Solution

**4.** For the following frequency distribution

| Class : | 0 – 5 | 5 – 10 | 10 – 15 | 15 – 20 | 20 – 25 |
|---|---|---|---|---|---|
| Frequency : | 8 | 10 | 19 | 25 | 8 |

The upper limit of median class is

A. 15

B. 10

C. 20

D. 25

**Answer:**

Watch Video Solution

**5.** If $\cos A = \frac{\sqrt{3}}{2}, 0^\circ < A < 90^\circ$ , then A is equal to

A. $\frac{\sqrt{3}}{2}$

B. $30^\circ$

C. $60^\circ$

D. 1

**Answer:**

Watch Video Solution

**6.** The probability of an impossible event is $0$ (b) $1$ (c) $1/2$ (d) non-existent

A. 1

B. $\frac{1}{2}$

C. Not defined

D. 0

**Answer:**

Watch Video Solution

**7.** If a pair of linear equations is consistent, then the lines represented by them are

A. parallel

B. intersecting or coincident

C. always coincident

D. always intersecting

**Answer:**

Watch Video Solution

**8.** the distance between the points $(3, -2)$ and $(-3, 2)$ is

A. $\sqrt{52}$ units

B. $4\sqrt{10}$ units

C. $2\sqrt{10}$ units

D. 40 units

**Answer: A**

Watch Video Solution

**9.** $180$ can be expressed as a product of its prime factors as

A. $10 \times 2 \times 3^2$

B. $25 \times 4 \times 3$

C. $2^2 \times 3^2 \times 5$

D. $4 \times 9 \times 5$

**Answer:**

Watch Video Solution

**10.** The total surface area of frustum shaped glass tumbler is $(r_1( > )r_2)$

(a) $\pi r_1 l + \pi r_2 l$

(b) $\pi l(r_1 + r_2) + \pi(r_2)^2$

(c) $\frac{1}{3}\pi h\left((r_1)^2 + (r_2)^2 + r_1 r_2\right)$

(d) $\sqrt{h^2 + (r_1 - r_2)^2}$

A. $\pi r_2 l + \pi r_2 l$

B. $\pi l(r_1 + r_2) + \pi r_2^2$

C. $\frac{1}{3}\pi h\left(r_1^2 + r_2^2 + r_1 r_2\right)$

D. $\sqrt{h^2 + (r_1 - r_2)^2}$

**Answer:**

Watch Video Solution

**11.** If $2$ is a zero of the polynomial $ax^2 - 2x$ then the value of $a$ is .....

Watch Video Solution

**12.** if the radii of two spheres are in the ratio $2:3$, then the ratio of their respective volumes is ----------.

Watch Video Solution

**13.** A line intersecting a circle in two points is called a _____.

Watch Video Solution

**14.** if ar(( $\triangle$ )PQR) is zero, then the points P,Q and R A are ----------.

Watch Video Solution

**15.** All squares are ___. (congruent/similar)

Watch Video Solution

**16.** A coin is tossed twice, the probability of getting head both the times is

Watch Video Solution

**17.** Find the radius of the sphere whose surface area is $36\pi cm^2$.

Watch Video Solution

**18.** Find the value of x so that $-6, x, 8$ are in AP

Watch Video Solution

**19.** Find the $11^{th}$ term of the A.P. $-27, -22, -17, -12.....$

Watch Video Solution

**20.**

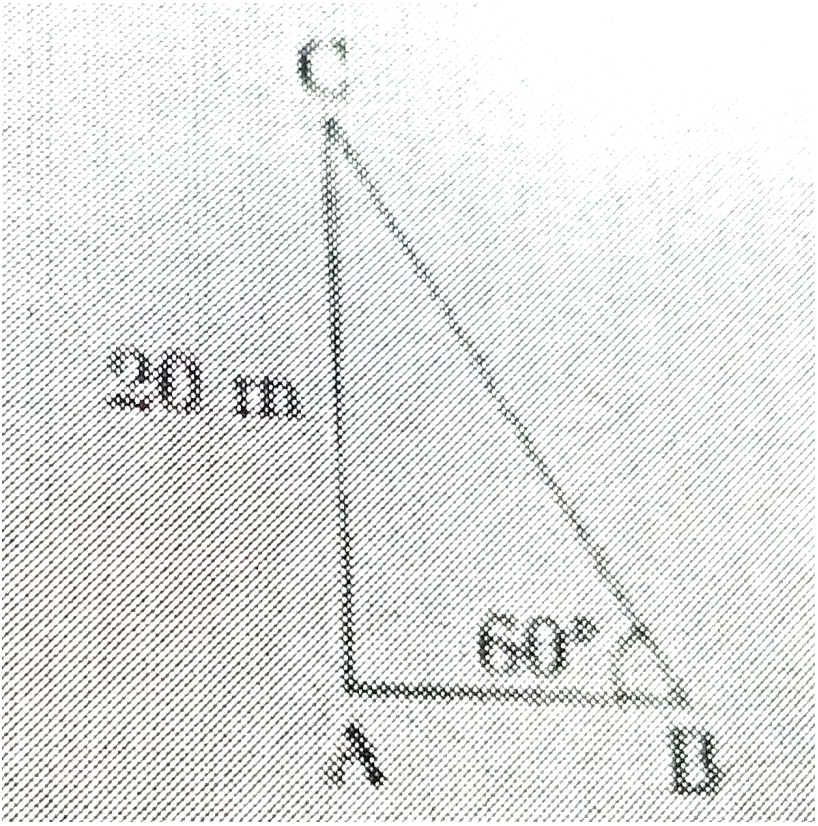

In figure , the angle of elevation of the top of a tower AC from a point B on the ground is $60^{\circ}$ . If the height of the tower is 20 m, Find the

distance of the point from the foot of the power .

Watch Video Solution

**21.** Evaluate $\tan 40^\circ \times \tan 50^\circ$

Watch Video Solution

**22.** If $\cos A = \sin 42^\circ$, then find the value of A.

Watch Video Solution

## Question

**1.** The value(s) of $k$ for which the quadratic equation $2x^2 + kx + 2 = 0$ has equal roots, is

A. 4

B. $\pm 4$

C. $-4$

D. $0$

**Answer:**

Watch Video Solution

**2.** Which of the following in not an A .P .?

A. $-1.2, 0.8, 2.8, \ldots\ldots$

B. $3.3, \ +\sqrt{2}, 3+2\sqrt{2}, 3+3\sqrt{2}, \ldots\ldots$

C. $\frac{4}{3}, \frac{7}{3}, \frac{9}{3}, \frac{12}{3}, \ldots$

D. $\frac{-1}{5}, \frac{-2}{5}, \frac{-3}{5}$

**Answer:**

Watch Video Solution

**3.**

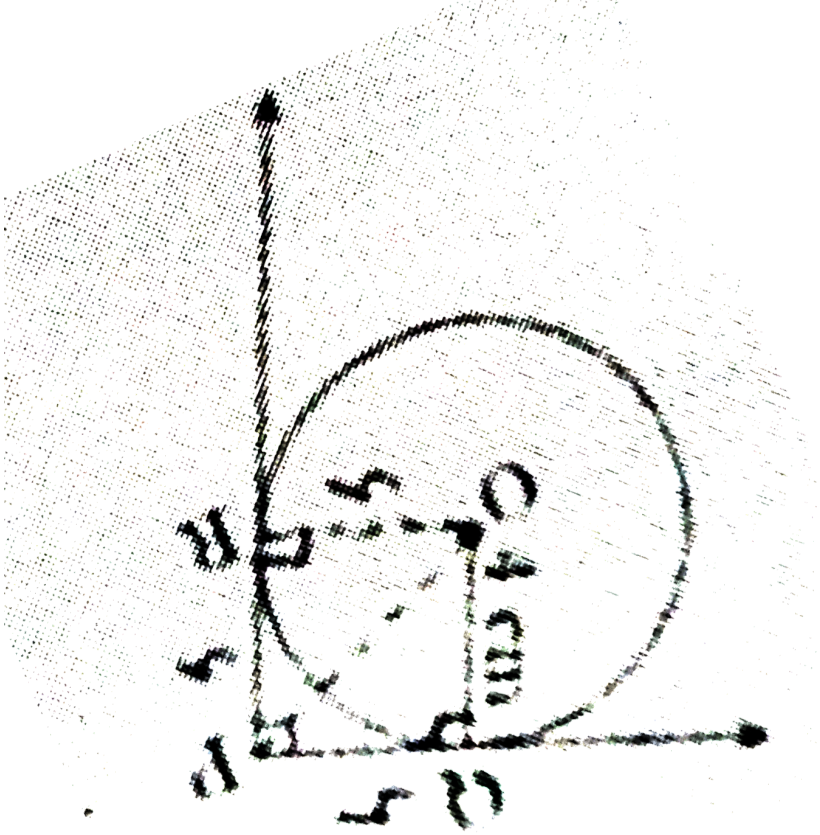

In From an external point P, Two tangents PQ and PR are drawn to a circle of radius 4 cm with centre O . If $\angle QPR = 90^\circ$ then length of PQ is

A. 3cm

B. 4cm

C. 2cm

D. $2\sqrt{2}$cm

**Answer:**

Watch Video Solution

**4.** The distance between the points (m,-n) and (-m,n) is

(A) $\sqrt{m^2+n^2}$

(B) m+n

(C) 2$\sqrt{m^2+n^2}$

(D) $\sqrt{2m^2+2n^2}$

A. $\sqrt{m^2+n^2}$

B. $m+n$

C. $2\sqrt{m^2+n^2}$

D. $\sqrt{2m^2+2n^2}$

**Answer:**

Watch Video Solution

**5.** A quadratic polynomial, whose zeroes are $-3$ and $4$, is

A. 2

B. 1

C. more than 3

D. 3

**Answer:**

Watch Video Solution

**6.**

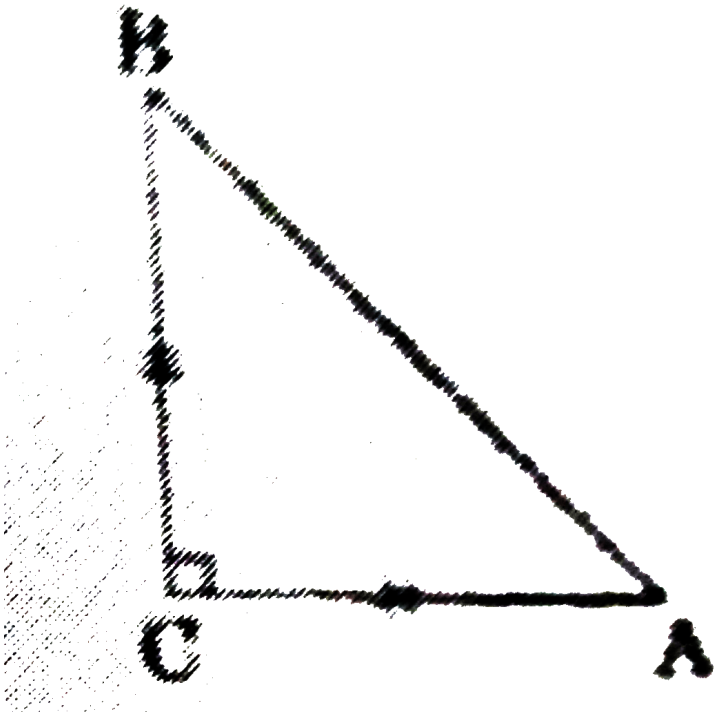

In figure ABC is an isosceles triangle , right angled at C . Therefore

A. $AB^2 = 2AC^2$

B. $BC^2 = 2AB^2$

C. $AC^2 = 2AB^2$

D. $AB^2 = 4AC^2$

**Answer:**

Watch Video Solution

**7.** The point on the axis which is equidistant from (-4,0) and (10,0) is ,

a) (7,0)

(b) (5,0)

c) (0,0)

d) (3,0)

A. $(7, 0)$

B. $(5, 0)$

C. $(0, 0)$

D. $(3, 0)$

**Answer:**

Watch Video Solution

**8.** The centre of a circle whose end points of a diameter are (-6,3) and (6,4)

a) (8,-1)

b) (4,7)

c) $(0,\frac{7}{2})$

d) $(4,\frac{7}{2})$

A. $(8, -1)$

B. $(4, 7)$

C. $\left(0, \frac{7}{2}\right)$

D. $\left(4, \frac{7}{2}\right)$

**Answer:**

Watch Video Solution

**9.** the pair of linear equations

3x/2+5y/3 =7 and 9x + 10y =14 is

(a) consistent

(b) inconsistent

(c) consistent with one solution

(d) consistent with many solutions

A. consistent

B. inconsistent

C. consistent with one solution

D. consistent with many solutions

**Answer:**

Watch Video Solution

**10.**

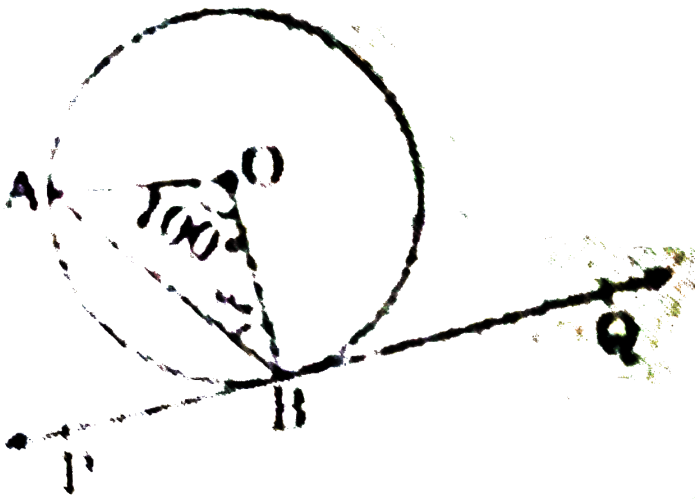

In figure PQ is tangent to the circle with centre at O at the point B , if $\angle AOB = 100^\circ$, then $\angle ABP$ is equal to

A. $50^\circ$

B. $40^\circ$

C. $60^\circ$

D. $80^\circ$

**Answer:**

Watch Video Solution

**11.** The radius of a sphere (in cm) whose volume is $12\pi\ cm^3$, is

(A) 3

(B) 3 $\sqrt{3}$

(C) $\frac{3^2}{3}$

(D) $\frac{3^1}{3}$

A. 3

B. $3\sqrt{3}$

C. $3^{2/3}$

D. $3^{1/3}$

**Answer:**

Watch Video Solution

**12.** Can $(x^2 - 1)$ be a remainder while dividing $x^4 - 3x^2 + 5x - 9$ by $x^2 + 3$ justify your answer with reasons.

Watch Video Solution

**13.** Find the sum of the first 100 natural numbers.

Watch Video Solution

**14.** Evaluate :

$2\sec 30^\circ \times \tan 60^\circ$

Watch Video Solution

**15.**

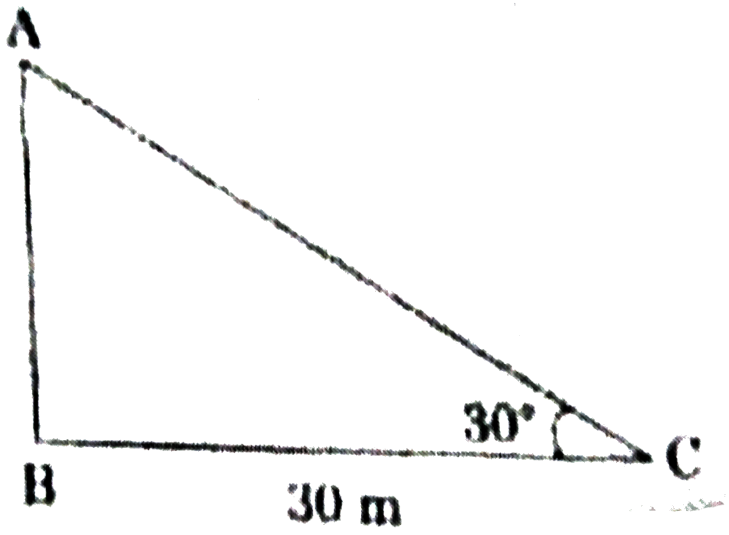

The angle elevation of the top of a tower from a point C on the ground. Which is 30 m away from the foot of the tower is $30^\circ$ . Find the height of the tower.

Watch Video Solution

**16.**

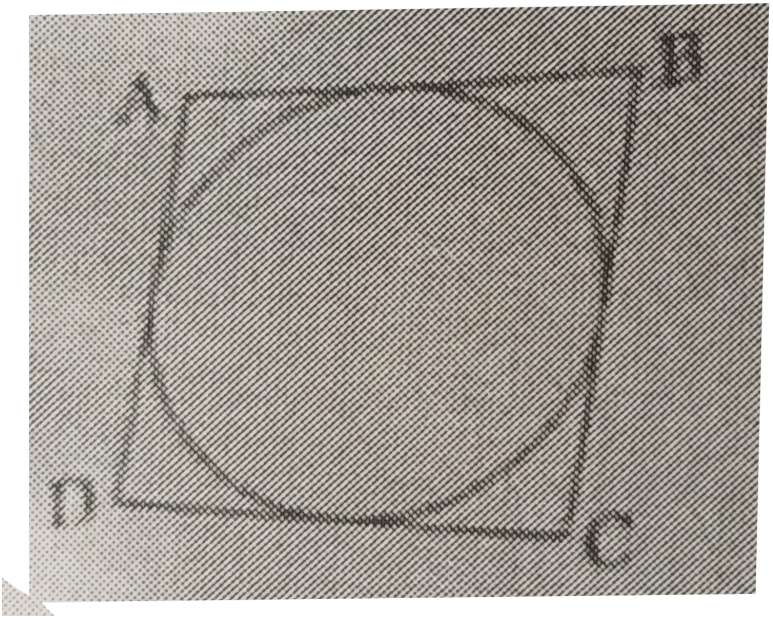

In Figure, a quadrilateral ABCD is drawn to circumscribe a circle .

Prove that

$AB + CD = BC + AD$

Watch Video Solution

**17.**

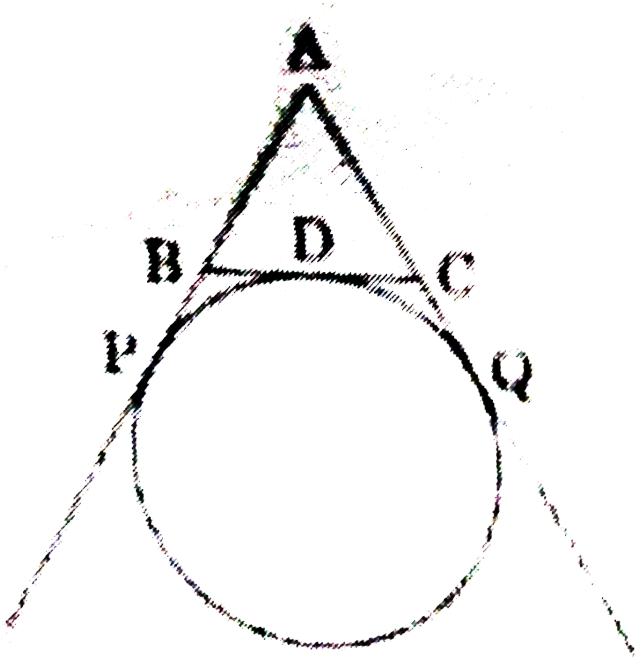

Find the perimeter of $\Delta ABC$, if AP=12 cm

Watch Video Solution

**18.** How many cubes of side 2 cm can be made from a solid cube of side 10 cm ?

Watch Video Solution

**19.**

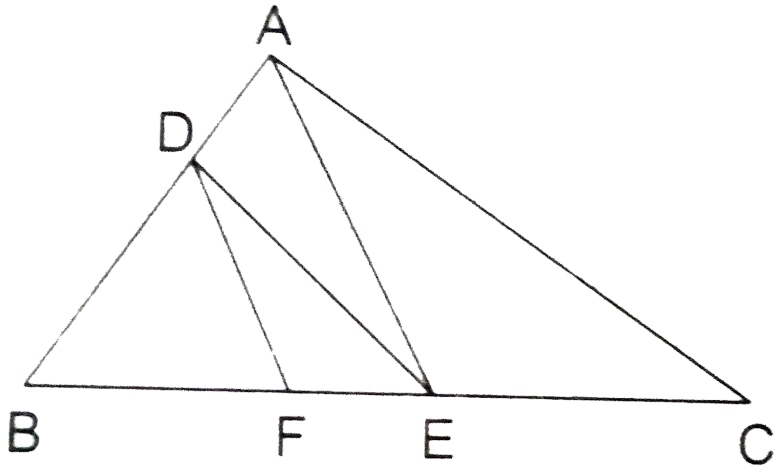

In the given figure, $DE||AC$ and $DF||AE$.

Prove that $\frac{BF}{FE} = \frac{BE}{EC}$

Watch Video Solution

**20.** Show that 5+2$\sqrt{7}$ is an irrational number, where $\sqrt{7}$ is given to be an irrational number.

Watch Video Solution

**21.** Check whether $12^n$ can end with the digit $0$ for any natural number $n$.

Watch Video Solution

**22.** If A, B and C are interior angles of a $\Delta ABC$, then show that

$$\cot\left(\frac{B+C}{2}\right) = \tan\left(\frac{A}{2}\right).$$

Watch Video Solution

**23.**

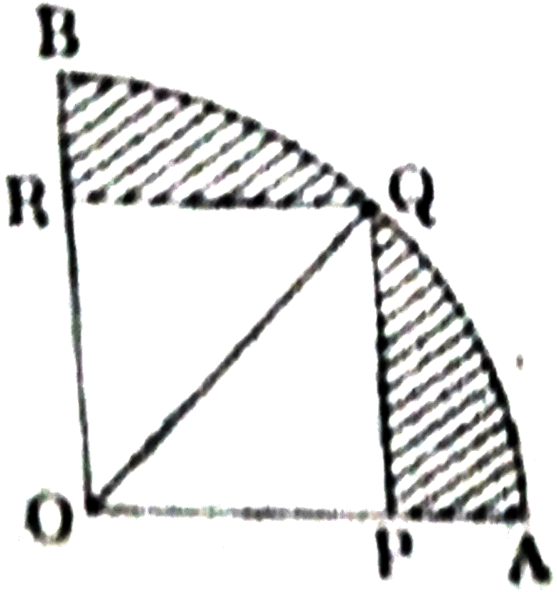

In Figure , a square OPQR is inscribed in a quadrant OAQB of a circle. If the radius of circle is $6\sqrt{2}$ cm, find the area of the shaded region

Watch Video Solution

**24.** Draw a triangle ABC with side BC = 6 cm, AB = 5 cm and $\angle ABC = 60^\circ$. Then construct a triangle whose sides are $\frac{3}{4}$ of the corresponding sides of the triangle ABC.

Watch Video Solution

**25.** Draw a circle of radius 3.5 cm . Take a point P outside the circle at a distance of 7 cm from the centre of the circle and construct a pair of tangents to the circle from the point.

Watch Video Solution

**26.** Prove that : $\frac{2\cos^3\theta - \cos\theta}{\sin\theta - 2\sin^3\theta} = \cot\theta$

Watch Video Solution

**27.** A fraction become 1/3 when 1 is subtracted from the numerator and it becomes 1/4 when 8 is added in the denominator. Find the fraction.

Watch Video Solution

**28.** The present age of a father is three years more than three times the age of the son. Three years hence, fathers age will be 10 years more than

twice the age of the son. Determine their present ages.

A. 13,43

B. 11,34

C. 10, 33

D. 12,45

**Answer: C**

Watch Video Solution

**29.** Using Euclid's Algorithm, find the largest number which divides 870 and 258 leaving reminder 3 in each case .

Watch Video Solution

**30.** find the ratio in which the y-axis divides the line segment joining the points (6,-4) and ( -2,-7 ). also find the point of intersection.

Watch Video Solution

**31.** Show that the points A(7, 10), B(-2, 5) and C(3, -4) are the vertices of an isosceles right triangle.

Watch Video Solution

**32.** In an A.P. given that the first term (a) = 54, the common difference (d) = -3 and the $n^{th}$ term $(a_n) = 0$, find n and the sum of first n terms $(S_n)$ of the A.P.

Watch Video Solution

**33.**

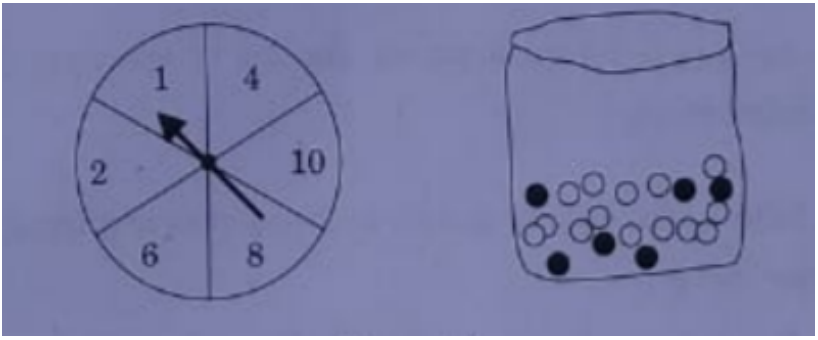

Read the following passage and answer the questions given at the end :

DIWALI FAIR

A game in a booth at Diwali Fair involves using a spinner first. Then, If spinner stops on an Even Number, the player is allowed to pick a marble

from the bag. The spinner and Marbles are represented in Figure. Prizes are given when a black marble is picked. Shweta played the game once.

(i) what is the probability that she will be allowed to pick a marble from the bag.

(ii) Suppose she is allowed to pick a marble from the bag. what is the probability of getting a prize, when it is given bag contains 20 balls out of which 6 are black.

Watch Video Solution

**34.** Sum of the ares of two squares is 544 $m^2$. if the difference of their perimeters is 32. find the sides of two squares.

Watch Video Solution

**35.** एक मोटर बोट , जिसकी स्थिर जल में चाल 18 km/h है , 24 km धारा के प्रतिकूल जाने , वही दुरी धारा के अनुकूल जाने की अपेक्षा 1 घंटा अधिक लेती है धारा की चाल ज्ञात कीजिए।

Watch Video Solution

**36.** A solid toy is in the form of a hemisphere surmounted by a right circular cone of same radius. The height of the cone is 10 Cm and the radius of the base is 7 cm. Determine the volume of the toy. Also find the area of the coloured sheet required to cover the toy. (Use $\pi = 22/7$ and $\sqrt{149} = 12.2$)

Watch Video Solution

**37.** For the following data, draw a 'less than' ogive and hence find the median of the distribution.

| Age (in years): | 0 - 10 | 10 - 20 | 20 - 30 | 30 - 40 | 40 - 50 | 50 - 60 | 60 - 70 |
|---|---|---|---|---|---|---|---|
| Number of persons: | 5 | 15 | 20 | 25 | 15 | 11 | 9 |

Watch Video Solution

Watch Video Solution

**38.** the distribution given below shows the number of wickets taken by bowlers in one-day cricket matches. find the mean and the median of the number of wickets taken

| Number of wickets : | 20 – 60 | 60 – 100 | 100 – 140 | 140 – 180 | 180 – 220 | 220 – 260 |
|---|---|---|---|---|---|---|
| Number of bowlers : | 7 | 5 | 16 | 12 | 2 | 3 |

Watch Video Solution

**39.** From a point on the ground the angles of elevation of the bottom and top of a transmission tower fixed at the top of 20m high building are $45o$ and $60o$ respectively. Find the height of the transmission tower.

Watch Video Solution

**40.** PYTHAGORAS THEOREM : In a Right angled triangle; the square of hypotenuse is equal to the sum of the squares of the other two sides.

Watch Video Solution

**41.** Obtain other zeroes of the polynomial $p(x) = 2x^4 - x^3 - 11x^2 + 5x + 5$ if two of its zeroes are $\sqrt{5}$ and $-\sqrt{5}$.

Watch Video Solution

**42.** What minimum must be added to $2x^3 - 3x^2 + 6x + 7$ so that the resulting polynomial will be divisible by $x^2 - 4x + 8$?

Watch Video Solution