doubtnut
India's Number 1 Education App

BIOLOGY

BOOKS - NCERT EXEMPLAR BIOLOGY (HINGLISH)

HEREDITY AND EVOLUTION

Multipe Choice Questions

1. Exchange of genetic material takes place in

A. vegetative reproduction

B. sexual reproduction

C. asexual reproduction

D. budding

Answer: B

Watch Video Solution

2. Two pink coloured flower on corssing resulted in 1 red,2 pink and 1 white flower progeny. The nature of the cross will be

A. double fertilisation

B. self pollination

C. cross ferstilisation

D. no fertilisation

Answer: B

Watch Video Solution

3. A cross between a tall plant (TT) and short pea plant (tt) resulted in progeny that were all tall plants because

A. tallness is the dominant trait

B. shortness is the dominant trait

C. tallness is the recessive trait

D. height of pea plant is not governed by gene 'T' or 't'

Answer: A

Watch Video Solution

4. Which of the following statement is incorrect ?

A. For every hormone there is a gene

B. For every protein there is a gene

C. For production of every enzyme there is a gene

D. For every molecule of fat there is a gene

Answer: D

Watch Video Solution

5. If a round, green seeded pea plant (RR yy) is crossed with wrinkled, yellow seeded pea plant, (rr YY) the seeds production in F_1 generation are

A. round and yellow

B. round and green

C. wrinkled and green

D. wrinkled and yellow

Answer: A

Watch Video Solution

6. In human males all the chromosomes are paired perfectly except one. This/these unpaired chromosomes is/are :

(i) large chromosome (ii) small chromosome (iii) Y chromosome (iv) X chromosome

A. (i) and (ii)

B. (iii) only

C. (ii) and (iv)

D. (iii) and (iv)

Answer: C

Watch Video Solution

7. The maleness of a child is determined by

A. the X-chromosome in the zygote

B. the Y-chromosome in zygote

C. the cytoplasm of germ cell which determines the sex

D. sex is determined by chance

Answer: B

Watch Video Solution

8. A zygote which has an X-chromosome inherited from the father will develop into a

A. boy

B. girl

C. X-chromosome does not determine the sex of a child

D. either boy

Answer: B

Watch Video Solution

9. Select the incorrect statement.

A. Frequency of certain genes in a population change over several generations resulting in evolution

B. Reduction in weight of the organism due to starvation is genetically controlled

C. Low weight parents can have heavy weight progeny

D. Traits which are not inherited over generations do not cause evolution

Answer: B

Watch Video Solution

10. New speices may be fromed if

A. (i) and (ii)

B. (i) and (iii)

C. (ii), (iii) and (iv)

D. (i),(ii) and (iii)

Answer: A

View Text Solution

11. Two pea plants one with round green seeds (RRyy) and another with wrinkled yellow (YY) seeds produce F_1, progeny that have round, yellow (RrYy) seeds. When F_1, plants are selfed, the F_2, progeny will have new combination of characters. Choose the new combination from the following.

(i) Round, yellow

(ii) Round, green

(iii) Winkled, yellow

(iv) Wrinkled, green

A. (i) and (ii)

B. (iv) Only

C. (ii) and (iii)

D. (i) and (iii)

Answer: B

Watch Video Solution

12. A basket of vegetables contsins carrot, pototo, radish and tomato. Which of them represent the correct homologous structures?

A. Carrot and potato

B. Carrot and tomato

C. Radish and carrot

D. Radish and potato

Answer: C

View Text Solution

13. Select the corret statemet.

A. Tendril of a pea plant and phylloclade of Opuntia are homologous

B. Tendril of a pea plant and phylloclade of Opuntia are analogous

C. Wings of birds and limbs of lizards are analogous.

D. Wings of bird and wings of bat are homologous

Answer: D

Watch Video Solution

14. If the fossil of an oganism is found in the deeper laryer of earth, them we can predict that.

A. the extinction of organism has occurred recently

B. the extinction of organism has occurred thousands of years ago

C. the fossil position in the layers of earth is nat related to its time of extinction

D. time of extinction cannot be determined

Answer: B

Watch Video Solution

15. Which of the following statement is not true with respect to variation ?

A. All variations in a species have equal chance of survival

B. Change in genetic composition results in variation

C. Selection of variants by environmental factors forms the basis of evolutionary processes

D. Variation is minimum in asexual reproduction

Answer: A

Watch Video Solution

16. A trait in an organism is influenced by

A. paternal DNA only

B. maternal DNA only

C. both maternal and paternal DNA

D. neither by paternal nor by maternal DNA

Answer: C

Watch Video Solution

17. Select the group which shares maximum number of common characters

A. two individuals of a species

B. two genera of a family

C. two species of a genus

D. two genera of two families

Answer: A

Watch Video Solution

18. According to the evolutionary theory, formation of a new species is generally due to.

A. sudden creation by nature

B. accumulation of variations over several generations

C. clones formed during asexual reproduction

D. movement of individuals from one habitat to another

Answer: B

Watch Video Solution

19. From the list given below, select the character which can be acquired but not inherited

A. colour of eye

B. colour of skin

C. size of body

D. nature of hair

Answer: C

Watch Video Solution

20. The two versions of a trait (character) which are brought in by the male and female gametes are situated on :

A. copies of the same chormosome

B. two different chromosmes

C. sex chromosomes

D. any chromosome

Answer: A

Watch Video Solution

21. Select the statements that describe characteristics of genes :

(i) genes are specific sequence of bases in a DNA molecule

(ii) a gene does not code for proteins

(iii) in individuals of a given species, a specific gene is located on a particular chromosome

(iv) each chromosome has only one gene

A. (i) and (ii)

B. (i) and (iii)

C. (i) and (iv)

D. (iii) and (iv)

Answer: B

Watch Video Solution

22. In peas, a pure tall plant (TT) is crossed with a short plant(tt). The ratio of pure tall plants to short plants in F_2 is

A. $1:3$

B. $3:1$

C. $1:1$

D. $2:1$

Answer: B

Watch Video Solution

23. The number of pair(s) of sex chromosomes in the zygote of humans is

A. One

B. Tow

C. Three

D. Four

Answer: A

Watch Video Solution

24. The theory of evolution of species by natural selection was given by

A. Mendel

B. Darwin

C. Morgan

D. Lamarck

Answer: B

Watch Video Solution

25. Some dinosaurs had feathers although they could not fly but birds have feathers that

help them to fly. In the context of evolution this means that

A. reptiles have evolved from birds

B. there is no evolutionary connection between reptiles and birds

C. feathers are homologous structures in both the organisms

D. birds have evoled form reptiles

Answer: D

Watch Video Solution

Short Answer Type Questions

1. How is the sex of the child determined in human beings?

Watch Video Solution

2. Does genetic combination of mother play a significant role in determining the of a new born baby ?

Watch Video Solution

3. Mention three important features of fossils which help in the study of evolutions

Watch Video Solution

4. Why do all the gametes formed in human females have an X - choromosome?

Watch Video Solution

5. In human being, the statistical probability of getting either a male or female child is 50:50 . Give a suitable explanation.

Watch Video Solution

6. A very small population of a species faces a greater threat of extinction than a large population. Provide a sutiable genetic explanation.

Watch Video Solution

7. What are homologous structure ? Given an example. Is it necessary that homologous structures always have a common ancestor ?

Watch Video Solution

8. Does the occurrence of diversity of animals on earth suggest their diverse ancestry also? Discuss this point ih the light of evolution.

Watch Video Solution

9. Given the pair of contrasting traits of the following characters in pea plants and mention which is dominant and recessive .

(i) yellow seed (ii) round seed.

Watch Video Solution

10. Why did Mendel choose pea plants for his experiments?

Watch Video Solution

11. A woman has only daughters. Analyse the situation genetically and provide a suitable explanation.

Watch Video Solution

Long Answer Type Questions

1. Does geographical isolation of individuals of a species lead to formation of a new species? Provide a sutiable explanation.

Watch Video Solution

2. Bacteria have a simpler body plan when compared with human beings. Does it mean that human beings are more evolved than bacteria?

View Text Solution

3. All the human reaces like Africans, Asians, Europeans, Americans and otgher might have evolved from a common ancestor. Provide a few evidences in support of this view.

Watch Video Solution

4. Differentiate between inherited and acquired characters. Given one example for each type.

Watch Video Solution

5. Given reason why acquired characters are not inherited.

Watch Video Solution

6. Evoluation has exhibited a greater stability of molecular structure when compared with morphological structures. Comment on the statement and justify your opinion.

Watch Video Solution

7. In the following crosses write the characteristics of the progeny

Watch Video Solution

8. Study the following cross showing self pollination in F_1. Fill in the blank.

Parents	RRYY	X	rryy
	Round, yellow		Wrinkled, green
F_1 –	Rr Yy	X	?
	Round, yellow		

Watch Video Solution

9. In Question 44, what are the combination of characters in the F_2 progeny ? What are their ratios?

Watch Video Solution

10. Given the basic features of the mechanism of inheritance.

Watch Video Solution

11. Given reasons for the appearance of new combination of characters in the F_2 progeny in question 45.

Watch Video Solution