doubtnut
India's Number 1 Education App

BIOLOGY

BOOKS - NCERT EXEMPLAR BIOLOGY (HINGLISH)

LIFE PROCESSES

Life Processes

1. Which of the following statements about the autotrophs is incorrect?

A. They synthesise carbohydrates from carbon dioxide and water in the presence of sunlight and chlorophyll

B. They store carbohydrates in the form of starch

C. They carbon dioxide and water into carbohydrates in the absence of sunlight

D. They constitute the first trophic level in food chains

Answer: C

Watch Video Solution

2. In which of the groups of organisms the food material is broken down outside the body and then absorbed ?

A. Mushroom , green plants , Amoeba

B. Yeast, mushroom mould

C. Paramecium ,Amoeba, Cuscuta

D. Cuscuta, lice,tapeworm

Answer: B

Watch Video Solution

3. Select the correct statement

A. Heterotrophs do not synthesise their own food

B. Heterotrophs utilise solar energy for photosynthesis

C. Heterotrophs synthesis their own food

D. Heterotrophs are capable of converting carbon dioxide and water into carbohydrates

Answer: a

Watch Video Solution

4. Which is the correct sequence of parts in human alimentary canal?

A. Mouth $\rightarrow$ Stomach $\rightarrow$ Small intestine $\rightarrow$ Oesophagus $\rightarrow$ Large intestine

B. Mouth $\rightarrow$ Oesophagus $\rightarrow$ Stomach $\rightarrow$ Large intestine $\rightarrow$ Small intestine

C. Mouth $\rightarrow$ Stomach $\rightarrow$ Oesophagus $\rightarrow$ Small intestine $\rightarrow$ Large intestine

D. Mouth $\rightarrow$ Oesophagus $\rightarrow$ Stomach $\rightarrow$ Small intestine $\rightarrow$ Large intestine

Answer: d

Watch Video Solution

5. If salivary amylase is lacking in the saliva, which of the following events in the mouth cavity will be affected?

A. Proteins breaking down into amino acids

B. Starch breaking down into sugars

C. Fats breaking down into fatty acids and glycerol

D. Absorption of vitamins

Answer: B

Watch Video Solution

6. The inner lining of stomach is protected by one of the following from hydrochloric acid. Choose the correct one

A. Pepsin

B. Mucus

C. Salivary amylase

D. Bile

Answer: B

Watch Video Solution

7. Which part of alimentary canal receives bile from the liver?

A. Stomach

B. Small intestine

C. Large intestine

D. Oesophagus

Answer: B

Watch Video Solution

8. A few drops of iodine solution were added to rice water. The solution turned blue-black in colour. This indicates that rice water contains

A. complex proteins

B. simple proteins

C. fats

D. starch

Answer: D

Watch Video Solution

9. In which part of the alimentary canal food is finally digested?

A. Stomach

B. Mouth cavity

C. Large intestine

D. Small intestine

Answer: D

Watch Video Solution

10. Choose the function of the pancreatic juice from the following

A. Trypsin digests proteins and lipase carbohydrates

B. Trypsin digests emulsified fats and lipase proteins

C. Trypsin and lipase digest fats

D. Trypsin digests proteins and lipase emulsifies fats

Answer: D

Watch Video Solution

11. When air is blown from mouth into a test - tube containing lime water, the lime water turned milky due to the presence of

A. oxygen

B. carbon dioxide

C. nitrogen

D. water vapour

Answer: B

Watch Video Solution

12. The correct sequence of anaerobic reactions in yeast is

A. Glucose $\xrightarrow{\text{Cytoplasm}}$ Pyruvate $\xrightarrow{\text{Mitochondria}}$ Ethanol + Carbon dioxide

B. Glucose $\xrightarrow{\text{Cytoplasm}}$ Pyruvate $\xrightarrow{\text{Cytoplasm}}$ Lactic acid

C. Glucose $\xrightarrow{\text{Cytoplasm}}$ Pyruvate $\xrightarrow{\text{Mitochodria}}$ Lactic acid

D. Glucose $\xrightarrow{\text{Cytoplasm}}$ Pyruvate $\xrightarrow{\text{Cytoplasm}}$ Ethanol + Carbon dioxide

Answer: D

Watch Video Solution

13. Which of the following is most appropriate for aerobic respiration ?

A. Glucose $\xrightarrow{\text{Mitochondria}}$ Pyruvate $\xrightarrow{\text{Cytoplasm}}$ $CO_2 + H_2O +$ Energy

B. Glucose $\xrightarrow{\text{Cytoplasm}}$ Pyruvate $\xrightarrow{\text{Mitochondria}}$ $CO_2 + H_2O +$ Energy

C. Glucose $\xrightarrow{\text{Cytoplasm}}$ Pyruvate + Energy $\xrightarrow{\text{Mitochondria}}$ $CO_2 + H_2O +$ Energy

D. Glucose $\xrightarrow{\text{Cytoplasm}}$ Pyruvate + Energy $\xrightarrow{\text{Mitochondria}}$ $CO + H_2O +$ Energy

Answer: B

Watch Video Solution

14. Which of the following statements are true about respiration ?

(i) during inhalation, ribs move inward and diaphragm is raised

(ii) the gaseous exchange takes place in the alveoli

(iii) haemoglobin has greater affinity for carbon dioxide than oxygen

(iv) alveoli increase surface area for the exchange of gases

A. (i) and (iv)

B. (ii) and (iii)

C. (i) and (iii)

D. (ii) and (iv)

Answer: D

Watch Video Solution

15. Which is the correct sequence of air passage during inhalation ?

A. Nostrils $\rightarrow$ Larynx $\rightarrow$ Pharynx $\rightarrow$ Trachea $\rightarrow$ Lungs

B. Nasal passage $\rightarrow$ Trachea $\rightarrow$ Pharynx $\rightarrow$ Larynx $\rightarrow$ Alveoli

C. Larynx $\rightarrow$ Nostrils $\rightarrow$ Pharynx $\rightarrow$ Lungs

D. Nostrils $\rightarrow$ pharynx $\rightarrow$ Larynx $\rightarrow$ Trachea $\rightarrow$ Alveoli

Answer: d

Watch Video Solution

16. During respiration exchange of gases take place in

A. trachea and larynx

B. alveoli of lungs

C. alveoli and throat

D. throat and larynx

Answer: B

Watch Video Solution

17. Which of the following statement (s) is (are) true about heart?

(i) Left atrium receives oxygenated blood from different parts of body while right atrium receives deoxygenated blood from lungs

(ii) Left ventricle pumps oxygenated blood to different body parts while right ventricle pumps deoxygenated blood to lungs

(iii) Left atrium transfers oxygenated blood to right ventricle which sends it to different body parts

(iv) Right atrium receives deoxygenated blood from different part of the body while left ventricle pumps oxygenated blood to different parts of the body

A. (i)

B. (ii)

C. (ii) and (iv)

D. (i) and (iii)

Answer: C

Watch Video Solution

18. What prevents backflow of blood inside the heart during contraction?

A. Valves in heart

B. Thick muscular walls of ventricles

C. Thin walls of atria

D. All of these

Answer: A

Watch Video Solution

19. Single circulation ,i.e, blood flows through the heart only once during one cycle of passage through the body, is exhibited by

A. Labeo , Chameleon , Salamander

B. Hippocampus , Exocoetus , Anabas

C. Hyla, Rana,Draco

D. whale,dolphin,turtle

Answer: b

Watch Video Solution

20. In which of the following vertebrate group/groups,heart does not pump oxygenated blood to different parts of the body ?

A. Pisces and amphibians

B. Amphibians and reptiles

C. Amphibians only

D. Pisces only

Answer: D

Watch Video Solution

21. Choose the correct statement that describes arteries.

A. They have thick elastic walls, blood flows under high pressure , collect blood from different organs and bring it back to the heart

B. They have thin walls with valves inside, blood flows under low pressure and carry blood away from the heart to various organs of the body

C. They have thick elastic walls,blood flows under low pressure carry blood from the heart to various of the body

D. They have thick elastic walls without valves inside , blood flows under high pressure and carry blood away from the heart to

different parts of the body .

Answer: D

Watch Video Solution

22. The filtration units of kidneys are called

A. ureter

B. urethra

C. neurons

D. nephrons

Answer: D

Watch Video Solution

23. Oxygen liberated during photosynthesis comes from

A. water

B. chlorophyll

C. carbon dioxide

D. glucose

Answer: A

Watch Video Solution

24. The blood leaving the tissues becomes richer in

A. carbon dioxide

B. water

C. heamoglobin

D. oxygen

Answer: A

Watch Video Solution

25. Which of the following is an incorrect statement ?

A. Organisms grow with time

B. Organisms must repair and maintain their structure

C. Movement of molecules does not take place among cells

D. Engery is essential for life processes

Answer: c

Watch Video Solution

26. The internal (cellular) energy reserve in autotrophs is

A. glycogen

B. protein

C. starch

D. fatty acid

Answer: C

Watch Video Solution

27. Which of the following equations is the summary of photosynthesis ?

A. $6CO_2 + 12H_2O \rightarrow C_6H_{12}O_6 + 6O_2 + 6H_2O$

B. $6CO_2 + H_2O + Sunlight \rightarrow C_6H_{12}O_6 + O_26H_2O$

C.

$$6CO_2 + 12H_2O + \text{Chlorophyll} + Sunlight \rightarrow C_6H_{12}O_6 + 6O_2 + 6H$$

D.

$$6CO_2 + 12H_2O + \text{Chlorophyll} + \text{Sunlight} \rightarrow C_6H_{12}O_6 + 6CO_2 + 6$$

Answer: C

Watch Video Solution

28. Choose the event that does not occur in photosynthesis.

A. Absorption of light energy by chlorophyll

B. Reduction of carbon dioxide to carbohydrates

C. Oxidation of carbon to carbon dioxide

D. Conversion of light energy to chemical energy

Answer: C

Watch Video Solution

29. The opening and closing of the stomatal pore depends upon

A. oxygen

B. temperature

C. water in guard cells

D. concentration of CO_2 on stomata

Answer: C

Watch Video Solution

30. Choose the forms in which most plants absorb nitrogen

(i) Proteins ,(ii) Nitrates and Nitrites

(iii) Urea

(iv) Atmospheric nitrogen

A. (i) and (ii)

B. (ii) and (iii)

C. (iii) and (iv)

D. (i) and (iv)

Answer: B

Watch Video Solution

31. Which is the first enzyme to mix with food in the digestive tract ?

A. Pepsin

B. Cellulase

C. Amylase

D. Trypsin

Answer: C

Watch Video Solution

32. Which of the following statements (s) is (are) correct ?

(i) Pyruvate can be converted into ethanol and carbon dioxide by yeast

(ii) Fermentation takes place in aerobic bacteria

(iii) Fermentation takes place in mitochondria

(iv) Fermentation is a form of anaerobic respiration

A. (i) and (iii)

B. (ii) and (iv)

C. (i) and (iv)

D. (ii) and (iii)

Answer: C

Watch Video Solution

33. Lack of oxygen in muscles often leads to cramps among cricketers. This results due to

A. conversion of pyruvate to ethanol

B. conversion of pyruvate to glucose

C. non - conversion of glucose to pyruvate

D. conversion of pyruvate to lactic acid

Answer: D

Watch Video Solution

34. Choose the correct path of urine in our body

A. Kidney $\rightarrow$ Ureter $\rightarrow$ Urethra $\rightarrow$ Urinary bladder

B. Kidney $\rightarrow$ Urinary bladder $\rightarrow$ Urethra $\rightarrow$ Ureter

C. Kidney $\rightarrow$ Ureters $\rightarrow$ Urinary bladder $\rightarrow$ Urethra

D. Urinary $\rightarrow$ Bladder $\rightarrow$ Kindney $\rightarrow$ Ureter $\rightarrow$ Urethra

Answer: C

Watch Video Solution

35. During deficiency of oxygen in tissues of human beings , pyruvic acid is converted into lactic acid in the

A. cytoplasm

B. chloroplast

C. mitochondria

D. Golgi body

Answer: A

Watch Video Solution

36. Name the following:

(a) The process in plants which converts light energy into chemical energy.

(b) Organisms that cannot prepare their own food.

(c) Organisms that can prepare their own food

(d) The cell organelle where photosynthesis occurs.

(e) The cells which surround a stomatal pore

(f) An enzyme secreted by gastric glands in stomach Which acts on proteins.

Watch Video Solution

37. All plants give out oxygen during day carbon dioxide during night . Do you agree with this statement ? Give reason

Watch Video Solution

38. How do the guard cells regulate opening and closing of stomatal pores ?

Watch Video Solution

39. Two green plants are kept separately in oxygen free containers, one in the dark and the other in continuous light . Which one will live longer ?

Watch Video Solution

40. If a plant is releasing carbon dioxide and taking in oxygen during the day, does it mean that there is no photosynthesis occurring ? Justify your

answer.

Watch Video Solution

41. Why do fishes die when taken out of water ?

Watch Video Solution

42. Differentiate between an autotroph and a heterotroph.

Watch Video Solution

43. Is 'nutrition a necessity for an organism ? Discuss.

Watch Video Solution

44. What would happen if green plants disappear from earth ?

Watch Video Solution

Watch Video Solution

45. Leaves of a healthy potted plant were coated with vaseline . Will this plant remain healthy for long ? Give reasons for your answer.

Watch Video Solution

46. How does aerobic respiration differ from anaerobic respiration ?

Watch Video Solution

47. Match the words of column I with that of column II.

	Column I	Column II
A.	Phloem	Excretion
B.	Nephron	Translocation of food
C.	Veins	Clotting of blood
D.	Platelets	Deoxygenated blood

Watch Video Solution

48. Differentiate between an artery and a vein.

Watch Video Solution

49. What are the adaptations of leaf for photosynthesis ?

Watch Video Solution

50. (a) Why is small intestine in herbivores longer than in carnivores ?

(b) What causes movement of food inside the alimentary canal?

Watch Video Solution

51. What will happen if mucus is not secreted by the gastric glands ?

Watch Video Solution

52. What is the significance of emulsification of fats ?

Watch Video Solution

53. What causes movement of food inside the alimentary canal ?

Watch Video Solution

54. Why does absorption of digested food occur mainly in the small intestine ?

Watch Video Solution

55. Match the following columns.

	Column I	Column II
A.	Autotrophic nutrition	Leech
B.	Heterotrophic nutrition	*Paramecium*
C.	Parasitic nutrition	Deer
D.	Digestion in food vacuoles	Green plant

Watch Video Solution

56. Why is the rate of breathing in aquatic organisms much faster than in terrestrial organisms ?

Watch Video Solution

57. Why is the advantage of having four chambered heart ?

Watch Video Solution

58. Mention the major events during photosynthesis.

Watch Video Solution

59. Name the energy currency in the living organisms .When and where is it produced ?

Watch Video Solution

60. What is common for Cuscuta,ticks and leeches ?

Watch Video Solution

61. Explain the role of mouth in digestion of food.

Watch Video Solution

62. What are the functions of gastric glands present in the wall of the stomach?

Watch Video Solution

63. Match the terms in column I with those in column II .

Column I	Column II
A. Trypsin	Pancreas
B. Amylase	Liver
C. Bile	Gastric glands
D. Pepsin	Saliva

Watch Video Solution

64. Name the correct substrates for the following enzymes

(a) Trypsin , (b) Amylase

(c) Pepsin , (d) Lipase

Watch Video Solution

65. Why do veins have thin walls as compared to arteries ?

Watch Video Solution

66. What will happen if platelets were absent in the blood ?

Watch Video Solution

67. Why do animals consume more energy as compared to plants

Watch Video Solution

68. Why and how does water enter continuously into the root xylem ?

Watch Video Solution

69. Why is transpiration important for plants ?

Watch Video Solution

70. How do leaves of plants help in excretion ?

Watch Video Solution

71.

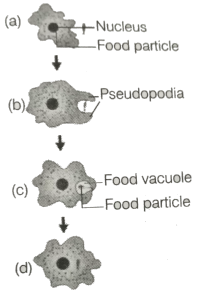

Explain the process of nutrition in Amoeba.

Nutrition in *Amoeba*

Watch Video Solution

72. Explain the process of breathing in man .

Watch Video Solution

73. Explain the importance of soil for plant growth.

Watch Video Solution

74. Draw the diagram of alimentary canal of man and label the following part.

Mouth, Oesophagus,Stomach,Intestine

Watch Video Solution

75. (a) Name the main organs of the human digestive system. Also name the associated glands

(b) How do carbohydrates, fats and proteins get digested in human beings ?

Watch Video Solution

76. Explain the mechanism of photosynthesis.

Watch Video Solution

77. Explain the three pathways of breakdown in living organisms.

Watch Video Solution

78. Describe the flow of blood through the heart of human beings.

Watch Video Solution

79. Describe the process of urine formation in kidneys.

Watch Video Solution

Short Answer Type Questions

1. What is the major events during photosynthesis.

Watch Video Solution

2. In each of the following situations what happens to the rate of photosynthesis ?

(a) Cloudy days , No rainfall in the area

(c) Good manuring in the area , (d) Stomata get blocked due to dust

Watch Video Solution

Long Answer Type Questions

1. Describe the alimentary cancel of man.

View Text Solution