doubtnut
India's Number 1 Education App

BIOLOGY

BOOKS - NCERT BIOLOGY (HINGLISH)

TRANSPORT IN PLANTS

Mcqs

1. Which of following statements does not apply to reverse osmosis?

A. It is used for water purification

B. In this technique, pressure greater than osmotic presure is applied to the system

C. It is a passive process

D. It is an active process

Answer:

Watch Video Solution

2. Which one of the following will not directly affect transpiration?

A. Temperature

B. Light

C. Wind speed

D. Chlorophyll content of leaves

Answer: D

Watch Video Solution

3. The lower surface of leaf will have more number of stomata in a

A. dorsiventral leaf

B. isobilateral leaf

C. Both (a) and (b)

D. None of these

Answer:

Watch Video Solution

4. the form of sugar transported through phloem is

A. glucose

B. fructose

C. sucrose

D. ribose

Answer: C

Watch Video Solution

5. The process of guttation takes place

A. when the root pressure is high and the rate of transpiration is low.

B. when the root pressure is low and the rate of transpiration is high.

C. when the root pressure equals the rate of transpiration.

D. when the root pressure as well as rate of transpiration are high.

Answer:

Watch Video Solution

6. Which of the following is an example of imbibition?

A. Uptake of water by root hair

B. Exchange of gases in stomata

C. Swelling of seed when put in soil

D. Opening of stomata

Answer: C

Watch Video Solution

7. When a plant undergoes senescence, the nutrients may be

A. accumulated

B. bound to cell wall

C. translocated

D. None of these

Answer:

Watch Video Solution

8. Water potential of pure water at standard temperature is equal to

A. 10

B. 20

C. zero

D. None of these

Answer: C

Watch Video Solution

9. Choose the correct option Mycorrhiza is a symbiotic association of fungus with root system which helps in

A. absorption of water

B. mineral nutrition

C. translocation

D.gaseous exchange.

A. absorption of water

B. mineral nutrition

C. translocation

D. gaseous exchange

Answer:

Watch Video Solution

10.

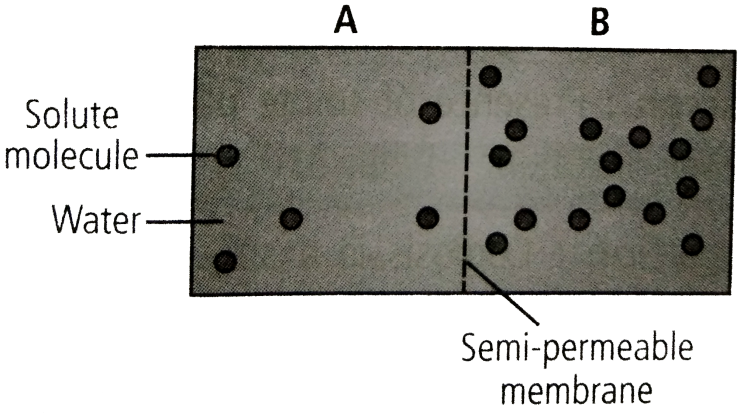

Based on the figure given below which of the following statements is not correct

A. Movement of solvent molecules will take place from chamber A to B

B. Movement of solute will take place from A to B

C. Presence of a semipermeable is a pre-requisite for this process to occur

D. The direction and rate of osmosis dpends on both the pressure gradient and concentration gradient

Answer:

Watch Video Solution

11. Match correctly the following and choose the correct option.

A.	Environment Protection Act	i.	1974
B.	Air Prevention & Control of Pollution Act	ii.	1987
C.	Water Act	iii.	1986
D.	Amendment of Air Act to include noise	iv.	1981

The correct matches is:

A. A-ii, B-iv, C-v, D-I, E-iii

B. A-iii, B-ii, C-iv, D-I, E-v

C. A-I, B-ii, C-iii, D-iv, E-v

D. A-v, B-iv, C-iii, D-ii, E-i

Answer:

Watch Video Solution

12. Mark the mismatched pair.

Watch Video Solution

Very Short Answer Type Questions

1. Smaller, lipid soluble diffuse fater through cell membrane, but the movement of hyfrophilic substances is facilitated by certain transporters which are chemically

Watch Video Solution

2.

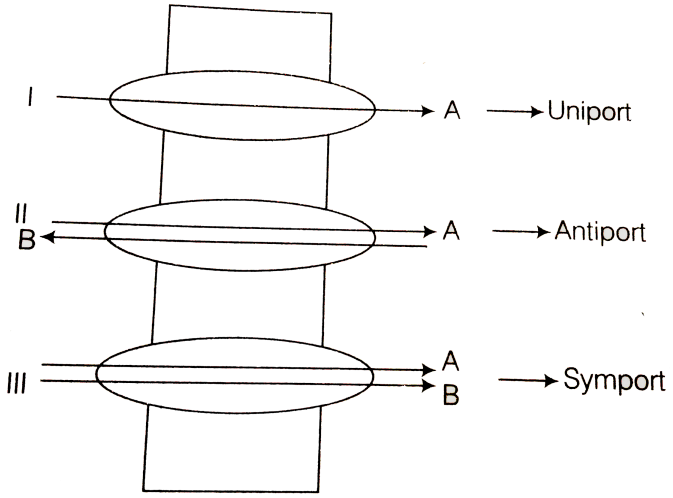

In a passive transport across a membrane. When two protein molecules move in opposite direction and independent of each other, it is called as ..... .

Watch Video Solution

3. Osmosis is a special kind of diffusion, through which water diffuses across the cell membrane the rate and direction of osmosis depends upon

Watch Video Solution

4. A flowering plant is planted in an earthen pot and irrigated. Urea is added in high amouts to make the plant grow faster but after same time the plant died. This may be due to _____

Watch Video Solution

5. Absorption of water from soil by seeds increases the _____ thus helping seedings to come out of soil.

Watch Video Solution

6. Water moves up against gravity and even for a tree of $20m$height the tip receives water within two hours . The most important

physiological phenomenon which is responsible for the upward movement of water is _____

Watch Video Solution

7. The plant cell cytoplasm is surrounded by both cell wall and cell membrane. The specificty of transport of transport of substances is mostly across the cell membrane, because

Watch Video Solution

8. The C_4 plants are twice as efficient as C_3 plants in terms of fixing CO_2 but lose only ..... as much water C_3 plants for the same amount of CO_2 fixed.

Watch Video Solution

9. Movement of substances in xylem is unidirection while in phloem it is bidirectional. Explain

Watch Video Solution

10.

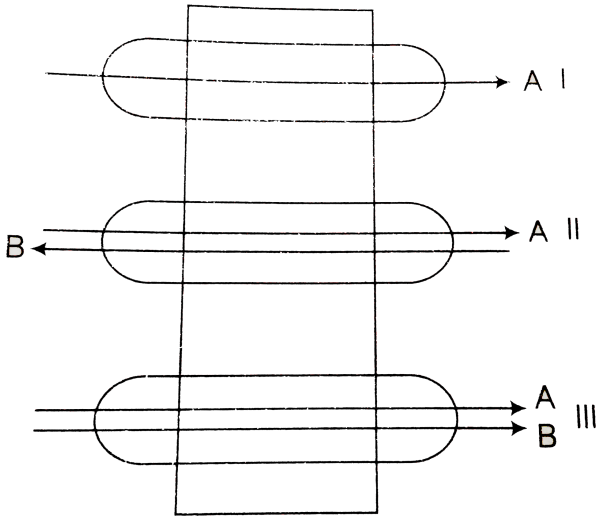

Indentify the process occurring in I, II, and III

Watch Video Solution

11. Given below is a table. Fill in the gaps.

Property	Simple Diffusion	Facilitated Transport	Active Transport
Highly selective	No	Yes	—
Uphill transport	—	—	Yes
Requires ATP	—	—	—

Watch Video Solution

12. Define water potential and solute potential.

Watch Video Solution

13. Why is solute potential always negative ? Explain $\Psi_w = \Psi_s + \Psi_p$.

Watch Video Solution

14. An onion peel was taken and

(a) placed in salt solution for five minutes.

(b) after that it was placed in distilled water.

when seen under the microscope what would be observed in (a) and (b) ?

Watch Video Solution

15. Differentiate apoplast and symplast pathways of water movement. Which of these would need active transport ?

Watch Video Solution

16. How does most of the water moves within the root ?

Watch Video Solution

17. Give the location of casparian strip and explain its role in the water movement.

Watch Video Solution

18. Differentiate between guttation and transpiration.

Watch Video Solution

19. Transpiration is a necessary evil in plants. Explain

Watch Video Solution

20. Describe briefly the three physical properties of water which helps in ascent of water in xylem.

Watch Video Solution

21. A gardener forgot to water a potted plant for a day during summer, what will happen to

the plant ? Do you think it is reversible ? If yes, how ?

Watch Video Solution

22.

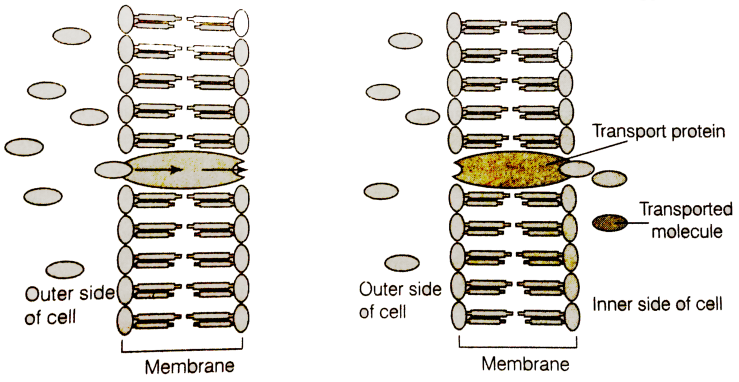

Identify a type of molecular movement which is highly selective and requires special membrane protenins, but does not require energy.

Watch Video Solution

23. Correct the statements.

(a) Cells shrink in hypotonic solutions and swell in hypertonic solutions.

(b) Imbibition is a special type of diffusion when water is absorbed by living cells.

(c) Most of the water flow in the roots occurs via the symplast.

Watch Video Solution

Short Answer Type Questions

1. Minerals absorbed by the roots travel up the xylem. How do they reach the parts where they are needed most ? Do all the parts of the plant get the same amount of the minerals ?

Watch Video Solution

2. If one wants to find minerals and in the form they are mobilised in the plant, how will an analysis of the exudate help ?

Watch Video Solution

3. From you kowledge of physiology can you think of some method of increasing the life of cut plants in a vase ?

Watch Video Solution

4. Do different species of plant a growing in the same area show the same rate of

tranpiration at a particular time ? Justify your answer.

Watch Video Solution

5. Water is indispensable for life. What properties of water make it useful for all biological on the earth ?

Watch Video Solution

6. How is it that the intracellular level of K^+ are higher than extracellular levels in animal cells ?

Watch Video Solution

7. Cut pieces of beetroot do not leave the colour in cold water but do so in hot water. Explain.

Watch Video Solution

8. In a girdled plant, when water is supplied to the leaves above the girdle, leaves may remai green for sometime then wilt and ultimately die. What does it indicate ?

Watch Video Solution

9. Varous types of transport mechanisms are needed to fulfil the mineral requirement of a plant. Why are they not fulfilled by diffusion alone?

Watch Video Solution

10. How can plants be grown limited water supply without compromising on metabolic activites ?

Watch Video Solution

11. Will the ascent of sap be possible without the cohesion and adhesion of the water molecules ? Explain.

Watch Video Solution

12. Keep some freshly cut flowers in a solution of food colour. Wait for sometime for the days to rise in the flower, when the stem, of the flower is held up in light, coloured strands can be seen inside. Can this experiment demonstrate which tissue is conducting water up the stem ?

Watch Video Solution

13. When a freshly collected Spirogyra filament is kept in a 10 % potassium nitrate solution, it is observed that the protoplasm shrinks in size

(a) What is this phenomenon called ?

(b) What will happen if the filament is replaced in distilled water ?

Watch Video Solution

14. Sugar crystals do not dissolve easily in ice cold water. Explain.

Watch Video Solution

15. Salt is applied to tennis lawns to kill weeds. How does salting tennis lawns help in killing of weeds without affecting the grass ?

Watch Video Solution

16. What is the chemical composition of of xylem and phloem sap ?

Watch Video Solution

17.

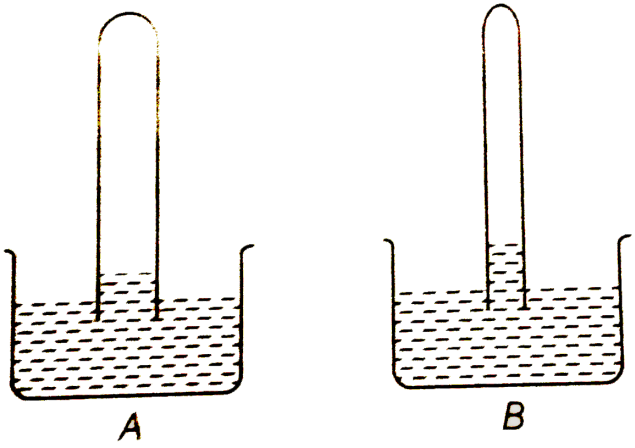

If you are provided with two tubes (A and B), where one is narrow and the other is relatively wider and if both are immersed in a beaker containing water as shown in the figure.

Why does B show higher water rise than A ?

Watch Video Solution

18. What are 'aquaporins' ? How does presence of aquaporins affect osmosis ?

Watch Video Solution

19. ABA (Abscisic Acid) is called a stress hormone.

A. How this hormone overcome stress conditions ?

B. From where where does this hormone get released in leaves ?

Watch Video Solution

20. We know that plants are harmed by excess water. But plants survive under flooded condition. How are they able to manage excess water ?

Watch Video Solution

21. Differentiate between diffusion and translocation in plants.

Watch Video Solution

22. How is fcilitated diffusion different from diffusion ?

Watch Video Solution

23. Explain the mass flow hypothesis of transport in phloem.

View Text Solution

24.

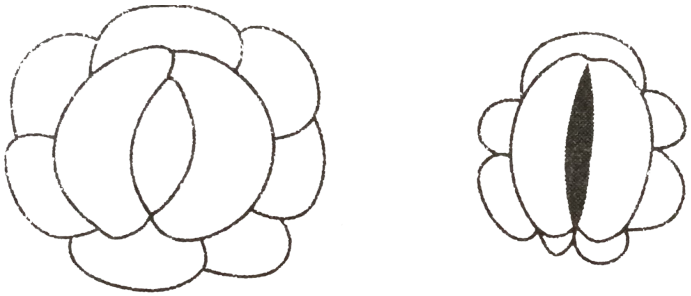

Observe the diagram and answer the following.

(i) (ii)

(a) Are these types of guard cells found in monocots or dicots ?

(b) Which of these shows a higher water content (i) or (ii) ?

(c) Which element plays an important role in the opening and closing of stomata ?

Watch Video Solution

25. Define uniport, symport and antiport. Do they require energy ?

Watch Video Solution

Long Answer Type Questions

1. Minerals are present in the soil in sufficient amounts. Do plants need to adjust the type of solutes that reach the xylem? Which molecules

help to adjust this? How do plants regulate the type and quantity of solutes that reach xylem ?

View Text Solution

2. Plants show temporary and permanent wilting. Differentiate between the two. Do any of them indicate the water status of the soil ?

Watch Video Solution

3. Which of these is a Semipermeable Membrane (SP) and which is Selectively Permeable (SL) ?

(a) Animal bladder (b) Plasmalemma (c) Tonoplast

(d) Parchment membrane (e) Egg membrane

Watch Video Solution

4. Halophytest may show precell pressure very much higherthan atmospheric pressure.

Explain how this can happen ?

Watch Video Solution

5. The radio labelled carbon in carbon dioxide supplied to potato plants in an experiment was seen in the tuber eventually. Trace the movement of the labelled carbon dioxide.

Watch Video Solution

6. Water molecule is very polar. Polar end of molecule attracts opposite charges on another water molecule (acts like magnet). How will you explain this property of water with reference to upward movement of water ? Comment on the upward movement of water given the intermolecular hydrogen in water.

Watch Video Solution

7.

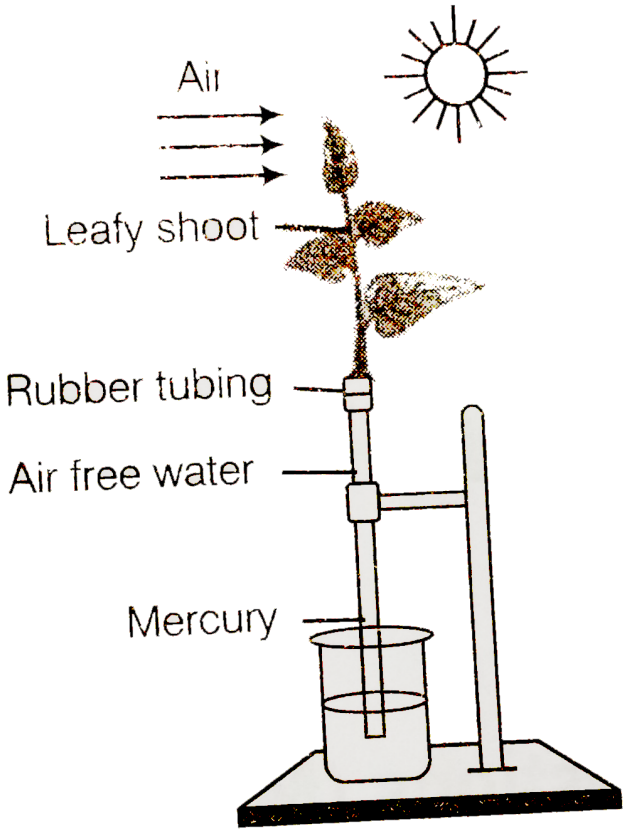

Comment on the experimental setup.

(a) What does the setup demonstrate ?

(b) What will happen to the level of water if a blower is placed close to setup ?

(c) Will the mercury level fluctuate (go up/down) if phenyl mercuric acetate is sprayed on leaves ?

Watch Video Solution