doubtnut
India's Number 1 Education App

MATHS

BOOKS - NAGEEN MATHS (HINGLISH)

ARITHMETIC PROGRESSION

Solved Examples

1. The nth term of a sequence is $a_n = 2n + 3$. Find its first four terms.

Watch Video Solution

2. The nth term of a sequence is $a_n = n^2 + 5$. Find its first three terms.

A. $5, 9, 12$

B. $6, 8, 16$

C. $5, 7, 12$

D. $6, 9, 14$

Answer: D

Watch Video Solution

3. Fibonacci sequence is defined as follows :

$a_1 = a_2 = 1$ and $a_n = a_{n-2} + a_{n-1}$, where $n > 2$. Find third, fourth and fifth terms.

Watch Video Solution

4. A sequence is defined as follows :

$a_1 = 3, a_n = 2a_{n-1} + 1$, where $n > 1$. Where $n > 1$. Find $\frac{a_{n+1}}{a_n}$ for n = 1, 2, 3.

Watch Video Solution

5. Which of the following are A.P's ? If they form an A.P., find the common difference 'd' and write two more terms :

(i) 2, 4, 8, 16, ... (ii) $2, \frac{5}{2}, 3, \frac{7}{2}, \ldots$

(iii) -1.2, -3.2, -5.2, -7.2, ... (iv) $-\frac{1}{2}, -\frac{1}{2}, -\frac{1}{2}, -\frac{1}{2}, \ldots$

Watch Video Solution

6. For the following A.Ps, write the first term a and the common difference d $(i) 3, 1, -1, -3, ..$ $(ii) \frac{1}{3}, \frac{5}{3}, \frac{9}{3}, \frac{13}{3}, \ldots$

Watch Video Solution

7. Write first four terms of the A.P., when the first term a and the common difference 'd' are given as follows :

(i) a = 10, d =10 (ii) $a = -1, d = \frac{1}{2}$

(iii) a =4, d=-3 (iv) a = -2, d=0

Watch Video Solution

8. Find the 18th term of the A.P. 4, 7, 10, ...

Watch Video Solution

9. Find the 25th term of the A.P. 6, 10, 14, ...

Watch Video Solution

10. What is the common difference of an A P. in which $a_{21} - a_7 = 84$

Watch Video Solution

11. Which term of the AP : 3, 8, 13, 18, . . . , is 78?

Watch Video Solution

12. Find the number of terms in the following A.P. :

$18, 15\frac{1}{2}, 13. . \ -47.$

Watch Video Solution

13. Which term of the A.P. 90, 87, 84, ... is zero ?

Watch Video Solution

14. Is -150 a term of the A.P. $11, \ 8, \ 5, \ 2, \ \ldots$?

Watch Video Solution

15. If 2, a, b, c d, e, f and 65 form and A.P., find the value of e.

Watch Video Solution

16. How many three digit numbers are divisible by 7?

Watch Video Solution

17. Which term of the A.P. $10, 9\frac{1}{3}, 8\frac{2}{3} = -\frac{2}{3}, \ldots.$ is the first negative term ?

Watch Video Solution

18. The 17th term of an AP exceeds its 10th term by 7. Find the common difference.

Watch Video Solution

19. If the 3rd and the 9th terms of an AP are 4 and $\backslash\ 8$ respectively, which term of this AP is zero?

Watch Video Solution

20. The 26th, 11th and the last terms of an AP are, 0, 3 and $-\frac{1}{5}$,respectively. Find the common difference and the number of terms.

Watch Video Solution

21. Find the 20th term of the AP whose 7th term is 24 less than the 11th term, first term being 12.

Watch Video Solution

22. If the 9th term of an AP is zero, then prove that its 29th term is twice its 19th term.

Watch Video Solution

23. Find a, b and c such that the following numbers are in AP, a, 7, b, 23 and c.

Watch Video Solution

24. The nth term of a progression is (3n + 5). Prove that this progression is an arithmetic progression. Also find its 6th term.

(b) The nth term of a progression is (3 - 4n). Prove that this progression is an arithmetic progression. Also find its common difference.

(c) The nth term of a progression is $\left(n^2 - n + 1\right)$. Prove that it is not an A.P.

Watch Video Solution

25. Q. For what value of k will k+9, 2k-1 and 2k+7 are the consecutive terms of an A.P.

Watch Video Solution

26. For what value of n, are the with terms of two APs: 63, 65, 67, . . . and 3, 10, 17, . . . equal?

Watch Video Solution

27. Find how many integers between 200 and 500 are divisible by 8.

Watch Video Solution

28. If m times the mth term of an AP is equal to n times its nth term, then show that (m + n)th term of an AP is zero.

Watch Video Solution

29. If mth term of an AP is 1/n and its nth term is 1/m , then show that its (mn)th term is 1

Watch Video Solution

30. Find the 7th term from the end of the A.P. : 3,8,13,18,.....,98.

Watch Video Solution

31. If zeros of $x^3 - 3px^2 + qx - r$ are in A.P., then

Watch Video Solution

32. If x, y, z are real numbers satisfying the equation $25(9x^2 + y^2) + 9z^2 - 15(5xy + yz + 3zx) = 0$, then prove that x, y and z are in A.P.

View Text Solution

33. Gate receipts at the show of film " Baghbaan " amounted to Rs. 9,500 on the first night and showed a drop of Rs. 250 every succeeding night. If

the operational expenses of the show are Rs. 2,000 a day, find out on which night the show ceases to be profitable?

Watch Video Solution

34. Find the sum of the following A.P. 's :

(i) $2, 7, 12, \ldots.$ to 10 terms. (ii) $\frac{1}{15}, \frac{1}{12}, \frac{1}{10}, \ldots\ldots.$ to 11 terms.

Watch Video Solution

35. Find the sums given below : (i) $7 + 10\frac{1}{2} + 14 + \cdot\cdot + \dot{} 84$(ii) $34 + 32 + 30 + \cdot\cdot + \dot{} 10$(iii) $5 + (8) + (-11) + \cdot\cdot + \dot{} (230)$

Watch Video Solution

36. find the sum of n terms of the series $\left(4 - \frac{1}{n}\right) + \left(4 - \frac{2}{n}\right) + \left(4 - \frac{3}{n}\right) + \ldots\ldots\ldots.$

Watch Video Solution

37. Find the sum of the following series :

$5+(-41)+9+(-39)+13+(-37)+17+\ldots.+(-5)+81+(-$

Watch Video Solution

38. If $a=7$ and $a_{13}=35$, then find d and S_{13}.

Watch Video Solution

39. given: $a_3=15$,$S_{10}=125$, find d and a_{10}

Watch Video Solution

40. The first term of an AP is 5, the last term is 45 and the sum is 400.

Find the number of terms and the common difference.

Watch Video Solution

41. How many terms of the A.P.: 9,17,25,..... must be taken to give a sum of 636?

Watch Video Solution

42. Find the value of x if

$2 + 4 + 6 + \ldots + x = 650$

Watch Video Solution

43. Solve for x :

$5 + 13 + 21 + \ldots\ldots + x = 2139$

Watch Video Solution

44. How many terms of the A.P. $-6, -\frac{11}{2}, \quad -5 \ldots$are needed to give the sum -25?

A. $5, 20$

B. $5, 10$

C. $6, 12$

D. $6, 10$

Answer: A

Watch Video Solution

45. Find the sum of all odd numbers between 100 and 200.

Watch Video Solution

46. If $a_n = 3 - 4n$, then show that $a_1, a_2, a_3, \ldots$ form an AP. Also, find S_{20}.

Watch Video Solution

47. In an AP, If $S_n = 3n^2 + 5n$ and $a_k = 164,$ then find the value of k.

Watch Video Solution

48. If sum of first 6 terms of an AP is 36 and that of the first 16 terms is 256 , then find the sum of first 10 terms.

Watch Video Solution

49. The sum of the first n terms of an AP whose first term is 8 and the common difference is 20 is equal to the sum of first 2n terms of another AP whose first term is -30 and the common difference is 8. Find n.

Watch Video Solution

50. Show that the sum of an AP whose first term is a, the second term b and the last term c, is equal to $\frac{(a+c)(b+c-2a)}{2(b-a)}$.

Watch Video Solution

51. The pth and qth terms of an A.P. are x and y respectively. Prove that the sum of (p + q) terms is.

$\frac{p+q}{2}\left[x+y+\frac{x-y}{p-q}\right]$.

Watch Video Solution

52. Find the

(i) sum of those integers between 1 and 500 which are multiples of 2 as well as of 5.

(ii) sum of those integers from 1 to 500 which are multiples of 2 as well as of 5.

(iii) sum of those integers from 1 to 500 which are multiples of 2 or 5.

Watch Video Solution

53. If the sum of first m terms of an A.P. is the same as the sum of its first n terms, show that the sum of tis $(m+n)$ terms is zero.

Watch Video Solution

54. Sum of the first p, q and r terms of an A.P are a, b and c, respectively.Prove that $\frac{a}{p}(q-r)+\frac{b}{q}(r-p)+\frac{c}{r}(p-q)=0$

Watch Video Solution

55. The sum of first six terms of an arithmetic progression is 42. The ratio of its 10th term to its 30th term is 1:3. Calculate the first and the thirteenth term of the A.P.

Watch Video Solution

56. The ratio between the sum of first n terms of two A.P.'s are in the ratio (7n-5) : (5n+17). Find the ratio of their 10th terms.

Watch Video Solution

57. If the sum of first m terms of an A.P. be n and sum of first n terms be m, then show that the sum of its first (m+n) terms is -(m+n).

Watch Video Solution

58. Let the sum of n, 2n, 3n terms of an A.P. be S_1, $S_2$and S_3, respectively, show that $S_3 = 3(S_2 - S_1)$.

Watch Video Solution

59. The ratio of the sum of $mandn$ terms of an A.P. is $m^2 : n^2$. Show that the ratio of the mth and nth terms is $(2m - 1) : (2n - 1)$.

Watch Video Solution

60. Find the middle term of the sequence formed by all three-digit numbers which leave a remainder 3, when divided by 4. Also find the sum of all numbers on both sides of the middle terms separately

Watch Video Solution

61. An AP consists of 37 terms. The sum of the three middle most terms is 225 and the sum of the last three terms is 429. Find the AP

Watch Video Solution

62. Ramkali required Rs 2500 after 12 weeks to send her daughter to school. She saved Rs100 in first week and increased her weekly savings by Rs 20 every week. Find whether she will be able to send her daughter to school after 12 weeks. What value is generated in the above situation?

Watch Video Solution

63. The interior angles of a polygon are in arithmetic progression. The smallest angle is 120° and the common difference is 5° Find the number of sides of the polygon

Watch Video Solution

64. Let S_n denote the sum of n terms of an AP whose first term is a. If common difference d is given by $d = Sn - kS_{n-1} + S_{n-2}$, then k is :

Watch Video Solution

65. 25 trees are planted in a straight line 5 metre apart from each other. To water them the gardener must bring water for each tree separately from a well 10 metre from the first tree in line with the trees. The distance he will move in order to water all the trees beginning with the first if he starts from the well is :

Watch Video Solution

Watch Video Solution

66. Sum of first 25 terms in A.P. is 525, sum of next 25 terms is 725, what is the common difference?

Watch Video Solution

67. The ratio of the sum of n terms of two A.P.'s be $5(2n+1):(97-2n)$. Find (i) the ratio of their nth terms. Hence, find the ratio of their 16th terms. (ii) If first term and common difference of first A.P. are 3 and 4 respectively, find the second A.P.

Watch Video Solution

68. A child puts one five-rupee coin of her saving in the biggy bank on the first day. She increases her saving by one five-rupee coin daily. If the biggy bank can hold 190 coins of five-rupees in all, find the number of days she

can continue to put the five-rupee coins into it and find the total money she saved. Write your views on the habit of saving.

Watch Video Solution

69. Find the value of x for which $(x+2), 2x(2x+3)$ are three consecutive terms of A.P.

Watch Video Solution

70. Split 207 into three parts such that these are in A.P. and the product of the two smaller parts is 4623.

Watch Video Solution

71. The angles of a triangle are in A.P. The greatest angle is twice the least. Find all the angles

Watch Video Solution

72. The internal angles of quadrilateral are in A.P. and their common difference is 10°. Find them.

Watch Video Solution

73. There are m arithmetic means between 5 and -16 such that the ratio of the 7th mean to the (m-7)th mean is 1:4. Find the value of m.

View Text Solution

74. The digits of a positive integer, having three digits, are in A.P. and their sum is 15. The number obtained by reversing the digits is 594 less than the original number. Find the number.

Watch Video Solution

Problem From Ncert Exemplar

1. An AP consists of 50 terms of which 3rd term is 12 and the last term is 106. Find the 29th term.

Watch Video Solution

2. In the following A.P.'s, find the missing terms in the boxes.

In the following A.P.'s, find the missing terms in the boxes.

(i) 2, $\square$, 26

(ii) $\square$, 13, $\square$, 3

(iii) 5, $\square$, $\square$, $9\frac{1}{2}$

(iv) −4, $\square$, $\square$, $\square$, $\square$, 6

(v) $\square$, 38, $\square$, $\square$, $\square$, −22

View Text Solution

3. The sum of the 4th and 8th terms of an AP is 24 and the sum of the 6th and 10th terms is 44. Find the first three terms of the AP.

Watch Video Solution

4. If the 2nd term of an AP is 13 and 5th term is 25, what is its 7th term ?

A. 30

B. 33

C. 37

D. 38

Answer: B

Watch Video Solution

5. If the first term of an AP is -5 and the common difference is 2, then the sum of the first 6 terms is

A. 0

B. 5

C. 6

D. 15

Answer: A

Watch Video Solution

6. The taxi fare after each km, when the fare is Rs. 15 for the first km and Rs 8 for each additional km, does not form an AP as the total fare (in Rs.) after each km is $15, 8, 8, 8, \ldots$ Is the statement true? Give reasons.

Watch Video Solution

7. The 26th, 11th and the last terms of an AP are, 0, 3 and $-\frac{1}{5}$,respectively. Find the common difference and the number of terms.

Watch Video Solution

8. If the nth terms of the two AP's 9, 7, 5, ... and 24, 21, 18, ... are the same, then find the value of n. Also, that term.

Watch Video Solution

9. The first term of an AP is -5 and the last term is 45. If the sum of the terms of the AP is 120, then find the number of terms and the common difference.

Watch Video Solution

10. The sum of the first five terms of an AP and the sum of the first seven terms of theits first twenty terms.same AP is 167. If the sum of the first ten terms of this AP is 235, find the sum of first twenty terms

Watch Video Solution

11. The eighth term of an AP is half its second term and the eleventh term exceeds one-third of its fourth term by 1. Find the 15th term.

Watch Video Solution

12. A sum of Rs 700 is to be used to give seven cash prizes to students of a school for their overall academic performance. If each prize is Rs 20 less than its preceding prize, find the value of each of the prizes.

Watch Video Solution

13. A contract on construction job specifies a penalty for delay of completion beyond a certain date as follows: Rs 200 for the first day, Rs 250 for the second day Rs 300 for the third day, etc., the penalty for each succeeding day being Rs 50 more

Watch Video Solution

14. For the AP $-3, \ -7, \ -11, \ldots$ can we find directly $a_{30} - a_{20}$ without actually finding a_{30} and a_{20} ? Give reason for your answer.

Watch Video Solution

15. Find the sum of two middle terms of the AP $-\frac{4}{3}, -1, -\frac{2}{3}, -\frac{1}{3}, \ldots, 4\left(\frac{1}{3}\right)$

Watch Video Solution

16. The ratio of the 11th term to the 18th term of an AP is $2:3$. Find the ratio of the 5th term to the 21st term and also the ratio of the sum of the first five terms to the sum of the first 21 terms.

Watch Video Solution

17. Jaspal Singh repays his total loan of Rs. 118000 by paying every month starting with the first installment of Rs. 1000. If he increases the installment by Rs. 100 every month, what amount will be paid by him in the 30th installment? What amount of loan does he still have to pay after the 30th installment?

Watch Video Solution

18. An AP consists of 37 terms. The sum of the three middle most terms is 225 and the sum of the last three terms is 429. Find the AP

Watch Video Solution

19. Find the sum of all the 11 terms of an AP whose middle most term is 30.

Watch Video Solution

20. The students of a shool decided to beautifly the school on the annual day by fixing colourful flags on the straight passage of the school. They have 27 flags to be fixed at intervals of every 2 m. The flags are stored at the position of the middle most flag. Ruchi was given the responsibility of placing the flags.

Ruchi kept her books where the flags wer stored. She could carry only one flag at a time. How much distance she did cover in completing this job

and returning back to collect her books ? What is the maximum distance she travelled carrying a flag ?

Watch Video Solution

Exercise 5 A

1. The nth term of a sequence in defined as follows. Find the first four terms :

(i)

$a_n = 3n + 1 \quad (ii) a_n = n^2 + 3 \quad (iii) a_n = n(n+1) \quad (iv) a_n = n + \frac{1}{n}$

Watch Video Solution

2. The nth term of a sequence is (3n-7). Find its 20th term.

$\text{second term} = T_2 = 2 \times 2 + 3 = 7$

$\text{Third term} = T_3 = 2 \times 3 + 3 = 9$

Fourth term $= T_4 = 2 \times 4 + 3 = 11$

$\therefore$ First four terms of the sequence are 5, 7, 9, 11.

Watch Video Solution

3. Some sequences are defined as follows. Find their first four terms :

(i)

$a_1 = a_2 = 2, a_n = a_{n-1} - 1, n > 2 \quad (ii) a_1 = 3, a_n = 3a_{n-1}, n > 1$

Watch Video Solution

4. A sequence is defined by $a_n = n^3 - 6n^2 + 11n - 6$. Show that the first three terms of the sequence are zero and all other terms are positive.

Watch Video Solution

5. A sequence is defined as follows :

$a_a = 4, a_n = 2a_{n-1} + 1, n > 2$, find $\frac{a_{n+1}}{a_n}$ for n=1, 2, 3.

Watch Video Solution

Exercise 5 B

1. Which of the following are A.P.'s ? If they form an A.P., find the common difference 'd' and write three more terms :

$(i) -10, -6, -2, 2, \ldots.$ $(ii) 3, 3+\sqrt{2}, 3+2\sqrt{2}, 3+3\sqrt{2}, \ldots$

$(iii) 0, -4, -8, -12, \ldots.$ $(iv) a, 2a, 3a, 4a, \ldots.$

(v) $\sqrt{3}, \sqrt{6}, \sqrt{9}, \sqrt{12}, \ldots.$

Watch Video Solution

2. For the following A.P.'s , write the first term and common difference :

(i) 2, 5, 8, 11, ... (ii) -5, -1, 3, 7, ...

(iii) 0.6, 1.7, 2.8, 3.9, ... (iv) 5, 2, -1, -4, ...

Watch Video Solution

3. Write first four terms of the A.P., when the first term 'a' and the common difference 'd' are given as follows :

(i) a=5, d=3 (ii) a=-2, d=4

(iii) a=2, $d = \frac{-3}{2}$ (iv) a=-3, d=1

Watch Video Solution

4. (a) Find the 10th term of the progression 1 + 3 + 5 +7+ ...

(b) Find the 7th term of the progression 80 + 77 +74+ ...

(c) Find the 22nd term of the progression $7\frac{3}{4} + 9\frac{1}{2} + 11\frac{1}{4} + \ldots$

(d) Find the nth term of the progression - 5 - 3 - 1 + 1 +...

Watch Video Solution

5. (i) Which term of the A.P. 4, 8, 12, ... Is 76?

(ii) Which term of the A.P. 36, 33, 30, ... is zero?

(iii) Which term of the A.P. $\frac{3}{4}, 1, \frac{5}{4}, \ldots\ldots$ is 12?

Watch Video Solution

6. (i) Find the number of terms in the A.P.

8, 12, 16, ...124

(ii) Find the number of terms in the A.P.

75, 70, 65, ...15

Watch Video Solution

7. (i) How many number of two digits are divisible by 3 ?

(ii) How many numbers of three digits are divisible by 9?

Watch Video Solution

8. (i)Which term of the A.P. $4, 3\frac{5}{7}, 3\frac{3}{7}, \ldots.$ is the first negative term?

(ii) Which term of the progression $20, 19\frac{1}{2}, 18\frac{1}{2}, 17\frac{3}{4}, \ldots.$ is the first

negative term?

Watch Video Solution

9. The 18th term of an A.P. exceeds its 12th term by 24. Find the common difference.

Watch Video Solution

10. Is 313, a term of the A.P. 5, 10, 15, ... ?

Watch Video Solution

11. (i) The 3rd and 19th terms of an A.P. are 13 and 17 respectively. Find its 10th term. (ii) The 5th and 8th terms of an A.P. are 56 and 95 respectively. Find its 25th term.

Watch Video Solution

12. (i) 6 times the 6th term of an A.P. is equal to 10 times the 10th term. Prove that its 16th term will be zero.

(ii) 10 times the 10th term of an A.P. is equal to 15 times its 15th term. Find its 25th term.

Watch Video Solution

13. If $(m+1)^{th}$ term of an A.P. is twice the $(n+1)^{th}$ term, prove that $(3m+1)^{th}$ term is twice the $(m+n+1)^{th}$ term.

Watch Video Solution

14. Which term of the arithmetic progression $5, 15, 25, \cdot$ will be 130 more than its $31st$ term?

Watch Video Solution

15. Find the value of k if $k+1, 2k+1$ and $k+7$ are in A.P.. Also find the next two terms of the A.P.

Watch Video Solution

16. Determine k, so that $K^2+4k+8, 2k^2+3k+6$ and $3k^2+4k+4$ are three consecutive terms of an AP.

Watch Video Solution

17. If pth,qth and rth terms of an A.P. are a, b, c respectively, then show that (i) a(q-r)+b(r-p)+c(p-q)=0

Watch Video Solution

18. The sequence $p_1, p_2, p_3, \ldots$ satisfies the relation $2p_n = p_{n-1} + p_{n+1}$ where $n > 1$. Given that $p_5 = 26$ and $p_7 = 38$, then find the value of

$p_{50} + p_{90}$.

Watch Video Solution

19. (i) The nth term of a progression is 2n+1. Prove that it is an A. P. Also find its 5th term.

(ii) The nth term of a progression is linear expansion in 'n' . Show that it is an A.P.

(iii) The nth term of a progression is $\left(n^2 + 1\right)$. Show that it is not an A.P.

Watch Video Solution

20. (i) Find the 10th term from the end of the A.P.

82, 79, 76, ... , 4

(ii) Find the 16th term from the end of the A.P.

3, 6, 9, ... 99

Watch Video Solution

21. In a flower bed, there are 51 plants in the first row, 48 plants in the second row, 45 plants in the third row and so on. There are 12 plants in the last row. How many rows are there in the flower bed?

Watch Video Solution

22. Subba Rao started work in 1995 at an annual salary of Rs 5000 and received an increment of Rs 200 each year. In which year did his income reach Rs 7000?

Watch Video Solution

23. The salary of Karishma increases by Rs. 1000 every three months. If her present salary is Rs. 20000 per month, what will be her salary (per month) after 4.5 years from now?

Watch Video Solution

Exercise 5 C

1. Find the sum of the following A.P.'s :

(i) $3, 8, 13, \ldots.$ to 20 terms. (ii) $1, 4, 7, \ldots\ldots\ldots$ to 50 terms.

(iii) $8, 5, 2, \ldots.$ to 25 terms. (iv) $(a+b), (2a+3b), (3b+5b), \ldots\ldots.$ to n terms.

Watch Video Solution

2. Find the sum given below :

$(i) 3+6+9+\ldots.+96 \quad (ii) 2+4+6+\ldots.+50$

Watch Video Solution

3. In an A.P. :

(i) given $a=5, d=3, a_n=50$, find n and S_n.

(ii) given $a=2, d=8, S_n=90$, find n and a_n.

(iii) given $a = 3, n = 8, S_n = 192$, find d.

(iv) given $l = 28, S = 144, n = 9$, find a.

Watch Video Solution

4. How many terms of the A.P. $22, 26, 30, \ldots$ has the sum 400?

Watch Video Solution

5. How many terms of the A.P. $54, 51, 48, \ldots$ has the sum 513 ? Explain the double answer.

Watch Video Solution

6. Find the value of 'x' if

(i) $1 + 6 + 11 + \ldots + x = 189$

$(ii) 1 + 1 + 4 + 7 + 10 + \ldots + x = 287$

Watch Video Solution

7. (i) Find the sum of first 200 even natural numbers.

(ii) Find the sum of all numbers lying between 201 and 424 which are divisible by 5.

(iii) Find the sum of all numbers from 1 to 200 which are divisible by either 2 or 3.

Watch Video Solution

8. Find the sum of n terms of an A.P. whose nth term is (2n+1).

Watch Video Solution

9. The sum of n terms of a series is n(n+1) . Prove that it is an A.P. also find its 10th term.

Watch Video Solution

10. The sum of n terms of a series is $\left(3n^2 + 2n\right)$. Prove that it is an A.P.

Watch Video Solution

11. The sum of first 5 terms and first 15 terms of an A.P. are equal. Find the sum of its first 20 terms.

Watch Video Solution

12. The sum of first 8 terms and first 24 terms of an A.P. are equal. Find the sum of its 32 terms.

Watch Video Solution

13. The sum of15 terms of an A.P. is zero and its 4th term is 12. Find its 14th term.

Watch Video Solution

14. The sum of first 8 terms of an A.P. is 64 and that of first 15 terms is 225. Find the sum of its first 17 terms.

Watch Video Solution

15. Find the sum of first 24 terms of the A.P. $a_1, a_2, a_3, ,$ if it is know that $a_1 + a_5 + a_{10} + a_{15} + a_{20} + a_{24} = 225.$

Watch Video Solution

16. The first term, last term and common difference of an A.P. are respectively a, b and 1. Prove that the sum of this A.P. is $\frac{1}{2}(a+b)(1-a+b).$

Watch Video Solution

17. If S_n denotes the sum of first n terms of an AP, then prove that $S_{12} = 3(S_8 - S_4)$.

Watch Video Solution

18. Yasmeen saves Rs. 32 during the first month, Rs. 36 in the second month and Rs. 40 in the third month. If she continues to save in this manner, in how many months will she save rS. 2000?

Watch Video Solution

19. The sum of the first five terms of an A.P. and the sum of the first seven terms of the same A.P. is 167. If the sum of first 10 terms of this A.P. is 235, find the sum of its first twenty terms.

Watch Video Solution

20. 200 logs are stacked in such a way that there are 20 logs in the bottom row, 19 in the next row, 18 in the next row and so on. In how many rows, 200 logs are placed and how many logs are there in the top row?

Watch Video Solution

21. The ratio of the sum of n terms of two A.P. s is $(7n+1):(4n+27)$. Find the ratio of their mth terms.

Watch Video Solution

22. If the sum of first 7 terms of an A.P. is 49 and that of its 17 terms is 289, find the sum of first n terms of the A.P.

Watch Video Solution

23. The famous mathematician associated with finding the sum of the first 100 natural numbers is

Watch Video Solution

24. If S_1 is the sum of an AP of 'n' odd number of terms and S_2 be the sum of the terms of series in odd places of the same AP then $\frac{S_1}{S_2}$ =

Watch Video Solution

Exercise 5 D

1. Find the arithmetic mean of the following :

(i) 8 and 16 (ii) -6 and 14 (iii) x+y and x-y (iv) $(x+y)^2$ and $(x-y)^2$

Watch Video Solution

2. If k+2, 2k-5 and k+8 are in A.P., find the value of k.

Watch Video Solution

3. Find three numbers in A.P. whose sum is 12 and product is 48.

Watch Video Solution

4. Find three numbers in A.P. whose sum is 21 and the product of last two numbers is 63.

Watch Video Solution

5. Find three numbers in A.P. whose sum is 9 and the sum of their squares is 35.

Watch Video Solution

6. The internal angles of a triangle are in A.P. . If the smallest angle is 45°, find the remaining angles.

Watch Video Solution

7. Find 4 numbers in A.P. whose sum is 4 and sum of whose squares is 84.

Watch Video Solution

8. Find 4 numbers in A.P. such that the sum of first and fourth number is 14 and the product of second and third number is 45.

Watch Video Solution

9. Between 1 and 31 are inserted m arithmetic mean so that the ratio of the 7th and $(m-1)th$ means is 5:9. Find the value of m.

Watch Video Solution

10. Divide 56 in four parts in A.P. such that the ratio of the product of their extremes (1st and 4th) to the product of means (2nd and 3rd) is 5:6.

A. $10, 12, 16, 20$

B. $8, 10, 16, 20$

C. $8, 12, 18, 20$

D. $8, 12, 16, 20$

Answer: D

Watch Video Solution

Revision Exercise Very Short Answer Questions

1. For what value of k, the terms 2k-1, 7 and 3k are in A.P.?

Watch Video Solution

2. The first term and common difference of an A.P. are 3 and -2 respectively . Find its 6th term.

Watch Video Solution

3. Write the next two terms of the A.P. : 3, -1, -5, ...

Watch Video Solution

4. Write the next four terms of the series $\sqrt{8}, \sqrt{18}, \sqrt{32}$.....

Watch Video Solution

5. Which term of the a.P. : $24, 20, 16, \ldots.$ is zero?

Watch Video Solution

6. If $k+3$, $5k-1$ and $3k+2$ are in A.P., find the value of k.

Watch Video Solution

7. Find the sum of first 10 even natural numbers.

Watch Video Solution

8. Find the sum of first 15 odd natural numbers.

Watch Video Solution

9. Find the mean of -12 and 28.

Watch Video Solution

10. If the nth term of an A.P. is (3-7n), find its 10th term.

Watch Video Solution

Revision Exercise Short Answer Questions

1. Find the sum of first n natural numbers.

Watch Video Solution

2. Find the sum of first n term of the A.P., whose nth term is given by (2n+1).

Watch Video Solution

3. Find the 10th term from the end of the A.P. .

5+9+13...+93.

Watch Video Solution

4. Find the sum of the 4th term and 9th term of the A.P..

3+8+13+18+.... .

Watch Video Solution

5. Find three numbers in A.P., whose sum is 15 and product is 80.

Watch Video Solution

6. Find four numbers in A.P. whose sum is 28 and the sum of whose squares is 216.

Watch Video Solution

7. For what value of n and the nth terms of the following two A.Ps the same? $1, 7, 13, 19,$ (ii) $69, 68, 67,$

Watch Video Solution

8. Which term of the A.P.: $33, 30, 27, . .$ is the first negative term?

Watch Video Solution

9. Find the $11^{th}$from the last term (towards the first term) of the AP : $10, \ 7, \ 4, \ \cdots, \ 62.$

Watch Video Solution

Revision Exercise Long Answer Question

1. The sum of four consecutive numbers in A.P. is 32 and the ratio of the product of the first and last term to the product of two middle terms is 7:15. Find the number

Watch Video Solution

2. How many terms of the AP $-15, \ -13, \ -11, \ldots$ are needed to make the sum -55 ?

Watch Video Solution

3. The eighth term of an AP is half its second term and the eleventh term exceeds one-third of its fourth term by 1. Find the 15th term.

Watch Video Solution

4. The houses of a row are numbered consecutively from 1 to 49. Show that there is a value of x such that the sum of the numbers of the houses preceding the house numbered x is equal to the sum of the numbers of the houses following it. Find this va

Watch Video Solution

5. The first and the last terms of an A.P. are 4 and 81 respectively . If the common difference is 7, how many terms are there in the A.P. and what is their sum?

Watch Video Solution