doubtnut
India's Number 1 Education App

MATHS

BOOKS - NAGEEN MATHS (HINGLISH)

PROBABILITY

Solved Examples

1. In any situation that has only two possible outcomes, each out come will have probability $\frac{1}{2}$. Find whether it is true or false.

Watch Video Solution

2. A marble is choosen at random from 6 marbles numbered 1 to 6. Find the probability of getting a marble having number 2 and 6 on it.

A. $\frac{1}{3}$

B. 1

C. 0

D. $\frac{2}{3}$

Answer: C

Watch Video Solution

3. A marble is chosen at random from 6 marbles numbered 1 to 6. Find the probability of getting a marble having number 2 or 6 on it.

A. $\frac{1}{3}$

B. $\frac{2}{3}$

C. $\frac{1}{4}$

D. $\frac{1}{5}$

Answer: A

Watch Video Solution

4. A fair coin is tossed

(i) List the sample space.

(ii) What is p (head), the probability that a head will appear?

(iii) What is p (tail) ?

Watch Video Solution

5. A fair die is tossed. List the sample space. State the probability of the event :

(i) a number less than 3 appears

(ii) a number greater than 3 appears

(iii) a number greater than or equal to 3 appears

Watch Video Solution

6. Two dice are thrown simultaneously. Find the probability of getting :

(i) an even number as the sum

(ii) an even number as the product

(iii) the sum as a prime number

(iv) a total of at least 10

(v) a doublet.

Watch Video Solution

7. (i) A die is thrown once. Find the probability of getting : (a) a prime number (b) a number between 3 and 6 (c) a number greater than 4 (d) a number at most 4 (e) a factor of 6.

Watch Video Solution

8. A standards deck of 52 cards is shuffled. Ritu draws a single card from the deck at random. What is the probability that the card is a jack ?

Watch Video Solution

9. A bag contains 5 black, 7 red and 3 white balls. A ball is drawn from the bag at random. Find the probability that the ball drawn is :

(i) red (ii) black or white (iii) not black.

Watch Video Solution

10. The probability of selecting a rotten apple randomly from a heap of 900 apples is 0.18. What is the number of rotten apples in the heap?

Watch Video Solution

11. In a class, there are 18 girls and 16 boys. The class teacher wants to choose one for class

monitor. What she does she writes the name of each on a card and puts them into a basket and mixes throoughly? A child is asked to pick up on card from the basket. What is the probability that the name written on the card is (i) the name of a girl? (ii) the name of a boy? (iii) the name of topper student of the class? (iv) not "Shiv Kumar" who is the son of Principal of this school?

Watch Video Solution

12. One card is drawn from a well-shuffled deck of 52 cards. Find the probability of drawing :

(i) an ace (ii) 2 of spades (iii) 10 of a black suit.

Watch Video Solution

13. Tickets are numbered from 10 to 60. A ticket is drawn at random. Find the probability that number drawn on the card is

(i) a ticket numbered from 22 to 38

(ii) a prime number

(iii) divisible by 3

(iv) divisible by 3 and 2 both .

Watch Video Solution

14. A box contains 90 discs which are numbered from 1 to 90. If one disc is drawn at random from the box, find the probability that it bears (i) a two-digit number, (ii) a number divisible by 5.

Watch Video Solution

15. A game of chance consists of spinning an arrow which is equally likely to come to rest pointing to all of the numbers 1, 2, 3, ...,12. What is the probability that it will point to (i) 10 (ii) an odd number (iii) a number which is multiple of 3?

Watch Video Solution

16. Tickets numbered from 1 to 20 are mixed up together and then a ticket is drawn at

random. What is the probability that the ticket has a number which is a multiple of 3 or 7?

Watch Video Solution

17. A bag contains 15 white balls and some black balls. If the probability of drawing a black ball is thrice that of a white ball, find the number of black balls in the bag.

A. 40

B. 45

C. 15

D. 60

Answer: B

Watch Video Solution

18. The king, queen and jack of clubs are removed from a deck of 52 playing cards and then well shuffled. One card is selected from the remaining cards. Find the probability of

getting (i) a heart (ii) a king (iii) a club (iv) the 10 of hearts.

Watch Video Solution

19. Find the probability of having 53 Tuesdays in a :

(i) non-leap year (ii) leap year.

Watch Video Solution

20. From a pack of 52 cards, a black jack, a red queen and two black kings were removed. A card was then drawn from the remaining pack at random. Find the probability that the card drawn is :

(i) a black card (ii) a king (iii) a red queen.

Watch Video Solution

21. It is known that a box of 600 electric bulbs contains 12 defective bulbs. One bulb is taken

out at random from this box. What is the probability that it is a non-defective bulb?

A. $.84$

B. $.86$

C. $.96$

D. $.98$

Answer: D

Watch Video Solution

22. Two customers are visiting a particular shop in the same week (Monday to Saturday). Each is equally likely to visit the shop on any day as on another day. What is the probability that both will visit the shop on (i) the same day (ii) different days (iii) consecutive day ?

Watch Video Solution

23. Frorn a pack of 52 playing cards all cards whose numbers are multiples of 3 are

removed. A card is now drawn at random. What is the probability that the card drawn is

(i) a face card (King, Jack or Queen) ?

(ii) an even numbered red card ?

Watch Video Solution

24. Two different dice are thrown simultaneously. What is the probability that the sum of two number appearing on the top of dice is.

(i) 9 (ii) 10 (iii) at least 10 (iv) 13 (v) less than or

equal 12

(vi) a multiple of 2 on one die and a multiple of 3 on the other die ?

Watch Video Solution

25. Find the probability of getting 52 Sundays in a leap year.

Watch Video Solution

26. If a number x is chosen at random from the number $-2, -1, 0, 1, 2.$ What is the probability that $x^2 < 2$?

Watch Video Solution

27. A circle with radius 10 cm is drawn somewhere on a rectangular piece of paper of dimensions $40cm \times 30cm.$ This paper is kept horizontally on table top and a point is marked on the rectangular paper without

seeing towards it. Find the probability that it will marked outside the circle. $\left(\text{Take } \pi = \frac{22}{7}\right)$

Watch Video Solution

28. A square dart board is placed in the first quadrant from $x = 0$ to $x = 6$ and $y = 0$ to $y = 6$. A triangular region on the dart board is enclosed by y = 2, x = 6 and y = x. Find the probability that a dart that randomly hits the

dart board will land in the triangular region formed by the three lines.

Watch Video Solution

29. Peter throws two different dice together and finds the product of the two numbers obtained. Rina throws a die and squares the number obtained. Who has the better chance to get the number 25?

Watch Video Solution

Problems From Ncert Exemplar

1. A box contains 90 discs which are number from 1 to 90 . If one disc is drawn at random form the box, find the probility that it bears:

(i) a two-digits number

(ii) a perfect square number

(iii) a numbre divisible by 5.

Watch Video Solution

2.

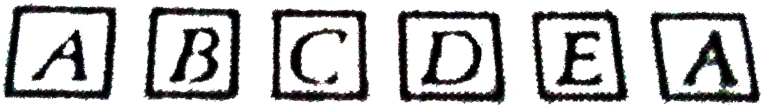

A child has die whose six faces show the letters as given below:

The die is thrown once. What is the probability of getting (i) A, (ii) D?

Watch Video Solution

3.

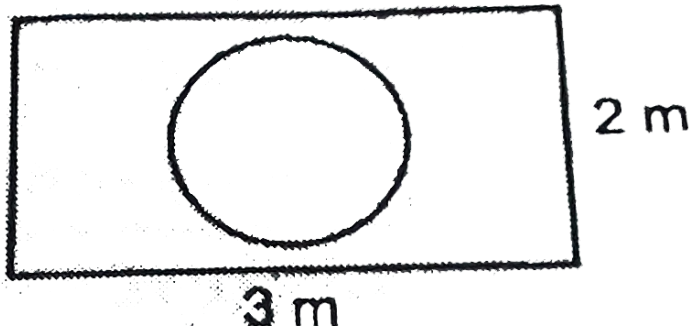

Suppose you drop a die at random on the rectangular region shown in figure. What is the probability that it will land inside the circle

with diameter 1 m?

Watch Video Solution

4. A die is numbered in such a way that its face shown the number 1,2,2,3,3,6. It is thrown two times and the total score in two throw is noted. Complete the following table which gives a few values of the total score on the

throws:

Number in second throw \ Number in first throw	1	2	2	3	3	6
1	2	3	3	4	4	7
2	3	4	4	5	5	8
2					5	
3						
3			5			9
6	7	8	8	9	9	12

What is the probbility that the total score is () even, (ii) at least 6 ?

Watch Video Solution

5. Two dice are throw at the same time and the product of the numbers appearing on them is noted. Find the probability that the product is less than 9.

Watch Video Solution

6. Two dice are numbered 1,2,3,4,5,6 and 1,1,2,2,3,3 respectively. They are thrown and the sum of the numbrees of them is noted. Find the probability of getting each sum from 2 to 9 separately.

Watch Video Solution

7. A child's game has 8 triangles of which 3 are blue and rest are red and 10 square of which of 6 are blue and rest are red. One piece is lost a random. Find the probability that it is a :

(i) triangle

(ii) square

(iii) Square of blue color

(iv) triangle of red color.

Watch Video Solution

8. In a game the entry fee is ₹5. The game consists of tossing coins 3 times. If one or two heads show, Sweta gets her entry fee back. If she throws 3 head, she receivers double entry fees. Otherwise she will lose. For tossing a coin three times, find the probability that she.

(i) loses the entry fee

(ii) gets double entey fee

(iii) just gets her entry fee.

Watch Video Solution

9. A bag contains 24 balls of which x are red $2x$ are white and $3x$ are blue . A ball is selected at random. What is the probability that it is (i) not red (ii)white ?

Watch Video Solution

10. A lot consists of 48 moblie phone of which 42 are good , 3 have only minor defects and 3 have major defect. Varnika will buy a phone , if it is good but the trade will only buy a moblie if it has no mojar defect.One Phone is selected

at random from the lot what is probability that it is .

(i) acceptable to Varnika ?

(ii) acceptable to trade ?

Watch Video Solution

Exercise

1. Find the probability of getting head in a toss of one coin:

Watch Video Solution

2. A bag contains a red ball, a blue ball and a yellow ball, all the balls being of the same size. Nayan takes out a ball from the bag. What is the probability that he takes out :

(i) yellow ball (ii) red ball (iii) blue ball?

Watch Video Solution

3. A bag contains 3 white, 5 black and 2 red balls all of the same shape and size. A ball is drawn frotn the bag without looking into it,

find the probability that the ball drawn is :

(i) a black ball (ii) not a red ball.

Watch Video Solution

4. Two coins are tossed simultaneously. Find the probability of getting:

(i) exactly 1 head (ii) at most 1 head (iii) at least 1 head.

Watch Video Solution

5. Shalu buys a fish from a shop for her aquarium. The shopkeeper takes out one fish at random from a tank containing 5 male fish and 8 female fish. What is the probability that the fish taken out is a male fish?

Watch Video Solution

6. In a single throw of a die, find the probability of getting a number :

(i) greater than 2 (ii) less than or equal to 2 (iii) not greater than 2.

Watch Video Solution

7. A letter of English alphabet is chosen, at random. Determine the probability that the chosen letter is a consonant.

A. $\frac{21}{26}$

B. $\frac{5}{26}$

C. $\frac{1}{26}$

D. $\frac{11}{26}$

Answer: A

Watch Video Solution

8. If the probability of Sayna winning a badminton match is 0.81, what is the probability of her losing the match?

Watch Video Solution

9. Two friend were born in the same year, what is the probability that they have :

(i) same birthday (ii) different birthday.

Watch Video Solution

10. In a single throw of a die find the probability that the number :

(i) will be an even number (ii) will not be an even number

(iii) will be an odd number.

Watch Video Solution

11. It is known that a box of 200 electric bulbs contains 16 defective bulbs. One bulb is taken out at random from the box. What is the probability that the bulb drawn is (i) defective, (ii) non-defective?

Watch Video Solution

12. If A and B are two complementary events, then what is the relation between P(A) and

P(B).

Watch Video Solution

13. 17 cards numbered 1,2,3....., 17 are put in a box and mixed thoroughly. One person draws a card from the box. Find the probability that the number on the card is: odd (ii) a prime (iii) divisible by 3 divisible by 3 and 2 both

Watch Video Solution

14. Which of the following cannot be the probability of an event :

(i) $\frac{3}{5}$ (ii) 2.7 (iii) 43% (iv) -0.6

(v) -3.2 (vi) 0.35?

Watch Video Solution

15. A bag contains 3 red balls and 5 black balls. A ball is drawn at random fret the bag. What is the probability that the ball drawn is (i) red? (ii) not red?

Watch Video Solution

16. In a family of 3 children the probability of having at least one boy is

Watch Video Solution

17. A bag contains 6 red, 5 black and 4 white balls. A ball is drawn from the bag at random. Find the probability that the ball drawn is :

(i) white (ii) red (iii) not black (iv) red or white.

Watch Video Solution

18. A book contains 85 pages. A page is chosen at random. What is the probability that the sum of the digits on the page is 8?

Watch Video Solution

19. Which of the following cannot be the probability of an event : (A) $\frac{2}{3}$ (B) -1.5 (C) 15% (D) 0.7

Watch Video Solution

20. Two dice are thrown at the same time. Write down the possible outcomes. Find the probability of getting the sum of two numbers appearing on the top of the dice as :

(i) 13 (ii) less than 13 (iii) 10 (iv) less than 10.

Watch Video Solution

21. In a musical chairs game, a person has been advised to stop playing the music at any time within 40 seconds after its start. What is the

probability that the music will stop within the first 15 seconds?

Watch Video Solution

22. The probability of selecting a red ball at random from a jar that contains only red, blue and orange balls is $\frac{1}{4}$ The probability of selecting a blue ball at random from the same jar is $\frac{1}{3}$ If the jar contains 10 orange balls, find the total number of balls in the jar.

Watch Video Solution

23. A bag contains 18 balls out of which x balls are red.

(i) If one ball is drawn at random from the bag what is the probability that it is not red?

(ii) If two more red balls are put in the bag, the probability of drawing a red ball will be $\frac{9}{8}$ times the probability of drawing a red ball in the first case. Find the value of x.

Watch Video Solution

24. From a well shuffeled deck of 52 cards, one card is drawn. Find the probability that the card drawn is (i) a face card (ii) not a face card (iii) a queen of black colour (iv) a card with nurnbcr 5 or 6 (v) a card with number less than 8 (vi) a card with number between 2 and 9.

Watch Video Solution

25. All the three face cards of spades are removed from a well shuffled pack of 52 cards A card is then drawn at random from the remaining pack. Find the probability of getting : (i) a black face card (ii) a queen (iii) a black card.

Watch Video Solution

26. Find the probability that the month of January may have 5 Mondays in (i) a leap year

(ii) a non-leap year.

Watch Video Solution

27. Find the probability that the month of February may have 5 Wednesdays in (i) a leap year (ii) a non-leap year.

Watch Video Solution

28. A jar contains 24 marbles, some are green and others are blue. If a marble is drawn at

random from the jar, the probability that it is green is $\frac{2}{3}$. Find the number of blue marbles in the jar.

Watch Video Solution

29. Offices in Delhi are open for five days in a week (Monday to Friday). Two employees of an office remain absent for one day in the same particular week. Find the probability that they remain absent on (i) the same day (ii) consecutive day (iii) different days.

Watch Video Solution

Revision Exercise Very Short Answer Short Answer Questions

1. A card is darw from a pack of 100 cards numbered 1 to 100. Find the probabilty of drawing a number which is a perfect square.

Watch Video Solution

2. A die is thrown once. Find the probabilty of getting:

(i) an odd number (ii) a number between 2 and 6.

Watch Video Solution

3. In a badminton match beteen Salin and Formcis the probability of wining of Salim is 0.58 . Find the prbabilitu of (i) not wining of Salim (ii) wining of Fromcis.

Watch Video Solution

4. In a single throw of a die, find the probability of getting.

(i) a prime number

(ii) an even number

(iii) an even prime number

Watch Video Solution

5. A card is drawn from a pack of 52 cards. Find the probaility that the card drawn is

(i) a red card (ii) a black card .

(iii) ace of diamonf (iv) a queen or a jack.

Watch Video Solution

6. In a bundle of 50 shirts, 44 are good, 4 have minor defects and 2 have major defects. What is the probability that :

(i) it is acceptable to a trader who accepts only a good shirt .

(ii) it is acceptable to a trader who reject only a shirt with major defects ?

Watch Video Solution

7. If $P(E) = 0.34$, find P(not E).

A. 0.34

B. 0.66

C. 1

D. 0

Answer: B

Watch Video Solution

8. A bag contains 100 identical marble stones which are numbered form 1 to 100. If one stone is a drawn at random from the bag, find the probability that it bears (i) a number divisible by 4 or 5 ,(ii) a number divisible by 4 and 5.

Watch Video Solution

9. A game consists fo spining an arrow which come to rest pointing at one of the number

1,2,3,4,5,6,7,8,9, 10,11,12. Find the probability that the point at (i) a prime number, (ii) a number less than or equal to 9, (iii) a number between 3 and 11.

Watch Video Solution

10. Two dice are throw simultaneously . Find the probability that (i) both dice show the same number, (ii) the product of the numbers on the dice is 8, (iii) the total of the numbers on the dice is greater than 9.

Watch Video Solution

11. A book contains 32 pages. A page is chosen at random. What is the probability that the sum of the digits on the page is :

(i) divisible by 2

(ii) divisible by 3.

(iii) divisible by 5

(iv) divisible by 2 or 3 or 5

(v) divisible by 2, 3 and 5 ?

Watch Video Solution

12. Write the probability of an impossible event.

Watch Video Solution

13. Write the probability of a surve event.

Watch Video Solution

14. Can it be the probability of any event as $\frac{5}{3}$?

A. yes

B. no

C. may or may not be

D. can not say anything

Answer: B

Watch Video Solution

15. A bag contains red, white bule balls. Write the sum of P (red), P (white) and P (bule) balls.

Watch Video Solution

16. A bag constains white, black and red ball only. A ball is draw at random form the bage. If the probability of getting a white balls is $\frac{3}{10}$ and that of a black ball is $\frac{2}{5}$ then find the probability of getting a red ball. If the bag contains 20 black balls, find the total number of balls in the bag.

Watch Video Solution