doubtnut
India's Number 1 Education App

BIOLOGY

BOOKS - CENGAGE BIOLOGY (HINGLISH)

ECOSYSTEM

Exercise Choose The Correct Option

1. Which is not true regarding ecosystem?

A. Self-sufficient unit.

B. Cyclic exchange of materials between living beings and environment

C. Only requirement is input of energy.

D. Characterized by a major vegetation type.

Answer: D

Watch Video Solution

2. Which is not a structural aspect of ecosystem?

A. Productivity

B. Species composition

C. Diversity

D. Life cycle

Answer: A

Watch Video Solution

3. The amount of living material and nutrients present in different trophic levels and soils at any given time are called, respectively.

A. Standing state and standing crop

B. Standing crop and standing state

C. Standing state and standing quality

D. Biomass and standing crop

Answer: B

Watch Video Solution

4. An ecosystem contains

A. Green plants and animals

B. Green plants and decomposers

C. Green plants, animals, decomposers, and abiotic environment

D. Producers and consumers

Answer: C

Watch Video Solution

5. When a habitat is subdivided into parts which show distinct properties, it is called.

A. Mini-habitat

B. Micro-habitat

C. Mega-habitat

D. Macro-habitat

Answer: B

Watch Video Solution

6. Which of the following are artificial aquatic ecosystems?

A. Large dams and reservoirs

B. Lakes and canals

C. Aquarium and pond

D. All of these

Answer: D

Watch Video Solution

7. The amount of biogenetic nutrients present in the abiotic environment per unit area at any time is called.

A. Standing state

B. Standing crop

C. NPP

D. Nutrients immobilization

Answer: A

Watch Video Solution

8. Which of the following is a functional aspect of an ecosystem?

A. Species composition

B. Inorganic nutrients

C. Homeostasis

D. Topography

Answer: C

Watch Video Solution

9. Which of the following are called key industry animals?

A. Autotrophs

B. Decomposers

C. Herbivores

D. Top carnivores

Answer: C

Watch Video Solution

10. NPP is given by the formula

A. NPP = $\mathrm{GPP} \times 100$

B. NPP= GDP-Secondary productivity

C. NPP = GPP-Respiration rate

D. NPP= $\mathrm{GPP} / 100$

Answer: C

Watch Video Solution

11. Which of the following ecosystem has the highest gross primary productivity?

A. Tropical deciduous forest

B. Temperate coniferous forest

C. Tropical rain forest

D. Desert shrub

Answer: C

Watch Video Solution

12. For NPP, energy captured is

A. $1-5\,\%$ of incident rediation

B. $2-5\,\%$ of PAR

C. $0.8-4\,\%$ of incident radiation

D. $2-10\,\%$ of PAR

Answer: D

Watch Video Solution

13. Plant life is restricted in sea to

A. Photic zone or euphotic zone

B. Aphotic zone

C. Abyssal area

D. Continental shelf

Answer: A

View Text Solution

14. Gross primary productivity is-

A. Rate at which organic molecules are formed in an autotroph

B. Rate at which organic molecules are used up by autotroph

C. Storage of organic molecules in the body of an autotroph

D. Rate at which organic molecules are transferred to the next higher trophic level

Answer: A

Watch Video Solution

15. In tropical rain forest, most of the energy in ecosystem flows through

A. Grazing food chain

B. Detritus food chain

C. Parasitic food chain

D. Both (1) and (3)

Answer: B

Watch Video Solution

16. The respiratory losses of producers, herbivores and carnivores are, respectively,

A. $10\ \%$, $20\ \%$, $30\ \%$

B. $20\ \%$, $30\ \%$, $60\ \%$

C. $20\ \%$, $40\ \%$, $80\ \%$

D. Always $10\ \%$

Answer: B

Watch Video Solution

17. Which of the folllowing ecological pyramids can be both upright and inverted?

A. Pyramid of number

B. Pyramid of biomass

C. Pyramid of energy

D. Both (1) and (2)

Answer: D

Watch Video Solution

18. Which of the following ecological pyramids is the most representative of the functional characteristics of an ecosystem?

A. Pyramid of number

B. Pyramid of biomass

C. Pyramid of energy

D. All are equally representative

Answer: C

Watch Video Solution

19. $(\mathrm{NPP}/\mathrm{GPP}) \times 100$ is

A. Assimilation efficiency

B. Net production efficiency

C. Ecological efficiency

D. Photosynthetic efficiency

Answer: B

Watch Video Solution

20. Which is not true for humus?

A. Dark colored amorphous substance

B. Highly resistant to microbial action

C. Acts as reservoir of nutrients and increases water holding capacity of soil

D. Degradation product of proteins and fats and produced by the process of mineralization

Answer: D

Watch Video Solution

21. Nutrient immobilization

A. Prevents leaching of nutrients

B. Is incorporation of nutrients in microbes

C. Is covalent linking of nutrients with one another

D. More than one option is correct

Answer: D

Watch Video Solution

22. If producer is a large tree that supports a number of herbivorous animals which are further attacked by ectoparasites, the pyramid of number shall be

A. Inverted

B. Upright

C. Irregular

D. Spindle shapped

Answer: A

Watch Video Solution

23. Ecological pyramids are also called

A. Pyramid of number

B. Eltonian pyramids

C. Pyramids of energy

D. Pyramids of biomass

Answer: B

Watch Video Solution

24. A food web

A. Increases the variety of food at each trophic level

B. Delicately balances the inter-relations amongst organisms

C. Decreases the variety of food but increases the quantity of food at each trophic level

D. Increases the variety as well as the quantity of food at each trophic level

Answer: D

Watch Video Solution

25. Ten percent law of energy transfer in a food chain was enunciated by

A. Elton

B. Lindeman

C. Haeckel

D. Schimper

Answer: B

Watch Video Solution

26. The importance of ecosystem lies in

A. Flow of energy

B. Cycling of materials

C. Both (1) and (2)

D. Consumers

Answer: C

Watch Video Solution

27. Earth is an

A. Open system

B. Closed system

C. Both (1) and (2)

D. None of these

Answer: C

Watch Video Solution

28. Biogeochemical cycle having a small gaseous component is found in

A. Phosphorus

B. Nitrogen

C. Carbon

D. Sulfur

Answer: D

Watch Video Solution

29. Annually, 1 ha of a healthy forest will

A. Produce 10 ton of O_2 and absorb 10 ton of CO_2

B. Produce 20 ton of O_2 and absorb 20 ton of CO_2

C. Produce 10 ton of O_2 and absorb 30 ton of CO_2

D. Produce 30 ton of O_2 and absorb 30 ton of CO_2

Answer: C

Watch Video Solution

30. How many overlapping water cycles are found in nature ?

A. Two

B. Three

C. One

D. There is no overlapping cycle

Answer: A

Watch Video Solution

31. Phosphates remain outside the natural cycle for a long time

A. When they form compounds with metals

B. When they are incorporated in bones and teeth

C. When the bodies of the organisms excrete and decompose

D. Both (1) and (2)

Answer: D

Watch Video Solution

32. Human dominated environment is called

A. Biosphere

B. Noosphere

C. Socio-cultural environment

D. None of these

Answer: B

Watch Video Solution

33. Energy requirement for the maintenance of body with successively higher trophic level

A. Decreases

B. Increases

C. Remains same

D. Is always 10%

Answer: B

Watch Video Solution

34. In which of the following biogeochemical cycles is at mospheric phase absent/negligible?

A. Nitrogen

B. Sulfur

C. Phosphorus

D. Water

Answer: C

Watch Video Solution

35. Stratification is well developed in

A. Tropical rain forests

B. Grasslands

C. Alpine vegetations

D. Temperate forests

Answer: A

Watch Video Solution

36. An orderly sequence of community development on an area is called

A. Succession

B. Cover

C. Establishment

D. Diversity

Answer: A

Watch Video Solution

37. The terminal stage of a successional process is called

A. Final stage

B. Climax stage

C. Seral stage

D. Pioneer stage

Answer: B

Watch Video Solution

38. If the pioneer stage is dominated by autotrophs, then the succession is called.

A. Allogenic

B. Autogenic

C. Autotrophic

D. Heterotrophic

Answer: C

Watch Video Solution

39. Which is not a characteristic of sera stages?

A. Simplified food chain

B. Few and generalized niches

C. Low NPP

D. Low energy use efficiency

Answer: C

Watch Video Solution

40. Succession stage that occurs on a bare rock is called

A. Psammosere

B. Xerosere

C. Lithosere

D. Halosere

Answer: C

Watch Video Solution

41. Serial changes in the previously sterile or total barren area are called

A. Climatic climax

B. Secondary succession

C. Primary succession

D. Sere

Answer: C

Watch Video Solution

42. Pond is an example of___ecosystem.

A. Artificial

B. Natural

C. Forest

D. Grassland

Answer: B

Watch Video Solution

43. Which of the following is the most productive ecosystem?

A. Estuary

B. Open sea

C. Desert

D. Mountain

Answer: A

Watch Video Solution

44. The pyramid of energy in a forest ecosystem is:

A. Always upright

B. Always inverted

C. Both upright and inverted

D. None of the above

Answer: A

Watch Video Solution

45. The importance of ecosystem lies in

A. Flow of energy

B. Cycling of materials

C. Both (1) and (2)

D. None of the above

Answer: C

Watch Video Solution

46. Which is the correct path of energy flow in an ecosystem?

A. $\text{Producers} \rightarrow \text{Carnivores} \rightarrow \text{Herbivores} \rightarrow \text{Decomposers}$

B. $\text{Producers} \rightarrow \text{Herbivores} \rightarrow \text{Carnivores} \rightarrow \text{Decomposers}$

C. $\text{Herbivores} \rightarrow \text{Carnivores} \rightarrow \text{Producers} \rightarrow \text{Decomposer}$

D. $\text{Herbivores} \rightarrow \text{Producers} \rightarrow \text{Carnivores} \rightarrow \text{Decomposers}$

Answer: B

Watch Video Solution

47. The number of primary producers within a specified area would be maximum in:

A. Grassland ecosystem

B. Forest ecosystem

C. Pond ecosystem

D. Deserts

Answer: C

Watch Video Solution

48. A food chain starts with

A. Nitrogen fixation organisms

B. Photosynthesizing organisms

C. Respiration

D. Decomposers

Answer: B

Watch Video Solution

49. Nepenthes is a

A. Primary producer

B. Consumer

C. Both primary producer and consumer

D. None of the above

Answer: C

Watch Video Solution

50. Biological equilibrium is an equilibrium among the:

A. Producers and consumers

B. Producers and decomposers

C. Producers, consumers, and decomposers

D. Producers and light

Answer: A

Watch Video Solution

51. The number of individuals of a species in a particular ecosystem at a given time remains constant due to:

A. Man

B. Parasites

C. Predators

D. Available food

Answer: D

Watch Video Solution

52. The two components of an ecosystem are

A. Biotic and abiotic

B. Plants and animals

C. Weeds and microorganisms

D. Plants and light

Answer: A

Watch Video Solution

53. The pyramid of numbers in grassland ecosystem will be-

A. Linear

B. Upright

C. Irregular

D. Inverted

Answer: B

Watch Video Solution

54. Cycling of elements in an ecosystem is called

Or

Which of the following cycle would be affected if decomposers of an ecosystem vanish

A. Chemical cycle

B. Biogeochemical cycle

C. Geological cycle

D. Geochemical cycle

Answer: B

Watch Video Solution

55. Which one of the following bacteria has potential for nitrogen fixation

A. Nitrosomonas

B. Nitrobacter

C. Nitrosococcus

D. Rhizobium

Answer: D

Watch Video Solution

56. Ecosystem has

A. Plant and animal

B. Air and H_2O

C. Soil an light

D. Biotic and abiotic components

Answer: D

Watch Video Solution

57. Sal and teak are found in

A. Tropical rain forest

B. Tropical deciduous forest

C. Temerature board leaf forest

D. Temperature needle leaf forest

Answer: B

Watch Video Solution

58. Decomposers are

A. Autotrophs

B. Heterotrophs

C. Organotrophs

D. Autoheterotrophs

Answer: B

Watch Video Solution

59. During food chain, the maximum energy is stored in:

A. Producers

B. Decomposers

C. Herbivores

D. Carnivores

Answer: A

Watch Video Solution

60. In the phosphorus cycle, weathering makes phosphate available first to:

A. Decomposers

B. Consumers

C. Producers

D. All the above

Answer: C

Watch Video Solution

61. In a food chain, the total amount of living material is depicted by:

A. Pyramid of biomass

B. Pyramid of energy

C. Pyramid of number

D. Trophic levels

Answer: A

Watch Video Solution

62. Nitrates are converted to nitrogen by

A. Nitrogen fixing bacteria

B. Ammonification bacteria

C. Denitrifying bacteria

D. Nitrifying bacteria

Answer: C

Watch Video Solution

63. In pond ecosystem, diatoms represent

A. Producers

B. Primary consumers

C. Secondary consumers

D. Tertiary consumers

Answer: A

Watch Video Solution

64. Pyramids of biomass in pond ecosystem are

A. Inverted

B. Upright

C. Linear

D. Irregular

Answer: A

Watch Video Solution

65. Lion is kept under in Eltonian pyramid as

A. Producer

B. Primary consumers

C. Secondary consumers

D. Tertiary consumers

Answer: D

Watch Video Solution

66. Bacteria and fungi developing on dead decaying organisms are

A. Parasites

B. Commensals

C. Saprophytes

D. Symbionts

Answer: C

Watch Video Solution

67. Phytoplanktons are important biotic components of

A. Grassland

B. Pond ecosystem

C. Forest ecosystem

D. None of these

Answer: B

Watch Video Solution

68. Which ecological pyramid can never occur in an inverted form?

A. Pyramid of number

B. Pyramid of biomass

C. Pyramid of energy

D. Pyramid of species richness

Answer: C

Watch Video Solution

69. Peacock eats a snake and snake eats frog and frog eats insect while insect eats green plant, then position of peacock is:

A. Primary producer

B. Secondary succession

C. Decomposer

D. Top at the apex of food pyramid

Answer: D

Watch Video Solution

70. Source of energy in ecosystem is

A. Sun

B. ATP

C. Sugar made by plant

D. Green plant

Answer: A

Watch Video Solution

71. Legume plants are important for atmosphere because thet

A. Help in NO_2 fixation

B. Do not help in NO_2 fixation

C. Increase soil fertility

D. All of these

Answer: C

Watch Video Solution

72. Tropical dense forests are due to

A. Low rainfall and low temperature

B. High rainfall and low temperature

C. Low rainfall and high temperature

D. High rainfall and high temperature

Answer: D

Watch Video Solution

73. Energy enters in food chain by

A. Producer

B. Primary consumers

C. Secondary consumers

D. Tertiary consumers

Answer: A

Watch Video Solution

74. In an ecosystem,

A. Primary producers are more than primary consumers

B. Primary consumers are larger than primary producers

C. Secondary consumers are larger than primary producers

D. Primary consumers least depend on primary producers

Answer: A

Watch Video Solution

75. In which type of forest is humus formed by dry and dead leaves?

A. Coniferous forest

B. Deciduous forest

C. Tundra forest

D. Alpine

Answer: B

Watch Video Solution

76. A pon is a

A. Biome

B. Natural ecosystem

C. Artificial ecosystem

D. Community of plants and animals

Answer: B

Watch Video Solution

77. The importance of ecosystem lies in-

A. Energy flow

B. Cycling of materials

C. Both

D. None

Answer: C

Watch Video Solution

78. The concept of ecological pyramid was given by

A. Odum

B. Elton

C. Darwin

D. Reiter

Answer: B

Watch Video Solution

79. Stratification is seen in

A. Tundra

B. Tropical forest

C. Deciduous forest

D. Desert

Answer: B

Watch Video Solution

80. The driving force for an ecosystem is

A. Producers

B. Plants with carbohydrates

C. Biomass

D. Solar energy

Answer: D

Watch Video Solution

81. Ecosystem creates

A. Food chain

B. Food web

C. Any of the two

D. None

Answer: C

Watch Video Solution

82. The term ecosystem was coined by:

A. P.Maheshwari

B. Tansley

C. R. Mishra

D. P. Odum

Answer: B

Watch Video Solution

83. Which biotic components mainly help in recycling of minerals:-

A. Producers

B. Consumers

C. Decomposers

D. All the above

Answer: C

Watch Video Solution

84. Hydrological cycle is controlled by

A. Grasslands

B. Forests

C. Planktons

D. Epiphytes

Answer: B

Watch Video Solution

85. Savannahs are

A. Tropical rain forest

B. Desert

C. Grassland with scattered trees

D. Dense forest with close canopy

Answer: C

Watch Video Solution

86. Biosphere refers to

A. Plants of the world

B. Special plants

C. Area occupied by living beings

D. Plants of a particular area

Answer: C

Watch Video Solution

87. What is true about any ecosystem:-

A. It is self regulatory.

B. It is self sustained

C. Top carnivores have climax trophic level position.

D. All

Answer: D

Watch Video Solution

88. The pyramid of numbers in grassland ecosystem will be-

A. Upright

B. Inverted

C. Irregular

D. Linear

Answer: A

Watch Video Solution

89. Pyramid of number is inverted in case of

A. Pond ecosystem

B. Desert ecosystem

C. Grass land ecosystem

D. Forest ecosystem

Answer: B

Watch Video Solution

90. The storage of energy at consumer level is known as-

A. Grass primary production

B. Secondary productivity

C. Net primary productivity

D. Net productivity

Answer: B

Watch Video Solution

91. Which ecosystem has maximum number of producers in an unit area:-

A. Pond

B. Grassland

C. Forest

D. Tundra

Answer: A

Watch Video Solution

92. The source of energy in an ecosystem is-

A. Sunlight

B. DNA

C. ATP

D. RNA

Answer: A

Watch Video Solution

93. Ecosystem may be defined as:-

A. A localized association of several plants and animals

B. Different communities of plants, animals and microbes together with their physico-chemical environment.

C. Different communities of plants microbes plus their physico-chemical environment

D. None of the above

Answer: B

Watch Video Solution

94. In a forest ecosystem green plants are-

A. Primary producers

B. Consumers

C. Primary consumers

D. Decomposers

Answer: A

Watch Video Solution

95. In an ecosystem the function of the producers is to

A. Convert organic compounds into inorganic compounds

B. Trap solar energy and convert it into chemical energy

C. Utilize chemical energy

D. Release energy

Answer: B

Watch Video Solution

96. With regard to ecological food chain, man is a-

A. Consumer

B. Producers

C. Both consumer and producer

D. Decomposer

Answer: A

Watch Video Solution

97. A plant being eaten by a herbivore which in turn is eaten by a carnivore makes-

A. Food chain

B. Web of Food

C. Omnivores

D. Interdependence

Answer: A

Watch Video Solution

98. Who proposed that ecosystem is symbol of structure & functional

A. Gardner

B. Odum

C. Tansley

D. Reiter

Answer: C

Watch Video Solution

99. Largest ecosystems in the world are:

A. Forests

B. Grasslands

C. Great lakes

D. Oceans

Answer: D

Watch Video Solution

100. Which of the following is a man made artificial ecosystem?

A. Grassland ecosystem

B. Forest ecosystem

C. Ecosystem of artificial lakes and dams

D. None of these

Answer: C

Watch Video Solution

101. Green plants in a forest ecosystem are

A. Suppliers of food and O^2

B. Consumers of nutritive materials

C. Consumers of animal proteins

D. Suppliers of timber

Answer: A

Watch Video Solution

102. In India, temperate evergreen vegetation occurs mostly in

A. Western Himalayas above 3500 m

B. Eastern and Western Himalayas less than 3500 m

C. Rajasthan and South Punjab

D. Western Ghats and Assam

Answer: B

Watch Video Solution

103. Carbon cycle includes (the following is a logical sequence)

A. $\text{Producer} \rightarrow \text{Consumer} \rightarrow \text{Decomposer}$

B. $\text{Decomposer} \rightarrow \text{Consumer} \rightarrow \text{Producer}$

C. $\text{Producer} \rightarrow \text{Decomposer} \rightarrow \text{Consumer}$

D. Consumer $\rightarrow$ Producer $\rightarrow$ Decomposer

Answer: A

Watch Video Solution

104. The importance of ecosystem lies in-

A. Flow of energy

B. Cycling of materials

C. Both (1) and (2)

D. None of the above

Answer: C

Watch Video Solution

105. Which biotic components mainly help in recycling of minerals:-

A. Producers

B. Consumers

C. Decomposers

D. All the above

Answer: C

Watch Video Solution

106. The bulk of nitrogen in nature is fixed by-

A. Lightening

B. Chemical industries

C. Denitrifying bacteria

D. Symbiotic bacteria

Answer: D

Watch Video Solution

107. The number of primary producers within a specified area would be maximum in:

A. Pond ecosystem

B. Grassland ecosystem

C. Forest ecosystem

D. Desert ecosystem

Answer: A

Watch Video Solution

108. Acacia, Prosopis and Caparis belongs to:-

A. Deciduous forest

B. Tropical forest

C. Thorn forest

D. Evergreen forest

Answer: C

Watch Video Solution

109. Total amount of energy trapped by green plants in food is called:-

A. Gross primary production

B. Net primary production

C. Standing crop

D. Standing state

Answer: A

Watch Video Solution

110. In which biome a new plant may adapt soon:-

A. Tropical rain forest

B. Desert

C. Mangrove

D. Sea island

Answer: A

Watch Video Solution

111. Percentage energy transferred to higher trophic level in food chain is

A. $1\ \%$

B. $10\ \%$

C. $90\ \%$

D. $100\ \%$

Answer: B

Watch Video Solution

112. Which is the reason for highest biomass in aquatic ecosystem-

A. Nanoplankton, blue green algae, green algae

B. Sea grass and slime molds

C. Benthonic and brown algae

D. Diatoms

Answer: A

Watch Video Solution

113. Which of the following is a correct pair?

A. Cuscuta - Parasite

B. Dischidia - Insectivorous

C. Opuntia - Predator

D. Capsella - Hydrophyte

Answer: B

Watch Video Solution

114. A bamboo plant is growing in a forest. What will be its trophic level?

A. First trophic level (T_1)

B. Second trophic level (T_2)

C. Third trophic level (T_3)

D. Fourth trophic level (T_4)

Answer: A

Watch Video Solution

115. The slow rate of decomposition of fallen logs in nature is due to their

A. Anaerobic environment around them

B. Low cellulose content

C. Low moisture content

D. Poor nitrogen content

Answer: A

Watch Video Solution

116. Which of the following is expected to have the highest value $(g/m^2/yr)$ in a grassland ecosystem?

A. Tertiary production

B. Gross production (GP)

C. Net production (NP)

D. Secondary production

Answer: B

Watch Video Solution

117. An ecosystem which can be easily damaged but can recover after some time if damaging effect stops, will ba having.

A. High stability and low resilience

B. Low stability and low resilience

C. High stability and high resilience

D. Low stability and high resilience

Answer: C

Watch Video Solution

118. Which one of the following pairs is mismatched.?

A. Savanna-Acacia trees

B. Coniferous forest - Evergreen trees

C. Tundra- Permafrost

D. Prairies - Epiphytes

Answer: D

Watch Video Solution

119. Which one of the following is not used for construction of ecological pyramids?

A. Rate of energy flow

B. Fresh weight

C. Dry weight

D. Number of individuals

Answer: B

Watch Video Solution

120. Assertion: Agriculture and aquacultures are man-maintained ecosystems.

Reason: All biotic and abiotic factors are managed by humans in these ecosystems.

A. If both Assertion and Reason are true and the reason is the correct explanation of the assertion, then mark (1).

B. If both Assertion and Reason are true but the reason is not the correct explanation of the assertion, then mark (2)

C. If Assertion is true but Reason is false, then mark (3).

D. If both Assertion and Reason are false, then mark (4)

Answer: A

Watch Video Solution

121. Assertion: Warm and moist environment can enhance the rate of decomposition

Reason: Warm and moist climate leads to create anaerobic condition which promotes decomposition.

A. If both Assertion and Reason are true and the reason is the correct explanation of the assertion, then mark (1).

B. If both Assertion and Reason are true but the reason is not the correct explanation of the assertion, then mark (2)

C. If Assertion is true but Reason is false, then mark (3).

D. If both Assertion and Reason are false, then mark (4)

Answer: C

Watch Video Solution

122. Assertion: Detritus food chain begins with decomposers.

Reason: Detrivores, like fungi and bacteria, are major decomposers in such food chains.

A. If both Assertion and Reason are true and the reason is the correct explanation of the assertion, then mark (1).

B. If both Assertion and Reason are true but the reason is not the correct explanation of the assertion, then mark (2)

C. If Assertion is true but Reason is false, then mark (3).

D. If both Assertion and Reason are false, then mark (4)

Answer: D

Watch Video Solution

123. Assertion: Ecological pyramids cannot explain all vital functions of any ecosystem.

Reason: Pyramids actually do not explain the role of organisms working at more than one trophic level.

A. If both Assertion and Reason are true and the reason is the correct explanation of the assertion, then mark (1).

B. If both Assertion and Reason are true but the reason is not the correct explanation of the assertion, then mark (2)

C. If Assertion is true but Reason is false, then mark (3).

D. If both Assertion and Reason are false, then mark (4)

Answer: B

Watch Video Solution

124. Assertion: Successional process starts only in those areas where no living organisms ever existed.

Reason: These areas are not supported by physical environmental conditions.

A. If both Assertion and Reason are true and the reason is the correct explanation of the assertion, then mark (1).

B. If both Assertion and Reason are true but the reason is not the correct explanation of the assertion, then mark (2)

C. If Assertion is true but Reason is false, then mark (3).

D. If both Assertion and Reason are false, then mark (4)

Answer: D

Watch Video Solution

Archives Choose The Correct Option

1. Which one of the following ecosystem types has the highest annual net primary productivity

A. Temperate deciduous forest

B. Tropical rain forest

C. Tropical deciduous forest

D. Temperate evergreen forest

Answer: B

Watch Video Solution

2. Quercus species is the dominant component in

A. Scrub forests

B. Tropical rain forests

C. Temperate deciduous forests

D. Alpine forests

Answer: C

Watch Video Solution

3. Study the following statements regarding food chains and select the correct ones.

(i) Removal of 80% tigers from an area resulted in greatly

increased grwoth of vegetation.

(ii) Removal of most of the carnivores resulted in an increased population of deers.

(iii) The lenght of food chains is generally limited to 3-4 trophic levels due to energy loss.

(iv) The lenght of food chains may vary from 2 to 8 trophic levels.

A. a, c

B. a, b

C. b, c

D. c, d

Answer: C

Watch Video Solution

4. The slow rate of decomposition of fallen logs in nature is due to their

A. Anaerobic environment around them

B. Low cellulose content

C. Low moisture content

D. Poor nitrogen content

Answer: A

Watch Video Solution

5. About 70% of total global carbon is found in:-

A. Oceans

B. Forests

C. Grasslands

D. Agroecosystems

Answer: A

Watch Video Solution

6. Which one of the following types of organisms occupy more than one trophic level in a pond ecosystem?

A. Frog

B. Phytoplankton

C. Fish

D. Zooplankton

Answer: A

Watch Video Solution

Watch Video Solution

7. The correct sequence of plants in a hydrosere is

A.

$$\text{oak} \rightarrow \text{Lantana} \rightarrow \text{Volvox} \rightarrow \text{Hydrilla} \rightarrow \text{Pistia} \rightarrow \text{Scirpus}$$

B.

$$\text{Oak} \rightarrow \text{Lantana} \rightarrow \text{Scirpus} \rightarrow \text{Pistia} \rightarrow \text{Hydrilla} \rightarrow \text{Volvox}$$

C.

$$\text{Vokox} \rightarrow \text{Hydrilla} \rightarrow \text{Pistia} \rightarrow \text{Scirpus} \rightarrow \text{Lantana} \rightarrow \text{Oak}$$

D.

$$\text{Pistia} \rightarrow \text{Volvox} \rightarrow \text{Scirpus} \rightarrow \text{Hydrila} \rightarrow \text{Oak} \rightarrow \text{Lantana}$$

Answer: C

Watch Video Solution

8. Study the four statement (i-iv) given below and select the two correct ones out of them

(i) A lion eating a deer and a sparrow feeding or grains are ecologically similar in being consumers.

(ii) Predator star fish Pisaster helps in maintaining species diversity of some invertebrates

(iii) Predators ultimately lead to the extinction of prey species

(iv) Production of chemicals such as nicotine, strychnine by the plants are metabolic disorders

The two correct statements are

A. A and D

B. A and B

C. B and C

D. C and D

Answer: B

Watch Video Solution

9. The biomass available for consumption by the herbivores and the decomposers is called

A. Net primary productivity

B. Secondary productivity

C. Standing crop

D. Gross primary productivity

Answer: A

Watch Video Solution

10. Which one of the following is one of the characteristics of a biological community?

A. Stratification

B. Natality

C. Mortality

D. Sex-ratio

Answer: A

Watch Video Solution

11. Which of the following representations shows the pyramid of numbers in a forest ecosystem?

A. (I) 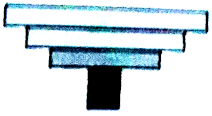

B. (1) 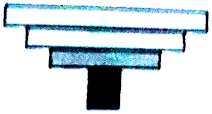

C. (1) 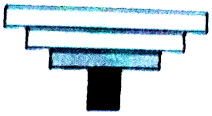

D. (1) 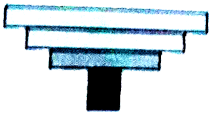

Answer: B

Watch Video Solution

12. Which one of the following statements for pyramid of energy is incorrect whereas remaining three are correct?

A. It is upright in shape.

B. Its base is broad.

C. It shows energy content of different trophic level organisms

D. It is inverted in shape.

Answer: D

Watch Video Solution

13. Mass of living matter at a trophic level in an area at any time is called:

A. Standing state

B. Standing crop

C. Detritus

D. Humus

Answer: B

Watch Video Solution

14. Identify the possible link "A" in the following food chain : Plant $\rightarrow$ insect $\rightarrow$ frog $\rightarrow$ "A" $\rightarrow$ eagle:

A. Wolf

B. Cobra

C. Parrot

D. Rabbit

Answer: B

Watch Video Solution

15. In an area where DDT had been used extensively, the population of birds declined significantly because:

A. Earthworms in the area got eradicated

B. Crobes were feeding exclusively on birds

C. Many eggs laid by birds did not hatch

D. Birds stopped laying eggs

Answer: C

Watch Video Solution

16. The upright pyramid of number is absent in:

A. Forest

B. Lake

C. Grassland

D. Pond

Answer: D

Watch Video Solution

17.

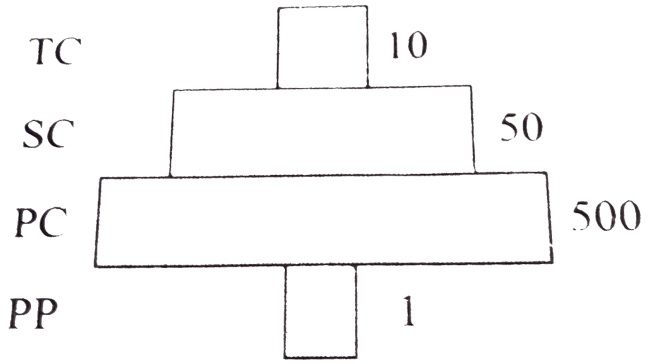

In the pyramid of numbers find out the correct possibilities

A. Level PP is phytoplanktons in sea and top level TC is whale.

B. Level one PP is pipal trees and level SC is sheep

C. Level PC is rats and level SC is cats.

D. Level PC is insects and level SC is small insectivorous birds.

Answer: A

Watch Video Solution

18. Which is not a functional unit of an ecosystem ?

A. Decomposition

B. Productivity

C. Stratification

D. Energy flow

Answer: C

Watch Video Solution

19. Which one of the following is not a gaseous biogeochemical cycle in ecosystem?

A. Phosphorus cycle

B. Nitrogen cycle

C. Carbon cycle

D. Sulfur cycle

Answer: A

Watch Video Solution

20. Pheretima and its close relatives derive nourishment from

A. Soil insects

B. Small pieces of fresh fallen leaves of maize, etc

C. Sugarcane roots

D. Decaying fallen leaves and soil organic matter

Answer: D

Watch Video Solution

21.

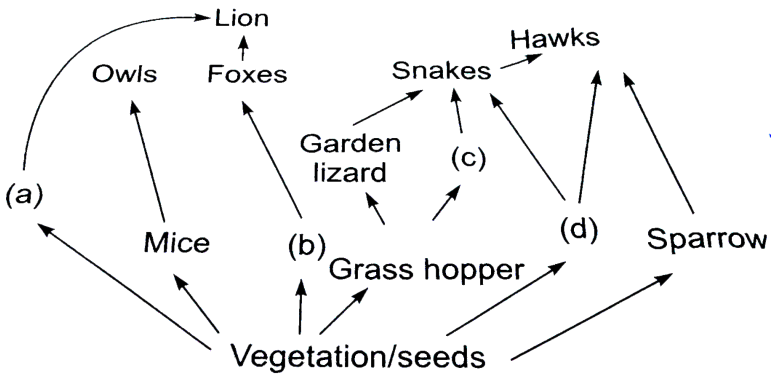

Identify the likely organisms (a), (b), (c) and (d) in the food web shown:

A.

(a)	(b)	(c)	(d)
Deer	Rabbit	Front	Rat

B.

(a)	(b)	(c)	(d)
Dog	Squirrel	Bat	Deer

C.

(a)	(b)	(c)	(d)
Rat	Dog	Tortoise	Crow

D.

(a)	(b)	(c)	(d)
Squirrel	Cat	Rat	Pigeon

Answer: A

Watch Video Solution

22. The rate of formation of new organic matter by rabbit in a grassland, is called.

A. Net productivity

B. Secondary productivity

C. Net primary productivity

D. Gross primary productivity

Answer: B

Watch Video Solution

23. Secondary productivity is rate of formation of new organic matter by:

A. Producer

B. Parasite

C. Consumer

D. Decomposer

Answer: C

Watch Video Solution

24. Which one of the following processes during decomposition is correctly described?

A. Fragmention - Carried out by organisms such as earthworm

B. Humification- Leads to the accumulation of a dark coloured substance humus which undergoes microbial action at a very fast rate

C. Catabolism - Last step in the decomposition underfully anaerobic condition

D. Leaching- Water soluble inorganic nutrients rise to the top layers of soil

Answer: A

Watch Video Solution

25. Natural reservoir of phosphorus is:

A. Sea water

B. Animal bones

C. Rock

D. Fossils

Answer: C

Watch Video Solution

26. Macth the following and select the correct option.

(a) Earthworm (i) Pioneer species

(b) Succession (ii) Detrivore

(c) Ecosysem service (iii) Natality

(d) Population growth (iv) Pollination

A. $\begin{matrix} (a) & (b) & (c) & (d) \\ (i) & (ii) & (iii) & (iv) \end{matrix}$

B. $\begin{matrix} (a) & (b) & (c) & (d) \\ (iv) & (i) & (iii) & (ii) \end{matrix}$

C. $\begin{matrix} (a) & (b) & (c) & (d) \\ (iii) & (ii) & (iv) & (i) \end{matrix}$

D. $\begin{matrix} (a) & (b) & (c) & (d) \\ (ii) & (i) & (iv) & (iii) \end{matrix}$

Answer: D

Watch Video Solution

Watch Video Solution

27.

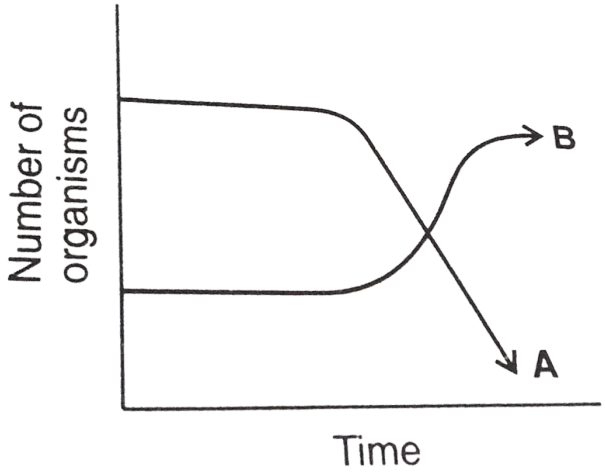

The following graph depicts changes in two populations (A and B) of herbivores in a grassy field. A possible reason for these changes is that :

A. Population A consumed the members of population B

B. Both plant populations in this habitat decreased

C. Population B competed more successfully for food than population A

D. Population A produced more offspring than population B

Answer: C

Watch Video Solution

28. Secondary/Succession takes place on/in :

A. Newly cooled lava

B. Bare rock

C. Degraded forest

D. Newly created pond

Answer: C

Watch Video Solution

29. In an ecosystem the rate of production of organic matter during photosynthesis is termed as

A. Net productivity

B. Net primary productivity

C. Gross primary productivity

D. Secondary productivity

Answer: C

Watch Video Solution

30. The mass of living material at a trophic level at a particular time is called:

A. Standing crop

B. Gross primary productivity

C. Standing state

D. Net primary productivity

Answer: A

Watch Video Solution

31. Vertical distribution of different species occupying different levels in a biotic community is known as

A. Pyramid

B. Divergence

C. Stratification

D. Zonation

Answer: A

Watch Video Solution

Watch Video Solution

32. Rachel Carson's famous book "Silent Spring" is related to:

A. Ecosystem management

B. Pesticide pollution

C. Noise pollution

D. Population explosion

Answer: C

Watch Video Solution

33. Most animals that live in deep oceanic waters are:

A. Detritivores

B. Primary consumers

C. Secondary consumers

D. Tertiary consumers

Answer: C

Watch Video Solution

34. An association of individuals of different species living in the same habitat and having functional interactions is :

A. Population

B. Ecological niche

C. Biotic community

D. Ecosystem

Answer: C

Watch Video Solution

Watch Video Solution

35. In which of the following both pairs have correct combination?

A. Gaseous nutrient cycle — Sulphur and Phosphorus
Sedimentary nutrient cycle — Carbon and Nitrogen

B. Gaseous nutrient cycle — Sedimentary nutrient cycle
Carbon and Nitrogen — Sulphur and Phosphorus

C. Gaseous nutrient cycle — Carbon and Sulphur
Sedimentary nutrient cycle — Nitrogen and Phosphorus

D. Gaseous nutrient cycle — Nitrogen and Sulphur
Sedimentary nutrient cycle — Carbon and Phosphorus

Answer: B

Watch Video Solution

36. Which of the following is a characteristic feature of cropland ecosystem

A. Absence of soil organisms

B. Least genetic diversity

C. Absence of weeds

D. Ecological succession

Answer: B

Watch Video Solution

37. The term ecosystem was coined by:

A. E.P. Odum

B. A.G. Tansley

C. E. Haeckel

D. E. Warming

Answer: B

Watch Video Solution

38. Which of the following would appear as the pioneer organisms on bare rocks?

A. Lichens

B. Liverworts

C. Mosses

D. Green algae

Answer: A

Watch Video Solution

39. The primary producers of the deep-sea hydrothermal vent ecosystem are:

A. Blue-green alage

B. Coral reefs

C. Green algee

D. Chemosynthetic bacteria

Answer: A

Watch Video Solution

40. Which of the following is correctly matched?

A. Parthenium hysterophorus -Threat to biodiversity

B. Stratification - Population

C. Aerenchyma - Opuntia

D. Age pyramid - Biome

Answer: A

Watch Video Solution

41. Which of the following National Parks is home to the famous musk deer or hangul

A. Eaglenest Wildlife Sanctuay, Arunachal Pradesh

B. Dachigam National Park, Jammu & Kashmir

C. Keibul Lamjao National Park, Manipur

D. Bandhagarh National Park, Madhya Pradesh

Answer: B

Watch Video Solution

Watch Video Solution