doubtnut
India's Number 1 Education App

MATHS

BOOKS - DHANPAT RAI & CO MATHS (HINGLISH)

STRAIGHT LINES

Illustration

1. (i) Find the gradient of a straight line which is passes through the point (-3. 6) and the mid point of (4,-5) and (-2, 9)

A. $\frac{\pi}{4}$

B. $\frac{\pi}{6}$

C. $\frac{\pi}{3}$

D. $\frac{3\pi}{4}$

Answer: D

Watch Video Solution

2. The point P(a,b), Q(c,d), R(a,d) and S(c,b) , where a,b,c ,d are distinct real numbers, are

A. collinear

B. vertices of a square

C. vertices of a rhombus

D. concyclic

Answer: B

Watch Video Solution

3. Determine x so that the line passing through $(3, 4) and (x, 5)$ makes an angle of 135^0 angle with positive direction of $x-$ axis

A. -2

B. 2

C. -1

D. 1

Answer: B

Watch Video Solution

4. If the points $A(-2, -5)$, $B(2, -2)$ and $C(8, a)$ are collinear , then $a =$

A. $-5/2$

B. $5/2$

C. $3/2$

D. $1/2$

Answer: B

Watch Video Solution

5. If x_1, x_2, x_3 and $y_1, y_2, y_3$are both in $G.P.$ with the same common ratio then the points $(x_1, y_1), (x_2, y_2)$ and (x_3, y_3)

A. lie on a straight line

B. lie on an ellipse

C. lie on a circle

D. are vertices of a triangle

Answer: A

Watch Video Solution

6. Let $0 < \alpha < \frac{\pi}{2}$ be a fixed angle . If $p = (\cos\theta, \sin\theta)$ and $Q(\cos(\alpha - \theta))$, then Q is obtained from P by

A. clockwise rotation around origin through an angle α

B. anti-clockwise rotation around origin through an angle α

C. reflection in the line through origin with slope tan α

D. reflection in the line through origin with slope tan $\alpha/2$

Answer: D

Watch Video Solution

7. The medians BE and AD of a triangle with vertices $A(0, b), B(0, 0)$ and $C(a, 0)$ are perpendicular to each other, if .

A. $b = \sqrt{2}a$

B. $a = \pm\sqrt{2}b$

C. $b = -\sqrt{2}a$

D. $a = -2b$

Answer: B

Watch Video Solution

8. Find the equation of a line which is equidistant from the lines $x = -4$ and $x = 8$.

A. $x = 2$

B. $x = 6$

C. $y = 2$

D. $y = 6$

Answer: A

Watch Video Solution

9. The orthocentre of the triangle formed by the lines $x = 2, y = 3$ and $3x + 2y = 6$ is at the point

A. (2,0)

B. (0,3)

C. $(2, 3)$

D. none of these

Answer: C

Watch Video Solution

10. The equation of the pair of lines through the point (a,b) parallel to the coordinates axes, is

A. $(x-a)(y+b)=0$

B. $(a-b)(y-a)=0$

C. $(x-a)(y-b)=0$

D. $(x+a)(y-b)=0$

Answer: C

Watch Video Solution

11. Let P = (-1, 0), Q = (0, 0) and R = (3, $3\sqrt{3}$) be three points. The equation of the bisector of the angle PQR

A. $\frac{\sqrt{3}}{2}x + y = 0$

B. $x + \sqrt{3}y = 0$

C. $\sqrt{3}x + y = 0$

D. $x + \frac{\sqrt{3}}{2}y = 0$

Answer: C

Watch Video Solution

12. The equations of bisectors of the angles between the lines $|x| = |y|$ are

A. $y = \pm x, x = 0$

B. $x = \frac{1}{2}, y = \frac{1}{2}$

C. $y = 0, x = 0$

D. none of these

Answer: C

Watch Video Solution

13. A square of side 'a' lies above the x-axis and has one vertex at the origin. The side passing through the origin makes an angle α (0 < $\alpha' <$ pi`/4) with the positive direction of x-axis. Find the equation of diagonal not passing through the origin ?

A. $y(\cos\alpha + \sin\alpha) + x(\cos\alpha - \sin\alpha) = a$

B. $y(\cos\alpha - \sin\alpha) - x(\sin\alpha - \cos\alpha) = a$

C. $y(\cos\alpha + \sin\alpha) + x(\sin\alpha - \cos\alpha) = a$

D. $y(\cos\alpha + \sin\alpha) + x(\sin\alpha - \cos\alpha) = a$

Answer: A

Watch Video Solution

14. Consider the equation $y - y_1 = m(x - x_1)$. If $mandx_1$ are fixed and different lines are drawn for different values of y_1, then the lines will pass through a fixed point there will be a set of parallel lines all the lines intersect the line $x = x_1$ all the lines will be parallel to the line $y = x_1$

A. the lines will pass through a single point

B. there will be one possible line only

C. there will be a set of parallel lines

D. none of these

Answer: C

Watch Video Solution

15. Let PS be the median of the triangle with vertices $P(2, 2), Q(6, -1)andR(7, 3)$ Then equation of the line passing through $(1, -1)$ and parallel to PS is $2x - 9y - 7 = 0$ $2x - 9y - 11 = 0$ $2x + 9y - 11 = 0$ $2x + 9y + 7 = 0$

A. $2x - 9y - 7 = 0$

B. $2x - 9y - 11 = 0$

C. $2x + 9y - 11 = 0$

D. $2x + 9y + 7 = 0$

Answer: D

Watch Video Solution

16. The line $\frac{x}{a} - \frac{y}{b} = 1$ cuts the x-axes at P. The equation of the line passes through point P and perpendicular to the line is:

A. $x + y = ab$

B. $x + y = a + b$

C. $ax + by = a^2$

D. $bx + ay = b^2$

Answer: C

Watch Video Solution

17. If the foot of the perpendicular from the origin to a straight line is at $(3, -4)$, then find the equation of the line.

A. $3x + 4y = 25$

B. $3x - 4y + 25 = 0$

C. $4x + 3y - 25 = 0$

D. $4x - 3y + 25 = 0$

Answer: A

Watch Video Solution

18. Let P = (-1, 0), Q = (0, 0) and R = (3, $3\sqrt{3}$) be three points. The equation of the bisector of the angle PQR

A. $\frac{\sqrt{3}}{2}x + y = 0$

B. $x + \sqrt{3}y = 0$

C. $\sqrt{3}x + y = 0$

D. $x + \frac{\sqrt{3}}{2}y = 0$

Answer: C

Watch Video Solution

19. The point P(a,b) lies on the straight line $3x + 2y = 13$ and the point $Q(b, a)$ lies on the straight line $4x - y = -5$, then the equation of the line PQ is

A. x-y=5

B. $x + y = 5$

C. $x + y = -5$

D. $x - y = -5$

Answer: B

Watch Video Solution

20. The perpendicular bisector of the line segment joining P(1,4) and Q(K,3)has Y intercept -4 then a possible value of K is

A. -2

B. -4

C. 1

D. 2

Answer: B

Watch Video Solution

21. A straight line through the point A(3, 4) is such that its intercept between the axes is bisected at A. Its equation is :

A. $x + y = 7$

B. $3x - 4y + 7 = 0$

C. $4x + 3y = 24$

D. $3x + 4y = 25$

Answer: C

Watch Video Solution

22. The straight line $ax + by + c = 0$ and the coordinate axes form an isosceles triangle under which one of the following consitions ?

A. a,b,c are in G.P.

B. a,c,b are in G.P.

C. c,a,b are in G.P.

D. none of these

Answer: B

Watch Video Solution

23. A line forms a triangle of area $54\sqrt{3}$ square units with the coordinate axes. Find the equation of the line if the perpendicular drawn from the origin to the line makes an angle of 60^0 with the X-axis.

A. $\sqrt{3}x + y = 18$

B. $x + \sqrt{3}y = 0$

C. $x + \sqrt{3}y = 18$

D. none of these

Answer: C

Watch Video Solution

24. The line joining two points A(2,0) and B(3,1) is rotated about A in anticlockwise direction through an angle of 15°. find the equation of line in the new position. If b goes to c in the new position what will be the coordinates of C.

A. $\left(2+\frac{1}{\sqrt{2}}, \sqrt{3}\right)$

B. $\left(2+\frac{1}{\sqrt{2}}, \frac{\sqrt{3}}{2}\right)$

C. $\left(2+\frac{1}{\sqrt{2}}, \frac{\sqrt{3}}{2}\right)$

D. $\left(2-\frac{1}{\sqrt{2}}, -\frac{\sqrt{3}}{2}\right)$

Answer: D

Watch Video Solution

25. The distance of a point (2,3) from the line 2x -3y + 9 = 0 measured along a line x-y +1 =0 is :

A. 4

B. $2\sqrt{2}$

C. $8\sqrt{2}$

D. $4\sqrt{2}$

Answer: D

Watch Video Solution

26. A line through the point A(2,4) intersects the line $x + y = 9$ at the point. The minimum distance of AP , is

A. $\frac{5}{\sqrt{2}}$

B. $\frac{7}{\sqrt{2}}$

C. $\frac{2}{\sqrt{2}}$

D. $\frac{1}{\sqrt{2}}$

Answer: C

Watch Video Solution

27. The distance of the point (1,1) from the line $2x - 3y - 4 = 0$ in the direction of the line $x + y = 1$, is

A. $\sqrt{2}$

B. $5\sqrt{2}$

C. $\frac{1}{\sqrt{2}}$

D. none of these

Answer: A

Watch Video Solution

28. Angle made with the x-axis by a straight line drawn through (1, 2) so that it intersects $x + y = 4$ at a distance $\frac{\sqrt{6}}{3}$ from (1, 2) is

A. $\pi/6 \text{ and } \pi/3$

B. $\pi/8 \text{ and } 3\pi/8$

C. $\pi/12 \text{ and } 5\pi/12$

D. none of these

Answer: C

Watch Video Solution

29. The point (2,1) , translated parallel to the line $x - y = 3$ by the distance of 4 units. If this new position A' is in the third quadrant, then the coordinates of A' are-

A. $(2 + 2\sqrt{2}, 1 + 2\sqrt{2})$

B. $(-2 + \sqrt{2}, -1 - 2\sqrt{2})$

C. $(2 - 2\sqrt{2}, 1 - 2\sqrt{2})$

D. none of these

Answer: C

Watch Video Solution

30. A straight line through origin O meets the lines $3y = 10 - 4x$ and $8x + 6y + 5 = 0$ at point A and B respectively. Then , O divides the segment AB in the ratio.

A. $3:4$

B. $1:2$

C. $2:3$

D. $4:1$

Answer: D

Watch Video Solution

31. The point $(2, 1)$ is translated parallel to the line $L: x - y = 4$ by $2\sqrt{3}$ units. If the new point Q lies in the third quadrant, then the equation of the line passing through Q and perpendicular to L is

A. $2x + 2y + \sqrt{16} - 1 = 0$

B. $x + y = 3 - 3\sqrt{6}$

C. $x + y = 2 - \sqrt{6}$

D. $x + y = 3 - 2\sqrt{6}$

Answer: D

Watch Video Solution

32. A line passing through the point P(1,2) meets the line $x + y = 7$ at the distance of 3 units from P. Then the slope of this line satisfies the equation :

A. $8x^2 - 9x + 1 = 0$

B. $7x^2 - 18x + 7 = 0$

C. $16x^2 - 39x + 16 = 0$

D. $7x^2 - 6x - 7 = 0$

Answer: B

View Text Solution

33. If (a, a^2) falls inside the angle made by the lines $y = \frac{x}{2}, x > 0$ and $y = 3x, x > 0$, then a belongs to the interval

A. $\left(0, \frac{1}{2}\right)$

B. $(3, \infty)$

C. $\left(\frac{1}{2}, 3\right)$

D. $\left(-3, -\frac{1}{2}\right)$

Answer: C

Watch Video Solution

34. Points (1,2) and (-2,1) are

A. on the same side of the $4x + 2y = 1$

B. on the line $4x + 2y = 1$

C. on the opposite side of $4x + 2y = 1$

D. none of these

Answer: C

Watch Video Solution

35. The range of values of θ in the interval $(0, \pi)$ such that the points (3,5) and $(\sin\theta, \cos\theta)$ lie on the same side of the line $x + y - 1 = 0$, is

A. $\left(0, \frac{\pi}{2}\right)$

B. $\left(0, \frac{\pi}{4}\right)$

C. $\left(\frac{\pi}{4}, \frac{\pi}{2}\right)$

D. none of these

Answer: A

Watch Video Solution

36. Find the values of β so that the point $(0, \beta)$ lies on or inside the triangle havind the sides

$3x + y + 2 = 0, 2x - 3y + 5 = 0 and x + 4y - 14 = 0.$

A. $\left[\frac{5}{3}, \infty\right)$

B. $\left(-\infty, \frac{7}{2}\right]$

C. $\left[\frac{5}{3}, \frac{7}{2}\right]$

D. none of these

Answer: C

Watch Video Solution

37. If the points (a, a^2) and $(1, 2)$ lie in the same angular region between the lines $3x + 4y - 1 = 0$ and $2x + y - 3 = 0$, then

A. $a < -3$ or, $a > 1$

B. $a \in [-3, 1]$

C. $a < \frac{1}{4}$ or, $a > -1$

D. none of these

Answer: A

Watch Video Solution

38. If the point (α, α) falls between the lines $|x+y| = 4$, then

A. $|\alpha| = 4$

B. $|\alpha| = 2$

C. $|\alpha| < 2$

D. $|\alpha| < 4$

Answer: C

Watch Video Solution

39. Find the value of λ, if the line $3x - 4y - 13 = 0, 8x - 11y - 33 = 0 \quad and \quad 2x - 3y + \lambda = 0$ are concurrent.

A. 7

B. 6

C. -7

D. 4

Answer: C

Watch Video Solution

40. If the lines $x + 2ay + a = 0$, $x + 3by + b = 0$ and $x + 4cy + c = 0$ are concurrent then a, b, c are in

A. A.P.

B. G.P.

C. H.P.

D. none of these

Answer: C

Watch Video Solution

41. If the lines $x + ay + a = 0, bx + y + b = 0, cx + cy + 1 = 0 (a \neq b \neq c \neq 1)$ are concurrent then value of $\frac{1}{a-1} + \frac{1}{b-1} + \frac{1}{c-1} =$

A. -1

B. 0

C. 1

D. none of these

Answer: C

Watch Video Solution

42. If lines $px + qy + r = 0, qx + ry + p = 0 and rx + py + q = 0$ are concurrent, then prove that $p + q + r = 0 (where p, q, r$ are distinct$)$.

A. $p+q+r=0$

B. $p^2+q^2+r^2=pq+qr+rp$

C. $p^3+q^3+r^3=3pqr$

D. none of these

Answer: C

Watch Video Solution

43. Let a,b, c and d be non-zero numbers. If the point of intersection of the lines $4ax+2ay+c=0$ and $5bx+2by+d=0$ lies in the fourth quadrant and is equidistant from the two axes, then

A. $3bc-2ab=0$

B. $3bc+2ab=0$

C. $2bc-3ad=0$

D. $2bc+3ad=0$

Answer: A

Watch Video Solution

44. The lines $x + y = |a|$ and $ax - y = 1$ intersect each other in the first quadrant. Then the set of all possible values of a is the interval:

A. $[1, \infty)$

B. $(-1, \infty)$

C. $(-1, 1)$

D. $(0, \infty)$

Answer: A

Watch Video Solution

45. For $a > b > c > 0$, if the distance between $(1, 1)$ and the point of intersection of the line $ax + by - c = 0$ and $bx + ay + c = 0$ is less

than $2\sqrt{2}$ then, (A) $a+b-c>0$ (B) $a-b+c<0$ (C) $a-b+c>0$ (D) $a+b-c<0$

A. $a+b-c>0$

B. $a-b+c<0$

C. $a-b+c>0$

D. $a+b-c<0$

Answer: A

Watch Video Solution

46. Equation of the line passing through the point $\left(a\cos^3\theta, a\sin^3\theta\right)$ and perpendicular to the line $x\sec\theta + y\cos ec\theta = a$ is $x\cos\theta - y\sin\theta = a\sin 2\theta$.

A. $x\cos\theta - y\sin\theta = a\cos\theta$

B. $x\cos\theta - y\sin\theta = a\cos 2\theta$

C. $x\cos\theta - y\sin\theta = -a\cos 2\theta$

D. none of these

Answer: B

Watch Video Solution

47. if P is the length of perpendicular from origin to the line $\frac{x}{a}+\frac{y}{b}=1$ then prove that $\frac{1}{a^2}+\frac{1}{b^2}=\frac{1}{p^2}$

A. $p^2=a^2+b^2$

B. $\frac{1}{p^2}=\frac{1}{a^2}+\frac{1}{b^2}$

C. $p=a+b$

D. $\frac{1}{p}=\frac{1}{a}+\frac{1}{b}$

Answer: B

Watch Video Solution

48. If p and q are respectively the perpendiculars from the origin upon the striaght lines, whose equations are $x\sec\theta + y\cos ec\theta = a$ and $x\cos\theta - y\sin\theta a = \cos 2\theta, then 4p^2 + q^2$ is equal to

A. $p^2 + p'^2 = a^2$

B. $p^2 + 4p'^2 = a^2$

C. $4p^2 + p'^2 = a^2$

D. $4p^2 + p'^2 = 4a^2$

Answer: C

Watch Video Solution

49. The line L given by $\frac{x}{5} + \frac{y}{b} = 1$ passes through the point (13,32).the line K is parallel to L and has the equation $\frac{x}{c} + \frac{y}{3} = 1$ then the distance between L and K is

A. $17/\sqrt{15}$

B. $23/\sqrt{17}$

C. $23/\sqrt{15}$

D. $\sqrt{17}$

Answer: B

Watch Video Solution

50. The area of the parallelogram formed by the lines $2x-3y+a=0, 3x-2y-a=0, 2x-3y+3a=0$ and $3x-2y-2a=0$ in square units , is

A. $\frac{a^2}{5}$

B. $\frac{2a^2}{5}$

C. $\frac{3a^2}{5}$

D. none of these

Answer: B

Watch Video Solution

51. Prove that the area of the parallelogram formed by the lines $x\cos\alpha + y\sin\alpha = p, x\cos\alpha + ys \in \alpha = q, x\cos\beta + y\sin\beta = randx\cos$

A. $\left|\frac{(p-q)(r-s)}{\cos(\alpha-\beta)}\right|$

B. $\left|\frac{(p-q)(r-s)}{\sin(\alpha+\beta)}\right|$

C. $\left|\frac{(p-q)(r-s)}{\sin(\alpha-\beta)}\right|$

D. $\left|\frac{(p-q)(r-s)}{\cos(\alpha+\beta)}\right|$

Answer: C

Watch Video Solution

52. Straight lines $\frac{x}{a}+\frac{y}{b}=1, \frac{x}{b}+\frac{y}{a}=1, \frac{x}{a}+\frac{y}{b}=2$ and $\frac{x}{b}+\frac{y}{a}=2$ form a

rhombus of area (in square units)

A. $\frac{ab}{|a^2 - b^2|}$

B. $\frac{ab}{a^2 + b^2}$

C. $\frac{a^2b^2}{a^2 + b^2}$

D. $\frac{a^2b^2}{|a^2 - b^2|}$

Answer: D

Watch Video Solution

53. Write the area of the figure formed by the lines $a|x| + b|y| + c = 0$.

A. $\frac{c^2}{|ab|}$

B. $\frac{2c^2}{|ab|}$

C. $\frac{c^2}{2|ab|}$

D. none of these

Answer: B

Watch Video Solution

54. Find the image of the point $(4, -13)$ in the line $5x + y + 6 = 0$.

A. (1,-14)

B. (6,-15)

C. (-1,-14)

D. none of these

Answer: C

Watch Video Solution

55. If the image of point $P(2, 3)$ in a line L is $Q(4, 5)$ then, the image of point $R(0, 0)$ in the same line is:

A. (3,2)

B. (-2,3)

C. (-3,-2)

D. (3,-2)

Answer: D

Watch Video Solution

56. The point $(4, 1)$ undergoes the following two successive transformations

(i) Reflection about the line $y = x$

(ii) Translation through a distance 2 units along the positive X-axis.

Then the final coordinate of the point are

A. $\left(-\frac{1}{\sqrt{2}}, \frac{7}{\sqrt{2}}\right)$

B. $\left(-\frac{1}{2}, \frac{7}{\sqrt{2}}\right)$

C. $\left(\frac{7}{\sqrt{2}}, \frac{1}{2}\right)$

D. none of these

Answer: B

Watch Video Solution

57. The point (4, 1) undergoes the following three transformations successively: (a) Reflection about the line y = x (b) Translation through a distance 2 units along the positive direction of the x-axis. (c) Rotation through an angle $\frac{\pi}{4}$ about the origin in the anti clockwise direction. The final position of the point is given by the co-ordinates.

A. (2,3)

B. $\left(2, 3\sqrt{2}\right)$

C. (0,3$\sqrt{2}$)

D. none of these

Answer: C

Watch Video Solution

58. Thu Line L has intercept a and b on the co-ordinate axes. When keeping the origin fixed, the coordinate axis are rotated around a fixed angle, then the line has intercepts p and q on rotate axis, then

A. $a^2 + b^2 = p^2 + q^2$

B. $\frac{1}{a^2} + \frac{1}{b^2} = \frac{1}{p^2} + \frac{1}{q^2}$

C. $a^2 + p^2 = b^2 + q^2$

D. $\frac{1}{a^2} + \frac{1}{p^2} = \frac{1}{b^2} + \frac{1}{q^2}$

Answer: B

Watch Video Solution

59. A straight line through the origin 'O' meets the parallel lines $4x + 2y = 9$ and $2x + y = -6$ at points P and Q respectively. Then the point 'O' divides the segment PQ in the ratio

A. $1:2$

B. $2:1$

C. $4:2$

D. $4:3$

Answer: D

Watch Video Solution

60. The equations of the lines through $(-1, -1)$ and making angle 45° with the line $x+y=0$ Then combined equation of these lines are given by

A. $x^2 - xy + x - y = 0$

B. $xy - y^2 + x - y = 0$

C. $xy + xy + y = 0$

D. $xy + x + y + 1 = 0$

Answer: D

Watch Video Solution

61. A vertex of an equateral triangle is (2,3) and the opposite side is x + y =2. The equaiton of other sides are

A. $(2 \pm \sqrt{3})x - y = 1 \pm 2\sqrt{3}$

B. $(2 \pm \sqrt{3})x + y = 1 \pm 2\sqrt{3}$

C. $(1 \pm 2\sqrt{3})x - y = 2 \pm \sqrt{3}$

D. $(2 \pm \sqrt{3})x + y = 1 \pm 2\sqrt{3}$

Answer: A

Watch Video Solution

62. The st. lines $3x + 4y = 5$ and $4x - 3y = 15$ interrect at a point $A(3, -1)$. On these line the points B and C are chosen so that $AB = AC$. Find the possible eqns of the line BC passing through the point $(1, 2)$

A. $x - 7y + 13 = 0$ and $7x + y + 9 = 0$

B. $x + 7y - 13 = 0$ and $7x - y - 9 = 0$

C. $x - 7y + 13 = 0$ and $7x + y - 9 = 0$

D. $x - 7y - 13 = 0$ and $7x + y + 9 = 0$

Answer: C

Watch Video Solution

63. The straight line through the point of intersection of $ax + by + c = 0$ and $a'x + b'y + c' = 0$ are parallel to the y-axis has the equation

A. $x(ab' - a'b) + (cb' - c'b) = 0$

B. $x(ab' = a'b) + (cb' - c'b) = 0$

C. $y(a'b - ab') + (a'c - ac') = 0$

D. none of these

Answer: A

Watch Video Solution

64. The set of lines ax + by+ c= 0, where 3a+ 2b+ 4c =0, is concurrent at the point:

A. $(3/4, 1/2)$

B. $(1/2, 3/4)$

C. $(-3/4, -1/2)$

D. none of these

Answer: A

Watch Video Solution

65. If a, b, c are in $A.P$ then the lines represented by $ax + by + c = 0$ are concurrent at the point

A. a single line

B. a family of concurrent lines

C. a family of parallel lines

D. none of these

Answer: B

Watch Video Solution

66. If $u = a_1x + b_1y + c_1 = 0, v = a_2x + b_2y + c_2 = 0,$ and $\frac{a_1}{a_2} = \frac{b_1}{b_2} = \frac{c_1}{c_2},$ then the curve $u + kv = 0$ is the same straight line u different straight line not a straight line none of these

A. u=0

B. a family of concurrent lines

C. a family of parallel lines

D. none of these

Answer: A

Watch Video Solution

67. If $u = a_1x + b_1y + c_1 = 0, v = a_2x + b_2y + c_2 = 0,$ and $\frac{a_1}{a_2} = \frac{b_1}{b_2} = \frac{c_1}{c_2},$ then the curve $u + kv = 0$ is the same straight line u different straight line not a straight line none of these

A. a family of concurrent lines

B. a family of parallel line

C. u=-0 or v=0

D. none of these

Answer: B

Watch Video Solution

68. The algebraic sum of the perpendicular distances from $A(x_1, y_1)$, $B(x_2, y_2)$ and $C(x_3, y_3)$ to a variable line is zero. Then the line passes through (A) the orthocentre of $\triangle ABC$ (B) centroid of $\triangle ABC$ (C) incentre of $\triangle ABC$ (D) circumcentre of $\triangle ABC$

A. the orthocentre of ΔABC

B. the centroid of ΔABC

C. the circumcentre of ΔABC

D. none of these

Answer: B

Watch Video Solution

69. If the point(p,5) lies on the parallel to y-axis and passing thorugh the intersection of the lines $2(a^2+1)x+by+4(a^3+a)=0$, the p is equal to

A. 3a

B. $-2a$

C. $-3a$

D. 2a

Answer: B

Watch Video Solution

70. Locus of the image of the point (2, 3) in the line $(2x-3y+4)+k(x-2y+3)=0, k\varepsilon R$, is a : (1) straight line parallel to x-axis. (2) straight line parallel to y-axis (3) circle of radius $\sqrt{2}$ (4) circle of radius $\sqrt{3}$

A. circle of radius $\sqrt{2}$

B. circle of radis $\sqrt{3}$

C. straight line parallel to x-axis

D. straight line parallel to y-axis

Answer: A

Watch Video Solution

71. For the straight lines $4x + 3y - 6 = 0$ and $5x + 12y + 9 = 0,$ find the equation of the bisector of the obtuse angle between them, bisector of the acute angle between them, and bisector of the angle which contains (1, 2)

A. $9x - 7y - 41 = 0$

B. $7x + 9y - 3 = 0$

C. $9x - 7y - 3 = 0$

D. $7x + \ + 9x - 41 = 0$

Answer: A

Watch Video Solution

72. The equation of the bisector of the acute angle between the lines $2x - y + 4 = 0$ and $x - 2y = 1$ is

A. $x + y + 5 = 0$

B. $x - y + 1 = 0$

C. $x - y - 5 = 0$

D. none of these

Answer: B

Watch Video Solution

73. The equations of the bisector of the angle between the line $2x + y - 6 = 0$ and $2x - 4y + 7 = 0$ which contains the point (1,2) is .

A. $6x - 2y - 5 = 0$

B. $2x + 6y - 19 = 0$

C. $6x + 2y - 5 = 0$

D. $2x + 6y + 19 = 0$

Answer: A

Watch Video Solution

74. Find the locus of point of intersection of the lines $x\cos\alpha + y\sin\alpha = a$ and $x\sin\alpha - y\cos\alpha = b$ where alpha is the variable.

A. $x^2 + y^2 = a^2 - b^2$

B. $x^2 - y^2 = a^2 - b^2$

C. $x^2 + y^2 = a^2 + b^2$

D. none of these

Answer: C

Watch Video Solution

75. If O is the origin and Q is a variable points on $x^2 = 4y$. Find the locus of the mid pint of OQ.

A. $y^2 = 2x$

B. $y^2 = x$

C. $x^2 = y$

D. $x^2 = 2y$

Answer: D

Watch Video Solution

76. A variable line through the point $\left(\frac{6}{5}, \frac{6}{5}\right)$ cuts the coordinates axes in the point A and B. If the point P divides AB internally in the ratio $2:1$, show that the equation to the locus of P is :

A. $xy = 2x + y$

B. $5xy = 2x + y$

C. $5xy = 2(2x + y)$

D. $5xy = 2(x + 2y)$

Answer: C

Watch Video Solution

Illustration 18

1. The locus of a point which moves difference of its distance from two fixed straight which are at right angles is equal to the distance from another fixed straight line is

A. a stright line

B. a circle

C. a parabola

D. an ellipse

Answer: A

Watch Video Solution

Section I Solved Mcqs

1. If the quadrilateral formed by the lines $ax + by + c = 0, a'x + b'y + c = 0, ax + by + c' = 0, a'x + b'y + c' =$ has perpendicular diagonals, then $b^2 + c^2 = b'^2 + c'^2$ $c^2 + a^2 = c'^2 + a'^2$ $a^2 + b^2 = a'^2 + b'^2$ (d) none of these

A. $b^2 + c^2 = b^2 + c^2$

B. $c^2 + a^2 = c^2 + a^2$

C. $a^2 + b^2 = a^2 + b^2$

D. none of these

Answer: C

Watch Video Solution

2. If the orthocentre of the triangle formed by the lines $2x + 3y - 1 = 0, x + 2y - 1 = 0, ax + by - 1 = 0$ is at the origin then (a,b) is given by.

A. (6,4)

B. $(- 3, 3)$

C. $(- 8, 8)$

D. $(0, 7)$

Answer: C

Watch Video Solution

3. The straight lines $x + 2y - 9 = 0, 3x + 5y - 5 = 0$, and $ax + by - 1 = 0$ are concurrent, if the straight line $35x - 22y + 1 = 0$ passes through the point (a, b) (b) (b, a) $(- a, \ - b)$ (d) none of these

A. (a,b)

B. (b, c)

C. (a, b)

D. $(-a, b)$

Answer: A

Watch Video Solution

4. Let the algebraic sum of the perpendicular distances from the points $(2, 0), (0, 2) and (1, 1)$ to a variable straight line be zero. Then the line pass through a fixed point whose coordinates are $(1, 1)$ b. $(2, 2)$ c. $(3, 3)$ d. $(4, 4)$

A. $(-1, 1)$

B. $(1, 1)$

C. $(1, -1)$

D. $(-1, -1)$

Answer: B

Watch Video Solution

5. If the point A is symmetric to the point $B(4, -1)$ with respect to the bisector of the first quadrant then AB is

A. $3\sqrt{2}$

B. $5\sqrt{2}$

C. $7\sqrt{2}$

D. $9\sqrt{2}$

Answer: B

Watch Video Solution

6. If the straight lines $ax + by + c = 0$ and $x\cos\alpha + y\sin\alpha = c$ encloses an angle of $\frac{\pi}{4}$ between them and meet the straight line

$x \sin \alpha - y \cos \alpha = 0$ in the point then

A. $a^2 + b^2 = c^2$

B. $a^2 + b^2 = c^2$

C. $a^2 + b^2 = 2c^2$

D. $a^2 + b^2 = 4$

Answer: B

Watch Video Solution

7. A and B are fixed points such that AB=2a. The vertex C of ΔABC such that $\cot A + \cot B$=constant. Then locus of C is

A. perpendicular to AB

B. parallel to AB

C. inclined at an angle A-B to AB

D. none of these

Answer: B

Watch Video Solution

8. Two vertices of a triangle are $(5, -1)$ and $(-2, 3)$. If the orthocentre of the triangle is the origin, then the third vertex is

A. $(4, 7)$

B. $(-4, -7)$

C. $(2, -3)$

D. $(5, -1)$

Answer: B

Watch Video Solution

9. The are enclosed by $2|x| + 3|y| \leq 6$ is

A. 3

B. 12

C. 9

D. 24

Answer: B

Watch Video Solution

10. If two vertices of an equilateral triangle have rational co-ordinates, then for the third vertex which one is most applicable?

A. integral coordinates

B. coordinates which are rational

C. at lest one coordinate irrational

D. coordinates which are irrational

Answer: C

Watch Video Solution

11. The number of integral values of m for which the x-coordinate of the point of intersection of the lines $3x + 4y = 9$ and $y = mx + 1$ is also an integer is

A. 2

B. 0

C. 4

D. 1

Answer: A

Watch Video Solution

12. Area of the parallelogram formed by the lines y = mx, y = mx + 1,y = nx and y =nx+1 equals to

A. $\frac{|m+n|}{(m-n)^2}$

B. $\frac{2}{|m+n|}$

C. $\frac{1}{|m+n|}$

D. $\frac{1}{|m-n|}$

Answer: D

Watch Video Solution

13. The circumcentre of the triangle formed by the lines, $xy+2x+2y+4=0$ and $x+y+2=0$ is-

A. $(-1, -1)$

B. $(0, -1)$

C. $(1, 1)$

D. $(-1, 0)$

Answer: A

Watch Video Solution

14. The lines $p(p^2+1)x-y+q=0$ and $(p^2+1)^2x+(p^2+1)y+2q=0$ are perpendicular to a common line for

A. no value of p

B. exactly one value of p

C. exactly two values of p

D. more than two value of p

Answer: B

Watch Video Solution

15. A straight line through the origin 'O' meets the parallel lines $4x+2y=9$ and $2x+y=-6$ at points P and Q respectively. Then the point 'O' divides the segment PQ in the ratio

A. $1:2$

B. $3:4$

C. $2:1$

D. $4:3$

Answer: B

Watch Video Solution

16. The point (3,2) is reflected in the y-axis and then moved a distance of 5 units towards the negative side of y-axis . The coordinate of the point thus obtained , are

A. (3,-3)

B. (-3,3)

C. (3,3)

D. (-3,-3)

Answer:

Watch Video Solution

17. If a, b, c are in harmonic progression, then the straight line $\left(\frac{x}{a}\right)+\left(\frac{y}{b}\right)+\left(\frac{1}{c}\right)=0$ always passes through a fixed point. Find that point.

A. (-1,2)

B. (1,-2)

C. (-1,-2)

D. (1,2)

Answer: B

Watch Video Solution

18. Vertices of a variable triangle are $(3, 4), (5\cos\theta, 5\sin\theta)$ and $(5\sin\theta, -5\cos\theta)$, where $\theta \in \mathbb{R}$. Locus of it's orthocentre is

A. $(x+y-1)^2 + (x-y-7)^2 = 100$

B. $(x+y-7)^2 + (x-y-1)^2 = 100$

C. $(x+y-7)^2 + (x+y-1)^2 = 100$

D. $(x+y-7)^2 + (x-y+1)^2 = 100$

Answer:

Watch Video Solution

19. If point $P(\alpha, \alpha^2 - 2)$ lies inside the triangle formed by the lines $x + y = 1, y = x + 1$ and $y = -1$ then $\alpha \in$

A. $(-\sqrt{3}, \sqrt{3})$

B. $\left(\frac{1-\sqrt{13}}{2}, -1\right) \cup \left(1, \frac{-1+\sqrt{13}}{2}\right)$

C. [-1,1]

D. $\left(\frac{1-\sqrt{13}}{2}, \frac{-1+\sqrt{13}}{2}\right)$

Answer: B

Watch Video Solution

20. $A(3, 4), B(0, 0)$ and $c(3, 0)$ are vertices of ΔABC. If 'P' is the point inside the ΔABC, such that $d(P, BC) \leq$ min. $\{d(P, AB), d(P, AC)\}$. Then the maximum of $d(P, BC)$ is.(where $d(P, BC)$ represent distance between P and BC).

A. 1

B. $1/2$

C. 2

D. none of these

Answer:

Watch Video Solution

21. The line parallel to the X-axis and passing through the point of intersection of the lin $ax + 2by + 3b = 0$ and $bx - 2ay - 3a = 0$ where $(a, b) \neq (0, 0)$ is

A. above the x-axis at a distance of 2/3 from it .

B. above the x-axis at a distance of 3/2 from it .

C. below the x-axis at a distance of 2/3 from it.

D. below the x-axis at a distance of 3/2 from it

Answer:

Watch Video Solution

22. $lfP\left(1 + \frac{1}{\sqrt{2}}, 2 + \frac{1}{\sqrt{2}}\right)$ be any point on a line, then the range of values of t for which the point P lies between the parallel lines x+ 2y= 1 and 2x+ 4y=15 is:

A. $\left(\frac{-4\sqrt{2}}{5}, \frac{5\sqrt{2}}{6}\right)$

B. $\left(0, \frac{5\sqrt{2}}{6}\right)$

C. $\left(\frac{-4\sqrt{2}}{5}, 0\right)$

D. none of these

Answer:

Watch Video Solution

23. If the point (a , a) falls between the lines |x + y| = 2. then .

A. |a| =2

B. |a| =1

C. $|a| < 1$

D. $|a| < \frac{1}{2}$

Answer: C

Watch Video Solution

Watch Video Solution

24. The side AB of an isosceles triangle is along the axis of X with vertices A (-1,0) and AB =AC. The equation of the side BC when $\angle A = 120^\circ$ and $BC = 4\sqrt{3}$ is :

A. $x + \sqrt{3}y - 3 = 0$

B. $\sqrt{3}x + y = 3$

C. $x + y = \sqrt{3}$

D. none of these

Answer:

Watch Video Solution

25. Point $P(2, 4)$ is translated through a distance $3\sqrt{2}$ units measured parallel to the line $y - x - 1 = 0$ in the directionof decreasing ordinates to reach at Q. If R is the imageof Q with respect to the line $y - x - 1 = 0$

, then thecoordinates of R are given by (1) $(5, 7)$ (2) $(-1, 1)$ (3) $(6, 6)$ (4) $(0, 0)$

A. (-1,1)

B. (5,7)

C. (6,6)

D. (0,0)

Answer:

Watch Video Solution

26. If the distance of any point (x, y) from origin is defined as $d(x, y) = \max\{|x|, |y|\}$, then the locus of the point (x, y) where $d(x, y) = 1$ is

A. a circle

B. a square

C. a triangle

D. none of these

Answer: B

Watch Video Solution

27. A family of lines is given by $(1+2\lambda)x+(1-\lambda)y+\lambda=0$ being a parameter . The line belonging to this family at the maximum distance from the point (1,4) is $ax+by+c=0$, then find the value of $\frac{a+b+c}{16}$

A. 4x - y + 1 = 0

B. 33x + 12y 7 = 0

C. 12 x + 33y = 7

D. none of these

Answer: C

Watch Video Solution

28. In the quadratic equation $ax^2 + bx + c = 0$, if $\Delta = b^2 - 4ac$ and $\alpha + \beta, \alpha^2 + \beta^2, \alpha^3 + \beta^3$ are in GP. where α, β are the roots of $ax^2 + bx + c = 0$, then

A. (1,-1)

B. (1,1)

C. (-1/6 , -7/6)

D. (1/6 , 7/6)

Answer: C

Watch Video Solution

29. Find the coordinates of one vertex of an equilateral triangle with centroid at the origin and the opposite side $x + y - 2 = 0$.

A. (-1,1)

B. (2,2)

C. (-2,-2)

D. none of these

Answer: C

Watch Video Solution

30. Let A(1, 2), B(3, 4) be two points and C(x, y) be a point such that area of ΔABC is 3 sq. units and $(x-1)(x-3)+(y-2)(y-4)=0$. Then number of positions of C, in the xy plane is

A. 2

B. 4

C. 8

D. none of these

Answer:

Watch Video Solution

31. The co-ordinates of the four vertices of quadrilateral are $(-2, 4), (-1, 2), (1, 2)$ and $(2, 4)$, taken in order. The equation of the line through the vertex $(-1, 2)$ and dividing the quadrilateral in two`equal parts is:

A. x + 1 = 0

B. x + y = 1

C. x - y + 3 = 0

D. none of these

Answer:

Watch Video Solution

32. The bisector of the acute angle formed between the lines 4x - 3y + 7 = 0 and 3x - 4y + 14 = 0 has the equation

A. x + y + 3 = 0

B. x - y - 3 = 0

C. x - y + 3 =0

D. 3x - y - 7 = 0

Answer: C

Watch Video Solution

33. The equation of the bisector of that angle between the lines x + y = 3 and 2x - y = 2 which contains the point (1,1) is

A. $(\sqrt{5}-2\sqrt{2})x+(\sqrt{5}+\sqrt{2})y-3\sqrt{5}+2\sqrt{2}=0$

B. $(\sqrt{5}+2\sqrt{2})x+(\sqrt{5}-\sqrt{2})y-3\sqrt{5}-2\sqrt{2}=0$

C. 3x = 10

D. none of these

Answer: A

Watch Video Solution

34. If the area of the parallelogram formed by the lines 2x - 3y + a = 0 , 3x - 2y - a = 0 , 2x - 3y + 3a = 0 and 3x - 2y - 2a = 0 is 10 square units , then a =

A. ± 1

B. $\pm$ 10

C. $\pm$ 5

D. none of these

Answer: C

Watch Video Solution

35. If a vertex of an equilateral triangle is the origin and the side opposite to it has the equation x+y=1, then orthocentre of the triangle is :

A. (1/3 , 1/3)

B. $\left(\sqrt{2}/3, \sqrt{2}/3\right)$

C. (2/3 , 2/3)

D. none of these

Answer:

Watch Video Solution

36. Let $A(3, 4)$ and $B(5, 8)$be two points. If C is a point on the x-axis such that $AC + BC$ is minimum then the co ordinates of C are

A. (5/3 , 0)

B. (1/3 , 0)

C. (3,0)

D. none of these

Answer:

Watch Video Solution

37. The equation of straight line equally inclined to the axes and equidistant from the point $(1, -2)$ and $(3, 4)$ is:

A. x + y + 1 = 0

B. x + y + 2 = 0

C. x - y - 2 = 0

D. x -y - 1 = 0

Answer: D

Watch Video Solution

38. The point $A(2, 1)$ is shifted by $3\sqrt{2}$ unit distance parallel to the line $x + y = 1$ in the direction of increasing ordinate to reach a point B. Find the image of B by the line $x + y = 1$.

A. (5,-2)

B. (-3,2)

C. (5,4)

D. (-1,4)

Answer:

Watch Video Solution

39. The equation of the line AB is $y = x$. If A and B lie on the same side of the line mirror $2x - y = 1$, then the equation of the image of AB is (a) $x + y - 2 = 0$ (b) $8x + y - 9 = 0$ (c) $7x - y - 6 = 0$ (d) `None of these

A. x + y - 2 = 0

B. 8x + y - 9 = 0

C. 7x - y - 6 = 0

D. none of these

Answer:

Watch Video Solution

40. If a ray travelling along the line $x = 1$ gets reflected from the line x + y = 1, then the eqaution the line along which the reflected ray travels is

A. y = 0

B. x - y = 1

C. x = 0

D. none of these

Answer:

Watch Video Solution

41. Equation of the bisector of angle B of the triangle ABC is $y = x$. If A is $(2, 6)$ and B is $(1, 1)$; equation of side BC is (A) $2x + y - 3 = 0$ (B) $x - 5y + 4 = 0$ (C) $x - 6y + 5 = 0$ (D) none of these

A. 2x + y - 3 = 0

B. x - 5y + 4 = 0

C. x - 6y + 5 = 0

D. none of these

Answer:

Watch Video Solution

42. Let $A3(0, 4)$ and $Bs(21, 0) \in R$. Let the perpendicular bisector of AB at M meet the y-axis at R. Then the locus of midpoint P of MR is $y = x^2 + 21$

A. $x^2 + y^2 = \frac{1}{4}$

B. $(y - 2)^2 - x^2 = 4$

C. $y + x^2 = 2$

D. $3x^2 + y^2 = 8$

Answer: C

Watch Video Solution

43. Let A and B have coordinates (x_1, y_1) and (x_2, y_2) respectively . We define the distance between A and B as

d (A , B) = max $\{|x_2 - x_1|, |y_2 - y_1|\}$

If d (A, O) = 1 , where O is the origin , then the locus of A has an area of

A. 1sq. Unit

B. 2 sq. units

C. 4sq. units

D. 1/4 sq. units

Answer: C

Watch Video Solution

44. Number of integral points (integral points means both the co-ordinates should be integer) exactly in the interior of the triangle with

vertices $(0, 0), (0, 15)$ and $Or(15, 0)$ is

A. 133

B. 190

C. 233

D. 105

Answer: B

Watch Video Solution

45. Prove that the locus of the centroid of the triangle whose vertices are $(a\cos t, a\sin t), (b\sin t, -b\cos t),$ and $(1, 0)$, where t is a parameter, is circle.

A. $(3x+1)^2 + (3y)^2 = a^2 - b^2$

B. $(3x-1)^2 = a^2 - b^2$

C. $(3x-1)^2 + (3y)^2 = a^2 + b^2$

D. $(3x+1)^2+(3y)^2=a^2+b^2$

Answer:

Watch Video Solution

46. The locus of a point which moves difference of its distance from two fixed straight which are at right angles is equal to the distance from another fixed straight line is

A. a straight line

B. a circle

C. a parabola

D. an ellipse

Answer: A

Watch Video Solution

47. If the sum of the distances of a point from two perpendicular lines in a plane is 1, then its locus is a square (b) a circle a straight line (d) two intersecting lines

A. a circle

B. an ellipse

C. a hyperbola

D. none of these

Answer:

Watch Video Solution

48. distance of the lines $2x - 3y - 4 = 0$ from the point $(1, 1)$ measured paralel to the line $x + y = 1$ is

A. $\sqrt{2}$

B. $\frac{5}{\sqrt{2}}$

C. $\frac{1}{\sqrt{2}}$

D. 6

Answer:

Watch Video Solution

49. ABC is an isosceles triangle. If the coordinates of the base are $B(1, 3)$ and $C(-2, 7)$, the coordinates of vertex A can be $(1, 6)$ (b) $\left(-\frac{1}{2}, 5\right)$ $\left(\frac{5}{6}, 6\right)$ (d) none of these

A. (1,6)

B. (1/2 , 5)

C. (5/6 , 6)

D. none of these

Answer:

Watch Video Solution

50. The co-ordinate axes are rotated about the origin O in the counter-clockwise direction through an angle 60° If p and q are the intercepts made on the new axes by a straight line whose equation referred to the original axes is x + y = 1 , then $\frac{1}{p^2} + \frac{1}{q^2} =$

A. 2

B. 3

C. 6

D. 8

Answer: A

Watch Video Solution

51. If the equation of the locus of a point equidistant from the points (a_1, b_1) and (a_2, b_2) is $(a_1 - a_2)x + (b_1 - b_2)y + c = 0$, then the value

of c is $aa2 - a22 + b12 - b22$ $\sqrt{a12 + b12 - a22 - b22}$ $\frac{1}{2}(a12 + a22 + b12 + b22)$ $\frac{1}{2}(a22 + b22 - a12 - b12)$

A. $\sqrt{a_1^2 + b_1^2 - a_2^2 - b_2^2}$

B. $\frac{1}{2}(a_2^2 + b_2^2 - a_1^2 - b_1^2)$

C. $a_1^2 - a_2^2 + b_1^2 - b_2^2$

D. $\frac{1}{2}(a_1^2 + a_2^2 + b_1^2 + b_2^2)$

Answer: B

Watch Video Solution

52. Let A (2,-3) and B(-2,1) be vertices of a triangle ABC. If the centroid of this triangle moves on line 2x + 3y = 1, then the locus of the vertex C is the line :

A. 3x - 2y = 3

B. 2x - 3y = 7

C. 3x + 2y = 5

D. 2x + 3y = 9

Answer: D

Watch Video Solution

53. The equation of the straight line passing through the point $(4.\ 3)$ and making intercepts on the co ordinate axes whose sum is -1, is

A. $\frac{x}{2} - \frac{y}{3} = 1$ and $\frac{x}{-2} + \frac{y}{1} = 1$

B. $\frac{x}{2} - \frac{y}{3} = -1$ and $\frac{x}{-2} + \frac{y}{1} = -1$

C. $\frac{x}{2} + \frac{y}{3} = 1$ and $\frac{x}{2} + \frac{y}{1} = 1$

D. $\frac{x}{2} + \frac{y}{3} = -1$ and $\frac{x}{-2} + \frac{y}{1} = -1$

Answer: A

Watch Video Solution

54. The locus of the orthocentre of the triangle formed by the lines $(1+p)x - py + p(1+p) = 0, (1+q)x - qy + q(1+q) = 0$ and y = 0, where $p \neq \cdot q$, is (A) a hyperbola (B) a parabola (C) an ellipse (D) a straight line

A. hyperbola

B. a parabola

C. an ellipse

D. a straight line

Answer: D

Watch Video Solution

55. A straight line L through the point (3,-2) is inclined at an angle 60° to the line $\sqrt{3}x + y = 1$ If L also intersects the x-axis then the equation of L is

A. $\sqrt{3}x + y + 2 - 3\sqrt{3} = 0$

B. $y - \sqrt{3}x + 2 + 3\sqrt{3} = 0$

C. $\sqrt{3}y - x + 3 + 2\sqrt{3} = 0$

D. $\sqrt{3}y + x - 3 + 2\sqrt{3} = 0$

Answer:

Watch Video Solution

56. IfA(2,-3) and B(-2, 1) are two vertices of a triangle and third vertex moves on the line 2x +3y 9,th the locus of the centroid of the triangle is 21. AIEEE-2011 (1) x-y=1 (2) 2x + 3y = 1 (3) 2x + 3y = 3 (4) 2x-3y = 1

A. 2x + 3y = 1

B. 2x + y = 3

C. 2x - 3y = 1

D. x - y = 1

Answer: A

Watch Video Solution

57. A ray of light along $x + \sqrt{3}y = \sqrt{3}$ gets reflected upon reaching x-axis, the equation of the reflected ray is

A. $y = x + \sqrt{3}$

B. $\sqrt{3}y = x - \sqrt{3}$

C. $y = \sqrt{3}x - \sqrt{3}$

D. $\sqrt{3}y = x - 1$

Answer: B

Watch Video Solution

58. Let PS be the median of the triangle with vertices $P(2, 2), Q(6, -1) and R(7, 3)$ Then equation of the line passing

through $(1, -1)$ and parallel to PS is $2x - 9y - 7 = 0$

$2x - 9y - 11 = 0$ $2x + 9y - 11 = 0$ $2x + 9y + 7 = 0$

A. 4x + 7y + 3 = 0

B. 2x - 9y - 11 = 0

C. 4x - 7y + 11 = 0

D. 2x + 9y + 7 = 0

Answer: D

Watch Video Solution

59. For a point P in the plane, let $d_1(P) and d_2(P)$ be the distances of the point P from the lines $x - y = 0 and x + y = 0$ respectively. The area of the region R consisting of all points P lying in the first quadrant of the plane and satisfying $2 \leq d_1(P) + d_2(P) \leq 4,$ is

A. 4 sq.units

B. 6 units

C. 8 sq. units

D. 2 sq. units

Answer: B

Watch Video Solution

60. The area of region bounded by the lines y=x,y=0 and $x = \sin^{-1}(a^4+1) + \cos^{-1}(a^4+1) - \tan^{-1}(a^4+1)$ is

A. $\frac{\pi}{8} - \frac{a^2}{4}$

B. $\frac{\pi^2}{8} - \frac{a^2}{2}$

C. $\frac{\pi^2}{16}$

D. $\frac{\pi^2}{32}$

Answer: D

Watch Video Solution

61. A ray of light is incident along a line which meets another line, $7x - y + 1 = 0$, at the point (0, 1). The ray isthen reflected from this point along the line, $y + 2x = 1$. Then the equation of the line of incidence of the ray of light is (A) $41x + 38y - 38 = 0$ (B) $41x - 38y + 38 = 0$ (C) $41x + 25y - 25 = 0$ (D) $41x - 25y + 25 = 0$

A. 41x + 38y - 38 = 0

B. 41 x - 38y + 38 = 0

C. 41x + 25y - 25 = 0

D. 41 x - 25y + 25 = 0

Answer: B

Watch Video Solution

62. Two sides of a rhombus are along the lines,$x - y + 1 = 0$ and $7x - y - 5 = 0$. If its diagonals intersect at $(- 1, - 2)$, then which

one of the following is a vertex of this rhombus ? (1) $(-3, -9)$ (2) $(-3, -8)$ (3) $\left(\frac{1}{3}, -\frac{8}{3}\right)$ (4) $\left(-\frac{10}{3}, -\frac{7}{3}\right)$

A. (-3 , -8)

B. $\left(\frac{1}{3}, -\frac{8}{3}\right)$

C. $\left(-\frac{10}{3}, -\frac{7}{3}\right)$

D. (-3 , -9)

Answer: B

Watch Video Solution

63. In a triangle ABC , right angled at the vertex A , if the position vectors of A , B and C are respectively $3\hat{i} + \hat{j} - \hat{k}, -\hat{i} + 3\hat{j} + p\hat{k}$ and $5\hat{i} + q\hat{j} - 4\hat{k}$, then the point (p,q) lies on a line

A. parallel to y-axis

B. making an acute angle with the positive direction of x-axis

C. parallel to x-axis

D. making an obtuse angle with the positive direction of x axis

Answer: B

Watch Video Solution

64. If a variable line drawn through the intersection of the lines $\frac{x}{3}+\frac{y}{4}=1$and $\frac{x}{4}+\frac{y}{3}=1$ meets the coordinate axes at A and $B, (A \neq B),$ then the locus of the midpoint of AB is (A) $6xy=7(x+y)$ (B) $4(x+y)^2-28(x+y)+49=0$ (C) $7xy=6(x+y)$ (D) $14(x+y)^2-97(x+y)+168=0$

A. 7x y = 6 (x + y)

B. 6xy = 7(x + y)

C. $4(x+y)^2-28(x+y)+49=0$

D. $14(x+y)^2-97(x+y)+168=0$

Answer: A

Watch Video Solution

Section 1 Solved Mcqs Example

1. Two vertices of a triangle are (3,-2) and (-2,3) and its orthocentre is (-6,1) . Then the third vertex of this triangle can not lie on the line

A. 6 x + y = 0

B. 4x + y = 2

C. 5x + y = 2

D. 3x + y = 3

Answer: C

Watch Video Solution

Section Ii Assertion Reason Type Mcqs

1. Statement -1 : The lines (a + b) x + 2(a - b) y = 2a are concurrent at the point (1, 1/2) .

Statement-2 : $L_1 + \lambda L_2 = 0$ represents the equation of family of lines passing through the intersection of the lines $L_1 = 0$ and $L_2 = 0$ for all non - zero finite value of λ

A. Statement -1 is True , Statement - 2 is true , Statement- 2 is a correct explanation for statement - 1

B. Statement-1 is True , Statement-2 is True , Statement -2 is not a correct explanation for Statement - 1 .

C. Statement-1 is True , Statement - 2 is False .

D. Statement - 1 is False , Statement -2 is True .

Answer: A

Watch Video Solution

2. Statement-1: Reflection of the point (-3, 2) in the line x + y = 0 is (-2, 3).Statement-2: The reflection of a point $P(\alpha, \beta)$ in the line ax+by+c=0 is the point $Q(\alpha', \beta')$if $\left(\frac{\alpha+\alpha'}{2}, \frac{\beta+\beta'}{2}\right)$ lies on the line

A. Statement -1 is True , Statement - 2 is true , Statement- 2 is a correct explanation for statement - 2

B. Statement-1 is True , Statement-2 is True , Statement -2 is not a correct explanation for Statement - 1 .

C. Statement-1 is True , Statement - 2 is False .

D. Statement - 1 is False , Statement -2 is True .

Answer: C

Watch Video Solution

3. Statement - 1 : If the perpendicular bisector of the line segment joining points A (a,3) and B(1,4) has y-intercept -4 , then $a = \pm 4$.

Statement- 2 : Locus of a point equidistant from two given points is the perpendicular bisector of the line joining the given points .

A. Statement -1 is True , Statement - 2 is true , Statement- 2 is a correct explanation for statement - 3

B. Statement-1 is True , Statement-2 is True , Statement -2 is not a correct explanation for Statement - 1 .

C. Statement-1 is True , Statement - 2 is False .

D. Statement - 1 is False , Statement -2 is True .

Answer: A

Watch Video Solution

4. Consider the system of equations

$$a_1x + b_1y + c_1z = 0$$

$$a_2x + b_2y + c_2z = 0$$

$a_3x + b_3y + c_3z = 0$

If $\begin{vmatrix} a_1 & b_1 & c_1 \\ a_2 & b_2 & c_2 \\ a_3 & b_3 & c_3 \end{vmatrix} = 0$, then the system has

A. Statement -1 is True , Statement - 2 is true , Statement- 2 is a correct explanation for statement - 4

B. Statement-1 is True , Statement-2 is True , Statement -2 is not a correct explanation for Statement - 1 .

C. Statement-1 is True , Statement - 2 is False .

D. Statement - 1 is False , Statement -2 is True .

Answer: A

Watch Video Solution

5. Statement -1 : The circumcentre of the triangle formed by the lines x + y = 0 , x - y = 0 and x + 5 = 0 (- 5 , 0) .

Statement-2 : Cicumcentre of a triangle lies inside the triangle

A. Statement -1 is True , Statement - 2 is true , Statement- 2 is a correct explanation for statement - 5

B. Statement-1 is True , Statement-2 is True , Statement -2 is not a correct explanation for Statement - 1 .

C. Statement-1 is True , Statement - 2 is False .

D. Statement - 1 is False , Statement -2 is True .

Answer: C

Watch Video Solution

6. Statement 1: Each point on the line $y - x + 12 = 0$ is equidistant from the lines $4y + 3x - 12 = 0, 3y + 4x - 24 = 0$ Statement 2: The locus of a point which is equidistant from two given lines is the angular bisector of the two lines.

A. Statement -1 is True , Statement - 2 is true , Statement- 2 is a correct explanation for statement - 6

B. Statement-1 is True , Statement-2 is True , Statement -2 is not a correct explanation for Statement - 1 .

C. Statement-1 is True , Statement - 2 is False .

D. Statement - 1 is False , Statement -2 is True .

Answer: A

Watch Video Solution

7. Prove that the locus of the centroid of the triangle whose vertices are $(a\cos t, a\sin t), (b\sin t, -b\cos t),$ and $(1, 0)$, where t is a parameter, is circle.

A. Statement -1 is True , Statement - 2 is true , Statement- 2 is a correct explanation for statement - 7

B. Statement-1 is True , Statement-2 is True , Statement -2 is not a correct explanation for Statement - 1 .

C. Statement-1 is True , Statement - 2 is False .

D. Statement - 1 is False , Statement -2 is True .

Answer: B

Watch Video Solution

8. Statement -1 : The line $3x + 2y = 24$ meets the coordinates axes at A and B , and the perpendicular bisector of AB meets the line through (0,-1) parallel to the x-axis at C . The area of Δ ABC is 91 square units .

Statement-2 : Area of the triangle with vertices at (a,0) , (0,b) and (a , b) is ab/2 sq. units .

A. Statement -1 is True , Statement - 2 is true , Statement- 2 is a correct explanation for statement - 8

B. Statement-1 is True , Statement-2 is True , Statement -2 is not a correct explanation for Statement - 1 .

C. Statement-1 is True , Statement - 2 is False .

D. Statement - 1 is False , Statement -2 is True .

Answer: B

Watch Video Solution

9. Statement - 1 : If non-zero numbers a , b , c are in H.P. , then the equation $\frac{x}{a}+\frac{y}{b}=\frac{1}{c}$ represents a family of concurrent lines .

Statement- 2 : A linear equation px + qy = 1 in x , y represents a family of straight lines passing through a fixed point iff there is a linear relation between p and q .

A. Statement -1 is True , Statement - 2 is true , Statement- 2 is a correct explanation for statement - 9

B. Statement-1 is True , Statement-2 is True , Statement -2 is not a correct explanation for Statement - 1 .

C. Statement-1 is True , Statement - 2 is False .

D. Statement - 1 is False , Statement -2 is True .

Answer: A

Watch Video Solution

10. Statement - 1 : Equations $(2 \pm \sqrt{3})x - y = 1 \pm 2\sqrt{3}$ represent two sides of an equilateral triangle having one vertex (2 , 3) and x + y - 2 = 0 as the opposite side .

Statement - 2 : The equation of the lines passing through (x_1, y_1) and making constant angle α with the line y = mx + c are given by

$$y - y_1 = \frac{m \pm \tan\alpha}{1 \pm \tan\alpha}(x - x_1)$$

A. Statement -1 is True , Statement - 2 is true , Statement- 2 is a correct explanation for statement - 10

B. Statement-1 is True , Statement-2 is True , Statement -2 is not a correct explanation for Statement - 1 .

C. Statement-1 is True , Statement - 2 is False .

D. Statement - 1 is False , Statement -2 is True .

Answer: A

Watch Video Solution

Watch video solution

11. Statement - 1 : For the straight lines 3x - 4y + 5 = 0 and 5x + 12 y - 1 = 0 , the equation of the bisector of the angle which contains the origin is 16 x + 2 y + 15 = 0 and it bisects the acute angle between the given lines .

statement - 2 : Let the equations of two lines be $a_1x + b_1y + c_1 = 0$ and $a_2x + b_2y + c_2 = 0$ where c_1 and c_2 are positive . Then , the bisector of the angle containing the origin is given by

$$\frac{a_1x + b_1y + c_1}{\sqrt{a_2^2 + b_1^2}} = \frac{a_2x + b_2y + c_2}{\sqrt{a_2^2 + b_2^2}}$$

If $a_1a_2 + b_1b_2 > 0$, then the above bisector bisects the obtuse angle between given lines .

A. Statement -1 is True , Statement - 2 is true , Statement- 2 is a correct explanation for statement - 11

B. Statement-1 is True , Statement-2 is True , Statement -2 is not a correct explanation for Statement - 1 .

C. Statement-1 is True , Statement - 2 is False .

D. Statement - 1 is False , Statement -2 is True .

Answer: D

Watch Video Solution

12. ABC is a triangle formed by the lines $xy = 0$ and $x + y = 1$.

Statement - 1 : Orthocentre of the triangle ABC is at the origin .

Statement - 2 : Circumcentre of ΔABC is at the point (1/2 , 1/2) .

A. Statement -1 is True , Statement - 2 is true , Statement- 2 is a correct explanation for statement - 12

B. Statement-1 is True , Statement-2 is True , Statement -2 is not a correct explanation for Statement - 1 .

C. Statement-1 is True , Statement - 2 is False .

D. Statement - 1 is False , Statement -2 is True .

Answer: B

Watch Video Solution

13. The lines $L_1 : y - x = 0$ and $L_2 : 2x + y = 0$ intersect the line $L_3 : y + 2 = 0$ at P and Q respectively . The bisectors of the acute angle between L_1 and L_2 intersect L_3 at R .

Statement 1 : The ratio PR : RQ equals $2\sqrt{2} : \sqrt{5}$

Statement - 2 : In any triangle , bisector of an angle divides the triangle into two similar triangles .

A. Statement -1 is True , Statement - 2 is true , Statement- 2 is a correct explanation for statement - 13

B. Statement-1 is True , Statement-2 is True , Statement -2 is not a correct explanation for Statement - 1 .

C. Statement-1 is True , Statement - 2 is False .

D. Statement - 1 is False , Statement -2 is True .

Answer: C

Watch Video Solution

14. The lines $L_1 : y - x = 0$ and $L_2 : 2x + y = 0$ intersect the line $L_3 : y + 2 = 0$ at P and Q respectively . The bisectors of the acute angle between L_1 and L_2 intersect L_3 at R .

Statement 1 : The ratio PR : RQ equals $2\sqrt{2} : \sqrt{5}$

Statement - 2 : In any triangle , bisector of an angle divides the triangle into two similar triangles .

A. Statement -1 is True , Statement - 2 is true , Statement- 2 is a correct explanation for statement - 14

B. Statement-1 is True , Statement-2 is True , Statement -2 is not a correct explanation for Statement - 1 .

C. Statement-1 is True , Statement - 2 is False .

D. Statement - 1 is False , Statement -2 is True .

Answer: A

Watch Video Solution

Section Ii Assertion Reason Type Mcqs

1. Let L be the line y = 2x , in the two dimensional plane .

Statement 1 : The image of the point (0,1) in L is the point (4/5 , 3/5)

Statement 2 : The points (0,1) and (4/5 , 3/5) lie on opposite sides of the line L and are at equal distance from it .

A. Statement -1 is True , Statement - 2 is true , Statement- 2 is a correct explanation for statement - 15

B. Statement-1 is True , Statement-2 is True , Statement -2 is not a correct explanation for Statement - 1 .

C. Statement-1 is True , Statement - 2 is False .

D. Statement - 1 is False , Statement -2 is True .

Answer: A

Watch Video Solution

Exercise

1. If $P = (1, 0); Q = (-1.0) \& R = (2, 0)$ are three given points, then the locus of the points S satisfying the relation, $SQ^2 + SR^2 = 2SP^2$ is -

A. a straight line parallel to x-axis

B. circle through origin

C. circle with centre at the origin

D. a straight line parallel to y-axis

Answer: D

Watch Video Solution

2. Find the locus of the mid-point of the portion of the line $x \cos \alpha + y \sin \alpha = p$ which is intercepted between the axes.

A. $x^2 + y^2 = 4p^2$

B. $\frac{1}{x^2} + \frac{1}{y^2} = \frac{4}{p^2}$

C. $x^2 + y^2 = \frac{4}{p^2}$

D. $\frac{1}{x^2} + \frac{1}{y^2} = \frac{2}{p^2}$

Answer: B

Watch Video Solution

3. Locus of the point of intersection of the lines $x \cos \alpha + y \sin \alpha = a$ and $x \sin \alpha - y \cos \alpha = b$ where α is variable.

A. $2(x^2 + y^2) = a^2 + b^2$

B. $x^2 - y^2 = a^2 - b^2$

C. $x^2 + y^2 = a^2 + b^2$

D. none of these

Answer: C

Watch Video Solution

4. if x and y coordinates of a point P in $x-y$plane are given by $x=(u\cos\alpha)t, y=(u\sin\alpha)t-\frac{1}{2}gt^2$where t is a aprameter and u, α, g the constants. Then the locus of the point P is a parabola then whose vertex is:

A. a circle

B. a parabola

C. an ellipse

D. none of these

Answer: B

Watch Video Solution

5. If $A(\cos\alpha, \sin\alpha), B(\sin\alpha, -\cos\alpha), C(1, 2)$ are the vertices of $ABC,$ then as α varies, find the locus of its centroid.

A. $x^2+y^2-2x-4y+1=0$

B. $3(x^2 - y^2) - 2x - 4y + 1 = 0$

C. $x^2 + y^2 - 2x - 4y + 3 = 0$

D. none of these

Answer: B

Watch Video Solution

6. If A and B are two fixed points, then the locus of a point which moves in such a way that the angle APB is a right angle is

A. a circle

B. an ellipse

C. a parabola

D. none of these

Answer: A

Watch Video Solution

7. If a variable line passes through the point of intersectionof the lines $x + 2y - 1 = 0$ and $2x - y - 1 = 0$ and meets the coordinate axes in A and B, then the locus of the midpoint of AB is : (A) $x + 3y = 0$ (B) $x + 3y = 10$ (C) $x + 3y = 10xy$ (D) None of these

A. x + 3y = 0

B. x + 3y = 10

C. x + 3y = 10xy

D. none of these

Answer: C

Watch Video Solution

8. A variable straight line is drawn through the point of intersection of the straight lines $\frac{x}{a} + \frac{y}{b} = 1$ and $\frac{x}{b} + \frac{y}{a} = 1$ and meets the

coordinate axes at A and B. Show that the locus of the midpoint of AB is the curve $2xy(a+b) = ab(x+y)$

A. $\alpha\beta(x+y) = xy(\alpha+\beta)$

B. $\alpha\beta(x+y) = 2xy(\alpha+\beta)$

C. $(\alpha+\beta)(x+y) = 2\alpha\beta xy$

D. none of these

Answer: B

Watch Video Solution

9. The nearest point on the line $3x + 4y = 25$ from the origin is

A. (-4,5)

B. (3 , -4)

C. (3,4)

D. (3, 5)

Answer: B

Watch Video Solution

10. The distance between the parallel lines given by $(x+7y)^2+4\sqrt{2}(x+7y)-42=0$ is

A. $4/5$

B. $4\sqrt{2}$

C. 2

D. $10\sqrt{2}$

Answer: A

Watch Video Solution

11. The image of the point (-1,3) by the line x - y = 0 , is

A. (3,-1)

B. (1 , -3)

C. (-1,-1)

D. (3 ,3)

Answer: b

Watch Video Solution

12. If $A(1, 1), B(\sqrt{3}+1, 2)$ and $C(\sqrt{3}, \sqrt{3}+2)$ are three vertices of a square, then the diagonal through B is

A. $y = (\sqrt{3}-2)x + (3-\sqrt{3})$

B. $y = 0$

C. y = x

D. none of these

Answer: D

Watch Video Solution

13. If $)-4,0)$ and $(1,-1)$ are two vertices of a triangle of area $4sq\dot{u}nits,$ then its third vertex lies on $y=x$ (b) $5x+y+12=0$ $x+5y-4=0$ (d) $x+5y+12=0$

A. y = x

B. 5x + y + 12 = 0

C. x + 5y - 4 = 0

D. none of these

Answer: C

Watch Video Solution

14. Equation of a straight line passing through the point of intersection of $x-y+1=0$ and $3x+y-5=0$ are perpendicular to one of them is

A. x + y + 3 = 0

B. x - y -3 = 0

C. x - 3y - 5 =0

D. x -3y + 5 = 0

Answer: D

Watch Video Solution

15. The distance between the lines $5x - 12y + 65 = 0$ and $5x - 12y - 39 = 0$ is :

A. 4

B. 16

C. 2

D. 8

Answer: D

Watch Video Solution

16. Prove that the locus of the centroid of the triangle whose vertices are $(a\cos t, a\sin t), (b\sin t, -b\cos t),$ and $(1, 0)$, where t is a parameter, is circle.

A. $(3x-1)^2+(3y)^2=a^2-b^2$

B. $(3x-1)^2+(3y)^2=a^2+b^2$

C. $(3x+1)^2+(3y)^2=a^2+b^2$

D. $(3x+1)^2+(3y)^2=a^2-b^2$

Answer: B

Watch Video Solution

17. The equation of the line with gradient $-\frac{3}{2}$ which is concurrent with the lines $4x+3y-7=0$ and $8x+5y-1=0$

A. 3x + 2y - 2 = 0

B. 3x + 2y - 63 = 0

C. 2y - 3x -2 = 0

D. none of these

Answer: A

Watch Video Solution

18. The point of intersection of the lines $\frac{x}{a}+\frac{y}{b}=1$ and $\frac{x}{b}+\frac{y}{a}=1$ lies on the plane

A. x - y = 0

B. (x + y) (a + b) = 2ab

C. (lx + my) (a + b) = (l + m) ab

D. all of these

Answer: D

Watch Video Solution

19. Find the equation of the bisector of the obtuse angle between the lines $3x - 4y + 7 = 0$ and $12x + 5y - 2 = 0$.

A. 99x - 27y - 81 = 0

B. 11x - 3y + 9 = 0

C. 21x + 77y - 101 = 0

D. 21x + 77y + 101 = 0

Answer: B

Watch Video Solution

20. If the equation of the locus of a point equidistant from the points (a_1, b_1) and (a_2, b_2) is $(a_1 - a_2)x + (b_1 - b_2)y + c = 0$, then the value of c is $aa2 - a22 + b12 - b22$ $\sqrt{a12 + b12 - a22 - b22}$ $\frac{1}{2}(a12 + a22 + b12 + b22)$ $\frac{1}{2}(a22 + b22 - a12 - b12)$

A. $a_1^2 - a_2^2 + b_1^2 - b_2^2$

B. $\sqrt{a_1^2 + b_1^2 - a_2^2 - b_2^2}$

C. $\frac{1}{2}(a_1^2 + a_2^2 + b_1^2 + b_2^2)$

D. $\frac{1}{2}(a_2^2 + b_2^2 - a_1^2 - b_1^2)$

Answer: D

Watch Video Solution

21. The equations of the perpendicular bisectors of the sides $ABandAC$ of triangle ABC are $x - y + 5 = 0$ and $x + 2y = 0$, respectively. If the point A is $(1, \ -2)$, then find the equation of the line BC.

A. 23x + 14y - 40 = 0

B. 23x + 14y + 40 = 0

C. 14x + 23 y -40 = 0

D. 14 x + 23y + 40 = 0

Answer: C

Watch Video Solution

22. If each of the points $(x-1, 4), (-2, y_1)$ lies on the line joining the points $(2, -1) and (5, -3)$, then the point $P(x_1, y_1)$ lies on the line. $6(x+y)-25=0$ $2x+6y+1=0$ $2x+3y-6=0$ (d) $6(x+y)+25=0$

A. 6 (x +y) - 25 = 0

B. 2x + 6y + 1 = 0

C. 2 x + 3y - 6 = 0

D. 6(x + y) + 25 = 0

Answer: B

Watch Video Solution

23. Equation of the line passing through the point $\left(a\cos^3\theta, a\sin^3\theta\right)$ and perpendicular to the line $x\sec\theta + y\cos ec\theta = a$ is $x\cos\theta - y\sin\theta = a\sin 2\theta$.

A. $x\cos\theta + y\sin\theta = 2a\cos 2\theta$

B. $x\sin\theta - y\cos\theta = 2a\sin 2\theta$

C. $x\sin\theta + y\cos\theta = 2a\cos\theta$

D. none of these

Answer: D

Watch Video Solution

24. The ends of the base of an isosceles triangle are at $(2a, 0)$ and $(0, a)$. The equation of one side is $x = 2a$. The equation of the other side, is

A. x + 2y - a = 0

B. x + 2y = 2a

C. 3x + 4y - 4a = 0

D. 3x - 4y + 4a = 0

Answer: D

Watch Video Solution

25. The straight lines $x + y - 4 = 0, 3x + y - 4 = 0$ and $x + 3y - 4 = 0$ form a triangle, which is

A. right angled

B. equilateral

C. isosceles

D. none of these

Answer: C

Watch Video Solution

26. If the lines $ax + by + c = 0, bx + cy + a = 0$ and $cx + ay + b = 0$ be concurrent, then:

A. a + b = c

B. b + c = a

C. c + a = b

D. a + b + c = 0

Answer: D

Watch Video Solution

27. The equation of one side of a rectangle is $3x - 4y - 10 = 0$ and the coordinates of two of its vertices are $(-2, 1)$ and $(2, 4)$. Then, the area of the rectangle is

A. 20

B. 40

C. 10

D. 30

Answer: A

Watch Video Solution

28. Given four lines whose equations are $x + 2y - 3 = 0, 2x + 3y - 4 = 0, 3x + 4y - 7 = 0 \text{ and } 4x + 5y - 6 = 0$, then the lines are

A. concurrent

B. sides of a square

C. sides of a rhombus

D. none of these

Answer: D

Watch Video Solution

29. All points lying inside the triangle formed by the points (1. 3). (5, 0) and (-1, 2) satisfy (A) $3x + 2y \geq 0$ (B) $2x + y - 13 \geq 0$ (C) $2x - 3y - 12 \leq 0$ (D) $-2x + y \geq 0$

A. $3x + 2y \geq 0$

B. $2x + y - 13 \geq 0$

C. $2x - 3y + 12 \leq 0$

D. $-2x + y \geq 0$

Answer: A

Watch Video Solution

30. Find the distance of the point $(3, 5)$ from the line $2x + 3y = 14$ measured parallel to the line $x - 2y = 1$.

A. $7/\sqrt{5}$

B. $7/\sqrt{13}$

C. $\sqrt{5}$

D. $\sqrt{13}$

Answer: C

Watch Video Solution

31. Let the base of a triangle lie along the line $x = a$ and be of length a.

The area of this triangle is $a2$, if the vertex lies on the line

A. x = -a, x = 2a

B. x = 0 , x = a

C. x = a/2 , x = -a

D. none of these

Answer: B

Watch Video Solution

32. The equation of straight line passing through point (1,2) and having intercept of length 3 between straight line 3x+4y=12 and 3x+4y=24 is

A. 7x + 24y - 55 = 0

B. 24x + 7y - 38 = 0

C. 24x - 7y - 10 = 0

D. 7x - 24y + 41 = 0

Answer: D

Watch Video Solution

33. The point $(4, 1)$ undergoes the following two successive transformations

(i) Reflection about the line $y = x$

(ii) Translation through a distance 2 units along the positive X-axis.

Then the final coordinate of the point are

A. $(1/\sqrt{2}, 7/\sqrt{2})$

B. $(-2, 7\sqrt{2})$

C. $(-1/\sqrt{2}, 7/\sqrt{2})$

D. $(\sqrt{2}, 7\sqrt{2})$

Answer: C

Watch Video Solution

34. A line passes through the point $(2, 2)$ and is perpendicular to the line $3x + y = 3$, then its y-intercept is

A. $\frac{1}{3}$

B. $\frac{2}{3}$

C. 1

D. $\frac{4}{3}$

Answer: D

Watch Video Solution

35. The co-ordinates of a point on the line $y = x$ where perpendicular distance from the line $3x + 4y = 12$ is 4 units, are :

A. $\left(-\frac{8}{7}, -\frac{8}{7}\right), \left(-\frac{32}{7}, -\frac{32}{7}\right)$

B. $\left(\frac{8}{7}, \frac{8}{7}\right), \left(\frac{32}{7}, \frac{32}{7}\right)$

C. $\left(-\frac{8}{7}, -\frac{8}{7}\right), \left(\frac{32}{7}, \frac{32}{7}\right)$

D. none of these

Answer: C

Watch Video Solution

36. The point P(1,1) is translated parallal to the line 2x=y in the first quadrant through a unit distance.The coordinates of the new position of P are:

A. $\left(1 \pm \frac{2}{\sqrt{5}}, 1 \pm \frac{1}{\sqrt{5}}\right)$

B. $\left(1 \pm \frac{1}{\sqrt{5}}, 1 \pm \frac{2}{\sqrt{5}}\right)$

C. $\left(\frac{1}{\sqrt{5}}, \frac{2}{\sqrt{5}}\right)$

D. $\left(\frac{2}{\sqrt{5}}, \frac{1}{\sqrt{5}}\right)$

Answer: B

Watch Video Solution

37. If a line joining two points A(2,0) and B(3,1) is rotated about A in anti-clockwise direction 15°, then the equation of the line in the new position is

A. $\sqrt{3}x - y = 2\sqrt{3}$

B. $\sqrt{3}x + y = 2\sqrt{3}$

C. $x + \sqrt{3}y = 2\sqrt{3}$

D. none of these

Answer: A

Watch Video Solution

38. The limiting position of the point of intersection of the lines $3x + 4y = 1$ and $(1 + c)x + 3c^2y = 2$ as c tends to 1, is

A. (-5,4)

B. (5 , -4)

C. (4 , -5)

D. none of these

Answer: A

Watch Video Solution

39. Given three straight lines $2x + 11y - 5 = 0, 24x + 7y - 20 = 0,$ and $4x - 3y - 2 = 0$. Then, they form a triangle one line bisects the angle between the other two two of them are parallel

A. $2p_1 = p_2$

B. $p_1 = p_2$

C. $p_1 = 2p_2$

D. none of these

Answer: B

Watch Video Solution

40. P(2,1) , Q (4,-1) , R (3,2) are the vertices of a triangle and if through P and R lines parallel to opposite sides are drawn to intersect in S , then the area of PQRS , is

A. 6

B. 4

C. 8

D. 12

Answer: B

Watch Video Solution

41. If a line passes through the point (2,2) and encloses a triangle of area A square units with the coordinate axes , then the intercepts made by the line on the coordinate axes are the roots of the equations

A. $x^2 \pm Ax \pm 2A = 0$

B. $x^2 \pm Ax \pm 2A = 0$

C. $x^2 \pm 2Ax \pm A = 0$

D. $x^2 \pm 2Ax \pm A = 0$

Answer: A

Watch Video Solution

42. Points on the line $x + y = 4$ which are equidistant from the lines $|x| = |y|$, are

A. (4,0) , (0,4)

B. (-4,0), (0, -4)

C. (4,0) , (-4, 0)

D. none of these

Answer: A

Watch Video Solution

43. If AB=4 and the ends A, B move on the coordinate axes, the locus of the mid-point of AB

A. a straight line

B. a pair of straight lines

C. a circle

D. none of these

Answer: C

Watch Video Solution

44. A straight line L is perpendicular to the line $5x - y = 1$. The area of the triangle formed by line L, and the coordinate axes is 5. Find the equation of line L.

A. $x + 5y + 5 = 0$

B. $x + 5y \pm \sqrt{2} = 0$

C. $x + 5y \pm \sqrt{5} = 0$

D. $x + 5y \pm 5\sqrt{2} = 0$

Answer: D

Watch Video Solution

45. Let O be the origin. If $A(1, 0) and B(0, 1) and P(x, y)$ are points such that $xy > 0 and x + y < 1,$ then P lies either inside the triangle OAB or in the third quadrant. P cannot lie inside the triangle OAB P lies inside the triangle OAB P lies in the first quadrant only

A. P lies either in side ΔOAB or in third quadrant

B. P cannot be inside ΔOAB

C. P lies inside the ΔOAB

D. none of these

Answer: A

Watch Video Solution

46. Two equal sides of an isosceles triangle are given by $7x - y + 3 = 0$ and $x + y = 3$, and its third side passes through the point $(1, -10)$. Find the equation of the third side.

A. x - 3y - 7 = 0 or , 3x + y - 31 = 0

B. x - 3y - 31 = 0 or , 3x + y - 7 = 0

C. x - 3y - 31 = 0 or , 3x + y + 7 = 0

D. none of these

Answer: C

Watch Video Solution

47. The straight line passing through $P(x_1, y_1)$ and making an angle α with x-axis intersects $Ax + By + C = 0$ in Q then PQ=

A. $\left|\frac{Ax_1 + By_1 + C}{\sqrt{A^2 + B^2}}\right|$

B. $-\frac{Ax_1 + By_1 + C}{A\cos\alpha + B\sin\alpha}$

C. $\frac{Ax_1 + By_1 + C}{A\cos\alpha + B\sin\alpha}$

D. $-\frac{Ax_1 + By_1 + C}{A\sin\alpha + B\cos\alpha}$

Answer: B

Watch Video Solution

48. Find the value of λ , if the line $3x - 4y - 13 = 0, 8x - 11y - 33 = 0 and 2x - 3y + \lambda = 0$ are concurrent.

A. 20

B. -7

C. 7

D. -20

Answer: B

Watch Video Solution

49. The equation of lines on which the perpendiculars from the origin make 30^0 angle with the x-axis and which form a triangle of area $\frac{50}{\sqrt{3}}$ with the axes are $\sqrt{3}x + y - 10 = 0$ $\sqrt{3}x + y + 10 = 0$ $x + \sqrt{3}y - 10 = 0$ (d) $x - \sqrt{3}y - 10 = 0$

A. $x + \sqrt{3}y \pm 10 = 0$

B. $\sqrt{3}x + y \pm 10 = 0$

C. $x \pm \sqrt{3}y - 10 = 0$

D. none of these

Answer: B

Watch Video Solution

50. The area (in square units) of the triangle formed by y-axis , the straight line L passing through (1,1) and (2,0) and the straight line perpendicular to the line L and passing through (1/2, 0) , is

A. $\frac{25}{8}$

B. $\frac{25}{4}$

C. $\frac{25}{16}$

D. $\frac{25}{2}$

Answer: C

Watch Video Solution

51. The points on $x + y = 4$ that lie at a unit distance from the line $4x + 3y - 10 =$ are

A. (3,1) and (-7,11)

B. (-3,7) and (2,2)

C. (-3,7) and (-7,11)

D. none of these

Answer: A

Watch Video Solution

52. The equation of the straight line through the point of intersection of lines $x - 3y + 1 = 0$ and $2x + 5y - 9 = 0$ and whose distance from the origin is $\sqrt{5}$ is

A. 2x - y = 5

B. x + 2y = 5

C. 2x + y = 5

D. x + 2y = 1

Answer: C

Watch Video Solution

53. The number of lines that are parallel to $2x + 6y - 7 = 0$ and have an intercept 10 between the coordinate axes is

A. 1

B. 2

C. 4

D. infinitely many

Answer: B

Watch Video Solution

54. In what ratio, the line joining $+(-1, 1) and (5, 7)$ is divided by the line $x + y = 4$?

A. 2

B. $1/2$

C. 3

D. none of these

Answer: B

Watch Video Solution

55. The image of the point (1, 3) in the line $x + y - 6 = 0$ is

A. (3,5)

B. (5,3)

C. (1,-3)

D. (-1,3)

Answer: A

Watch Video Solution

56. A triangle ABC, right angled at A, has points A and B as (2, 3) and (0,-1), respectively. If C is BC=5, then the point C is

A. (-4,2)

B. (4,2)

C. (3,-3)

D. (0,-4)

Answer: B

Watch Video Solution

57. The equation of the line passing though the intersection of $x - \sqrt{3}y + \sqrt{3} - 1 = 0$ and $x + y - 2 = 0$ and making an angle of 15° with the first line is

A. x - y = 0

B. x - y + 1 = 0

C. y = 1

D. $\sqrt{3}x - y + 1 - \sqrt{3} = 0$

Answer: A

Watch Video Solution

58. In a rhombus ABCD the diagonals AC and BD intersect at the point (3,4) . If the point A is (1,2) the diagonal BD has the equation

A. x - y - 1 = 0

B. x + y - 1 = 0

C. x - y + 1 = 0

D. x + y - 7 =0

Answer: D

Watch Video Solution

59. The distance between the pair of parallel line, $x^2 + 2xy + y^2 - 8ax - 8ay - 9a^2 = 0$ is

A. $2\sqrt{5}a$

B. $10\sqrt{a}$

C. $10a$

D. $5\sqrt{2}a$

Answer: D

Watch Video Solution

60. The ratio in which the line 3x - 2y + 5 = 0 divides the join of (6,-7) and (-2 , 3) is

A. $1:1$

B. $7:37$

C. $37:7$

D. none of these

Answer: C

Watch Video Solution

61. Find the coordinates of one vertex of an equilateral triangle with centroid at the origin and the opposite side $x + y - 2 = 0$.

A. (-1,-1)

B. (2,2)

C. (-2,-2)

D. none of these

Answer: C

Watch Video Solution

62. The distance of the line x + y - 8 = 0 from (4,1) measured along the direction whose slope is -2 , is

A. $3\sqrt{5}$

B. $6\sqrt{5}$

C. $2\sqrt{5}$

D. none of these

Answer: A

Watch Video Solution

63. The area enclosed within the curve $|x| + |y| = 1$ is

A. 1

B. 2

C. 3

D. 4

Answer: B

Watch Video Solution

64. The orthocenter of the triangle formed by lines $x + y = 1, 2x + 3y = 6$ and $4x - y + 4 = 0$ lines in quadrant number

A. I quadrant

B. II quadrant

C. III quadrant

D. IV quadrant

Answer: A

Watch Video Solution

65. If each of the points $(x - 1, 4), (-2, y_1)$ lies on the line joining the points $(2, -1) and (5, -3)$, then the point $P(x_1, y_1)$ lies on the line.

$6(x + y) - 25 = 0$ $2x + 6y + 1 = 0$ $2x + 3y - 6 = 0$ (d) $6(x + y) + 25 = 0$

A. x = 3y

B. x = - 3y

C. y = 2x + 1

D. 2x + 6y + 1 = 0

Answer: D

Watch Video Solution

66. The area bounded by the straight lines $y = 1$ and $\pm 2x + y = 2,$ in square units, is

A. $1/2$

B. 1

C. $3/2$

D. 2

Answer: A

Watch Video Solution

67. The locus of a point P which divides the line joining $(1, 0)$ and $(2\cos\theta, 2\sin\theta)$ intermally in the ratio $1:2$ for all θ. is

A. straight line

B. circle

C. pair of straight lines

D. parabola

Answer: B

Watch Video Solution

68. The area of triangle ABC is $20cm^2$. The coordinates of vertex A are $-5, 0)$ and those of B are $(3, 0)$. The vertex C lies on the line $x - y = 2$. The coordinates of C are $(5, 3)$ (b) $(-3, -5)$ $(-5, -7)$ (d) $(7, 5)$

A. (-7,-5) or (3,5)

B. (-3,-5) or (-5,7)

C. (7,5) or (3,5)

D. (-3,-5) , (7 , 5)

Answer: D

Watch Video Solution

69. The area of the parallelogram formed by the lines $x\cos\alpha + y\sin\alpha = p, x\cos\alpha + y\sin\alpha = q, x\cos\beta + y\sin\beta = r$ and $x\cos\beta + y\sin\beta = s$ for given values of p, q, r and s is least, if $(\alpha - \beta) =$ (A) $\pm\frac{\pi}{2}$ (B) $\frac{\pi}{4}$ (C) $\frac{\pi}{6}$ (D) $\frac{\pi}{3}$

A. $\pm\frac{\pi}{2}$

B. $\frac{\pi}{4}$

C. $\frac{\pi}{6}$

D. $\frac{\pi}{3}$

Answer: B

Watch Video Solution

70. The ratio in which the line 3x+4y+2=0 divides the distance between 3x+4y+5=0 and 3x+4y-5=0 is?

A. $7:3$

B. $3:7$

C. $2:3$

D. none of these

Answer: B

Watch Video Solution

71. If the extremities of the base of an isosceles triangle are the points $(2a, 0)$ and (0, a), and the equation of one of the side is $x = 2a,$ then

the area of the triangle is $5a^2 sq\dot{u}nits$ (b) $\frac{5a^2}{2} sq\dot{u}nits$ $\frac{25a^2}{2} sq\dot{u}nits$ (d) none of these

A. $5a^2$

B. $\frac{5}{2}a^2$

C. $\frac{25a^2}{2}$

D. none of these

Answer: B

Watch Video Solution

72. The vertices of a $\triangle OBC$ are $O(0, 0), B(-3, -1), C(-1, -3)$. Find the equation of the line parallel to BC and intersecting the sides OB and OC and whose perpendicular distance from the origin is $\frac{1}{2}$.

A. $x + y + \frac{1}{2} = 0$

B. $x + y - \frac{1}{2} = 0$

C. $x + y - \frac{1}{\sqrt{2}} = 0$

D. $x + y + \frac{1}{\sqrt{2}} = 0$

Answer: D

Watch Video Solution

73. The area (in square units) of the quadrilateral formed by two pairs of lines $l^2x^2 - m^2y^2 - n(lx + my) = 0$ and $l^2x^2 - m^2y^2 + n(lx - my) = 0$, is

A. $\frac{n^2}{2|lm|}$

B. $\frac{n^2}{|lm|}$

C. $\frac{n}{2|lm|}$

D. $\frac{n^2}{4|lm|}$

Answer: A

Watch Video Solution

74. The equation of the bisector of that angle between the lines $x+2y-11=0, 3x-6y-5=0$ which contains the point $(1, -3)$ is $(3x=19$ (b) $3y=7$ $3x=19and3y=7$ (d) None of these

A. 3x=19

B. $3y=7$

C. $3x=19$ and $3y=7$

D. none of these

Answer: A

Watch Video Solution

75. The line $3x+2y=24$ meets the y-axis at A and the x-axis at B. The perpendicular bisector of AB meets the line through $(0, -1)$ parallel to the x-axis at C. If the area of triangle ABC is A , then the value of $\frac{A}{13}$ is_____

A. 182 sq. units

B. 91 sq. units

C. 48 sq. units

D. none of these

Answer: B

Watch Video Solution

76. A ray of light coming fromthe point (1, 2) is reflected at a point A on the x-axis and then passes through the point (5,3). The coordinates of the point A is :

A. (13/5,0)

B. (5/13,0)

C. (-7,0)

D. none of these

Answer: A

Watch Video Solution

77. If PM is the perpendicular from P(2,3) on the line $x + y = 3$, then the coordinate of M are

A. (2,1)

B. (-1,4)

C. (1,2)

D. (4,-1)

Answer: C

Watch Video Solution

78. The incentre of the triangle formed by the line $3x + 4y - 12 = 0$ with the coordinate axis is

A. (1/2,1/2)

B. (1,1)

C. (1,1/2)

D. (1/2,1)

Answer: B

Watch Video Solution

79. If one vertex of an equilateral triangle is at $(2. -1)$ 1base is $x + y - 2 = 0$, then the length of each side, is

A. $\sqrt{3/2}$

B. $\sqrt{2/3}$

C. $2/3$

D. $3/2$

Answer: B

Watch Video Solution

80. The area of the parallelogram formed by the lines $3x - 4y + 1 = 0, 3x - 4y + 3 = 0, 4x - 3y - 1 = 0$ and $4x - 3y - 2 = 0,$ is (A) $\frac{1}{7} squnits$ (B) $\frac{2}{7} squnits$ (C) $\frac{3}{7} squnits$ (D) $\frac{4}{7} squnits$

A. $\frac{1}{6}$

B. $\frac{2}{7}$

C. $\frac{3}{8}$

D. none of these

Answer: B

Watch Video Solution

81. Points A (1, 3) and C (5, 1) are opposite vertices of a rectangle ABCD. If the slope of BD is 2, then its equation is

A. $2x - y = 4$

B. $2x + y = 4$

C. $2x + y - 7 = 0$

D. $2x + y + 7 = 0$

Answer: A

Watch Video Solution

82. The line $x + 2y = 4$ is-translated parallel to itself by 3 units in the sense of increasing x and is then rotated by 30° in the clockwise direction about the point where the shifted line cuts the x-axis.Find the equation of the line in the new position

A. $y = \tan(\theta - 30^\circ)\left(x - 4 - 3\sqrt{5}\right)$

B. $y = \tan(30^\circ - \theta)\left(x - 4 - 3\sqrt{5}\right)$

C. $y = \tan(\theta + 30^\circ)\left(x + 4 + 3\sqrt{5}\right)$

D. $y = \tan(\theta - 30^\circ)\left(x + 4 + 3\sqrt{5}\right)$

Answer: A

Watch Video Solution

83. The line PQ whose equation is $x - y = 2$ cuts the x-axis at $P, andQ$ is (4,2). The line PQ is rotated about P through 45^0 in the anticlockwise direction. The equation of the line PQ in the new position is $y = -\sqrt{2}$ (b) $y = 2\ x = 2$ (d) $x = -2$

A. $y = -\sqrt{2}$

B. $y = 2$

C. x=2

D. $x = -2$

Answer: C

Watch Video Solution

84. . The points (1,3), (5, 1) are the opposite vertices of a rectangle. The other two vertices lie on the line $y = 2x + c$. Find c and remaining two vertices.

A. 4

B. -4

C. 2

D. none of these

Answer: B

Watch Video Solution

85. . The points (1,3), (5, 1) are the opposite vertices of a rectangle. The other two vertices lie on the line $y = 2x + c$. Find c and remaining two vertices.

A. (2,0),(4,4)

B. (2,4),(4,0)

C. (-2,0),(4,-4)

D. (2,0),(-4,4)

Answer: A

Watch Video Solution

86. The vertices of a diagonal of a square are $(-2, 4)$ and $(-2, -2)$ Find the other vertices

A. (1,-1),(5,1)

B. (1,1),(5,-1)

C. (1,1),(-5,1)

D. none of these

Answer: C

Watch Video Solution

87. The equations of two sides of a square whose area is 25 sq.units are $3-4y=0$ and $4x+3y=0$. The equation of the other two sides of the square are

A. $3x-4y\pm 25=0, 4x+3y\pm 25=0$

B. $3x-4y\pm 05=0, 4x+3y\pm 5=0$

C. $3x-4y\pm 05=0, 4x+3y\pm \ =0$

D. none of these

Answer: A

Watch Video Solution

88. The centroid of the triangle formed by the pair of straight lines $12x^2-20xy+7y^2=0$ and the line $2x-3y+4=0$is

A. $\left(-\frac{7}{3},\frac{7}{3}\right)$

B. $\left(-\frac{8}{3}, \frac{8}{3}\right)$

C. $\left(\frac{8}{3}, \frac{8}{3}\right)$

D. $\left(\frac{4}{3}, \frac{4}{3}\right)$

Answer: C

Watch Video Solution

89. If the lines $ax + 2y + 1 = 0, bx + 3y + 1 = 0 and cx + 4y + 1 = 0$ are concurrent, then a, b, c are in a. A.P. b. G.P. c. H.P. d. none of these

A. AP

B. GP

C. HP

D. none of these

Answer: A

Watch Video Solution

90. Two vertices of a triangle are $(5, -1)$ and $(-2, 3)$ If the orthocentre of the triangle is the origin, find the coordinates of the third point.

A. (4,7)

B. $(-4, -7)$

C. $(-4, 7)$

D. none of these

Answer: B

Watch Video Solution

91. If the foot of the perpendicular from the origin to a straight line is at $(3, -4)$, then find the equation of the line.

A. $3x - 4y = 25$

B. $3x - 4y + 25 = 0$

C. $4x + 3y - 25 = 0$

D. $4x - 3y + 25 = 0$

Answer: A

Watch Video Solution

92. A rectangle has two opposite vertices at the points (1,2) and (5,5). If the other vertices lie on the line x=3, then their coordinates are

A. (3,1), (3,3)

B. (3,1), (3,6)

C. (3,1),(3,4)

D. none of these

Answer: B

Watch Video Solution

93. The orthocentre of the triangle formed by the lines $xy = 0$ and $x + y = 1$ is

A. (1/2,1/2)

B. (1/3,1/3)

C. (0,0)

D. (1/4,1/4)

Answer: C

Watch Video Solution

94. A line passes through the point $(2, 2)$ and is perpendicular to the line $3x + y = 3,$ then its y-intercept is

A. $1/3$

B. $2/3$

C. 1

D. $4/3$

Answer: D

Watch Video Solution

95. A line passes through (2,2) and is perpendicular to the line $3x + y = 3$, the y-intercept is?

A. $1/3$

B. $2/3$

C. 1

D. $4/3$

Answer: D

Watch Video Solution

96. Given three straight lines $2x + 11y - 5 = 0, 24x + 7y - 20 = 0,$ and $4x - 3y - 2 = 0$. Then, they form a triangle one line bisects the angle between the other two two of them are parallel

A. form a triangle

B. are only concurrent

C. are concurrent with one line bisecting the angle between the other two

D. none of these

Answer: C

Watch Video Solution

97. A line passes through the point of intersection of the line $3x + y + 1 = 0$ and $2x - y + 3 = 0$ and makes equal intercepts with axes. Then, equation of the line is

A. $5x + 5y - 3 = 0$

B. $x + 5y - 3 = 0$

C. $5x - y - 3 = 0$

D. $5x + 5y + 3 = 0$

Answer: A

Watch Video Solution

98. A straight line through the point $(2, 2)$ intersects the lines $\sqrt{3}x + y = 0$ and $\sqrt{3}x - y = 0$ at the point A and B, respectively. Then find the equation of the line AB so that triangle OAB is equilateral.

A. $x - 2 = 0$

B. $y - 2 = 0$

C. $x + y - 4 = 0$

D. none of these

Answer: B

Watch Video Solution

99. Find the image of the point $(3, 8)$with respect to the line $x + 3y = 7$ assuming the line to be a plane mirror.

A. (1,4)

B. (4,1)

C. (-1,-4)

D. (-4,-1)

Answer: C

Watch Video Solution

100. The equation $(b - c)x + (c - a)y + (a - b) = 0$ and $(b^3 - c^3)x + (c^3 - a^3)y + a^3 - b^3 = 0$ will represent the same line if

A. a+b=-c

B. c+a=-b

C. b+c=-a

D. a+b+c=0

Answer: D

Watch Video Solution

101. The range of values of θ in the interval $(0, \pi)$ such that the points (3,5) and $(\sin\theta, \cos\theta)$ lie on the same side of the line $x + y - 1 = 0$, is

A. $(0, \pi/2)$

B. $(0, \pi/4)$

C. $(\pi/4, \pi/2)$

D. none of these

Answer: A

Watch Video Solution

102. If $P(\sin\theta, 1/\sqrt{2})$ and $Q(1/\sqrt{2}, \cos\theta)$, $-\pi \leq \theta \leq \pi$ are two points on the same side of the line x-y=0, then θ belongs to the interval

A. $(-\pi/4, \pi/4) \cup (\pi/4, 3\pi/4)$

B. $(-\pi/4, \pi/4)$

C. $(\pi/4, \pi/4)$

D. none of these

Answer: A

Watch Video Solution

103. If the point $(1, \alpha)$ always remains in the interior of the triangle formed by the lines $y = x, y = 0$ and $x + y = 4$, then α lies in the interval

A. $(0, 1)$

B. $[0, 1]$

C. $[0, 4]$

D. none of these

Answer: B

Watch Video Solution

104. Let ABC be an isosceles triangle with $AB = BC$. If base BC is parallel to x-axis and m_1 and m_2 are the slopes of medians drawn through the angular points B and C, then

A. $m_1, m_2 = 2$

B. $m_1 + m_2 = 0$

C. $m_1 m_2 = 2$

D. $m_1 + 2m_2 = 0$

Answer: B

Watch Video Solution

105. If a, c, b are in G.P then the line $ax + by + c = 0$

A. has a fixed direction

B. always passes through a fixed point

C. forms a triangle with the axes whose area is constant

D. always cuts intercepts on the axes such that their sum is zero

Answer: C

Watch Video Solution

106. The equations of the sided of a triangle are $x + y - 5 = 0, x - y + 1 = 0,$ and $x + y - \sqrt{2} = 0$ is

$\left(-\infty, -\frac{4}{3}\right) \cup \left(\frac{4}{3}, +\infty\right)$ $\left(-\frac{4}{3}, \frac{4}{3}\right)$ (c) $\left(-\frac{3}{4}, \frac{4}{3}\right)$ none of these

A. $(-\infty, -4/3) \cup (4/3, \infty)$

B. $(-4/3, 4/3)$

C. $(-3/4, 3/4)$

D. none of these

Answer: A

Watch Video Solution

107. The straight line $4x + 3y = 12$ intersects te x-axis and y-axis at A and B respectively . Then the distance BI where I is the centre of the in-circle of ΔOAB, where B is the origin , is equal to

A. $\sqrt{10}$

B. $2\sqrt{5}$

C. 3

D. 2

Answer: A

Watch Video Solution

108. The four sides of a quadrilateral are given by the equation $xy(x-2)(y-3)=0$ The equation of the line parallel to $x-4y=0$ that divides the quadrilateral in two equal areas is

A. $x-4y+5=0$

B. $x-4y-5=0$

C. $4y=x+1$

D. 4y+1=x

Answer: A

Watch Video Solution

109. · The co-ordinates of foot of the perpendicular from the point $(2, 4)$ on the line $x + y = 1$ are:

A. (1/2,3/2)

B. (-1/2,3/2)

C. (4/3,1/2)

D. (3/4,-1/2)

Answer: B

Watch Video Solution

110. Three vertices of a quadrilateral in order are $(6, 1)(7, 2)$ and $(-1, 0)$. If the area of the quadrilateral is 4 sq. unit. Then the locus of the fourth vertex has the equation.

A. x-7 y=1

B. x-7 y+15=0

C. x=7y+15=0

D. $(x-7y)^2+14(x-7y)-15=0$

Answer: C

Watch Video Solution

111. Find the range of $(\alpha, 2+\alpha)$ and $\left(\frac{3\alpha}{2}, a^2\right)$ lie on the opposite sides of the line $2x+3y=6$.

A. (-2,1)

B. $(-\infty, -2) \cup (0, 1)$

C. $(-2, 0) \cup (1, \infty)$

D. $(-1, 0) \cup (2, \infty)$

Answer: B

Watch Video Solution

112. A point moves such that the area of the triangle formed by it with the points (1, 5) and $(3, -7) sq units$. Then, find the locus of the point.

A. $6x + y - 32 = 0$

B. $6x - y + 32 = 0$

C. $x + 6y - 32 = 0$

D. $6x - y - 32 = 0$

Answer: A

Watch Video Solution

113. The orthocentre of the triangle whose vertices are (5,-2),(-1,2) and (1,4) is

A. (1/5,14/5)

B. (14/5,1/5)

C. (1/5,1/5)

D. (14/5,14/5)

Answer: A

Watch Video Solution

114. If the pair of straight lines $xy - x - y + 1 = 0$ & the line $ax + 2y - 3 = 0$ are concurrent then $a =$

A. -1

B. 0

C. 3

D. 1

Answer: D

Watch Video Solution

115. If (-2,6) is the image of the point (4,2) with respect to line L=0, then L is:

A. $3x - 2y + 5$

B. $3x - 2y + 10$

C. $2x + 3y - 5$

D. $6x - 4y - 7$

Answer: A

Watch Video Solution

116. If the points $(1, 2)$ and $(3, 4)$ were to be on the opposite side of the $3x - 5y + \alpha = 0$, then:

A. $7 < a < 11$

B. a=7

C. a=1

D. $a < 7 \quad \text{or} \quad a > 11$

Answer: D

Watch Video Solution

117. The coordinates of the image of the origin O with respect to the line $x + y + 1 = 0$ are

A. (-1/2,-1/2)

B. (-2,-2)

C. (1,1)

D. (-1,-1)

Answer: D

Watch Video Solution

118. A straight line of length 9 units slides with ends A, B always on x and y axes respectiv Locus of centroid of AOAB is

A. $x^2 + y^2 = 3$

B. $x^2 + y^2 = 9$

C. $x^2 + y^2 = 1$

D. $x^2 + y^2 = 81$

Answer: B

Watch Video Solution

119. The area of the triangle formed by the axes & the line $(\cosh\alpha - \sinh\alpha)x + (\cosh\alpha + \sinh\alpha)y = 2$ in square units is

A. 4

B. 3

C. 2

D. 1

Answer: C

Watch Video Solution

120. A line passes through (1,0). The slope of the line, for which its intercept between $y = x - 2$ and $y = -x + 2$ subtends a right angle at the origin is

A. $\pm \frac{2}{3}$

B. $\pm \frac{3}{2}$

C. ± 1

D. none of these

Answer: D

Watch Video Solution

121. What is the y intercept of the line that is parallel to $y = 3x$ and which bisects the area of rectangle with corners at (0,0),(4,0),(4,2) and (0,2) ?

A. 0,-7

B. 0,-6

C. 0,-5

D. 0,-4

Answer: C

Watch Video Solution

122. Given $A \equiv (1, 1)$ and AB is any line through it cutting the x-axis at B. If AC is perpendicular to AB and meets the y-axis in C , then the equation of the locus of midpoint P of BC is $x + y = 1$ (b) $x + y = 2$ $x + y = 2xy$ (d) $2x + 2y = 1$

A. $x + y = 1$

B. $x + y = 2$

C. $x + y = 2xy$

D. $2x + 2y = 1$

Answer: C

Watch Video Solution

123. Consider two intersecting (non-perpendicular lines $L_1 = 0$ and $L_2 = 0$ and a point P_1. Image of P_1 and $L_1 = 0$ is P_2, image of P_2 in $L_2 = 0$ is P_3 , image of P_3 in L_1 =0 is P_4 and so on. Which of the following statements are incorrect ?

A. $\overrightarrow{P_3P_5} = \overrightarrow{P_4P_6}$

B. $\overrightarrow{P_1P_4} = \overrightarrow{P_2P_3}$

C. P_i are concylic

D. P_5 is P_{14}

Answer: D

Watch Video Solution

124. A pair of perpendicular lines passing through P(1.4) intersect x-axis at Q and R, then the locus of incentre of ΔPQR is

A. $x^2 + y^2 - 2x - 8y + 17 = 0$

B. $x^2 + y^2 + 2x - 8y + 17 = 0$

C. $x^2 - y^2 - 2x - 8y + 17 = 0$

D. $x^2 + y^2 - 2x + 8y + 17 = 0$

Answer: C

Watch Video Solution

125. A triangle is formed by the lines $x + y = 0, x - y = 0$ and $lx + my + 1 = 0$. If l and m vary subject to

the condition $l^2 + m^2 = 1$, then the locus of the circumcentre of the triangle is

A. $\left(x^2 - y^2\right)^2 = x^2 + y^2$

B. $\left(x^2 + y^2\right)^2 = x^2 - y^2$

C. $x^2 + y^2 = 4x^2y^2$

D. $\left(x^2 - y^2\right)^2 = \left(x^2 + y^2\right)^2$

Answer: A

Watch Video Solution

126. If x_1, y_1 are the roots of $x^2 + 8x - 97 = 0$, x_2, y_2 are the roots of $4x^2 + 32x - 997 = 0$ and x_3, y_3 are the roots of $9x^2 + 72x - 9997 = 0$. Then the point (x_1, y_1), (x_2, y_2) and (x_3, y_3)

A. are collinear

B. form an equilateral triangle

C. form a right angled isosceles triangle

D. are concylic

Answer: A

Watch Video Solution

127. Pis a point inside the triangle ABC. Lines are drawn through P, parallel to the sides of the triangle.The three resulting triangles with the vertex at P have areas $4, 9 \text{ and } 49 sq.$ units. The area of thetriangle ABC is -

A. $2\sqrt{3}$

B. 12

C. 24

D. 144

Answer: D

Watch Video Solution

128. If $ax^3 + by^3 + cx^2y + dxy^2 = 0$ represents three distinct straight lines, such that each line bisects the angle between other two, then which of the following is/are correct

A. $d^2 > 5bc$

B. $3b + c = 0$

C. $d^2 < 5bc$

D. $b + 3c = 0$

Answer: B

Watch Video Solution

129. The line $lx + my + n = 0$ intersects the curve $ax^2 + 2hxy + by^2 = 1$ at the point P and Q. The circle on PQ as diameter passes through the origin. Then $n^2(a + b)$ equals (A) $l^2 + m^2$ (B) $2lm$ (C) $l^2 - m^2$ (D) $4lm$

A. $n^2(a + b) = l^2 + m^2$

B. $l^2(a+b) = n^2 + m^2$

C. $m^2(a+b) = l^2 + n^2$

D. none of these

Answer: A

Watch Video Solution

130. The orthocentre of triangle with vertices $\left(2, \frac{\sqrt{3}-1}{2}\right), \left(\frac{1}{2}, -\frac{1}{2}\right), \left(2, , -\frac{1}{2}\right)$

A. $\left(\frac{3}{2}, \frac{\sqrt{3}-2}{6}\right)$

B. $\left(2, -\frac{1}{2}\right)$

C. $\left(\frac{5}{4}, \frac{\left(\sqrt{3}-2\right)}{4}\right)$

D. ((1)/(2),-(1)/(2))`

Answer: B

Watch Video Solution

Chapter Test

1. The equation to a pair of opposite sides of a parallelogram are $x^2 - 5x + 6 = 0$ and $y^2 + 5 = 0$. The equations to its diagonals are $x + 4y = 13, y = 4x - 7$ (b) $4x + y = 13, 4y = x - 7$ $4x + y = 13, y = 4x - 7$ (d) $y - 4x = 13, y + 4x - 7$

A. $x + 4y = 13$ and $y = 4x - 7$

B. $4x + y = 13$ and $4y = x - 7$

C. $4x + y = 13$ and $y = 4x - 7$

D. $y - 4x = 13$ and $y + 4x = 7$

Answer: C

Watch Video Solution

2. The distance between the parallel lnes $y = 2x + 4$ and $6x - 3y - 5$ is

(A) 1 (B) $\frac{17}{\sqrt{3}}$ (C) $7\frac{\sqrt{5}}{15}$ (D) $3\frac{\sqrt{5}}{15}$

A. $17/\sqrt{3}$

B. 1

C. $3/\sqrt{5}$

D. $17\sqrt{15}/15$

Answer: D

Watch Video Solution

3. P is a point on either of the two lines $y - \sqrt{3}|x| = 2$ at a distance 5 units from their point of intersection The coordinates of the foot of the perpendicular from P on the bisector of the angle between them are

A. $\left(0, \frac{4 + 5\sqrt{3}}{2}\right)$ or , $\left(0, \frac{4 - 5\sqrt{3}}{2}\right)$ depending on which the point P is taken.

B. $\left(0, \frac{4+5\sqrt{3}}{2}\right)$

C. $\left(0, \frac{4-5\sqrt{3}}{2}\right)$

D. $\left(\frac{5}{2}, \frac{5\sqrt{3}}{2}\right)$

Answer: B

Watch Video Solution

4. If one diagonal of a square is along the line $x = 2y$ and one of its vertex is $(3, 0)$, then its sides through the vertex are given by the equations -

A. $y - 3x + 9 = 0, 3y + x - 3 = 0$

B. $y + 3x + 9 = 0, 3y + x - 3 = 0$

C. $y - 3x + 3 = 0, 3y - x + 3 = 0$

D. $y - 3x + 3 = 0, 3y + x + 9 = 0$

Answer: A

Watch Video Solution

5. The line, which is parallel to X-axis and crosses the curve $y = \sqrt{x}$ at an angle 45°, is

A. x=1/4

B. $y = 1/4$

C. $y = 1/2$

D. $y = 1$

Answer: C

Watch Video Solution

6. Given that $P(3, 1), Q(6. 5),$ and $R(x, y)$ are three points such that the angle PRQ is a right angle and the area of RQP is 7, find the number of such points R.

A. 0

B. 1

C. 2

D. 4

Answer: C

Watch Video Solution

7. Find the equation of the straight line which passes through the point $(1-2)$ and cuts off equal intercepts from axes.

A. $x+y=1$

B. $x-y=1$

C. $x+y+1=0$

D. $x-y-2=0$

Answer: C

Watch Video Solution

8. What is the equation of the straight line which is perpendicular to $y = x$ and passes through (3, 2) ?

A. $x - y = 5$

B. $x + y = 5$

C. $x + y = 1$

D. $x - y = 1$

Answer: B

Watch Video Solution

9. Find the perpendicular distance between the lines $3x + 4y + 9 = 0$ and to $6x + 8y + 15 = 0$ is

A. $3/2$

B. $3/10$

C. 6

D. none of these

Answer: B

Watch Video Solution

10. The equation of the line passing through the point $(1, 2)$ and perpendicular to the line $x + y + 1 = 0$ is

A. $y - x + 1 = 0$

B. $y - x - 1 = 0$

C. $y - x + 2 = 0$

D. $y - x - 2 = 0$

Answer: B

Watch Video Solution

11. The straight lines $x + y = 0, 3x + y - 4 = 0$ and $x + 3y - 4 = 0$ form a triangle which is (A) isosceles (B) right angled (C) equilateral (D) scalene

A. isosceles

B. equilateral

C. right angled

D. none of these

Answer: A

Watch Video Solution

12. Triangle formed by $x^2 - 3y^2 = 0$ and $x = 4$ is

A. isosceles

B. equilateral

C. right angled

D. none of these

Answer: B

Watch Video Solution

13. The co-ordinates of the orthocentre of the triangle bounded by the lines, $4x - 7y + 10 = 0$; $x + y = 5$ and $7x + 4y = 15$ is

A. (-1,-2)

B. (1,-2)

C. (-1,2)

D. (1,2)

Answer: D

Watch Video Solution

14. the lines $(p+2q)x+(p-3q)y=p-q$ for different values of $p\&q$ passes trough the fixed point is:

A. (3/2,5/2)

B. (2/5,2/5)

C. (3/5,3/5)

D. (2/5,3/5)

Answer: D

Watch Video Solution

15. The distance between the lines $4x+3y=11$ and $8x+6y=15$ is

A. $7/2$

B. 4

C. $7/10$

D. none of these

Answer: C

Watch Video Solution

16. If the diagonals of a parallelogram ABCD are along the lines $x + 5y = 7$ and $10x - 2y = 9$, then ABCD must be a

A. rectangle

B. square

C. cyclic quadrilateral

D. rhombus

Answer: D

Watch Video Solution

17. The straight lines $x + y - 4 = 0, 3x + y - 4 = 0$ and $x + 3y - 4 = 0$ form a triangle, which is

A. isosceles

B. right angled

C. equilateral

D. none of these

Answer: A

Watch Video Solution

18. Write the coordinates of the orthocentre of the triangle formed by points (8,0), (4,6) and (0,0)

A. (4,8/3)

B. (3,4)

C. (4,3)

D. (-3,4)

Answer: A

Watch Video Solution

19. A point equidistant from the line $4x + 3y + 10 = 0$, $5x - 12y + 26 = 0$ and $7x + 24y - 50 = 0$is

A. (1,-1)

B. (1,1)

C. (0,0)

D. (0,1)

Answer: C

Watch Video Solution

20. The number of values of a for which the lines $2x + y - 1 = 0$, $ax + 3y - 3 = 0,$ and $3x + 2y - 2 = 0$ are concurrent is 0 (b) 1 (c) 2 (d) infinite

A. all a

B. a=4 only

C. $-1 \leq a \leq 3$

D. $a > 0$ only

Answer: A

Watch Video Solution

21. The diagonals of the parallelogram whose sides are $lx + my + n = 0$, $lx + my + n', = 0$, $mx + ly + n = 0$, $mx + ly + n' = 0$ include an angle

A. $\pi / 3$

B. $\pi / 2$

C. $\tan^{-1}\left(\frac{l^2 - m^2}{l^2 + m^2}\right)$

D. $\tan^{-1}\left(\frac{2lm}{l^2 + m^2}\right)$

Answer: B

Watch Video Solution

22. The equations of the sides of a triangle are $x - 3y = 0, 4x + 3y = 5, 3x + y = 0.$ The line $3x - 4y = 0$ passes through

A. the incentre

B. the centroid

C. the circumcentre

D. the orthocentre , of the triangle

Answer: D

Watch Video Solution

23. A straight line through $P(1, 2)$ is such that its intercept between the axes is bisected at P its equation :

A. $x + 2y = 5$

B. $x - y + 1 = 0$

C. $x + y - 3 = 0$

D. $2x + y - 4 = 0$

Answer: D

Watch Video Solution

24. Two points $(a, 0)$ and $(0, b)$ are joined by a straight line. Another point on this line , is (A)$(3a, \ -2b)$ (B) $\left(a^2, ab\right)$ (C) $(-3a, 2b)$ (D) (a, b)

A. $(3a, \ -2b)$

B. $\left(a^2, ab\right)$

C. $(-3a, 2b)$

D. (a,b)

Answer: A

Watch Video Solution

25. If the line $y = mx$ meets the lines $x + 2y - 1 = 0$ and $2x - y + 3 = 0$ at the same point, then m is equal to

A. 1

B. -1

C. 2

D. -2

Answer: B

Watch Video Solution

26. The equations $ax + by + c = 0$ and $dx + ey + f = 0$ represent the same straight line if and only if

A. $\frac{a}{d} = \frac{b}{c}$

B. $c = f$

C. $\frac{a}{d} = \frac{b}{e} = \frac{c}{f}$

D. $a = d, b = e, c = f$

Answer: C

Watch Video Solution

27. If the line segment joining (2,3) and (-1,2) is divided internally in the ratio 3:4 by the line $x + 2y = \lambda$, then λ=

A. $\frac{41}{7}$

B. $\frac{5}{7}$

C. $\frac{36}{7}$

D. $\frac{31}{7}$

Answer: A

Watch Video Solution

28. A point moves in the xy-plane such that the sum of its distance from two mutually perpendicular lines is always equal to 3. The area of the locus of the point is

A. 18 sq. units

B. 9/2 sq. units

C. 9 sq. units

D. none of these

Answer: A

Watch Video Solution

29. The vertices of a triangle are (0,3) ,(-3,0) and (3,0) . The coordinates of its orthocentre are

A. (0,2)

B. (0,-3)

C. (0,3)

D. (0,-2)

Answer: C

Watch Video Solution

30. The lines $x\cos\alpha + y\sin\alpha = P_1$ and $x\cos\beta + y\sin\beta = P_2$ will be perpendicular, if :

A. $\alpha \pm \beta = \frac{\pi}{2}$

B. $\alpha + \frac{\pi}{2}$

C. $|\alpha - \beta| = \frac{\pi}{2}$

D. $\alpha = \beta$

Answer: C

Watch Video Solution

31. Family of lines $x \sec^2 \theta + y \tan^2 \theta - 2 = 0$ for different real θ, is

A. not concurrent

B. concurrent at (1,1)

C. concurrent at (2,-2)

D. concurrent at (-2,2)

Answer: C

Watch Video Solution

32. If the equation $x^2 + (\lambda + \mu)xy + \lambda uy^2 + x + \mu y = 0$ represents two parallel straight lines, then prove that $\lambda = \mu$.

A. (3,-1)

B. $-3, 1$

C. (1,1)

D. none of these

Answer: A

Watch Video Solution

33. The area of a pentagon whose vertices are (4,1) (3,6) , (-5,1) , (-3,-3) and (-3,0) , is

A. 30 sq. units

B. 60 sq. units

C. 9 sq. units

D. none of these

Answer: A

Watch Video Solution

34. The foot of the perpendicular on the line $3x + y = \lambda$ drawn from the origin is C. If the line cuts the x and the y-axis at $AandB$, respectively, then $BC : CA$ is

A. $1 : 3$

B. $3 : 1$

C. $1 : 9$

D. $9 : 1$

Answer: D

Watch Video Solution