doubtnut
India's Number 1 Education App

BIOLOGY

BOOKS - TRUEMAN BOOK COMPANY BIOLOGY (HINGLISH)

RESPIRATION IN PLANTS

Multiple Choice Questions

1. Respiration is

A. anabolic and exothermic

B. anabolic and endothermic

C. catabolic and endothermic

D. catabolic exothermic

Answer: D

Watch Video Solution

Watch Video Solution

2. in the process of repiration in plants 180 gms of sugar plus 192 gms of oxygen produce

A. $132gCO_2 + 54gH_2O + 337k$ cal

B. $264gCO_2 + 108gH_2O + 686k$ cal

C. 528 g CO_2 + 216 g water+ 686 kcal

D. Large amount of CO_2 and energy

Answer: B

Watch Video Solution

3. When respiratory substrate is fat, respiration Is called

A. protoplasmic respiration

B. floating respiration

C. cellular respiration

D. dark respiration

Answer: B

Watch Video Solution

4. The efficiency of respiration is approximately

A. 0.5

B. gt50%

C. lt50%

D. 1

Answer: C

Watch Video Solution

5. Glyceraldehyde phosphate is oxidised in glycolysis. What is the fate of hydrogen atom and electron liberated. They cause

A. They reduce NAD^+

B. They oxidise NAD^+

C. They are transferred to Pyruvic acid

D. They are removed by FAD

Answer: A

Watch Video Solution

6. In the formation of Acetyl Co-A from pyruvic acid in mitochondria, pyruvic acid gets

A. oxidised

B. decarboxylated

C. both (1) and (2)

D. reduced and isomerised

Answer: C

Watch Video Solution

7. When a yeast produces wine, which is not formed ?

A. Acetaldehyde

B. Ethyl Alcohol

C. CO_2

D. Acetyl coenzymeA

Answer: D

View Text Solution

8. The net gain of glycolysis of one molecule of glucose is the formation of

A. 2NADH + H^+ + 4ATP+ 1 Pyruvic acid

B. 2NADH + H^+ + 2ATP+2 Pyruvic acid

C. SATP +2NADH + H^+ +2 Pyruvic acid

D. SATP+2NADH+H^++ 2 Pyruvic acid +CO_2

Answer: B

Watch Video Solution

9. During photosynthesis oxygen in glucose comes from

A. $C_6H_{12}O_6$

B. O_2

C. CO_2

D. both (1) and (2)

Answer: B

Watch Video Solution

10. How many oxygen n:iolecules are used in glycolysis of one molecule of glucose ?

A. $1/2$

B. 1

C. 0

D. 2

Answer: C

Watch Video Solution

11. Link between glycolysis, Krebs cycle and β-oxidation of fatty acid or carbohydrate and fat metabolism is

A. OAA

B. Cytochrome

C. Acetyl Co-A

D. Pyruvic acid

Answer: C

Watch Video Solution

12. When yeast ferments glucose, the products are:

A. $C_2H_5OH + CO_2$ + Energy

B. C_2H_5OH + Energy

C. $CO_2 + H_2O$ + Energy

D. $CH_3OH + H_2O$ + Energy

Answer: A

Watch Video Solution

13. Energy required to form glucose from pyruvate is equivalent to

A. 32 ATP

B. 16 ATP

C. 8 ATP

D. 4 ATP

Answer: C

Watch Video Solution

14. Which is formed through phosphorylation in glycolysis?

A. Fructose 1-6 Biphosphate

B. DHA-3- phosphate

C. Both are correct

D. Glyceraldehyde-3-phosphate

Answer: A

Watch Video Solution

15. Which step of glycolysis requires pyruvic kinase, Mg^{++}, K^{+} and ADP?

A. Conversion of PEP into pyruvic acid

B. Conversion of 3PGA into 2PGA

C. Cleavage of Fructose 1-6 Biphosphate

D. All of the above

Answer: A

Watch Video Solution

16. One molecule of glucose requires 2 ATP to get phosphorylated to form Fructose 1--6 Biphosphate in glycolysis. How many ATP are used in the same process if the substrate is fructose ?

A. 1

B. 2

C. 0

D. 4

Answer: B

Watch Video Solution

17. Amphibolic cycle that occurs only in aerobic condition is

A. EMP pathway

B. Glycolysis

C. Krebs' cycle

D. ETC

Answer: C

Watch Video Solution

18. During respiration, pyruvic acid is

A. broken to form a 2-carbon compound and CO_2

B. produced in Krebs' cycle

C. formed only if fat is used

D. produced only in aerobic condition

Answer: A

Watch Video Solution

19. Krebs' cycle starts with the formation of a six carbon compound by reaction between

A. OAA and puruvic acid

B. OAA and Acetyl Co- A

C. Pyruvic acid and Acetyl Co-A

D. OAA and citrate synthetase

Answer: B

Watch Video Solution

20. Aerobic glycolysis is _____ times efficient than anaerobic glycolysis

A. 2 times

B. 4 time

C. 10 times

D. 18 times

Answer: D

Watch Video Solution

21. Ratio of CO_2 produced in aerobic and anaerobic respiration is

A. $3:1$

B. $2:1$

C. $4:1$

D. $1:1$

Answer: A

Watch Video Solution

22. Each molecule of pyruvic acid entering the Kreb's cycle produces

A. 3

B. 2

C. 4

D. 6

Answer: A

Watch Video Solution

23. Number of ATP molecules which can be built on complete oxidation of pyruvic acid is

A. 38

B. 30

C. 8

D. 15

Answer: D

Watch Video Solution

24. Most of the energy in the cell is liberated by oxidaiton of carbohydrate when

A. pyruvic acid is changed into $CO_2 \& H_2O$

B. pyruvic acid is converted into Acetyl CoA

C. sugar is converted into Pyruvic acid

D. glucose is converted into Alcohol & CO_2

Answer: A

Watch Video Solution

25. How much energy is conserved as ATP per mole of O_2 reduced into H_2O ?

A. 36

B. 38

C. 6

D. 36 in eukaryotes and 38 in prokaryotes.

Answer: C

View Text Solution

26. Amount of energy available per mole of oxygen used in biological oxidation is

A. 150

B. 3600

C. 686

D. 110

Answer: D

Watch Video Solution

27. Flow of electons in ETS is

A. $Fe + + + \rightarrow Cu^{+} > Fe + +$

B. $Fe + + \rightarrow Fe + + +$

C. $Fe^{2+} \rightarrow Fe^{3+} \rightarrow Fe^{2+}$

D. 110

Answer: C

Watch Video Solution

28. Kreb's cycle was discovered by Krebs in pigeon muscles in 1940. Which step is called gateway step. Link reaction/transition reaction in respiration.

A. Glycolysis

B. Formation of acetyl Co-A

C. Citric acid formation

D. ETS Terminal oxidation

Answer: B

Watch Video Solution

29. In Kreb's cycle

A. Acetyl coenzyme A undergoes 4 oxidations and 2 decarboxylations

B. Pyruvic acid undergoes 4 oxidations and 2 decarboxylations

C. TCA undergoes 4 oxidations and 4 decarboxylations

D. OAA undergoes 4 oxidations and 2 decarboxylations

Answer: A

View Text Solution

30. Flow of electrons in ETS is $NADH + H^{+}(NADPH + H^{+}) \rightarrow FMNFeS$ protein $CoQ \rightarrow cytb \rightarrow$ .At three steps ATP is formed (oxidative phosphorylation). Where does II ATP is formed?

A. Between $NADH_2$ and FMN

B. $Cytb$ and $Cytc_1$

C. $Cyta$ and $Cyta_3$

D. $FMN \rightarrow FeS$ protein

Answer: B

View Text Solution

31. For formation of ethanol, pyruvic acid is first changed to acetaldehyde by enzyme

A. carboxylase

B. dehydrogenase

C. decarboxylase . and dehydrogenase

D. oxidase and decarboxylase

Answer: C

Watch Video Solution

32. Oxidation of one molecule of glucose yields 38 mols of ATP in the proportion of

A. all the 38 mols in mitochondrio

B. 8 outside mitochondria and 30 inside mitochondrion

C. two glycolysis and 36 inside the- Kreb , cycle

D. two outside and 36 inside the mitochondria.

Answer: B

Watch Video Solution

33. Inner mitochondrial membrane possesses enzymes

A. AT Pase, succinic dehydrogenase cytochrome oxidase .

B. Malate dehydrogenase, citrate synthetase

C. Diphosphokinase and cyclase

D. citrate synthetase

Answer: A

Watch Video Solution

34. In electron transport system (ETS) which of the following cytochromes reacts with oxygen

A. cyt b

B. $cytc_1$

C. cyt a

D. $cyta_3$

Answer: D

Watch Video Solution

35. The molecule that regularly enters through the inner membrane of mitochondrion is

A. ATP

B. pyruvic acid

C. glucose

D. citric acid

Answer: B

Watch Video Solution

36. Cyt a_3 possesses

A. Fe and Cu

B. Fe

C. Mn

D. Fe, Mn + Cl

Answer: A

Watch Video Solution

37. Which of the following connects glycolysis to Krebs cycle ?

A. Substrate level phosphorylation

B. Photophosphorylation

C. $FADH_2$ formation

D. Both occur in matrix of mitochondria

Answer: A

Watch Video Solution

38. ETS in bacteria is found

A. cell membrane

B. cell wall

C. cytoplasm

D. mitochondrion

Answer: A

Watch Video Solution

39. In cell respiration, which does not involove EMP pathway?

A. Pyruvic acid into CO_2 and H_2O

B. Glucose into lactic acid

C. Glucose into CO_2 and H_2O

D. Glucose into alcohol

Answer: A

Watch Video Solution

40. Zymosis is also called

A. fermentation

B. action of zymogens

C. pasteurization

D. synapsis of chromosomes

Answer: A

Watch Video Solution

41. Correct sequence of events in Krebs' cycle is

A. Acetyl CoA $\rightarrow$ citrate $\rightarrow$ pyruvate a-ketoglutarate $\rightarrow$ succinate $\rightarrow$ malate $\rightarrow$ fumarate $\rightarrow$ OAA

B. Acetyl CoA $\rightarrow$ citric acid $\rightarrow$ a-keto-glutaric acid $\rightarrow$ succinic acid $\rightarrow$ fumaric acid $\rightarrow$ malic acid $\rightarrow$ OAA

C. Acetyl CoA $\rightarrow$ citric acid $\rightarrow$ malic acid $\rightarrow$ α-ketoglutaric acid $\rightarrow$ succinic acid $\rightarrow$ OAA

D. Pyruvic acid $\rightarrow$ Acetyl CoA $\rightarrow$ citrate $\rightarrow$ malate $\rightarrow$ fumarate

Answer: B

Watch Video Solution

42. RQ is

A. $\frac{\text{vol of } CO_2 \text{released in respiration}}{\text{vol of } O_2 \text{consumed in respiration}}$

B. $\frac{\text{vol of } CO_2 \text{consumedinphotosynthesis}}{\text{vol of } O_2 \text{consumedin respiration}}$

C. $\frac{\text{vol of } CO_2 \text{taken in photosynthesis}}{\text{vol of } CO_2 \text{releasedin respiration}}$

D. $\frac{\text{vol of } CO_2 \text{taken in photosynthesis}}{\text{vol of } CO_2 \text{released in photosynthesis}}$

Answer: A

Watch Video Solution

43. During starvation, RO value will be

A. O

B. less than unity

C. more than unity

D. unity

Answer: B

Watch Video Solution

44. When respiratory substrate is cereal/ starchsprouting potato tuber, then RO value is

A. 0

B. unity

C. gt1

D. lt1

Answer: B

Watch Video Solution

45. In anaerobic condition, value of RQ will be

A. 1

B. 2

C. infinity

D. 0

Answer: C

Watch Video Solution

46. If a substance is rich in oxygen, then value of RO (Respiratory Quotient) will be

A. unity

B. ess than 1

C. greater than 1

D. 0

Answer: C

Watch Video Solution

47. RO value in succulents/CAM plants in night is

A. lt1

B. unity

C. gt1

D. Zero

Answer: D

Watch Video Solution

48. When production of CO_2 is more than intake of O_2, the respiratory substrate is

A. sucrose

B. organic acid

C. glucose

D. fat/protein

Answer: B

Watch Video Solution

49. Enzyme ATPase is found in ..... of oxysome.

A. Head (F_1)

B. Base (F_0)

C. Stalk

D. $F_0 - F_1$

Answer: A

Watch Video Solution

50. Which of the following observations most strongly support the view that mitochondria contain transport enzymes aggregated into compact association ?

A. Mitochondria have a highly folded inner membrane

B. Disruption of mitochondria yield membrane fragments which are able to synthesize ATP

C. A contractile protein able to utilize ATP is found in mitochondria

D. None of the above.

Answer: B

Watch Video Solution

51. The Nobel Prize for the discovery of TCA cycle and ATP biosynthesis was awarded to

A. Hans Krebs

B. Lipman

C. Krebs and Lipman jointly

D. Vishniac and Ochoa

Answer: C

Watch Video Solution

52. In anaerobic respiration, pyruvic acid in muscles forms

A. ATP

B. Lactic acid

C. Acetyl Co- A

D. NAD

Answer: B

Watch Video Solution

53. Terminal oxidation in ETS is

A. stoppage of oxidation

B. final release of protons

C. only step where actual oxidation using O_2 occurs

D. ETS initiation

Answer: C

View Text Solution

54. Krebs' cycle also called TCA (Tricarboxylic acid cycle) or citric acid cycle (organic acid cycle). It is also called metabolic sink as it is

A. common pathway for carbohydrates . fats and proteins (amino acids)

B. common pathway for carbohydrates and fats only

C. common pathway for carbohydrates and organic acids only

D. none of the above

Answer: A

Watch Video Solution

55. One turn of Krebs' cycle for the oxidation of 1 mol of sucrose produce how many ATP molecules ?

A. 12

B. 24

C. 22

D. 11

Answer: A

Watch Video Solution

56. Acetaldehyde is intermediate product in

A. lactic acid fermentation

B. ethyl alcohol fermentation

C. Kreb's cycle

D. glycolysis

Answer: B

Watch Video Solution

57. One molecule of sucrose yields ..... ATP in anaerobic respiration

A. 2

B. 4

C. 38

D. 36

Answer: B

Watch Video Solution

58. One molecule of $NADH + H^+ / NADPH + H^+$ has sufficient energy to generate 3 ATP through ETS. This energy is approximately

A. 52.6 k cal

B. 21.9 k cal

C. 18 k cal

D. 36 k cal

Answer: B

Watch Video Solution

59. Proteins enter into Krebs' cycle through

A. $\propto$ -Ketoglutarate

B. OAA

C. both (1) and (2)

D. None of these

Answer: C

Watch Video Solution

60. If fructose 1-6 Bisphosphate is oxidised in aerobic respiration, the ATP production will be

A. 36

B. 38

C. 32

D. 40

Answer: D

Watch Video Solution

61. Respiration of starved leaves (consuming proteins) is called

A. protoplasmic respiration

B. floating respiration

C. photorespiration

D. oxidative phosphorylation

Answer: A

Watch Video Solution

62. To start respiration, a living cell requires

A. only glucose

B. glucose + O_2

C. glucose, ATP and enzymes

D. glucose + enzymes

Answer: C

Watch Video Solution

63. The rate of oxidative phosphorylation and ATP synthesis is related with

A. quantasomes

B. ribosomes

C. elementary particles

D. lysosomes

Answer: C

Watch Video Solution

64. Enzymes involved in oxidative decarboxylation of pyruvic acid are found in

A. cytoplasm

B. matrix of Mitochondrion

C. $F_0 - F_1$ particles

D. oxysomes

Answer: B

Watch Video Solution

65. As compared to anaerobic respiration, the energy gained during aerobic respiration is

A. 8 times

B. 19 times

C. 12 times

D. 36 times

Answer: B

Watch Video Solution

66. Cytochromes are found in

A. entire inner mitochondrial membrane

B. cristae only

C. matrix of mitochondria

D. oxysomes

Answer: A

Watch Video Solution

67. Cytochrome oxidase is related with

A. Cyt b

B. Cyt a_3

C. Cyt c_1

D. Cyt. c

Answer: B

View Text Solution

68. Cytochromes are

A. O_2 acceptor

B. H_2 acceptor

C. Electron acceptor

D. All of these

Answer: C

Watch Video Solution

69. Rate of respiration shall

A. where no light is present

B. in winter

C. in high temperature

D. in rainy season

Answer: C

Watch Video Solution

70. All enzymes of TCA cycle except succinic dehyd rogenase and cytochrome oxidase are found in

A. cytosole and oxysomes

B. matrix of mitochondrion

C. inner membrane of mitochondrion

D. outer membrane of mitochondrion

Answer: B

View Text Solution

71. In the electron transport system, the reduced coenzymes are regenerated by

A. gain of protons

B. loss of electrons

C. addition of hydrogen

D. gain of electrons .

Answer: B

Watch Video Solution

72. Poisons like cyanide inhibit Na^+ influx during cellular transport. This inhibitory effect is reversed by an injection of ATP. This demonstrates that

A. $Na^+ - K^+$ pump operates in all cells

B. ATP is carrier protein

C. Energy for $Na^{+} - K^{+}$ pump come from ATP

D. ATP is hydrolysed by ATPase to release energy

Answer: C

Watch Video Solution

73. Proton channel occurs in

A. F_0

B. F_1

C. F_4

D. F_5

Answer: A

Watch Video Solution

74. The first 5C dicarboxylic acid in Krebs' cycle whic is used in nitrogen metabolism is

A. OAA

B. Citric acid

C. α-ketoglutaric acid

D. Acetyl Co-A

Answer: C

Watch Video Solution

75. Hydrogen atoms released at succinate level in Krebs cycle are accepted by

A. FAD

B. NAD

C. ADP

D. FMN

Answer: A

Watch Video Solution

76. Fructose-6-phosphate is changed to Fructose 1-6 biphosphate with the help of enzyme

A. phosphoglycerate

B. enolase

C. phosphofructokinase

D. phosphatase

Answer: C

Watch Video Solution

77. In ETC, ATP is not formed in which of the following steps

A. FMN- UQ

B. Cyt c-cyt a

C. Cyt b - cyt c

D. Cyt a- cyt a_3

Answer: B

View Text Solution

78. Krebs' cycle is completed with the formation of

A. citric acid

B. OAA

C. succinic acid

D. malic acid

Answer: B

Watch Video Solution

79. The end product of oxidative phosphorylation is

A. ATP

B. O_2

C. $NADH_2$

D. $ATP\&H_2O$

Answer: D

Watch Video Solution

80. How many ATP are formed in ETS from reduced NAO generated in one turn cycle of Krebs' cycle ?

A. 3

B. 6

C. 12

D. 9

Answer: D

Watch Video Solution

81. Krebs' cycle starts with reaction between

A. OAA+Acetyl CoA

B. OAA+Pyruvic acid

C. Acetyl CoA+Citric acid

D. OAA+Citric acid

Answer: A

Watch Video Solution

82. ATP formation in chloroplast and mitochondrion is explained by

A. Lock and Key Theory of Fisher

B. Chemiosmotic Theory of Mitchell

C. Lipmann and Lohmann Theory

D. Chemical coupling theory

Answer: B

Watch Video Solution

83. What is the main feature of -P bond in ATP

A. 2 bonds having high energy

B. 2 Molecules of phosphrous in ATP

C. 3 atoms of high energy phosphate

D. None of these

Answer: A

Watch Video Solution

84. Which would be the last substrate to be used in respiration ?

A. Fat

B. Protein

C. Organic acid

D. starch

Answer: B

Watch Video Solution

85. A mass of living cells are kept in a culture medium under anaerobic conditions. The cells were supplied with labelled c^{14} glucose. Pick up the true statement

A. CO_2 will contain C^{14}

B. cell would burst

C. water will have radioactivity

D. ATP will have radioactivity

Answer: A

Watch Video Solution

86. Differences between photophosphorylation (PP) and oxidative phosphorylation (OP) is

A. In PP it is synthesis of ATP while in OP it is of ADP

B. In PP, O_2 is evolved while in OP O_2 is used up

C. Both can not take place in light .

D. pp occurs in green leaves while OP cannot occur in green leaves

Answer: B

Watch Video Solution

87. Which one is absent in erythrocytes ?

A. Krebs' cycle

B. Enzymes

C. EMP pathway

D. Hyaloplasm

Answer: A

Watch Video Solution

88. Calorific value of carbohydrates, proteins & fats are

A. $4:6:9$

B. $6:4:9$

C. $4:4:9$

D. $4:9:9$

Answer: C

Watch Video Solution

89. Which one of the following is the source of energy that produces the chemiosmotic gradient in mitochondria ?

A. Electrons moving down the electro n transport chain

B. The production of NAOH

C. An ATP-dependent proton pump

D. The components of the electron transport chain

Answer: A

Watch Video Solution

90. When O_2 is not available to a muscle, NAOH formed in glycolysis does not pass electrons to the ETC. Instead it passes them to

A. Acetyl Co A

B. pyruvic acid

C. fructose

D. ADP

Answer: B

Watch Video Solution

91. Number of Oxygen atoms required for complete oxidation of pyruvic acid is

A. 6

B. 12

C. 3

D. 8

Answer: A

Watch Video Solution

92. Cyanide kills the organisms/stop cell activity by

A. reducing water potential

B. decreasing diffusion of oxygen

C. interfering in respiratory mechanism by preventing transfer of electron from copper of cyt a_3 to oxygen

D. coagulating proteins of carriers in ETC

Answer: C

Watch Video Solution

93. During oxidative phosphorylation, protons return to

A. matrix from outside

B. outside from matrix

C. in both directions

D. mitochondria to cytoplasm

Answer: A

Watch Video Solution

94. The energy from electron transport is utilized in transporting proton (H^+) from

A. matrix to outside

B. outside to matrix

C. in both directions

D. none of these

Answer: A

Watch Video Solution

95. Enzyme helping in oxidatvie decarboxylation of pyruvic acid is

A. pyruvic kinase

B. pyruvic dehydrogenase

C. succinic dehydrogenase

D. pyruvic oxidase

Answer: B

Watch Video Solution

96. Glyceraldehyde phosphate is oxidised in glycolysis. What is the fate of hydrogen atom and electron liberated. They cause

A. They reduce NAD^+

B. They oxidise NAD^+

C. They are transferred to pyruvic acid

D. They are eliminated

Answer: A

Watch Video Solution

97. In Which step, CO_2 is not released ?

A. Glycolysis

B. Lactic acid fermentation

C. Oxidation of malic acid into OAA

D. All of the above

Answer: D

Watch Video Solution

98. General equation for aerobic respiration is

A. $6CO_2 + 6H_2O \rightarrow C_6H_{12}O_6 + 6O_2$

B. $C_6H_{12}O_6 + 6O_2 \rightarrow 6CO_2 + 6H_2O + 686$ Kcal

C. $C_6H_{12}O_6 \rightarrow 2C_2H_5OH + 2CO_2 + 2ATP$

D. $C_{22}H_{22}O_{116}O_2 \rightarrow 6CO_2 + 6H_2O + 686\text{cal}$

Answer: B

Watch Video Solution

99. the number of glucose molecules required to produces 38 ATP molecules under anaerobic conditions by a yeast cells is

A. 2

B. 1

C. 19

D. 38

Answer: C

Watch Video Solution

100. One turn of Krebs' cycle produces

A. 1 $FADH_2$, 1 NADH and 1 ATP

B. 1 $FADH_2$, 2 NADH and 1 ATP

C. 1 $FADH_2$, 3 NADH and 1 ATP

D. 2 $FADH_2$, 2 NADH and 2 ATP

Answer: C

Watch Video Solution

101. Excess of ATP inhibits respiration by inhibiting one of the following enzymes

A. phosphofructokinase

B. pyruvic dehydrogenase

C. isomerase

D. acomitase

Answer: A

Watch Video Solution

102. Anaerobic respiration of animals/humans produces

A. CO_2 and H_2O

B. C_2H_5OH and CO_2

C. Lactic acid and H_2O

D. Glucose and O_2

Answer: C

Watch Video Solution

103. Choose the correct statement

A. respiration is carried out by only leaf cells

B. end product of anaerobic respiration is CO_2 + Pyruvic acid

C. substrate level phosphorylation occurs when α-ketoglutaric acid changes to succinic acid

D. dark respiration in plants occurs only in night

Answer: C

Watch Video Solution

104. In alcoholic fermentation by yeasts, the $NADH_2$ produced during glycolysis is used to reduce

A. Acetaldehyde to ethanol

B. NADP to $NADPH_2$

C. Pyruvic acid to lactic acid

D. Lactic acid to pyrvic acid

Answer: A

View Text Solution

105. Maximum energy is obtained by the oxidation of

A. glucose

B. palmitic acid

C. malic acid

D. amino acid

Answer: B

Watch Video Solution

106. Fat has two components, glycerol and fatty acids. They enter common pathway of respiration as

A. DHAP and ketoglutarate

B. Glyceraldehyde-3-phosphate and acetyl CoA

C. Glycolic acid and acetyl CoA

D. OAA and Glyceric acid

Answer: B

Watch Video Solution

107. If it is calculated that less than 5% of the energy of glucose is recovered as ATP in glycolysis, the remaining energy is left in

A. CO_2 and NADPH

B. Pyruvate and $FADH_2$

C. Pyruvate and NADH

D. CO_2 and $NADH_2$

Answer: C

Watch Video Solution

108. Why the usual RO for humans lies between 0.7 and 1.0 because

A. they respire fat and protein

B. they utilize and respire carbohydrate and fat

C. they arespire carbohydrate and proteins

D. they respire proteins and carbohydrate

Answer: B

Watch Video Solution

109. How many molecules of 1NADH+H^+` are left at the end of anaerobic respiration

A. 2

B. 4

C. 6

D. 0

Answer: D

View Text Solution

110. In Beta oxidation, ATPs are produced

A. Flavin & Acetyl CoA

B. Fatty acid

C. NADH

D. NAD^+

Answer: B

Watch Video Solution

111. A business man of 70 kg weight requires 2800 kcal energy daily. How many glucose molecules and ATP molecules does he require to produce this much energy ?

A. 20 molecules of glucose and 384 molecules of ATP

B. 11 molecules of glucose and 380 molecules of ATP

C. 1 Molecule of glucose and 38 molecules of ATP

D. 6 molecules of glucose and 584 molecules of ATP

Answer: B

Watch Video Solution

112. Which intermediate product is found in all three of the following process

(a) anaerobic respiration

(b) aerobic respiration

(c) photosynthesis

A. succinic acid

B. lactic acid

C. Ri bulose diphosphate

D. Phosphoglyceric acid

Answer: D

View Text Solution

113. In glycolysis, enzyme enolase produces

A. PGA

B. PEP

C. PGAL

D. Pyruvate

Answer: B

Watch Video Solution

114. Number of carbon atoms available in acetyl CoA is

A. 6

B. 4

C. 3

D. 2

Answer: D

Watch Video Solution

115. Which can readily respire without oxygen ?

A. Anabaena

B. Saccharomyces

C. Mushroom

D. Fish

Answer: B

Watch Video Solution

116. Cytochrome is a component of ETC in mitochendria/chloroplast, acting as electron acceptor. It is a

A. glycoprotein

B. lipid

C. $Ca2^{+}$ containing metallo flavoprotein

D. Fe^{+++} containing prophyrin pigment protein

Answer: D

View Text Solution

117. First oxidative decarboxylation during aerobic respiration occur in

A. cytoplasm

B. mitochondrial inner spac

C. mitochondrial outer space

D. mitochondrial matrix.

Answer: D

View Text Solution

118. One mole of glucose on complete oxidation in aerobic respiration yields ?

A. 2870 KJ

B. 5000 KJ

C. 686 KJ

D. 1870 KJ

Answer: A

View Text Solution

119. Protons $(asNADH, FADH_2)$ taking par in oxidative phosphorylation enter mitochondira as

A. OAA

B. Acetyl-CoA

C. Pyruvic acid

D. Acetaldehyd

Answer: C

Watch Video Solution

120. Number of multiprotein complexes in ETS in mitochondria is

A. 2

B. 3

C. 4

D. 5

Answer: D

Watch Video Solution

121. Complex V in ETS consists of

A. $F_0 - F_1$

B. ATP synthase

C. Both correct

D. Cytochrome C oxidase

Answer: C

Watch Video Solution

122. In which one of the following do the two names refer to one and the same thing

A. Citric acid cycle and Calvin cycle

B. Krebs' cycle and Calvin cycle

C. TCA cycle and urea cycle

D. Tricarboxylic acid cycle and citric acid cycle

Answer: D

Watch Video Solution

123. ETC is also called

A. photooxidation

B. oxidative phosphorylation

C. cyclic phosphorylation

D. noncyclic phosphorylation

Answer: B

View Text Solution

124. Which one of the following enzymes is absent in electron transport system ?

A. NADH dehydrogenase

B. Cytochrome C-oxidas

C. Succinate Q-reductase

D. G_e phosphate dehydrogenase

Answer: D

Watch Video Solution

125. Which one of the following enzymes of respiratory pathway has the coenzyme FAD hnked with it?

A. Citric acid synthetase

B. Fumerase

C. Succinic acid dehydrogenase

D.

Answer: C

Watch Video Solution

126. During the reaction $C_6H_{12}O_6 + 6O_2 \rightarrow 6CO_2 + 6H_2O$ which compound is reduced ?

A. Oxygen

B. Carbon dioxide

C. Glucose

D. Water

Answer: A

View Text Solution

127. Glyceraldehyde-3-phosphate is

A. produced from glucose during glycolysis

B. part of PS-I

C. produced from pyruvate before entering the mitochondria

D. an amino acid used for making protein

Answer: A

Watch Video Solution

128. Dough kept overnight in warm weather becomes soft and spongy due to

A. absorption of carbon dioxide from atmosphere

B. fermentation

C. cohesion

D. osmosis

Answer: B

Watch Video Solution

129. Fatty acids enter cellular respiration as

A. one carbon fragment

B. two carbon fragments

C. three carbon fragments

D. long chain of 16 to 20 carbon atoms

Answer: B

Watch Video Solution

130. In glycolysis, during oxidation electrons are removed by

A. ATP

B. GAP

C. NAD^+

D. molecular oxygen

Answer: C

Watch Video Solution

131. The production of ATP by oxidative phosphorylation is driven by energy from

A. coenzyme A

B. cytochromes

C. formation of NADH

D. diffusion of protons from inter membrane space to the matrix of mitochondrion

Answer: D

View Text Solution

132. Both mitochondria and chloroplasts

A. use a hydrogen ion (proton) gradient to produce ATP

B. obtain electron from water

C. reduce NAD^+, forming NADP

D. release oxygen as a by product

Answer: A

View Text Solution

133.

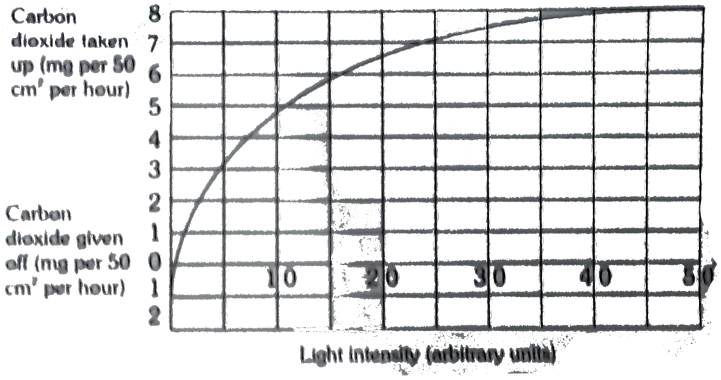

The graph shows the relation between light intensity and the giving off and taking up of carbon dioxide by the leaves of a plant. Why is most carbon dioxide given off when the light intensity is zero units.

A. because it is just the start of the experiment

B. only respiration is taking place at this intensity of light

C. the rate of photosynthesis is equivalent to the rate of respiration

D. the rate of photosynthesis is more than the rate of respiration

Answer: B

Watch Video Solution

134. Chemiosmosis is

A. synthesis of ATP using the driving force of proton gradient across mitochondrial inner membrane

B. synthesis of ATP by the discharge of chemical potential created by protons and hydroxyl ions on different sides of a membrane

C. chemical synthesis of ATP by taking energy rich bond from a respiratory substrate

D. both (1) and (2)

Answer: D

Watch Video Solution

135. Which of the following process makes direct use of oxygen ?

A. Glycolysis

B. Fermentation

C. Electron transport

D. Krebs citric acid cycle

Answer: C

Watch Video Solution

136. Ganong's respiroscope is used to demonstrate.....

A. evolution of O_2 in photosynthesis

B. evolution of CO_2 in photosynthesis

C. evolution of CO_2 in aerobic respiration

D. evolution of heat in aerobic respiration

Answer: C

Watch Video Solution

137. During which stage in the complete oxidation of glucose are the greatest number of ATP molecules formed from ADP

Or

Largest amount of phosphate bond energy is produced in the process of respiration during

A. Electron transport chain

B. Glycolysis

C. Kerbs' cycle

D. Oxidation of pyruvic acid

Answer: A

Watch Video Solution

138. In glycolysis ultimately (or end product of glycolysis is)

A. Acetyl CoA

B. pyruvate

C. ethanol

D. $CO - 2 + H_2O$

Answer: B

Watch Video Solution

139. Which is not true for glycolysis

A. End product is CO_2 and H_2O

B. Substrate level phosphorylation

C. Production of ATP

D. Expenditure of ATP

Answer: A

Watch Video Solution

140. How many ATP molecules could maximally be generated from one molecule of glucose, if the complete oxidation of one mole of glucose to CO_2 and H_2O yields 686 kcal and the useful chemical energy available in the high energy phosphate bond of one mole of ATP is 12 kcal

A. Fifty-seven

B. One

C. Two

D. Thirty

Answer: A

Watch Video Solution

141. All enzymes of TCA cycle are located in the mitochondrial matrix except one which is located in inner mitochondrial membranes in eukaryotes and in cytosol in prokaryotes. This enzyme is

A. malate dehydrogenase

B. succinate dehydrogenase

C. lactate dehydrogenase

D. isocitrate dehydrogenase

Answer: B

Watch Video Solution

142. Which one of the following mammalian cells is not capable of metabolising glucose to carbon-dioxide aerobically ?

A. Liver cells

B. Red blood cells

C. White blood cells

D. Unstriated muscle cells

Answer: B

Watch Video Solution

143. The overall goal of glycolysis, Krebs cycle and the electron transport system is the formation of

A. sugars

B. nucleic acids

C. ATP in small stepwise units

D. ATP in one large oxidation reaction

Answer: C

Watch Video Solution

144. A competitive inhibitor of succinic dehydrogenase is

A. Malonate

B. Succinate

C. Citrate

D. Fumarate

Answer: A

Watch Video Solution

145. In Krebs cycle, the following reactions are involved in the production of 15 ATP molecules by oxidation of food stuffs

1. Oxidation of pyruvic acid to acetyl Co-A

2. Oxidation of alpha-ketoglutaric acid

3. Oxidation of isocitrate

4. Oxidation of malate

5. Oxidation of succinate

6. Conversion of succinyl Coenzyme-A to succinic acid.

The correct sequence of these reactions is:

A. 1, 2, 4, 3, 5, 6

B. 1, 3, 2, 6, 5, 4

C. 1, 4, 3, 2, 5, 6

D. 1, 2, 4, 5, 3, 6

Answer: B

Watch Video Solution

146. Carbon monoxide inhibits mitochondrial electron transport by

A. Inhibiting the electron transfer of complex

B. Blocking electron transport at the level of the cytochrome-b cytochrome Co-complex

C. Binding to the oxygen binding site of cytochrome oxidase

D. Binding to haemoglobin in the erythrocytes and therefore blocking the transport of oxygen to tissues

Answer: C

Watch Video Solution

147. Out of the following, which is the rate limiting enzyme in glycolysis?

A. Pyruvate kinase

B. Phosphofructo kinase

C. Phosphoglucoisomerase

D. Gluco kinase

Answer: B

View Text Solution

148. Match List-I (Compound oxidized during Kreb's cycle) with List-II (Compound formed on oxidation) and select the correct answer using the codes given below the lists:

List- I (Compound oxidized during Kreb's cycle)	List-II (Compound formed on oxidation)
A. Pyruvic acid	1. Acetyl Co-A
B. Isocitric acid	2. Succinyl Co-A
C. α–Ketoglutaric acid	3. Oxaloacetic acid
D. Succinic acid	4. α–ketoglutaric acid
	5. Fumaric acid

A.

Codes	A	B	C	D
(1)	1	3	2	5

B.

Codes	A	B	C	D
(2)	2	1	3	4

C.

Codes	A	B	C	D
(3)	3	1	2	5

D.

Codes	A	B	C	D
(4)	1	4	2	5

Answer: D

View Text Solution

149. If glucose-fed yeast cells are transferred from aerobic environment to anaerobic one, the rate of glucose consumption will

A. Decrease

B. Increase

C. Alter, depending on concentration of other nutrients

D. Will not change

Answer: B

View Text Solution

150. Which of the following is not a substrate for decarboxylation?

A. Pyruvate

B. Citrate

C. Alpha-keto-glutarate

D. Will not change

Answer: B

Watch Video Solution

151. All of the following are four carbon compounds except

A. Malic acid

B. Succinic acid

C. Pyruvic acid

D. Oxaloacetic acid

Answer: C

Watch Video Solution

152. The citric acid cycle

A. Is the major anabolic pathway for glucose synthesis

B. Is an anaerobic process

C. Generates fewer molecules of ATP than glycolysis

D. Contains intermediates for amino acid synthesis

Answer: D

Watch Video Solution

153. During aerobic respiration, all the ATPs are synthesized as a result of

A. Oxidative phosphorylation

B. Oxidative and substrate level phosphorylation

C. Substrate level phosphorylation

D. Oxidative and photophosphorylation

Answer: B

Watch Video Solution

154. Kreb's cycle

A. Liberates a minor part of energy during respiration

B. Is operative in photorespiration

C. Reactions are independent of oxygen supply

D. Is a link between carbohydrate and nitrogen metabolism

Answer: D

View Text Solution

155. Consider the following

1. Succinic dehydrogenase

2. Aconitase

3. α-ketoglutarate dehydrogenase

4. Isocitric dehydrogenase

What is the correct order in which the above enzymes catalyze the reaction in Kreb's cycle?

A. 1-2-3-4

B. 2 - 4 - 1 - 3

C. 3 - 2 - 4 - 1

D. 2-4-3-1

Answer: D

Watch Video Solution

156. Which one of the following is the correct sequence of electron transport in Mitochondria?

A.

$$NADH \rightarrow UQ \rightarrow Cytb \rightarrow cytc_1 \rightarrow Cyt \rightarrow Cyta \rightarrow Cyta_3 \rightarrow O_2$$

B.

$$NADH \rightarrow Cyta \rightarrow Cyta_3 \rightarrow UQ \rightarrow Cytb \rightarrow Cytc_1 \rightarrow Cytc \rightarrow O_2$$

C.

$$NADH \rightarrow UQ \rightarrow Cytb \rightarrow Cyta \rightarrow Cyta_3 \rightarrow Cytc \rightarrow Cytc_1 \rightarrow O_2$$

D.

$$NADH \rightarrow Cytb \rightarrow Cytc_1 \rightarrow Cytc \rightarrow UQ \rightarrow Cyta \rightarrow Cyta_3 \rightarrow O_2$$

Answer: A

View Text Solution

157. Consider the following enzymes of glycolytic pathway

1. Glyceraldehyde-3 phosphate dehydrogenase

2. Enolase

3. Pyruvate kinase

4. Phosphoglycerate kinase

The correct order in which they appear in the pathway is

A. 2,1,4,3

B. 3, 2, 1, 4

C. 4, 3, 2, 1

D. 1,4,2, 3

Answer: D

Watch Video Solution

158. Consider the following intermediates formed during Krebs cycle

1. α-ketoglutarate 2. Isocitrate

3. Succinate 4. Malate

5. Fumerates

The correct sequences in which the above intermediates are formed is -

A. 1, 2, 4, 3, 5

B. 2, 1, 5, 4, 3

C. 3, 1, 2, 5, 4

D. 2,1,3, 5,4

Answer: D

Watch Video Solution

159. Consider the following statements in Citric Acid Cycle

1. The generation of ATP is done at two steps

2. NAO is reduced to NADH at two steps

3. FAD is reduced to $FADH_2$, at one step

Which of the statements given above is/are correct?

A. 1 and 2 only

B. 3 only

C. 1 and 3 only

D. 1, 2 and 3

Answer: B

Watch Video Solution

160. Consider the following

1. Two lactate molecules

2. Two Pyruvate molecules

3. Two ATP molecules

4. Two $NADH + 2H^+$

Which of the above are the end products of aerobic glycolysis?

A. 1 and 4

B. 1 and 3

C. 1, 3 and 4

D. 2, 3 and 4

Answer: D

Watch Video Solution

161. Consider the following:

1. Succinate 2. Succinyl CoA

3. $NADH + H^+$ 4. CO_2

When α-ketoglutarate dehydrogenase enzyme acts on α-ketoglutarate, which of the above are produced?

A. 1 and 2 only

B. 1 and 3 only

C. 1, 3 and 4

D. 2, 3 and 4

Answer: D

Watch Video Solution

162. Which of the following serves as the breakdown site for beta-oxidation?

A. Cytosol

B. Extramembrane space of mitochondria

C. Matrix of mitochondria

D. Smooth endoplasmic reticulum

Answer: C

Watch Video Solution

163. The pyruvate dehydrogenase complex catalyzes the conversion of pyruvate to acetyl CoA. Which of the following changes will increase the metabolic consumption of pyruvate?

A. High levels of ATP

B. High levels of NADH

C. Low levels of glucose

D. Low levels of Acetyl CoA

Answer: D

Watch Video Solution

164. What is the total number of $FADH_2$ molecules produced by glycolysis and the citric acid cycle (two turns of the cycle)?

A. 1 mole at Succinate to Fumarate conversion

B. 2 moles at Succinate to Fumarate conversion

C. 3 moles at Malate to Oxaloacetate conversion

D. 4 moles at Mal ate to Oxaloacetate conversion

Answer: B

Watch Video Solution

165. During carbohydrate metabolism, NADH is produced in which of the following location(s)?

I. Cytosol

II. Mitochondrial matrix

III. Nucleus

A. I only

B. II only

C. I and II only

D. I, II, and III

Answer: C

Watch Video Solution

166. When examining the TCA cycle, alpha ketoglutarate dehydrogenase complex requires the set of cofactors as which of the following?

A. Citrate synthase

B. Cis-aconitate

C. Pyruvate dehydrogenase

D. Fumarate

Answer: C

View Text Solution

167. For each acetyl Co-A oxidized by the citric acid cycle, what is the energy gain?

A. Two molecules of NADH, one $FADH_2$ and one nucleoside triphosphate

B. Three molecules of NADH, one $FADH_2$ and one nucleoside triphosphate

C. Two molecules of NADH, one $FADH_2$ and two nucleoside triphosphate

D. Three molecules of NADH, one $FADH_2$ and two nucleoside triphosphate

Answer: B

Watch Video Solution

168. True about citric acid cycle

A. 8 ATP molecules are produced

B. Fat soluble vitamins are required

C. Involved in fatty acid synthesis

D. O_2 is consumed

Answer: C

Watch Video Solution

169. A person with a coenzyme Q deficiency will have a defect in oxidative phosphorylation. Which of the following would be expected in this person?

A. accumulation of glucose

B. accumulation of lactate

C. high levels of ATP

D. fructose deficiency

Answer: B

View Text Solution

170. Fluoroacetate, a potent toxin extracted from plants, is converted to fluorocitrate, which is a strong inhibitor of the TCA cycle. Which of the following would be expected in a person exposed to fluoroacetate?

A. an increase in intracellular levels of ATP

B. an increase in intracellular levels of glucose

C. a decrease in levels of ethanol

D. a decrease in the function of the electron transport chain

Answer: D

View Text Solution

171. Aerobic respiratory pathway is appropriately termed

A. Amphibolic

B. Anabolic

C. Catabolic

D. Parabolic

Answer: A

Watch Video Solution

172. Which of the following membrane bound complex in mitochondria is not a proton pump?

A. NADH dehydrogenase

B. Succinate dehydrogenase

C. Cytochrome bc_1

D. Cytochrome c oxidase

Answer: B

Watch Video Solution

173. Citric acid cycle is.....step in carbohydrate metavbolism

A. First

B. Second

C. Third

D. Fourth

Answer: C

Watch Video Solution

174. Respiratory quotient (R.Q.) for a fatty acid, Tripalmitin is

A. 0.9

B. 1.4

C. 1

D. 0.7

Answer: D

Watch Video Solution

175. In mitochondria, protons accumulate in the

A. Outer membrane

B. Inner membrane

C. intermembrane space

D. Matrix

Answer: C

Watch Video Solution

176. Total number of ATP molecules produced per glucose molecule in eucaryotic cell is

A. 4

B. 36

C. 2

D. 38

Answer: C

Watch Video Solution

177. Two pairs of electrons passing from NADH molecules to oxygen generate

A. 3ATP

B. 4ATP

C. 6ATP

D. 2ATP

Answer: C

Watch Video Solution

178. Which of these steps in Kreb's cycle indicates substate level phosphorylation

A. Conversion of succinic acid to a-ketoglutaric acid

B. Conversion of succinic acid to malic acid

C. Conversion of succinyl CoA to succinic acid

D. Conversion of citric acid to a-ketoglutaric acid

Answer: C

Watch Video Solution

179. EMP pathway occurs in the

A. Cytoplasm

B. Mitochondrion

C. Chloroplast

D. Lysosome

Answer: A

Watch Video Solution

180. When proteins are respiratory substrate, RQ will be

A. 0.7

B. 1

C. 0.9

D. More than one

Answer: C

Watch Video Solution

181. Anaerobic respiration in yeast yields

A. Ethanol and CO_2

B. Lactic acid and O_2

C. CO_2 and water

D. Pyruvic acid and O_2

Answer: A

Watch Video Solution

182. Arrange the following compounds of Krebs cycle in an ascending order with respect to the number of carbon atoms they possess

{A) Succinic acid (B) Acetyl Co -A

(C) a - Ketoglutaric acid

(D) Citric acid

A. A-D-C-B

B. C - A - D - B

C. B-A-C-D

D. D -C- B -A

Answer: C

Watch Video Solution

183. Which of the following biomolecules is common to respiration-mediated breakdown of fats, carbohydrates and proteins

A. Pyruvic acid

B. Acetyl CoA

C. Glucose - 6 -phosphate

D. Fructose 1, 6 - bisphosphate

Answer: B

Watch Video Solution

184.

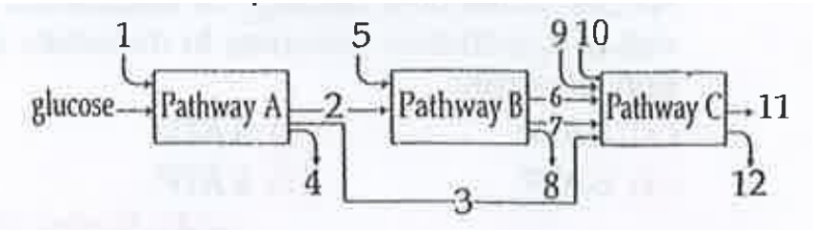

The three boxes in this diagram represent the three major biosynthetic pathways in aerobic respiration. Arrows represent net reactants or products.

Arrows numbered 4, 8 and 12 can all be

A. H_2O

B. FAD^+ or $FADH_2$

C. NADH

D. ATP

Answer: D

View Text Solution

185. In which one of the following processes CO_2 is not released

A. Lactate fermentation

B. Aerobic respiration in plants

C. Aerobic respiration in animals

D. Alcoholic fermentation

Answer: A

Watch Video Solution

186. Last e^- acceptor during ETS is

A. O_2

B. Water

C. Cytockrome C

D. Cytochrome a_3

Answer: A

Watch Video Solution

187. Which of the following biomolecules is common to respiration-mediated breakdown of fats, carbohydrates and proteins

A. Glucose-6-phosphate

B. Fructose 1, 6-bisphosphate

C. Pyruvic acid

D. Acetyl CoA

Answer: D

Watch Video Solution

188. Oxidative phosphorylation is

A. Formation of ATP by transfer of phosphate group from a substrate to ADP

B. Oxidation of phosphate group in ATP

C. Addition of phosphate group to ATP

D. Formation of ATP by energy released from electrons removed during substrate oxidation

Answer: D

Watch Video Solution

189. Which of the following cell organelles is responsible for extracting energy from carbohydrates to form ATP?

A. Lysosome

B. Ribosome

C. Chloroplast

D. Mitochondrion

Answer: D

Watch Video Solution

190. Which statement is wrong for Krebs' cycle ?

A. There are three points in the cycle where NAD^+ is reduced to $NADH + H^+$

B. There is one point in the cycle where FAD^+ is reduced to $FADH_2$

C. During conversion of succinyl CoA to succinic acid, a molecule of GTP is synthes ised

D. The cycle starts with condensation of acetyl group (acetyl CoA) with pyruvic acid to yield citric acid

Answer: D

Watch Video Solution

191. Which of these statements is incorrect.

A. Oxidative phosphorylation takes place in outer mitochondrial membrane

B. Glycolysis operates as long as it is supplied with NAO that can pick up hydrogen atoms.

C. Glycolysis occurs in cytosol.

D. Enzymes of TCA cycle are present in mitochondrial matrix.

Answer: A

Watch Video Solution