doubtnut
India's Number 1 Education App

PHYSICS

NCERT - NCERT PHYSICS(GUJRATI ENGLISH)

MOTION

Example

1. A car is moving with the accelaration 2 m/s^2 from rest. Find the distance traveled by the car

in 10th second.

Watch Video Solution

2. A car is moving with the initial velocity 15 m/s. Car stoped after 5s by application of breaks. Find the retardation (Decelaration).

Watch Video Solution

3. A bus is moving with the initial velocity of 'u' m/s. After applying the breaks, its retardation

is 0.5 m/s^2 and it stoped after 12s. Find the initial velocity (u) and distance travel by the bus after applying the breaks.

Watch Video Solution

4. At a distance L= 400m away from the signal light,brakes are applied to a locomotive moving with a velocity, u = 54 km/h.Determine the position of rest of the locomotive relative to the signal light after 1 min of the

application of the brakes if its acceleration a = - 0.3 m/s^2

Watch Video Solution

5. What is the speed of the body moving with uniform acceleration at the midpoint of two points on a straight line, where the speeds are u and v respectively?

Watch Video Solution

6. A car travels from rest with a constant acceleration 'a' for 't' seconds. What is the average speed of the car for its journey if the car moves along a straight road?

Watch Video Solution

7. A particle moving with constant acceleration of 2m/s^2 due west has an initial velocity of 9 m/s due east. Find the distace covered in the fifth second of its motion.

Watch Video Solution

Let Us Improve Our Learning Reflections On Concepts

1. Distinguish between speed and velocity. (AS_1)

Watch Video Solution

2. Briefly explain about constant acceleration?

Watch Video Solution

3. How can you say that a body is in motion? Is it a common property? (AS_1)

Watch Video Solution

4. Are average speed and average velocity are same? If not explain why? (AS_1)

Watch Video Solution

5. How do you measure instantaneous speed?

(AS_1)

Watch Video Solution

6. Explain the acceleration.

Watch Video Solution

7. What do you mean by acceleration ? (AS_1)

Watch Video Solution

Let Us Improve Our Learning Application Of Concepts

1. In the above figure distance vs time graphs showing motion of two cars A and B are given. Which car moves fast ? (AS_1)

Watch Video Solution

2. A train of length 50m is moving with a constant speed of 10m/s. Calculate the time

taken by the train to cross an electric pole and a bridge of length 250 m. (5s , 30s) (AS_1)

Watch Video Solution

3. Draw the distance vs time graph when the speed of a body increases uniformly. (AS_5)

Watch Video Solution

4. Draw the distance – time graph when its speed decreases uniformly.(AS_5)

Watch Video Solution

5. What is the average speed of a Cheetah that sprints 100m in 4sec. ? What if it sprints 50m in 2sec? (25 m/s)(AS_7)

Watch Video Solution

6. A car travels at a speed of 80 km/h during the first half of its running time and at 40

km/h during the other half. Find the average speed of the car. (60 km/h) (AS_7)

Watch Video Solution

7. A particle covers 10m in first 5s and 10m in next 3s. Assuming constant acceleration. Find initial speed, acceleration and distance covered in next 2s. (AS_7)

Watch Video Solution

Let Us Improve Our Learning Higher Order Thinking Questions

1. When the velocity is constant, can the average velocity over any time interval differ from instantaneous velocity at any instant? If so, give an example, if not explain why. (AS_2)

Watch Video Solution

2. You may have heard the story of the race between the rabbit and tortoise. They started

from same point simultaneously with constant speeds. During the journey, rabbit took rest somewhere along the way for a while. But the tortoise moved steadily with lesser speed and reached the finishing point before rabbit. Rabbit wokeup and ran, but rabbit realized that the tortoise had won the race. Draw distance vs time graph for this story. (AS_5)

Watch Video Solution

3. A man is 48m behind a bus which is at rest. The bus starts accelerating at the rate of 1 m/s^2, at the same time the man starts running with uniform velocity of 10 m/s. What is the minimum time in which the man catches the bus? (8s)(AS_7)

Watch Video Solution

Let Us Improve Our Learning Multiple Choice Question

1. The distance travelled by an object in a specified direction is

A. Speed

B. Displacement

C. Velocity

D. Acceleration

Answer:

Watch Video Solution

2. If an object is moving with constant velocity then the motion is

A. Motion with Non uniform acceleration

B. Motion with Uniform Acceleration

C. Uniform Motion

D. Non uniform Motion

Answer:

Watch Video Solution

3. If there is change in the velocity of the object then the state of object with respect to motion is

A. State of Constant Speed

B. State of Constant velocity

C. State of Uniform Motion

D. State of Non uniform Motion

Answer:

Watch Video Solution

4. If the acceleration of a moving object is constant then the motion is said to be

A. Motion with Constant Speed

B. Motion with Uniform Acceleration

C. Motion with Uniform Velocity

D. Motion with Non Uniform acceleration

Answer:

Watch Video Solution

Think And Discuss

1. What is the displacement of the body if it returns to the same point from where it started? Give one example from daily life

Watch Video Solution

2. When do the distance and magnitude of displacement become equal?

Watch Video Solution

3. What is the average speed of the car if it covers 200 km in 5 h?

Watch Video Solution

4. When does the average velocity become zero?

Watch Video Solution

5. A man used his car. The initial and final odometer readings are 4849 and 5549 respectively. The journey time is 25h. What is his average speed during the journey? km/h and another airplane travels due south at 300 km/h Are their speeds the same? Are their velocities the same? Explain.

Watch Video Solution

6. The speedometer of the car indicates a constant reading. Is the car in uniform motion? Explain

Watch Video Solution

7. Very often you must have seen traffic police stopping motorists or scooter drivers who drive fast and fine them. Does fine for speeding depend on average speed or instantaneous speed? Explain.

Watch Video Solution

8. One airplane travels due north at 300

Watch Video Solution

9. An ant is moving on the surface of a ball. Does it's velocity change or not? Explain.

Watch Video Solution

10. Give an example of motion where there is a change only in speed but no change in direction of motion.

Watch Video Solution

11. What is the acceleration of a race car that moves at constant velocity of 300 km/h ?

Watch Video Solution

12. Which has the greater acceleration, an airplane, that goes from 1000 km/h to 1005 km/h in 10s or a skateboard that goes from zero to 5km/h in 1 second?

Watch Video Solution

13. What is the deceleration of a vehicle moving in a straight line that changes its velocity from 100 km/h to a dead stop in 10s?

Watch Video Solution

14. Correct your friend who says “Acceleration gives an idea of how fast the position changes.”

Watch Video Solution