doubtnut
India's Number 1 Education App

BIOLOGY

BOOKS - TRUEMAN'S BIOLOGY (ENGLISH)

EVOLUTION

Multiple Choice Questions

1. According to spontaneous generation (Abiogenesis) theory proposed by Anaximander

A. organisms arose from water

B. organisms arose only from other similar organisms

C. organisms arose automatically from non-living matter

D. organisms arose only from air

Answer: C

Watch Video Solution

2. Cosmozoic theory was proposed by

A. Oparin

B. Richter

C. Arrhenius

D. Pasteur

Answer: B

Watch Video Solution

3. Cosmic Panspermia theory was proposed by

A. Plato

B. Reddi

C. Arrhenius

D. Thales

Answer: C

Watch Video Solution

4. Biogenesis was proposed by Francesco Redi and supported by

A. Thales and Plato

B. Spallanzani and Pasteur

C. Thomson and Helmholtz

D. Oparin and Haldane

Answer: B

Watch Video Solution

5. Biogenesis states life originated from

A. non-living things

B. pre-existing life

C. both (1) & (2)

D. none of these

Answer: B

Watch Video Solution

6. The book "The Origin of life" was written by a Russian scientist,

A. Darwin

B. Oparin

C. Hugo de Vries

D. Lamarck

Answer: B

Watch Video Solution

7. Haldane born in England,migrated to....in July,1957.

A. Canada

B. Russia

C. India

D. Nepal

Answer: C

Watch Video Solution

8. Modern theory of origin of life includes

A. chemical evolution

B. biological evolution

C. both chemical and biological evolution

D. none of the above

Answer: C

Watch Video Solution

9. Stanley Lloyd Miller a graduate student of Harold C. Urey, Conducted an experiment to demonstrate that simple organic molecules like amino acids could be produced if an electric discharge is passed through a mixture of such gases as might have been present in the atmosphere of the early earth. The gaseous mixture used in the experiment comprised

A. methane, ammonia, hydrogen, water vapour

B. methane,carbon dioxide,nitrogen,water vapour

C. ammonia,carbon dioxide,nitrogen water vapour

D. methane,ammonia,nitrogen,water vapour

Answer: A

Watch Video Solution

10. Who called water of primitive sea as per biotic soup :

A. Haldane

B. Oparin

C. Fox

D. Huxley

Answer: A

Watch Video Solution

11. Oparin's theory is based on

A. artificial synthesis

B. spontaneous generation

C. God's will

D. all

Answer: A

Watch Video Solution

12. Which type of respiration probably arose first?

A. aerobic as it releases more energy

B. anaerobic as it releases more energy

C. aerobic as it is more complex

D. anaerobic as early atmosphere contained little or no oxygen

Answer: D

Watch Video Solution

13. Coacervates were large colloidal aggregates named by

A. Haldane

B. Oparin

C. Preyer

D. Bondi

Answer: B

Watch Video Solution

14. It is believed that the organisms first inhabited Earth's surface were :

A. saprotrophs

B. autotrophs

C. chemoheterotrophs

D. none of these

Answer: C

Watch Video Solution

15. On the basis of Miller's experiment one can say that

A. organic compounds have carbon,hydorgen and oxygen

B. organic compounds can be synthesized in the laboratory

C. life originated in the from of amino acids

D. complex organic molecules were first fromed on primitive earth

Answer: D

Watch Video Solution

16. Which is not correct match

A. Alanine, Glycine, Aspartic acid-Miller

B. Coacervate-Oparin

C. Microsphere-sydney Fox

D. Stromatolites-Aristotle

Answer: D

Watch Video Solution

17. Who proposed symbiotic origin of Eukaryotes

A. Graham Cairns-Smith

B. Margulis

C. Abbe Lemaire

D. Kant

Answer: B

Watch Video Solution

18. Three Major Domains of life was proposed by carl Woese which includes

A. Eubacteria, Archaea and Eucarya

B. Monera, Plantea and Animalia

C. Bacteria,Plantea, Eukarya

D. Cynobacteria, Plantea,Animalia

Answer: A

Watch Video Solution

19. Life originated on our planet

A. 2 billion years ago

B. 3.7 billion year ago

C. 5 billion years ago

D. 10 billion year ago

Answer: B

Watch Video Solution

20. Life originated in the

A. precambrian era

B. palaeozoic era

C. mesozoic era

D. coenozoic era

Answer: A

Watch Video Solution

21. In the solar system of the milky way galaxy, earth was supposed to have been formed about..... billion years back

A. 4

B. 5

C. 4.5

D. 3.5

Answer: C

Watch Video Solution

22. Oparin's theory is based of

A. organic evolution

B. chemical evolution

C. cosmic evolution

D. artificial synthesis

Answer: B

Watch Video Solution

23. Microspheres were named by

A. Oparin

B. Sydney Fox

C. Haldane

D. Bondi

Answer: B

Watch Video Solution

24. Who said that organisms develop from existing organisms

A. Aristotle

B. Louis Pasteur

C. Oparin

D. Morgan

Answer: B

Watch Video Solution

25. First photosynthetic organisms to appear on earth were

A. bacteria

B. green algae

C. cyanobacteria

D. bryophytes

Answer: C

Watch Video Solution

26. A compound important in prebiotic evolution was

A. SO_2

B. CH_4

C. SO_3

D. NO

Answer: B

Watch Video Solution

27. On the basis of serological tests, which one is closest to man?

A. Baboon

B. Chimpanzee

C. Gorilla

D. Monkey

Answer: B

Watch Video Solution

28. The greatest weakness of Darwin's theory was his failure to explain

A. survival of the fittest

B. overproduction

C. struggle for existence

D. variation

Answer: D

Watch Video Solution

29. Lederberg's replica experiment demonstrates

A. adaptations

B. evolution

C. genetics

D. artificial selection

Answer: A

Watch Video Solution

30. Concept of genetic drift was introduced by

A. Hardy and Weinberg

B. Haeckel and Naegeli

C. Dobzhansky and Sewall

D. Sewall and Wright

Answer: D

Watch Video Solution

31. The strongest support to organic evolution comes from the study of

A. comparative anatomy

B. fossils

C. embryology

D. taxonomy

Answer: B

Watch Video Solution

32. Who is regarded as father of evolutionary concept

A. (a) Aristotle

B. (b) Empedocels

C. (c) Lamarck

D. (d) Darwin

Answer: B

Watch Video Solution

33. Name the first one-toed horse.

A. a) Pliohippus

B. b) Eohippus

C. c) Mesohippus

D. d) None of these

Answer: A

Watch Video Solution

34. Parallelism is

A. adaptive divergence in evolution

B. adaptive convergence of widely different species in evolution

C. adaptive convergence of closely related species in evolution

D. none of the above

Answer: C

Watch Video Solution

35. Which one is not a vestigial organ of man?

A. (a) wisdom tooth

B. (b) blind spot

C. (c) hair

D. (d) ear muscles

Answer: B

Watch Video Solution

36. Which of the following is a living fossil?

A. Euglena

B. Balanoglossus

C. sycon

D. Limulus

Answer: D

Watch Video Solution

37. The beak in birds is toothed in

A. Ostrich

B. Kiwi

C. Pelican

D. Archaeopteryx

Answer: D

Watch Video Solution

38. Geology and Zoology are intimately connected in :

A. archaelogy

B. palaeontology

C. sociology

D. zoogeography

Answer: B

Watch Video Solution

39. Archaeopteryx became extinct in cretaceous and is connecting link between

A. a) reptiles and mammals

B. b) reptiles and birds

C. c) amphibians and reptiles

D. d) birds and mammals

Answer: B

Watch Video Solution

40. Which animal has become extinct recently ?

A. a) Dinosaur

B. b) Pterodactyl

C. c) Mammoth

D. d) Dodo

Answer: D

Watch Video Solution

41. Father of palaeontology is

A. Hugo de vries

B. Georges cuvier

C. Leonard da vinci

D. wallace

Answer: C

Watch Video Solution

42. Founder of modern palaeontology is

A. Georges Cuvier

B. Xenophanes

C. Osborn

D. Lamarck

Answer: A

Watch Video Solution

43. Wooly mammoths were found buried in ice of

A. Himalayas

B. North pole

C. Siberia

D. Atlantica

Answer: C

Watch Video Solution

44. Trilobites were dominant in

A. Precambrian

B. Cambrian

C. Ordovician

D. both b and c

Answer: B

Watch Video Solution

45. Fossil Parks of India are

A. Deccan country

B. Rajmahal Hills

C. Old coal forming forest

D. All the above

Answer: D

Watch Video Solution

46. Dinosaurs originated :

A. long before mammals

B. in the same period with mammals

C. before mammals and gave rise to them

D. sometime after mammals

Answer: B

Watch Video Solution

47. In the geological history of earth, the beginning of birds and mammals occurred in

A. Carboniferous and Permian epochs

B. Jurassic

C. Silurian

D. Eocene and Oligocene

Answer: B

Watch Video Solution

48. The age of fossils can be estimated now by

A. earth's crust

B. amount of calcium deposited

C. remaining quantity of radioactive carbon in relevant rocks

D. All of the above

Answer: C

Watch Video Solution

49. Man (Homo) originated in

A. (a) Pliocene

B. (b) Palaeocene

C. (c) miocene

D. (d) oligocene

Answer: A

Watch Video Solution

50. Whose palaeontological history is older then that of the other three?

A. Dinosaurus

B. Frog

C. Man

D. Horse

Answer: B

Watch Video Solution

51. Hoofed animals like horse originated in :

A. eocene

B. oligocene

C. miocene

D. pleistocene

Answer: A

Watch Video Solution

52. Which of the following were abundant in mesozoic era

Or

Birds are evolved from

A. Pisces

B. mammals

C. birds

D. reptiles

Answer: D

Watch Video Solution

53. Which horse resembles pliohippus in general features?

A. Eohippus

B. Mesohippus

C. Equus

D. None of these

Answer: C

Watch Video Solution

54. Fossil of Archaeopteryx lithographica placed in London was found in

A. India

B. China

C. Germany

D. England

Answer: C

Watch Video Solution

55. Most primitive fossil of horse is

A. equus

B. merychippus

C. mesohippus

D. eohippus

Answer: D

Watch Video Solution

56. Age of invertebrates was

A. cambrian

B. silurian

C. ordovician

D. permian

Answer: C

Watch Video Solution

57. Age of fishes is

A. permian

B. devonian

C. triassic

D. miocene

Answer: B

Watch Video Solution

58. age of amphibians is

A. eocene

B. jurassic

C. carboniferous

D. oligocene

Answer: C

Watch Video Solution

59. Ordovician is also called age of

A. annelids

B. arthropods

C. giant mollusca

D. echinoderms

Answer: C

Watch Video Solution

60. Analogous organs have a

A. common embryonic origin but perform different functions

B. different embryonic origin and perform different functions

C. common embryonic origin and perform similar functions

D. different embryonic origin but perform similar functions

Answer: D

Watch Video Solution

61. Which one of the following sets includes all homologous organs

A. (a) hindlegs of dog, duck and kangaroo

B. (b) wings of bats, butterlies and birds

C. (c) sting of honeybee,scorpion and mosquito

D. (d) tail of rat, peacock and earthworm

Answer: A

Watch Video Solution

62. Which of the following is balancing organ ?

A. (a) nictitating membrane

B. (b) epiglottis or ileum and malleus

C. (c) vermiform appendix

D. (d) muscles of ear pinna

Answer: D

Watch Video Solution

63. Vestigeal organ of python is :

A. nose

B. scales

C. teeth

D. pelvic girdle

Answer: C

Watch Video Solution

64. Which statement is correct?

A. wings of bat and butterfly are homologous

B. wings of bird and hands of man are analogous

C. atlas is vestigial

D. coccyx of man is vestigial

Answer: C

Watch Video Solution

65. Which protozoan resembles the ancestral form from which the plants and animals evolved ?

A. Amoeba

B. Paramecium

C. Euglena

D. Plasmodium

Answer: D

Watch Video Solution

66. Connecting link between annelida and mollusca is

A. Cuttle fish

B. Octopus

C. Neopilina

D. Nautilus

Answer: C

Watch Video Solution

67. Reappearance of certain ancestral characters is called

A. anabolism

B. catabolism

C. atavism

D. metabolism

Answer: B

Watch Video Solution

68. Who has divided the whole world into six major biogeographical regions or realms for the distribution of animals and plants ?

A. A.R. Wallace

B. Charles Darwin

C. Dr. P.L. Sclater

D. Hugo de vries

Answer: C

Watch Video Solution

69. The Galapagos Islands were associated with :

A. Lamaeck

B. Darwin

C. Malthus

D. Cuvier

Answer: C

Watch Video Solution

70. Birds of Galapagos islands were named Darwin's finches by

A. Darwin

B. Wallace

C. Dr.David Lack

D. Hugo de vries

Answer: D

Watch Video Solution

71. Alligators are found in

A. India and Russia

B. Japan and Australia

C. United states and China

D. France and Germany

Answer: A

Watch Video Solution

72. Magnolias, Tulips and Sassafras Plants are found in

A. Nepal

B. Canada

C. Austria

D. USA and China

Answer: B

Watch Video Solution

73. Basic principles of embryonic development were stated by

A. von Baer

B. Haeckel

C. Darwin

D. Weismann

Answer: D

Watch Video Solution

74. Biogenetic laws/recapitulation theory was proposed by

A. Weismann

B. Ernst Haeckel

C. Darwin

D. Malthus

Answer: D

Watch Video Solution

75. Accroding to Heackel's biogenetic law :

A. development of individual metazoa shows embyonic characters of ancestors

B. ontogeny repeats phylogeny

C. germplasm is immortal

D. every organism is produced by its parents

Answer: C

Watch Video Solution

76. Appearance of teeth in the embryos of birds is an example of :

A. vestigeal organs

B. ontogeny repeats phylogeny

C. atavism

D. speciation

Answer: C

Watch Video Solution

77. Tadpole larva of frog is a good example of

A. retrogressive metamorphosis

B. neoteny

C. parthenogenesis

D. biogenetic law

Answer: C

Watch Video Solution

78. Which is the correct sequence? (A) Algae → pteridophytes → gymnosperms (B) Bryophytes → angiosperms (C) Pteridophytes → algae (D) Algae → Bryophytes → Pteriodophytes → gymnosperms

A. algae → pteridophytes → gymnosperms

B. bryophytes → angiosperms

C. pteridophytes → algae

D. algae → bryophytes → pteriodophytes → gymnosperms

Answer: C

Watch Video Solution

79. Blood proteins are similar in

A. fishes and reptiles

B. amphibians and birds

C. amphibians and mammals

D. birds and mammals

Answer: B

Watch Video Solution

80. Golden Age of Dinosaurs / Age of reptiles was

A. Mesozoic

B. Cenozoic

C. Palaeozoic

D. Psychozoic

Answer: C

Watch Video Solution

81. Two zoogeographical regions separated by high mountain ranges are

A. Oriental and Australian

B. Palaearctic and Oriental

C. Nearctic and Palaearctic

D. Neotropical and Ethiopian

Answer: B

Watch Video Solution

82. Existence of coal or petroleum can be known from the study of :

A. a) ecology

B. b) economic Botany

C. c) palaeobotany

D. d) bacteriology

Answer: C

Watch Video Solution

83. Famous palaeontologist/palaeobotanist of India was

A. P.Maheshwari

B. S.R.Kashyap

C. B.Sahni

D. B.P.Pal

Answer: C

Watch Video Solution

84. Wings of pigeon, mosquito and bat show

A. divergent

B. convergent

C. atavism

D. parallel

Answer: B

Watch Video Solution

85. Mammals occur on land, air and water. It is

A. adaptation

B. microevolution

C. Convergent evolution

D. adaptive radiation

Answer: D

Watch Video Solution

86. The book "Philosophie Zoologique" was written by :

A. Darwin

B. Lamarck

C. Mendel

D. Heackel

Answer: B

Watch Video Solution

87. The key point in Lamarck's view of organic evolution and basic principle is

A. origin of species

B. inheritance of acquired characters

C. over population

D. natural selection

Answer: B

Watch Video Solution

88. The term'Biology' was first used by

A. Darwin

B. Lamarck and Treviranus

C. Hugo de vries

D. Wallace

Answer: B

Watch Video Solution

89. Weismann formulated his"theory of continuity of Germ plasm" in

A. 1892

B. 1859

C. 1863

D. 1959

Answer: A

Watch Video Solution

90. Who experimentally proved that acquired characters are not inherited and play no role in evolution?

A. Weismann

B. Darwin

C. Hugo de vries

D. Mendel

Answer: A

Watch Video Solution

91. Which of the following is a case of adaptive radiation?

A. Wings of birds and insects

B. Human vermiform appendix

C. Darwin's Galapagos finches

D. Cactus and euphorbia plants

Answer: C

Watch Video Solution

92. The idea of Natural Selection as the fundamental process of evolutionary change was reached

A. independently by Charles Darwin and Alfred Russel Wallace in 1900

B. by Charles Darwin in 1866

C. by Alfred Russel Wallace in 1901

D. independently by Charles Darwin and Alfred Russel Wallace in 1859

Answer: D

Watch Video Solution

93. T.R. Malthus is famous for this book on

A. genetics

B. population

C. mathematics

D. geography

Answer: B

Watch Video Solution

94. Who published the book "Origin of species by Natural Selection" in 1859

A. Lamarck

B. Darwin

C. Wallace

D. Oparin

Answer: B

Watch Video Solution

95. There is more competition for survival between

A. different animals of same niche

B. same animals of same niche

C. different animals of different niche

D. same animals of different niche

Answer: B

Watch Video Solution

96. A scientist who gave a theory very similar to that given by Darwin was

Or

Co-worker of Darwin was

A. Wallace

B. Mendel

C. Bateson

D. Lamarck

Answer: A

Watch Video Solution

97. Given : 1 = Natural selection , 2 = Variations and their inheritance , 3 = Survival of the fittest , 4 = struggle for existence

According the Darwinism, which of the following represents the correct squence of events in the origin of new species ?

A. 1,2,3,4

B. 2,3,1,4

C. 3,4,1,2,

D. 4,2,3,1

Answer: D

Watch Video Solution

98. Who gave principle that man tends to multiply by geometrical progression then food supply?

A. Malthus

B. Darwin

C. Haldon

D. Gandhi

Answer: A

Watch Video Solution

99. For evolution,the most important requirement is :

A. adaptation of acquired characters

B. Variation

C. natural selection

D. development anomaly

Answer: B

Watch Video Solution

100. The book "Descent of Man and selection in relation to sex" was written by

A. Robert Broom

B. Lamarck and Darwin

C. Charles Darwin

D. lamarck

Answer: D

Watch Video Solution

101. Replica plating experiment was conducted by

A. Joshua Lederberg

B. R.A.Fisher

C. Esther Lederberg

D. (1) and (3)

Answer: D

Watch Video Solution

102. Which of these was most influential in formulation of Natural selection Theory by Darwin?

A. Malthus essay on population

B. Inheritance of acquired characters

C. Mendelian laws of inheritance

D. Struggle for existence

Answer: A

Watch Video Solution

103. The most accepted and recent theory of organic evolution is :

A. Lamarck's theory of inheritance of acquired characters

B. Darwin Wallace theory of natural selection

C. Hugo de Vries mutation theory

D. Synthetic theory (Neo-Darwinism)

Answer: D

Watch Video Solution

104. According to the Neo-Darwinian theory, which of the following is responsible for the origin of new species

A. (a) Mutations

B. (b) Useful Variations

C. (c) Mutations together with natural selection

D. (d) Hybridization

Answer: C

Watch Video Solution

105. Industrial meanism in moths was originally studied by

A. Kettlewell

B. Fisher and Ford

C. Darwin

D. Lamarck

Answer: C

Watch Video Solution

106. Darwin explained artifical selection by taking example of

A. Dogs

B. Pigeons

C. Cats

D. Giraffe

Answer: B

Watch Video Solution

107. Initiating force of evolution is

A. (a) natural selection

B. (b) mutation

C. (c) adaptation

D. (d) none of these

Answer: B

Watch Video Solution

108. Which is a correct match?

A. Darlington-DNA replication

B. Mendel-mutation

C. Morgan-father of genetics

D. Hugo de vries-Oenothera lamarckiana

Answer: D

Watch Video Solution

109. A child has a single kidney since birth. This variation is

A. positive meristic

B. negative meristic

C. substantive

D. blastogenic

Answer: B

Watch Video Solution

110. Which law of evolution states that "Warmblooded" mammals of hot and humid areas have abundant melanin pigment

A. Dollo's Law

B. Gloger's Law

C. Cope's Law

D. Gause's Law

Answer: B

Watch Video Solution

111. Genetic drift is the elimination of

A. individuals

B. chromosomes

C. species

D. genes of some original characteristics of a species due to epidemics

Answer: D

Watch Video Solution

112. Reproductive isolation results in

A. differentiation of species

B. evolutionary divergence

C. maintenance of a species

D. extermination of a species

Answer: B

Watch Video Solution

113. Question: Instant speciation can occur by

A. a) intraspecific hybridization

B. b) interspecific hybridization

C. c) polyploidy

D. d) both (2) and (3)

Answer: C

Watch Video Solution

114. Appearance of DDT-resistant mosquitoes is an instance of

A. parallel evolution

B. convergent evolution

C. current evolution

D. divergent evolution

Answer: C

Watch Video Solution

115. A new factor in the modern synthetic theory of organic evolution is

A. sexual reproduction

B. mutation

C. isolation

D. natural selection

Answer: C

Watch Video Solution

116. Some organisms resemble other organisms and thus escape from enemies. This phenomenon is known as :

A. homology

B. variation

C. analogy

D. mimicry

Answer: D

Watch Video Solution

117. The greatest evolutionary change enabling the land vertebrates to be completely free from water , was the development of

A. four legs

B. lungs

C. shelled eggs and internal fertilization

D. four chambered heart

Answer: C

Watch Video Solution

118. Mule is a hybrid, which of the following statements is correct?

A. a) Mule is not a species

B. b) Mule is a new species

C. c) Horse and ass are two populations

D. d) Mule represents a common ancestor of horse and ass

Answer: C

Watch Video Solution

119. A species is a collection of demes. The deme is a group of

A. a) genes

B. b) individuals

C. c) chromosomes

D. d) population with a common gene pool

Answer: D

Watch Video Solution

120. In sympatric speciation

A. (a) Part of the population becomes geographically isolates from main population

B. (b) small segment of the original population becomes isolated reproductively

C. (c) migration of members of a species from one to other population takes place

D. (d) hybridization occurs

Answer: B

Watch Video Solution

121. Allopatric speciation is due to

A. mutations

B. geographical separation of populations

C. migration of members of a species from one to other population

D. hybridization between closely related species

Answer: A

Watch Video Solution

122. Survival of Fittest' was used by

A. a) Charles Darwin

B. b) Herbert Spencer

C. c) Jean Baptiste Lamarck

D. d) Hugo de Vries

Answer: C

Watch Video Solution

123. Light coloured Peppered Moth/Biston betularia gets changed to its darker carbonaria variety due to

A. translocation of block of genes in response of heavy carbons

B. deletion of gene segment due to industrial pollution

C. mutation of single mendelian gene for survival in smoke laden industrial environment

D. industrial carbon deposited on wings

Answer: B

Watch Video Solution

124. Closely related, morphologically similar reproductively isolated sympatric populations are designated as

A. Clones

B. Clines

C. Demes

D. Sibling species

Answer: A

Watch Video Solution

125. The presence of vestigial organs in man supports :

A. natural selection

B. Germplasm theory

C. Evolution but not Lamarck's theory

D. Synthetic theory

Answer: D

Watch Video Solution

126. Animals living in colder region have shorter tail and ears as compared to the animals living in warmer regions. This phenomenon is called

A. Allen's law

B. Cope's law

C. Bergmann's law

D. Dollo's law

Answer: A

Watch Video Solution

127. Which one of the following scientists is not related with organic evolution ?

A. (a) T.R.Malthus

B. (b) Erasmus Darwin

C. (c) Darlington

D. (d) Charles Darwin

Answer: B

Watch Video Solution

128. Who gave the 'Theory of pangenesis'

Or

Who is related with 'Galapagos Island'

A. (a) Correns

B. (b) Mendel

C. (c) Hugo de Vries

D. (d) Charles Darwin

Answer: B

Watch Video Solution

129. Who wrote the book 'Genetics and Origin of Species' ?

A. Devis

B. Dobzhansky

C. Julian Huxley

D. Fisher

Answer: C

Watch Video Solution

130. The theory which explains the origin of life and is based upon experiments

A. (a) chemical theory

B. (b) catastrophism

C. (c) abiogenesis

D. (d) biogenesis

Answer: B

Watch Video Solution

131. Darwin's finches show one of the following aspects of evolution.

A. Biogeographic evidence

B. Industrial melanism

C. Biochemical evidence

D. Embryological evidence

Answer: A

Watch Video Solution

132. The age of evolution of man is measured by

A. observing by electron microscope

B. chemical reaction

C. C-14 radiocarbon dating

D. ultraviolet radiations

Answer: C

Watch Video Solution

133. Wallace's line passes between

A. Sumatra and Java

B. Borneo and Celebes

C. Timor and New Guinea

D. Bali and Lombok

Answer: B

Watch Video Solution

134. The origin of angiosperm took place during

A. mesozoic era

B. coenozoic era

C. archeozoic era

D. proterozoic era

Answer: A

Watch Video Solution

135. Mutation cannot explain

A. mimicry

B. industrial melanism

C. connecting link

D. living fossils

Answer: D

Watch Video Solution

136. Tasmanian wolf is a marsupial while wolf is a placental mammal. This shows :

A. convergent evolution

B. divergent evolution

C. parallelism

D. inheritance of acquired characters

Answer: A

Watch Video Solution

137. In which condition the gene ratio remains constant for any species ?

A. sexual selection

B. rendom mating

C. mutation

D. gene flow

Answer: B

Watch Video Solution

138. Two different species cannot live for long duration in the same niche or habitat. This law is

A. Allen's law

B. Gause's law

C. Competitive exclusion principle

D. Weiseman's theory

Answer: B

Watch Video Solution

139. Cause of mimicry is

A. attack (Offence)

B. Protection (Defence)

C. both (1) and (2)

D. isolation

Answer: C

Watch Video Solution

140. Animals living in colder region have shorter tail and ears as compared to the animals living in warmer regions. This phenomenon is called

A. Allen's law

B. Jordan's law

C. Dollo's law

D. Gloger's law

Answer: B

Watch Video Solution

141. The formula of genetic drift that occurs in small isolated population is

A. $GD \propto \frac{\sqrt{pn}}{q}$

B. $GD \propto \frac{\sqrt{pq}}{n}$

C. $GD \propto \frac{\sqrt{n}}{pq}$

D. $GD \propto \frac{\sqrt{pn}}{p}$

Answer: B

Watch Video Solution

142. The evolution resulting in the formation of new species is known as

A. microevolution

B. macroevolution

C. megaevolution

D. (1) and (2)

Answer: B

Watch Video Solution

143. All the finches on the Galapagos islands are

A. completely unrelated

B. descended from a common ancestor

C. in competition with one another due to feeding seeds

D. both (2) and (3)

Answer: B

Watch Video Solution

144. Which one of the following considered to be ancestor of all other?

A. Cabbage

B. Cauliflower

C. Kohlrabi

D. Colewort

Answer: D

Watch Video Solution

145. Reason of fast speciation in present day crop plant is :

A. mutation

B. isolation

C. polyploidy

D. sexusl reproduction

Answer: C

Watch Video Solution

146. Parasites show

A. progressive evolution

B. speciation

C. retrogressive evolution

D. coevolution

Answer: C

Watch Video Solution

147. When a primitive bacterium is exposed to oxygen

A. it dies

B. it develops chlorophyll

C. it produces methane ozone

D. it works faster

Answer: A

Watch Video Solution

148. Which of the following evolved first?

A. Coacervates

B. Viroids

C. Cyanobacteria

D. Mycoplasma

Answer: A

Watch Video Solution

149. Which of the following is formed from proteinoids exposed to water , has properties similar to tooday's cells?

A. Liposome

B. Coacervate

C. Microsphere

D. All of these

Answer: C

Watch Video Solution

150. First cell produced on Earth is :

A. metazoa

B. protozoa

C. protobiont

D. none of these

Answer: C

Watch Video Solution

151. Nucleoprotein most probably gave the first sign of

A. (a) life

B. (b) proteins

C. (c) mimicry

D. (d) evolution

Answer: D

Watch Video Solution

152. The correct sequence of the of the substances appeareddurin the course of origin of life on earth was:

A. glucose, amino acids, nucleic acids, proteins

B. ammonia, amino acids, proteins, nucleic acids

C. nucleotides, amino acids, nucleic acids, enzymes

D. amino acids, ammonia, phosphates, nucleic acids

Answer: A

Watch Video Solution

153. Organisms which obtain energy by the oxidation of reduced inorganic compounds are called

A. saprozoic

B. chemoautotrophs

C. photoautotrophs

D. coproheterotrophs

Answer: C

Watch Video Solution

154. Fossils content of the alimentary canal are known as

A. (a) casts

B. (b) trails

C. (c) coprolites

D. (d) impressions

Answer: D

Watch Video Solution

155. Trilobites evolved in

A. silurian

B. cambrian

C. ordovician

D. precambrian

Answer: B

Watch Video Solution

156. The term 'homologous ' was introduced by :

A. Richard Owen

B. Andreas Wagner

C. Leonardo da vinci

D. Alfred Russel Wallace

Answer: B

Watch Video Solution

157. A flying reptile was :

A. Pterosaur

B. Plesiosaur

C. Brontosaurus

D. Ichthyosaur

Answer: B

Watch Video Solution

158. The scientist, who described the birds as glorifies reptiles was :

A. Romer

B. Huxley

C. Mendel

D. Robert Hooke

Answer: D

Watch Video Solution

159. The first mammal appeared in :

A. jurassic period

B. triassic period

C. permian period

D. cretaceous period

Answer: B

Watch Video Solution

160. Birth place of horse was :

A. Africa

B. Australia

C. New Zealand

D. North America

Answer: C

Watch Video Solution

161. Mammoths were the extinct :

A. camels

B. horses

C. dinosaurs

D. elephants

Answer: B

Watch Video Solution

162. Hoofed animals like horse originated in :

A. Eocene epoch

B. Oligocene epoch

C. Miocene epoch

D. Pleistocene epoch

Answer: A

Watch Video Solution

163. Hyracotherium refers to the ancestral :

A. ape

B. man

C. horse

D. elephant

Answer: B

Watch Video Solution

164. Neo-Darwinism is

A. population theory

B. natural selection theory

C. modern mutation theory

D. modern synthetic theory

Answer: B

Watch Video Solution

165. Discovery of which of the following in 1980 predicted the existence of RNA world during early stage in evolution ?

A. RNA is not found in all cells

B. RNA has enzymatic properties

C. In some viruses RNA is genetic material

D. m-RNA, t-RNA and r-RNA synthesize proteins

Answer: D

Watch Video Solution

166. Total collection of genes at any time in a population is

Or

The sum total of all the genes in a population is called

A. genome

B. gene pool

C. germplasm

D. gene bank

Answer: D

Watch Video Solution

167. Genetic drift operates in :

A. large isolated population

B. small isolated population

C. fast reproductive population

D. slow reproductive population

Answer: D

Watch Video Solution

168. "Differential reproduction" is just another way of saying :

A. variation

B. mutation

C. genetic drift

D. natural selection

Answer: C

Watch Video Solution

169. The concept of "Biological species " was proposed by :

A. Darwin

B. Mayr

C. von Bear

D. Linnaeus

Answer: C

Watch Video Solution

170. The universe is about..... Billion year old

A. 13.8

B. 10

C. 20

D. 25

Answer: D

Watch Video Solution

171. Huge clusters of galaxies comprise the

A. (a) solar system

B. (b) universe

C. (c) sun

D. (d) asteriods

Answer: A

Watch Video Solution

172. Big Bang theory explains the origin of

A. (a) universe

B. (b) solar system

C. (c) earth

D. (d) stars

Answer: A

Watch Video Solution

173. Which of the following formed sometime later

A. oxygen and hydrogen

B. hydrogen and helium

C. carbon dioxide and oxygen

D. methane and hydrogen

Answer: C

Watch Video Solution

174. Oxygen combined with ammonia and methane to form

A. water and carbon dioxide

B. water carbon dioxide and other

C. carbon dioxide and carbon nonoxide

D. water, hydrogen and cyanide

Answer: D

Watch Video Solution

175. In 1953, S.L. miller, an American scientist, created electric discharge in closed flask containing which gases at $800^{\circ} C$.

A. Fatty acids

B. Proteins

C. Carbohydrates

D. Amino acids

Answer: D

Watch Video Solution

176. In simimlar experiments like Miller's experiment, which products were obtained?

A. Sugars

B. Nitrogen bases

C. Pigments and fats

D. All the above

Answer: A

Watch Video Solution

177. The first non-ceelular form of life could have originated ___ bilion years back

A. 4

B. 5

C. 6

D. 3

Answer: D

Watch Video Solution

178. Which one of the following amino-acids was not found to be synthesized in Miller's experiment

A. Glycine

B. Aspartic aci

C. Glutamic acid

D. Alanine

Answer: B

Watch Video Solution

179. Which cannot be explained by Lamarckism ?

A. Elongated of neck of giraffe.

B. Loss of tail in human being.

C. Weak progeny of nobel laureate.

D. None of these

Answer: D

Watch Video Solution

180. Major radiation of mammals, birds and pollinating insects took place in which epoch ?

A. (a) Eocene

B. (b) Pliocene

C. (c) Miocene

D. (d) Palaeocene

Answer: C

Watch Video Solution

181. Jurassic period of the Mesozoic era is characterised by

A. (a) gymnosperms are dominant plants and first birds appear

B. (b) radiation of reptiles and origin of mammal like reptiles

C. (c) dinosaurs become extinct and angiosperms appear

D. (d) flowering plants and first dinosaurs appear

Answer: A

Watch Video Solution

182. Hardy-Weinberg principle explains :

A. genetic equilibrium

B. non-random mating

C. evolution force

D. all of these

Answer: A

Watch Video Solution

183. Resemblance between widely different groups due to a common adaptation is

A. parallel evolution

B. divergent evolution

C. convergent evolution

D. retrogressive evolution

Answer: C

Watch Video Solution

184. Which one of the following is not a living fossil

Or

Missing link in evolution is

A. Limulus

B. Peripatus

C. Sphenodon

D. Archaeopteryx

Answer: D

Watch Video Solution

185. Darwin finches are related to which of the following evidences ?

A. Fossils

B. Anatomy

C. Embryology

D. Geographical distribution

Answer: D

Watch Video Solution

186. Arrange the periods of palaeozoic era in ascending order in a geological time scale :

A. Cambrian $\rightarrow$ Ordovician $\rightarrow$ Silurian $\rightarrow$ Devonian $\rightarrow$ Carboniferous $\rightarrow$ Permian

B. Cambrian $\rightarrow$ Devonian $\rightarrow$ Ordovician $\rightarrow$ Silurian $\rightarrow$ Carbovician $\rightarrow$ Permian

C. Cambrian $\rightarrow$ Ordovician $\rightarrow$ Devonian $\rightarrow$ Silurian $\rightarrow$ Carboniferous $\rightarrow$ Permian

D. Silurian $\rightarrow$ Devonian $\rightarrow$ Cambrian $\rightarrow$ Ordovician $\rightarrow$ Permian $\rightarrow$ Carboniferous

Answer: A

Watch Video Solution

187. Industrial melanism as observed in peppered moth proves that

A. the melanic form of the moth has no selective advantage over lighter form in industrial area.

B. the higher form moth has no selective advantage either in polluted industrial area or non-polluted area.

C. melanism is a pollution- generated feature.

D. the true black melanic form arise by recurring random random mutation.

Answer: D

Watch Video Solution

188. Plants and animals of Galapagos islands resemble most closely to plants and animals of

A. North America

B. South America

C. North Australia

D. South Africa

Answer: B

Watch Video Solution

189. Change of frequency of alleles in a population results in evolution is proposed in :

A. de vries theory

B. Darwin's theory

C. Lamarck's theory

D. Hardy-Weinberg principle

Answer: D

Watch Video Solution

190. Which of the following defines Hardy-Weinberg's law?

A. $p^2 + 2pq + q^2 = 0$

B. $q^2 + p^2 + 2pq = 0$

C. $p^2 + 2pq + q^2 = 1$

D. $p^2 + 3pq + q^2 = 1$

Answer: C

Watch Video Solution

191. Hardy-Weinberg equilibrium is known to be affected by gene flow, genetic drift, mutation, genetic recombination and

A. saltation

B. evolution

C. limiting factors

D. over production

Answer: D

Watch Video Solution

192. An evolutionary process giving rise to new species adapted to new habitats and ways of life is called

A. adaptation

B. microevolution

C. adaptive radiation

D. convergent evolution

Answer: C

Watch Video Solution

193. Higher frequency of melanie British moths and DDT resistance in mosquitoes are cited as examples for :

A. Genetic drift

B. Point mutation

C. natural selection

D. Arrival of the first

Answer: C

Watch Video Solution

194. Transfer of genes from one gene pool to another is called :

A. gene flow

B. mutation

C. speciation

D. genetic drift

Answer: A

Watch Video Solution

195. Whose bicentenary is the year 2009

A. Darwin

B. Edward Jenner

C. Stanley Miller

D. T.H. Morgan

Answer: A

Watch Video Solution

196. Darwinism explains all the following except

A. offspring with bette traits that overcome competition are best suited for the environment

B. variations are inherited from parents to offspring through genes

C. within each species, there are variations

D. organisms tend to produce more number of offspring than can survive

Answer: B

Watch Video Solution

197. Which one of the following was not given by Darwin's theory of evolution

A. Struggle for existence

B. Over production

C. natural selection

D. Genetic drift

Answer: D

Watch Video Solution

198. mayr's biological concept of species is mainly based on

A. morphological feature

B. morphology and method reproduction

C. method of reproduction only

D. reproductive isolation

Answer: D

Watch Video Solution

199. Darwin could not properly explain the theory of evolution due to lack of

A. evidences

B. variations

C. speciation

D. genetics

Answer: D

Watch Video Solution

200. In the case of peppered moth (Biston betularia) the black-coloured form became dominant over the light-coloured form in England during industrial revolution. This is an example of

A. Protective mimicry

B. Inheritance of darker colour character acquired due to the darker environment

C. Natural selection whereby the darker forms were selected

D. Appearance of the darker coloured individuals due to very poor sunlight

Answer: C

Watch Video Solution

201. Same species found in different geographical areas are called :

A. Sibling

B. Sympatric

C. Allopatric

D. Taxonomic

Answer: B

Watch Video Solution

202. Phylogeny refers to

A. A group of phyla

B. Life history of plants

C. Genetics of animals

D. Evolutionary history of species from its ancestors

Answer: D

Watch Video Solution

203. A marine dinosaur is

A. Pelycosaur

B. Tyrannosaurus

C. Ichthyosaur

D. Pterosaur

Answer: C

Watch Video Solution

204. The major cause of evolution of genes and protein is

A. Point mutation

B. chromosomal aberration

C. sexual reproduction

D. gene duplication and divergence

Answer: A

Watch Video Solution

205. In the early earth, water and CO_2 were produced by the combination of O_2 with

A. ammonia and methane

B. hydrogen

C. organic matter

D. sulphates and nitrates

Answer: A

Watch Video Solution

206. Given below are four statements (A-D) each with one or two blanks. Select the option which correctly fills up the blanks in two statements.

(A) Wings of butterfly and birds look alike and are the results of i) --- evolution.

(B) Miller showed that $CH_4, H_2, NH_{---(3)}$ and i --when exposed to electric discharge in a flask resulted in formation of ii

(C) Vermiform appendix is a i --organ and an ii-- evidence of evolution.

(D) According to Darwin, evolution took place due to i--- and ii --or the fittest.

A. (D)-(i) Small variation, (ii) Survival,

(A)- (i) Convergent

B. (A)-(i) Convergent,

(B)-(i) Oxygen, (ii) Nucleosides

C. (B) - (i) Water vapour, (ii) Amino acids

(C) - (i) Vestigial, (ii) Anatomical

D. (C) - (i) Vestigial, (ii) Anatomical

(D) - (i) Mutation, (ii) Multiplication

Answer: A

Watch Video Solution

207. The most apparent change during the evolutionary history of Homo-sapients is traced in

A. Loss of body hair

B. Walking upright

C. Shortening of the jaws

D. Remerkable increase in the brain size

Answer: D

Watch Video Solution

208. Darwin's finches were a good example of

A. convergent evolution

B. industrial melanism

C. connecting link

D. adaptive radiation

Answer: D

Watch Video Solution

209. Cro-Magnon people were

A. Homo sapiens sapiens

B. Homo sapiens neanderthalensis

C. Homo erectus

D. Homo habilis

Answer: A

Watch Video Solution

210. In evolution of horse, two most important anatomical and morphological changes brought about are

A. Limbs and tail

B. Limbs and height

C. Limbs and teeth

D. Teeth and tail

Answer: C

Watch Video Solution

211. The primitive atmosphere of earth contained water vapours, hydrogen, ammonia and

A. CO_2

B. Oxygen

C. Nitrogen

D. Methane

Answer: D

Watch Video Solution

212. Homologous structures are a result of

A. convergent evolution

B. divergent evolution

C. genetic drift

D. artificial selection

Answer: B

Watch Video Solution

213. Which was the biggest land dinosaur ?

A. Protoceratops

B. Camptosaurus

C. Tyrannosaurus rex

D. Ichthyosaur

Answer: C

Watch Video Solution

214. The brain capacityof Homo erectus was about

A. 650-800 c.c.

B. 900 c.c.

C. 1400 c.c.

D. none of the above

Answer: B

Watch Video Solution

215. which of the following is not considered as a mutagen ?

A. UV radiation

B. nuclear reaction

C. 2-aminopurine

D. lower temperature

Answer: D

Watch Video Solution

216. Polyploid derived from two different species is called :

A. autopolyploid

B. triploid

C. allopolyploid

D. monoploid

Answer: C

Watch Video Solution

217. The important gas which was absent during the origin of life on Earth:

A. oxygen gas

B. hydrogen gas

C. nitrogen gas

D. carbon dioxide gas

Answer: A

Watch Video Solution

218. Maximum survival and reproductive capacity shown by a population under optimal environmental conditions is called:

A. carrying capacity

B. natality

C. biotic potential

D. vitality

Answer: C

Watch Video Solution

219. Mutations can be induced with

A. infra red radiations

B. IAA

C. ethylene

D. gamma radiations

Answer: D

Watch Video Solution

220. "Good ozone" is found in:

A. mesosphere

B. troposphere

C. stratosphere

D. ionosphere

Answer: C

Watch Video Solution

221. Which one among the following is an example for homology ?

A. Eye of octopus and mammals

B. Tuber of sweet potato and potato

C. Wings of butterfly and dolphins

D. Thorn and tendrils of Bougainvillea and Cucurbita

Answer: D

Watch Video Solution

222. Who proposed that the first form of life could have come from pre-existing non-living organic molecules ?

A. S.L. Miller

B. Oparin & Haldane

C. Charles Darwin

D. Alfred Wallace

Answer: B

Watch Video Solution

223. Lamarckism cannot explain

A. webbed toes in aquatic birds

B. weak muscles in the son of a wrestler

C. long narrow and limbless body of snakes

D. heterophylly

Answer: B

Watch Video Solution

224. Single step large mutation leading to speciation is also called

A. Founder's effect

B. Saltation

C. branching descent

D. natural selection

Answer: B

Watch Video Solution

225. Tendrils in plants are an example of

A. convergent evolution

B. radiation

C. divergent evolution

D. co-evolution

Answer: C

Watch Video Solution

226. Which one is considered the first biological catalyst when life originated on earth ?

A. RNA

B. DNA

C. Protein

D. Lipid

Answer: A

Watch Video Solution

227. The period of fishes is

A. Jurrasic

B. Devonian

C. Cretaceous

D. Silurian

Answer: B

Watch Video Solution

228. Analogous structures are a result of

A. Divergent evolution

B. Convergent evolution

C. Artificial selection

D. Genetic drift

Answer: B

Watch Video Solution

229. Which one of the following statements is correct?

Watch Video Solution

230. In an area where DDT had been used extensively, the population of birds declined significantly because:

A. birds stopped laying eggs

B. earthworms in the area got eradicated

C. cobras were feeding exclusively on birds

D. many of the birds eggs laid, did not hatch

Answer: D

Watch Video Solution

231. Which one of the following is a wrong statement?

A. Most of the forests have been lost in tropical areas

B. Ozone in upper part of atmosphere is harmful to animals

C. Greenhouse effect is a natural phenomenon

D. Eutrophication is a natural phenomenon in freshwater bodies

Answer: B

Watch Video Solution

232. Evolution of different species in a given area starting from a point and spreadig to other geographical areas is known as

A. adaptive radiation

B. natural selection

C. migration

D. divergent evolution

Answer: A

Watch Video Solution

233. What was the most significant trend in the evolution of modern man (Homo sapiens) from his ancestors?

A. Binocular vision

B. Increasing cranial capacity

C. Upright posture

D. Shortening of jaws

Answer: B

Watch Video Solution

234. The idea of mutations was brought forth by

A. Hardy Weinberg, who worked on allele frequencies in a population

B. Charles Darwin, who observed a wide variety of organisms during sea voyaga

C. Hugo de Vries, who worked on evening primrose

D. Gregor Mendel, who worked on pisumsativum

Answer: C

Watch Video Solution

235. Choose the correct option(s)

A. B alone is correct

B. D alone if correct

C. A and D alone are coorect

D. A and C alone are correct

Answer: D

Watch Video Solution

236. Match column I with column II and select the correct option from the given codes.

Column I	Column II
Saltation	(i)Darwin
Formation of life was perceded by chemical evolution	(ii)Louis pasteur
Reproductive fitness	(iii)de Vries
Reproductive fitness pre-existing life	(iv)Oparin and Hal

A. i-C, ii-A, iii-B, iv-D

B. i-D, ii-C, iii-B, iv-A

C. i-C, ii-D, iii-A, iv-B

D. i-B, ii-C, iii-A, iv-D

Answer: A

Watch Video Solution

237. Which one of these was a flying dinosaur

A. Triceratops

B. Tyrannosaurus

C. Stegosaurus

D. Pteranodon

Answer: D

Watch Video Solution

238. Sickle-cell anaemia is caused due to the substitution of :

A. Valine by glutamic acid at sixth position of alpha chain of heamoglobin

B. Valine by glutamic acid at sicth position of beta chain of haemoglobin

C. glutamic acid by valine at sixth position of alpha chain of haemoglobin

D. glutamic acid by valine at sixth position of deta chain of haemoglobin

Answer: D

Watch Video Solution

239. Which of the following corresponds to mutagens

A. Chemicals and radiations which cause changes in the genetic material of a cell

B. Various archaebacteria that produce methane

C. Chemicals which react with ozone molecules and destroy them

D. RNA molecules that infect plant and cause diseases

Answer: A

Watch Video Solution

240. The idea of mutations was brought forth by

A. Hugo de vries, who worked on evening primrose

B. Gregor Mendel, who worked on pisum sativum

C. Hardy Weinberg, who worked on allele frequencies in a population

D. Charles Darwin, who observed a wide variety of organisms during sea voyage

Answer: A

Watch Video Solution

241. Which of the following is a vestigial structure in man ?

A. Caecum

B. Pinna of ear

C. Wisdom tooth

D. Muscles of glottis

Answer: C

Watch Video Solution

242. Which of the following statements is incorrect?

A. Wings of insects and bats are homologous

B. Wings of insects and bats are analogous

C. Wings of bats and birds are homologous

D. Wings of insects and birds are analogous

Answer: A

Watch Video Solution

243. According of Darwin, the organic evolution is due to

A. Competition within closely ralated species

B. Reduced feeding efficiency in one species due to the presence of interfering species.

C. Intraspecific competition

D. Interspecific competition

Answer: A

Watch Video Solution

244. The tendency of population to remain in genetic equilibrium may be disturbed by

A. lack of mutation

B. lack of random mating

C. random mating

D. lack of migration

Answer: B

Watch Video Solution

245. Variation in gene frequencies within populations can occur by chance rather than by natural selection. This is referred to as

A. Random mating

B. Genetic load

C. Genetic flow

D. Genetic drift

Answer: D

Watch Video Solution

246. The process by which organisms with different evolutionary history evolve similar phenotypic adaptations in response to a common environmental challenge is called :

A. None-random evolution

B. Adaptive radiation

C. Natural selection

D. convergent evolution

Answer: D

Watch Video Solution

247. The eye of octopus and eye of cat show different patterns of structure, yet they perform similar function. This is an example of

A. Analogous organs that have evolved due to convergent evolution.

B. Analogous organs that have evolved due to divergent evolution.

C. Homologous organs that have evolved due to convergent evolution.

D. Homologous organs that have evolved due to divergent evolution.

Answer: A

Watch Video Solution

248. Which one of the following are analogous structures

A. Flippers of Dolphin and Legs of Horse

B. Wings of Bat and wings of Pigeon

C. Gills of Prawn and Lungs of Man

D. Thorns of Bougainvillea and Tendrils of Cucurbita

Answer: B::C

Watch Video Solution

249. Forelimbs of cat, lizard used in walking, forelimbs of whale used in swimming and forelimbs of bats used in flying are an example of

A. convergent evolution

B. Analogous organs

C. adaptive radiation

D. Homologous organs

Answer: D

Watch Video Solution

250. Which is the most common mechanism of genetic varisation in the poplulation of a sexually-reproducing organism

A. Chromosomal aberrations

B. Genetic drift

C. Recombination

D. Transduction

Answer: C

Watch Video Solution

251. A population will not exist in Hardly-Weinberg equilbrium if

A. there are no mutation

B. there is no migration

C. the population is large

D. individuals mate selectively

Answer: D

Watch Video Solution

252. The wings of a bird and the wings of an insect are

A. homologous structures and represent divergent evolution

B. analogous structures and represent convergent evolution

C. phylogenetic structures and represent divergent evolution

D. homologous structures and represent convergent evolution

Answer: B

Watch Video Solution

253. Industrial melanism is an example of

A. Neo Darwinism

B. Natural selection

C. Mutation

D. Neo Lamarckism

Answer: B

Watch Video Solution

254. Which of the following structures is homologus to the wing of a bird?

A. Wing of a Moth

B. Hind limb of Rabbit

C. Flipper of Whale

D. Dorsal fin of a Shark

Answer: C

Watch Video Solution

255. Following are the two statements regarding the origin of life :

A. The earliest organisms that appeared on the earth were non-green and presumably anaerobes.

B. The first autotrophic organisms were the chemoautotrophs that never relesed oxygen.

Of the above statements which one of the following options is correct ?

A. (ii) is correct but (i) is false

B. Both (i) and (ii) are correct

C. Both (i) and (ii) are false

D. (i) is correct but (ii) is false

Answer: B

Watch Video Solution

256. Analogous structures are a result of

A. convergent evolution

B. Shared ancestry

C. Stabilizing selection

D. divergent evolution

Answer: A

Watch Video Solution

257. In 1863 T.A Huxley mentioned in his book "Man's Place in Nature" that our closest relatives are

A. old world Monkeys

B. apes

C. new World Monkeys

D. prosimians

Answer: B

Watch Video Solution

258. In 1871, Charles Darwin described in his book "The Descent of Man" that

A. monkeys and apes had a common ancestor

B. apes and man had a common ancestor

C. prosimians and simians had common ancestor

D. monkey, apes and men had common ancestor

Answer: D

Watch Video Solution

259. Caroleus Linnaeus, the Father of Taxonomy placed man among the

A. monkeys

B. apes

C. monkeys and Apes

D. prosimians

Answer: C

Watch Video Solution

260. The earliest site where human civilization and crop cultivation started was presumably:

A. around capspian and mediterranean seas

B. around river Nile

C. chinese river valley

D. All of the above

Answer: A

Watch Video Solution

261. Proconsul (Dryopithecus africanus) was discovered East Africa by

A. Mayer

B. Raymond Dart

C. Leakey

D. Lewis

Answer: C

Watch Video Solution

262. Sivapithecus is another fossil ape from Sivalik hills of India. It was like that of

A. Ramapithecus

B. Dryopithecus

C. Australopithecus

D. Homo habilis

Answer: B

Watch Video Solution

263. Dryopithecus existed in miocene and gave rise to

A. Australopithecus

B. Ramapithecus

C. Homo erectus

D. Homo sapiens neanderthalensis

Answer: B

Watch Video Solution

264. Name given to fossil homind of shivalik hills in India is

A. Ramapithecus

B. Australopithecus

C. Pithecanthropus

D. both A and B

Answer: A

Watch Video Solution

265. The earliest or first fossil man is

A. Homo habilis

B. Homo erectus

C. Australopithecus

D. Ramapithecus

Answer: D

Watch Video Solution

266. Fossils of Ramapithecus were first discovered by

A. Dubois

B. Ramond Dart

C. Edward Lewis

D. J.K. Fuhlort

Answer: C

Watch Video Solution

267. Fossils of Kenyapithecus were discovered by

A. Robert Broom

B. Prof. Raymond Dart

C. L.S.B. Leakey

D. Mary Leakey

Answer: C

Watch Video Solution

268. Fossils of kenyapithecus was found in kenya and Africa, which was similar to

A. Sivapithecus

B. Ramapithecus

C. Sinanthropus

D. Homo sapiens

Answer: B

Watch Video Solution

269. Which one of the following ancestors of man first time showed bipedal movement?

A. Cro-Magnon

B. Australopithecus

C. Java ape man

D. Peking man

Answer: B

Watch Video Solution

270. The first fossil of Australopithecus was discovered in

A. Arthur Keith

B. E. Dubois

C. Leakey

D. Raymond Dart

Answer: D

Watch Video Solution

271. Nutritionally Australopithecus was

A. carnivorous

B. omnivorous

C. herbivorous

D. none of these

Answer: C

Watch Video Solution

272. Australopithecus africanus, the africa apeman, gave rise to

A. Homo habilis

B. Homo erectus

C. Homo sapiens

D. Homo sapiens sapiens

Answer: A

Watch Video Solution

273. The cranial capacity of Australopithecus was about 500 cc. Australopithecus existed in

A. miocene

B. Pliocene

C. pleistocene

D. both pliocene and pleistocene

Answer: D

Watch Video Solution

274. Brain capacity of Homo habilis was :

A. 500 to 600 CC

B. 680 to 720 CC

C. 1200 to 1400 CC

D. 1500 to 1600

Answer: B

Watch Video Solution

275. The cranial capacity of Homo habilis was about 700 cc. Who discovered its fossils and called Homo habilis as "handy man"?

A. Robert Brown

B. Mary and Louis Leakey

C. Dubois

D. Mayer

Answer: B

Watch Video Solution

276. Homo habilis originated in

A. miocene

B. oligocene

C. pleistocene

D. holocene

Answer: C

Watch Video Solution

277. Homo habilis gave rise to

A. Neanderthal man

B. Homo erectus

C. Homo sapiens fossilis

D. Homo sapiens

Answer: B

Watch Video Solution

278. Java ape man was named by Dubois as

A. Pithecanthropus rectus

B. Homo erectus

C. Homo erectus erectus

D. none of the above

Answer: A

Watch Video Solution

279. Java man and Peking man were

A. carnivorous

B. herbivorous

C. cannibal

D. omnivorous and cannibal

Answer: D

Watch Video Solution

280. Homo erectus is the zoological name of

A. Java & Peking men

B. African man

C. Peking man

D. Java man

Answer: A

Watch Video Solution

281. In which of the, the cranial cavity was smallest ?

A. Cro-Magnon

B. Neanderthal

C. Peking man

D. Java ape-man

Answer: D

Watch Video Solution

282. Homo erectus differed from Cro-Magnon Man in

A. having protruded jaws

B. having receding jaws

C. being able to draw pictures of animals

D. being able to make well- fromed tools and weapons

Answer: A

Watch Video Solution

283. Fire was first used for protection and cooking by

A. Java ape man

B. Neanderthal man

C. Cro-Magnon man

D. Peking Man

Answer: A

Watch Video Solution

284. The noticeable difference of Peking man from Java man was its

A. large cranial cavity

B. small cranial cavity

C. longer arms

D. longer legs

Answer: A

Watch Video Solution

285. The cranial capacity of Java ape man was about

A. 1450 cc

B. 900 cc

C. 1660 cc

D. 1075 cc.

Answer: B

Watch Video Solution

286. Java ape man is considered to have existed in

A. Java only

B. China only

C. Africa only

D. Java, China and Africa

Answer: D

Watch Video Solution

287. Fossils of Peking man were found from caves near peking in china by Davidson Black. He named them

A. Homo erectus pekinensis

B. Sinathropus pekinensis

C. Homo erectus

D. Homo erectus erectus

Answer: B

Watch Video Solution

288. Fossils of Peking man were renamed Homo erectus pekinensis by

A. Dubois

B. Mayr

C. Louis Leakey

D. Fuhlrott

Answer: B

Watch Video Solution

289. Peking man was slightly shorter, little lighter and weaker than

A. Sivapithecus

B. Ramapithecus

C. Kenyapithecus

D. Java man

Answer: D

Watch Video Solution

290. Among the human ancestors the brain size was more than 1000 cc in:

A. Homo erectus

B. Ramapithecus

C. Homo habilis

D. Homo neandrthalensis

Answer: D

Watch Video Solution

291. Cranial capacity of peking man was

A. 700 cc

B. 14 cc

C. 1075 cc

D. 16 cc

Answer: C

Watch Video Solution

292. Ancestor of man who first stood erect was :

A. Java man

B. Australopithecus

C. Peking man

D. Cro-Magnon man

Answer: A

Watch Video Solution

293. C. Fuhlrott (1856) made an important discovery in evolution and he discovered the first human fossil of

A. Neanderthal man

B. Cro-Magnon man

C. Classification of man

D. Characters of modern apes

Answer: A

Watch Video Solution

294. Neanderthal man:

A. resembled modern man

B. often had a somewhat larger brain than modern man

C. was culturally more advanced than modern man

D. had a much smaller brain than that of modern man

Answer: B

Watch Video Solution

295. Which of these ancestors of modern man presumably lived upon Earth during late Pleistocene?

A. Australopithecus

B. Zinjanthropus

C. Neanderthal man

D. Atlantic man

Answer: C

Watch Video Solution

296. Fossils of Neanderthal were first obtained from Neander Valley by C. Fuhlrott (1856) This valley is in

A. France

B. Australia

C. Germany

D. India

Answer: C

Watch Video Solution

297. The cranial capacity of Neanderthal man was between

A. 1100-1500 cc

B. 1200-1400 cc

C. 1300-1600 cc

D. 1000-1300 cc

Answer: A

Watch Video Solution

298. Which of the following statement is correct about Neanderthal man?

A. He had smaller brain than modern man

B. He could not walk up right

C. He was cave dweller, had humped back and fashioned animal skin to form clothing

D. He did not use fire for illuminating and heating the caves

Answer: C

Watch Video Solution

299. Among the following, the cranial capacity was highest in

A. Java-ape man

B. Neanderthal man

C. Cro-Magnon man

D. Peking man

Answer: C

Watch Video Solution

300. Neanderthal man differs from modern man in

A. Semierect posture

B. Protruding jaws

C. No chin

D. All of these

Answer: D

Watch Video Solution

301. Fossils of Cro-Magnon man were first discovered in 1868 from Magnon rocks by Louis Lartet. These rocks are in

A. Canada

B. Japan

C. France

D. Austria

Answer: C

Watch Video Solution

302. Which of the following fossil men was expert in making tools, weapons and paintings ?

A. Java ape man

B. Peking man

C. Neanderthal man

D. Cro-Magnon man

Answer: D

Watch Video Solution

303. Cranial capacity of Cro-magnon man was :

A. 900 cc

B. 1075 cc

C. 1450 cc

D. 1600 cc

Answer: D

Watch Video Solution

304. The continent where maximum fossils of prehistoric man have been found is

A. Asia

B. Africa

C. Australia

D. America

Answer: B

Watch Video Solution

305. Which ape is found in Indian?

A. Pan

B. Pongo

C. Gorilla

D. Hylobates

Answer: D

Watch Video Solution

306. Which of the following is true for 'Homo sapiens'

A. protruded mouth

B. cranial capacity of 1250 c.c.

C. omnivorous

D. developed chin

Answer: D

Watch Video Solution

307. Character of man which is most significant from evolution point of view

A. foramen magnum shifted forward

B. larger cranial capacity

C. face orthognathous

D. all of them

Answer: D

Watch Video Solution

308. The modern man evolved

A. 10,000 years ago

B. 25,000 years ago

C. 50,000 years ago

D. 2,50,000 years ago

Answer: B

Watch Video Solution

309. Besides fossils, the common ancestry of great apes and man is shown by nearly similar

A. chromosome numer

B. DNA content

C. banding pattern of chromosomes

D. all the above

Answer: D

Watch Video Solution

310. Study of origin and development of humans is called (A) Eugenics (B) Euthenics (C) Ethnology (D) Anthropology

A. Eugenics

B. Euthenics

C. Ethnology

D. Anthropology

Answer: D

Watch Video Solution

311. Which is correct about man ? (A) Man is a social and cultured animal (B) He has opposable thumbs (C) He has foramen magnum below the brain box. (D) All of the above

A. Man is a social and cultured animal

B. He has opposable thumbs

C. He has foramen magnum below the brain box.

D. All of the above

Answer: D

Watch Video Solution

312. Which one is irrelevant to evolution of man?

A. Perfection of hand for tool making

B. Change of diet from hard nuts/roots to soft food

C. Increased ability to communicate or develop community behaviour

D. Loss of tail

Answer: D

Watch Video Solution

313. Correct sequence of stages in evolution of modern Man/Homo sapiens sapiens is

A. Australopithecus, Neanderthal Man, Cro-Magnon Man, Homo erectus, Modern Man

B. Australopithecus, Homo Erectus, Neanderthal Man, Cro-Magnon Man, Modern Man

C. Neanderthal Man, Australopithecus, Cro-Magnon Man, Homo erectus, Modern Man.

D. Homo erectus, Australopithecus, Neanderthal Man, Cro-Magnon Man, Modern Man.

Answer: B

Watch Video Solution

314. Which is the most recent in human evolution?

A. Mesolithic

B. Upper palaeolithic

C. Neolithic

D. Middle Palaeolithic

Answer: C

Watch Video Solution

315. Common origin of man and chimpanzee is best shown by

A. Cranial capacity

B. Binocular vision

C. Chromosomes

D. Dental formula

Answer: C

Watch Video Solution

316. In Homo habilis, 'habilis' refers to

A. Wandering species

B. Ancient man

C. Modern man

D. Tool-maker

Answer: D

Watch Video Solution

317. Cranial capacity is minimum in

A. Chimpanzee

B. Gorilla

C. Rhesus monkey

D. Orangutan

Answer: C

Watch Video Solution

318. Which are not found in India ?

A. New world monkeys

B. Old world monkeys

C. Apes

D. Both (2) and (3)

Answer: A

Watch Video Solution

319. The modern man differs from the apes in:

A. protruding eyes

B. spare body hair

C. wearing of clothes

D. arms shorter than legs

Answer: D

Watch Video Solution

320. Common link between apes and man was

A. Dryopithecus

B. Homo erectus

C. Australopithecus

D. Homo neanderthalensis

Answer: A

Watch Video Solution

321. The hominid fossil 'Lucy' belongs to

A. Australopithecus boisei

B. Australopithecus robustus

C. Australopithecus afarensis

D. Australopithecus africanus

Answer: C

Watch Video Solution

322. 'Taung Child' was discovered by

A. C. Fuhlrott

B. Mac Gregor

C. Raymond Dart

D. Donald Johanson

Answer: C

Watch Video Solution

323. The tailless primate is:

A. Loris

B. Lemur

C. African baboon

D. Spider monkey

Answer: A

Watch Video Solution

324. Which is direct ancestor of Homo sapiens ?

A. Cro-Magnon

B. Pre-Neanderthal

C. Neanderthal

D. None of these

Answer: A

Watch Video Solution

325. The primate which existed 15 mya was

A. Homo habilis

B. Australopithecus

C. Ramapithecus

D. Homo erectus

Answer: C

Watch Video Solution

326. Which one of the following is the most primitive ancestor of man?

A. Homo habilis

B. Australophecus

C. Ramapithecus punjabicus

D. Homo neanderthalensis

Answer: C

Watch Video Solution

327. What was the most significant trend in the evolution of modern man (Homo sapiens) from his ancestors?

A. Shortening of jaws

B. Binocular vision

C. Increasing brain capacity

D. Upright posture

Answer: C

Watch Video Solution

328. The extinct human who lived 100000 to 40000 years ago, in Europe, Aisa and parts of Africa, with short stature, heavy eye brows, retreating fore heads, large jaws with heavy teeth, stocky bodies, a lumbering gait and stooped posture was

A. Homo habilis

B. Neanderthal human

C. Cro-magnan human

D. Ramapithecus

Answer: B

Watch Video Solution

329. Homo erectus evolved during

A. oligocene

B. pliocene

C. pleistocene

D. miocene

Answer: C

Watch Video Solution

330. Genetic drift operates in :

A. small isolated population

B. large isolated population

C. non-reproductive population

D. slow reproductive population

Answer: A

Watch Video Solution

331. The chronological order of human evolution from early to the recent is:

A. Australopithecus $\rightarrow$ Ramapithecus $\rightarrow$ Homo habilis $\rightarrow$ Homo erectus

B. Ramapithecus $\rightarrow$ Australopithecus $\rightarrow$ Homo habilis $\rightarrow$ Homo erectus

C. Ramapithecus $\rightarrow$ Homo habilis $\rightarrow$ Australopithecus $\rightarrow$ Homo erectus

D. Australopithecus $\rightarrow$ Homo habilis $\rightarrow$ Ramapithecus $\rightarrow$ Homo erectus

Answer: B

Watch Video Solution

332. Which of the following is the correct sequence of events in the origin of life

I. Formation of protobionts

II. Synthesis of organic monomers

III. Synthesis of organic polymers

IV. Formation of DNA-based genetic systems

A. I,II,III,IV

B. I,III,II,IV

C. II,III,I,IV

D. II,III,IV,I

Answer: C

Watch Video Solution

333. Artificial selection to obtain cows yielding higher milk output represents

A. (a) Stabilizing selection as it stabilizes a character in the population.

B. (b) Directional selection as it pushes the mean of a character in one direction

C. (c) Disruptive selection as it splits the population into the one yielding higher output and the other lower output

D. (d) Stabilizing followed by disruptive selection as stabilizes the population to produce high yielding cows.

Answer: B

Watch Video Solution

334. The term for similarity in organ structure seen in great diversity is

Or

The similarity of bone structure in the forelimbs of many vertebrates is an example on

A. Adaptive radiation

B. Convergent evolution

C. Analogy

D. Homology

Answer: D

Watch Video Solution