doubtnut
India's Number 1 Education App

BIOLOGY

BOOKS - NAVNEET BIOLOGY (MARATHI ENGLISH)

OUR SKELETAL SYSTEM AND THE SKIN

Question Bank

1.

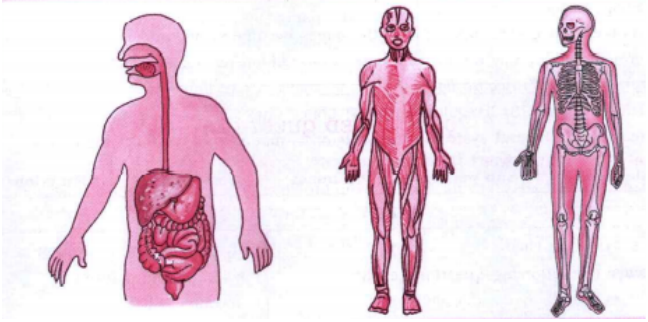

Which organ systems do you see in the figure alongside?

Watch Video Solution

2. Which organ helps us to sense whether something is hot or cold, rough or smooth, etc.?

Watch Video Solution

3. What happens when we walk or play in the hot sun?

Watch Video Solution

4. Observe your skin and the skin of your grandmother, grandfather or any old person in the house. What difference do you notice ?

Watch Video Solution

5. Fill in the blank:The place where two or more bones are connected is called a _____.

Watch Video Solution

6. Fill in the blanks using the correct words given in the brackets :

Cells of the epidermis contain a pigment called _____ .

Watch Video Solution

7. Fill in the blank:_____and _____ are the two layers of the human skin.

Watch Video Solution

8. Fill in the blank: The human skeletal system is divided into_____parts.

Watch Video Solution

9. Fill in the blank: X-rays were discovered by _____.

Watch Video Solution

10. Fill in the blank: _____ imparts the strength to bones.

Watch Video Solution

11. Fill in the blank: Ribs are joined to a flat bone called_____.

Watch Video Solution

12. Fill in the blank: The skin is an important_____ organ of the body.

Watch Video Solution

13. Match the pairs:

* (1) Group 'A'	Group 'B'
(1) Ball and socket joint	(a) Knee
(2) Hinge joint	(b) Wrist
(3) Gliding joint	(c) Shoulder

Watch Video Solution

14. Match the pairs:

Group 'A'	Group 'B'
Axial skeleton	(a) Femur
Appendicular skeleton	(b) Cartilage
Joints	(c) Spinal cord
Vertebrae	(d) Sternum

Watch Video Solution

15. Right or wrong? If wrong, write the correct sentence: Bones are soft.

Watch Video Solution

16. Right or wrong? If wrong, write the correct sentence:

The human skeleton protects the internal organs.

Watch Video Solution

17. Right or wrong? If wrong, write the correct sentence:

All the bones of the body form the skeletal system.

Watch Video Solution

18. Right or wrong? If wrong, write the correct sentence:

The appendicular skeleton is situated

symmetrically along the central vertical axis of the body.

Watch Video Solution

19. Right or wrong? If wrong, write the correct sentence:

Hinge joint moves in a 360° angle.

Watch Video Solution

20. Right or wrong? If wrong, write the correct sentence:

The outermost covering of the body is the skin.

Watch Video Solution

21. The system which gives a definite shape to our body.

A. Excretory system

B. Respiratory system

C. Skeletal system

D. Circulatory system

Answer: C

Watch Video Solution

22. The_____ joint is seen in fingers and toes.

A. Hinge joint

B. Ball and socket joint

C. Immovable joint

D. Gliding joint

Answer: A

Watch Video Solution

23. The layer of skin below the network of blood vessels and nerve fibres is called_____.

A. Epidermis

B. Dermis

C. Subcutaneous layer

D. Glandular layer

Answer: C

Watch Video Solution

24. The main function of sweat is to _____.

A. Reduce the body temperature

B. Keep the skin moist

C. Remove the excess water

D. Making the body hot

Answer: A

Watch Video Solution

25. What are the functions of your skin ?

Watch Video Solution

26. What should you do to keep your bones strong and healthy?

Watch Video Solution

27. What are the functions of the human skeletal system?

Watch Video Solution

28. Which are the various reasons due to which our bones might break ?

Watch Video Solution

29. What are the different types of bones ? How many types are there ?

Watch Video Solution

30. Explain the structure of our skin in short.

Watch Video Solution

31. What will happen if there are no joints in our body.

Watch Video Solution

32. What will happen if there is no melanin pigment in our skin.

Watch Video Solution

33. What will happen if instead of 33 vertebrae in our body we have one single and straight bone.

Watch Video Solution

34. Which colour of the skin will give greater protection from the sun's rays ?

View Text Solution

35. How does sweating help to lower the temperature of the body ?

Watch Video Solution

36. Write short notes: Skull

Watch Video Solution

37. Write short notes : Rib cage

Watch Video Solution

38. Write short notes : Appendicular skeleton

Watch Video Solution

39. Give one main difference between : Axial skeleton and Appendicular skeleton?

Watch Video Solution

40. Give one main difference between : Immovable joints and Movable joints?

Watch Video Solution

41. Give one main difference between :Hinge joint and ball and socket joint?

Watch Video Solution

42.

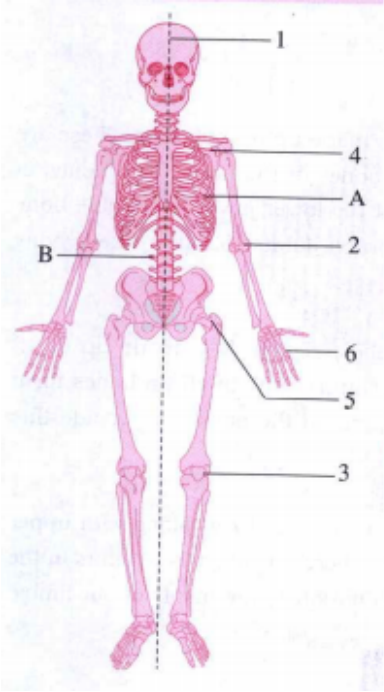

Label the name of the joints in the pointed parts given in the diagram.

Watch Video Solution

43.

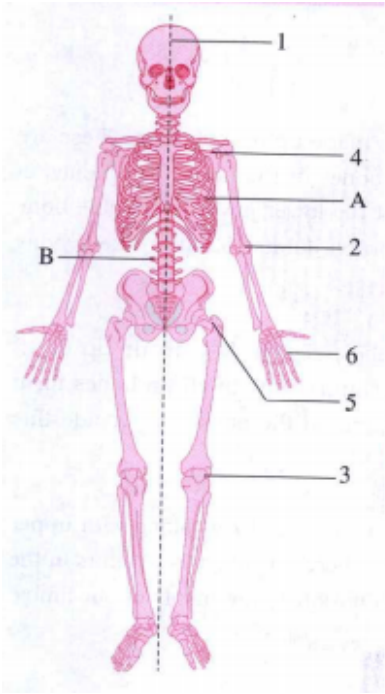

Label A and B in the given diagram.

Watch Video Solution

44. Your friend meets with an accident and a bone in his leg is fractured. How will you help ?

Watch Video Solution

45. Show the types of joints in your arms and leg.

Watch Video Solution

46. Which pigment causes the skin colour ? Can we change the skin colour ?

Watch Video Solution

47. What is the difference between space and sky.

Watch Video Solution

48. What would have happened if we did not have a backbone?

Watch Video Solution