doubtnut
India's Number 1 Education App

MATHS

BOOKS - NAVNEET MATHS (MARATHI ENGLISH)

PERCENTAGE

Question Bank

1. Shabana scored 736 marks out of 800 In her exams. What percentage of the marks did she

score ?

Watch Video Solution

2. There are 500 students in Dahihanda village. If 350 of them can swim, what percent of them can swim and what percent cannot?

Watch Video Solution

3. If Prakash sowed Jowar on 75% of the 19,500 sq m of his land, on how many sq m did

he actually sow jowar?

Watch Video Solution

4. Soham received 40 messages on his birthday. Of these 90% were birthday greetings. How many other messages did he get, besides the greetings ?

Watch Video Solution

5. Of the 5675 people in a village 5448 are literate. What is the percentage of literacy of the village ?

Watch Video Solution

6. In the elections, 1080 of the 1200 women in Jambhul village cast their vote, while 1360 of the 1700 in Wadgaon cast theirs. In which village did a greater proportion of women cast their vote ?

Watch Video Solution

7. What is 1% of 100?

Watch Video Solution

8. What is 10% of 100?

Watch Video Solution

9. What is 10% of 10?

Watch Video Solution

10. What is 100% of 100?

Watch Video Solution

11. Which fraction does 25% represent?

Watch Video Solution