doubtnut
India's Number 1 Education App

PHYSICS

BOOKS - NAVNEET PHYSICS (MARATHI ENGLISH)

THE UNIVERSE

Question Bank

1. Which celestial bodies form the solar system ?

Watch Video Solution

2. What is the difference between stars and plants ?

Watch Video Solution

3. How many plants are there in our solar system ?

Watch Video Solution

4. What is to be found between Mars and Jupiter ?

Watch Video Solution

5. Why do we see only one side of the moon ?

Watch Video Solution

6. Which planet has a day longer than its year ?

Watch Video Solution

7. The groups of galaxies of which our Milky Way is a part is called _____ _____ .

Watch Video Solution

8. What are the things present in the comet ? Why do comets look as if they have a feathery tail ?

Watch Video Solution

9. Answer the following in one sentence :

Why does planet Uranus appear as if it is rolling along on its orbit ?

Watch Video Solution

10. Say if the statements given below are Right or Wrong.

Mercury is called a stormy planet.

Watch Video Solution

11. The Pole Star is the best example of a _____ type of star.

Watch Video Solution

12. In 1990, NASA launched the ____ in the orbit of the earth.

Watch Video Solution

13. _____ lake in Maharashtra is formed by the impact of a meteorite.

Watch Video Solution

14. According to the information given by _____ _____ comets came to be called _____ _____ .

View Text Solution

15. Name these Birthplace of stars

Watch Video Solution

16. Name these Biggest planet in the solar system

Watch Video Solution

17. Name these The galaxy which is our neighbour

Watch Video Solution

18. Name these Brightest planet in the solar system

Watch Video Solution

19. Name these Planet with largest number of satellites

Watch Video Solution

20. Name these Planet without a single satellite

Watch Video Solution

21. Name these Planet with a rotation different from other planets

Watch Video Solution

22. Name these A celestial body that carries a tail along

Watch Video Solution

23. Match the columns:

Column 'A'	Column 'B'
(1) Plane mirror	(a) Rear view mirror
(2) Concave mirror	(b) At laughing gallery
(3) Convex mirror	(c) At a hair dresser
(4) Irregular curved mirror	(d) At a dentist

Watch Video Solution

24. Match the columns:

(2) Group 'A'	Group 'B'
(1) Earth	(a) Olympus Mons
(2) Saturn	(b) Fastest
(3) Venus	(c) Hottest
(4) Neptune	(d) Season of 41 years
(5) Mercury	(e) Very less density
(6) Mars	(f) A magnet

Watch Video Solution

25. Say if the statements given below are Right or Wrong.

Jupiter is the biggest planet.

Watch Video Solution

26. Say if the statements given below are Right or Wrong.

Mercury is called a stormy planet.

Watch Video Solution

27. Say if the statements given below are Right or Wrong.

Jupiter is the biggest planet.

Watch Video Solution

28. Say if the statements given below are Right or Wrong.

The sun never rotates around its axis.

Watch Video Solution

29. Say if the statements given below are Right or Wrong.

The outer planets have gaseous outer cover.

Watch Video Solution

30. Say if the statements given below are Right or Wrong.

Asteroids revolve around the planets.

Watch Video Solution

31. Say if the statements given below are Right or Wrong.

The sun never rotates around its axis.

Watch Video Solution

32. Name the odd one out :

A. Mercury

B. Venus

C. Mars

D. Uranus

Answer: D

Watch Video Solution

33. Name the odd one out :

A. Uranus

B. Neptune

C. Pluto

D. Earth

Answer: C

Watch Video Solution

34. Name the odd one out :

A. Planet

B. Dwarf planet

C. Asteroid

D. Satellite

Answer: D

Watch Video Solution

35. Which celestial bodies does a galaxy include ?

Watch Video Solution

36. What are the type of galaxies ?

Watch Video Solution

37. Answer the given question in short :

Name the different types of teeth. What is the function of each type?

Watch Video Solution

38. What is a special characteristic of the planet Mars ?

Watch Video Solution

39. What are the characteristics of a wave?

Watch Video Solution

40. Why are testes present outside the body cavity?

Watch Video Solution

41. What are the type of comets and on what basis are they classified ?

Watch Video Solution

42. What is the difference between meteors and meteorites ?

Watch Video Solution

43. _____ is a stormy planet.

Watch Video Solution

44. Give scientific reasons :

Uranus appears as if it is rolling.

Watch Video Solution

45. Give scientific reasons :

Water is life.

Watch Video Solution

46. What are the things present in the comet ? Why do comets look as if they have a feathery tail ?

Watch Video Solution

47. Obtain information about the various asteroids and dwarf planet in the solar system and discuss it in the class.

Watch Video Solution

48. Answer the following question orally :

Is there life on the Moon ?

Watch Video Solution

49. Answer the following question orally:

What causes lightning?

Watch Video Solution

50. Answer the following question orally :

What is the temperature of the surface of the stars ?

Watch Video Solution

51. Answer the following question orally :

What type of stars are Sirius and Alpha Centauri ?

Watch Video Solution

52. Fill in the blanks using the correct words given in the brackets :

The layer of ozone gas absorbs____ rays that come from the sun to the earth.

Watch Video Solution

53. Fill in the blanks using the correct words given in the brackets :

The ability to respond to an event is called _____ to _____.

Watch Video Solution

54. Fill in the blanks using the correct words given in the brackets :

Forest fires cause great damage to natural wealth and _____ .

Watch Video Solution

55. Fill in the blanks using the correct words given in the brackets :

Intake of more food than necessary causes ____

.

Watch Video Solution

56. Fill in the blanks using the correct words given in the brackets :

Intake of more food than necessary causes ____

.

Watch Video Solution

57. Fill in the blanks using the correct words given in the brackets :

Cells of the epidermis contain a pigment called _____ .

Watch Video Solution

58. Write whether the following statements are True or False :

Stored water becomes stale.

Watch Video Solution

59. Write whether the following statements are True or False :

Stored water becomes stale.

Watch Video Solution

60. Write whether the following statements are True or False :

Liquids flow downwards from the slope of the surface. This properly is called transparency.

Watch Video Solution

61. Write whether the following statements are True or False :

Iron is helpful in carrying oxygen to all parts of the body.

Watch Video Solution

62. Write whether the following statements are True or False :

Bones can move in 360° angle in a hinge joint.

Watch Video Solution

63. Write whether the following statements are True or False :

Iodine can undergo sublimation.

Watch Video Solution

64. In what different ways is the diversity in living things seen?

Watch Video Solution

65. Answer the following questions in detail:

What is meant by disaster management?

Watch Video Solution

66. Answer the following in one sentence :

In which unit is the body temperature measured ?

Watch Video Solution

67. Answer the following in one sentence :

Name of which two cities are combined to form the word Nylon.

Watch Video Solution

68. Answer the following in one sentence :

Which disease is caused due to deficiency of iodine ?

Watch Video Solution

69. Write names of the following :

Respiratory organs of fish.

Watch Video Solution

70. Write names of the following :

Insectivorous plant.

Watch Video Solution

71. Write names of the following :

A disease caused due to deficiency of Vitamin C.

Watch Video Solution

72. Write names of the following :

An example of immovable joint in the body.

Watch Video Solution

73. Write names of the following :

Useful insect.

Watch Video Solution

74. Answer the following in short :

How is the plant kingdom useful to us ?

Watch Video Solution

75. Answer the following in short :

What first aid will you give in case of a sunstroke ?

Watch Video Solution

76. Answer the following in short :

Write a brief note on characteristics of substances.

Watch Video Solution

77. Answer the following in short :

Which bones make a rib cage in humans ?

Watch Video Solution

78. Answer the following in short :

What is junk food ? What are the ill effects of junk food ?

Watch Video Solution

79. Explain in brief, the advantages and shortcomings of synthetic fibres.

Watch Video Solution

80. Give scientific reasons :

There is increased need for man-made materials.

Watch Video Solution

81. Give scientific reasons :

Water is life.

Watch Video Solution

82. Fill in the blanks :

The motion of an aeroplane on the runway before take-off is _____ .

Watch Video Solution

83. Fill in the blanks with the appropriate words :

When magnetic material is taken close to a magnet, the material acquires .....

Watch Video Solution

84. A ____ is a natural source of light.

Watch Video Solution

85. _____ lake in Maharashtra is formed by the impact of a meteorite.

Watch Video Solution

86. Fill in the blanks with the proper words :

The propagation of sound does not occur through a _____

Watch Video Solution

87. The force of friction always acts _____ the mottion. (along. against)

Watch Video Solution

88. Find the odd one out :

A. See-saw

B. A pair of tongs

C. Scissors

D. Pliers

Answer:

Watch Video Solution

89. Find the odd one out :

A. Planet

B. Satellite

C. Asteroid

D. Dwarf Planet

Answer:

Watch Video Solution

90. Find the odd one out :

A. Rubber

B. Iron

C. Cobalt

D. Nickel

Answer:

Watch Video Solution

91. Match the columns :

Group 'A'	Group 'B'
(1) Rolling object	(a) Heat energy
(2) Stretched bow	(b) Kinetic energy
(3) Sunlight	(c) Potential energy
	(d) Chemical energy

Watch Video Solution

92. Answer the following in one sentence :

What is meant by vibration ?

Watch Video Solution

93. Answer the following in one sentence :

What things are necessary for the formation of a shadow ?

Watch Video Solution

94. Answer the following in one sentence :

Why does planet Uranus appear as if it is rolling along on its orbit ?

Watch Video Solution

95. Answer the following in one sentence :

Which formula is used for finding out speed of a moving object ?

Watch Video Solution

96. Answer the following in one sentence :

Write two examples of lever of the second type.

Watch Video Solution

97. Give meanings/ Give definitions :

Random motion.

Watch Video Solution

98. Give meanings/ Give definitions :

Gravitational force

Watch Video Solution

99. Give meanings/ Give definitions :

Green energy

Watch Video Solution

100. Give meanings/ Give definitions :

Meteorite

Watch Video Solution

101. Give meanings/ Give definitions :

Reflection of light

Watch Video Solution

102. Answer the following in short :

What measures will you take to control noise pollution ?

Watch Video Solution

103. Answer the following in short :

What are the practical uses of a magnet ?

Watch Video Solution

104. Describe natural chain of transformation of energy.

Watch Video Solution

105. Answer the following in short :

What are the characteristics of image seen in the plane mirror ?

Watch Video Solution

106. Answer the following in short :

What are the things present in the comet ?

Watch Video Solution

107. Draw a well-labelled diagram of image seen in the pinhole camera.

Watch Video Solution

108. How are we different?

Oscillatory motion and linear motion

Watch Video Solution

109. Give scientific reasons :

The ramp on the railway station has a rough surface.

Watch Video Solution

110. Give scientific reasons :

Moon is called is satellite.

Watch Video Solution