doubtnut
India's Number 1 Education App

CHEMISTRY

NCERT - NCERT CHEMISTRY(TELUGU)

CHANGES AROUND US

Exercise

1. Is the change of ice into water, a temporary or permanent change ? Explain.

Watch Video Solution

2. How do you know that rusting of iron is a change? If a raw egg is boiled in water, what changes do you notice in it ? Explain.

Watch Video Solution

3. How do you know that rusting of iron is a change? If a raw egg is boiled in water, what changes do you notice in it ? Explain.

Watch Video Solution

4. How do you know that rusting of iron is a change? If you are given two eggs, can you determine which one is boiled and which one is not ? Explain.

Watch Video Solution

5. Name five changes you notice in your surroundings. Classify them as natural or man - made changes.

Watch Video Solution

6. Choose incorrect statements from the following and rewrite them correctly.There is a cause for every change.

Watch Video Solution

7. Some changes are listed below, classify them as temporary and permanent.Ripening of oranges

Watch Video Solution

8. We use clay to make idols. Can we get back clay from the idol ? What type of change is it ? Explain.

Watch Video Solution

9. Carpenter made a chair using wood, what type of change is it?

Watch Video Solution

10. Baking of dough into bread is a kind of change

Watch Video Solution

11. What will happen if a decorative colour paper is dipped in water? Predict the possible changes. Verify your prediction by doing experiments and write down the steps of the process?

Watch Video Solution

12. Write various process involved in making ghee from milk. What changes do you find, during this process?

Watch Video Solution

13. Which month had maximum rainfall?

1. Observe the following table and answer the [illegible]

Place	Month	Temperature Min.	Temperature Max.	Rain fall	Sun rise	Sun set
Rentachintala	January	21°C	27°C	2.41 mm	6.50	17.12
	April	39°C	47°C	0.01 mm	6.11	17.47
	August	24°C	34°C	39.12 mm	6.37	17.31

Watch Video Solution

14. Which season occurs in the month of August? How can you support your answer?

1. Observe the following table and answer the

Place	Month	Temperature Min.	Max.	Rain fall	Sun rise	Sun set
Rentachintala	January	21°C	27°C	2.41 mm	6.50	17.12
	April	39°C	47°C	0.01 mm	6.11	17.47
	August	24°C	34°C	39.12 mm	6.37	17.31

Watch Video Solution

15. In which month is the duration off dry minimum? What could be the reason for this?

1. Observe the following table and answer the

Place	Month	Temperature Min.	Max.	Rain fall	Sun rise	Sun set
Rentachintala	January	21°C	27°C	2.41 mm	6.50	17.12
	April	39°C	47°C	0.01 mm	6.11	17.47
	August	24°C	34°C	39.12 mm	6.37	17.31

Watch Video Solution

16. Do you find any relation between sunrise and seasons?

1. Observe the following table and answer the

Place	Month	Temperature Min.	Max.	Rain fall	Sun rise	Sun set
Rentachintala	January	21°C	27°C	2.41 mm	6.50	17.12
	April	39°C	47°C	0.01 mm	6.11	17.47
	August	24°C	34°C	39.12 mm	6.37	17.31

Watch Video Solution

17. What changes can you identify from January to August?

1. Observe the following table and answer the questions

Place	Month	Temperature Min.	Temperature Max.	Rain fall	Sun rise	Sun set
Rentachintala	January	21°C	27°C	2.41 mm	6.50	17.12
	April	39°C	47°C	0.01 mm	6.11	17.47
	August	24°C	34°C	39.12 mm	6.37	17.31

Watch Video Solution

18. Farha wondered "How it could be possible for Nature to bring changes in seasons periodically". Can you add some changes like this ? How will you explain them ?

Watch Video Solution

19. Select a plant in your house/school observe and record changes keeping in view height of plant, number of leaves and flowers etc. Over a period of 2 months. Display your observations in the following table.

Watch Video Solution

20. Sita wondered and felt very happy to see the beauty of the fields and insects like twinkling beetle (glow-worm) during rainy

season in their village. Can you list some such changes which make you wonder and feel happy?

Watch Video Solution

21. Why does the colour of the tea change on addition of lemon juice?

Watch Video Solution

22. How did red patch or stains get on her brother's shirt?

Watch Video Solution

23. How do we see colours ?

Watch Video Solution

24. How do we know that it (Fe) has changed?

Watch Video Solution

25. What are the possible reasons for that change?that means brown stains on shirt

Watch Video Solution

26. change of milk to curd is physical change or chemical change?

Watch Video Solution

27. How would we check if the reason is correct for rusting of iron on cloths?

Watch Video Solution

28. How do you know that milk is changed into curd ?Is there any change in its state ? Is there any change in its volume ? Is there any change In the weight?

Watch Video Solution

29. Can you describe what happens when milk is converted into curd or yoghurt from your understanding of proteins?

Watch Video Solution

30. How do you know that milk is changed into curd ?Is there any change in its state ? Is there any change in its volume ? Is there any change In the weight?

Watch Video Solution

31. How do you know that milk is changed into curd ?Is there any change in its state ? Is there any change in its volume ? Is there any change In the weight?

Watch Video Solution

32. How do you know that milk is changed into curd ?Is there any change in its state ? Is there any change in its volume ? Is there any change In the weight?

Watch Video Solution

33. How do you know that milk is changed into curd ?Is there any change in its state ? Is there any change in its volume ? Is there any change In the weight?

Watch Video Solution

34. Calculate the atomic mass of sulphuric acid?

Watch Video Solution

35. Why do we notice change in bowl 2 through we took milk in both bowls 2 and3 in curd formation?

Watch Video Solution

36. Why do we notice change in bowl 2 through we took milk in both bowls 2 and3 in curd formation?

Watch Video Solution

37. What changes do you observe with the change of seasons every year?

Watch Video Solution

38. List the types of clothes we wear in different seasons.

Watch Video Solution

39. Is there any change in coldness and hotness of the air around us?

Watch Video Solution

40. Is there any change in duration of day and duration of night?

Watch Video Solution

41. In our state people eat rice and rice items where as in Rajasthan people eat chapati. Explain the reasons.

Watch Video Solution

42. Changes in seasons

Watch Video Solution

43. Changes in seasons

Watch Video Solution

44. Compare the duration of days in December and May months with the help of the table given below. Answer the following questions. What is the duration of the longest day in December ?

Watch Video Solution

45. Compare the duration of days in December and May months with the help of the table given below. Answer the following questions. What is the duration of the longest day in May ?

Watch Video Solution

46. Compare the duration of days in December and May months with the help of the table given below. Answer the following questions.

Do December and May belong to the same season? If not, to which seasons do they belong ?

Watch Video Solution

47. Do you find any change in direction of sunrise between winter and summer season?

Watch Video Solution

48. What difference do we notice? Try to find the direction in which the sun rise even if it is not winter at the time of reading the chapter.

A. north

B. south

C. east

D. none

Answer:

Watch Video Solution

49. Does the sunrise exactly in the east in all seasons ? What activity you do to find out the direction of the rising sun in different seasons?

Watch Video Solution

50. What difference do you notice in length and direction of the shadows?

Watch Video Solution

51. Does the sunrise exactly in the east in all seasons ? What activity you do to find out the direction of the rising sun in different seasons?

Watch Video Solution

52. Which change is slow and which is fast?

Watch Video Solution

53. Which changes take place naturally?

Watch Video Solution

54. Which change needs initiation / intervention of human beings to occur?

Watch Video Solution

55. Are they (coal, crackers) temporary changes or permanent changes?

Watch Video Solution

56. Are there any other properties by which you can categorize the above changes?

Watch Video Solution

57. Which organism converts milk to curd?

Watch Video Solution

58. What precautions should you follow before you taste any substance?

Watch Video Solution

59. Which changes take place naturally?

Watch Video Solution

60. Which change needs initiation / intervention of human beings to occur?

Watch Video Solution

61. What type of change is seasonal change and what type of change is change of milk into curd?

Watch Video Solution

62. Write a note on indicators and causes for a change.

Watch Video Solution

63. What will happen if a decorative colour paper is dipped in water? Predict the possible changes. Verify your prediction by doing experiments and write down the steps of the process?

Watch Video Solution

64. Write various process involved in making ghee from milk. What changes do you find, during this process?

Watch Video Solution

65. Which change is slow and which is fast?

Watch Video Solution

66. Ice melts into water it is a

Watch Video Solution

67. Write the indicators and causes for the other changes given below. Melting of icecream

Watch Video Solution

68. Write the indicators and causes for the other changes given below. Growth in plants

Watch Video Solution

69. Write the indicators and causes for the other changes given below. Boiling an egg in water.

Watch Video Solution

70. Melting of ice-cream is a

Watch Video Solution

71. Write the indicators and causes for the other changes given below. Boiling an egg in water.

Watch Video Solution

72. Write the indicators and causes for the other changes given below. Electric bulb on and off

Watch Video Solution

73. Write the indicators and causes for the other changes given below. Changes in Atti-Patti plant.

Watch Video Solution

74. Are you able to categorize these changes as slow or fast, natural or man . Made temporary or permanent.

Watch Video Solution

75. A natural change:

A. 1. Electric bulb glowing when we put the switch on.

B. 2. Getting raw rice by removing the husk.

C. 3. Firing crackers on a deepavali day

D. 4. A glow warm giving light during nights

Answer:

Watch Video Solution

76. Give two examples of fossil fuels.

A. Natural gas.

B. Electricity

C. Fire wood

D. All of these

Answer:

Watch Video Solution

77. A slow change:

A. Changes in touch me not leaves

B. Change of seasons

C. Rusting of iron

D. Both B&C

Answer:

Watch Video Solution

78. Which of the following is a fast change

A. Change in seasons

B. Growth in plants

C. Melting of ice cream

D. Digestion of food

Answer:

Watch Video Solution

79. The conversion of gas into liquid is called _____ .

A. Condensation

B. Evaporation

C. Sublimation

D. Crystallization

Answer:

Watch Video Solution

80. Changes in seasons

A. Revolution of earth

B. Rotation of earth

C. Position of sun

D. phases of the moon

Answer:

Watch Video Solution

81. Generally it is winter in Andhra pradesh during the month of

A. May

B. July

C. December

D. April

Answer:

Watch Video Solution

82. In summer season what type of cloths do you wear?

A. Cotton clothes

B. Woolen clothes

C. Silk clothes

D. Water-proof clothes

Answer:

Watch Video Solution

83. A magnetic needle which is free to rotate always shows

A. North- East direction

B. South- west direction

C. East-west direction

D. North-south direction

Answer:

Watch Video Solution

84. Which of the following is not permanent change?

A. Electric bulb on and off

B. Changes in touch me not plant

C. Growth in plants

D. Solidified ghee changing into liquid form

Answer:

Watch Video Solution

85. The change of water into water vapour is called -

A. Evaporation

B. Condensation

C. Sublimation

D. Crystallization

Answer:

Watch Video Solution

86. Nibha wants to buy clothes to parents for winter wear. What type of clothes would you suggest? Specify reasons.

A. Cotton

B. Slik

C. Woolen

D. Nyion

Answer:

Watch Video Solution

87. The slight change is the direction of.....is one of the reason for changes in seasons.

A. 1. Earth's rotation

B. 2. Sun rise

C. 3. Earth's axis of rotation

D. 4. All of these

Answer:

Watch Video Solution

88. After Summer we get..... season.

A. Winter

B. Spring

C. Rainy

D. None of these

Answer:

Watch Video Solution

89. Changing milk into curd is not a.....

A. Physical change

B. Chemical change

C. Slow change

D. Permanent change

Answer:

Watch Video Solution

90. When iron rusts.....

A. It changes colour

B. It changes physical state

C. It's weight increses

D. Both A and C

Answer:

Watch Video Solution

91. Seasons are caused due to.....

A. 1. Earth's inclination

B. 2. Sun's rotation

C. 3. Rains

D. 4. Moon

Answer:

Watch Video Solution

92. A temporary change.....

A. Burning of candle

B. Growth of nails

C. Melting of ice cubes

D. Burning of coal

Answer:

Watch Video Solution

93. A change that cannot be reversed.....

A. Cooking of food

B. Cudding of milk

C. Repaining of mango

D. All of these

Answer:

Watch Video Solution

94. example for a permanent change.

A. Souring of curd

B. Ripening of oranges

C. Cooking of food

D. All of these

Answer:

Watch Video Solution

95. ..... are the products of milk.

A. Butter

B. Ghee

C. Doodh peda

D. All the above

Answer:

Watch Video Solution

96. Curd is ____ form.

A. Liquid

B. Solid

C. Gas

D. Semi solid

Answer:

Watch Video Solution

97. We have used this as an energy source for thousands of years.

A. Running water

B. Living plants

C. Human resources

D. Rain winter

Answer:

Watch Video Solution

98. A natural change:

A. Rusting of iron

B. Rice to cooked rice

C. Melting of ice

D. Electric bulb on and off

Answer:

Watch Video Solution

99. Which of the following is a chemical change

A. Change of ice into water

B. Changes in Atti - Patti

C. Explosion of fire works

D. All the above

Answer:

Watch Video Solution

100. Days are shorter in the month of

A. January

B. December

C. March

D. June

Answer:

Watch Video Solution

101. Days are longer in the month of

A. December

B. May

C. August

D. March

Answer:

Watch Video Solution

102. Around 15th May, the direction of sunrise is very close to the

A. East

B. North

C. West

D. South

Answer:

Watch Video Solution

103. which of the following is not a man made change.....

A. Change of ice into water

B. Rice to cooked rice

C. Boiling an egg in water

D. Melting of candle

Answer:

Watch Video Solution

104. In which of the following season sunrises quite late.....

A. Summer

B. Rainy

C. Winter

D. None of these

Answer:

Watch Video Solution

105. Around 20th December, the direction of sunrise is a little south of

A. December

B. October

C. June

D. May

Answer:

Watch Video Solution

106. How do you know that rusting of iron is a change? If a raw egg is boiled in water, what changes do you notice in it ? Explain.

Watch Video Solution

107. some changes are listed below. Classify them as temporary or permanent.

Sl.No.	Change	Temporary / permanent
1.	Ripening of mangoes	
2.	Boiling of water	
3.	Cooking of palav	
4.	Rusting of iron nail	
5.	Magnetising a steel bar.	

Watch Video Solution

108. Rafi said "flour from rice/wheat is a man made change". He wants to make a list of

examples of this kind of changes. Help him expand his list.

Watch Video Solution

109. What will happen if a decorative colour paper is dipped in water? Predict the possible changes. Verify your prediction by doing experiments and write down the steps of the process?

Watch Video Solution

110. Farha wondered "How it could be possible for Nature to bring changes in seasons periodically". Can you add some changes like this ? How will you explain them ?

Watch Video Solution

111. Sita wondered and felt very happy to see the beauty of the fields and insects like twinkling beetle (glow-worm) during rainy season in their village. Can you list some such

changes which make you wonder and feel happy?

Watch Video Solution

Example

1. Is the change of ice into water, a temporary or permanent change ? Explain.

Watch Video Solution

2. How do you know that rusting of iron is a change? If a raw egg is boiled in water, what changes do you notice in it ? Explain.

Watch Video Solution

3. How do you know that rusting of iron is a change? If you are given two eggs, can you determine which one is boiled and which one is not ? Explain.

Watch Video Solution

4. Name five changes you notice in your surroundings. Classify them as natural or man - made changes.

Watch Video Solution

5. Some changes are listed below, classify them as temporary and permanent.Souring of curd

Watch Video Solution

6. We use clay to make idols. Can we get back clay from the idol ? What type of change is it ? Explain.

Watch Video Solution

7. Carpenter made a chair using wood, what type of change is it?

Watch Video Solution

8. What changes do you observe with the change of seasons every year?

Watch Video Solution

9. The word " mole " was introduced by whom?

Watch Video Solution

10. Rafi said "flour from rice/wheat is a man made change". He wants to make a list of

examples of this kind of changes. Help him expand his list.

Watch Video Solution

11. What is responsible for curding of milk ? Give your reasons.

Watch Video Solution

12. Why shouldn't we taste unkown things ?

Watch Video Solution

13. We read in childhood that " Sun rises in the east " . Do you think it is exactly coreect ? Give your views.

Watch Video Solution

14. Can you describe what happens when milk is converted into curd or yoghurt from your understanding of proteins?

Watch Video Solution

15. What is the positon of neutron in an atom?

Watch Video Solution

16. What will happen if a decorative colour paper is dipped in water? Predict the possible changes. Verify your prediction by doing experiments and write down the steps of the process?

Watch Video Solution

17. Write various process involved in making ghee from milk. What changes do you find, during this process?

Watch Video Solution

18. How the milk change in to curd?

Watch Video Solution

19. What are the conditions that favour in chaging of milk to curd ?

Watch Video Solution

20. Does the sunrise exactly in the east in all seasons ? What activity you do to find out the direction of the rising sun in different seasons?

Watch Video Solution

21. Select an area in your locality. Observe the animals (living and visiting) for a day. Prepare a list ?

Watch Video Solution

22. Observe the following table and answer the questions given below.

Which month observed maximum rainfall ?

Place	Month	Temperature		Rainfall	Sunrise	Sunset
		Min.	Max.			
Rentachintala	January	21°C	27°C	2.41mm	6.50	17.12
	April	39°C	47°C	0.01mm	6.11	17.47
	August	24°C	34°C	39.12mm	6.37	17.31

Watch Video Solution

23. Which season occurs in the month of August? How can you support your answer?

1. Observe the following table and answer the questions

Place	Month	Temperature Min.	Max.	Rain fall	Sun rise	Sun set
Rentachintala	January	21°C	27°C	2.41 mm	6.50	17.12
	April	39°C	47°C	0.01 mm	6.11	17.47
	August	24°C	34°C	39.12 mm	6.37	17.31

Watch Video Solution

24. Do you find any relation between sunrise and seasons?

1. Observe the following table and answer the questions given below.

Place	Month	Temperature Min.	Temperature Max.	Rain fall	Sun rise	Sun set
Rentachintala	January	21°C	27°C	2.41 mm	6.50	17.12
	April	39°C	47°C	0.01 mm	6.11	17.47
	August	24°C	34°C	39.12 mm	6.37	17.31

Watch Video Solution

25. Observe the following table and answer the questions given below.

What changes do you identify from January to August ?

Place	Month	Temperature Min.	Temperature Max.	Rainfall	Sunrise	Sunset
Rentachintala	January	21°C	27°C	2.41mm	6.50	17.12
	April	39°C	47°C	0.01mm	6.11	17.47
	August	24°C	34°C	39.12mm	6.37	17.31

Watch Video Solution

26. Observe the timings of sunrise and sunset during December and May months. Comment on it ?

Watch Video Solution

27. Explain the causes of the given change. milk to curd

Watch Video Solution

28. Changes in seasons

Watch Video Solution

29.

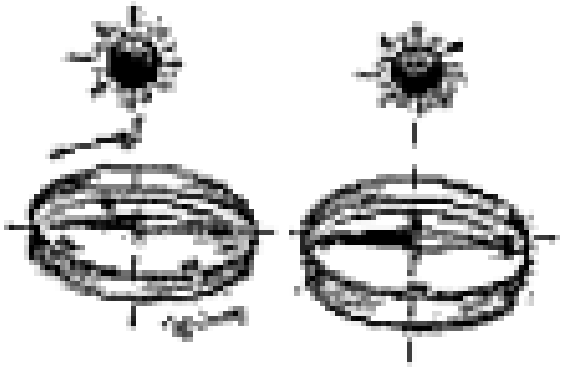

What do you observe in the given picture ?

Comment on it.

Watch Video Solution

30.

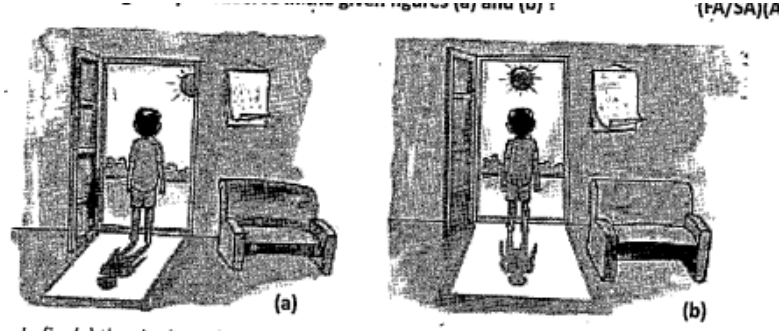

What change do you observe in the given figures (a) and (b) ?

Watch Video Solution

31. Farha wondered "How it could be possible for Nature to bring changes in seasons periodically". Can you add some changes like this ? How will you explain them ?

Watch Video Solution

32. Appreciate the taste of curd in your words.

Watch Video Solution

33. What is the position of electron in an atom?

Watch Video Solution

34. Choose incorrect statements from the following and rewrite them correctly.The coldness in air during winter is a permanent change,

Watch Video Solution

35. Choose incorrect statements from the following and rewrite them correctly.Boiled egg is a temporary change.

Watch Video Solution

36. Choose incorrect statements from the following and rewrite them correctly.There is a cause for every change.

Watch Video Solution

37. Choose incorrect statements from the following and rewrite them correctly.An electric bulb going on and off is a permanent change.

Watch Video Solution

38. Choose incorrect statements from the following and rewrite them correctly.There is a change in state when icecream melts.

Watch Video Solution

39. The changes like chicks came out of eggs, blossoming flowers etc, are very pretty to see. List out such changes around you which make you feel happy on observation.

Watch Video Solution

40. Write the properties of alcohol?

Watch Video Solution

41. By observing seasons what prrecautions do you take before the arrival of seasons?

Watch Video Solution

Exersice

1. Is the change of ice into water, a temporary or permanent change ? Explain.

Watch Video Solution

2. How do you know that rusting of iron is a change? If you are given two eggs, can you determine which one is boiled and which one is not ? Explain.

Watch Video Solution

3. Carpenter made a chair using wood, what type of change is it?

Watch Video Solution

4. Write various process involved in making ghee from milk. What changes do you find, during this process?

Watch Video Solution

5. Farha wondered "How it could be possible for Nature to bring changes in seasons periodically". Can you add some changes like this ? How will you explain them ?

Watch Video Solution

6. How can you say that milk is a colloid or colloidal solution?

Watch Video Solution

7. When you burn a piece of wood different changes take place. Analyse the folloiwng.

A. naturally

B. artificially

C. a & b

D. none

Answer:

Watch Video Solution

8. Things which signify the changes are called .....

A. 1. indicators

B. 2. signifier

C. 3. 1 & 2

D. 4. truth tellers

Answer:

Watch Video Solution

9. ..... is a man-made change.

A. pollution

B. seasons

C. sunlight

D. all the above

Answer:

Watch Video Solution

10. example for a permanent change.

A. souring of curd

B. ripening of oranges

C. cooking of food

D. all the above

Answer:

Watch Video Solution

11. ..... are the products of milk.

A. butter

B. ghee

C. doodhpeda

D. all the above

Answer:

Watch Video Solution

Improve Your Learning

1. Is the change of ice into water, a temporary or permanent change ? Explain.

Watch Video Solution

2. How do you know that rusting of iron is a change? If a raw egg is boiled in water, what changes do you notice in it ? Explain.

Watch Video Solution

3. How do you know that rusting of iron is a change? If you are given two eggs, can you

determine which one is boiled and which one is not ? Explain.

Watch Video Solution

4. Name five changes you notice in your surroundings. Classify them as natural or man - made changes.

Watch Video Solution

5. Choose incorrect statements from the following and rewrite them correctly.There is a cause for every change.

A. The coldness in air during winter is a permanent change

B. Boiled egg is a temporary change

C. There is a cause for every change.

D. An electric bulb going on and off is a permanent change.

Answer:

Watch Video Solution

6. Some changes are listed below, classify them as temporary and permanent.Souring of curd

Watch Video Solution

7. Some changes are listed below, classify them as temporary and permanent.Ripening of oranges

Watch Video Solution

8. Some changes are listed below, classify them as temporary and permanent.The sawing of a piece of wood into two

Watch Video Solution

9. Some changes are listed below, classify them as temporary and permanent.Cooking of food

Watch Video Solution

10. some changes are listed below. Classify them as temporary or permanent.

Sl.No.	Change	Temporary / permanent
1.	Ripening of mangoes	
2.	Boiling of water	
3.	Cooking of palav	
4.	Rusting of iron nail	
5.	Magnetising a steel bar.	

Watch Video Solution

11. We use clay to make idols. Can we get back clay from the idol ? What type of change is it ? Explain.

Watch Video Solution

12. Carpenter made a chair using wood, what type of change is it?

Watch Video Solution

13. Rafi said "flour from rice/wheat is a man made change". He wants to make a list of examples of this kind of changes. Help him expand his list.

Watch Video Solution

14. Select an area in your locality. Observe the animals (living and visiting) for a day. Prepare a list ?

Watch Video Solution

15. What will happen if a decorative colour paper is dipped in water? Predict the possible changes. Verify your prediction by doing

experiments and write down the steps of the process?

Watch Video Solution

16. Write various process involved in making ghee from milk. What changes do you find, during this process?

Watch Video Solution

17. Observe the following table and answer the questions given below.

Which month observed maximum rainfall ?

Place	Month	Temperature		Rainfall	Sunrise	Sunset
		Min.	Max.			
Rentachintala	January	21°C	27°C	2.41mm	6.50	17.12
	April	39°C	47°C	0.01mm	6.11	17.47
	August	24°C	34°C	39.12mm	6.37	17.31

Watch Video Solution

18. Which season occurs in the month of August? How can you support your answer?

1. Observe the following table and answer the

Place	Month	Temperature Min.	Max.	Rain fall	Sun rise	Sun set
Rentachintala	January	21°C	27°C	2.41 mm	6.50	17.12
	April	39°C	47°C	0.01 mm	6.11	17.47
	August	24°C	34°C	39.12 mm	6.37	17.31

Watch Video Solution

19. In which month is the duration off dry minimum? What could be the reason for this?

1. Observe the following table and answer the

Place	Month	Temperature Min.	Max.	Rain fall	Sun rise	Sun set
Rentachintala	January	21°C	27°C	2.41 mm	6.50	17.12
	April	39°C	47°C	0.01 mm	6.11	17.47
	August	24°C	34°C	39.12 mm	6.37	17.31

Watch Video Solution

20. Do you find any relation between sunrise and seasons?

1. Observe the following table and answer the

Place	Month	Temperature Min.	Max.	Rain fall	Sun rise	Sun set
Rentachintala	January	21°C	27°C	2.41 mm	6.50	17.12
	April	39°C	47°C	0.01 mm	6.11	17.47
	August	24°C	34°C	39.12 mm	6.37	17.31

Watch Video Solution

21. Observe the following table and answer the questions give below

Place	Month	Temperature Min.	Max.	Rainfall	Sunrise	Sunset
Rentachintala	January	21°C	27°C	2.41mm	6.50	17.12
	April	39°C	47°C	0.01mm	6.11	17.47
	August	24°C	34°C	39.12mm	6.37	17.31

What changes can you identify from January to August?

Watch Video Solution

22. Farha wondered "How it could be possible for Nature to bring changes in seasons periodically". Can you add some changes like this ? How will you explain them ?

Watch Video Solution

23. The changes like chicks came out of eggs, blossoming flowers etc, are very pretty to see. List out such changes around you which make you feel happy on observation.

Watch Video Solution

24. Is the change of ice into water, a temporary or permanent change ? Explain.

Watch Video Solution

25. How do you know that rusting of iron is a change? If a raw egg is boiled in water, what changes do you notice in it ? Explain.

Watch Video Solution

26. How do you know that rusting of iron is a change? If you are given two eggs, can you determine which one is boiled and which one is not ? Explain.

Watch Video Solution

27. Name five changes you notice in your surroundings. Classify them as natural or man - made changes.

Watch Video Solution

28. Choose incorrect statements from the following and rewrite them correctly.The coldness in air during winter is a permanent change,

Watch Video Solution

29. Some changes are listed below, classify them as temporary and permanent.Souring of curd

Watch Video Solution

30. Some changes are listed below, classify them as temporary and permanent.Ripening of oranges

Watch Video Solution

31. Some changes are listed below, classify them as temporary and permanent.The sawing of a piece of wood into two

Watch Video Solution

32. Some changes are listed below, classify them as temporary and permanent.Cooking of food

Watch Video Solution

33. some changes are listed below. Classify them as temporary or permanent.

Sl.No.	Change	Temporary / permanent
1.	Ripening of mangoes	
2.	Boiling of water	
3.	Cooking of palav	
4.	Rusting of iron nail	
5.	Magnetising a steel bar.	

Watch Video Solution

34. We use clay to make idols. Can we get back clay from the idol ? What type of change is it ? Explain.

Watch Video Solution

35. Carpenter made a chair using wood, what type of change is it?

Watch Video Solution

36. Rafi said "flour from rice/wheat is a man made change". He wants to make a list of examples of this kind of changes. Help him expand his list.

Watch Video Solution

37. The green substance present in leaves and other parts of plant is called

Watch Video Solution

38. What will happen if a decorative colour paper is dipped in water? Predict the possible changes. Verify your prediction by doing experiments and write down the steps of the process?

Watch Video Solution

39. Write various process involved in making ghee from milk. What changes do you find, during this process?

Watch Video Solution

40. Which month had maximum rainfall?

1. Observe the following table and answer the [illegible]

Place	Month	Temperature Min.	Max.	Rain fall	Sun rise	Sun set
Rentachintala	January	21°C	27°C	2.41 mm	6.50	17.12
	April	39°C	47°C	0.01 mm	6.11	17.47
	August	24°C	34°C	39.12 mm	6.37	17.31

Watch Video Solution

41. Which season occurs in the month of August? How can you support your answer?

1. Observe the following table and answer the

Place	Month	Temperature Min.	Max.	Rain fall	Sun rise	Sun set
Rentachintala	January	21°C	27°C	2.41 mm	6.50	17.12
	April	39°C	47°C	0.01 mm	6.11	17.47
	August	24°C	34°C	39.12 mm	6.37	17.31

Watch Video Solution

42. In which month is the duration off dry minimum? What could be the reason for this?

1. Observe the following table and answer the

Place	Month	Temperature Min.	Max.	Rain fall	Sun rise	Sun set
Rentachintala	January	21°C	27°C	2.41 mm	6.50	17.12
	April	39°C	47°C	0.01 mm	6.11	17.47
	August	24°C	34°C	39.12 mm	6.37	17.31

Watch Video Solution

43. Do you find any relation between sunrise and seasons?

1. Observe the following table and answer the [illegible]

Place	Month	Temperature Min.	Temperature Max.	Rain fall	Sun rise	Sun set
Rentachintala	January	21°C	27°C	2.41 mm	6.50	17.12
	April	39°C	47°C	0.01 mm	6.11	17.47
	August	24°C	34°C	39.12 mm	6.37	17.31

Watch Video Solution

44. 10Decades means how many centuries?

Watch Video Solution

45. Farha wondered "How it could be possible for Nature to bring changes in seasons periodically". Can you add some changes like this ? How will you explain them ?

Watch Video Solution

46. The changes like chicks came out of eggs, blossoming flowers etc, are very pretty to see.

List out such changes around you which make you feel happy on observation.

Watch Video Solution