MATHS

Equivalence Of Fraction, Decimal Fraction, Percentafe

Example

1.

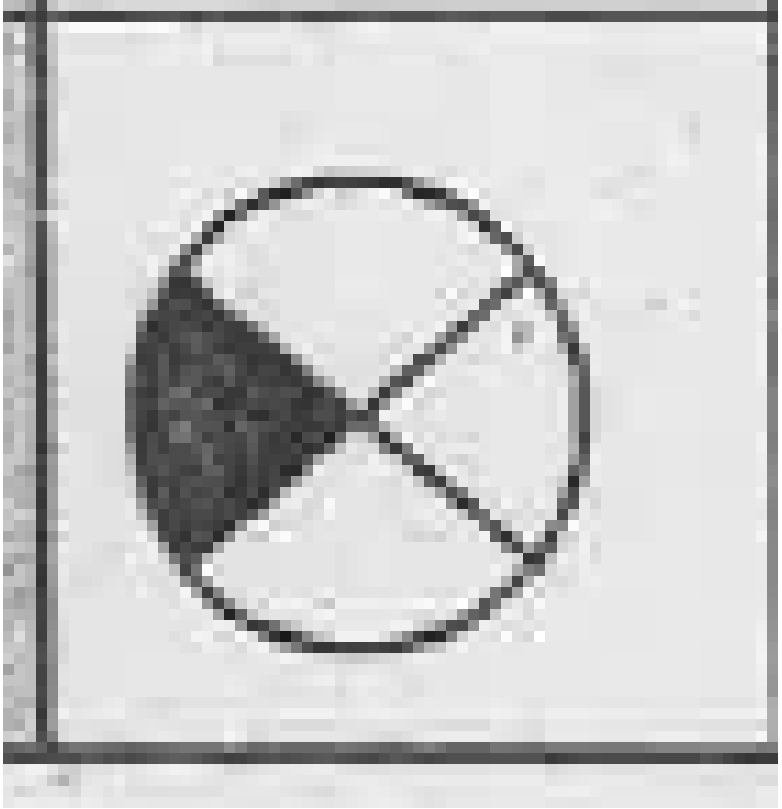

Let's look into the colours parts and fill the blank spaces according to instruction.

Ratio → coloured part : the whole = ?

Proper fraction =?

Percentage =?

Watch Video Solution

2.

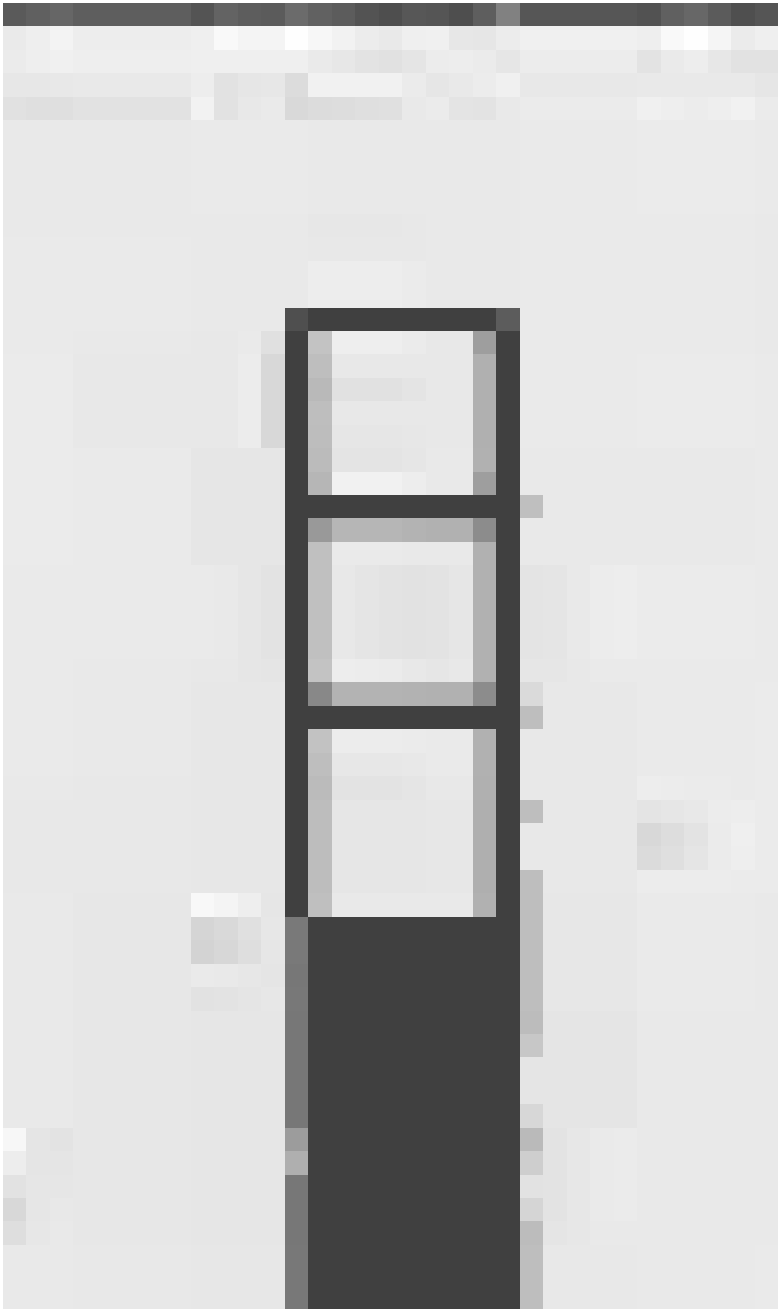

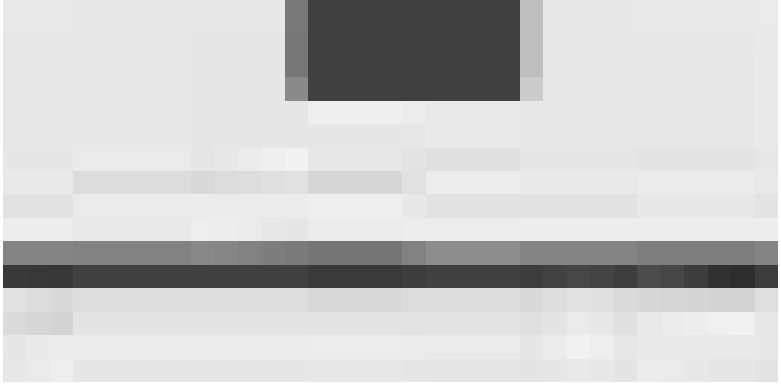

Let's look into the colours parts and fill the blank spaces according to instruction.

Ratio of coloured part and whole → ?

Proper fraction =?

Percentage =?

Watch Video Solution

3.

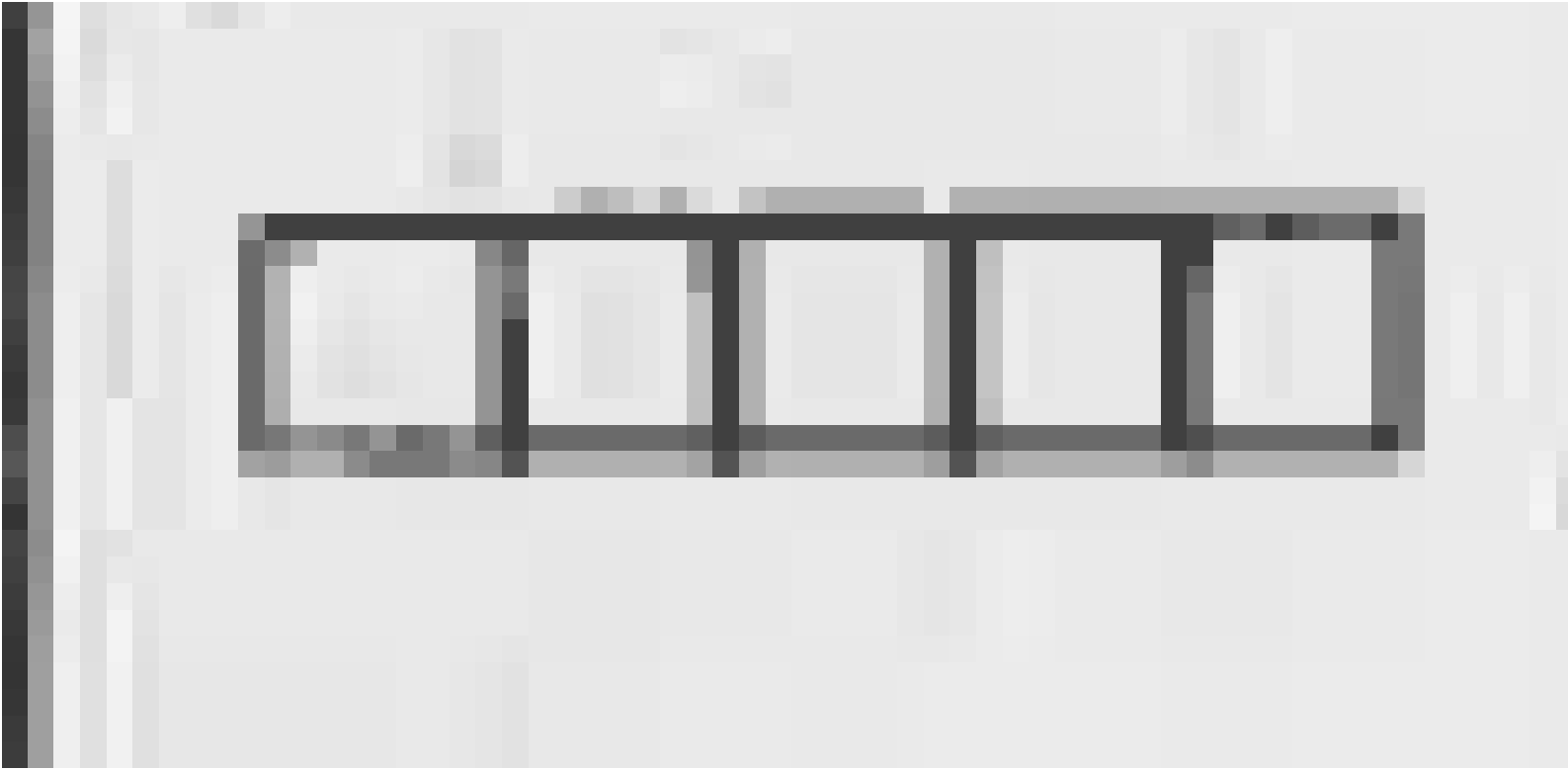

Let's look into the colours parts and fill the blank spaces according to instruction.

Ratio → coloured part and whole=?

Proper fraction =?

Percentage=?

Watch Video Solution

4.

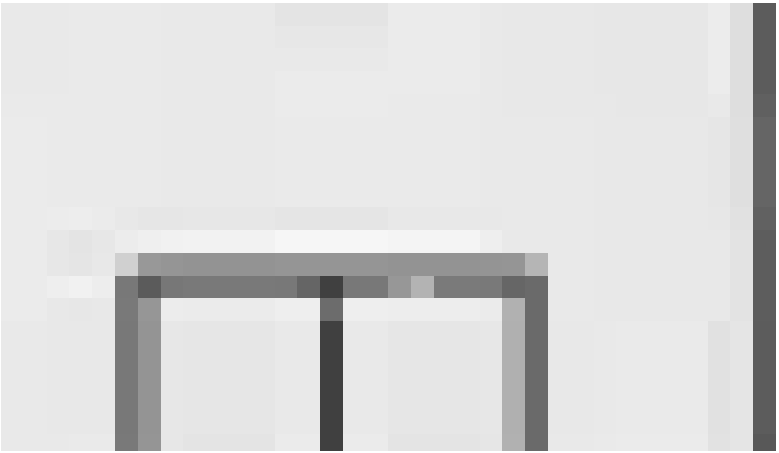

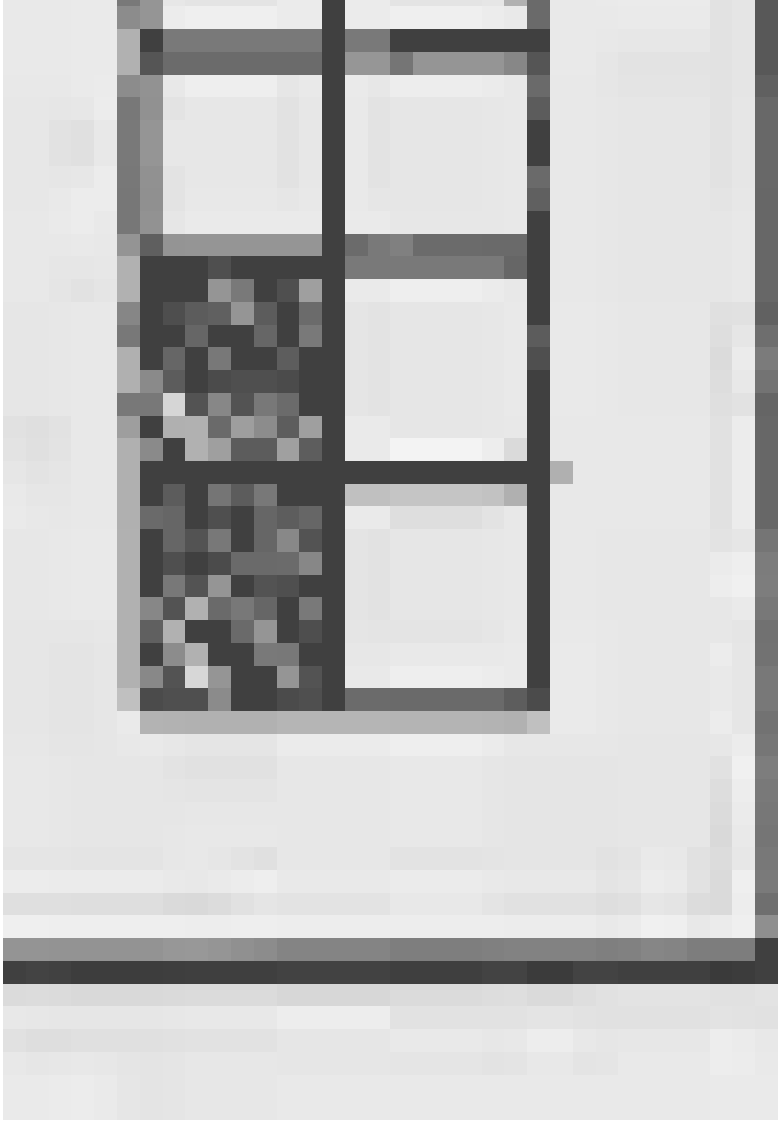

Let's look into the colours parts and fill the blank spaces according to instruction.

Ratio → coloured part : the whole = ?

Proper fraction= ?

Percentage =?

Watch Video Solution

5.

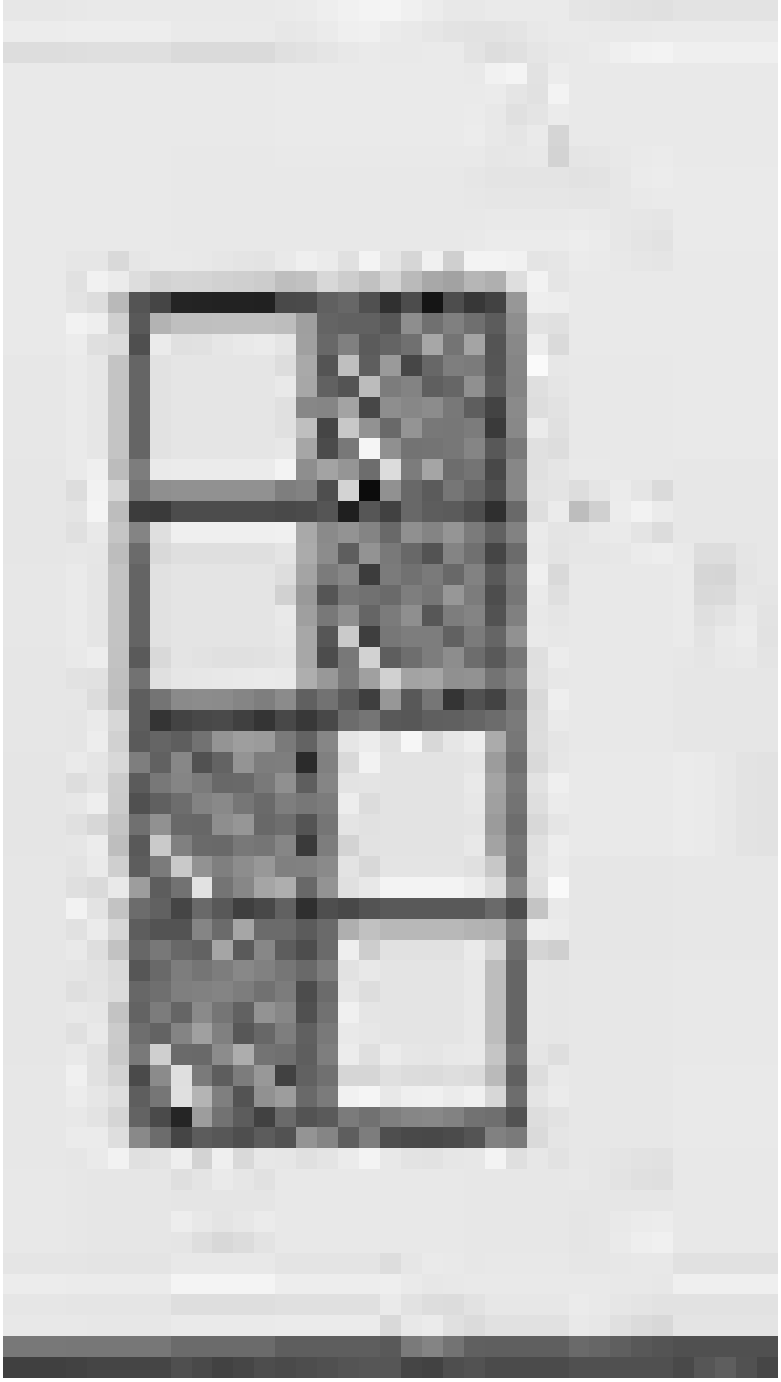

Let's look into the colours parts and fill the blank spaces according to instruction.

Ratio of coloured part and whole part → ?

Proper fraction → ?

Percentage → ?

Watch Video Solution

6. Now, let's write without looking at the illustration : Proper fraction: $\frac{5}{8}$

Decimal: ?

Percentage ?

Watch Video Solution

7. Now, let's write without looking at the illustration : Proper fraction: $\frac{2}{5}$

Decimal: ?

Percentage ?

Watch Video Solution

8. Now, let's write without looking at the illustration : Proper fraction: $\frac{11}{18}$

Decimal: ?

Percentage ?

Watch Video Solution

9. Now, let's write without looking at the illustration : Proper fraction: $\frac{5}{18}$

Decimal: ?

Percentage ?

Watch Video Solution

10. Now, let's write without looking at the illustration : Proper fraction: $\frac{7}{18}$

Decimal: ?

Percentage ?

Watch Video Solution