doubtnut
India's Number 1 Education App

BIOLOGY

BOOKS - PEARSON IIT JEE FOUNDATION

OUR ECOSYSTEM

Test Your Concepts Fill In The Blanks

1. _____ covers 0.78% of earth's surface.

Watch Video Solution

2. The type of the natural bioms which lack tree is _____

Watch Video Solution

3. Desert -like areas that has cold winters with snowfall throughout the long winter season is _____

Watch Video Solution

4. _____ is a mixed of woodland and grassland ecosystem.

Watch Video Solution

5. Biggest predator as seen in pampas regain is _____ .

Watch Video Solution

6. _____ is the largest desert in the world.

Watch Video Solution

7. The waters that can be degraded naturally are calld _____

Watch Video Solution

8. Creating forest manually or artificially is called _____-

Watch Video Solution

9. Producers help in converting energy from sunlight to _____ energy.

Watch Video Solution

10. The amount of energy _____ as it flows from lower trophic level to hight trophic level.

Watch Video Solution

11. _____ comes in the first trophic level.

Watch Video Solution

Test Your Concepts

1. For each of the following qustions four chices have been provided. Select the correct alternatives. _____ ecosystem is formed due to low rainfail per pyar year.

Watch Video Solution

2. For each of the following qustions four chices have been provided. Select the correct alternatives.

Flat fertile lands dominated by grasses are seen in the_____

Watch Video Solution

3. For each of the following qustions four chices have been provided. Select the correct alternatives.

Flat fertile lands dominated by grasses are seen in the_____

View Text Solution

4. For each of the following qustions four chices have been provided. Select the correct alternatives.

The coldest of all biomes is _____

A. desert

B. freshwater ecosystem

C. tropical rainforest

D. tundra

Answer: D

Watch Video Solution

5. For each of the following qustions four chices have been provided. Select the correct alternatives.

The prairies are included in _____

A. forest ecoxystem

B. grassland ecosystem

C. desert ecosystem

D. aquatic ecosystem

Answer: B

Watch Video Solution

6. For each of the following qustions four chices have been provided. Select the correct alternatives.

The plants like Cactus and other thorny shrubs can be seen in _____

A. desert ecosystem

B. Forest ecosystem

C. tundra ecosystem

D. aquatic ecosystem

Answer: A

Watch Video Solution

7. For each of the following qustions four chices have been provided. Select the correct alternatives.

Inter-connected food chain is called _____

A. trophic level

B. food web

C. pyramid

D. None of these

Answer: B

Watch Video Solution

Watch video solution

8. For each of the following qustions four chices have been provided. Select the correct alternatives.

which one of the following is not a threat to forest ?

A. Producers

B. Carnivoures

C. Herbivoures

D. Decomposers s

Answer: C

View Text Solution

9. For each of the following qustions four chices have been provided. Select the correct alternatives.

Which one of the following is not a threat to forest ? s

A. Commercial exploitation

B. Deforestation

C. Urbanization

D. Afforestation

Answer: D

Watch Video Solution

10. For each of the following qustions four chices have been provided. Select the correct alternatives.

Carbon dioxide from atmosphere reaches the biotic component through _____

A. respiration

B. photosynthesis

C. decomposition

D. fossil fuel burning

Answer: B

Watch Video Solution

11. For each of the following qustions four chices have been provided. Select the correct alternatives.

The process of planting trees wherever big trees and plants are removed is _____

A. Deforestation

B. Afforestation

C. Reforestation

D. Both (a) and (c)

Answer: C

Watch Video Solution

Mastering The Concepts Knowledge And Understanding

1. What is tundra ? Write the names of different types of tundra.

Watch Video Solution

2. What are the types of freshwater ecosystem ?

Watch Video Solution

3. It is difficult for the survival of plants and animals in hot and dry desert in general . Why ?

Watch Video Solution

4. How do hot and dry deserts differ from the semi-arid desert ?

Watch Video Solution

5. Give a note on Savannah.

Watch Video Solution

6. Give some examples for animals and plants which can be seen in desert ecosystem and tell us how they would adapt with the climate.

Watch Video Solution

7. Write a brief note on pampas.

Watch Video Solution

8. How do tropical grasslands differ from the temper - ate grasslands ?

Watch Video Solution

9. What are the main components of a forest ecosystem ?

Watch Video Solution

10. Write a short note on snow forest.

Watch Video Solution

11. Write any two differences between the temperate forest and tropical rainforest ecosysterms.

Watch Video Solution

12. Give a note on the various consequences of soil pollution.

Watch Video Solution

13. Explain food chain with the help of one example .

Watch Video Solution

14. Write a note on the significance of forest.

Watch Video Solution

15. What are the threats which a forest face ?

Watch Video Solution

16. Give a note on water pollution.

Watch Video Solution

Mastering The Concepts Application And Analysis

1. Mention the names of four types of grasslands.

Watch Video Solution

2. What are the types of desert ecosystem ?

Watch Video Solution

3. Describe carbon cycle.

Watch Video Solution

4.

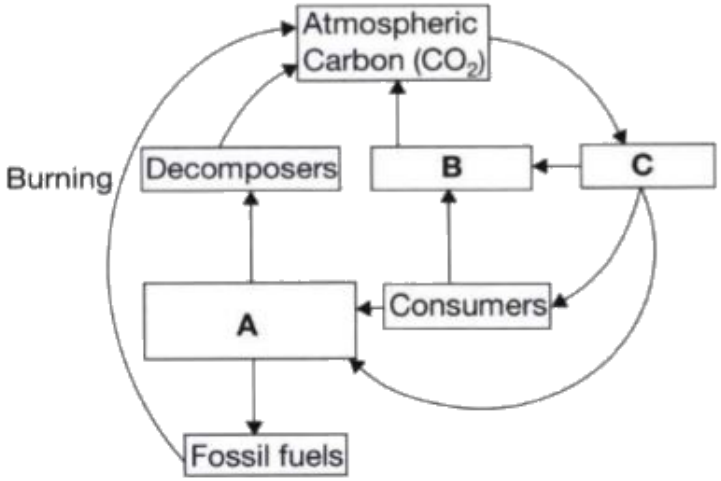

Complete the diagram with missing words.

View Text Solution

5. Is all the primary productivity available to a herbi- vore ? If not, why.

Watch Video Solution

6. What will happen if herbivores are removed from a grass type food chain ?

Watch Video Solution

7. Why do birds and mammals not hibernate during winter season unlike other animals ?

Watch Video Solution

8. Smaller food chains are more efficient as compared to larger ones. Why ?

Watch Video Solution

9. Why is it advised that automobiles should switch over to clearner fuels, like CNG and LPG ?

Watch Video Solution

Quick Recap

1. What are the components of an ecosystem ? Differentiate between them.

Watch Video Solution

2. Give a note on terrestrial ecosystem.

Watch Video Solution

3. What is Arctic tundra ?

Watch Video Solution

4. What is permafrost ?

Watch Video Solution

5. Define the trophic levels and mention the organisms that occupy in each trophic level.

Watch Video Solution

6. How does the deforestation affect wildlife ?

Watch Video Solution

7. What is air pollution ? What are the various reasons for air pollution ?

Watch Video Solution

8. What are the different methods to conserve forest ?

Watch Video Solution