doubtnut
India's Number 1 Education App

MATHS

BOOKS - NAVNEET PUBLICATION

JOINT BAR GRAPH

Question Bank

1. The number of saplings planted by schools on World Tree Day is given in the table

below.Draw a joint bar to show these figures.

School Name \ Name of sapling	Almond	Karanj	Neem	Ashok	Gulmohar
Nutan Vidyalaya	40	60	72	15	42
Bharat Vidyalaya	42	38	60	25	40

Watch Video Solution

2. The table below shows the number of people who had the different juices at a juice bar on a Saturday and Sunday. Draw a joint bar graph for this data.

Days \ Fruits	Sweet lime	Orange	Apple	Pineapple
Saturday	43	30	56	40
Sunday	59	65	78	67

Watch Video Solution

3. The following numbers of votes were cast at 5 polling booths during the Gram Panchayat elections. Draw a joint bar graph for this data.

Persons \ Booth No.	1	2	3	4	5
Men	200	270	560	820	850
Women	700	240	340	640	470

Watch Video Solution

4. The maximum and minimum temperatures of five Indian cities are given in the box. Draw a

joint bar graph for this data.

Temperature \ City	Delhi	Mumbai	Kolkata	Nagpur	Kapurthala
Maximum temperature	35	32	37	41	37
Minimum temperature	26	25	26	29	26

View Text Solution

5. The number of children vaccinated in one day at the government hospitals in Solapur and Pune are given in the table. Draw a joint bar graph for this data.

City \ Vaccine	D.P.T. (Booster)	Polio (Booster)	Measles	Hepatitis B
Solapur	65	60	65	63
Pune	89	87	88	86

Watch Video Solution

6. The percentage of literate people in the states of Maharashtra and Gujarat are given below. Draw a joint bar graph for this data.

State \ Year	1971	1981	1991	2001	2011
Maharashtra	46	57	65	77	83
Gujarat	40	45	61	69	79

Watch Video Solution

7.

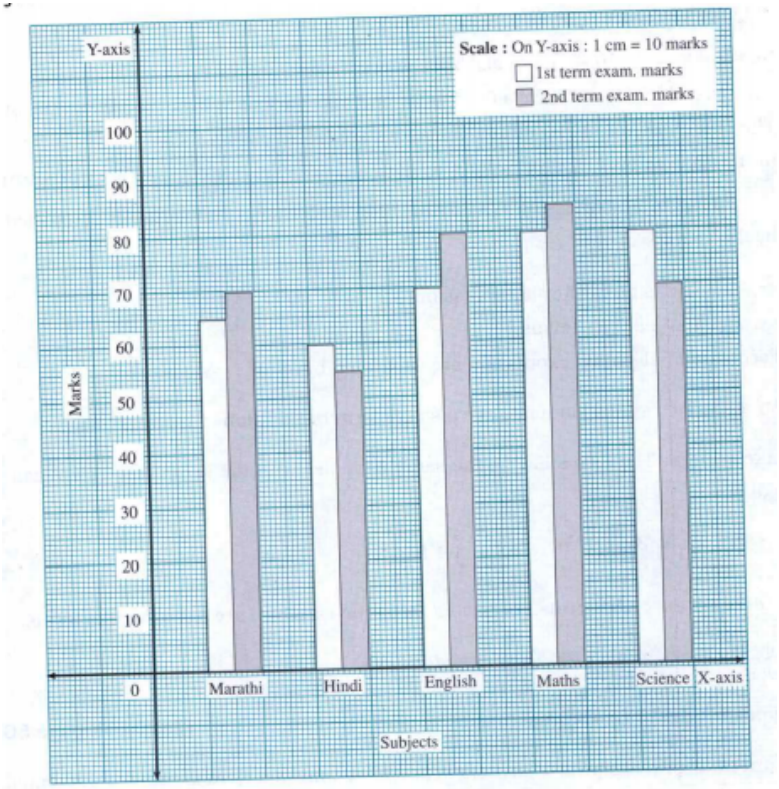

Study the joint bar graphs and answer the question given below :

In the joint bar graph below Govinda's first term and second term marks in some subjects are shown :

Write Govinda's marks in Marathi in the two examinations.

Watch Video Solution

8.

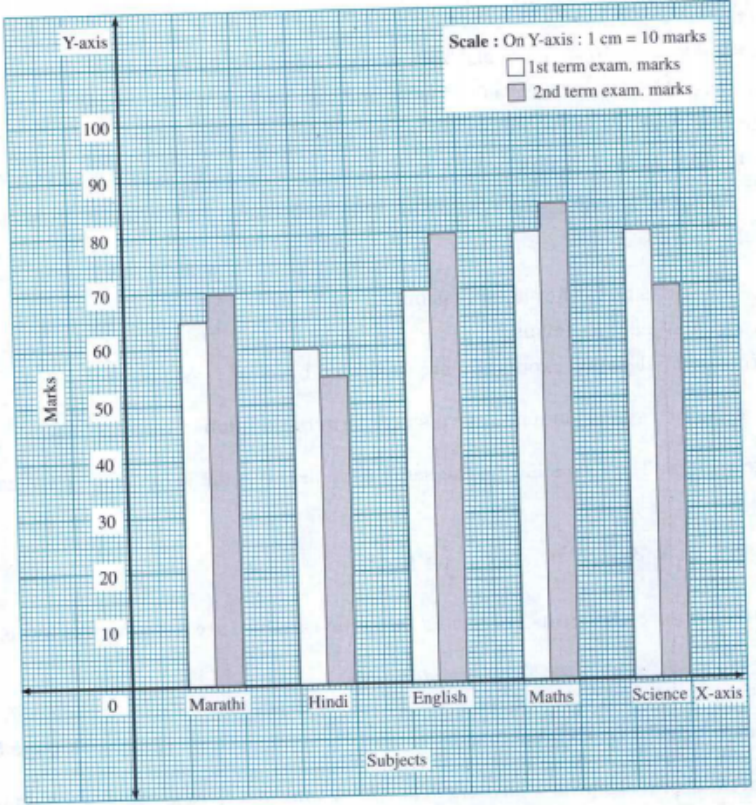

Study the joint bar graphs and answer the question given below :

In the joint bar graph below Govinda's first term and second term marks in some subjects are shown :

What was the increase in the Maths marks in the second term ?

Watch Video Solution

9.

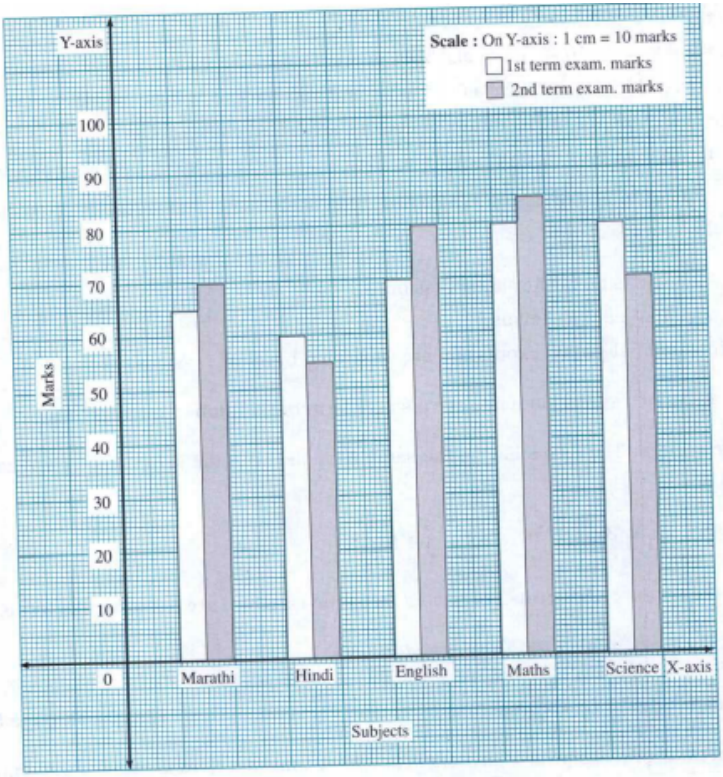

Study the joint bar graphs and answer the question given below :

In the joint bar graph below Govinda's first term and second term marks in some subjects are shown :

In which subject were his marks more than 80 in the second term examination ?

Watch Video Solution

10.

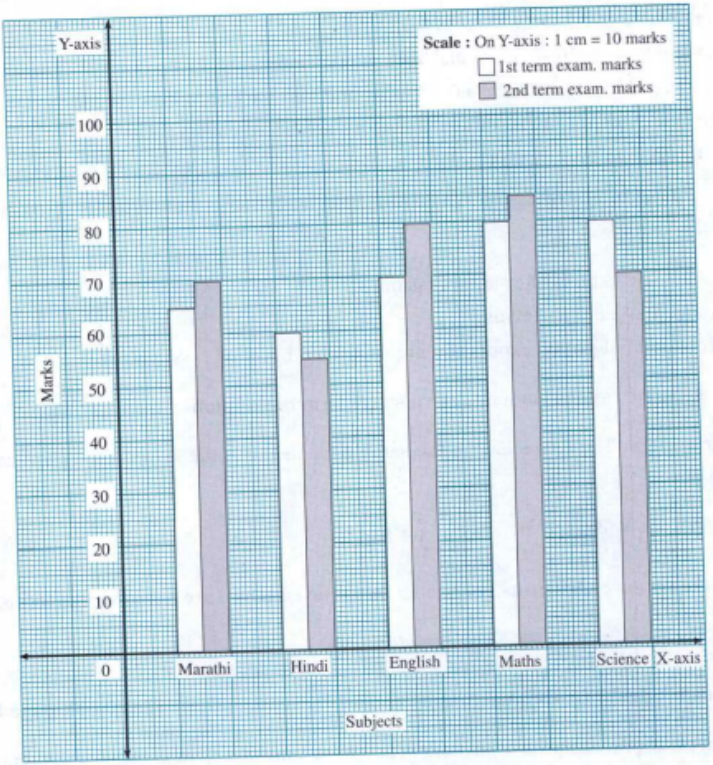

Study the joint bar graphs and answer the question given below :

In the joint bar graph below Govinda's first term and second term marks in some subjects are shown :

How many more marks did Govinda get in English in the second term ?

Watch Video Solution