doubtnut
India's Number 1 Education App

PHYSICS

BOOKS - NCERT EXEMPLAR

STARS AND SOLAR SYSTEM

Multiple Choice Questions

1. Morning star is the name given to

A. pole star

B. planet Jupiter

C. star Sirius

D. planet Venus

Answer: D

Watch Video Solution

2. Which of the following figures depicts the position of pole star correctly?

A. 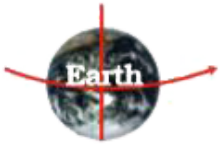

B. 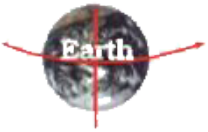

C. 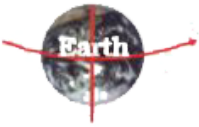

D. 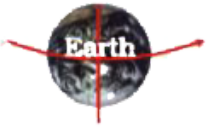

Answer: A

Watch Video Solution

3. Sun appears to move from east to west around the earth. This means that earth

rotates from

A. east to west

B. north to south

C. west to east

D. west to north

Answer: C

Watch Video Solution

4. An astronaut standing on the surface of the moon throws a ball upwards. The ball would

A. directly fall down from the point it is released.

B. hang in space.

C. go up and then come back to the surface of the moon

D. keep going up never to come back.

Answer: B

Watch Video Solution

5. Suppose a new planet is discovered between Uranus and Neptune. Its time period would be

A. less than that of Neptune.

B. more than that of Neptune.

C. equal to that of Neptune or Uranus

D. less than that of Uranus.

Answer: A

Watch Video Solution

6. The change in seasons on the earth occurs because

A. the distance between the earth and the sun is not constant

B. the axis of rotation of the earth is parallel to the plane of its orbit.

C. the axis of rotation of the earth is perpendicular to the plane of its orbit

D. the axis of rotation of the earth is tilted with respect to the plane of its orbit.

Answer: D

Watch Video Solution

7. The first of a month is the new moon day. On fifteenth of the same month, which of the following figures would represent the phase of the moon?

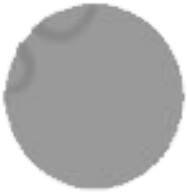

A.

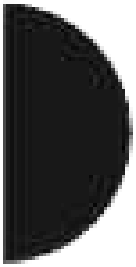

B.

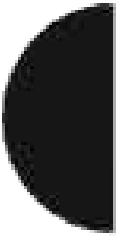

C.

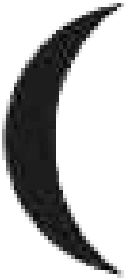

D.

Answer: A

Watch Video Solution

Very Short Answer Questions

1. Do stars emit light only during night?

Watch Video Solution

2. Paheli and Boojho observe a bright object in the night sky which was not twinkling. Paheli says, it is a star and Boojho says it is a planet. Who is correct?

Watch Video Solution

3. State whether the statement is true or false: The planet nearest to us is Jupiter.

Watch Video Solution

4. State whether the statement is true or false:

All the stars are at the same distance from us.

Watch Video Solution

5. State whether the statement is true of false:

The planets do not emit light of their own.

Watch Video Solution

6. State whether the statement is true of false: The planets keep changing their position with respect to stars.

Watch Video Solution

7. State whether the statement is true of false: The planet Venus appears in the eastern sky before sunrise

Watch Video Solution

8. State whether the statement is true of false: The plane in which the earth revolves around the sun is called equatorial plane of earth.

Watch Video Solution

9. John saw full moon on a particular day. After how many days will he be able to see the full moon again?

Watch Video Solution

10.

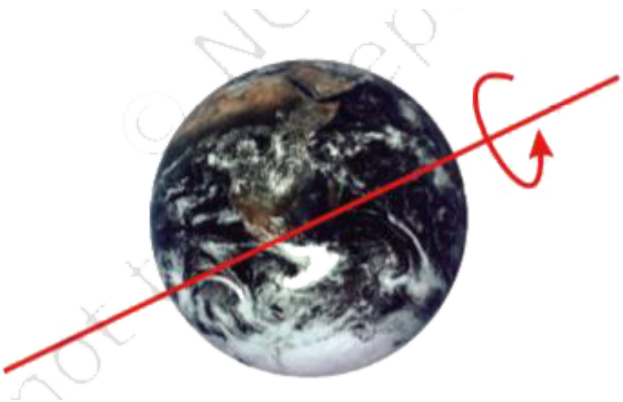

In the picture of rotating earth given as Fig. 17.3 mark the position of pole star.

Watch Video Solution

11.

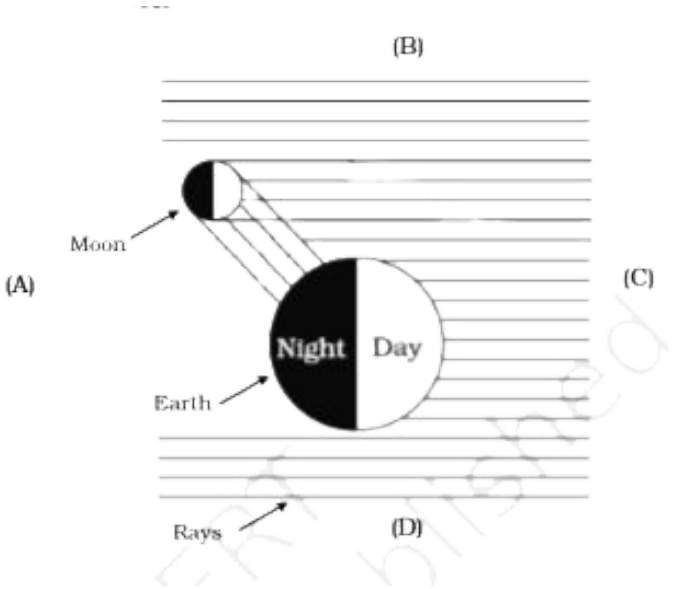

In the given Fig. 17.4 out of the positions A,B,C and D which will indicate the position of the sun? Draw the sun at the appropriate

position..

Watch Video Solution

12.

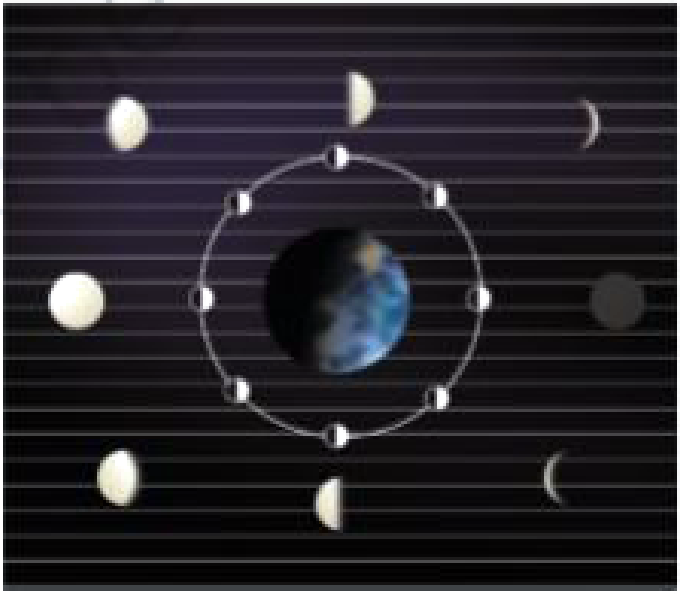

In Fig. 17.5 mark the arrows (←), (→), (↓), or (↑) to show the direction of sunlight

Watch Video Solution

Short Answer Questions

1. A star is ten light years away from the earth. Suppose it brightens up suddenly today. After how much time shall we see this change?

Watch Video Solution

2. Meteors are not visible during the daytime. Explain the reason.

Watch Video Solution

3. Why does the moon change its shape daily?

Watch Video Solution

4. Paheli saw the moon through a glass window at 8:00 p.m. She marked the position of the moon on the glass pane. She got up at 4 a.m. in the morning. Will the moon be visible at the same position?

Watch Video Solution

Long Answer Questions

1. Suppose the moon emits light of its own. Would it still have phases? Justify your answer.

Watch Video Solution

2.

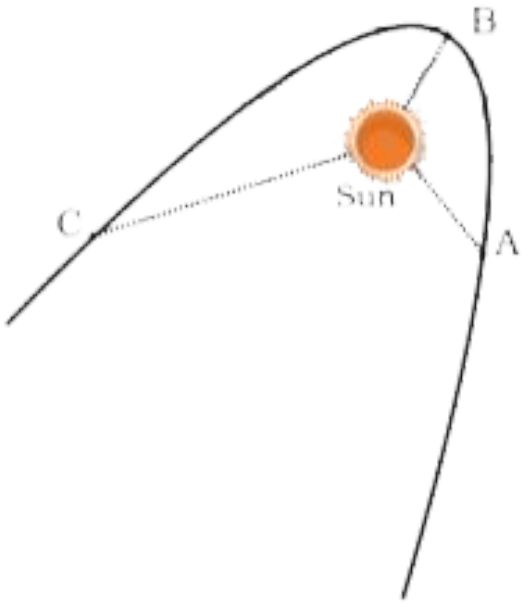

Fig. 17.6 shows comets without their tail. Show the tails of the comets at position A, B, and C. In which position will the tail be

longest?

Watch Video Solution

3. Explain why we always see the same side of moon.

Watch Video Solution

4. 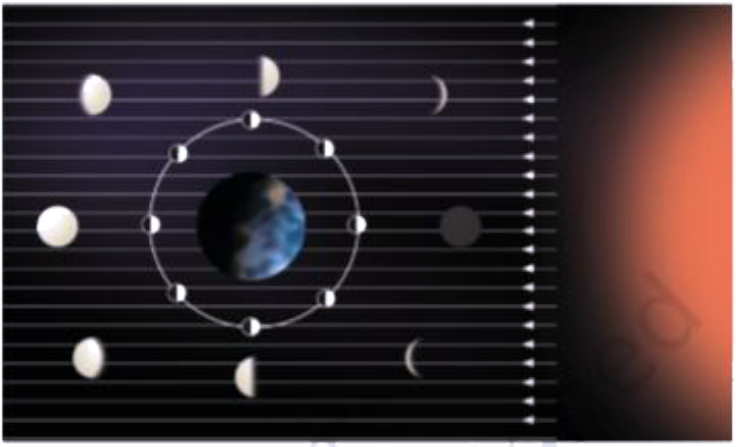

Look at Fig. 17.7 carefully and answer the following question:

(a) In which part of the sky would you see the full moon in the evening?

(b) In which part of the sky would you see the crescent moon in the evening?

Watch Video Solution

5.

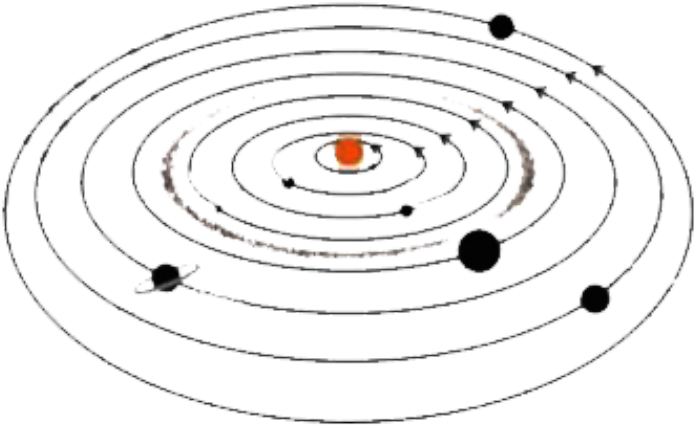

Write the names of all planets in Fig. 17.8

Watch Video Solution

6. Suppose the distance between earth and sun becomes half of its present distance. What is likely to happen to life?

Watch Video Solution

7. Explain with a diagram how you can locate pole star with the help of the constellation Great Bear (Ursa Major).

Watch Video Solution