doubtnut
India's Number 1 Education App

SOCIAL SCIENCE

BOOKS - X BOARDS

SOCIAL SCIENCE 2012-13 (OUTSIDE DELHI)

Questions

1. Who brought the first printing press to India?

View Text Solution

2. In which non-conventional source of energy is India referred to as a super power?

View Text Solution

3. What does Universal Adult Suffrage stand for?

View Text Solution

4. What is the term used for a person who believes in equal rights and opportunities for women and men?

View Text Solution

5. What is disguised unemployment?

View Text Solution

6. What is meant by 'fair globalization'?

View Text Solution

7. Which body supervises the functioning of formal sources of loans?

View Text Solution

8. Many a times introduction of new crops make the difference between life and death.' Explain the statement with the example of introduction of potato crop in Europe.

View Text Solution

9. In which three ways did the British and the Indian manufacturers and traders advertise their goods? .

View Text Solution

10. How did the printers manage to attract the people, Targely illiterate, towards printed

View Text Solution

11. What are the mai fearures of the novel 'Sevasadan' written by Munshi Premchand ? Mention any three.

View Text Solution

12. Why was the decade of 1830s known as great economic hardship in Europe? Explain any three reasons.

View Text Solution

13. Which were the two types of demands mentioned by Gandhiji in his letter to Viceroy Irwin on 31st January 1930? Why was abolition of 'salt tax' most stirring demand? Explain.

View Text Solution

14. Describe any three different rain water harvesting systems practised in India:

View Text Solution

15. How are means of transport and communication complementary to each other? Explain with three examples.

View Text Solution

16. Explain with examples how do some countries face foundational challenge of democracy.

View Text Solution

17. Analyse hree major challenges before countries which do not demcratic from of governments.

View Text Solution

18. How far do you agree with the statement that power sharing is keeping with the spirit of democracy?

View Text Solution

19. "Cheap and affordable credit is essential for poor households both in rural and urban areas."

View Text Solution

20. With the example of sugarcane, explain the interdependence of all the three sectors of the economy. .

View Text Solution

21. Why did Gandhiji start the 'Civil Disobedience Movement'? Explain any four features of Civil Disobedience Movement.

View Text Solution

22. "Advancement of international trade of a county as an index UE IS E prosperity." Justify the statement with five arguments.

View Text Solution

23. Why is it necessary to conserve mineral resources ? Suggest any four ways to conserve mineral resources.

View Text Solution

24. 'No party system is ideal for all countries and in all situations." Justify the statement with five arguments.

View Text Solution

25. Why has federalism succeeded in India? What policies adopted by India has ensured this success?

View Text Solution

26. Explain any five fields other than income where development is needed.

View Text Solution

27. How has improvement in technology stimulated the globalization process? Explain with five examples.

View Text Solution

28.

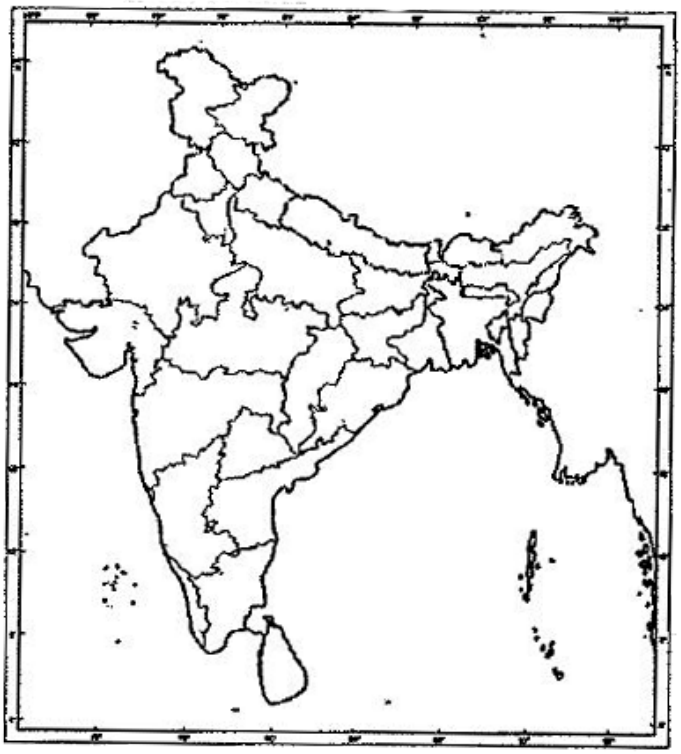

(A) Locate and label the place on the given outline political map of India:

(a) The place where the Jallianwala Bagh Massacre took place.

(b) The place where the Indian National

Congress Session was held in 1927

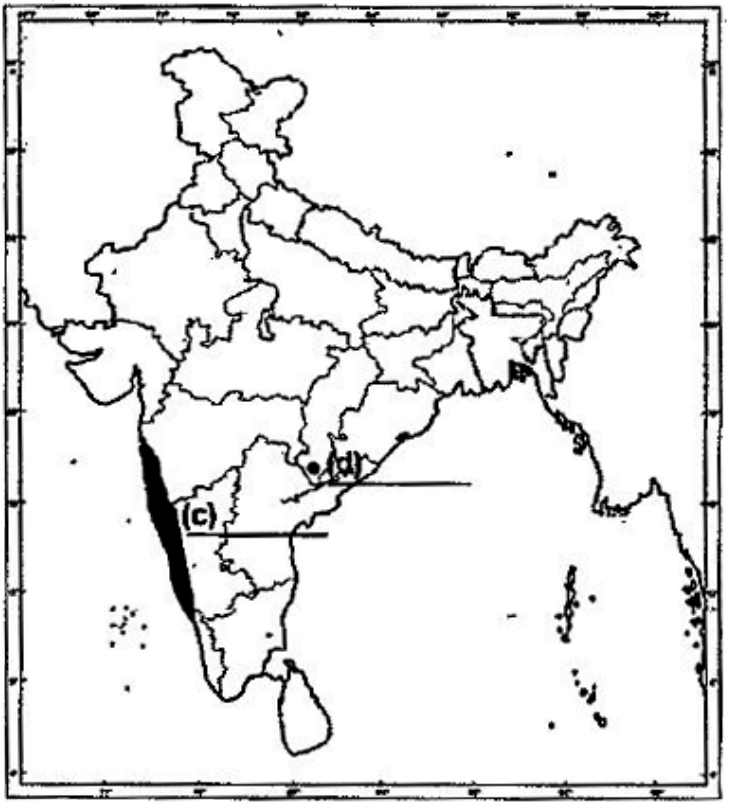

B. The following features are to be located and labelled on the given India political outline map :

(a) Kandla - Major Sea port

(b) Hirakud Dam

Identify the features marked on the same given India political map and write their names :

(c) A type of Soil

(d) Iron Ore Mine

View Text Solution

29. Name the place where the Jallianwala Bagh Massacre took place.

View Text Solution

30. Name the place where Indian National Congress Session was heild in 1927.

View Text Solution

31. Which type of soil is found in Assam ?

View Text Solution

32. Hirakud Dam is located in which State ?

View Text Solution

33. Name the Iron and Steel plant located in Odisha (Orissa).

View Text Solution