doubtnut
India's Number 1 Education App

SOCIAL SCIENCE

BOOKS - X BOARDS

SOCIAL SCIENCE PAPER 2013-14

Questions

1. Who developed the first printing press ?

View Text Solution

2. Which mineral is formed by decomposition of rs leaving a residual mass of ithd maierial ?

View Text Solution

3. Which special privilege is given to recognised political parties by the Election Commission?

View Text Solution

4. hat status has been given to the Hindi language by the Constitution of India?

View Text Solution

5. Production of a commodity, mostly through the natural process is an activity of which sector?

View Text Solution

6. Mrs. Sharma bought a packet of dal from her local grocer. When she came back home and began cooking the dal, she could not find the best before date on the packet. So, she had to cook the entire packet of dal. Which consumer right is being violated here?

View Text Solution

7. What is Human Development Index?

View Text Solution

8. Explain the idea of Satyagraha according to Gandhiji.

View Text Solution

9. Describe any three suppressive measures taken by the British administration to clampdown on nationalists.

View Text Solution

10. How were the silk routes a good example of vibrant pre-modern trade and cultural links? Explain.

View Text Solution

11. How.did a series of inventions in the 18th century increase the efficiency of each step of production process in the cotton textile industry?

View Text Solution

12. Given any three reasons favouring shift from hand printing to mechanical priting China ?

View Text Solution

13. Jawaharlal Nehru proudly proclaimed the dams as the temples of modern India Analyze this statement.

View Text Solution

14. Why is the issue of sustainability relevant for development?

View Text Solution

15. Describe in brief the three challenges faced by democray

View Text Solution

16. 'Democracy is seen to be good in principle, but felt, to be not so good in practice.' Justify

the statement with suitable arguments.

View Text Solution

17. Explain any three consequences of the majoritarian policies adopted by the Sri Lankan government.

View Text Solution

18. What are final goods and intermediate goods? How do they help in calculating (GDP)

Gross Domestic Product?

View Text Solution

19. How does money solve the problem of double coincidence of wanfs? Explain with an example.

View Text Solution

20. Explain any five social and administrative reforms introduced by Napoleon in regions

under his control.

View Text Solution

21. What is trade? Why is 'tourism' considered as a trade and industry?

View Text Solution

22. Agriculture' and 'Industry' are complementary to each other. Explain with five examples.

View Text Solution

23. Why do we need political parties? Explain.

View Text Solution

24. What was the Feminist Movement ? Explain the political demands of the Feminist Movemnts in India.

View Text Solution

25. How does exploitation of consumers take place in the market? Explain with any five facts.

View Text Solution

26. Explain the importance of the service sector.

View Text Solution

27.

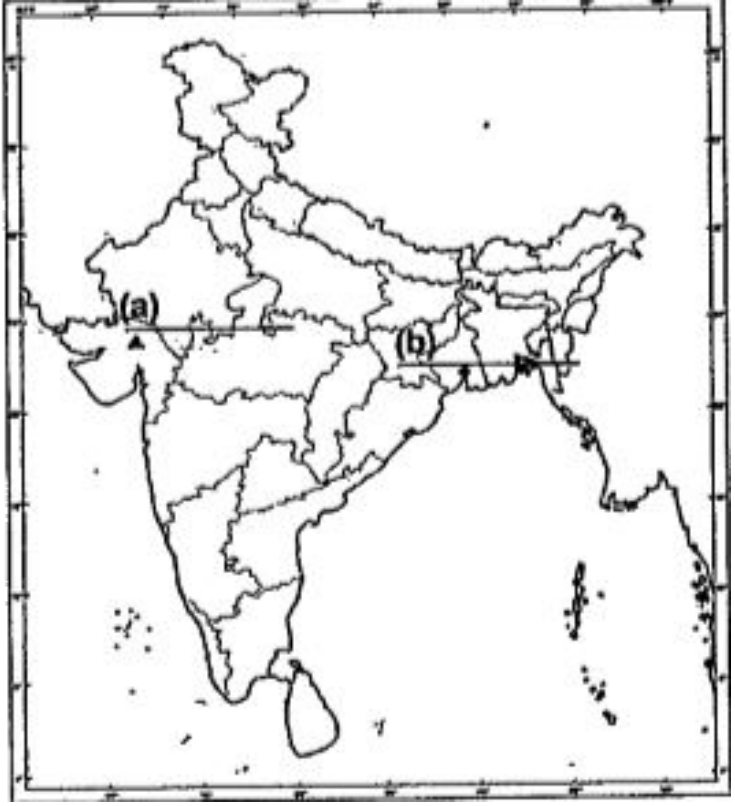

(A) Two features 'a' and 'b' are marked on the given political outline map of India. Identify these features with the help of the following information and write their correct names on the lines marked near them:

(a) The place where the Indian National Congress Session was held in September 1920.

(b) The place where the cotton mill workers' Satyagraha was organised in 1918.

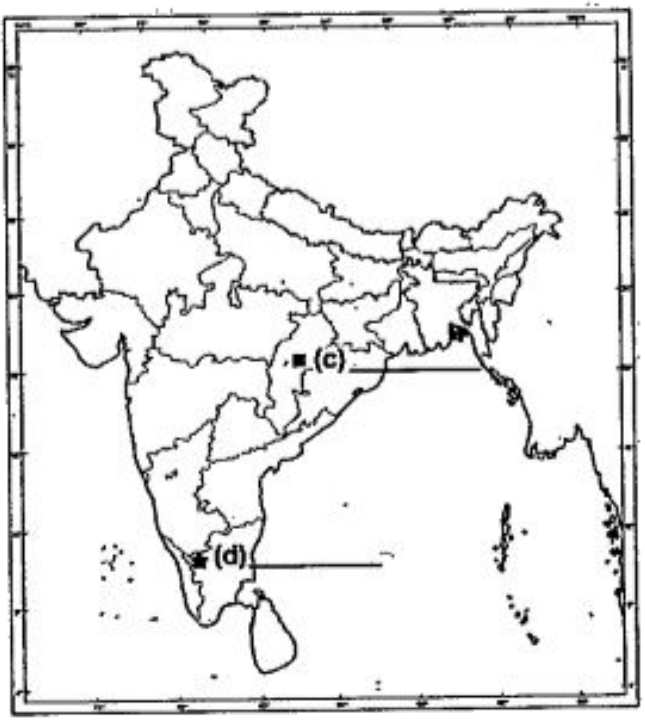

(B) The following features are to be located and labelled on the given India political outline map:

(a) Raja Sansi - International Airport - A

(b) Harduaganj - Thermal Power Plant

Identify the features marked on the same

given India political map and write their names:

(c) Iron and Steel Plant

(d) Cotton Textile Centre

(a) Name the place where the Indian National Congress session was held in September 1920.

(b) At which place did the cotton mull workers start the Satyagraha in 1918?

(c) In which state is Bhilai-iron and steel plant located?

(d) Name the state where Coimbatore textile centre is located.

(e) In which city Raja Sansi international airport is located?

View Text Solution