doubtnut
India's Number 1 Education App

SOCIAL SCIENCE

BOOKS - X BOARDS

SOCIAL SCIENCE PAPER 2014-15

Questions

1. What was the major change that occurred in the political and constitutional scenario due to the French Revolution in Europe ?

View Text Solution

2. Which rock consists of a single mineral only ?

View Text Solution

3. If all the decisions of a political party are made by a single family and all other members are neglected, then what challenge is being faced by that party ?

View Text Solution

4. What measure was adopted by the democratically elected government of Sri Lanka to establish Sinhala Supremacy ?

View Text Solution

5. Why had the Indian Government put barriers to foreign trade and foreign investment after independence ? State any one reason.

View Text Solution

6. What is the advantage of per capita income ? Mention any one.

View Text Solution

7. ' The Congress was reluctant to include the demands of industrial workers in its programme of struggle. Analyse the reasons.

View Text Solution

8. Describe the events of French Revolution which had influenced the people belonging to other parts of Europe ?

View Text Solution

9. ' The silk routes are a good example of vibrant pre - modern trade and cultural links between distant parts of the world." Explain how.

View Text Solution

10. Describe any three main reasons for the decline of textile exports from India in the 19th century.

View Text Solution

11. Highlights any three circumstances that led to the intermingling of the hearing culture and the reading culture.

View Text Solution

12. How did the printing technique begin in India ? Explain.

View Text Solution

13. How is the mining activity injurious to the health of the miners and environment ? Explain .

View Text Solution

14. Mention any three features of arid soils.

View Text Solution

15. What is a multi - party system ? Why has India adopted a multi - party system ? Explain .

View Text Solution

16. ' The Government of India gives holidays for the festivals of most of the religions. Why is it so ? Give your viewpoint.

View Text Solution

17. Explain the status of women's representation in India's legislative bodies.

View Text Solution

18. Why is NREGA also called the Right to Work ? Explain.

View Text Solution

19. " Nationalism spreads when people begin to believe that they are all part of the same nation." Support the statement.

View Text Solution

20. Why is it necessary for the banks and cooperative societies to increase their lending facilities in rural areas ? Explain.

View Text Solution

21. Analyse the physiographic and economic factors that have influenced the distribution pattern of the railway network in our country.

View Text Solution

22. Suggest any five measures to control land degradation in India.

View Text Solution

23. Explain the factors that have led to the weakening of the cast system in India.

View Text Solution

24. Describe any five major functions of political parties.

View Text Solution

25. Describe any five conditions or aspects that you would consider before accepting a job?

View Text Solution

26. How are deposits with the banks beneficial for an individual as well as for the nation. Explain with examples.

View Text Solution

27.

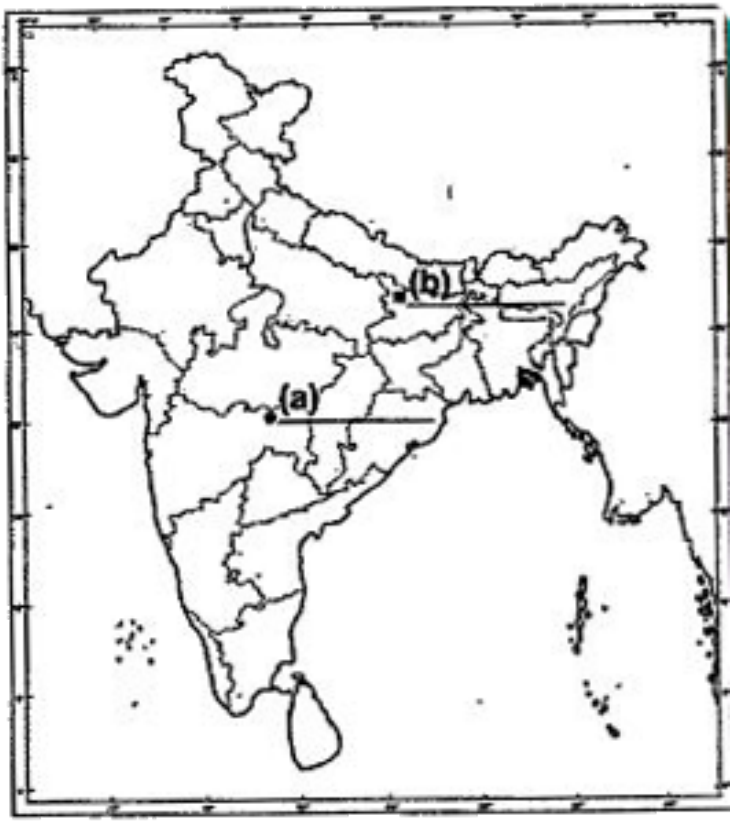

Two features ' a ' and ' b ' are marked on the given political outline map of India Identify these features with the help of the following information and write their correct names on the lines marked near them :

(a) The place where the Indian National Congress Session was held in December 1920 .

(b) The place where the Movement of Indigo

Planters took place.

Q.

View Text Solution

28.

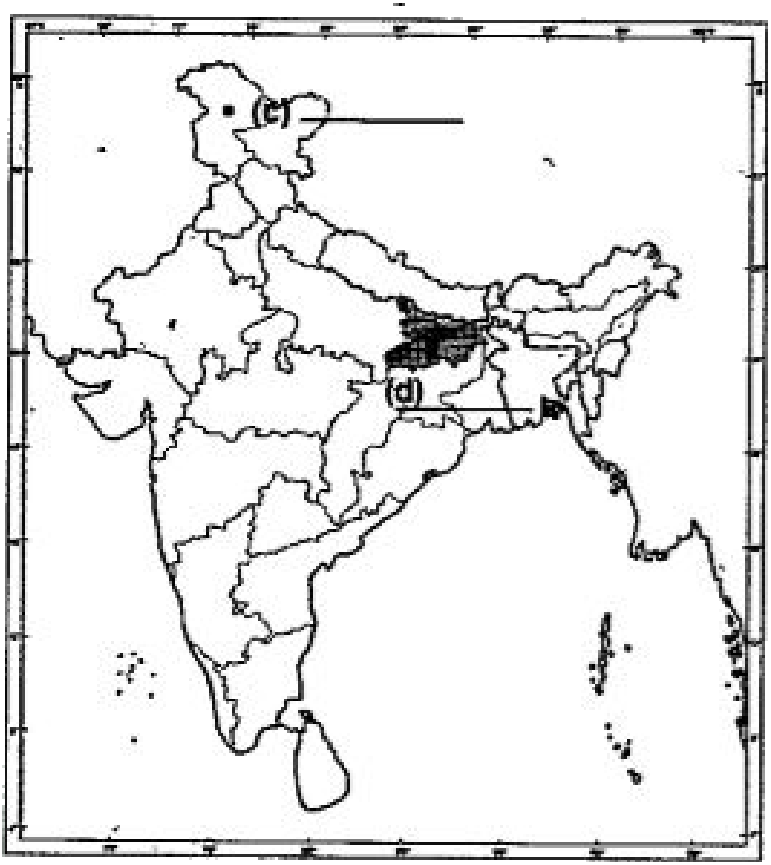

The following features are to be located and labelled on the given India political outline map :

(a) Gandhinagar - Software Technology Park

(b) Bokaro - Iron and Steel Plant

Identify the features marked on the same given India political map and write their names :

(c) Terminal station of North - South Corridor

(d) Major Rice Producing State

View Text Solution

29. (a) Name the place where the Indian National Congress Session was held in December 1920 .

(b) Where did the movement of Indigo Planters take place ?

(c) In which State are Kudremukh iron - ore mines located ?

(d) Name the eastern terminal station of East - West Corridor.

(e) In which State is Gandhinagar Software Technology Park located ?

View Text Solution