doubtnut
India's Number 1 Education App

SOCIAL SCIENCE

BOOKS - X BOARDS

SOCIAL SCIENCE PAPER 2015-16

Questions

1. Which brothers of Germany contributed in compiling the text for children ?

View Text Solution

2. Why are there a wide range of colours, hardness, crystal forms, lustre and density found in minerals ?

View Text Solution

3. What is meant by the system of checks and balances ?

View Text Solution

4. Name any one political party that has national level political organisation but not recognised as a national political party.

View Text Solution

5. Differentiate between investment and foreign investment.

View Text Solution

6. In which sector does government own most of the assets and provides the basic services?

View Text Solution

7. Suppose you have to buy a packed bottle for drinking water in your journey. Which logo will you like to see to be sure about its quality?

View Text Solution

8. The Civil Disobedience Movement was different from the Non-Cooperation Movement. Support the statement with examples.

View Text Solution

9. How had the female figures become an allegory of the nation during nineteenth century in Europe Analyse.

View Text Solution

10. What attracted the Europeans to Africa? Give any three reasons.

View Text Solution

11. Why was getting jobs in the British mills always difficult for the workers in the 19th century? Give reasons.

View Text Solution

12. What was protestant Reformation ?

View Text Solution

13. Explain any three causes of water scarcity.

View Text Solution

14. The textile industry is the only industry in the country which is self-reliant and complete in the value chains justify the statement.

View Text Solution

15. How does religion influence the political set up in our country? Explain.

View Text Solution

16. 'In a democracy, political expression of social division is very normal and can be Healthy". Justify this statement with suitable arguments.

View Text Solution

17. Democratic government is legitimate government? Support the statement with arguments.

View Text Solution

18. Why do people look at a mix of goals for development? Explain.

View Text Solution

19. "The credit activities of the informal sector should be discouraged." Support the statement with arguments.

View Text Solution

20. Highlight the importance of petroleium. Explain the occurrence of petroleum in India.

View Text Solution

21. What is the need for conservation of water resources? Suggest three measures to conserve water resources.

View Text Solution

22. All over the world, people express their dissatisfaction with the failure of political parties to perform their functions well. Analyse the statement with arguments.

View Text Solution

23. Highlight the reasons for the increase in the feeling of alienation among the Sri Lankan Tamils after independence.

View Text Solution

24. State any five features each of public sector and private sector.

View Text Solution

25. What is globalisation? Describe the role of Multinational Corporations (MNCs) in promoting globalisation process.

View Text Solution

26. (A) Locate and label the place on the given outline political map of India:

(a) The place where the Indian National Congress Session was held in 1929.

(b) The place associated with the calling off the Non- Cooperation Movement.

Q.

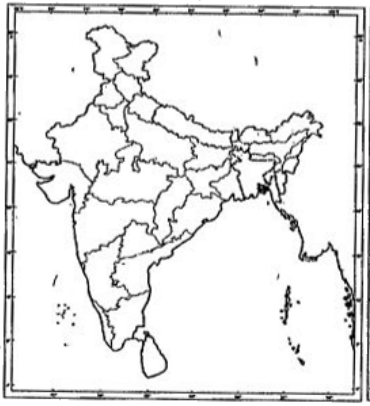

Ans.

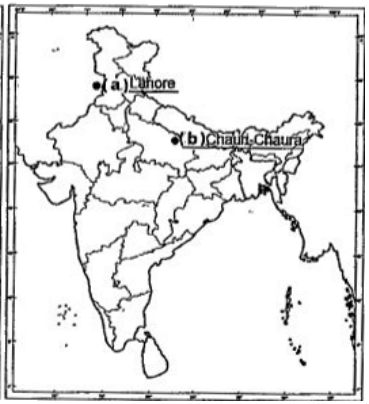

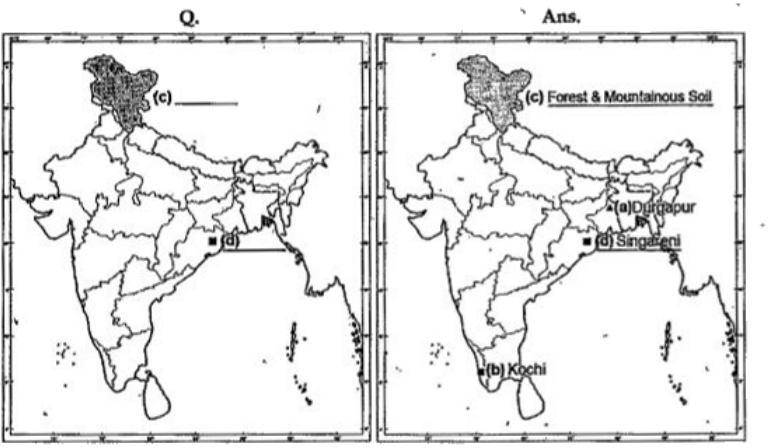

(B) The following features are to be located and labelled on the given India political outline map:

(a) Durgapur-Iron and Steel Plant

(b) Kochi-Major Seaport Identify the features marked on the same given India political map and write their names:

(c) A Soil Type

(d) Coal Mine

(a) Name the place where the Indian National Congress Session was held in 1927.

(b) Name the state where the Indigo planters organised satyagraha.

(c) In which state is Ankleshwar oil field located?

(d) In which state is Durgapur, iron and-steel plant located?

(e) Name the southern most major seaport of India:

View Text Solution