doubtnut
India's Number 1 Education App

MATHS

BOOKS - SWAN PUBLICATION

ARITHMETIC PROGRESSIONS

Exercise 5 1

1. In which of the following situations, does the list of numbers involved make an arithmetic progression, and why ? :- The taxi

fare after each km when the fare is $ 15 for the first km and $ 8 for each additional km.

Watch Video Solution

2. In which of the following situations, does the list of numbers involved make an arithmetic progression, and why ? :- The amount of air present in a cylinder when a vacuum pump removes $\frac{1}{4}$ of the air remaining in the cylinder at a time.

Watch Video Solution

3. In which of the following situations, does the list of numbers involved make an arithmetic progression, and why ? :-The cost of digging a well after every metre of digging, when it costs $150 for the first metre and rises by $50 for each subsequent metre.

Watch Video Solution

4. The amount of money in the account every year, when Rs 10000 is deposited at compound

interest at 8% per annum.

Watch Video Solution

5. Write first four terms of the AP, when the first term a and the common difference d are given as follows :- a=10, d=10 .

Watch Video Solution

6. Write first four terms of the AP, when the first term a and the common difference d are

given as follows :- a=-2 , d=0 .

Watch Video Solution

7. Write first four terms of the AP, when the first term a and the common difference d are given as follows :- a=4, d= -3.

Watch Video Solution

8. Write first four terms of the AP, when the first term a and the common difference d are

given as follows :- a=-1 , d $\frac{1}{2}$.

Watch Video Solution

9. Write first four terms of the AP, when the first term a and the common difference d are given as follows :- a=-1.25 , d=-0.25 .

Watch Video Solution

10. For the following A.P.s, write the first term and the common difference :- 3,1,-1,-3.... .

Watch Video Solution

11. For the following A.P.s, write the first term and the common difference :- -5,-1,3,7,... .

Watch Video Solution

12. For the following A.P.s, write the first term and the common difference :- $\frac{1}{3}, \frac{5}{3}, \frac{9}{3}, \frac{13}{3}, \ldots$.

Watch Video Solution

13. For the following A.P.s, write the first term and the common difference :- 0.6, 1.7, 2.8, 3.9... .

Watch Video Solution

14. Which of the following are APs ? If they form an AP,find the common difference d and write three more terms. :- 2,4,8,16 .

Watch Video Solution

15. Which of the following are APs ? If they form an AP,find the common difference d and write three more terms. :- 2,5/2,3,7/2 ,... .

Watch Video Solution

16. Which of the following are APs ? If they form an AP,find the common difference d and write three more terms. :- -1.2,-3.2, -5.2, -7.2, ...

Watch Video Solution

17. Which of the following are APs ? If they form an AP,find the common difference d and write three more terms. :- -10, -6, -2,2,...

Watch Video Solution

18. Which of the following are APs ? If they form an AP,find the common difference d and write three more terms. :- $3, 3+\sqrt{2}, 3+2\sqrt{2}, 3+3\sqrt{2}, \ldots$

Watch Video Solution

19. Which of the following are APs ? If they form an AP,find the common difference d and write three more terms. :- 0.2, 0.22, 0.222, 0.2222, ...

Watch Video Solution

20. Which of the following are APs ? If they form an AP,find the common difference d and write three more terms. :- 0,-4,-8,-12, ...

Watch Video Solution

21. Which of the following are Aps? If they form an AP, find the common difference d and write three more terms.

$$-\frac{1}{2}, -\frac{1}{2}, -\frac{1}{2}, -\frac{1}{2}, \ldots$$

Watch Video Solution

22. Which of the following are APs ? If they form an AP,find the common difference d and write three more terms. :- 1,3,9,27, ...

Watch Video Solution

23. Which of the following are APs ? If they form an AP,find the common difference d and write three more terms. :- a,2a,3a,4a , ...

Watch Video Solution

24. Which of the following are APs ? If they form an AP,find the common difference d and write three more terms. :- $a, a^2, a^3, a^4, ...$

Watch Video Solution

25. Which of the following are APs ? If they form an AP,find the common difference d and write three more terms. :- $\sqrt{2}, \sqrt{8}, \sqrt{18}, \sqrt{32},$ ...

Watch Video Solution

26. Which of the following are APs ? If they form an AP,find the common difference d and write three more terms. :- $\sqrt{3}, \sqrt{6}, \sqrt{9}, \sqrt{12}$, ...

Watch Video Solution

27. Which of the following are APs ? If they form an AP,find the common difference d and write three more terms. :- $1^2, 3^2, 5^2, 7^2, ...$

Watch Video Solution

28. Which of the following are APs ? If they form an AP,find the common difference d and write three more terms. :- $1^2, 5^2, 7^2, 73, ...$

Watch Video Solution

Exercise 5 2

1. Fill in the blanks in the following table, given that a is the first term, d the common difference and a_n the nth term of the AP:

a	d	n	a_n
7	3	8	...
-18	...	10	0
...	-3	18	-5
-18.9	2.5	...	3.6
3.5	0	105	...

.

Watch Video Solution

2. Choose the correct choice in the following and justify :- 30th term of the AP : 10, 7, 4..... Is

A. 97

B. 77

C. -77

D. -87

Answer: C

Watch Video Solution

3. Choose the correct choice in the following and justify :- 11th term of the AP : -3, $-\frac{1}{2}$, 2,..... Is

A. 28

B. 22

C. -38

D. $-48\frac{1}{2}$

Answer: B

Watch Video Solution

4. In the following APs, find the missing terms in the boxes :

(i) 2, $\square$, 26

(ii) $\square$, 13, $\square$, 3

(iii) 5, $\square$, $\square$, $9\frac{1}{2}$

(iv) -4, $\square$, $\square$, $\square$, $\square$, 6

(v) $\square$, 38, $\square$, $\square$, $\square$, -22

Watch Video Solution

5. In the following APs,find the missing terms in the boxes :- $\square$, 13, $\square$, 3 .

Watch Video Solution

6. In the following APs,find the missing terms in the boxes :- 5, $\square$, $\square$, $9\frac{1}{2}$.

Watch Video Solution

7. In the following APs,find the missing terms in the boxes :- $-4, \square, \square, \square, \square 6$.

Watch Video Solution

8. In the following APs,find the missing terms in the boxes :- $\square, 38, \square, \square, \square, -22$.

Watch Video Solution

9. Which term of the A.P. 3, 8, 13, 18,..... is 78?

Watch Video Solution

10. Find the number of terms in each of the following APs :- 7, 13, 19,..., 205 .

Watch Video Solution

11. Find the number of terms in each of the following APs :- 18,$15\frac{1}{2}$,13...., -47 .

Watch Video Solution

12. Is -150 a term of AP 11, 8, 5,2,...? Why?

Watch Video Solution

13. Find the 31st term of an AP whose 11th term is 38 and 16th term is 73.

Watch Video Solution

14. An AP consists of 50 terms of which 3rd term is 12 and the last term is 106. Find the

29th term.

Watch Video Solution

15. If the 3rd and 9th terms of an A.P. are 4 and - 8 respectively, which term of this A.P. is zero.

Watch Video Solution

16. The 17th term of an AP exceeds its I0th term by 7. Find the common difference,

Watch Video Solution

17. Which term of the A.P. 3, 15, 27, 39, ... will be 132 more than its 54th term?

Watch Video Solution

18. Two APs have the same common difference.The difference between their 100th terms is 100, what is the difference between their 1000th terms ?

Watch Video Solution

19. How many three-digits numbers are divisible by 7 ?

Watch Video Solution

20. How many multiples of 4 lie between 10 and 250 ?

Watch Video Solution

21. For what value of n,are the nth terms of two A.P.s 63, 65, 67... and 3, 10, 17... equal?

Watch Video Solution

22. Determine the A.P. whose third term is 16 and 7th term exceeds the 5th term by 12.

Watch Video Solution

23. Find the 20th term from the last term of the AP : 3, 8, 13,.....,253.

Watch Video Solution

24. The sum of the 4th and 8th term of an AP is 24 and the sum of the 6th and 10th terms is 44. Find the first three terms of the A.P

Watch Video Solution

25. Subba Rao started work in 1995 at an annual salary of $5000 and received an increment of $ 200 each year. In which year did his income reach $ 7000 ?

Watch Video Solution

26. Ramkali saved $ 5 in the first week of a year and then increased her weekly saving by $1.75.If in the nth week, her weekly saving becomes $20.75, find n .

Watch Video Solution

Exercise 5 3

1. Find the sum of the following APs :- 2, 7, 12, ... to 10 terms.

Watch Video Solution

2. Find the sum of the following APs :- - 37, - 33, - 29,... to 12 terms

Watch Video Solution

3. Find the sum of the following APs :- 0.6, 1.7, 2.8, ... to 100 terms.

Watch Video Solution

4. Find the sum of the following APs :- $\frac{1}{15}, \frac{1}{12}, \frac{1}{10}$,.... To 11 terms .

Watch Video Solution

5. Find the sums given below :- $7+10\frac{1}{2}$ +14+....+84 .

Watch Video Solution

6. Find the sums given below :- 34 + 32 + 30 + ... + 10 .

Watch Video Solution

7. Find the sums given below :- - 5 + (- 8) + (- 11) +...+ (- 230).

Watch Video Solution

8. In an AP :- given a = 5, d = 3, a_n = 50 find n and S_n.

Watch Video Solution

9. In an AP :- given a = 7, a_{13} = 35 find d and S_{13}.

Watch Video Solution

10. In an AP :- given a_{12} = 37, d = 3, find a and S_{12}.

Watch Video Solution

11. In an AP :- given a_3 = 15, d , S_{10}=125 find d and a_{10}.

Watch Video Solution

12. In an AP :- given d = 5, S_9=75, find a and a_9.

Watch Video Solution

13. In an AP :- given a = 2, d = 8, S_n = 90 find n and a_n.

Watch Video Solution

14. In an AP :- given a = 8, a_n = 62. S_n=210, find n and d .

Watch Video Solution

15. In an AP :- given a_n = 4, d=2, S_n=-14, find n and a .

Watch Video Solution

16. In an AP :- given a = 3, n = 8, S = 192, find d.

Watch Video Solution

17. In an AP :- given l = 28, S = 144, and there are total 9 terms. Find a.

Watch Video Solution

18. How many terms of the A.P : 9, 17, 25... must be taken to give a sum of 636 ?

Watch Video Solution

19. The first term of an AP is 5, the last term is 45 and the sum is 400. Find the number of terms and the common difference.

Watch Video Solution

20. The first and last terms of an AP are 17 and 350 respectively. If the common difference is 9, how many terms are there and what is their sum ?

Watch Video Solution

21. Find the sum of first 22 terms of an AP in which d=7 and 22nd term is 149.

Watch Video Solution

22. Find the sum of first 51 terms of an AP whose second and third terms are 14 and 18 respectively.

Watch Video Solution

23. If the sum of first 7 terms of an AP is 49 and that of 17, terms is 289, find the sum of first n terms.

Watch Video Solution

24. Show that $a_1, a_2, \ldots . a_n, \ldots$.form an AP where an is defined as below,- $a_n = 3 + 4n$ Also find the sum of the first 15 terms in each case.

Watch Video Solution

25. Show that $a_1, a_2, \ldots . a_n, \ldots$.form an AP where an is defined as below,- $a_n = 9 - 5n$ Also find the sum of the first 15 terms in each case.

Watch Video Solution

26. If the sum of the first n terms of an AP is $4n - n^2$, what is the first term (that is S_1.) ? What is the sum of two terms ? What is the second term ? Similarly, find the 3rd, the 10th and the nth terms.

Watch Video Solution

27. Find the sum of the first 40 positive integers divisible by 6.

Watch Video Solution

28. Find the sum of first 15 multiples of 8.

Watch Video Solution

29. Find the sum of the odd numbers between 0 and 50.

Watch Video Solution

30. A contract on construction job specifies a penalty for delay of completion beyond a certain date as follows : $200 for the first day, $250 for the second day, $ 300 for the third day, etc., the penalty for each succeeding day being $50 more than for the preceding day,

How much money the contractor has to pay as penalty, if he has delayed the work by 30 days ?

Watch Video Solution

31. A sum of $ 700 is to be used to give seven cash prizes to students of a school for their overall academic performance. If each prize is $20 less than its preceding prize, find the value of each of the prizes.

Watch Video Solution

32. In a school, student thought of planting trees in and around the school to reduce air pollution. It was decided that number of trees, that each section of each class will plant, will be the same as the class, in which they are studying, e.g, - a section of Class I will plant 1 tree, a section of Class II will plant 2 trees and so on till Class XII. There are three sections of each class. How many trees will be planted by the students ?

Watch Video Solution

33.

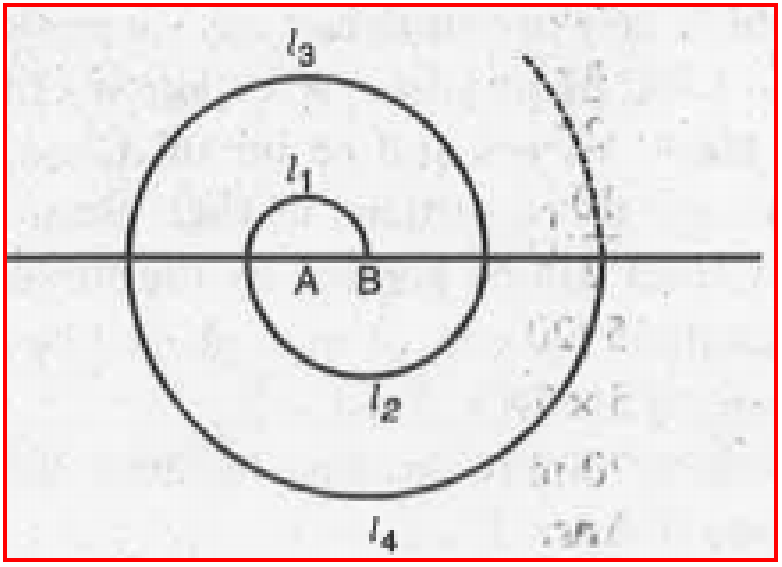

A spiral is made up of successive semicircles, with centres alternately at A and B, starting with centre at A, of radii 0.5 cm, 1.0 cm, 1.5 cm, 2.0 cm, ... as shown in Fig. What is the total length of such a spiral made up of thirteen consecutive semicircles ?

Watch Video Solution

34.

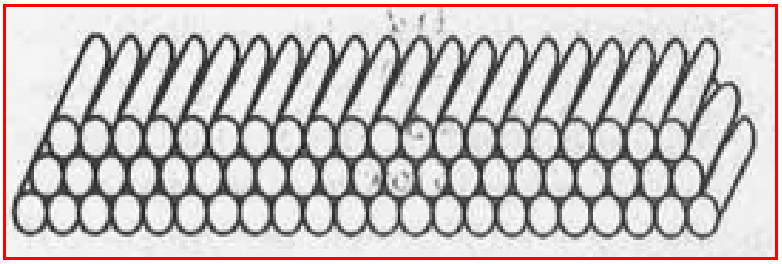

200 logs are stacked in the following manner : 20 logs in the bottom row, 19 in the next row, 18 in the row next to it and so on (see Fig), in how many rows are the,200 logs placed and how many logs are in the top row ?

Watch Video Solution

35.

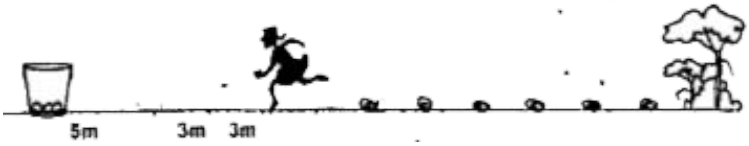

In a potato race, a bucket is placed at the starting point, which is 5m from the first potato and the other potatoes are placed 3m apart in a straight line. These are ten potatoes in the line. (see fig)

Each competitor starts from the bucket, picks up the nearest potato, runs back with it, dorps it in the bucket, runs back to pick up the next potato, runs to the bucket to drop it in and she continues in the same way until all the

potatoes are in the bucket. What is the total distance the competitor has to run?

Watch Video Solution

Exercise 5 4

1. Which term of the A.P. 121, 117, 113, ... is its first negative term ?

Watch Video Solution

2. The sum of the third and the seventh term of an A.P. is 6 and their product is 8. Find the sum of first sixteen terms of an A.P.

Watch Video Solution

3.

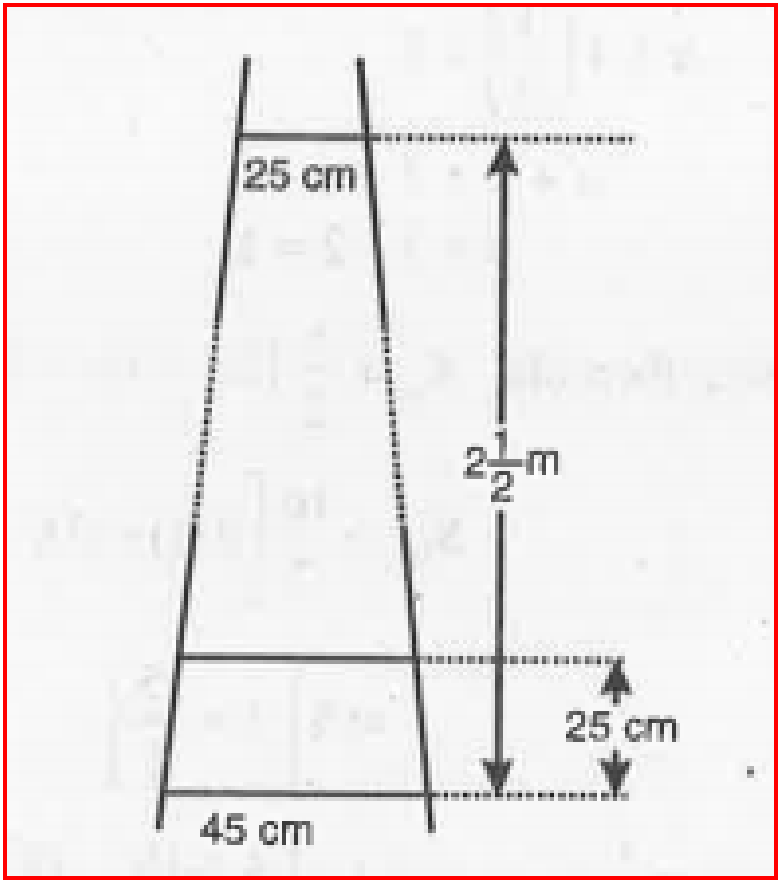

A ladder has rungs 25 cm apart (see fig.) The rungs decrease uniformly in length from 45 cm at the bottom to 25 cm at the top.If the top and bottom rungs are $2\frac{1}{2}$ m apart, what is the length of the wood required for the rungs

?

Watch Video Solution

4. The houses of a row are numbered consecutively from 1 to 49. Show that there is a value of x such that the sum of the numbers of the houses preceding the house numbered x is equal to the sum of the numbers of the houses following it and find this value of x.

Watch Video Solution

5.

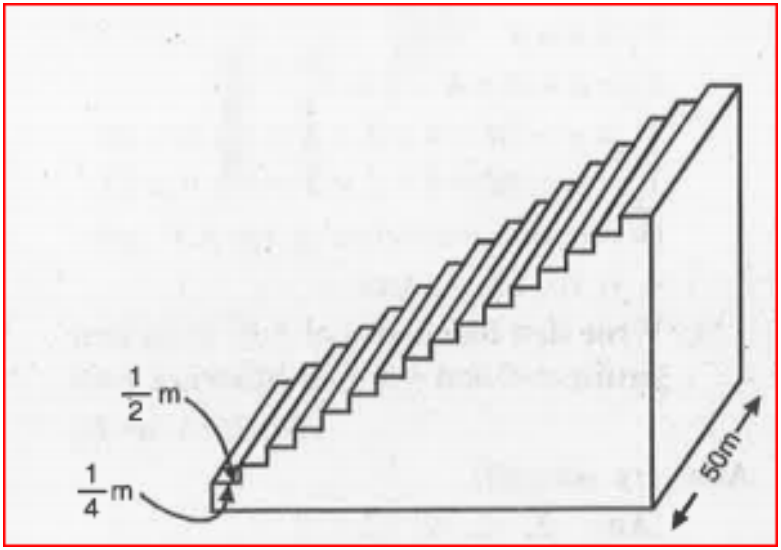

A small terrace at a football ground comprises of 15step each of which is 50m long

and built of solid concrete. Each step has a rise of $\frac{1}{4}$ m and a tread of $\frac{1}{2}$ m (see fig.) Calculate the total volume of concrete required to build the terrace.

.

Watch Video Solution