doubtnut
India's Number 1 Education App

MATHS

BOOKS - NAGEEN PRAKASHAN ENGLISH

SETS

Solved Examples

1. Check, which of the following is a set :

(i) A collection of all students in your school

(ii) A collection of 5 best writers of India

(iii) A collection of natural number upto 50

(iv) A collection of all even integers

(v) A collection of first 10 prime numbers

(vi) A collection of dangerous animals of the world.

Watch Video Solution

2. Write the following sets in Roaster form :

(i) $A = \{x : x \text{ is a natural number and } x < 10\}$

(ii) $B = \{x : x \text{ is a prime number which are the factor of } 60\}$

(iii) $C =$ set of all letters of the word 'MATHEMATICS'.

(iv) $D = \{x : x \text{ is an even natural number}\}$

(v) $E = \{x : x \text{ is an integers and } x^2 \leq 10\}$

(vi) $F = \left\{x : x \text{ is an integer and } -\frac{3}{2} < x < \frac{5}{2}\right\}$.

Watch Video Solution

3. Write the following sets in set builder form :

(i) $A = \{1, 4, 9, 16, \text{â€¦}\}$

(ii) $B = \left\{\frac{1}{2}, \frac{2}{3}, \frac{3}{4}, \frac{4}{5}, \ldots\right\}$

(iii) $C = \{-1, \}$

(iv) D = set of all odd positive inetgers

(v) $E = \{3, 6, 9, 12, \text{â€¦}\}$

(vi) $F = \left\{\frac{1}{3}, \frac{2}{6}, \frac{3}{11}, \frac{4}{18}, \ldots\right\}$.

Watch Video Solution

4. Which of the following sets are empty sets and which are singleton sets ?

(i) Set of even prime numbers

(ii) $\{x : x + 2 = -1 \text{ and } x \in N\}$

(iii) Set months starting with D

(iv) $(x : x \text{ is a common point in two parallel lines})$.

Watch Video Solution

5. Which of the following sets are finite and which are infinite ?

(i) Set of days of a week

(ii) Set of odd positive integers

(iii) Set of irrational numbers between two natural numbers

(iv) Set of prime numbers less than 50.

Watch Video Solution

6. Select the pair of equal of equal sets from the following :

$A = \{0\}$

$B = \{x : x > 15 \text{ and } x < 5, x \in N\}$

$C = \{x : x - 5 = 0\}$

$D = \left\{x : x^2 = 25\right\}$

$E = \left\{x : x \text{ is positive root of } x^2 - 2x - 15\right\} = 0.$

Watch Video Solution

7. Show that the set of letters of the word 'CATARACl' and the set of letters of the word 'TRACT' are same.

Watch Video Solution

8. State whether the given statement are true and false ?

(i) $\{2, 3, 4, 5\}$ and $\{3, 6\}$ are disjoint

(ii) $\{2, 6, 10, 14\}$ and $\{3, 7, 11, 15\}$ are disjoint

(iii) $\{2, 6, 10\}$ and $\{3, 7, 11\}$ are disjoint.

Watch Video Solution

9. If $A = \{1, 2, 3, 4\}, B = \{1, 2, 3\}$ and $C = \{2, 4\}$, the find all sets X such that

(i) $X \subset B$ and $X \subset C$

(ii) $X \subset$ and $X \not\subset B$.

Watch Video Solution

10. Write the set of the letter of the word 'ALLAGABAD'. Also find the number of subsets of this set.

Watch Video Solution

11. If $S = \{1, 3, 5, 7, 11, 13\}$, then which of the following are the subsets of S ?

$A = \{2, 4\}, B = \{5, 7\}, C = \{5, 11, 13\}, D = \{1, 2, 5\}$

Watch Video Solution

12. Write the power set for the set $A = \{5, 9, 11\}$.

Watch Video Solution

13. If $A = \{0, \{1, 2\}\}$, then find P(A).

Watch Video Solution

14. If $X = \{4^n - 3n - 1 : n \in N\}$ and $\{9(n-1) : n \in N\}$, the prove that $X \subset Y$.

Watch Video Solution

15. If $A = \{1, 3, 5, 7, 9\}$ and $B = \{1, 2, 3, 4, 5\}$ then find $A \cup B$ and $A \cap B$.

Watch Video Solution

16. If

$A = \{x : x = 2n, n \text{ is a postive inetger}\}$ and $B = \{x = x = 3n, n, \text{ is po}$

then find $A \cap B$.

Watch Video Solution

17. If $A\{1, 2, 3\}$, $B = \{3, 4\}$ and $C = \{4, 5, 6\}$, then find the each of the following :

(i) $A \cap (B \cup C)$

(ii) $(A - B) \cup C$

(iii) $(A \cup B) - C$

(iv) $(A \cap B) \cup C$.

Watch Video Solution

18. If $A = \{2, 3, 5, 8, 10\}$, $B = \{3, 4, 10, 12\}$ and $C = \{4, 5, 8, 14\}$, then find each of the following :

(i) $(A \cup B) \cap (A \cup C)$

(ii) $(A \cap B) \cup (A \cap C)$.

Watch Video Solution

19. If $A = \{1, 2, 3, 4\}, B = \{2, 3, 4, 5\}$ and $C = \{4, 5, 6, 7\}$, then find each of the following :

(i) $A - (B - C)$

(ii) $(A - B) - C$.

Watch Video Solution

20. If $U = \{1, 2, 3, 4, 5, 6, 7, 8\}, A = \{3, 4, 5, 6\}$ and $B = \{1, 3, 5, 7\}$, then find each of the following :

(i) $A' \cup B'$

(ii) $A' \cap B'$

(iii) $(A \cup B)'$

(iv) $A' - B'$.

Watch Video Solution

21. If $A = \{1, 4, 6, 7\}$ and $B = \{4, 7, 9, 10\}$, the find $A \oplus B$.

Watch Video Solution

22. If $A = \{1, 2, 3\}$ and $B = \{2, 3, 5, 6\}$, then represent both sets on a Venn diagram.

Watch Video Solution

23. If A and B are two sets, then prove that :

$A \cup B = A \cap B \Leftrightarrow A = B.$

Watch Video Solution

24. For any two sets A and B, prove that :

(i) $(A \cap B) \cup (A - B) = A$

(ii) $A \cup (B - A) = A \cup B.$

Watch Video Solution

25. For any 3 sets A, B and C, prove that :

(i) $A - (B \cup C) = (A - B) \cap (A - C)$

(ii) $A - (B \cap C) = (A - B) \cup (A - C)$

(iii) $A \cap (B - C) = (A \cap B) - (A \cap C)$

(iv) $(A \cup B) - C = (A - C) \cup (B - C)$

(v) $A \cap (B \Delta C) = (A \cap B) \Delta (A \cap C).$

Watch Video Solution

26. If A and B are two sets, then prove that the sets A - B, B - A and $A \cap B$ are mutually disjoint.

Watch Video Solution

27. For any two sets A and B, prove that :

(i) $(A \cup B) - A = B - A$

(ii) $(A - B) \cap A = A \cap B'$

(iii) $A \cap B' = \phi \Rightarrow A \subseteq B$

(iv) $A' \cup B = U \Rightarrow A \subseteq B.$

Watch Video Solution

28. If A and B are two sets such that $A \cup B$ has 60 elements, A has 32 elements and B has 36 elements. Find the number of elements in $A \cap B.$

Watch Video Solution

29. In a committee, 40 person can speak Hindi 20 can speak English and 10 can speak both languages. Find how many persons can speak atleast one language ?

Watch Video Solution

30. If A and B are two sets such that $n(A) = 15, n(A \cup B) = 40$ and $n(A \cap B) = 5$, then find each of the following :

(i) $n(B)$

(ii) $n(A - B)$

(iii) $n(B - A)$

Watch Video Solution

31. There are 12 teachers in a school who can teach Maths or Physics. Out of these, 6 teach Maths and 4 teach Physics and Maths both. Find how many teachers teach Physics ?

Watch Video Solution

32. 200 persons have a skin disease, our of which 120 presons are effected with chemical C_1, 50 with chemical C_2 and 30 with chemical C_1 and C_2 both. Find the number of persons who

(i) are effected with C_1 or C_2

(ii) are effected with C_1 but not C_2

(iii) are effected with C_2 but not C_1.

Watch Video Solution

33. In a school, 21 student read Maths, 26 reads Physics and 29 read Chemistry. If 14 students read Maths and Physics, 15 read Physics and Chemistry, 12 read Chemisry and Maths and 8 read all three subjects, then find the total students in the school.

Watch Video Solution

34. There are 175 students in a class, out of which 100 students opt Maths, 70 opt Physics and, 23 opt Physics and Chemisty, 28 opt Chemistry and Maths and 18 opt of all three subjects. Now find each of the following :

No. of students who opt why only Maths

(ii) No. of students who opt only Physics

(iii) No. of students who opt only Chemistry

(iv) No. of students who opt Physics and Chemisty but not Maths

(v) No. of students who opt Maths and Physics but not Chemistry

(vi) No. of students who opt only one subject

(viii) No. of students who opt atleast one subject

(viii) No. of student who do not opt any subject.

Watch Video Solution

Exercise 1 A

1. If $A = \{1, 2, 3, 4, 5, 6\}$, the fill up with `in or cancel in :

(i) 2 â€¦ A

(ii) 7 â€¦ A

(iii) 0 â€¦ A

(iv) 5 â€¦ A.

Watch Video Solution

2. Which of the following collections represent a set :

(i) The collection of women prime ministers of India

(ii) The collection of first 5 natural numbers

(iii) The collection of intelligent girls of class XI.

(iv) The collection of best eleven batsman of the world.

Watch Video Solution

3. Write each of the following sets in tabular form :

(i) $A = \{x : x \text{ is a perfect square and } x < 40\}$

(ii) $B = \{x : x \text{ is an integer and } x^2 - x - 2 = 0\}$

(iii) C is the set of all letters of the word 'SERIES'.

(iv) $D = \{x : x \text{ is a two digit number in which sum of digits is } 6\}$

(v) $E = \{x : x, \text{ is natural number less than } 6\}$

$F = \{x : x^2 = 4, x \in R\}$

(vii) H is the set of letters of the word 'TRIGONOMETRY'.

Watch Video Solution

4. Write the following sets in the set-builder form :

(i) $A = \{2, 4, 6, 8, 10\}$

(ii) $B = \{1, 2, 3, 4, 6, 12\}$

(iii) $C = \{1, 3, 5, 7, 9$â€¦. $\}$

(iv) $D = \left\{\frac{1}{2}, \frac{1}{3}, \frac{1}{4}, \ldots\right\}$

(v) $E = \{2, 4, 8, 16, 32, 64\}$.

Watch Video Solution

5. Write the following in symbolical form (set-builder form) :

(i) Set of all even natural numbers

(ii) Set of roots of the equation $3x^2 - 5x - 2 = 0$

(iii) Set of all positive integers greater than 3 and smaller than 8

(iv) Set of alphabets of the word 'ENGLISH'.

Watch Video Solution

6. Write the set $A = \{a_n : n \in N, a_{n+1} = 3a_n, a_1 = 1\}$ in tabular form.

Watch Video Solution

7. Write the set $B = \{a_n : n \in N, a_{n+2} = a_{n+1} + a_n \text{ and } a_1 = a_2 = 1\}$ in tabular form.

Watch Video Solution

Exercise 1 B

1. Which of the following are the examples of empty set ?

(i) $\{x : x \in N, x < 7 \text{ and } x > 9\}$

(ii) {x : x is a common point of two perpendicular lines}

(iii) {x : x is an even natural number divisible by 3}

(iv) $\left\{x : x^2 = 4 \text{ and } x \text{ is an odd number}\right\}$.

Watch Video Solution

2. If R is the set of real numbers, then which elements are presented by theset $\{x \in R : x^2 + 2x + 2 = 0\}$

Watch Video Solution

3. Is $\{x : x^3 + 1 = 0, x \in N\} = \phi$ true where N is the set of positive integers ?

Watch Video Solution

4. Which of the following is singleton set ?

(i) A = {x : x is a letter in English alphabet, comes after Z}

(ii) $B = \{0\}$

(iii) $C = \{x : x + 4 = 4\}$

(iv) $D = \{x : x^2 - 4x + 4 = 0\}$

(v) $E = \{x : x \in N, 6 < x < 9\}$.

Watch Video Solution

5. Write the empty and singleton set from the following sets :

(i) $A = \{x : x + 2 = 5\}$

(ii) $B = \left\{x : x^2 - 8x + 16 = 0\right\}$

(iii) $C = \{x : x + 2 = 3 \text{ and } 2x = 1\}$

(iv) $D = \{x : x < x\}$.

Watch Video Solution

6. Write the finite and infinite sets from the following sets :

(i) Set of all natural numbers

(ii) Set of all positive integers less than 100

(iii) $\left\{x : x = x^2\right\}$

(iv) Set of all lines parallel to x-axis

(v) Set of all prime numbers less then 100

(vi) $\left\{x : x^2 = 16\right\}$

(vii) $\{x : x \in R, 1 \leq x \leq 10\}$

(viii) Set of all negative integers less than 50.

Watch Video Solution

7. From the following pairs, write whether A = B or not :

(i) $A = \{2, 4, 8, 12\}, B = \{8, 4, 2, 12\}$

(ii) $A = \{3, 4\}, B = \left\{x : x \text{ is a root of } x^2 - 7x + 12 = 0\right\}$

(iii) $A = \{x : x \text{ is a multiple of } 10\}, B = \{10, 15, 20, 25, 30, \ldots.\}$

(iv)

$A = \{x : x \text{ is a letter of the word 'FOLLOW'}\}, B = \{x : x \text{ is a letter of th}$

(v) $A = \left\{x : 2x^2 - 5x + 2 = 0\right\}, B = \left\{x : 2x^3 - 5x^2 + 2x = 0\right\}$

(vi) $A = \{x : x \in N, 1 \leq x \leq 3\}, B = \{x : 3x = 9, 2x = 2, x - 1 = 1\}.$

Watch Video Solution

8. Which pairs from the following pairs are equal ?

(i) $A = \{3, 5, 7\}, B = \{1, b, c\}$

(ii) $A = \{x : x \in N, x + 5 = 6\}, B = \phi$

(iii) A = Set of the letters of the word 'ALLOY', B = Set of letters of the word 'LOYAL'.

Watch Video Solution

9. Find the sets which are equal, from the following sets :

$A = \{2, 1, 3\}$

$B = \left\{x : x^3 - 6x^2 + 11x - 6 = 0\right\}$

$C = \{0, 1\}, D = \{a, b\}$

$E = \left\{x : x^2 - x = 0\right\}$

$F = \{x : (x - a)(x - b) = 0\}.$

Watch Video Solution

10. Which of the following sets are disjoint ?

$A = \{2, 3\}, B = \{4, 5, 6\}$

$C = \{3, 5, 8\}, D = \{1, 5, 7\}.$

Watch Video Solution

Exercise 1 C

1. Write the following statements in set notation :

(i) A is not a subset of B

(ii) P is a superset of Q

(iii) E is a proper subset of F.

Watch Video Solution

2. Fill up with $\subset$ or $\not\subset$ to form a correct statement :

(i) $\{2, 5\}$â€¦â€¦â€¦$\{2, 3, 5\}$

(ii) {x : x is a triangle in a plane} â€¦â€¦â€¦. {x : x is an equilateral triangle in a plane}

(iii) $\{2, 4, 6\}$..... $\{1, 4, 6\}$

(iv) {x : x is a whole numbe}.....{x : x is an integer}.

Watch Video Solution

3. Let A, B and C be three sets. If $A \in B$and $B \subset C$. is it true that $A \subset C$? If not give an example.

Watch Video Solution

4. Write the following sets in the form of an interval

(i) $\{x : x \in R, 2 < x \leq 5\}$

(ii) $\{x : x \in R, -5 < x < 3\}$

(iii) $\{x : x \in R, 1 < x < 8\}$

(iv) $\{x : x \in R, -7 < x < 4\}$

Watch Video Solution

5. Write the following intervals in set builder form :

(i) $(-3, 2)$

(ii) $(-3, 5]$

(iii) $[1, 3)$

(iv) $[2, 12]$

Watch Video Solution

6. Write all subset of each of the following sets :

(i) $\{5, 6\}$

(ii) $\{4, 5, 6\}$

(iii) $\{\phi\}$.

Watch Video Solution

7. Write all proper subsets of each of the set

(i) $\{2, 3\}$, (ii) $\{1, 3, 5\}$.

Watch Video Solution

8. Write the power set of each of the set (i) $\{a, b\}$, (ii) $\{a, b, c\}$.

Watch Video Solution

9. Write all subsets of the set $\{\{1, 2\}, 3\}$.

Watch Video Solution

10. If $A = \phi$, then find each of the following :

(i) $P(A)$

(ii) $P(P(A))$

(iii) $P\{P(P(A))\}$.

Watch Video Solution

11. If $A = \{1, 2, 3, 4\}, B = \{2, 3, 4\}$ and $C = \{1, 3\}$, then find the set X such that :

(i) $X \subset B$ and $X \subset C$

(ii) $X \subset B$ and $X \not\subset C$

(iii)$X \subset A, X \subset B$ and $X \subset C$.

Watch Video Solution

12. Prove that :

(i) $A \subseteq B, B \subseteq C \Rightarrow A \subseteq C$

(ii) $A \subseteq \phi, \Leftrightarrow A = \phi$

Watch Video Solution

13. If $X = \{8^n - 7n - 1, n \in N\}$ and $Y = \{49(n-1), n \in N\}$. Prove that X is a subset of Y.

Watch Video Solution

14. Check, whether the following statements are true or false :

(i) $\{1, 2\} \not\subset \{1, 2, 3\}$

(ii) $\{a, b\} \subset \{x : x \text{ is a letter of English alphabet}\}$

(iii) $\{x : x \text{ is an odd natural number}\} \subseteq \{x : x \text{ is a positve integer}\}$

(iv) $\{a\} \in \{a, b\}$.

Watch Video Solution

15. Let B be a subset of a set A and let $P(A:B) = [X \in P(A): X \subset B]$.

(i) Show that: $P(A:\phi) = P(A)(ii)IfA = \{a, b, c, d\}$ and $B = \{a, b)$.

List all the members of the set P (A : B)

Watch Video Solution

16. Write the number of proper subsets of the set of formed by the letter of the word 'DELHI'.

Watch Video Solution

Exercise 1 D

1. (i) If A and B sets have 2 and 5 elements respectively, then find the minimum and maximum number of elements in $A \cup B$

(ii) If A and B have 4 and 6 elements respectively, then find the minimum and maximum number of elements in $A \cap B$.

Watch Video Solution

Watch Video Solution

2. If $A = \{1, 2, 3, 4\}, B = \{3, 4, 5\}, C = \{1, 5, 6\}$, then findof the following :

(i) $A \cup B$

(ii) $A \cup (B \cap C)$

(ii) $A - B$

(iv) $A - (B \cup C)$.

Watch Video Solution

3. If $A = \{x : x = 3n, n \in N\}$ and $B = \{x : x = 4n, n \in N\}$, then find $A \cap B$.

Watch Video Solution

4. If $A = \{1, 2, 3, 4\}, B = \{2, 4, 6, 8\}$ and $C = \{3, 4, 5, 6\}$, then find each of the following ,

(i) $(A - B) \cap C$

(ii) $(A \cap B) - C$

(iii) $A - (B - C)$

(iv) $A \cup (B - C)$.

Watch Video Solution

5. If A and B are two sets, then find $(A \cap B) \cup B$.

Watch Video Solution

6. If A and B are two sets such that $A \subseteq B$, then find

(i) $A \cup B$

(ii) $A \cap B$.

Watch Video Solution

7. If $A = \{1, 2, 3, 4, 5\}, B = \{2, 4, 6, 8\}$ and $C = \{3, 6, 7, 8\}$, then show that :

(i) $A \cup (B \cap C) = (A \cup B) \cap (A \cup C)$

(ii) $A \cap (B \cup C) = (A \cap B) \cup (A \cap C)$.

Watch Video Solution

8. (i) If $aN = \{2x : x \in N\}$, then find $3N \cap 2N$.

(ii) If $A = \{2, 3, 4\}, B = \{4, 5\}$ and $C = \{5, 6, 7\}$, then find $A \cup (B \cap C)$

(iii) If $X = \{1, 3, 5, 7, 9\}, Y = \{1, 2, 3, 4, 5\}$, then find $(X - Y) \cup X$.

Watch Video Solution

9. If $A = \{x : x \leq 4, x \in N\}, B = \{x : x \leq 8, x \in N\}$ and $C = \{x : x \in N, 2 <$

, then show that :

(i) $A - (B \cap C) = (A - B) \cup (A - C)$

(ii) $A - (B \cup C) = (A - B) \cap (A - C)$.

Watch Video Solution

10. If $U = \{11, 12, 13, 14, \ldots, 20\}$, $A = \{11, 12, 13, 14\}$ and $B = \{14, 16, 18, 20\}$, then find each of the following :

(i) $A, \cap B'$

(ii) $A' \cup B'$

(iii) $(A \cup B)'$

(iv) $(A \cap B)'$

(v) $A' - B'$

(vi) $B - A'$.

Watch Video Solution

11. If $A = \{1, 2, 3\}$ and $B = \{3, 5, 7\}$, the find $A \oplus B$.

Watch Video Solution

12. Find $(A - B) \cup (B - A)$ from each of the following :

(i) $A = \{x, y, z),\qquad B = \{a, x, y, d\}$

(ii) $A = \{2, 4, 6, 8\},\qquad B\{1, 3, 5\}$

(iii) $A = \{1, 2, 3, 4\}, B = \{3, 4, 5, 6, 7\}.$

Watch Video Solution

13. If $A = \{2, 4, 6, 8, 10\}, B = \{3, 4, 5, 6\}$ and $C = \{5, 6, 7, 8\},$ the

show that :

(i) $B \oplus C = C \oplus B$

(ii) $A \oplus (B \oplus C) - (A \oplus B) \oplus C.$

Watch Video Solution

14. For any set A show that $A \oplus A = \phi.$

Watch Video Solution

15. If A = {x : x is a natural number}

B = {x : x is an even natural number}

C = {x : x is an odd natural number"}

D = {x : x is a prime number}

then find each of the following :

(i) $(A \cap B)$

(ii) $(A \cap C)$

(iii) $(A \cap D)$

(iv) $(B \cap C)$

(v) $(B \cap D)$

(vi) $(C \cap D)$.

Watch Video Solution

16. Draw the Venn diagram for each of the following :

(i) $(A \cap B)'$

(ii) $(A \cup B)'$

(iii) $A' \cup B'$

(iv) $A' \cap B'$.

Watch Video Solution

17. (i) If $A = \{x : x^2 - 2x + 1 = 0\}$ and $B = \{x : x^3 - x^2 - 2x = 0\}$, then find $A \cup B$ and $A \cap B$

(ii) If $A = \{1, 2, 3, 4\}, B = \{2, 4, 6, 8\}$ and $U = \{1, 2, 3, \ldots, 9\}$, then verify that :

$(A \cup B)' = A' \cap B'$

(iii) If $A = \{1, 2, 3\}, B = \{2, 3, 4\}$ and $U = \{1, 2, 3, 4, 5\}$, then find $A' \cap B'$.

Watch Video Solution

18. If A and B are two sets, then prove that :

(i) $(A - B) \cup B = A \Leftrightarrow B \subseteq A$

(ii) $A \subset A \cup B$.

Watch Video Solution

Watch Video Solution

19. For any three sets A,B and C, prove that,

$A - (B \cap C) = (A - B) \cup (A - C).$

Watch Video Solution

20. If A,B and C are three sets such that $A \cup B = C$ and $A \cap B = \phi$, then prove $A = C - B$.

Watch Video Solution

21. Is it true that for any sets A and B, $P(A) \cup P(B) = P(A \cup B)$? Justify your answer.

Watch Video Solution

22. For any two sets A and B, prove that :

$$P(A) = P(B) \Rightarrow A = B$$

Watch Video Solution

23. For any two sets A and B, prove that :

(i) $(A - B) \cup B = A \cup B$

(ii) $(A - B) \cap B = \phi$

Watch Video Solution

24. For any two sets A and B, prove that :

(i) $A - (A - B) = A \cap B$

(ii) $A \cap (A' \cup B) = A \cap B.$

Watch Video Solution

25. If A, B and C are three sets such that $A \cup B = A \cup C$ and $A \cap B = A \cap C$, then prove that $B = C$.

Watch Video Solution

26. Fill in the blanks :

(i) $A \cup A' = \ldots\ldots\ldots$

(ii) $A \cap A' = \ldots\ldots\ldots\ldots$

(iii) $\phi' \cap A = \ldots\ldots\ldots\ldots$

(iv) $U' \cap A = \ldots\ldots\ldots\ldots$

Watch Video Solution

27. If $U = \{1, 2, 3 \ldots . 9\}, A = \{1, 3, 5, 7, 9\}$ and $B = \{2, 3, 5, 7\}$, then show that

(i) $(A \cup B)' = A' \cap B'$

(ii) $(A \cap B)' = A' \cup B'$.

Watch Video Solution

Watch Video Solution

28. Represent (i) $A \cap (B \cup C)$ and (ii) $(A \cap B) \cup C$ by venn diagram.

Watch Video Solution

Exercise 1 E

1. If A and B are two sets such that $n(A) = 17, n(B) = 23$ and $n(A \cup B) = 38$, then find $n(A \cap B)$.

Watch Video Solution

2. If A and B are two sets such that No. of elements in A, B and $A \cap B$ are 20,35 and 12 respectively, then find the number of elements in $A \cup B$.

Watch Video Solution

3. If set A and B has 3 and 6 elements respecitvely. Find the maximum and minimum number of elements in $A \cup B$.

Watch Video Solution

4. Out of 500 car drivers, 400 are the owners of Maruti and 200 are the owners of Hundai. If 50 are the owners of both, then find the whether the datas are correct or not ?

Watch Video Solution

5. In a class of 35 students, 24 students like cricket and 16 like football. If each student plays atleast one game, find how many students like both games ?

Watch Video Solution

6. In a group of 400 persons 250 can speak Hindi and 200 can speak English. Each person speak atleast one language. Find how many persons can speak both languages ?

Watch Video Solution

7. It is known from a survey that 60% American like mangoes and 70% like apples. How many per cent of Americans like both mangoes and apples ?

Watch Video Solution

8. In a survey of 400 students of a school, it is found that 100 students like apple juice, 150 like orange juice and 75 like both. Find how many students do like neither apple not orange juice ?

Watch Video Solution

9. In a group of 70 persons, 37 like coffee and 52 like tea. Each person like atleast one drink. Find how many persons like both drink ?

Watch Video Solution

10. In a class of 35 students, 18 students opt Maths, 12 students opt Maths but not Science. Find the number of students who opt both subjects. Also find the number of students who opt Science but not Maths. It is given that each student opt atleast one subject.

Watch Video Solution

11. In a group of 25 people, 17 drink tea. Out of these 10 drink only tea. Find how many people drink coffee but not tea ? It is given that each one takes atleast one drink.

Watch Video Solution

12. In a group of 50 persons, 40 speak Hindi and 25 speak English and Hindi both. Find how many persons speak only English ? Also find how many persons speak English ?

Watch Video Solution

13. In a survey of 60 persons, it is found that 25 read newspaper H, 26 read T, 26 read I, 9 read H and I, 11 and H and T,8 read T and I and 3 read all three newspaper. Find :

(a) No. of persons who read atleast one newspaper.

(b) No. of persons who read exactly one newspaper.

Watch Video Solution

14. In check up of 100 injured persons, injured in an accident in an industry, the number of injured persons by eye, hand and leg are respectively 20,50 and 70. The 44 injured persons are injured by eye and

hand or hand and leg or eye and leg. Find the number of injured persons who are injured by all eye, hand and leg.

Watch Video Solution

15. If $A = \{1, 2, 3, 4, 5\}$ and $B = \{4, 5, 6, 7, 8\}$, then deduce the result for these sets :

$n(A \cup B) = n(A) + n(B) - n(A \cap B)$.

Watch Video Solution

Exercise 1 F

1. If $A = \{x : x \in N \text{ and } 3 \leq x < 7\}$, then $A = ?$

A. $\{4, 5, 6, 7\}$

B. $\{3, 4, 5, 6\}$

C. $\{4, 5, 6\}$

D. None of these

Answer: B

Watch Video Solution

2. If $A \subseteq B$ and $B \subset X$, the the correct option is :

A. $A \subset X$

B. $A \subseteq X$

C. $X \subset A$

D. $X \subseteq A$

Answer: A

Watch Video Solution

3. If $A = \{2, 3, 5\}$, then the number of subsets of A are :

A. 3

B. 32

C. 6

D. 8

Answer: D

Watch Video Solution

4. If there are 4 elements in A, then number of proper subsets of A are :

A. 15

B. 18

C. 14

D. 16

Answer: A

Watch Video Solution

5. If $A \subset B$, then $A \cap B = ?$

A. ϕ

B. A

C. B

D. None of these

Answer: B

Watch Video Solution

6. If $A \subset B$, then $A \cup B = ?$

A. ϕ

B. A

C. B

D. None of these

Answer: C

Watch Video Solution

7. If A,B,C be three sets, then $A \cap (B \cup C) = ?$

A. $(A \cap B) \cup (A \cap C)$

B. $(A \cap B) \cup C$

C. $(A \cap B) \cup (A \cap C)$

D. None of these

Answer: A

Watch Video Solution

8. For three sets $A, B, C, A - (B \cup C) = ?$

A. $(A - B) \cup (A - C)$

B. $(A - B) \cap (A - C)$

C. $(A - B) \cup C$

D. None of these

Answer: B

Watch Video Solution

9. If $A = \{2, 3, 4, 5\}$ and $B = \{4, 5, 7\}$, then $n(A \cap B) = ?$

A. 2

B. 5

C. $\{4, 5\}$

D. None of these

Answer: A

Watch Video Solution

10. If $n(A) = 8, n(B) = 6$ and $n(A \cap B) = 3$, then $n(A \cup B) = ?$

A. 6

B. 17

C. 10

D. None of these

Answer: D

Watch Video Solution

11. For any two sets A and B, B' - A' = ?

A. $A \cap B$

B. $A \cup B$

C. $A - B$

D. $B - A$

Answer: C

Watch Video Solution

12. If A and B are disjoint sets, then $n(A \cap B) = ?$

A. ϕ

B. $n(A) + n(B)$

C. $n(A)$

D. $n(B)$

Answer: A

Watch Video Solution

Exercise 1 G

1. If $n(A) = 4$ and $n(B) = 6$, then maximum number of elements in $A \cup B$ is :

A. 2

B. 4

C. 6

D. 10

Answer: C

Watch Video Solution

2. If $n(A) = 3$ and $n(B) = 5$, then maximum number of elements in $A \cap B$ is :

A. 3

B. 5

C. 2

D. None of these

Answer: A

Watch Video Solution

3. $A - (A - B) = ?$

A. $A \cup B$

B. $A \cap B$

C. $B - A$

D. None of these

Answer: B

Watch Video Solution

4. If $n(A) = p$ and $n(B) = q$ and no. of subsets of A are 48 more than the no. of subsets of B then :

A. $p = 6, q = 5$

B. $p = 6, q = 4$

C. $p = 5, q = 6$

D. $p = 4, q = 6$

Answer: B

Watch Video Solution

5. Which of the following is the empty set?

A. $\{x : x \in R, x^2 - 1 = 0\}$

B. $\{x : x \in N, x^2 - 4 = 0\}$

C. $\{x : x \in R, x^2 - x - 1 = 0\}$

D. $\{x : x \in N, x^2 + 4x + 3 = 0\}$

Answer: D

Watch Video Solution

6. If $A = \{1, 2, 3\}$ and $B = \{2, 3, 4\}$, then the symmetric difference of A and B is :

A. $\{1, 4\}$

B. $\{2, 3\}$

C. $\{4\}$

D. $\{1\}$

Answer: A

Watch Video Solution

7. Which of the following is incorrect ?

A. $B - A = B \cap A'$

B. $A - B = A - (A \cap B)$

C. $A - B = (A \cup B) - B$

D. $A - B = A - B'$

Answer: D

Watch Video Solution

8. There are 600 elements in universal set U. If A and B are subsets of U and $n(A) = 300, n(B) = 250$ and $n(A \cap B) = 50$, then $n(A' \cap B')$ is :

A. 50

B. 100

C. 150

D. 200

Answer: B

Watch Video Solution

Exercise 1 1

1. Which of he following are sets ? Justify your answer

(i) The collection of all the months of a year beginning with the letter J

(ii) The collection of ten most talented writers of India

(iii) A team of eleven best-cricket batsman of the world

(iv) The collection of all body in your class

(v) The collection of all natural numbers less than 100

(vi) A collection of novels written by the writer Munshi Premchand

(vii) The collection of all even integers

(viii) The collection of questions in this Chapter

(ix) A collection of most dangerous animals of the world.

Watch Video Solution

2. Let $A = \{1, 2, 3, 4, 5, 6\}$. Insert the appropriate symbol $\in$ or $\notin$ in the black spaces :

(i) 5 ..... A

(ii) 8..... A

(iii) 0..... A

(iv) $4 \ldots\ldots\ldots A$

(v) $2 \ldots\ldots\ldots A$

(vi) $10 \ldots\ldots\ldots . A.$

Watch Video Solution

3. Write the following sets in roster form:

(i) A = {x : x is an integer and $3 < x < 7$}

(ii) B = {x : x is a natural number less than 6}

(iii) C = {x: x is a two digit natural number such that the sum of its digits is 1

(iv) D = {x : x is a prime number which is divisor of 60}

(v) E = The set of all letters in the word TRIGONOMETRY

(vi) F = The set of all letters in the word BETTER

Watch Video Solution

4. Write the following sets in the set-builder form :

(i) $\{3, 6, 9, 12\}$

(ii) $\{2, 4, 8, 16, 32\}$

(iii) $\{5, 25, 125, 625\}$

(iv) $\{2, 4, 6, \ldots\ldots\}$

(v) $\{1, 4, 9, \ldots\ldots 100\}$.

Watch Video Solution

5. List all the elements of the following sets :

(i) A = {x : x is an odd natural number}

(ii) B = {x : x is an integer, x lies b/w -1/2 and 9/2 }

(iii) C{x :x is an integer, $x^2 \leq 4$}

(iv) D={x: x is a letter in the word loyal}

(v) E= {x: x is a month of a year not having 31 days}

(vi) F = {x : x is a consonant in the English alphabet which precedes k }.

Watch Video Solution

6. Match each of the set on the left in the roster form with the same set on the right described in set builder form :

(i) {1, 2, 3, 6}	(*a*) {x : x is a prime number and a divisor of 6}
(ii) {2, 3}	(*b*) {x : x is an odd natural number less than 10}
(iii) {M, A, T, H, E, I, C, S}	(*c*) {x : x is natural number and divisor of 6}
(iv) {1, 3, 5, 7, 9}	(*d*) {x : x is a letter of the word MATHEMATICS}

Watch Video Solution

Exercise 1 2

1. Which of the following are the examples of the null set ?

(i) Set of odd natural numbers divisible by 2

(ii) Set of even prime numbers

(iii) {x : x is a natural numbers, $x < 5 \text{ and } x > 7$}

(iv) {y : y is a point common to any two parallel lines}.

Watch Video Solution

2. Which of the following sets are finite or infinite ?

(i) The set of months of a year

(ii) $\{1, 2, 3, \ldots . \}$

(iii) $\{1, 2, 3, \ldots, 99, 100\}$

(iv) The set of positive integers greater than 100

(v) The set of prime numbers less than 99.

Watch Video Solution

3. State whether each of the following set is finite or infinite :

(i) The set of lines which are parallel to the x-axis

(ii) The set of letters in the English alphabet

(iii) The set of number which are multiple of 5

(iv) The set of animals living on the earth

(v) The set of circles passing through the origin (0,0).

Watch Video Solution

4. In the following, state whether A = B or not :

(i) $A = \{a, b, c, d\}$

$B = \{d, c, b, a\}$

(ii) $A = \{2, 4, 6, 8, 10\}$

B = {x : x is positive even integer and $x \leq 10$}

(iii) A = {x : x is a multiple of 10}

$B = \{10, 15, 20, 25, 30, \ldots\}.$

Watch Video Solution

5. Are the following pair of sets equal ? Give reasons

(i) $A = \{2, 3\}$

$B = \{x : x \text{ is solution of } x^2 + 5x = 6 = 0\}$

(ii) A = {x : x is a letter in the word FOLLOW}

B = {y : y is a letter in the word WOLF}.

Watch Video Solution

6. From the sets given below, select equal sets :

$A = \{2, 4, 8, 12\}, B = \{1, 2, 3, 4\}, C = \{4, 8, 12, 14\}, D = \{3, 1, 4, 2\}, E =$

Watch Video Solution

Exercise 1 3

1. Make correct statements by filling m the symbols $\subset$ or in the blank spaces :(i) $\{2, 3, 4\} \vdots 1, 2, 3, 4, 5$ (ii) $\{a, b, c\} \vdots b, c, d$(iii) {x: x is a student of

Class XI of your school}

Watch Video Solution

2. Examine whether the following statements are true or false:(i) $\{a, b\}\{b, c, a\}$(ii) $\{a, e\} \subset$ { x : x is a vowel in the English alphabet}(iii) $\{1, 2, 3\} \subset \{1, 3, 5\}$(iv) `{ a }sub { a , b , c

Watch Video Solution

3. Let A={1,2,{3,4},5}. Which of the following statement are incorrect and why?

{{3,4}} $\subset$ A

Watch Video Solution

4. Write down all the subsets of the following sets :

(i) {a}

(b) {a, b}

(c) $\{1, 2, 3\}$

(d) ϕ

Watch Video Solution

5. How many elements has P(A), if $A = \phi$?

Watch Video Solution

6. Write the following as intervals :

(i) $\{x : x \in R, \ -4 < x \leq 6\}$

(ii) $\{x : x \in R, \ -12 < x < \ -10\}$

(iii) $\{x : x \in R, 0 \leq x < 7\}$

(iv) $\{x : x \in R, 3 \leq x \leq 4\}$.

Watch Video Solution

7. Write the following intervals in set-builder form :

(i) $(-3, 0)$

(ii) $[6, 12]$

(iii) $(6, 12]$

(iv) $[-23, 5)$.

Watch Video Solution

8. What universal set(s) would you propose for each of the following ?

(i) The set of right triangles

(ii) The set of isosceles triangles.

Watch Video Solution

9. Given the set A={1,3,5},B={2,4,6} and C={0,2,4,6,8}, which of the following may be considered as universal set(s) for all the three sets A,B and C

ϕ

Watch Video Solution

Watch Video Solution

Exercise 1 4

1. Find the union of each of the following pairs of sets :(i) $X = \{1, 3, 5\}$ $Y = \{1, 2, 3\}$(ii) $A = [a, e, i, o, u\}$ $B = [a, b, c\}$(iii) A = {x : x is a natural number and multiple of 3} B = {x : x is a na

Watch Video Solution

2. Let $A = \{a, b\}$, $B = \{a, b, c\}$. Is $A \subset B$? What is $A \cup B$?

Watch Video Solution

3. If A and B are two sets such that $A \subset B$, then what is $A \cap B$?

Watch Video Solution

4. If

$A = \{1, 2, 3, 4\}, B = \{3, 4, 5, 6\}, C = \{5, 6, 7, 8\}$ and $D = \{7, 8, 9, 10\}$

, find :

(i) $A \cup B$

(ii) $A \cup C$

(c) $B \cup C$

(iv) $B \cup D$

(v) $A \cup B \cup C$

(vi) $A \cup B \cup D$

(vii) $B \cup C \cup D$.

Watch Video Solution

5. Find the intersection of each pair of sets of question 1 above.

Watch Video Solution

6. If

$A = \{3, 5, 7, 9, 11\}, B = \{7, 9, 11, 13\}, C = \{11, 13, 15\}$ and $D = \{15, 17\}$

find :

(i) $A \cap B$

(ii) $B \cap C$

(iii) $A \cap C \cap D$

(iv) $A \cap C$

(v) $B \cap D$

Watch Video Solution

7. If A = $\{x : x$ is a natural number $\}$, B = $\{x : x$ is an even natural number$\}$

C = $\{x : x$ is an odd natural number$\}$ and D = $\{x : x$ is a prime number $\}$, find

$C \cap D$

Watch Video Solution

8. Which of the following pairs of sets are disjoint ?

(i) $\{1, 2, 3, 4\}$ and {x : x is natural number and $4 \leq x \leq 6$}

(ii) $\{a, e, i, o, u\}$ and $\{c, d, e, f\}$

(iii) {x : x is an even inetger} and {x : x is an odd inetger}.

Watch Video Solution

9. A

$A = \{3, 6, 9, 12, 15, 18, 21\}, B = \{4, 6, 12, 16, 20\}, C = \{2, 4, 6, 8, 10, 12, 1$

, Find :

(i) $A - B$

(ii) $A - C$

(iii) $A - D$

(iv) $B - A$

(v) $C - A$

(vi) $D - A$

(vii) $B - C$

(viii) $B - D$

(ix) $C - B$

(x) $D - B$

(xi) $C - D$

(xii) $D - C$.

Watch Video Solution

10. If $X = \{a, b, c, d\}$ and $Y = \{f, b, d, g\}$, find (i) $X - Y$ (ii) $Y - X$ (iii) $X \cap Y$

Watch Video Solution

11. If R is the set of real numbers and Q is the set of rational numbers, then what is $R - Q$?

Watch Video Solution

12. State whether each of the following statement is true or false. Justify your answer.(i) $\{2, 3, 4, 5\}$and $\{3, 6\}$are disjoint sets,(ii) $\{a, e, i, o, u\}$and $\{a, b, c, d\}$are disjoint sets, (iii) $\{2, 6, 10, 14\}$ and $\{3, 7, 11, 15\}$ are disjoints sets (iv) $\{2, 6, 10\}$ and $\{3, 7, 11\}$ are disjoint sets.

Watch Video Solution

Exercise 1 5

1. Let $U = \{1, 2, 3, 4, 5, 6, 7, 8, 9\}, A = \{1, 2, 3, 4\}, B = \{2, 4, 6, 8\}$ and $C = \{3,$

Find :

(i) A'

(ii) B'

(iii) $(A \cup C)'$

(iv) $(A \cap B)'$

(v) $(A')'$

(vi) $(B - C)'$.

Watch Video Solution

2. If $U = \{a, b, c, d, e, f, g, h\}$, find the complements of the following sets :(i) $A = \{a, b, c\}$ (ii) $B = \{d, e, f, g]$ (iii) $C = \{a, c, e, g\}$ (iv) $D = \{f, g, h, a)$

Watch Video Solution

3. Taking the set of natural numbers as the universal set, write down the complements of the following sets:(i) {x : x is an even natural number} (ii) { x: x is an odd natural number}(iii) {x: x is a positive multiple of 3} (iv) { x: x i

Watch Video Solution

4. Let$\mathrm{U} = \{1, 2, 3, 4, 5, 6, 7, 8, 9\}, A = \{2, 4, 6, 8\} and B = \{2, 3, 5, 7\}$. Verify that: $(A \cup B)' = A' \cap B'$ (ii) $(A \cap B)' = A' \cup \mathrm{Bprime}\hat{}$.

Watch Video Solution

Watch Video Solution

5. Draw appropriate Venn diagram for each of the following :(i) $(A \cup B)'$ (ii) $A' \cap B'$ (iii) $(A \cap B)'$ (iv) $A' \cup B'$

Watch Video Solution

6. Let U be the set of all triangles in a plane. If A is the set of all triangles with at least one angle different from 60°, what is A'?

Watch Video Solution

7. Fill in the blanks to make each of the following a true statement : (i) $A \cup A' = \ldots$ (ii) $\varphi' \cap A = \ldots$(iii) $A \cap A' = \ldots$ (iv) $\cup' \cap A = \ldots$

Watch Video Solution

Exercise 1 6

1. If X and Y are two sets such that $n(X) = 17, n(Y) = 23$ and $n(X \cup Y) = 38$ find $n(X \cap Y)$.

Watch Video Solution

2. If X and Y are two sets such that $X \cup Y$ has 18 elements, X has 8 elements and Y has 15 elements; how many elements does $X \cap Y$ have?

Watch Video Solution

3. In a group of400 people, 250 can speak Hindi and 200 can speak English. How many people can speak both Hindi and English?

Watch Video Solution

4. If S and T are two sets such that S has 21 elements, T has 32 elements, and $S \cap T$ has 11 elements, how many elements does $S \cup T$ have?

Watch Video Solution

5. If X and Y are two sets such that X has 40 elements, $X \cup Y$ has 60 elements and $X \cap Y$ has 10 elements, how many elements does Y have?

Watch Video Solution

6. In a group of 70 people, 37 like coffee, 52 like tea and each person likes at least one of the two drinks. How many people like both coffee and tea?

Watch Video Solution

7. In a group of 65 people, 40 like cricket, 10 like both cricket and tennis. How many like tennis only and not cricket? How many like tennis?

Watch Video Solution

8. In a committee, 50 people speak French, 20 speak Spanish and 10 speak both Spanish and French. How many speak at least one of these two languages?

Watch Video Solution

Misc Exercise

1. Decide among the following sets, which are subsets of which: $A = \{x : x$ satisfies $x^2 - 8x + 12 = 0\}, \ B = \{2, 4, 6\}, \ C = \{2, 4, 6, 8\}, \ D = \{6\}.$

Watch Video Solution

2. In each of the following, determine whether the statement is true or false. If it is true, prove it. If it is false, give an example. (i) $If \quad x \in A \quad and \quad A \in B, \quad then \quad x \in B$ (ii) `If" "A subB" "a n d" "B in C ," "t h e n" "Asu

Watch Video Solution

3. Let A, B and C be the sets such that $A \cup B = A \cup C$and $A \cap B = A \cap C$. Show that $B = C$.

Watch Video Solution

4. Show that the following four conditions are equivalent :

(i) $A \subset B$

(ii) $A - B = \phi$

(iii) $A \cup B = B$

(iv) $A \cap B = A$.

Watch Video Solution

5. Show that if $A \subset B$, then $C \quad B \subset C \quad A$.

Watch Video Solution

6. Assume that $P(A) = P(B)$. Show that $A = B$

Watch Video Solution

7. Is it true that for any sets A and B, $P(A) \cup P(B) = P(A \cup B)$? Justify your answer.

Watch Video Solution

8. Show that for any sets A and B,$A = (A \cap B) \cup (A - B)$and $A \cup (B - A) = (A \cup B)$

Watch Video Solution

9. Using properties of sets, show that (i) $A \cup (A \cap B) = A$ (ii) $A \cap (A \cup B) = A$.

Watch Video Solution

Watch Video Solution

10. Show that $A \cap B = A \cap C$ need not imply $B = C$

Watch Video Solution

11. Let A and B be sets. If $A \cap X = B \cap X = \varphi$and $A \cup X = B \cup X$for some set X, show that $A = B$.(Hints $A = A \cap (A \cup X), B = B \cap (B \cup X)$and use Distributive law)

Watch Video Solution

12. Find sets A, B and C such that $A \cap B$, $B \cap C$ and $A \cap C$ are nonempty sets and $A \cap B \cap C = \varphi$.

Watch Video Solution

13. In a survey of 600 students in a school, 150 students were found to be taking tea and 225 taking coffee, 100 were taking both tea and coffee. Find how many students were taking neither tea nor coffee?

Watch Video Solution

14. In a group of students, 100 students know Hindi, 50 know English and 25 know both. Each of the students knows either Hindi or English. How many students are there in the group?

Watch Video Solution

15. In a survey of 60 people, it was found that 25 people read newspaper H. 26 read newspaper T, 26 read newspaper 1, 9 read both H and I. 11 read both H and T, 8 read both T and I, 3 read all three newspapers. Find: (i) the number of people who read at least one of the newspapers. (ii) the number of people who read exactly one newspaper

Watch Video Solution

Watch Video Solution

16. In a survey it was found that 21 people liked product A, 26 liked product B and 29 liked product C. If 14 people liked products A and B, 12 people liked products C and A, 14 people liked products B and C and 8 liked all the three products. Find how many liked products C only?

Watch Video Solution