doubtnut
India's Number 1 Education App

# MATHS

## BOOKS - CENGAGE PUBLICATION

## SEQUENCES AND SERIES

### Others

**1.** Find the sum of the following series to $n$ terms

$5+7+13+31+85+$

Watch Video Solution

**2.** Find the sum to $n$ terms of the series

$1/(1\times 2)+1/(2\times 3)+1/(3\times 4)+....\ +1/n(n+1)$

Watch Video Solution

**3.** If $\sum_{r=1}^{n} T_r = (3^n - 1)$, then find the sum of $\sum_{r=1}^{n} \frac{1}{T_r}$.

Watch Video Solution

**4.** Find the sum to $n$ terms of the series $3 + 15 + 35 + 63 +$

Watch Video Solution

**5.** Sum of $n$ terms the series : $1^2 - 2^2 + 3^2 - 4^2 + 5^2 - 6^2 + \ldots.$

Watch Video Solution

**6.** If $\sum_{r=1}^{n} T_r = n(2n^2 + 9n + 13)$, then find the sum $\sum_{r=1}^{n} \sqrt{T_r}$.

Watch Video Solution

**7.** Find the sum of the series $31^3 + 32^3 + .... + 50^3$.

Watch Video Solution

**8.** Find the sum of the first n terms of the series $1^3 + 3.2^2 + 3^3 + 3.4^2 + 5^2 + 3.6^2 + ....$ when n is odd

Watch Video Solution

**9.** Find the sum of the series $1.\ n + 2(n-1) + 3(n-2) + .... .\ n.1$.

Watch Video Solution

**10.** Find the sum of the series $\frac{1^3}{1} + \frac{1^3 + 2^3}{1+3} + \frac{1^3 + 2^3 + 3^3}{1+3+5} +$ up to $n$ terms.

Watch Video Solution

**11.** If $a, b, c$ are in A.P., then prove that the following are also in A.P. $a^2(b+c), b^2(c+a), c^2(a+b)$

Watch Video Solution

**12.** If $a, b, c$ are in A.P., then prove that the following are also in A.P. $\frac{1}{\sqrt{b}+\sqrt{c}}, \frac{1}{\sqrt{c}+\sqrt{a}}, \frac{1}{\sqrt{a}+\sqrt{b}}$

Watch Video Solution

**13.** If $a, b, c$ are in A.P., then prove that the following are also in A.P. $a\left(\frac{1}{b}+\frac{1}{c}\right), b\left(\frac{1}{c}+\frac{1}{a}\right), c\left(\frac{1}{a}+\frac{1}{b}\right)$

Watch Video Solution

**14.** The Fibonacci sequence is defined by $1 = a_1 = a_2$ and $a_n = a_{n-1} + a_{n-2}, n > 2$. Find $\frac{a_{n+1}}{a_n}$, for n=5.

Watch Video Solution

**15.** Consider the sequence defined by $a_n = an^2 + bn + c$. If $a_1 = 1, a_2 = 5, and a_3 = 11,$ then find the value of $a_{10}$.

Watch Video Solution

**16.** Show that the sequence 9, 12, 15, 18, ... is an A.P. Find its 16th term and the general term.

Watch Video Solution

**17.** A sequence of integers $a_1 + a_2 + ..... + a_n$ satisfies $a_{n+2} = a_{n+1} - a_n$ for $n \geq 1$ . Suppose the sum of first 999 terms is 1003 and the sum of the first 1003 terms is -99. Find the sum of the first 2002 terms.

Watch Video Solution

**18.** Write down the sequence whose nth term is $2^n/n$ and (ii) $[3+(-1)^n]/3^n$

Watch Video Solution

**19.** Write the first three terms of the sequence defined by $a_1 = 2, a_{n+1} = \frac{2a_n + 3}{a_n + 2}$.

Watch Video Solution

**20.** Find the sequence of the numbers defined by $a_n = \left\{ \frac{1}{n}, \right.$ when n is odd $-\frac{1}{n}$, when n is even

Watch Video Solution

**21.** Find the sum of $n$ terms of the sequence $(a_n), where a_n = 5 - 6n, n \in N.$

Watch Video Solution

Watch Video Solution

**22.** Show that the sequence $\log a, \log(ab), \log\left(ab^2\right), \log\left(ab^3\right),$ is an A.P. Find the nth term.

Watch Video Solution

**23.** Find the sum of the following series: $\frac{1}{2}+\frac{1}{3^2}+\frac{1}{2^3}+\frac{1}{3^4}+\frac{1}{2^5}+\frac{1}{3^6}+\ldots+\infty$

Watch Video Solution

**24.** Consider two A.P.: $S_2: 2, 7, 12, 17, 500 terms$ $and S_1: 1, 8, 15, 22, 300 terms$ Find the number of common term. Also find the last common term.

Watch Video Solution

**25.** If pth, qth, and rth terms of an A.P. are $a, b, c,$ respectively, then show that $(a-b)r+(b-c)p+(c-a)q=0$

Watch Video Solution

**26.** The sum of the first four terms of an A.P. is 56. The sum of the last four terms is 112. If its first term is 11, then find the number of terms.

Watch Video Solution

**27.** Given two A.P. $2, 5, 8, 11.....T_{60}$ and $3, 5, 7, 9, .....T_{50}$. Then find the number of terms which are identical.

Watch Video Solution

**28.** In a certain A.P., 5 times the 5th term is equal to 8 times the 8th terms then find its 13th term.

Watch Video Solution

**29.** Find the term of the series $25, 22\frac{3}{4}, 20\frac{1}{2}, 18\frac{1}{4}$ which is numerically the smallest.

Watch Video Solution

**30.** How many terms are there in the A.P. 3, 7, 11, ... 407?

Watch Video Solution

**31.** If $a, b, c, d, e$ are in A.P., the find the value of $a - 4b + 6c - 4d + e$.

Watch Video Solution

**32.** If $\frac{b+c-a}{a}, \frac{c+a-b}{b}, \frac{a+b-c}{c},$ are in A.P., prove that $\frac{1}{a}, \frac{1}{b}, \frac{1}{c}$ are also in A.P.

Watch Video Solution

**33.** If $a, b, c \in R+$ form an A.P., then prove that $a+1/(bc), b+(1/ac), c+1/(ab)$ are also in A.P.

Watch Video Solution

**34.** Find the degree of the expression $(1+x)(1+x^6)(1+x^{11})\ldots\ldots.(1+x^{101})\cdot$

Watch Video Solution

**35.** In an A.P. of 99 terms, the sum of all the odd-numbered terms is 2550. Then find the sum of all the 99 terms of the A.P.

Watch Video Solution

**36.** Divide 32 into four parts which are in A.P. such that the ratio of the product of extremes to the product of means is 7:15.

Watch Video Solution

**37.** Show $(m+n)th$ and $(m-n)th$ terms of an A.P. is equal to twice the mth terms.

Watch Video Solution

**38.** If the sum of three consecutive numbers in A.P., is 24 and their product is 440, find the numbers.

Watch Video Solution

**39.** Prove that the sum of $n$ number of terms of two different A.P. s can be same for only one value of $n$.

Watch Video Solution

**40.** In an A.P. if $S_1 = T_1 + T_2 + T_3 + \ldots . + T_n$ (n is odd) $S_2 = T_2 + T_4 + T_6 + \ldots\ldots\ldots + T_{n-1}$ , then find the value of $S_1 / S_2$ in terms of $n$.

Watch Video Solution

**41.** If the sum of the series 2, 5, 8, 11, ... is 60100, then find the value of $n$.

Watch Video Solution

**42.** The digits of a positive integer, having three digits, are in A.P. and their sum is 15. The number obtained by reversing the digits is 594 less than the original number. Find the number.

Watch Video Solution

**43.** If eleven A.M. 's are inserted between 28 and 10, then find the number of integral A.M. 's.

Watch Video Solution

**44.** Between 1 and 31, m numbers have been inserted in such a way that the resulting sequence is an A. P. and the ratio of $7^{th}$ and $(m-1)^{th}$ numbers is 5 : 9. Find the value of m.

Watch Video Solution

**45.** Find the sum of first 24 terms of the A.P. $a_1, a_2, a_3 \ldots\ldots$ , if it is inown that $a_1 + a_5 + a_{10} + a_{15} + a_{20} + a_{24} = 225.$

Watch Video Solution

**46.** If the arithmetic progression whose common difference is nonzero the sum of first $3n$ terms is equal to the sum of next $n$ terms. Then, find

the ratio of the sum of the $2n$ terms to the sum of next $2n$ terms.

Watch Video Solution

**47.** The sum of $n$ terms of two arithmetic progressions are in the ratio $5n+4:9n+6$. Find the ratio of their 18th terms.

Watch Video Solution

**48.** If the first two terms of as H.P. are $\frac{2}{5}$ and $\frac{12}{13}$, respectively. Then find the largest term.

Watch Video Solution

**49.** Insert five arithmetic means between 8 and 26. or Insert five numbers between 8 and 26 such that the resulting sequence is an A.P.

Watch Video Solution

**50.** If $a, b, c$ are in G.P. and $a-b, c-a, andb-c$ are in H.P., then prove that $a+4b+c$ is equal to 0.

Watch Video Solution

**51.** Find the number of terms in the series $20, 19\frac{1}{3}, 18\frac{2}{3}...$ the sum of which is 300. Explain the answer.

Watch Video Solution

**52.** If $a, bandc$ are in A.P., $ax, by, andcz$ in G.P. and $x, y, z$ in H.P. then prove that $\frac{x}{z}+\frac{z}{x}=\frac{a}{c}+\frac{c}{a}$.

Watch Video Solution

**53.** Find the sum of all three-digit natural numbers, which are divisible by 7.

Watch Video Solution

**54.** If $a, b, c,$ and $d$ are in H.P., then find the value of $\frac{a^{-2}-d^{-2}}{b^{-2}-c^{-2}}$.

Watch Video Solution

**55.** Prove that a sequence in an A.P., if the sum of its $n$ terms is of the form $An^2 + Bn, where A, B$ are constants.

Watch Video Solution

**56.** The product of the three numbers in G.P. is 125 and sum of their product taken in pairs is $\frac{175}{2}$. Find them.

Watch Video Solution

**57.** If the sequence $a_1, a_2, a_3, \ldots\ldots a_n, \cdot$ forms an A.P., then prove that

$$a_1^2 - a_2^2 + a_3^2 - a_4^2 + \ldots\ldots + a_{2n-1}^2 - a_{2n}^2 = \frac{n}{2n-1}(a_1^2 - a_{2n}^2)$$

Watch Video Solution

**58.** Find the value of $n$ so that $\frac{a^{n+1} + b^{n+1}}{a^n + b^n}$ may be the geometric mean between a and b.

Watch Video Solution

**59.** Three non-zero numbers $a, b, c$ are in A.P. Increasing $a$ by 1 or increasing $c$ by 2, the numbers are in G.P. Then find $b - a$

Watch Video Solution

**60.** A G.P. consists of an even number of terms. If the sum of all the terms is 5 times the sum of terms occupying odd places, then find its common

ratio.

Watch Video Solution

**61.** If a, b, c and d are in G.P. show that $(a^2+b^2+c^2)(b^2+c^2+d^2)=(ab+bc+cd)^2$.

Watch Video Solution

**62.** If the sum of $n$ terms of a G.P. is $3-\frac{3^{n+1}}{4^{2n}}$, then find the common ratio.

Watch Video Solution

**63.** Which term of the G.P. $2, 1, \frac{1}{2}, \frac{1}{4}, is \frac{1}{128}$?

Watch Video Solution

**64.** $'n'A.M's$ are inserted between a and 2b, and then between 2a and b. If $p^{th}$ mean in each case is a equal, $\frac{a}{b}$ is equal to

Watch Video Solution

**65.** If $\frac{a^n + b^n}{a^{n-1} + b^{n-1}}$ is the A.M. between a and b, then find the value of n.

Watch Video Solution

**66.** The first and second terms of a G.P. are $x^{-4}$ and $x^n$, respectively. If $x^{52}$ is the 8th term, then find the value of $n$.

Watch Video Solution

**67.** If $\frac{a + bx}{a - bx} = \frac{b + cx}{b - cx} = \frac{c + dx}{c - dx} (x \neq 0)$, then show that a, b, c and d are in G.P.

Watch Video Solution

**68.** If $n$ arithmetic means are inserted between 2 and 38, then the sum of the resulting series is obtained as 200. Then find the value of $n$.

Watch Video Solution

**69.** The first terms of a G.P. is 1. The sum of the third and fifth terms is 90. Find the common ratio of the G.P.

Watch Video Solution

**70.** If $a, b, c, d, e, f$ are A.M.s between 2 and 12, then find the sum $a + b + c + d + e + f$.

Watch Video Solution

**71.** Three positive numbers from an increasing G.P. If the middle term in this G.P is double , the new numbers are in A.P then the common ratio of the G.P. is :

Watch Video Solution

**72.** Divide 28 into four parts in an A.P. so that the ratio of the product of first and third with the product of second and fourth is 8:15.

Watch Video Solution

**73.** The fourth, seventh, and the last term of a G.P. are 10, 80, and 2560, respectively. Find the first term and the number of terms in G.P.

Watch Video Solution

**74.** If $(b-c)^2, (c-a)^2, (a-b)^2$ are in A.P., then prove that $\frac{1}{b-c}, \frac{1}{c-a}, \frac{1}{a-b}$ are also in A.P.

Watch Video Solution

**75.** If $a, b, c, d$ are in G.P. prove that $(a^n+b^n), (b^n+c^n), (c^n+d^n)$ are in G.P.

Watch Video Solution

**76.** Let $S_n$ denote the sum of first $n$ terms of an A.P. If $S_{2n}=3S_n,$ then find the ratio $S_{3n}/S_n.$

Watch Video Solution

**77.** If $p, q, andr$ are inA.P., show that the pth, qth, and rth terms of any G.P. are in G.P.

Watch Video Solution

**78.** Find four number in an A.P. whose sum is 20 and sum of their squares is 120.

Watch Video Solution

**79.** Find the sum of the following series : $0.7 + 0.77 + 0.777 + \rightarrow n$ terms

Watch Video Solution

**80.** Find the sum of the series $\frac{1}{3^2+1} + \frac{1}{4^2+2} + \frac{1}{5^2+3} + \frac{1}{6^2+4} + \infty$

Watch Video Solution

**81.** Prove that in a sequence of numbers 49,4489,444889,44448889 in which every number is made by inserting 48-48 in the middle of previous as indicated, each number is the square of an integer.

Watch Video Solution

**82.** Find the sum of first 100 terms of the series whose general term is given by $a_k = \left(k^2 + 1\right)k!$

Watch Video Solution

**83.** If the continued product o three numbers in a G.P. is 216 and the sum of their products in pairs is 156, find the numbers.

Watch Video Solution

**84.** Find the sum of the series $\frac{2}{1\times 2}+\frac{5}{2\times 3}\times 2+\frac{10}{3\times 4}\times 2^2+\frac{17}{4\times 5}\times 2^3+\ \rightarrow n$ terms.

Watch Video Solution

**85.** The sum of some terms of G. P. is 315 whose first term and the common ratio are 5 and 2, respectively. Find the last term and the number of terms.

Watch Video Solution

**86.** A sequence of numbers $A_n, n=1,2,3$ is defined as follows : $A_1=\frac{1}{2}$ and for each $n\geq 2,\ A_n=\left(\frac{2n-3}{2n}\right)A_{n-1}$ , then prove that $\sum_{k=1}^{n}A_k<1, n\geq 1$

Watch Video Solution

**87.** The sum of three numbers in GP. is 56. If we subtract 1, 7, 21 from these numbers in that order, we obtain an arithmetic progression. Find the numbers.

Watch Video Solution

**88.** Find the sum of the products of the ten numbers $\pm 1,\ \pm 2,\ \pm 3,\ \pm 4, and \pm 5$ taking two at a time.

Watch Video Solution

**89.** If a, b, c are in A.P., b, c, d are in G.P. and $\frac{1}{c}, \frac{1}{d}, \frac{1}{e}$ are in A.P. prove that a, c, e are in G.P.

Watch Video Solution

**90.** Find the sum $\sum_{r=0} .^{n+r} C_r$ .

Watch Video Solution

**91.** Find the sum to $n$ terms of the sequence $(x+1/x)^2, \left(x^2+1/x\right)^2, \left(x^3+1/x\right)^2, ....$

Watch Video Solution

**92.** Write the first five terms of the following sequence and obtain the corresponding series. $a_1 = a_2 = 2, a_n = a_{n-1} - 1, n > 2$

Watch Video Solution

**93.** Prove that the sum to $n$ terms of the series $11 + 103 + 1005 + is\left(\frac{10}{9}\right)(10^n - 1) + n^2.$

Watch Video Solution

**94.** If $a_{n+1} = \frac{1}{1-a_n}$ for $n \geq 1$ and $a_3 = a_1$. then find the value of $(a_{2001})^{2001}$.

Watch Video Solution

**95.** Determine the number of terms in a G.P., if $a_1 = 3, a_n = 96, and S_n = 189.$

Watch Video Solution

**96.** Let $\{a_n\}(n \geq 1)$ be a sequence such that $a_1 = 1, and 3a_{n+1} - 3a_n = 1$ for all $n \geq 1$. Then find the value of $a_{2002}$.

Watch Video Solution

**97.** Let $S$ be the sum, $P$ the product, and $R$ the sum of reciprocals of $n$ terms in a G.P. Prove that $P^2R^n = S^n$.

Watch Video Solution

**98.** If the pth term of an A.P. is $q$ and the qth term is $p$ , then find its rth term.

Watch Video Solution

**99.** Find the product of three geometric means between 4 and 1/4.

Watch Video Solution

**100.** if $(m+1)th, (n+1)th \text{ and } (r+1)th$ term of an AP are in GP.and m, n and r in HP. . find the ratio of first term of A.P to its common difference

Watch Video Solution

**101.** Insert four G.M.'s between 2 and 486.

Watch Video Solution

**102.** Find the sum $1^2 + (1^2 + 2^2) + (1^2 + 2^2 + 3^2) +$ up to 22nd term.

Watch Video Solution

**103.** If $G$ is the geometric mean of $x and y$ then prove that $\frac{1}{G^2 - x^2} + \frac{1}{G^2 - y^2} = \frac{1}{G^2}$

Watch Video Solution

**104.** If the A.M. of two positive numbers $a and b (a > b)$ is twice their geometric mean. Prove that : $a : b = (2 + \sqrt{3}) : (2 - \sqrt{3})$.

Watch Video Solution

**105.** The sum of infinite number of terms in G.P. is 20 and the sum of their squares is 100. Then find the common ratio of G.P.

Watch Video Solution

**106.** Find the sum of the series `1+2(1-x)+3(1-x)(1-2x)+....+n(1-x)(1-2x) (1-3x).....[1-(n-1)x].

Watch Video Solution

**107.** Prove that $6^{1/2} \times 6^{1/4} \times 6^{1/8} \ldots \infty = 6.$

Watch Video Solution

**108.** Three numbers are in G.P. whose sum is 70. If the extremes be each multiplied by 4 and the means by 5, they will be in A.P. Find the numbers.

Watch Video Solution

**109.** If

$$x = a + \frac{a}{r} + \frac{a}{r^2} + \infty, y = b - \frac{b}{r} + \frac{b}{r^2} + \infty, andz = c + \frac{c}{r^2} + \frac{c}{r^4} + \infty$$

prove that (x y)/z=(a b)/c

Watch Video Solution

**110.** Find the sum of n terms $1 + 4 + 13 + 40 + 121 + \ldots.$

Watch Video Solution

**111.** If each term of an infinite G.P. is twice the sum of the terms following it, then find the common ratio of the G.P.

Watch Video Solution

**112.** The sum to $n$ terms of series $1 + \left(1 + \frac{1}{2} + \frac{1}{2^2}\right) + \left(1 + \frac{1}{2} + \frac{1}{2^2} + \frac{1}{2^3}\right) +$ is

Watch Video Solution

**113.** Find the sum of the following series: $(\sqrt{2}+1)+1+(\sqrt{2}-1)+\ldots\ldots+\infty$

Watch Video Solution

**114.** If the set of natural numbers is partitioned into subsets $S_1=\{1\}, S_2=\{2,3\}, S_3=\{4,5,6\}$ and so on then find the sum of the terms in $S_{50}$.

Watch Video Solution

**115.** If $p(x)=\left(1+x^2+x^4++x^{2n-2}\right)/\left(1+x+x^2++x^{n-1}\right)$ is a polomial in $x$ , then find possible value of $n$.

Watch Video Solution

**116.** If the sum of the squares of the first $n$ natural numbers exceeds their sum by $330$, then find $n$.

Watch Video Solution

**117.** If f(x) is a function satisfying f(x+y)=f(x)f(y) for all x,y $\in$ N such that f(1) =3 and $\sum_{x=1}^{n} f(x) = 120$, then the value of n is

Watch Video Solution

**118.** If $\sum_{r=1}^{n} T_r = \frac{n}{8}(n+1)(n+2)(n+3)$ then find $\sum_{r=1}^{n} \frac{1}{T_r}$

Watch Video Solution

**119.** Find the sum to n terms of the series : $1 \times 2 \times 3 + 2 \times 3 \times 4 + 3 \times 4 \times 5 + \ldots$

Watch Video Solution

**120.** If the sum to infinity of the series $3+(3+d)\frac{1}{4}+(3+2d)\frac{1}{4^2}+.....\infty$ is $\frac{44}{9}$, then find d ..

Watch Video Solution

**121.** Find the sum to infinity of the series $1^2+2^2x+3^2x^2+\infty$.

Watch Video Solution

**122.** If $a, b, c, d$ are in G.P., then prove that $\left(a^3+b^3\right)^{-1}, \left(b^3+c^3\right)^{-1}, \left(c^3+d^3\right)^{-1}$ are also in G.P.

Watch Video Solution

**123.** Find the sum of the series $1-3x+5x^2-7x^3+\ \rightarrow n$ terms.

Watch Video Solution

**124.** In a geometric progression consisting of positive terms, each term equals the sum of the next terms. Then find the common ratio.

Watch Video Solution

**125.** If the A.M. between two numbers exceeds their G.M. by 2 and the GM. Exceeds their H.M. by 8/5, find the numbers.

Watch Video Solution

**126.** The AM of two given positive numbers is 2. If the larger number is increased by 1, the GM of the numbers becomes equal to the AM to the given numbers. Then, the HM of the given numbers is

Watch Video Solution

**127.** Find the sum of the series $1 + 3x + 5x^2 + 7x^3 + \ldots\ldots\ldots$ upto $n$ terms.

Watch Video Solution

**128.** If $\frac{a-x}{px} = \frac{a-y}{qy} = \frac{a-z}{rz}$ and $p, q,$ and $r$ are in A.P., then prove that $x, y, z$ are in H.P.

Watch Video Solution

**129.** Find the sum of $n$ terms of the series $1 + \frac{4}{5} + \frac{7}{5^2} + \frac{10}{5^3} + \ldots\ldots$

Watch Video Solution

**130.** Find the sum $\frac{1^2}{2} - \frac{3^2}{2^2} + \frac{5^2}{2^3} - \frac{7^2}{2^4} + \ldots. \infty.$

Watch Video Solution

**131.** If $H$ is the harmonic mean between $P$ and $Q$ then find the value of $H/P + H/Q$.

Watch Video Solution

**132.** If $T_r = r(r^2 - 1)$, then find $\sum_{r=2}^{\infty} \frac{1}{T_r}$.

Watch Video Solution

**133.** Insert four H.M.'s between 2/3 and 2/13.

Watch Video Solution

**134.** If $a, b, andc$ are respectively, the pth, qth , and rth terms of a G.P., show that $(q-r)\log a + (r-p)\log b + (p-q)\log c = 0$.

Watch Video Solution

**135.** The A.M. and H.M. between two numbers are 27 and 12, respectively, then find their G.M.

Watch Video Solution

**136.** If $a, a_1, a_2, a_3, a_{2n}, b$ are in A.P. and $a, g_1, g_2, g_3, , g_{2n}, b$ . are in G.P. and $h$ s the H.M. of $aandb,$ then prove that $\frac{a_1 + a_{2n}}{g_1 g_{2n}} + \frac{a_2 + a_{2n-1}}{g_1 g_{2n-1}} + + \frac{a_n + a_{n+1}}{g_n g_{n+1}} = \frac{2n}{h}$

Watch Video Solution

**137.** If nine arithmetic means and nine harmonic means are inserted between 2 and 3 alternatively, then prove that $A + 6/H = 5$ (where $A$ is any of the A.M.'s and $H$ the corresponding H.M.).

Watch Video Solution

**138.** If $x, 1, andz$ are in A.P. and $x, 2, andz$ are in G.P., then prove that $x, and4, z$ are in H.P.

Watch Video Solution

**139.** Find two numbers whose arithmetic mean is 34 and the geometric mean is 16.

Watch Video Solution

**140.** If a,b,c ,d and p are distinct real number such that $(a^2+b^2+c^2)p^2-2(ab+bc+cd)p+(b^2+c^2+d^2)\leq 0$ then a,b,c,d are in

Watch Video Solution

**141.** If A.M. and G.M. between two numbers is in the ratio $m:n$ then prove that the numbers are in the ratio $\left(m+\sqrt{m^2-n^2}\right):\left(m-\sqrt{m^2-n^2}\right)$.

Watch Video Solution

**142.** Prove that $(666....6)^2+(888....8)=4444.... .4$.

Watch Video Solution

**143.** If $a$ is the A.M. of $b$ and $c$ and the two geometric mean are $G_1$ and $G_2$, then prove that $G_1^3+G_2^3=2abc$

Watch Video Solution

**144.** If a,b,c ,d are distinct integer in AP such that $d=a^2+b^2+c^2$, then a+b+c+d is

Watch Video Solution

**145.** The 8th and 14th term of a H.P. are 1/2 and 1/3, respectively. Find its 20th term. Also, find its general term.

Watch Video Solution

**146.** Find the number of common terms to the two sequences 17,21,25,...,417 and 16,21,26,...,466.

Watch Video Solution

**147.** If the 20th term of a H.P. is 1 and the 30th term is -1/17, then find its largest term.

Watch Video Solution

**148.** Find the sum $\frac{3}{2}-\frac{5}{6}+\frac{7}{18}-\frac{9}{54}+\ldots\infty.$

Watch Video Solution

**149.** If $a, b, c and d$ are in H.P., then prove that $(b+c+d)/a, (c+d+a)/b, (d+a+b)/c$ and $(a+b+c)/d$ , are in A.P.

Watch Video Solution

**150.** The harmonic mean between two numbers is 21/5, their A.M. $'A'$ and G.M. $'G'$ satisfy the relation $3A+G^2=36.$ Then find the sum of square of numbers.

Watch Video Solution

**151.** The mth term of a H.P is $n$ and the nth term is $m$ . Proves that its rth term is $\frac{mn}{r}$

Watch Video Solution

**152.** The pth term of an A.P. is $a$ and qth term is $b$. Then find the sum of its $(p+q)$ terms.

Watch Video Solution

**153.** If $a > 1, b > 1$ and $c > 1$ are in G.P., then show that $\frac{1}{1+\log_e a}, \frac{1}{1+\log_e b}$ and $\frac{1}{1+\log_e c}$ are in H.P.

Watch Video Solution

**154.** Solve the equation $(x+1)+(x+4)+(x+7)+\ldots.+(x+28)=155.$

Watch Video Solution

Watch Video Solution

**155.** If $a, b, andc$ be in G.P. and $a+x, b+x, \text{ and } c+x$ in H.P. then find the value of x(a ,b and c are distinct numbers) .

Watch Video Solution

**156.** The ratio of the sum of m and n terms of an A.P. is $m^2 : n^2$. Show that the ratio mth and nth term is (2m-1) : (2n-1).

Watch Video Solution

**157.** If first three terms of the sequence $\frac{1}{16}, a, b, \frac{1}{6}$ are in geometric series and last three terms are in harmonic series, then find the values of $a, b$.

Watch Video Solution

**158.** The sum of $n, 2n, 3n$ terms of an A.P. are $S_1 S_2, S_3,$ respectively. Prove that $S_3 = 3(S_2 - S_1)$.

Watch Video Solution

**159.** In a certain A.P., 5 times the 5th term is equal to 8 times the 8th terms then find its 13th term.

Watch Video Solution

**160.** If $x$ is a positive real number different from 1, then prove that the numbers $\frac{1}{1+\sqrt{x}}, \frac{1}{1-x}, \frac{1}{1-\sqrt{x}},,$ are in A.P. Also find their common difference.

Watch Video Solution

**161.** Which term of the sequence $20, 19\frac{1}{4}, 18\frac{1}{2}, 17\frac{3}{4},.$ is the first negative term?

Watch Video Solution

**162.** If $S_n = nP + \frac{n(n-1)}{2}Q, where S_n$ denotes the sum of the first $n$ terms of an A.P., then find the common difference.

Watch Video Solution

**163.** Find the sum $\sum_{r=1}^{n} r(r+1)(r+2)(r+3)$

Watch Video Solution

**164.** Find the sum $\sum_{r=1}^{n} \frac{r}{(r+1)!}$ where n!=$1 \times 2 \times 3 \ldots. n.$

Watch Video Solution

**165.** Find the sum $\sum_{r=1}^{n} r(r+1)(r+2)(r+3)$

Watch Video Solution

**166.** Find the sum $1+\frac{1}{1+2}+\frac{1}{1+2+3}+\ldots\ldots\ldots+\frac{1}{1+2+3+\ldots\ldots\ldots+n}.$

Watch Video Solution

**167.** Find the sum to n terms of the series

$$\frac{1}{1+1^2+1^4}+\frac{2}{1+2^2+2^4}+\frac{3}{1+3^2+3^4}+\ldots$$

Watch Video Solution

**168.** Find the sum to $n$ terms of the series $3/\left(1^2\times 2^2\right)+5/\left(2^2\times 3^2\right)+7/\left(3^2\times 4^2\right)+\cdot$

Watch Video Solution

**169.** Find the sum $\sum_{r=1}^{n} \frac{1}{(ar+b)(ar+a+b)}$.

Watch Video Solution

**170.** If $x = \sum_{n=0}^{\infty} a^n, y = \sum_{n=0}^{\infty} b^n, z = \sum_{n=0}^{\infty} c^n, wherera, b, andc$ are in A.P. and $|a| <$ , $|b| < 1, and|c| < 1,$ then prove that $x, yandz$ are in H.P.

Watch Video Solution

**171.** If the sum of the series $\sum_{n=0}^{\infty} r^n, |r| < 1$ is $s,$ then find the sum of the series $\sum_{n=0}^{\infty} r^{2n}$.

Watch Video Solution

**172.** Find the sum of the series $\sum_{k=1}^{360} \left( \frac{1}{k\sqrt{k+1} + (k+1)\sqrt{k}} \right)$

Watch Video Solution

**173.** Find the sum $\frac{1^4}{1\times 3}+\frac{2^4}{3\times 5}+\frac{3^4}{5\times 7}+\ldots\ldots+\frac{n^4}{(2n-1)(2n+1)}$

Watch Video Solution

**174.** Find the value of $11^2+12^2+13^2+\ +20^2$.

Watch Video Solution

**175.** Find the sum $2+5+10+17+26+\ldots.$

Watch Video Solution

**176.** Find the sum up to 20 terms. $1+\frac{1}{2}(1+2)+\frac{1}{3}(1+2+3)+\frac{1}{4}(1+2+3+4)+\ldots.$

Watch Video Solution

**177.** If a, b and c are in G.P. then prove that $\frac{1}{a^2-b^2}+\frac{1}{b^2}=\frac{1}{b^2-c^2}$.

Watch Video Solution

**178.** Find the value of $(32).(32)^{1/6}.(32)^{1/36}$ ..... $\infty$.

Watch Video Solution

**179.** Find the sum of the series $1^2+3^2+5^2+\ \rightarrow n$ terms.

Watch Video Solution

**180.** If $S=\frac{1}{1\times3\times5}+\frac{1}{3\times5\times7}+\frac{1}{5\times7\times9}+\cdot\cdot$ to infinity, then find the value of $[36S]$ , where [.] represents the greatest integer function.

Watch Video Solution

**181.** If the sum of the roots of the quadratic equation $ax^2 + bx + c = 0$ is equal to the sum of the squares of their reciprocals, then prove that $\frac{a}{c}, \frac{b}{a} and \frac{c}{b}$ are in H.P.

Watch Video Solution

**182.** Let $T_r$ denote the rth term of a G.P. for $r = 1, 2, 3,$ If for some positive integers $mandn,$ we have $T_m = 1/n^2$ and $T_n = 1/m^2$ , then find the value of $T_{m+n/2}.$

Watch Video Solution

**183.** Prove that $\frac{b^2 + c^2}{b + c} + \frac{c^2 + a^2}{c + a} + \frac{a^2 + b^2}{a + b} > a + b + c$

Watch Video Solution

**184.** If $yz + zx + xy = 12,$ and $x, y, z$ are positive values, find the greatest value of $xyz$.

Watch Video Solution

**185.** If $S = a_1 + a_2 + \ldots\ldots + a_n, a_i \in R^+$ for i=1 to n, then prove that

$$\frac{S}{S - a_1} + \frac{S}{S - a_2} + \ldots\ldots + \frac{S}{S - a_n} \geq \frac{n^2}{n - 1}, \forall n \geq 2$$

Watch Video Solution

**186.** If $m > 1, n \in N$ show that $1^m + 2^m + 2^{2m} + 2^{3m} + \ldots + 2^{nm-m} > n^{1-m}(2^n - 1)^m$

Watch Video Solution

**187.** If $a, b > 0$ such that $a^3 + b^3 = 2,$ then show that $a + b \leq 2.$

Watch Video Solution

**188.** Prove that $2^n > 1 + n\sqrt{2^{n-1}}$, $\forall n > 2$ where $n$ is a positive integer.

Watch Video Solution

**189.** In a triangle $ABC$ prove that $\frac{a}{a+c} + \frac{b}{c+a} + \frac{c}{a+b} < 2$

Watch Video Solution

**190.** Find the least value of $\sec A + \sec B + \sec C$ in an acute angled triangle.

Watch Video Solution

**191.** Prove that $[(n+1)/2]^n > (n!)$.

Watch Video Solution

**192.** If $a_1 + a_2 + a_3 + \ldots\ldots + a_n = 1 \forall a_i > 0, i = 1, 2, 3, \ldots\ldots, n,$ then find the maximum value of $a_1 a_2 a_3 a_4 a_5 \ldots\ldots a_n$.

Watch Video Solution

**193.** If $a, b, c$ are positive, then prove that $a/(b+c) + b/(c+a) + c/(a+b) \geq 3/2$.

Watch Video Solution

**194.** If $(\log)_{10}(x^3 + y^3) - (\log)_{10}(x^2 + y^2 - xy) \leq 2,$ and $x, y$ are positive real number, then find the maximum value of $xy$.

Watch Video Solution

**195.** If $\log_2(a+b) + \log_2(c+d) \geq 4$ . Then the minimum value of the expression a+b+c+d is

Watch Video Solution

Watch Video Solution

**196.** If $a+b+c=1,$ then prove that $\frac{8}{27abc} > \left\{\frac{1}{a}-1\right\}\left\{\frac{1}{b}-1\right\}\left\{\frac{1}{c}-1\right\} > 8.$

Watch Video Solution

**197.** If $a, b, andc$ are distinct positive real numbers such that $a+b+c=1,$ then prove that (1-a)(1-b)(1-c)> 8.`

Watch Video Solution

**198.** If $a^2+b^2+c^2-ab-bc-ca=0$ then, prove that a=b=c

Watch Video Solution

**199.** Find the minimum value of $4\sin^2 x+4\cos^2 x$ .

Watch Video Solution

Watch Video Solution

**200.** Prove that $(ab+xy)(ax+by) > 4abxy(a, b, x, y > 0)$.

Watch Video Solution

**201.** The minimum value of the sum of real number $a^{-5}, a^{-4}, 3a^{-3}, 1, a^{8}$ and $a^{10}$ with $a > 0$ is

Watch Video Solution

**202.** If $a_1, a_2, \ldots . a_n$ are positive real number whose product is a fixed number c, then the minimum value of $a_1 + a_2 + \ldots\ldots + a_{n-1} + a_n$ is

Watch Video Solution

**203.** If a,b,c,d are positive real number such that a+b+c+d=2 , then M= (a+b)(c+d) satisfies the relation:

Watch Video Solution

**204.** A straight line through the vertex $P$ of a triangle $PQR$ intersects the side $PQ$ at the point $S$ and the circumcircle of the triangle $PQR$ at the point $T$. If $S$ is not the center of the circumcircle, then $\frac{1}{PS}+\frac{1}{ST}<\frac{2}{\sqrt{QSxSR}}$ $\frac{1}{PS}+\frac{1}{ST}>\frac{2}{\sqrt{QSxSR}}$ $\frac{1}{PS}+\frac{1}{ST}<\frac{4}{QR}$ (d) $\frac{1}{ps}+\frac{1}{ST}>\frac{4}{QR}$

Watch Video Solution

**205.** If $\alpha \in \left(0, \frac{\pi}{2}\right)$, then $\sqrt{x^2+x}+\frac{\tan^2\alpha}{\sqrt{x^2+x}}$ is always greater than or equal to (a) $2\tan\alpha$ (b)1 (c) 2 (d) $\sec 2\alpha$

Watch Video Solution

**206.** In triangle $ABC$, prove that $\cos ec\frac{A}{2}+\cos ec\frac{B}{2}+\cos ec\frac{C}{2}\geq 6.$

Watch Video Solution

**207.** Prove that in $ABC, \tan A + \tan C \geq 3\sqrt{3,}$ where $A, B, C$ are circle angles.

Watch Video Solution

**208.** If $a, b, andc$ are distinct positive real numbers such that $a + b + c = 1,$ then prove that (1-a)(1-b)(1-c)> 8.`

Watch Video Solution

**209.** If $a^2 + b^2 + c^2 = x^2 + y^2 + z^2 = 1,$ then show that $ax + by + cz \leq 1.$

Watch Video Solution

**210.** Prove that $a^4 + b^4 + c^4 > abc(a + b + c)$. [a,b,c are distinct positive real number]..

Watch Video Solution

**211.** Prove that the greatest value of $xy$ is $\frac{c^3}{\sqrt{2ab}}$, if $a^2x^4 + b^2y^4 = c^6$.

Watch Video Solution

**212.** If $y = \sin^{-1}(10x) + \frac{\pi}{2}$ then find the value of $\frac{dy}{dx}$ .

Watch Video Solution

**213.** If $a + b = 1, a > 0,$ prove that $\left(a + \frac{1}{a}\right)^2 + \left(b + \frac{1}{b}\right)^2 \geq \frac{25}{2}$.

Watch Video Solution

**214.** If $x$ and $y$ are positive real numbers and $m, n$ are any positive integers, then prove that $\frac{x^n y^m}{(1+x^{2n})(1+y^{2m})} < \frac{1}{4}$

Watch Video Solution

**215.** The least value of the expression $2(\log)_{10}x - (\log)_x(0.01), f \text{ or } x > 1,$ is a. 10 b. 2 c. -0.01 d. none of these

Watch Video Solution

**216.** If a,b,c are positive real no., then prove that $[(1+a)(1+b)(1+c)]^7 > 7^7 a^4 b^4 c^4.$

Watch Video Solution

**217.** True / False For every intger $n > 1$ , the inequality $(n!)^{1/n} < \frac{n+1}{2}$ holds

Watch Video Solution

**218.** If $x, y \in R^+$ satisfying $x + y = 3,$ then the maximum value of $x^2y$ is.

Watch Video Solution

**219.** For any$x, y, \in R^+, xy > 0$ . Then the minimum value of $\frac{2x}{y^3} + \frac{x^3y}{3} + \frac{4y^2}{9x^4}$ is.

Watch Video Solution

**220.** If $a, b, andc$ are positive and $9a + 3b + c = 90,$ then the maximum value of $(\log a + \log b + \log c)$ is (base of the logarithm is 10).

Watch Video Solution

**221.** Given that $x, y, z$ are positive real such that $xyz = 32$. If the minimum value of $x^2 + 4xy + 4y^2 + 2z^2$ is equal $m$, then the value of $m/16$ is.

Watch Video Solution

**222.** If the product of $n$ positive numbers is $n^n$ , then their sum is (a)$a$ positive integer (b). divisible by $n$ (c)equal to $n + 1/n$ (d)never less than $n^2$

Watch Video Solution

**223.** If a,b,c are different positive real numbers such that $b + c - a, c + a - b$ and $a + b - c$ are positive, then $(b + c - a)(c + a - b)(a + b - c) - abc$ is a. positive b. negative c. non-positive d. non-negative

Watch Video Solution

**224.** Find the greatest value of $x^2y^3$, where $x$ and$y$ lie in the first quadrant on the line $3x + 4y = 5$.

Watch Video Solution

**225.** Find the maximum value of $(7 - x)^4(2 + x)^5$ when $x$ lies between $-2$ and $7$.

Watch Video Solution

**226.** If $a_1, a_2, \ldots\ldots, a_n > 0$, then prove that $\frac{a_1}{a_2} + \frac{a_2}{a_3} + \frac{a_3}{a_4} + \ldots\ldots + \frac{a_{n-1}}{a_n} + \frac{a_n}{a_1} > n$

Watch Video Solution

**227.** If $a > b$ and $n$ is a positive integer, then prove that $a^n - b^n > n(ab)^{(n-1)/2}(a - b)$.

Watch Video Solution

**228.** If $a, b, andc$ are positive and $a+b+c=6,$ show that $(a+1/b)^2+(b+1/c)^2+(c+1/a)^2 \geq 75/4.$

Watch Video Solution

**229.** Prove that $\left[\frac{x^2+y^2+z^2}{x+y+z}\right]^{x+y+z} > x^x y^y z^z > \left[\frac{x+y+z}{3}\right]^{x+y+z} (x, y, z > 0)$

Watch Video Solution

**230.** Prove that $1^1 \times 2^2 \times 3^3 \times \ \times n^n \leq \left[\frac{2n+1}{3}\right]^{n\frac{n+1}{2}}, n \in N.$

Watch Video Solution

**231.** Prove that $\frac{2}{b+c}+\frac{2}{c+a}+\frac{2}{a+b}<\frac{1}{a}+\frac{1}{b}+\frac{1}{c}$,where $a, b, c>0$.

Watch Video Solution

**232.** The minimum value of $2^{\sin x}+2^{\cos x}$ is

Watch Video Solution

**233.** In how many parts an integer $N \geq 5$ should be divide so that the product of the parts is maximized.

Watch Video Solution

**234.** In $\triangle ABC$ internal angle bisector AI,BI and CI are produced to meet opposite sides in $A', B', C'$ respectively. Prove that the maximum value of $\frac{AI \times BI \times CI}{AA' \times BB' \times CC'}$ is $\frac{8}{27}$

Watch Video Solution

**235.** The minimum value of $\frac{x^4+y^4+z^2}{xyz}$ for positive real numbers $x, y, z$ is (a) $\sqrt{2}$ (b) $2\sqrt{2}$ (c) $4\sqrt{2}$ (d) $8\sqrt{2}$

Watch Video Solution

**236.** If $x, y, z$ are positive real number, then show that $\sqrt{(x^{-1}y)}$x $\sqrt{(y^{-1}z)}$x$\sqrt{(z^{-1}x)}$=1`

Watch Video Solution

**237.** The least value of $6\tan^2\varphi+54\cot^2\varphi+18$ is $(I)$54 when $A.M. \geq GM.$ Is applicable for $6\tan^2\varphi, 54\cot^2\varphi, 18$ $(II)$54 when $A.M. \geq GM.$ Is applicable for $6\tan^2\varphi, 54\cot^2\varphi$ and18 is added further $(III)$78 when $\tan^2\varphi=\cot^2\varphi$ $(IV)$ none

Watch Video Solution

**238.** A rod of fixed length $k$ slides along the coordinates axes, If it meets the axes at $A(a, 0) and B(0, b)$ , then the minimum value of $\left(a+\frac{1}{a}\right)^2+\left(b+\frac{1}{b}\right)^2$ (a)0 (b)8 (c)$k^2+4+\frac{4}{k^2}$ (d)$k^2+4+\frac{4}{k^2}$

Watch Video Solution

**239.** If $y=3^{x-1}+3^{-x-1}$ , then the least value of $y$ is (a)2 (b)6 (c)$2/3$ (d) $3/2$

Watch Video Solution

**240.** If $ab^2c^3, a^2b^3c^4, a^3b^4c^5$ are in A.P. $(a, b, c>0)$, then the minimum value of $a+b+c$ is (a) $1$ (b) $3$ (c) $5$ (d) $9$

Watch Video Solution

**241.** If the product of $n$ positive numbers is $n^n$ , then their sum is $a$ positive integer b. divisible by $n$ equal to $n+1/n$ never less than $n^2$

Watch Video Solution

**242.** Minimum value of $(b+c)/a+(c+a)/b+(a+b)/c$ (for real positive numbers $a$, $b$, $c$) is (a)1 (b)2 (c)4 (d)6

Watch Video Solution

**243.** Prove that $px^{q-r}+qx^{r-p}+rx^{p-q}>p+q+r$ where p,q,r are distinct number and $x>$ 0, $x=$ !1.

Watch Video Solution

**244.** Given are positive rational numbers $a$, $b$, $c$ such that $a+b+c=1$, then prove that $a^ab^bc^c+a^bb^cc^a+a^cb^ac^b<1$.

Watch Video Solution

**245.** Prove that $\left[\frac{a^2+b^2}{a+b}\right]^{a+b} > a^a b^b > \left\{\frac{a+b}{2}\right\}^{a+b}$.

Watch Video Solution

**246.** Prove that $a^p b^q < \left(\frac{ap+bq}{p+q}\right)^{p+q}$.

Watch Video Solution

**247.** Let $x_1, x_2, , x_n$ be positive real numbers and we define $S = x_1 + x_2 + \ + x_n$. Prove that $(1+x_1)(1+x_2)(1+x_n) \leq 1 + S + \frac{S^2}{2!} + \frac{S^3}{3!} + \ + \frac{S^n}{n!}$

Watch Video Solution

**248.** If $2x^3 + ax^2 + bx + 4 = 0$ (a and b are positive real numbers) has 3 real roots, then prove that $a + b \geq 6\left(2^{\frac{1}{3}} + 4^{\frac{1}{3}}\right)$.

Watch Video Solution

**249.** Find the greatest value of $x^2y^3z^4$ if $x + y + z = 1, where x, y, z$ are positive.

Watch Video Solution

**250.** Prove that $.^n C_1 + 2 \times .^n C_2 + 3 \times .^n C_3 + \ldots. + n \times .^n C_n = n2^{n-1}$.

Hence, prove that

$$.^n C_1 . \left(.^n C_2\right)^2 . \left(.^n C_3\right)^3 \ldots\ldots. \left(.^n C_n\right)^n \leq \left(\frac{2^n}{n+1}\right)^{.^{n+1}C_2} \forall n \in N.$$

Watch Video Solution

**251.** If $y = \frac{x^4}{x^8 + 8x^2}$ , then find the value of $\frac{dy}{dx}$

Watch Video Solution

**252.** If $a, b, c$ are three distinct positive real numbers in G.P., then prove that $c^2 + 2ab > 3ac$

Watch Video Solution

**253.** For $x \geq 0$ , the smallest value of the function $f(x) = \frac{4x^2 + 8x + 13}{6(1 + x)}$, is

Watch Video Solution

**254.** If the first and the $(2n - 1)^t h$ term of an A.P,G.P anf H.P are equal and their nth term are a,b,c respectively,then

Watch Video Solution

**255.** For positive real numbers $a, bc$ such that $a+b+c=p,$ which one holds? (a) $(p-a)(p-b)(p-c) \leq \frac{8}{27}p^3$ (b) $(p-a)(p-b)(p-c) \geq 8abc$ (c) $\frac{bc}{a}+\frac{ca}{b}+\frac{ab}{c} \leq p$ (d) none of these

Watch Video Solution

**256.** If $x, y, z$ are positive numbers is $A\dot{P}; then$ (a) $y^2 \geq xz$ (b) $xy+yz \geq 2xz$ (c) $\frac{x+y}{2y-x}+\frac{y+z}{2y-z} \geq 4$ (d) none of these

Watch Video Solution

**257.** Find $\int \frac{1}{(1-x^2)\sqrt{1+x^2}}dx$

Watch Video Solution

**258.** If $a > 0$, then least value of $\left(a^3 + a^2 + a + 1\right)^2$ is (a)$64a^2$ (b)$16a^4$ (c)$16a^3$ (d)d. none of these

Watch Video Solution

**259.** The minimum value of $|z - 1| + |z - 3|$ is

Watch Video Solution

**260.** If $a, b, c, d \in R^+$ such that $a + b + c = 18$ , then the maximum value of $a^2b^3c^4$ is equal to a. $2^{18} \times 3^2$ b. $2^{18} \times 3^3$ c. $2^{19} \times 3^2$ d. $2^{19} \times 3^3$

Watch Video Solution

**261.** If $x, y$ and $z$ are positive real umbers and $x = \dfrac{12 - yz}{y + z}$ . The maximum value of $xyz$ equals.

Watch Video Solution

**262.** Let $x^2 - 3x + p = 0$ has two positive roots $aandb$ , then minimum value if $\left(\frac{4}{a} + \frac{1}{b}\right)$ is,

Watch Video Solution

**263.** If $a, b, c \in R^+$ , then the minimum value of $a\left(b^2 + c^2\right) + b\left(c^2 + a^2\right) + c\left(a^2 + b^2\right)$ is equal to (a)$abc$ (b)$2abc$ (c)$3abc$ (d)$6abc$

Watch Video Solution

**264.** If $a, b, c, d \in R^+$ and $a, b, c, d$ are in H.P., then (a)$a + d > b + c$ (b) $a + b > c + d$ (c)$a + c > b + d$ (d)none of these

Watch Video Solution

**265.** The minimum value of $P = bcx + cay + abz,$ when $xyz = abc$ , is

$a.\ 3abc\ b.\ 6abc\ c.\ abc\ d.\ 4abc$

Watch Video Solution

**266.** If $l, m, n$ are the three positive roots of the equation $x^3 - ax^2 + bx - 48 = 0,$ then the minimum value of $(1/l) + (2/m) + (3/n)$ equals a1 b2 c$\frac{3}{2}$ d$\frac{5}{2}$

Watch Video Solution

**267.** If positive numbers $a, b, c$ are in H.P., then equation $x^2 - kx + 2b^{101} - a^{101} - c^{101} = 0 (k \in R)$ has (a)both roots positive (b)both roots negative (c)one positive and one negative root (d)both roots imaginary

Watch Video Solution

**268.** For $x^2 - (a+3)|x| + 4 = 0$ to have real solutions, the range of $a$ is

a. $(-\infty, -7] \cup [1, \infty)$ b. $(-3, \infty)$ c. $(-\infty, -7)$ d. $[1, \infty)$

Watch Video Solution

**269.** If $a, b, c$ are the sides of a triangle, then the minimum value of $\frac{a}{b+c-a} + \frac{b}{c+a-b} + \frac{c}{a+b-c}$ is equal to (a)3 (b)6 (c)9 (d)12

Watch Video Solution

**270.** If $a, b, c, d \in R^{\pm}\{1\}$, then the minimum value of $(\log)_d a + (\log)_b d + (\log)_a c + (\log)_c b$ is (a)4 (b)2 (c)1 (d)none of these

Watch Video Solution

**271.** If $a, b, c \in R^+, then \frac{bc}{b+c} + \frac{ac}{a+c} + \frac{ab}{a+b}$ is always (a) $\leq \frac{1}{2}(a+b+c)$ (b) $\geq \frac{1}{3}\sqrt{abc}$ (c) $\leq \frac{1}{3}(a+b+c)$ (d) $\geq \frac{1}{2}\sqrt{abc}$

Watch Video Solution

**272.** If $a, b, c \in R^{+} then (a+b+c)\left(\frac{1}{a}+\frac{1}{b}+\frac{1}{c}\right)$ is always (a) $\geq 12$ (b) $\geq 9$ (c) $\leq 12$ (d)none of these

Watch Video Solution

**273.** The first term of an arithmetic progression is $1$ and the sum of the first nine terms equal to $369$. The first and the ninth term of a geometric progression coincide with the first and the ninth term of the arithmetic progression. Find the seventh term of the geometric progression.

Watch Video Solution

**274.** Let a, b , c be positive integers such that b/a is an integer. if a, b , c are in geometric progression and the arithmetic mean of a , b , c is b + 2, then the value of $\frac{a^2+a-14}{a+1}$ is

Watch Video Solution

**275.** Suppose that all the terms of an arithmetic progression (A.P.) are natural numbers. If the ratio of the sum of the first seven terms to the sum of the first eleven terms is 6: 11 and the seventh term lies in between 130 and 140, then the common difference of this A.P. is

Watch Video Solution

**276.** If the sides of a right-angled triangle are in A.P., then the sines of the acute angles are $\frac{3}{5}, \frac{4}{5}$ b. $\frac{1}{\sqrt{3}}, \sqrt{\frac{2}{3}}$ c. $\frac{1}{2}, \frac{\sqrt{3}}{2}$ d. none of these

Watch Video Solution

**277.** The sum of an infinite geometric series is 162 and the sum of its first $n$ terms is 160. If the inverse of its common ratio is an integer, then which of the following is not a possible first term? $108$ b. $144$ c. $160$ d. none of these

Watch Video Solution

Watch Video Solution

**278.** If $a, b, c$ are digits, then the rational number represented by $0.cababab$ ..... is a. $\frac{cab}{990}$ b. $\frac{99c+ba}{990}$ c. $\frac{99c+10a+b}{99}$ d. $\frac{99c+10a+b}{990}$

Watch Video Solution

**279.** If $a = \underbrace{111....1}_{55\text{times}}, b = 1 + 10 + 10^2 + 10^3 + 10^4$ and $c = 1 + 10^5 + 10^{10} + .... + 10^{50}$ then prove that a=bc

Watch Video Solution

**280.** Consider the ten numbers $ar, ar^2, ar^3, ....., ar^{10}$. If their sum is 18 and the sum of their reciprocals is 6, then the product of these ten numbers is a.81 b. 243 c. 343 d.324

Watch Video Solution

**281.** The sum of 20 terms of a series of which every even term is 2 times the term before it, every odd term is 3 times the term before it, the first term being unity is a. $\left(\frac{2}{7}\right)(6^{10}-1)$ b. $\left(\frac{3}{7}\right)(6^{10}-1)$ c. $\left(\frac{3}{5}\right)(6^{10}-1)$ d. none of these

Watch Video Solution

**282.** Let $a_n$ be the nth term of a G.P. of positive numbers. Let $\sum_{n=1}^{100} a_{2n} = \alpha$ and $\sum_{n=1}^{100} a_{2n-1} = \beta$, such that $\alpha \neq \beta$, then the common ratio is

(a) $\alpha/\beta$ b. $\beta/\alpha$ c. $\sqrt{\alpha/\beta}$ d. $\sqrt{\beta/\alpha}$

Watch Video Solution

**283.** If the pth, qth, and rth terms of an A.P. are in G.P., then the common ratio of the G.P. is a. $\frac{pr}{q^2}$ b. $\frac{r}{p}$ c. $\frac{q+r}{p+q}$ d. $\frac{q-r}{p-q}$

Watch Video Solution

**284.** In a G.P. the first, third, and fifth terms may be considered as the first, fourth, and sixteenth terms of an A.P. Then the fourth term of the A.P., knowing that its first term is 5, is $10$ b. $12$ c. $16$ d. 20

Watch Video Solution

**285.** If a,b,c,d be in G.P. show that $(b-c)^2$+$(c-a)^2$+$(d-b)^2$=$(a-d)^2$.

Watch Video Solution

**286.** If the pth, qth, rth, and sth terms of an A.P. are in G.P., then $p-q, q-r, r-s$ are in a. A.P. b. G.P. c. H.P. d. none of these

Watch Video Solution

**287.** $ABC$ is a right-angled triangle in which $\angle B = 90^0$ and $BC = a$. If $n$ points $L_1, L_2, , L_n on AB$ is divided in $n+1$ equal parts and

$L_1M_1, L_2M_2, , L_nM_n$ are line segments parallel to $BCandM_1, M_2, , M_n$ are on $AC$, then the sum of the lengths of $L_1M_1, L_2M_2, , L_nM_n$ is

$\frac{a(n+1)}{2}$ b. $\frac{a(n-1)}{2}$ c. $\frac{an}{2}$ d. none of these

Watch Video Solution

**288.** If $(1-p)\left(1+3x+9x^2+27x^3+81x^4+243x^5\right)=1-p^6, p \neq 1$, then the value of $\frac{p}{x}$ is

a. $\frac{1}{3}$ b. 3 c. $\frac{1}{2}$ d. 2

Watch Video Solution

**289.** ABCD is a square of length a, $a \in N$, a > 1. Let $L_1, L_2, L_3 \ldots$ be points on BC such that $BL_1 = L_1L_2 = L_2L_3 = \ldots. 1$ and $M_1, M_2, M_3, \ldots.$ be points on CD such that $CM_1 = M_1M_2 = M_2M_3 = \ldots = 1$. Then $\sum_{n=1}^{a-1}\left((AL_n)^2+(L_nM_n)^2\right)$ is equal to :

Watch Video Solution

**290.** Let $T_r and S_r$ be the rth term and sum up to rth term of a series, respectively. If for an odd number $n$, $S_n = n and T_n = \frac{T_n - 1}{n^2}, then T_m$ ( $m$ being even)is $\frac{2}{1+m^2}$ b. $\frac{2m^2}{1+m^2}$ c. $\frac{(m+1)^2}{2+(m+1)^2}$ d. $\frac{2(m+1)^2}{1+(m+1)^2}$

Watch Video Solution

**291.** If $(1+3+5+\ +p)+(1+3+5+\ +q)=(1+3+5+\ +r)$ where each set of parentheses contains the sum of consecutive odd integers as shown, the smallest possible value of $p+q+r(where p>6)$ is $12$ b. $21$ c. $45$ d. $54$

Watch Video Solution

**292.** If $ax^3+bx^2+cx+d$ is divisible by $ax^2+c, then a, b, c, d$ are in a. A.P. b. G.P. c. H.P. d. none of these

Watch Video Solution

**293.** If the lines 3x + by + 5 = 0 and ax – 5y + 7 = 0 are perpendicular to each other, find the relation connecting a and b.

Watch Video Solution

**294.** In a geometric series, the first term is $a$ and common ratio is $r$. If $S_n$ denotes the sum of the terms and $U_n = \sum_{n=1}^{n} S_n$ ,then $rS_n + (1-r)U_n$ equals a.0 b. $n$ c. $na$ d. $nar$

Watch Video Solution

**295.** If $x, y, andz$ are distinct prime numbers, then (a).$x, y, andz$ may be in A.P. but not in G.P. (b)$x, y, andz$ may be in G.P. but not in A.P. (c). $x, y, andz$ can neither be in A.P. nor in G.P. (d).none of these

Watch Video Solution

**296.** If $x, y,$ and $z$ are in G.P. and $x+3, y+3$, and $z+3$ are in H.P., then

a.$y=2$ b. $y=3$ c. $y=1$ d. $y=0$

Watch Video Solution

**297.** If A.M., G.M., and H.M. of the first and last terms of the series of $100, 101, 102, \ldots(n-1), n$ are the terms of the series itself, then the value of $n$ is $(100<n<500)$

Watch Video Solution

**298.** The sum $1+3+7+15+31+\ldots \rightarrow 100$ terms is a. $2^{100}-102$ b. $2^{99}-101$ c. $2^{101}-102$ d. none of these

Watch Video Solution

**299.** The sum of first 15 terms of an A.P. is 750 and its first term is 15. Find its 20th term.

Watch Video Solution

**300.** The coefficient of $x^{49}$ in the product $(x-1)(x-3)(x-99) is$ a. $-99^2$ b. $1$ c. $-2500$ d. none of these

Watch Video Solution

**301.** Let $S = \frac{4}{19} + \frac{44}{19^2} + \frac{444}{19^3} + up \to \infty$ . Then $s$ is equal to a. $40/9$ b. $38/81$ c. $36/171$ d. none of these

Watch Video Solution

**302.** If $H_n = 1 + \frac{1}{2} + \ldots + \frac{1}{n}$. , then the value of $S_n = 1 + \frac{3}{2} + \frac{5}{3} + \ldots + \frac{99}{50}$ is a. $H_{50} + 50$ b. $100 - H_{50}$ c. $49 + H_{50}$ d.

$H_{50} + 100$

Watch Video Solution

**303.** If the sum to infinity of the series $1 + 2r + 3r^2 + 4r^3 +$ is 9/4, then value of $r$ is (a)$1/2$ b. $1/3$ c. $1/4$ d. none of these

Watch Video Solution

**304.** The sum o f series $1 + \frac{4}{5} + \frac{7}{5^2} + \frac{10}{5^3} + \infty$ is a. $7/16$ b. $5/16$ c. $104/64$ d. $35/16$

Watch Video Solution

**305.** The sum 20 terms of a series whose rth term is given by $T_r = (-1)^r \left( \frac{r^2 + r + 1}{r!} \right)$ is

Watch Video Solution

**306.** Consider the sequence 1,2,2,4,4,4,4,8,8,8,8,8,8,8,8,... Then 1025th terms will be (a)$2^9$ b. $2^{11}$ c. $2^{10}$ d. $2^{12}$

Watch Video Solution

**307.** If the first term of an A.P. is – 18 and its 10th term is zero, then find its common difference.

Watch Video Solution

**308.** Suppose that F(n + 1) =$\frac{2F(n)+1}{2}$ for n = 1,2,3,,,, and F(1) = 2. Then F(101) is

Watch Video Solution

**309.** If the numbers n – 2, 4n – 1 and 5n + 2 are in A.P., find the value of n.

Watch Video Solution

**310.** The first and the last terms of an A.P. are 17 and 350 respectively. If the common difference is 9, how many terms are there and what is their sum?

Watch Video Solution

**311.** If $a, b, \text{ and } c$ are in A.P., then $a^3 + c^3 - 8b^3$ is equal to (a).$2abc$ (b). $6abc$ (c). $4abc$ (d). none of these

Watch Video Solution

**312.** The number of terms of an A.P. is even. The sum of the odd terms is 24, and of the even terms is 30, and the last term exceeds the first by $10\frac{1}{2}$ then the number of terms in the series is a. 8 b. 4 c. 6 d. 10

Watch Video Solution

**313.** The first term of an A.P. is 5, the last term is 45 and the sum is 400. Find the number of terms and the common difference.

Watch Video Solution

**314.** If the sum of $m$ terms of an A.P. is the same as the sum of its $n$ terms, then the sum of its $(m+n)$ terms is (a).$mn$ (b). $-mn$ (c). $1/mn$ (d). $0$

Watch Video Solution

**315.** Find the 20th term of the A.P. whose 7th term is 24 less than the 11th term, first term being 12.

Watch Video Solution

**316.** About 150 workers were engaged to finish a piece of work in a certain number of days. Four workers stopped working on the second day, four more workers stopped their work on the third day and so on. It took 8

more days to finish the work. Then the number of days in which the work was completed is 29 days b. 24 days c. 25 days d. none of these

Watch Video Solution

**317.** in a G.P (p+q)th term = m and (p-q) th term = n , then find its p th term

Watch Video Solution

**318.** The sum of three numbers in A.P. is 3 and their product is – 35. Find the numbers.

Watch Video Solution

**319.** Find the sum of first 51 terms of the A.P. whose second and third terms are 14 and 18 respectively.

Watch Video Solution

**320.** Let $S_1, S_2, ,,,,$ be squares such that for each $n \geq 1$ the length of a side of $S_n$ equals the length of a diagonal of $S_{n+1}$. If the length of a sides of $S_1$ is 10 cm, then for which of the following values of n in the ares of $S_n$ less than 1 sq. cm ?

Watch Video Solution

**321.** Find the 6th term from the end of the list of numbers 3, – 6, 12, – 24, ..., 12288.

Watch Video Solution

**322.** Determine the 12th term of a G.P. whose 8th term is 192 and common ratio is 2.

Watch Video Solution

**323.** Consider a sequence $\{a_n\} with a_1 = 2$ and $a_n = \frac{a_{n-1}^2}{a_{n-2}}$ for all $n \geq 3$, terms of the sequence being distinct. Given that $a_1$ and $a_5$ are positive integers and $a_5 \leq 162$ then the possible value(s) of $a_5$ can be (a) 162 (b) 64 (c) 32 (d) 2

Watch Video Solution

**324.** Which of the following can be terms of any A.P.? a. 1,6,19 b. $\sqrt{2}, \sqrt{50}, \sqrt{98}$ c. $\log 2, \log 16, \log 128$ d. $\sqrt{2}, \sqrt{3}, \sqrt{7}$

Watch Video Solution

**325.** x, x + 3, x + 9 are first three terms of a G.P. Find the value of x.

Watch Video Solution

**326.** Each question has four choices a,b,c and d out of which only one is correct. Each question contains Statement 1 and Statement 2. Make your answer as: If both the statements are true and Statement 2 is the correct explanation of statement 1. If both the statements are True but Statement 2 is not the correct explanation of Statement 1. If Statement 1 is True and Statement 2 is False. If Statement 1 is False and Statement 2 is True. Statement 1: $\frac{\sin \pi}{18}$ is a root of $8x^3 - 6x + 1 = 0$ Statement 2: For any $\theta \in R$, $\sin 3\theta = 3\sin\theta - 4\sin^3\theta$

Watch Video Solution

**327.** Find the sum of the following A.P.s : (i)1/15, 1/12, 1/10, ... to 11 terms

Watch Video Solution

**328.** Find the value of x such that, (i) -2/7, x, -7/2 are three consecutive terms of a G.P.

Watch Video Solution

Watch Video Solution

**329.** Let $a_1, a_2, \ldots, a_{100}$ be an arithmetic progression with $a_1 = 3$ and $S_p = \sum_{j=1}^{p} a_j, 1 \leq p \leq 100. F$ or $any \int e \geq rnwith1$ le n le 20 , $\leq tm = 5n,$ if S_m / S_n$does \neg n, then$a_2` is

Watch Video Solution

**330.** If $1^2 + 2^2 + 3^2 + + 2003^2 = (2003)(4007)(334)$and $(1)(2003) + (2)(2002) + (3)(2001) + + (2003)(1) = (2003)(334)(x),$ then $x$ is equal to a. $2005$ b. $2004$ c. $2003$ d. $2001$

Watch Video Solution

**331.** The value of $\sum_{i=1}^{n} \sum_{j=1}^{i} \sum_{k=1}^{j} 1 = 220,$ then the value of $n$ equals a.$11$ b. $12$ c.$10$ d. $9$

Watch Video Solution

**332.** The sum of $0.\ 2 + 0.004 + 0.\ 00006 + 0.\ 0000008 + \ldots$ to $\infty$ is a. $\frac{200}{891}$ b. $\frac{2000}{9801}$ c. $\frac{1000}{9801}$ d. none of these

Watch Video Solution

**333.** If $t_n = \frac{1}{4}(n+2)(n+3)$ for $n = 1, 2, 3, \ldots.$ then $\frac{1}{t_1} + \frac{1}{t_2} + \frac{1}{t_3} + \ldots. + \frac{1}{t_{2003}} =$

Watch Video Solution

**334.** The coefficient of $x^{19}$ in the polynomial $(x-1)(x-2)\left(x-2^2\right)\left(x-2^{19}\right)$ is $2^{20} - 2^{19}$ b. $1 - 2^{20}$ c. $2^{20}$ d. none of these

Watch Video Solution

**335.** If $1-\frac{1}{3}+\frac{1}{5}-\frac{1}{7}+\frac{1}{9}-\frac{1}{11}+=\frac{\pi}{4}$ , then value of $\frac{1}{1\times 3}+\frac{1}{5\times 7}+\frac{1}{9\times 11}+$ is $\pi/8$ b. $\pi/6$ c. $\pi/4$ d. $\pi/36$

Watch Video Solution

**336.** Find the value of p, given that the line y/2 = x – p passes through the point (– 4, 4)

Watch Video Solution

**337.** If $t_n$ denotes the nth term of the series $2+3+6+11+18+\ldots$ then $t_{50}$ a.$49^2-1$ b. $49^2$ c. $50^2+1$ d. $49^2+2$

Watch Video Solution

**338.** The number of positive integral ordered pairs of $(a, b)$ such that $6, a, b$ are in harmonic progression is _____.

Watch Video Solution

**339.** Let $a, b > 0$, let $5a - b, 2a + b, a + 2b$ be in A.P. and $(b+1)^2, ab+1, (a-1)^2$ are in G.P., then the value of $\left(a^{-1} + b^{-1}\right)$ is _____.

Watch Video Solution

**340.** The difference between the sum of the first $k$ terms of the series $1^3 + 2^3 + 3^3 + \ldots\ldots + n^3$ and the sum of the first $k$ terms of $1 + 2 + 3 + \ldots\ldots + n$ is 1980. The value of $k$ is _____.

Watch Video Solution

**341.** The value of the $\sum_{n=0}^{\infty} \frac{2n+3}{3^n}$ is equal to_____.

Watch Video Solution

**342.** How many two digit numbers are divisible by 3 ?

Watch Video Solution

**343.** If the roots of $10x^3 - nx^2 - 54x - 27 = 0$ are in harmonic progression, then $n$ eqauls _____.

Watch Video Solution

**344.** The 5th and 8th terms of a geometric sequence of real numbers are 7! And 8! Respectively. If the sum to first $n$ tems of the G.P. is 2205, then $n$ equals_____.

Watch Video Solution

**345.** Find the 31st term of an A.P. whose 11th term is 38 and 6th term is 73.

Watch Video Solution

**346.** Find 23rd term of the AP 7, 3, 1, -1, .... ,-3.

Watch Video Solution

**347.** The 5th and 13th term of an A.P are 5 and -3 respectively. Find the A.P and the 30th term.

Watch Video Solution

**348.** If the sum of the first 14 terms of an AP is 1050 and its first term is 10 , find the 20th term .

Watch Video Solution

**349.** The next term of the G.P. $x, x^2 + 2, and x^3 + 10$ is $\frac{729}{16}$ b. 6 c. 0 d. 54

Watch Video Solution

**350.** If $x^2 + 9y^2 + 25z^2 = xyz\left(\frac{15}{x} + \frac{5}{y} + \frac{3}{z}\right)$, then $x, y, andz$ are in

a. H.P. b. A.P. c. G.P. d. None of These

Watch Video Solution

**351.** If the sum of $n$ terms of an A.P. is given by $S_n = a + bn + cn^2, wherea, b, c$ are independent of $n, then$ (a) $a = 0$ (b) common difference of A.P. must be $2b$ (c) common difference of A.P. must be $2c$ (d) first term of A.P. is $b + c$

Watch Video Solution

**352.** Find the sum of 20th term of the A.P (x+y), (x-y), (x-3y), ....

Watch Video Solution

**353.** Find the sum of the series 2+5+8+11+.....+191

Watch Video Solution

Watch Video Solution

**354.** If $p, q, andr$ are inA.P., show that the pth, qth, and rth terms of any G.P. are in G.P.

Watch Video Solution

**355.** If $n > 1$ , the value of the positive integer $m$ for which $n^m + 1$ divides $a = 1 + n + n^2 + \ddot{+} n^{63}$ is/are a.8 b. 16 c. 32 d. 64

Watch Video Solution

**356.** For an increasing A.P. $a_1, a_2, a_n$ if $a_1 + a_3 + a_5 = -12$ and $a_1 a_3 a_5 = 80,$ then which of the following is/are true? a.$a_1 = -10$ b. $a_2 = -1$ c. $a_3 = -4$ d. $a_5 = +2$

Watch Video Solution

**357.** If $p(x) = \left(1 + x^2 + x^4 + \ + x^{2n-2}\right) / \left(1 + x + x^2 + \ + x^{n-1}\right)$ is a polomial in $x$ , then find possible value of $n$.

Watch Video Solution

**358.** Find the sum of all even integers between 101 and 199.

Watch Video Solution

**359.** Match the statements/expressions given in column I with the values given in Column II. Column I, Column II In $R^2$, if the magnitude of the projection vector of the vector $\alpha\hat{i} + \beta\hat{j}$ on $\sqrt{3}\hat{i} + \hat{j} is \sqrt{3}$ and if $|\alpha|$ is /are, (p) 1 Let $a and b$ be real numbers such that the function $f(x) = \{ - 3ax^2 - 2, x < 1bx + a^2, x \geq 1$ Differentiable for all $x \in R$. Then possible value $(s)$ of a is/are, (q) 2 Let $\omega \neq 1$ be a complex cube root of unity. If $\left(3 - 3\omega + 2\omega^2\right)^{4n+3} + \left(2 + 3\omega - 3\omega^2\right)^{4n+3} + \left( - 3 - 2\omega + 3\omega^2\right)^{4n+3} = 0$ , then possible values (s) of $n$ is /are, (r) 3 Let the harmonic mean of two

positive real numbers $aandb$ be 4. If $q$ is a positive real number such that $a, 5, q, b$ is an arithmetic progressin, then the values $(s)of|q-a|$ is /are,

(s) 4 , (t) 5

Watch Video Solution

**360.** Prove that $1+i^2+i^4+i^6$ =0

Watch Video Solution

**361.** if $a, b, c$ are in G.P.,then $(\log)_a 10, (\log)_b 10, (\log)_c 10$ are in____

Watch Video Solution

**362.** The 15th term of the series $2\frac{1}{2}+1\frac{7}{13}+1\frac{1}{9}+\frac{20}{23}+....is\ \frac{10}{39}$ b. $\frac{10}{21}$ c. $\frac{10}{23}$ d. none of these

Watch Video Solution

**363.** Let $a_1, a_2, a_3, \ldots\ldots. a_{11}$ be real number satisfying $a_1 = 15, 27 - 2a_2 > 0$ and $a_k = 2a_{k-1} - a_{k-2}$ for k=3,4,.....11. If $\frac{a_1^2 + a_2^2 + \ldots\ldots a_{11}^2}{11} = 90,$ then the value of $\frac{a_1 + a_2 + \ldots. . a_{11}}{11}$ is equal to

Watch Video Solution

**364.** The coefficients of $x^n$ in $\left(1 + \frac{x}{1!} + \frac{x^2}{2!} + \ldots\ldots + \frac{x^n}{n!}\right)^2$ is

Watch Video Solution

**365.** If $x^2 + 9y^2 + 25z^2 = xyz\left(\frac{15}{x} + \frac{5}{y} + \frac{3}{z}\right),$ then $x, y, andz$ are in

a. H.P. b. A.P. c. G.P. d. None of These

Watch Video Solution

**366.** Find the conjugate of the following: $\sqrt{-3}$

Watch Video Solution

**367.** The $x = 1111....1$ of $91$ times of is a (a) Even number. (b) Prime number. (c) Not a prime. (d) none of these

Watch Video Solution

**368.** Which term of the AP 64, 60, 56, 52, 48 ,.... is 0 .

Watch Video Solution

**369.** Statement 1: Sum of the series $1^3 - 2^3 + 3^3 - 4^3 + \ + 11^3 = 378.$ - Statement 2: For any odd integer $n \geq 1, n^3 - (n-1)^3 + \ + (-1)^{n-1}1^3 = \frac{1}{4}(2n-1)(n+1)^2.$

Watch Video Solution

**370.** Statement 1: $1^{99}+2^{99}+\ +100^{99}$ is divisible by 10100.

Statement 2: $a^n+b^n$ is divisible by $a+b\quad \text{if}\quad n$ is odd.

Only conclusion I follows Only

conclusion II follows

Either I or II follows

Neither I nor II follows

Watch Video Solution

**371.** Find the nth term of the AP 8, 3, -2, -7, -12,....

Watch Video Solution

**372.** The sum of three consecutiveterms of an AP is 21, and the sum of the squares of thesetrems is 165. Find these terms.

Watch Video Solution

**373.** Let $a_1, a_2, a_3, \ldots.$ be terms of an A.P. if $\frac{a_1 + a_2 + \ldots. + a_p}{a_1 + a_2 + \ldots + a_q} = \frac{p^2}{q^2}. p \neq q$ then $\frac{a_6}{a_{21}}$ equals

Watch Video Solution

**374.** Consider an A.P. $a_1, a_2, a_3, \ldots\ldots\ldots$ such that $a_3 + a_5 + a_8 = 11$ and $a_4 + a_2 = -2,$ then the value of $a_1 + a_6 + a_7$ is (a). -8 (b). 5 (c). 7 (d). 9

Watch Video Solution

**375.** If the sum of n terms of an A.P is $cn(n-1)$ where $c \neq 0$ then find the sum of the squares of these terms.

Watch Video Solution

**376.** If $|a| < 1 and |b| < 1,$ then the sum of the series $1 + (1+a)b + (1+a+a^2)b^2 + (1+a+a^2+a^3)b^3 + \ldots$ is (a)

$\frac{1}{(1-a)(1-b)}$ (b). $\frac{1}{(1-a)(1-ab)}$ (c.) $\frac{1}{(1-b)(1-ab)}$ (d.) $\frac{1}{(1-a)(1-b)(1-ab)}$

Watch Video Solution

**377.** Find the sum of odd intergers from 1 to 201.

Watch Video Solution

**378.** If $a_1, a_2, a_3 (a_1 > 0)$ are three successive terms of a G.P. with common ratio $r$, for which $a_3 > 4a_2 - 3a_1$ holds true is given by a. $1 < r < -3$ b. $-3 < r < -1$ c. $r > 3$ or $r < 1$ d. none of these

Watch Video Solution

**379.** Three numbers form an increasing G.P. If the middle number is doubled, then the new numbers are in A.P. The common ratio of the G.P. is (A) $2 - \sqrt{3}$ (B) $2 + \sqrt{3}$ (C) $\sqrt{3} - 2$ (D) $3 + \sqrt{2}$

Watch Video Solution

**380.** If $S_1, S_2, S_3, S_m$ are the sums of $n$ terms of $m$ A.P. $'s$ whose first terms are $1, 2, 3, , m$ and common differences are $1, 3, 5, , (2m-1)$ respectively. Show that $S_1 + S_2, \ + S_m = \frac{mn}{2}(mn+1)$

Watch Video Solution

**381.** If $S_1, S_2$ and $S_3$ be respectively the sum of n, 2n and 3n terms of a G.P., prove that $S_1(S_3 - S_2) = ((S_2) - (S_1))^2$

Watch Video Solution

**382.** There are $4n+1$ terms in a sequence of which first $2n+1$ are in Arithmetic Progression and last $2n+1$ are in Geometric Progression the common difference of Arithmetic Progression is $2$ and common ratio of Geometric Progression is $\frac{1}{2}$. The middle term of the Arithmetic Progression is equal to middle term of Geometric Progression. Let middle

term of the sequence is $T_m$ and $T_m$ is the sum of infinite Geometric Progression whose sum of first two terms is $\left(\frac{5}{4}\right)^2 n$ and ratio of these terms is $\frac{9}{16}$.

1. Number of terms in the given sequence is equal to -

(a) 9

(b) 17

(c) 13

(d) none

2. Middle term of the given sequence, i.e. $T_m$ is equal to

(a) 16/7

(b) 32/7

(c) 48/7

(d) 16/9

3. First term of given sequence is equal to -

(a) –8/7, –20/7

(b) –36/7

(c) 36/7

(d) 48/7

Watch Video Solution

**383.** If $(p+q)th$ term of a G.P. is $a$ and its $(p-q)th$ term is $b$ where $a, b$ in $R^+$, then its pth term is (a). $\sqrt{\frac{a^3}{b}}$ (b). $\sqrt{\frac{b^3}{a}}$ (c). $\sqrt{ab}$ (d). none of these

Watch Video Solution

**384.** Find the sum of $n$ terms of the series whose nth term is $T(n) = \frac{\tan x}{2^n} \times \frac{\sec x}{2^{n-1}}$.

Watch Video Solution

**385.** Evaluate, $\sum_{i=0}^{i} \infty \sum_{j=0}^{\infty} \sum_{k=0}^{\infty} \frac{1}{3^i \cdot 3^j \cdot 3^k} (i \neq j \neq k)$

Watch Video Solution

**386.** The first trem of a GP is -3 and the square of the second term is equal to its 4th term. Find its 7th term.

Watch Video Solution

**387.** If $\log_2(5.2^x + 1), \log_4(2^{1-x} + 1)$ and 1 are in A.P,then x equals

Watch Video Solution

**388.** Find the geometric series whose 5th and 8th terms are 80 and 640 respectively.

Watch Video Solution

**389.**

$$0 < \theta < \frac{\pi}{2}, \quad \text{if} \quad x = \sum_{n=0}^{\infty} \cos^{2n}\theta, y = \sum_{n=0}^{\infty} \sin^{2n}\theta, z = \sum_{n=0}^{\infty} \cos^{2n}\theta \sin^{2n}\theta$$

Watch Video Solution

**390.** The real numbers $x_1, x_2, x_3$ satisfying the equation $x^3 - x^2 + bx + \gamma = 0$ are in A.P. Find the intervals in which $\beta$ and $\gamma$ lie.

Watch Video Solution

**391.** Let $a, b, c, d$ be real numbers in $G. P.$ If $u, v, w$ satisfy the system of equations $u + 2v + 3w = 6, 4u + 5v + 6w = 12$ and $6u + 9v = 4$ then show that the roots of the equation $\left(\frac{1}{u} + \frac{1}{v} + \frac{1}{w}\right)x^2 + \left[(b-c)^2 + (c-a)^2 + (d-b)^2\right]x + (u+v+w) =$ and $20x^2 + 10(a-d)^2x - 9 = 0$ are reciprocals of each other.

Watch Video Solution

**392.** The 5th, 8th and 11th terms of a GP are a,b,c respectively. Show that, $b^2 = ac$

Watch Video Solution

**393.** If $(\log)_3 2, (\log)_3(2^x - 5) and (\log)_3\left(2^x - \frac{7}{2}\right)$ are in arithmetic progression, determine the value of $x$.

Watch Video Solution

**394.** If p be the first of n arithmetic means between two numbers and q be the first of n harmonic means between the same two numbers , then prove that the value of q can not lie between p and $\left(\frac{n+1}{n-1}\right)^2 p$.

Watch Video Solution

**395.** Find the centre and radius of the circle: $(x+5)^2 + (y-3)^2 = 20$

Watch Video Solution

**396.** The interior angles of a polygon are in arithmetic progression. The smallest angle is $120^\circ$ and the common difference is $5^\circ$ . Find the number of sides of the polygon.

Watch Video Solution

**397.** If $a_1, a_2, a_3, \ldots\ldots. a_n$ are in AP where $a_1 > 0 \forall i$ then the value of $\frac{1}{\sqrt{a_1} + \sqrt{a_2}} + \frac{1}{\sqrt{a_2} + \sqrt{a_3}} + \ldots \frac{.1}{\sqrt{a_{n-1}} + \sqrt{a_n}} =$

Watch Video Solution

**398.** Does there exist a GP containing 27,8 and 12 as three of its terms ? If it exists, how many such progressions are possible ?

Watch Video Solution

**399.** Find three numbers a,b,c between 2 & 18 such that; their sum is 25; the numbers 2,a,b are consecutive terms of an AP & the numbers b,c,18 are consecutive terms of a G.P.

Watch Video Solution

**400.** The sum of 50 terms of the series $1+2\left(1+\frac{1}{50}\right)+3\left(1+\frac{1}{50}\right)^2+$ is given by (A) $2500$ (B) $2550$ (C) $2450$ (D) none of these

Watch Video Solution

**401.** The sum of 50 terms of the series $\frac{3}{1^2}+\frac{5}{1^2+2^2}+\frac{7}{1^2+2^2+3^2}+\ldots\ldots\ldots.$ is (a).$\frac{100}{17}$ (b). $\frac{150}{17}$ (c). $\frac{200}{51}$ (d). $\frac{50}{17}$

Watch Video Solution

**402.** Which term of the AP 3,10, 17,... will be 84 more than its 13th term?

Watch Video Solution

**403.** The sum of the series $a-(a+d)+(a+2d)-(a+3d)+\ldots$ up to $(2n+1)$ terms is: a. $-nd$. b. $a+2nd$. c. $a+nd$. d. $2nd$

Watch Video Solution

**404.** If $a, b, andc$ are in G.P. and $x, y,$ respectively, are the arithmetic means between $a, b, andb, c$ , then the value of $\frac{a}{x}+\frac{c}{y}$ is 1 b. 2 c. $1/2$ d. none of these

Watch Video Solution

**405.** Find the number of multiples of 4 lies between 10 and 250.

Watch Video Solution

**406.** Find the sum $\frac{3}{1\times 2}\times\frac{1}{2}+\frac{4}{2\times 3}\times\left(\frac{1}{2}\right)^2+\frac{5}{3\times 4}\times\left(\frac{1}{2}\right)^3+$ to $n$ terms.

Watch Video Solution

**407.** Find the sum of the series upto n terms $\left(\frac{2n+1}{2n-1}\right)+3\left(\frac{2n+1}{2n-1}\right)^2+5\left(\frac{2n+1}{2n-1}\right)^3+\ldots.$

Watch Video Solution

**408.** If k, 2(k+1), 3(k+1) are in GP, Then find the value of k.

Watch Video Solution

**409.** If the first and the nth terms of a G.P are $a$ and $b$, respectively, and if $P$ is the product of the first $n$ terms then prove that $P^2=(ab)^n$.

Watch Video Solution

**410.** Find the sum of first 10 evenwhole number.

Watch Video Solution

**411.** Find the sum of the natural numbers less than 100, which are divisible by 4.

Watch Video Solution

**412.** If the terms of the A.P, $\sqrt{a-x}, \sqrt{x}, \sqrt{a+x}$ are all in integers, where $a > x > 0,$ then find the least composite value of $a.$

Watch Video Solution

**413.** For $a, x, > 0$ prove tht at most one term of the G.P. $\sqrt{a-x}, \sqrt{x}, \sqrt{a+x}$ can be rational.

Watch Video Solution

**414.** If $\frac{1}{1^2}+\frac{1}{2^2}+\frac{1}{3^2}+....$ upto $\infty=\frac{\pi^2}{6}$ , then, find $\frac{1}{1^2}+\frac{1}{3^2}+\frac{1}{5^2}+.....upto\infty$

Watch Video Solution

**415.** Coefficient of $x^{18}$ in $\left(1+x+2x^2+3x^3++18x^{18}\right)^2$ equal to $995$

b. $1005$ c. $1235$ d. none of these

Watch Video Solution

**416.** Let $\alpha$ , $\beta$ be the roots of $x^2-x+p=0$ and $\gamma,\delta$ be the roots of $x^2-4x+q=0$. If $\alpha,\beta,\gamma$ are in GP , then the integer values of p and q respectively are:

Watch Video Solution

**417.** If the sum of the first 2n terms of the AP 2,5,8.....is equal to the sum of the first n terms of the AP 57,59,61, ....then n equals

Watch Video Solution

**418.** Statement 1: If the arithmetic mean of two numbers is 5/2 geometric mean of the numbers is 2, then the harmonic mean will be 8/5. Statement 2: For a group of positive numbers $\left(G\dot{M}.\right)^2 = \left(A\dot{M}.\right)\left(H\dot{M}.\right)$.

Watch Video Solution

**419.** Number of positive integral ordered pairs of (x,y), so that 8,x,y are in H.P. is a. 0 b. 1 c. 2. d. 3

Watch Video Solution

**420.** If three positive real numbers $a, b, c$ are in A.P such that $abc = 4$ , then the minimum value of $b$ is a)$2^{1/3}$ b) $2^{2/3}$ c) $2^{1/2}$ d) $2^{3/23}$

Watch Video Solution

**421.** Consider an infinite geometric series with first term $a$ and common ratio $r$. If its sum is 4 and the second term is 3/4, then (a)$a = \frac{4}{7}, r = \frac{3}{7}$ (b). $a = 2, r = \frac{3}{8}$ (c). $a = \frac{3}{2}, r = \frac{1}{2}$ (d). $a = 3, r = \frac{1}{4}$

Watch Video Solution

**422.** The maximum sum of the series $20 + 19\frac{1}{3} + 18\frac{2}{3} + .....$ is (A) $310$ (B) $300$ (C) $320$ (D) none of these

Watch Video Solution

**423.** The sum of n terms of a progression is $(2^n - 1)$. Show that it is a GP and Find its common ratio.

Watch Video Solution

**424.** Let $a_1, a_2, \ldots$ be in harmonic progression with $a_1 = 5$ and $a_{20} = 25$. The least positive integer n for which $a_n < 0$

Watch Video Solution

**425.** An infinite G.P. has first term as $a$ and sum 5, then $a$ belongs to a) $|a| < 10$ b) $-10 < a < 0$ c) $0 < a < 10$ d) $a > 10$

Watch Video Solution

**426.** Let $S \subset (0, \pi)$ denote the set of values of $x$ satisfying the equation $8^{1+|\cos x|+\cos^2 x+|\cos^{3x}|\to\infty} = 4^3$ . Then, $S =$ $\{\pi/3\}$ b. $\{\pi/3, 2\pi/3\}$ c. $\{-\pi/3, 2\pi/3\}$ d. $\{\pi/3, 2\pi/3\}$

Watch Video Solution

**427.** Find the number of terms of a G.P. whose first term is ¾, common ratio is 2 and the last term is 384.

Watch Video Solution

**428.** In an A.P. (with usual notations) : (i) given a = 7, $a_{13}$ = 35, find d and $S_{13}$

Watch Video Solution

**429.** Find the geometric progression whose 4th term is 54 and the 7th term is 1458.

Watch Video Solution

**430.** The first term of G.P. is 27 and 8th term is $\frac{1}{81}$. Find the sum of its first 10 terms.

Watch Video Solution

**431.** The greatest integer by which $1+\sum_{r=1}^{30} r \times r!$ is divisible is a. composite number b. odd number c. divisible by 3 d. none of these

Watch Video Solution

**432.** $(\lim)_{n \to \infty} \sum_{r=1}^{n} \frac{r}{1 \times 3 \times 5 \times 7 \times 9 \times \ldots . \times (2r+1)}$ is equal to $\frac{1}{3}$ b. $\frac{3}{2}$ c. $\frac{1}{2}$ d. none of these

Watch Video Solution

**433.** Value of $\left(1+\frac{1}{3}\right)\left(1+\frac{1}{3^2}\right)\left(1+\frac{1}{3^4}\right)\left(1+\frac{1}{3^8}\right) \ldots \ldots . \infty$ is equal to a.$3$ b. $\frac{6}{5}$ c. $\frac{3}{2}$ d. none of these

Watch Video Solution

**434.** Find the third term of a G.P. whose common ratio is 3 and the sum of whose first seven terms is 2186

Watch Video Solution

**435.** If sum of an infinite G.P. : $p, 1, 1/p, 1/p^2$, ..... is $9/2$ then value of $p$ is

a. 1 b. 3/2 c. 3 d. 9/2

Watch Video Solution

**436.** The sum of $i - 2 - 3i + 4$ up to 100 terms, where $i = \sqrt{-1}$ is

$50(1 - i)$ b. $25i$ c. $25(1 + i)$ d. $100(1 - i)$

Watch Video Solution

**437.** The 24th term of an A.P. is twice its 10th term. Show that its 72nd term is four times its 15th term.

Watch Video Solution

**438.** If the seventh term of an A.P. is $\frac{1}{9}$ and its ninth term is $\frac{1}{7}$, find its 63rd term.

Watch Video Solution

**439.** For the series, $S = 1 + \frac{1}{(1+3)}(1+2)^2 + \frac{1}{(1+3+5)}(1+2+3)^2 + \frac{1}{(1+3+5+7)}($ +...

a.7th term is 16

b.7th term is 18

c. Sum of first 10 terms is $\frac{505}{4}$

d. Sum of first 10 terms is $\frac{45}{4}$

Watch Video Solution

**440.** If the first and the $(2n-1)^t h$ term of an A.P,G.P anf H.P are equal and their nth term are a,b,c respectively,then

Watch Video Solution

Watch Video Solution

**441.** Find the value of k for which $k+12, k-6, 3$ are in GP.

Watch Video Solution

**442.** IF $a_1, a_2, a_3, \ldots a_{10}$ be in AP and $h_1, h_2, h_3, \ldots h_{10}$ be in HP. If $a_1 = h_1 = 2$ and $a_{10} = h_{10} = 3$, then find value of $a_4 h_7$.

Watch Video Solution

**443.** The harmonic mean of the roots of the equation $(5+\sqrt{2})x^2 - (4+\sqrt{5})x + 8 + 2\sqrt{5} = 0$ is 2 b. 4 c. 6 d. 8

Watch Video Solution

**444.** If a,b,c are in GP, Prove that, $a(b^2+c^2) = c(a^2+b^2)$

Watch Video Solution

**445.** If $ln(a+c), ln(a-c)$ and $ln(a-2b+c)$ are in A.P., then (a) $a, b, c$ are in A.P. (b) $a^2, b^2, c^2,$ are in A.P. (c) $a, b, c$ are in G.P. (d) $a, b, c$ are in H.P.

Watch Video Solution

**446.** If a,b,c are in G.P., then the equations $ax^2+2bx+c=0$ and $dx^2+2ex+f=0$ have a common root if d/a,e/b,f/c are in

Watch Video Solution

**447.** Sum of the first $n$ terms of the series $\frac{1}{2}+\frac{3}{4}+\frac{7}{8}+\frac{15}{16}+.....$ is equals to (a).$2^n-n-1$ (b). $1-2^{-n}$ (c). $n+2^{-n}-1$ (d).None of these

Watch Video Solution

**448.** The third term of a geometric progression is 4. Then the product of the first five terms is a.$4^3$ b. $4^5$ c. $4^4$ d. none of these

Watch Video Solution

**449.** In triangle ABC medians AD and CE are drawn, if AD=5, $\angle DAC = \frac{\pi}{8}$ and $\angle ACE = \frac{\pi}{4}$, then the area of triangle ABC is equal to a. $\frac{25}{8}$ b. $\frac{25}{3}$ c. $\frac{25}{18}$ d. $\frac{10}{3}$

Watch Video Solution

**450.** If $t_k$ is the kth term of a G.P., then show that $t_{n-k}, t_n, t_{n+k}$ also form a GP for any positive integer k.

Watch Video Solution

**451.** If pth, qth, and rth term of an AP are equal to corresponding terms of a GP and these terms are respectively x,y,z, then $x^{y-z}y^{z-x}z^{x-y}$ equals

Watch Video Solution

**452.** Sum of $\frac{1}{\sqrt{2}+\sqrt{5}}+\frac{1}{\sqrt{5}+\sqrt{8}}+\frac{1}{\sqrt{8}+\sqrt{11}}+\frac{1}{\sqrt{11}+\sqrt{14}}+..\to n$ terms= (A) $\frac{n}{\sqrt{3n+2}-\sqrt{2}}$ (B) $\frac{1}{3}\left(\sqrt{2}-\sqrt{3n+2}\right.$ (C) $\frac{n}{\sqrt{3n+2}+\sqrt{2}}$ (D) none of these

Watch Video Solution

**453.** If fourth term of an HP is $\frac{3}{5}$ and its 8th term is $\frac{1}{3}$, then find its first term.

Watch Video Solution

**454.** If a,b, c are in GP, Prove that $a^2, b^2, c^2$ are in GP.

Watch Video Solution

**455.** If $a, b, c$ are in A.P., the $\frac{a}{bc}, \frac{1}{c}, \frac{1}{b}$ will be in a. A.P b. G.P. c. H.P. d. none of these

Watch Video Solution

**456.** If $(p^2 + q^2), (pq + qr), (q^2 + r^2)$ are in GP then Prove that $p, q, r$ are in G.P.

Watch Video Solution

**457.** The coefficient of the quadratic equation $ax^2 + (a + d)x + (a + 2d) = 0$ are consecutive terms of a positively

valued, increasing arithmetic sequence. Then the least integral value of $d/a$ such that the equation has real solutions is _____.

Watch Video Solution

**458.** Let $S$ denote sum of the series $\frac{3}{2^3}+\frac{4}{2^4.3}+\frac{5}{2^6.3}+\frac{6}{2^7.5}+.....\infty$ Then the value of $S^{-1}$ is _____.

Watch Video Solution

**459.** Let the sum of first three terms of G.P. with real terms be $\frac{13}{12}$ and their product is $-1$. If the absolute value of the sum of their infinite terms is $S$, then the value of $7S$ is _____.

Watch Video Solution

**460.** Given a,b,c are in A.P.,b,c,d are in G.P and c,d,e are in H.P .If a=2 and e=18 , then the sum of all possible value of c is _____.

Watch Video Solution

**461.** The terms $a_1, a_2, a_3$ form an arithmetic sequence whose sum is 18.The terms sum of all possible common difference of the A.P is _____.

Watch Video Solution

**462.** Let $f(x) = 2x + 1$. Then the number of real number of real values of $x$ for which the three unequal numbers $f(x), f(2x), f(4x)$ are in G.P. is $1$ b. $2$ c. $0$ d. none of these

Watch Video Solution

**463.** Concentric circles of radii $1, 2, 3, \ldots, 100cm$ are drawn. The interior of the smallest circle is colored red and the angular regions are colored alternately green and red, so that no two adjacent regions are of the same color. Then, the total area of the green regions in sq. cm is equal to $1000\pi$ b. $5050\pi$ c. $4950\pi$ d. $5151\pi$

Watch Video Solution

**464.** Let $\{t_n\}$ be a sequence of integers in G.P. in which $t_4 : t_6 = 1 : 4$ and $t_2 + t_5 = 216$. Then $t_1$ is (a).12 (b). 14 (c). 16 (d). none of these

Watch Video Solution

**465.** If $x$, $2y$, $3z$ are in A.P., where the distinct numbers $x$, $y$, $z$ are in G.P, then the common ratio of the G.P. is a.3 b. $\frac{1}{3}$ c. 2 d. $\frac{1}{2}$

Watch Video Solution

**466.** If $a$, $b$, $c$, $d$ are in GP then prove that, $(a^2 - b^2)$, $(b^2 - c^2)$, $(c^2 - d^2)$ are in GP.

Watch Video Solution

**467.** If $x, y, z$ are real and $4x^2 + 9y^2 + 16z^2 - 6xy - 12yz - 8zx = 0, then x, y, z$ are in a. A.P. b. G.P. c. H.P. d. none of these

Watch Video Solution

**468.** If $a, b, c$ are in GP then prove that $a^3, b^3, c^3$ are in GP.

Watch Video Solution

**469.** The second term of an H.P. is $\frac{3}{14}$ and the fifth term is $\frac{1}{10}$ . Find the sum of its 6th and the 7th term.

Watch Video Solution

**470.** A pack contains n cards numbered from 1 to n. Two consecutive numbered cards are removed from the pack and the sum of the numbers

on the remaining cards is 1224. If the smaller of the numbers on the removed cards is k, then $k-20$ is equal to

Watch Video Solution

**471.** If the sixth term of an H.P. is 10 and the 11th term is 18 Find the 16th term.

Watch Video Solution

**472.** If he equation $x^3+ax^2+bx+216=0$ has three real roots in G.P., then $b/a$ has the value equal to _____.

Watch Video Solution

**473.** Let $T_r$ be the rth term of an A.P., for $r=1,2,3,\ldots.$ If for some positive integers $m,n,$ we have $T_m=\frac{1}{n}andT_n=\frac{1}{m},thenT_{mn}$ equals a.$\frac{1}{mn}$ b. $\frac{1}{m}+\frac{1}{n}$ c. 1 d. 0

Watch Video Solution

**474.** Let $A_n = \left(\frac{3}{4}\right) - \left(\frac{3}{4}\right)^2 + \left(\frac{3}{4}\right)^3 + \ldots\ldots + (-1)^{n-1}\left(\frac{3}{4}\right)^n$ , B_n = 1 - A_n . Find a least odd natural number $n_0$, so that $B_n > A_n \forall n \geq n_0$.

Watch Video Solution

**475.** For a positive integer n let $a(n) = 1 + \frac{1}{2} + \frac{1}{3} + \frac{1}{4} + \ldots\ldots + \frac{1}{(2^n) - 1}$ then

Watch Video Solution

**476.** If $x > 1, y > 1, andz > 1$ are in G.P., then $\frac{1}{1 + \ln x}, \frac{1}{1 + lny} and \frac{1}{1 + lnz}$ are in a. $A\dot{P}$. b. $H\dot{P}$. c. $G\dot{P}$. d. none of these

Watch Video Solution

**477.** Compute the 100th term of HP if the 10th and 20th term of HP are 20 and 40 respectively.

Watch Video Solution

**478.** Find the 6th and nth term of the GP 2, 6, 18, 54,.....

Watch Video Solution

**479.** If a,b,c are in AP and $a^2, b^2, c^2$ are in HP, then

Watch Video Solution

**480.** Let $a, b$ be positive real numbers. If $a, A_1, A_2, b$ be are in arithmetic progression $a, G_1, G_2, b$ are in geometric progression, and $a, H_1, H_2, b$ are in harmonic progression, show that $\frac{G_1G_2}{H_1H_2} = \frac{A_1 + A_2}{H_1 + H_2}$

Watch Video Solution

Watch Video Solution

**481.** The sum of an infinite G.P. is 57 and the sum of their cubes is 9747, then the common ratio of the G.P. is $1/2$ b. $2/3$ c. $1/6$ d. none of these

Watch Video Solution

**482.** If $a^2+b^2$, $ab+bc$ and $b^2+c^2$ are in G.P., then $a$, $b$, $c$ are in a. A.P. b. G.P. c. H.P. d. none of these

Watch Video Solution

**483.** If $y^2=xzanda^x=b^y=c^z$, then prove that $(\log)_6 a=(\log)_c b\cdot$

Watch Video Solution

**484.** The geometric mean between -9 and -16 is a.$12$ b. $-12$ c. $-13$ d. none of these

Watch Video Solution

**485.** The value of 0.568 x 4.9 =?

Watch Video Solution

**486.** If $(1+x)(1+x^2)(1+x^4)....(1+x^{128}) = \sum_{r=0}^{n} x^r$ then n is

Watch Video Solution

**487.** The number of terms common between the series 1+ 2 + 4 + 8..... to 100 terms and 1 + 4 + 7 + 10 +... to 100 terms is

Watch Video Solution

**488.** Express the given complex number in $(a+ib)$ form: $(5-2i)^2$

Watch Video Solution

**489.** If $S$ denotes the sum to infinity and $S_n$ the sum of $n$ terms of the series $1+\frac{1}{2}+\frac{1}{4}+\frac{1}{8}+$, such that $S-S_n<\frac{1}{1000}$, then the least value of $n$ is 8 b. 9 c. 10 d. 11

Watch Video Solution

**490.** If (a-b), (b-c), (c-a) are in GP then prove that $(a+b+c)^2=3(ab+bc+ca)$. .

Watch Video Solution

**491.** Given that $x+y+z=15 when a, x, y, z, b$ are in A.P. and $\frac{1}{x}+\frac{1}{y}+\frac{1}{z}=\frac{5}{3} when a, x, y, z, b$ are in H.P. Then

(i) G.M. of $a$ and $b$ is 3

(ii) One possible value of $a+2b$ is 11

(iii) A.M. of $a$ and $b$ is 6

(iv) Greatest value of $a - b$ is 8

Watch Video Solution

**492.** Let $a_1, a_2, a_3 \ldots\ldots, a_n$ be in G.P such that $3a_1 + 7a_2 + 3a_3 - 4a_5 = 0$ Then find common ratio of G.P.

Watch Video Solution

**493.** The 9th term of the series 27+9+5$\frac{2}{5}$+3$\frac{6}{7}$+.... will be (a) 1$\frac{10}{17}$ (b) $\frac{10}{17}$ (c) $\frac{16}{27}$ (d) $\frac{17}{27}$

Watch Video Solution

**494.** If a, b, c are in GP then prove that, $(a + 2b + 2c)(a - 2b + 2c) = a^2 + 4c^2$

Watch Video Solution

**495.** If $\sum_{r=1}^{n} r(r+1)(2r+3) = an^4 + bn^3 + cn^2 + dn + e,$ then (a) $a - b = d - c$ (b) $e = 0$ (c) $a, b - 2/3, c - 1$ are in A.P. (d) $(b+d)/a$ is an integer

Watch Video Solution

**496.** If a,b,c,d are in GP then prove thst $(b+c)(b+d) = (c+a)(c+d)$

Watch Video Solution

**497.** If a,x,b are in A.P.,a,y,b are in G.P. and a,z,b are in H.P. such that x=9z and a>0, b>0, then (a) y=3z. (b) x=3y (c) 2y= x+z (d) none of these

Watch Video Solution

**498.** If a,b, and c are in G.P then a+b,2b and b+ c are in

Watch Video Solution

**499.** If in a progression $a_1, a_2, a_3, \ldots\ldots\ldots etc; (a_r - a_{r+1})$ bears a constant ratio with $a_r \times a_{r+1}$ , then the terms of the progression are in a. A.P b. G.P. c. H.P. d. none of these

Watch Video Solution

**500.** a ,b ,c $x \in R^+$ such that $a, b,$ and $c$ are in A.P. and $b, c$ and $d$ are in H.P., then $ab = cd$ b. $ac = bd$ c. $bc = ad$ d. none of these

Watch Video Solution

**501.** Let $\alpha, \beta \in R.$ If $\alpha, \beta^2$ are the roots of quadratic equation $x^2 - px + 1 = 0 and \alpha^2, \beta$ is the roots of quadratic equation $x^2 - qx + 8 = 0$ , then the value of $r$ if $\frac{r}{8}$ is the arithmetic mean of $p$ and $q,$ is a. $\frac{83}{2}$ b. 83 c. $\frac{83}{8}$ d. $\frac{83}{4}$

Watch Video Solution

Watch Video Solution

**502.** Let $a \in (0, 1]$ satisfies the equation $a^{2008} - 2a + 1 = 0$ and $S = 1 + a + a^2 + \ldots\ldots + a^{2007}$ Then sum of all possible values of S is a. $2010$ b. $2009$ c. $2008$ d. $2$

Watch Video Solution

**503.** If $a$, $b$ and $c$ are in A.P. and $b - a$, $c - b$ and $a$ are in G.P., then $a : b : c$ is (a).$1 : 2 : 3$ (b).$1 : 3 : 5$ (c). $2 : 3 : 4$ (d). $1 : 2 : 4$

Watch Video Solution

**504.** If $a$, $b$, $andc$ are in A.P. $p$, $q$, $andr$ are in H.P., and $ap$, $bq$, $andcr$ are in G.P., then $\frac{p}{r} + \frac{r}{p}$ is equal to a. $\frac{a}{c} + \frac{c}{a}$ b. $\frac{a}{c} - \frac{c}{a}$ c. $\frac{b}{q} + \frac{q}{b}$ d. $\frac{b}{q} - \frac{q}{b}$

Watch Video Solution

**505.** The sum of three numbers in G.P. is 14. If one is added to the first and second numbers and 1 is subtracted from the third, the new numbers are in ;A.P. The smallest of them is a. 2 b. 4 c. 6 d. 10

Watch Video Solution

**506.** If $x$, $2x+2$ and $3x+3$ are the first three terms of a G.P., then the fourth term is a. 27 b. -27 c. 13.5 d. -13.5

Watch Video Solution

**507.** The harmonic mean of two numbers is 4. Their arithmetic mean A and the geometric mean A and the geometric mean G satisfy the relation $2A+G^2=27$. Find the numbers.

Watch Video Solution