doubtnut
India's Number 1 Education App

MATHS

BOOKS - CENGAGE

Differential Equations

Solved Examples And Exercises

1. If $y = \frac{1}{\sqrt{a^2 - b^2}} \cos^{-1}\left(\frac{a\cos x + b}{a + b\cos x}\right)$, then $\frac{d^2y}{dx^2} =$ (i) $\frac{b\sin x}{(a + b\cos x)^2}$ (ii) $-\frac{b\sin x}{(a + b\cos x)^2}$ (iii) $\frac{b\cos x}{(a + b\cos x)^2}$ (iii) $-\frac{b\cos x}{(a + b\cos x)^2}$

Watch Video Solution

2. Find the differential equation of all non-vertical lines in a plane.

Watch Video Solution

3. Form the differential equation of all circles touching the x-axis at the origin and center on y-axis.

Watch Video Solution

4. Form the differential equation of the family of parabolas with focus at the origin and the axis of symmetry along the axis.

Watch Video Solution

5. Find the differential equation of all parabolas whose axis are parallel to the x-axis.

Watch Video Solution

6. A body at a temperature of $50^0 F$ is placed outdoors where the temperature is $100^0 F$. If the rate of change of the temperature of a body is proportional to the temperature difference between the body and its surrounding medium. If after 5 min the temperature of the body is $60^0 F$, find (a) how long it will take the body to reach a temperature of 75 ˆ 0 F and (b) the temperature of the body after 20 min.

Watch Video Solution

7. Solve $\frac{dy}{dx} = \frac{2x - y + 1}{x + 2y - 3}$

Watch Video Solution

8. Find the degree of the differential equation satisfying the relation $\sqrt{1 + x^2} + \sqrt{1 + y^2} = \lambda\left(x\sqrt{1 + y^2} - y\sqrt{1 + x^2}\right)$

Watch Video Solution

9. Find the particular solution of the differential equation

$(1+e^{2x})dy+(1+y^2)e^x dx=0$. Given that $y=1$ when $x=0$.

Watch Video Solution

10. Find the time required for a cylindrical tank of radius 2.5 m and height 3 m to empty through a round hole of 2.5 cm with a velocity $2.5\sqrt{h}$ m/s, h being the depth of the water in the tank.

Watch Video Solution

11. Solve: $(dy/dx)+(y/x)=y^3$

Watch Video Solution

12. Solve the differential equation $xy\frac{dy}{dx}=\frac{1+y^2}{1+x^2}(1+x+x^2)$

Watch Video Solution

13. Solve the equation $\frac{dy}{dx} + x \sin 2y = x^3 \cos^2 y$

Watch Video Solution

14. Solve the equation $\frac{dy}{dx} + \frac{xy}{(1 - x^2)} = x\sqrt{y}$

Watch Video Solution

15. Solve the equation $\frac{dy}{dx} + \left(2x \tan^{-1} y - x^3\right)\left(1 + y^2\right) = 0$

Watch Video Solution

16. Find the orthogonal trajectory of $y^2 = 4ax$ (a being the parameter).

Watch Video Solution

17. $\left[x \sin^2\left(\frac{y}{x}\right) - y\right] dx + x dy = 0, y = \frac{\pi}{4}$ when x = 1

Watch Video Solution

18. Find the orthogonal trajectories of family of curves $x^2 + y^2 = cx$

Watch Video Solution

19. Show that the differential equation $y^3 dy + \left(x + y^2\right) dx = 0$ can be reduced to a homogeneous equation.

Watch Video Solution

20. Solve $\left[2\sqrt{xy} - x\right] dy + ydx = 0$

Watch Video Solution

21. Find the equation of the curve which is such that the area of the rectangle constructed on the abscissa of any point and the intercept of

the tangent at this point on the y-axis is equal to 4.

Watch Video Solution

22. Solve $x\left(\frac{dy}{dx}\right) = y(\log y - \log x + 1)$

Watch Video Solution

23. If the population of country double in 50 years, in how many years will it triple under the assumption that the rate of increase is proportional to the number of inhabitants.

Watch Video Solution

24. Find the equation of the curve passing through the origin if the middle point of the segment of its normal from any point of the curve to the x-axis lies on the parabola $2y^2 = x$

Watch Video Solution

25. Find the real value of m for which the subsititution $y = u^m$ will transform the differential equation $2x^4 y \frac{dy}{dx} + y^4 = 4x^6$ in to a homogenous equation.

Watch Video Solution

26. A curve $y = f(x)$ passes through the origin. Through any point (x, y) on the curve, lines are drawn parallel to the co-ordinate axes. If the curve divides the area formed by these lines and co-ordinates axes in the ratio $m : n$, find the curve.

Watch Video Solution

27. Find the equation of a curve passing through $(0, 1)$ and having gradient $\frac{-(y + y^3)}{1 + x + xy} at(x, y)$

Watch Video Solution

28. Solve: $\frac{dy}{dx} = \frac{x + 2y + 5}{2x + y - 1}$

Watch Video Solution

29. Solve $xdy = \left(y + x \frac{f\left(\frac{y}{x}\right)}{f'\left(\frac{y}{x}\right)} \right) dx$

Watch Video Solution

30. Solve the equation $ydx + \left(x - y^2\right)dy = 0$

Watch Video Solution

31. Find the orthogonal trajectory of $y^2 = 4ax$ (a being the parameter).

Watch Video Solution

32. Solve $e^{\frac{dy}{dx}} = x + 1,$ given that when $x = 0, y = 3.$

Watch Video Solution

33. Solve $\log\left(\frac{dy}{dx}\right) = 4x - 2y - 2$, given that $y = 1$ when $x = 1.$

Watch Video Solution

34. Form the differential equation of all concentric circles at the origin.

Watch Video Solution

35. Solve $\frac{d^2y}{dx^2} = \left(\frac{dy}{dx}\right)^2$

Watch Video Solution

36. Solve $\frac{dy}{dx}\sqrt{1 + x + y} = x + y - 1$

Watch Video Solution

37. The solution of $\sec^2 x \tan y dx + \sec^2 y \tan x dy = 0$ is

Watch Video Solution

38. Solve the differential equation $ye^{\frac{x}{y}} dx = \left(xe^{\frac{x}{y}} + y^2\right) dy (y \neq 0)$.

Watch Video Solution

39. Find the order and degree (if defined) of the equation: $\frac{d^3y}{dx^3} = x \ln\left(\frac{dy}{dx}\right)$

Watch Video Solution

40. Find the order and degree (if defined) of the equation: $\frac{d^2y}{dx^2} = \left\{1 + \left(\frac{dy}{dx}\right)^4\right\}^{\frac{5}{3}}$

Watch Video Solution

41. What constant interest rate is required if an initial deposit placed into an account accrues interest compounded continuously is to double its value in six years? $(\ln|x| = 0.6930)$

Watch Video Solution

42. For each of the differential equations given below, indicate its order and degree (if defined).

$$\frac{d^4y}{dx^4} - \sin\left(\frac{d^3y}{dx^3}\right) = 0$$

Watch Video Solution

43. Find the order and degree (if defined) of the equation:

$$a = \frac{1\left[1 + \left(\frac{dy}{dx}\right)^2\right]^{\frac{3}{2}}}{\frac{d^2y}{dx^2}},$$ where a is constant

Watch Video Solution

44. Determine its order, degree (if exists)

$$\left(\frac{d^3y}{dx^3}\right)^{\frac{2}{3}} - 3\frac{d^2y}{dx^2} + 5\frac{dy}{dx} + 4 = 0$$

Watch Video Solution

45. Find the order and degree (if defined) of the equation:

$$\frac{d^4y}{dx^4} + 3\left(\frac{d^2y}{dx^2}\right)^6 + \sin x = 2\cos x$$

Watch Video Solution

46. Solve $\left(1 - x^2\right)\frac{dy}{dx} + 2xy = x\sqrt{1 - x^2}$

Watch Video Solution

47. Solve the equation $(x + y + 1)\left(\frac{dy}{dx}\right) = 1$

Watch Video Solution

48. Solve the equation $\frac{dy}{dx} + y\cot x = \sin x$

Watch Video Solution

49. Find the $\sum_{0 \le i < j \le n} \sum 1.$

Watch Video Solution

50. Solve the differential equation: $\left(1 + y^2\right) + \left(x - e^{\tan^{-1} y}\right)\frac{dy}{dx} = 0$

Watch Video Solution

51. Solve:

$ydx - xdy + \log x dx = 0$

Watch Video Solution

52. Solve the differential equation $\left[\frac{e^{-(2\sqrt{x})}}{\sqrt{x}} - \frac{y}{\sqrt{x}}\right]\frac{dx}{dy} = 1(x \neq 0).$

Watch Video Solution

53. Find the order and degree of the following differential equation: $\sin^{-1}\left(\frac{dy}{dx}\right) = x + y$

Watch Video Solution

54. Find the order and degree of the following differential equation: $e^{\frac{d^3y}{dx^3}} - x\frac{d^2y}{dx^2} + y = 0$

Watch Video Solution

55. Find the order and degree of the following differential equation:

$$\frac{dy}{dx} + y = \frac{1}{\frac{dy}{dx}}$$

Watch Video Solution

56. Find the curve for which the perpendicular from the foot of the ordinate to the tangent is of constant length.

Watch Video Solution

57. Find the order and degree of the following differential equation:

$$\frac{d^2y}{dx^2} = \left[y + \left(\frac{dy}{dx}\right)^6\right]^{\frac{1}{4}}$$

Watch Video Solution

58. Find the order and degree of the following differential equation: $\ln\left(\frac{dy}{dx}\right) = ax + by$

Watch Video Solution

59. Solve $\left(xy^2 - e^{\frac{1}{x^3}}\right) dx - x^2 y dy = 0$

Watch Video Solution

60. The rate at which a substance cools in moving air is proportional to the difference between the temperatures of the substance and that of the air. If the temperature of the air is 290 K and the substance cools from 370 K to 330 K in 10 min, when will the temperature be 295 K?

Watch Video Solution

61. Find the equation of the curve in which the subnormal varies as the square of the ordinate.

Watch Video Solution

62. Solve $\frac{dy}{dx} = \frac{\sin y + x}{\sin 2y - x \cos y}$

Watch Video Solution

63. Solve: $(x-1)dy + ydx = x(x-1)y^{1/3}dx.$

Watch Video Solution

64. A normal is drawn at a point $P(x, y)$ of a curve. It meets the x-axis and the y-axis in point A AND B, respectively, such that $\frac{1}{OA} + \frac{1}{OB}$ =1, where O is the origin. Find the equation of such a curve passing through $(5, 4)$

Watch Video Solution

65. Find the curve for which the length of normal is equal to the radius vector.

Watch Video Solution

66. The integrating factor of the fifferential equation $(1-y^2)\frac{dy}{dx}+yx=ay(-1<y'<1)$ is

Watch Video Solution

67. The solution of the differential equation $\left\{1+x\sqrt{(x^2+y^2)}\right\}dx+\left\{\sqrt{(x^2+y^2)}-1\right\}ydy=0$ is equal to

Watch Video Solution

68. The solution of the differential equation $\frac{dy}{dx} = \frac{3x^2y^4 + 2xy}{x^2 - 2x^3y^3}$ is

Watch Video Solution

69. Solution of the differential equation $\left\{\frac{1}{x} - \frac{y^2}{(x-y)^2}\right\}dx + \left\{\frac{x^2}{(x-y)^2} - \frac{1}{y}\right\}dy = 0$ is

Watch Video Solution

70. The solution of the differential equation $2x^2y\frac{dy}{dx} = \tan(x^2y^2) - 2xy^2$, given $x = 1, y = \frac{\pi}{2}$, is

Watch Video Solution

71. The solution of the differential equation $x^2\frac{dy}{dx}\cos\left(\frac{1}{x}\right) - y\sin\left(\frac{1}{x}\right) = -1$, where $y \to -1$ as $x \to \infty$ is

Watch Video Solution

Watch Video Solution

72. The solution of the differential equation $(x+2y^3)\frac{dy}{dx}=y$ is

Watch Video Solution

73. Find the curve satisfying the equation $\frac{dy}{dx}=\frac{y(x+y^3)}{x(y^3-x)}$ and passing through the point $(4,\ -2)$ is

Watch Video Solution

74. Find the solution of $ye^{-\frac{x}{y}}dx-\left(xe^{\left(-\frac{x}{y}\right)}+y^3\right)dy=0$ is

Watch Video Solution

75. The solution of differential equation $(2y+xy^3)dx+(x+x^2y^2)dy=0$ is

Watch Video Solution

Watch Video Solution

76. if $y + x\frac{dy}{dx} = x\frac{\phi(xy)}{\phi'(xy)}$ then $\phi(xy)$ is

Watch Video Solution

77. Let $y'(x) + y(x)g'(x) = g(x)g'(x), y(0), x \in R,$ where $f'(x)$ denotes $\frac{dy(x)}{dx}$, and $g(x)$ is a given non-constant differentiable function on R with $g(0) = g(2) = 0.$ Then the value of $y(2)$ is_____

Watch Video Solution

78. Let $f: [1, \infty]$ be a differentiable function such that $f(1) = 2.$ If $6\int_1^x f(t)dt = 3xf(x) - x^3$ for all $x \geq 1,$ then the value of $f(2)$ is

Watch Video Solution

79. If $y(x)$ satisfies the differential equation $y' - y\tan x = 2xsecx$ and $y(0) = 0$, then

Watch Video Solution

80. Consider the family of all circles whose centers lie on the straight line $y = x$. If this family of circles is represented by the differential equation $Py'' + Qy' + 1 = 0$, where P, Q are functions of x, y and $y'\left(herey' = \frac{dy}{dx}, y = \frac{d^2y}{dx^2}\right)$, then which of the following statements is (are) true? (a)$P = y + x$ (b)$P = y - x$ (c) $P + Q = 1 - x + y + y' + (y')^2$ (d)$P - Q = x + y - y' - (y')^2$

Watch Video Solution

81. Let $y(x)$ be a solution of the differential equation $(1 + e^x)y' + ye^x = 1$. If $y(0) = 2$, then which of the following statements is (are) true? (a)$y(-4) = 0$ (b)$y(-2) = 0$ (c)$y(x)$ has a

critical point in the interval $(-1, 0)$ (d)$y(x)$ has no critical point in the interval$(-1, 0)$

Watch Video Solution

82. Let f be a real-valued differentiable function on R (the set of all real numbers) such that $f(1) = 1$. If the $y- \in tercept$ of the tangent at any point $P(x, y)$ on the curve $y = f(x)$ is equal to the cube of the abscissa of P, then the value of $f(-3)$ is equal to_____

Watch Video Solution

83. The function $y = f(x)$ is the solution of the differential equation $\frac{dy}{dx} + \frac{xy}{x^2 - 1} = \frac{x^4 + 2x}{\sqrt{1 - x^2}}$ in $(-1, 1)$ satisfying $f(0) = 0$. Then $\int_{\frac{\sqrt{3}}{2}}^{\frac{\sqrt{3}}{2}} f(x)dx$ is

Watch Video Solution

84. The order of the differential equation whose general solution is given by $y = (C_1 + C_2)\cos(x + C_3) - C_4 e^{x + C_5}$, where C_1, C_2, C_3, C_4, C_5 , are arbitrary constants, is (a) 5 (b) 4 (c) 3 (d) 2

Watch Video Solution

85. The differential equation representing the family of curves $y^2 = 2c\left(x + \sqrt{c}\right)$, where c is a positive parameter, is of (A) order 1 (B) order 2 (C) degree 3 (D) degree 4

Watch Video Solution

86. Find the equation of a curve passing through $\left(2, \frac{7}{2}\right)$ and having gradient $1 - \frac{1}{x^2}$ at (x, y) is

Watch Video Solution

87. The equation of the curve which is such that the portion of the axis of x cut off between the origin and tangent at any point is proportional to the ordinate of that point is

Watch Video Solution

88. A normal at $P(x, y)$ on a curve meets the x-axis at Q and N is the foot of the ordinate at P. If $NQ = \frac{x(1+y^2)}{1+x^2}$, then the equation of curve given that it passes through the point $(3, 1)$ is

Watch Video Solution

89. The differential equation of the family of all non-vertical lines in a plane is

Watch Video Solution

90. The curve in the first quadrant for which the normal at any point (x, y) and the line joining the origin to that point form an isosceles triangle with the x-axis as base is (a) an ellipse (b) a rectangular hyperbola (c) a circle (d) None of these

Watch Video Solution

91. The differential equation of the curve for which the initial ordinate of any tangent is equal to the corresponding subnormal (a) is linear (b) is homogeneous of second degree (c) has separable variables (d) is of second order

Watch Video Solution

92. Orthogonal trajectories of family of the curve $x^{\frac{2}{3}} + y^{\frac{2}{3}} = a^{\left(\frac{2}{3}\right)}$, where a is any arbitrary constant, is

Watch Video Solution

93. Which of the following is not the differential equation of family of curves whose tangent form an angle of $\frac{\pi}{4}$ with the hyperbola $xy = c^2$?

$(a)\frac{dy}{dx} = \frac{x-y}{x+y}(b)\frac{dy}{dx} = \frac{x}{x-y}(c)\frac{dy}{dx} = \frac{x+y}{x-y}$ (d)N.O.T.

Watch Video Solution

94. Tangent to a curve intercepts the y-axis at a point P A line perpendicular to this tangent through P passes through another point $(1, 0)$. The differential equation of the curve is

Watch Video Solution

95. The solution of the differential equation $(x\cot y + \log\cos x)dy + (\log\sin y - y\tan x)dx = 0$ is

Watch Video Solution

96. The curve with the property that the projection of the ordinate on the normal is constant and has a length equal to a is

Watch Video Solution

97. The differential equation of all parabolas each of which has a latus rectum $4a$ and whose axes are parallel to the x-axis is (a) of order 1 and degree 2 (b) of order 2 and degree 3 (c) of order 2 and degree 1 (d) of order 2 and degree 2

Watch Video Solution

98. The solution of differential equation $\frac{y(2x^4+y)dy}{dx} = (1-4xy^2)x^2$ is given by

Watch Video Solution

99. The normal to a curve at $P(x, y)$ meet the x-axis at G. If the distance of G from the origin is twice the abscissa of P , then the curve is a (a) parabola (b) circle (c) hyperbola (d) ellipse

Watch Video Solution

100. A normal at any point (x, y) to the curve $y = f(x)$ cuts a triangle of unit area with the axis, the differential equation of the curve is

Watch Video Solution

101. If a, b are two fixed positive integers such that $f(a+x) = b + \left[b^3 + 1 - 3b^2 f(x) + 3b\{f(x)\}^2 - \{f(x)\}^3\right]^{\frac{1}{3}}$ for all real x, then prove that $f(x)$ is periodic and find its period.

Watch Video Solution

102. The differential equation whose general solution is given by $y = c_1 \cos(x + c_2) - c_3 e^{(-x+c4)} + (c_5 \sin x)$, where c_1, c_2, c_3, c_4, c_5 are arbitrary constants, is

Watch Video Solution

103. The solution to the differential equation $y \log y + xy' = 0$, where $y(1) = e$, is

Watch Video Solution

104. The form of the differential equation of the central conics $ax^2 + by^2 = 1$ is

Watch Video Solution

105. The differential equation for the family of curve $x^2 + y^2 - 2ay = 0$, where a is an arbitrary constant, is

Watch Video Solution

106. If $\frac{dy}{dx} = (e^y - x)^{-1}$, where $y(0) = 0$, then y is expressed explicitly as

Watch Video Solution

107. If $y = \frac{x}{\log|cx|}$ (where c is an arbitrary constant) is the general solution of the differential equation $\frac{dy}{dx} = \frac{y}{x} + \varphi\left(\frac{x}{y}\right)$, then the function $\varphi\left(\frac{x}{y}\right)$ is

Watch Video Solution

108. Differential equation of the family of circles touching the line $y = 2$ at $(0, 2)$ is

Watch Video Solution

109. The differential equation of all parabolas whose axis are parallel to the y-axis is

Watch Video Solution

110. A differential equation associated to the primitive $y = a + be^{5x} + ce^{-7x}$ is (where y_n is nth derivative w.r.t. x)

$(a) y_3 + 2y_2 - y_1 = 0 (b) 4y_3 + 5y_2 - 20y_1 = 0 (c) y_3 + 2y_2 - 35y_1 = 0$

(d) none of these

Watch Video Solution

111. The order and degree of the differential equation of all tangent lines to the parabola $y = x^2$ is (a) 1,2 (b) 2,3 (c) 2,1 (d) 1,1

Watch Video Solution

112. A solution of the differential equation, $\left(\frac{dy}{dx}\right)^2 - x\frac{dy}{dx} + y = 0$

Watch Video Solution

113. A curve $y = f(x)$ passes through point $P(1, 1)$. The normal to the curve at P is a $(y - 1) + (x - 1) = 0$. If the slope of the tangent at any point on the curve is proportional to the ordinate of the point, then the equation of the curve is

Watch Video Solution

114. A spherical rain drop evaporates at a rate proportional to its surface area at any instant t. The differential equation giving the rate of change of the radius of the rain drop is _____

Watch Video Solution

115. If length of tangent at any point on the curve $y = f(x)$. Intercepted between the point and the x-axis is of length 1. Find the equation of the curve.

Watch Video Solution

116. For the primitive integral equation $ydx + y^2dy = xdy; x \in R, y > 0, y(1) = 1,$ then $y(-3)$ is (a) 3 (b) 2 (c) 1 (d) 5

Watch Video Solution

117. The solution of the primitive integral equation $(x^2 + y^2)dy = xydx$ is $y = y(x)$. If $y(1) = 1$ and $y(x_0) = e$, then x_0 is

Watch Video Solution

118. if $y = y(x)$ and $\frac{2 + \sin x}{y + 1}\left(\frac{dy}{dx}\right) = -\cos x, y(0) = 1,$ then $y\left(\frac{\pi}{2}\right) =$

Watch Video Solution

119. If $y(t)$ is a solution of $(1 + t)\frac{dy}{dt} - ty = 1$ and $y(0) = -1$ then $y(1)$ is

Watch Video Solution

120. A curve passes through the point $\left(1, \frac{\pi}{6}\right)$. Let the slope of the curve at each point (x, y) be $\frac{y}{x} + \sec\left(\frac{y}{x}\right), x > 0.$ Then the equation of the curve is

Watch Video Solution

121. The differential equation $\frac{dy}{dx} = \frac{\sqrt{1-y^2}}{y}$ determines a family of circle with (a) variable radii and a fixed centre at$(0, 1)$ (b) variable radii and a fixed centre at $(0, -1)$(c) Fixed radius 1 and variable centres along the x-axis. (d) Fixed radius 1 and variable centres along the y-axis.

Watch Video Solution

122. A spherical rain drop evaporates at a rate proportional to its surface area at any instant t. The differential equation giving the rate of change of the radius of the rain drop is _____

Watch Video Solution

123. Water is drained from a vertical cylindrical tank by opening a valve at the base of the tank. It is known that the rate at which the water level

drops is proportional to the square root of water depth y, where the constant of proportionality $k > 0$ depends on the acceleration due to gravity and the geometry of the hole. If t is measured in minutes and $k = \frac{1}{15}$, then the time to drain the tank if the water is 4 m deep to start with is (a) 30 min (b) 45 min (c) 60 min (d) 80 min

Watch Video Solution

124. The population of a country increases at a rate proportional to the number of inhabitants. f is the population which doubles in 30 years, then the population will triple in approximately. (a) 30 years (b) 45 years (c) 48 years (d) 54 years

Watch Video Solution

125. An object falling from rest in air is subject not only to the gravitational force but also to air resistance. Assume that the air resistance is proportional to the velocity with constant of proportionality

as $k > 0$, and acts in a direction opposite to motion $\left(g = 9.8\frac{m}{s^2}\right)$.

Then velocity cannot exceed.

Watch Video Solution

126. Find the solution of differential equation $x^2 = 1 + \left(\frac{x}{y}\right)^{-1}\frac{dy}{dx} + \frac{\left(\frac{x}{y}\right)^{-2}\left(\frac{dy}{dx}\right)^2}{2!} + \ldots.$

Watch Video Solution

127. The solution of the differential equation $y'y''' = 3(y'')^2$ is

Watch Video Solution

128. Number of values of $m \in N$ for which $y = e^{mx}$ is a solution of the differential equation $\frac{d^3y}{dx^3} - 3\frac{d^2y}{dx^2} - 4\frac{dy}{dx} + 12y = 0$ (a) 0 (b) 1 (c) 2 (d) More than 2

Watch Video Solution

129. A curve passing through $(2, 3)$ and satisfying the differential equation $\int_0^x ty(t)dt = x^2y(x), (x > 0)$ is

Watch Video Solution

130. The solution of the differential equation $\frac{d^2y}{dx^2} = \sin 3x + e^x + x^2$ when $y_1(0) = 1$ and $y(0) = 0$ is

Watch Video Solution

131. The solution of the differential equation $\frac{x + \frac{x^3}{3!} + \frac{x^5}{5!} +}{1 + \frac{x^2}{2!} + \frac{x^4}{4!} +} = \frac{dx - dy}{dx + dy} is$

Watch Video Solution

132. A and B are two separate reservoirs of water. Capacity of reservoir A is double the capacity of reservoir B. Both the reservoirs are filled completely with water, their inlets are closed and then the water is released simultaneously from both the reservoirs. The rate of flow of water out of each reservoir at any instant of time is proportional to the quantity of water in the reservoir at the time. One hour after the water is released, the quantity of water is reservoir A is $1\frac{1}{2}$ times the quantity of water in reservoir B. After how many hours do both the reservoirs have the same quantity of water?

Watch Video Solution

133. If $\int_a^x ty(t)dt = x^2 + y(x)$, then find $y(x)$

Watch Video Solution

134. Given a function ' g' which has a derivative $g'(x)$ for every real x and satisfies $g'(0) = 2$ and $g(x+y) = e^y g(x) + e^y g(y)$ for all x and y then:

Watch Video Solution

135. Solve $y\left(\frac{dy}{dx}\right)^2 + 2x\frac{dy}{dx} - y = 0$ given that $y(0) = \sqrt{5}$

Watch Video Solution

136. If $y + \frac{d}{dx}(xy) = x(\sin x + \log x), f \in dy(x)$.

Watch Video Solution

137. Show that the given differential equation is homogeneous and solve each of them.

$$\left\{x\cos\left(\frac{y}{x}\right) + y\sin\left(\frac{y}{x}\right)\right\}ydx = \left\{y\sin\left(\frac{y}{x}\right) - x\cos\left(\frac{y}{x}\right)\right\}xdy$$

Watch Video Solution

138. Solve $\frac{dy}{dx} = \frac{(x+y)^2}{(x+2)(y-2)}$

Watch Video Solution

139. Solve $\dfrac{x+y\frac{dy}{dx}}{y-x\frac{dy}{dx}}=x^2+2y^2+\dfrac{y^4}{x^2}$

Watch Video Solution

140. For the differential equation whose solution is $(x-h)^2+(y-k)^2=a^2$ (a is a constant), its (a) order is 2 (b) order is 3 (c) degree is 2 (d) degree is 3

Watch Video Solution

141. Which one of the following function(s) is/are homogeneous? $(a)f(x,y)=\dfrac{x-y}{x^2+y^2}(b)f(x,y)=x^{\frac{1}{3}}y^{-\frac{2}{3}}\tan^{-1}\left(\dfrac{x}{y}\right)(c)f(x,y)=x\left(\ln\right.$

(d) none of these

Watch Video Solution

142. The solution of the differential equation $\left(e^{x^2}+e^{y^2}\right)y\frac{dy}{dx}+e^{x^2}\left(xy^2-x\right)=0is$

Watch Video Solution

143. The solution of the differential equation $y^{'''}-8y^{''}=0,$ where $y(0)=\frac{1}{8}, y'(0)=0, y^{''}(0)=1$, is

Watch Video Solution

144. Differential equation of the family of curves $v=\frac{A}{r}+B,$ where A and B are arbitrary constants, is

Watch Video Solution

145. The function $f(\theta)=\frac{d}{d(\theta)}\int_0^{\theta}\frac{dx}{1-\cos\theta\cos x}$ satisfies the differential equation

Watch Video Solution

146. The differential equation of the curve $\frac{x}{c-1}+\frac{y}{c+1}=1$ is

Watch Video Solution

147. The solution of the differential equation $x=1+xy\frac{dy}{dx}+\frac{x^2y^2}{2!}\left(\frac{dy}{dx}\right)^2+\frac{x^3y^3}{3!}\left(\frac{dy}{dx}\right)^3+...is$

Watch Video Solution

148. Which of the following equation(s) is/are linear? $(a)\frac{dy}{dx}+\frac{y}{x}=\ln x(b)y\left(\frac{dy}{dx}\right)+4x=0(c)\left(2x+y^3\right)\left(\frac{dy}{dx}\right)=3y(d)N.O$

Watch Video Solution

149. The equation of the curve satisfying the differential equation $y\left(\frac{dy}{dx}\right)^2 + (x-y)\frac{dy}{dx} - x = 0$ can be a (a) circle (b) Straight line (c) Parabola (d) Ellipse

Watch Video Solution

150. Find a pair of curves such that (a) the tangents drawn at points with equal abscissas intersect on the y-axis. (b) the normal drawn at points with equal abscissas intersect on the x-axis. (c) one curve passes through (1,1) and other passes through (2, 3).

Watch Video Solution

151. If y_1 and y_2 are two solutions to the differential equation $\frac{dy}{dx} + P(x)y = Q(x)$. Then prove that $y = y_1 + c(y_1 - y_2)$ is the general solution to the equation where c is any constant.

Watch Video Solution

152. If y_1 and y_2 are the solution of the differential equation $\frac{dy}{dx} + Py = Q$, where P and Q are functions of x alone and $y_2 = y_1 z$, then prove that $z = 1 + \cdot e^{-f\frac{Q}{y_1}dx}$, where c is an arbitrary constant.

Watch Video Solution

153. Let the function $\ln f(x)$ is defined where $f(x)$ exists for $x \geq 2$ and k is fixed positive real numbers prove that if $\frac{d}{dx}(x.\, f(x)) \geq -kf(x)$ then $f(x) \geq Ax^{-1-k}$ where A is independent of x.

Watch Video Solution

154. The degree of the differential equation satisfying $\sqrt{1-x^2} + \sqrt{1-y^2} = a(x-y)$ is (a) 1 (b) 2 (c) 3 (d) none of these

Watch Video Solution

155. The force of resistance encountered by water on a motor boat of mass m going in still water with velocity v is proportional to the velocity v. At $t = 0$ when its velocity is v_0, then engine shuts off. Find an expression for the position of motor boat at time t and also the distance travelled by the boat before it comes to rest. Take the proportionality constant as $k > 0$.

Watch Video Solution

156. A cyclist moving on a level road at 4 m/s stops pedalling and lets the wheels come to rest. The retardation of the cycle has two components: a constant 0.08 m/s^2 due to friction in the working parts and a resistance of $0.02v^2/m$, where v is speed in meters per second. What distance is traversed by the cycle before it comes to rest? (consider 1n 5=1.61).

Watch Video Solution

157. Given two curves: $y = f(x)$ passing through the point $(0, 1)$ and $g(x) = \int_{-\infty}^{x} f(t)dt$ passing through the point $\left(0, \frac{1}{n}\right)$. The tangents drawn to both the curves at the points with equal abscissas intersect on the x-axis. Find the curve $y = f(x)$.

Watch Video Solution

158. The differential equation of the family of curves $y = e^x(A\cos x + B\sin x)$, where A and B are arbitrary constants is

Watch Video Solution

159. The differential equation whose solution is $Ax^2 + By^2 = 1$, where A and B are arbitrary constants, is of (a) second order and second degree (b) first order and second degree (c) first order and first degree (d) second order and first degree

Watch Video Solution

160. Solve: (x-4) (x-7) (x-2) (x+1)=16

Watch Video Solution

161. The solution of the equation $\frac{dy}{dx} = \frac{x(2\log x + 1)}{\sin y + y\cos y}$ is

Watch Video Solution

162. The solution of $\log\left(\frac{dy}{dx}\right) = ax + by$ is _____.

Watch Video Solution

163. if $y = y(x)$ and $\frac{2+\sin x}{y+1}\left(\frac{dy}{dx}\right) = -\cos x, y(0) = 1,$ then $y\left(\frac{\pi}{2}\right) =$ (a) $(b)(c)(d)\frac{1}{e}3(f)(g)(h)$ (i) (b) $(j)(k)(l)\frac{2}{m}3(n)(o)(p)$ (q) (c) $(r)(s) - (t)\frac{1}{u}3(v)(w)(x)$ (y) (d) 1

Watch Video Solution

164. The equation of the curves through the point (1, 0) and whose slope is $\frac{y-1}{x^2+x}$ is

Watch Video Solution

165. The solution of $\frac{dv}{dt}+\frac{k}{m}v=-g$ is

Watch Video Solution

166. The solution of the equation $\frac{dy}{dx}=\cos(x-y)$ is

Watch Video Solution

167. The solution of the equation $\left(x^2y+x^2\right)dx+y^2(x-1)dy=0$ is given by

Watch Video Solution

168. Solution of differential equation $dy - \sin x \sin y dx = 0$ is

Watch Video Solution

169. Solution of $\frac{dy}{dx} + 2xy = y$ is

Watch Video Solution

170. The general solution of the differential equation $\frac{dy}{dx} + \sin\left(\frac{x+y}{2}\right) = \sin\left(\frac{x-y}{2}\right)$ is

Watch Video Solution

171. The solution of $\frac{xdx + ydy}{xdy - ydx} = \sqrt{\frac{1 - x^2 - y^2}{x^2 + y^2}}$ is

Watch Video Solution

172. The curve for which the length of the normal is equal to the length of the radius vector is/are (a) circles (b) rectangular hyperbola (c) ellipses (d) straight lines

Watch Video Solution

173. f (x , y) = sin − 1 (x y) + tan − 1 (y x) is homogeneous function of degree:

Watch Video Solution

174. The graph of the function $y = f(x)$ passing through the point (0,1) and satisfying the differential equation $\frac{dy}{dx} + y\cos x = \cos x$ is such that (a) it is a differential function for all x E R. (b)it is continuous for all x E R. (c) it is periodic . (d) it is passing through(pi,1)

Watch Video Solution

175. The solution of $\frac{dy}{dx} = \frac{ax+h}{by+k}$ represent a parabola when (a) (a) $a = 0, b \neq 0$ (b)$a \neq 0, b \neq 0$ (c) $b = 0, a \neq 0$ (d) $a = 0, b \in R$

Watch Video Solution

176. The equation of the curve satisfying the differential equation $y_2\left(x^2+1\right) = 2xy_1$ passing through the point (0,1) and having slope of tangent at $x = 0$ as 3 (where y_2 and y_1 represent 2nd and 1st order derivative), then (a)$y = f(x)$ is a strictly increasing function (b)$y = f(x)$ is a non-monotonic function (c)$y = f(x))$ has a three distinct real roots (d)$y = f(x)$ has only one negative root.

Watch Video Solution

177. $y = ae^{-\frac{1}{x}} + b$ is a solution of $\frac{dy}{dx} = \frac{y}{x^2}$,then (a)$a \in R$ (b)$b = 0$ (c) $b = 1$ (d)a takes finite number of values

Watch Video Solution

178. For equation of the curve whose subnormal is constant, then (a) its eccentricity is 1 (b) its eccentricity is $\sqrt{2}$ (c) its axis is the x-axis (d)its axis is the y-axis.

Watch Video Solution

179. If f(x), g(x) be twice differentiable functions on [0,2] satisfying $f''(x) = g''(x)$,$f'(1) = 2g'(1) = 4$ and $f(2) = 3g(2) = 9$, then $f(x) - g(x)$ at x = 4 equals (A) 0 (B) 10 (C) 8 (D) 2

Watch Video Solution

180. The solution of the differential equation $(x^2y^2 - 1)dy + 2xy^3dx = 0$ is

Watch Video Solution

181. The solution of $\frac{x^2 dy}{dx} - xy = 1 + \cos\left(\frac{y}{x}\right)$ is

Watch Video Solution

182. Solve the equation $(x + y + 1)\left(\frac{dy}{dx}\right) = 1$

Watch Video Solution

183. Solve $x\left(\frac{dy}{dx}\right) = y(\log y - \log x + 1)$

Watch Video Solution

184. The slope of the tangent at (x, y) to a curve passing through $\left(1, \frac{\pi}{4}\right)$ is given by $\frac{y}{x} - \cos^2\left(\frac{y}{x}\right)$, then the equation of the curve is

Watch Video Solution

185. The solution of $(x^2 + xy)dy = (x^2 + y^2)dx$ is

Watch Video Solution

186. The solution of differential equation $yy' = x\left(\frac{y^2}{x^2} + \frac{f\left(\frac{y^2}{x^2}\right)}{f'\left(\frac{y^2}{x^2}\right)}\right)$ is

Watch Video Solution

187. The solution of $(x^2 + xy)dy = (x^2 + y^2)dx$ is (a) $(b)(c)\log x = \log((d)(e)x - y(f)) + (g)\frac{y}{h}x(i)(j) + c(k)$ (l) (m) $(n)(o)\log x = 2\log((p)(q)x - y(r)) + (s)\frac{y}{t}x(u)(v) + c(w)$ (x) (y) *[Math Processing Error]* (jj) (kk) None of these

Watch Video Solution

188. The solution of the differential equation $\left\{1+x\sqrt{(x^2+y^2)}\right\}dx+\left\{\sqrt{(x^2+y^2)}-1\right\}ydy=0$ is equal to

Watch Video Solution

189. The slope of the tangent at (x, y) to a curve passing through a point $(2, 1)$ is $\frac{x^2+y^2}{2xy}$, then the equation of the curve is

Watch Video Solution

190. If $x\frac{dy}{dx}=x^2+y-2, y(1)=1$, then $y(2)$ equals .....

Watch Video Solution

191. If $y=y(x)$ and it follows the relation $4xe^{xy}=y+5\sin^2 x$, then $y'(0)$ is equal to_____

Watch Video Solution

192. A right circular cone with radius R and height H contains a liquid which evaporates at a rate proportional to its surface area in contact with air (proportionality constant k is positive). Suppose that r(t) is the radius of the liquid cone at time t. The time after which the cone is empty is

Watch Video Solution

193. A curve C passes through (2,0) and the slope at (x, y) as $\frac{(x+1)^2+(y-3)}{x+1}$. Find the equation of the curve.

Watch Video Solution

194. The equation of motion is given by$s(t) = 2t^3 - 6t^2 + 6$ At what time, the velocity and accelerations are zero?

Watch Video Solution

195. Statement 1 : The differential equation of all circles in a plane must be of order 3. Statement 2 : There is only one circle passing through three non-collinear points.

Watch Video Solution

196. In which of the following differential equation degree is not defined?

(a) $\frac{d^2y}{dx^2} + 3\left(\frac{dy}{dx}\right)^2 = x\log\left(\frac{d^2y}{dx^2}\right)$ (b) $\left(\frac{d^2y}{dx^2}\right)^2 + \left(\frac{dy}{dx}\right)^2 = x\sin\left(\frac{d^2y}{dx^2}\right)$ (c) $x = \sin\left(\left(\frac{dy}{dx}\right) - 2y\right), |x| < 1$ (d) $x - 2y = \log\left(\frac{dy}{dx}\right)$

Watch Video Solution

197. Statement 1 : Degree of the differential equation $2x - 3y + 2 = \log\left(\frac{dy}{dx}\right)$ is not defined. Statement 2 : In the given differential equation, the power of highest order derivative when expressed as the polynomials of derivatives is called degree.

Watch Video Solution

198. Statement 1 : The differentia equation of the family of curves represented by$y = Ae^x$ is given by$\frac{dy}{dx} = y$ Statement 2 : $\frac{dy}{dx} = y$ is valid for every member of the given family.

Watch Video Solution

199. What is the order of the differential equation whose general solution is $y = c_1 \cos 2x + c_2 \sin^2 x + c_3 \cos^2 x + c_4 e^{2x} + c_5 e^{2x+c6}$?

Watch Video Solution

200. Statement 1 : Order of a differential equation represents the number of arbitrary constants in the general solution. Statement 2 : Degree of a differential equation represents the number of family of curves.

Watch Video Solution

201. Solve the differential equation $x\frac{dy}{dx} = x^2 + y$

Watch Video Solution

202. Let $f(x), x \geq 0,$ be a non-negative continuous function, and let $F(x) = \int_0^x f(t)dt, x \geq 0,$ if for some $c > 0, f(x) \leq cF(x)$ for all $x \geq 0,$ then show that $f(x) = 0$ for all $x \geq 0.$

Watch Video Solution

203. A particle moves so that the distance moved is according to the law $s(t) = \frac{t^3}{3} - t^2 + 3.$ At what time the velocity and acceleration are zero respectively?

Watch Video Solution

204. A curve C has the property that if the tangent drawn at any point P on C meets the co-ordinate axis at A and B , then P is the mid-point of AB. The curve passes through the point (1,1). Determine the equation of the curve.

Watch Video Solution

205. A country has a food deficit of 10%. Its population ear. Its annual food production every year is 4% more than that of the last year Assuming that the average food requirement per person remains constant, prove that the country will become self-sufficient in food after n years, where n is the smallest integer bigger than or equal to $\frac{\log_e 10 - \log_e 9}{(\log_e 1.04) - 0.03}$

Watch Video Solution

206. Integrating factor of the differential equation $\cos x \frac{dy}{dx} + y \sin x = 1$ is

Watch Video Solution

207. Solution of the equation $\cos^2 x\left(\frac{dy}{dx}\right) - (\tan 2x)y = \cos^4 x, when$ y(pi/6)=(3sqrt(3))/8` is

Watch Video Solution

208. If integrating factor of $x(1-x^2)dy + (2x^2y - y - ax^3)dx = 0$ is $e^{\int pdx}$, then P is equal to

Watch Video Solution

209. A function $y = f(x)$ satisfies $(x+1)f'(x) - 2(x^2+x)f(x) = \frac{e^x \hat{} 2}{(x+1)}, \forall x > -1.$ If $f(0) = 5,$ then $f(x)$ is

Watch Video Solution

210. The general solution of the differential equation, $y' + y\varphi'(x) - \varphi'(x)\varphi(x) = 0$, where $\varphi(x)$ is a known function, is

Watch Video Solution

211. The solution of $\frac{dy}{dx} = \frac{x^2 + y^2 + 1}{2xy}$ satisfying $y(1) = 1$ is

Watch Video Solution

212. The integrating factor of the differential equation $\frac{dy}{dx}(x(\log)x) + y = 2(\log)x$ is given by

Watch Video Solution

213. The solution of the differential equation $x\left(x^2 + 1\right)\left(\frac{dy}{dx}\right) = y\left(1 - x^2\right) + x^3 \log x$ is

Watch Video Solution

214. The solution of the differential equation $\frac{dy}{dx} = \frac{1}{xy[x^2 \sin y^2 + 1]}$ is

Watch Video Solution

215. The general solution of the equation $\frac{dy}{dx} = 1 + xy$ is

Watch Video Solution

216. A normal is drawn at a point $P(x, y)$ of a curve. It meets the x-axis at Q. If PQ has constant length k, then show that the differential equation describing such curves is $y\frac{dy}{dx} = \pm\sqrt{k^2 - y^2}$. Find the equation of such a curve passing through $(0, k)$.

Watch Video Solution

217. If the solution of the differential equation $\frac{dy}{dx} - y = 1 - e^{-x}$ and $y(0) = y_0$ has a finite value, when $x \to \infty$, then the value of $\left|\frac{2}{y_0}\right|$ is__

Watch Video Solution

218. Let $y = y(t)$ be a solution to the differential equation $y' + 2ty = t^2$, then $16(\lim)_{t\infty \to} \frac{y}{t}$ is_____

Watch Video Solution

219. If the dependent variable y is changed to z by the substitution $y = \tan z$ and the differential equation $\frac{d^2y}{dx^2} = 1 + \frac{2(1+y)}{1+y^2}\left(\frac{dy}{dx}\right)^2$ is changed to $\frac{d^2z}{dx^2} = \cos^2 z + k\left(\frac{dz}{dx}\right)^2$, then the value of k equal to_____

Watch Video Solution

220. If the independent variable x is changed to y, then the differential equation $x\frac{d^2y}{dx^2}+\left(\frac{dy}{dx}\right)^3-\frac{dy}{dx}=0$ is changed to $x\frac{d^2x}{dy^2}+\left(\frac{dx}{dy}\right)^2=k$ where k equals____

Watch Video Solution

221. If the solution of the differential equation $\frac{dy}{dx}=\frac{1}{x\cos y+\sin 2y}$ is $x=ce^{\sin y}-k(1+\sin y)$, then the value of k is_____

Watch Video Solution

222. Tangent is drawn at the point (x_i, y_i) on the curve $y=f(x)$, which intersects the x-axis at $(x_{i+1}, 0)$. Now, again a tangent is drawn at (x_{i+1}, y_{i+1}) on the curve which intersect the x-axis at $(x_{i+2}, 0)$ and the process is repeated n times, i.e. $i=1, 2, 3; n$. If $x_1, x_2, x_3, ; x_n$ from an arithmetic progression with common difference equal to $(\log)_2 e$ and

curve passes through $(0, 2)$. Now if curve passes through the point $(-2, k)$, then the value of k is____

Watch Video Solution

223. The curve passing through the point $(1, 1)$ satisfies the differential equation $\frac{dy}{dx} + \frac{\sqrt{(x^2-1)(y^2-1)}}{xy} = 0$. If the curve passes through the point $(\sqrt{2}, k)$, then the value of $[k]$ is (where [.] represents greatest integer function)_____

Watch Video Solution

224. If the eccentricity of the curve for which tangent at point P intersects the y-axis at M such that the point of tangency is equidistant from M and the origin is e, then the value of $5e^2$ is___

Watch Video Solution

225. The perpendicular from the origin to the tangent at any point on a curve is equal to the abscissa of the point of contact. Also curve passes through the point (1,1). Then the length of intercept of the curve on the x-axis is_____

Watch Video Solution

Examples

1. Find the order and degree of the following differential equations. i) $\frac{dy}{dx} + y = \frac{1}{\frac{dy}{dx}}$, ii) $e^{\frac{d^3y}{dx^3}} - x\frac{d^2y}{dx^2} + y = 0$, iii) $\sin^{-1}\left(\frac{dy}{dx}\right) = x + y$, iv) $\log_e\left(\frac{dy}{dx}\right) = ax + by$

v) $y\frac{d^2y}{dx^2} + x\left(\frac{dy}{dx}\right)^2 - 4y\frac{dy}{dx} = 0$

Watch Video Solution

2. Form the differential equation of family of lines concurrent at the origin.

Watch Video Solution

3. Form the differential equation of all circle touching the x-axis at the origin and centre on the y-axis.

Watch Video Solution

4. Form the differential equation of family of lines situated at a constant distance p from the origin.

Watch Video Solution

5. From the differential equation of the family of parabolas with focus at the origin and axis of symmetry along the x-axis. Find the order and

degree of the differential equation.

Watch Video Solution

6. The differential equation of all parabolas whose axis are parallel to the y-axis is (a) $(b)(c)(d)\frac{(e)(f)d^{(g)3(h)}(i)y}{j}\left((k)d(l)x^{(m)3(n)}(o)\right)(p)(q) = 0(r)$ (s) (b) $(t)(u)(v)\frac{(w)(x)d^{(y)2(z)}(aa)x}{bb}\left((cc)d(dd)y^{(ee)2(ff)}(gg)\right)(hh)(ii) = C(jj$ (kk) (c) *[Math Processing Error]* (ii) (d) *[Math Processing Error]* (ggg)

View Text Solution

7. From the differential equation of the family curves having equation $y = \left(\sin^{-1}x\right)^2 + A\cos^{-1}x + B.$

Watch Video Solution

8. What is the order of the differential equation whose general solution is

$y = c_1 \cos 2x + c_2 \sin^2 x + c_3 \cos^2 x + c_4 e^{2x} + c_5 e^{2x+c6}$?

Watch Video Solution

9. Find the particular solution of the differential equation

$(1 + e^{2x})dy + (1 + y^2)e^x dx = 0.$ Given that $y = 1$ when $x = 0.$

Watch Video Solution

10. Solve $\log\left(\frac{dy}{dx}\right) = 4x - 2y - 2$, given that $y = 1$ when $x = 1.$

Watch Video Solution

11. Solve the differential equation $xy\frac{dx}{ydx} = \frac{1 + y^2}{1 + x^2}(1 + x + x^2)$

Watch Video Solution

12. Solve the following differential equation: $\sqrt{1+x^2+y^2+x^2y^2}+xy\frac{dy}{dx}=0$

Watch Video Solution

13. Solve $\frac{d^2y}{dx^2}=\left(\frac{dy}{dx}\right)^2$

Watch Video Solution

14. Solve $\frac{dy}{dx}=(x+y)^2$

Watch Video Solution

15. Solve $\frac{dy}{dx}\sqrt{1+x+y}=x+y-1$

Watch Video Solution

16. Show that the given differential equation is homogeneous and solve each of them.

$$(x^2 + xy)dy = (x^2 + y^2)dx$$

Watch Video Solution

17. $xdy - ydx = \sqrt{x^2 + y^2}dx$

Watch Video Solution

18. Solve $x\sin\left(\frac{y}{x}\right)dy = \left(y\sin\left(\frac{y}{x}\right) - x\right)dx.$

Watch Video Solution

19. $\left(1 + \frac{e^x}{y}\right)dx + \frac{e^x}{y}\left(1 - \frac{x}{y}\right)dy = 0$

Watch Video Solution

20. Solve $xdy = \left(y + x\frac{f\left(\frac{y}{x}\right)}{f'\left(\frac{y}{x}\right)}\right)dx$

Watch Video Solution

21. Find the real value of m for which the substitution $y = u^m$ will transform the differential equation $2x^4y\frac{dy}{dx} + y^4 = 4x^6$ in to a homogeneous equation.

Watch Video Solution

22. Solve $\frac{dy}{dx} = \frac{x + 2y + 3}{2x + 3y + 4}$

Watch Video Solution

23. Solve:

$$xdy + ydx = \frac{xdy - ydx}{x^2 + y^2}$$

Watch Video Solution

24. Solve: $\left[(x+1)\frac{y}{x}+\sin y\right]dx+[x+\log_e x+x\cos y]dy=0$

Watch Video Solution

25. Solve: $(x\cos x-\sin x)dx=\frac{x}{y}\sin x dy$

Watch Video Solution

26. Solve: $y^4dx+2xy^3dy=\frac{ydx-xdy}{x^3y^3}$

Watch Video Solution

27. Solve:

$$\frac{dy}{dx}=\frac{yf'(x)-y^2}{f(x)}$$

Watch Video Solution

28. Solve the differential equation $ye^{\frac{x}{y}}dx = \left(xe^{\frac{x}{y}} + y^2\right)dy(y \neq 0)$.

Watch Video Solution

29. Solve $\frac{dy}{dx} = \frac{x - 2y + 5}{2x + y - 1}$

Watch Video Solution

30. Solve $\frac{x + y\frac{dy}{dx}}{y - x\frac{dy}{dx}} = x^2 + 2y^2 + \frac{y^4}{x^2}$

Watch Video Solution

31. Solve:

$$1\left(\frac{1}{y}\frac{\sin x}{y} - \frac{y}{x^2}\frac{\cos y}{x} + 1\right)dx + \left(\frac{1}{x}\frac{\cos y}{x} - \frac{x}{y^2}\frac{\sin y}{x} + \frac{1}{y^2}\right)dy = 0$$

View Text Solution

32. Solve $x^2\left(\frac{dy}{dx}\right)+y=1$

Watch Video Solution

33. Solve:

$ydx-xdy+\log xdx=0$

Watch Video Solution

34. Solve $\left(1+y+x^2y\right)dx+\left(x+x^3\right)dy=0$

Watch Video Solution

35. Solve : $\left(x+2y^3\right)\frac{dy}{dx}=y$

Watch Video Solution

36. Solve the differential equation: $\left(1+y^2\right)+\left(x-e^{\tan^{-1}y}\right)\frac{dy}{dx}=0$

Watch Video Solution

37. Let $u(x)$ and $v(x)$ satisfy the differential equation $\frac{du}{dx}+p(x)u=f(x)$ and $\frac{dv}{dx}+p(x)v=g(x)$ are continuous functions. If $u(x_1)$ for some x_1 and $f(x)>g(x)$ for all $x>x_1$, prove that any point (x,y), where $x>x_1$, does not satisfy the equations $y=u(x)$ and $y=v(x)$.

View Text Solution

38. Solve $\left(\frac{dy}{dx}\right)+\left(\frac{y}{x}\right)=y^3$

Watch Video Solution

39. Solve $\left(\frac{dy}{dx}\right)=e^{x-y}(e^x-e^y)$.

Watch Video Solution

40. Solve $(x-1)dy + ydx = x(x-1)y^{\frac{1}{3}}dx$.

Watch Video Solution

41. The solution of the differential equation, $e^x(x+1)dx + (ye^y - xe^x)dy = 0$ with initial condition f(0) = 0, is

Watch Video Solution

42. The slope of a curve, passing through (3,4) at any point is the reciprocal of twice the ordinate of that point. Show that it is parabola.

Watch Video Solution

43. Find the equation of a curve passing through the point $(0, 2)$, given that the sum of the coordinates of any point on the curve exceeds the magnitude of the slope of the tangent to the curve at that point by 5.

Watch Video Solution

44. Find the equation of the curve passing through (2,1) which has constant sub-tangent.

Watch Video Solution

45. If length of tangent at any point on th curve $y = f(x)$ intercepted between the point and the x-axis is of length 1. Find the equation of the curve.

Watch Video Solution

46. Find the equation of a curve passing through the point (1.1) if the perpendicular distance of the origin from the normal at any point P(x, y) of the curve is equal to the distance of P from the x-axis.

View Text Solution

47. Find the equation of the curve such that the portion of the x-axis cut off between the origin and the tangent art a point is twice the abscissa and which passes through the point (1,2).

View Text Solution

48. Find the equation of the curve passing through the point, (5,4) if the sum of reciprocal of the intercepts of the normal drawn at any point P(x,y) on it is 1.

View Text Solution

49. Find the equation of the curve passing through the origin if the middle point of the segment of its normal from any point of the curve to the x-axis lies on the parabola $2y^2 = x$

Watch Video Solution

50. Find the equation of family of curves which intersect the family of curves xy=c at an angle 45°.

View Text Solution

51. Find the orthogonal trajectory of $y^2 = 4ax$ (a being the parameter).

Watch Video Solution

52. The population of a certain is known to increase at a rate proportional to the number of people presently living in the country. If after two years

the population has doubled, and after three years the population is 20,000 estimates the number of people initially living in the country.

View Text Solution

53. What constant interest rate is required if an initial deposit placed into an account accrues interest compounded continuously is to double its value in six years? $(\ln|x| = 0.6930)$

Watch Video Solution

54. Suppose that a mothball loses volume by evaporation at a rate proportional to its instantaneous area. If the diameter of the ball decreases from 2cm to 1cm in 3 months, how long will it take until the ball has practically gone?

View Text Solution

55. A body at a temperature of $50^0 F$ is placed outdoors where the temperature is $100^0 F$. If the rate of change of the temperature of a body is proportional to the temperature difference between the body and its surrounding medium. If after 5 min the temperature of the body is $60^0 F$, find (a) how long it will take the body to reach a temperature of 75 ˆ 0 F and (b) the temperature of the body after 20 min.

Watch Video Solution

56. Find the time required for a cylindrical tank of radius r and height H to empty through a round hole of area a at the bottom. The flow through the hole is according to the law $v(t) = k\sqrt{2gh(t)}$, where $v(t)$ and $h(t)$, are respectively, the velocity of flow through the hole and the height of the water level above the hole at time $t,$ and g is the acceleration due to gravity.

View Text Solution

57. A country has a food deficit of 10%. Its population grows continuously at a rate of 3% per year. Its annual food production every year is 4% more than that of the last year. Assuming that the average food requirement per person remains constant, prove that the country will become self-sufficient in food after n years, where n is the smallest integer bigger than or equal to $\dfrac{\ln 10 - \ln 9}{\ln(1.04) - 0.03}$

View Text Solution

58. A hemi-spherical tank of radius 2 m is initially full of water and has an outlet of $12cm^2$ cross-sectional area at the bottom. The outlet is opened at some instant. The flow through the outlet is according to the law $v(t) = \sqrt{0.62gh(t)}$, where $v(t)$ and $h(t)$ are, respectively, the velocity of the flow through the outlet and the height of water level above the outlet and the height of water level above the outlet at time t, and g is the acceleration due to gravity. Find the time it takes to empty the tank.

View Text Solution

59. Solve $\dfrac{x + y\frac{dy}{dx}}{y - x\frac{dy}{dx}} = x^2 + 2y^2 + \dfrac{y^4}{x^2}$

Watch Video Solution

60. Show that the given differential equation is homogeneous and solve each of them.

$$\left\{x\cos\left(\frac{y}{x}\right) + y\sin\left(\frac{y}{x}\right)\right\}ydx = \left\{y\sin\left(\frac{y}{x}\right) - x\cos\left(\frac{y}{x}\right)\right\}xdy$$

Watch Video Solution

61. Solve $\dfrac{dy}{dx} = \dfrac{(x+y)^2}{(x+2)(y-2)}$

Watch Video Solution

62. Solve $y\left(\dfrac{dy}{dx}\right)^2$

View Text Solution

63. If $y + \frac{d}{dx}(xy) = x(\sin x + \log x), f \in dy(x)$.

Watch Video Solution

64. If $\int_a^x ty(t)dt = x^2 + y(x),$ then find $y(x)$

Watch Video Solution

65. about to only mathematics

Watch Video Solution

66. Solve $\frac{dy}{dx} = \frac{s \in}{\sin 2y - x \cos y}$

Watch Video Solution

67. Solve:

$\frac{dy}{dx}+\frac{3y}{x}=g(x)$, where g(x) = $\begin{cases} 1 & \text{if } 0 \leq x \leq 1 \\ \frac{1}{x} & \text{if } x > 1 \end{cases}$

$y\left(\frac{1}{2}\right)=\frac{1}{8}$ and y(x) is continous on $[0, \infty]$.

View Text Solution

68. Solve: $(x\cos y - y\sin y)dy + (x\sin y + y\cos y)dx = 0$

View Text Solution

69. If y_1 and y_2 are the solution of the differential equation $\frac{dy}{dx}+Py=Q$, where P and Q are functions of x alone and $y_2 = y_1 z$, then prove that $z = 1 + \cdot e^{-f\frac{Q}{y_1}dx}$, where c is an arbitrary constant.

Watch Video Solution

70. If y_1 and y_2 are two solutions to the differential equation $\frac{dy}{dx} + P(x)y = Q(x)$. Then prove that $y = y_1 + c(y_1 - y_2)$ is the general solution to the equation where c is any constant.

Watch Video Solution

71. Let $f(x), x \geq 0,$ be a non-negative continuous function, and let $f(x) = \int_0^x f(t)dt, x \geq 0,$ if for some $c > 0, f(x) \leq cF(x)$ for all $x \geq 0,$ then show that $f(x) = 0$ for all $x \geq 0.$

Watch Video Solution

72. Find a pair of curves such that (a) the tangents drawn at points with equal abscissas intersect on the y-axis. (b) the normal drawn at points with equal abscissas intersect on the x-axis. (c) one curve passes through (1,1) and other passes through (2, 3).

Watch Video Solution

73. Given two curves: $y = f(x)$ passing through the point $(0, 1)$ and $g(x) = \int_{-\infty}^{x} f(t)dt$ passing through the point $\left(0, \frac{1}{n}\right)$. The tangents drawn to both the curves at the points with equal abscissas intersect on the x-axis. Find the curve $y = f(x)$.

Watch Video Solution

74. A cyclist moving on a level road at 4 m/s stops pedalling and lets the wheels come to rest. The retardation of the cycle has two components: a constant 0.08 m/s^2 due to friction in the working parts and a resistance of $0.02v^2/m$, where v is speed in meters per second. What distance is traversed by the cycle before it comes to rest? (consider 1n 5=1.61).

Watch Video Solution

75. The force of resistance encountered by water on a motor boat of mass m going in still water with velocity v is proportional to the velocity v. At $t = 0$ when its velocity is v_0, then engine shuts off. Find an expression

for the position of motor boat at time t and also the distance travelled by the boat before it comes to rest. Take the proportionality constant as $k > 0$.

Watch Video Solution

76. A and B are two separate reservoirs of water. Capacity of reservoir A is double the capacity of reservoir B. Both the reservoirs are filled completely with water, their inlets are closed and then the water is released simultaneously from both the reservoirs. The rate of flow of water out of each reservoir at any instant of time is proportional to the quantity of water in the reservoir at the time. One hour after the water is released, the quantity of water is reservoir A is $1\frac{1}{2}$ times the quantity of water in reservoir B. After how many hours do both the reservoirs have the same quantity of water?

Watch Video Solution

Exercise 10.1

1. Find the order and degree (if defined) of the following differential equations:

$$\frac{d^2y}{dx^2} = \left\{1 + \left(\frac{dy}{dx}\right)^4\right\}^{5/3}$$

View Text Solution

2. Find the order and degree (if defined) of the equation:

$$\frac{d^3y}{dx^3} = x\ln\left(\frac{dy}{dx}\right)$$

Watch Video Solution

3. $\left(\frac{d^4y}{dx^4}\right)^3 + 3\left(\frac{d^2y}{dx^2}\right)^6 + \sin x = 2\cos x$

View Text Solution

4. Determine its order, degree (if exists)

$$\left(\frac{d^3y}{dx^3}\right)^{\frac{2}{3}} - 3\frac{d^2y}{dx^2} + 5\frac{dy}{dx} + 4 = 0$$

Watch Video Solution

5. Find the order and degree (if defined) of the equation:

$$a = \frac{1\left[1 + \left(\frac{dy}{dx}\right)^2\right]^{\frac{3}{2}}}{\frac{d^2y}{dx^2}},$$ where a is constant

Watch Video Solution

6. For each of the differential equations given below, indicate its order and degree (if defined).

$$\frac{d^4y}{dx^4} - \sin\left(\frac{d^3y}{dx^3}\right) = 0$$

Watch Video Solution

Exercise 10.2

1. The differential equation of the family of all non-horizontal lines in a plane is

Watch Video Solution

2. Find the differential equation of the family of circles with their centre at the origin.

Watch Video Solution

3. Find the differential equation of all parabolas whose axes are parallel to the x-axis an having latus rectum a.

Watch Video Solution

4. Find the differential equation of the family of curves $y = Ae^{2x} + Be^{-2x}$, where A and B are arbitrary constants.

Watch Video Solution

5. Find the degree of the differential equation satisfying the relation $\sqrt{1+x^2} + \sqrt{1+y^2} = \lambda\left(x\sqrt{1+y^2} - y\sqrt{1+x^2}\right)$

Watch Video Solution

6. Find the differential equation whose general solution is given by $y = (c_1 + c_2)\cos(x + c_3) - c_4 e^{x+c}$, where c_1, c_2, c_3, c_4, c_5 are arbitary constants.

Watch Video Solution

Exercise 10.3

1. Solve $e^{\frac{dy}{dx}} = x + 1,$ given that when $x = 0, y = 3.$

Watch Video Solution

2. Solve $(x - y^2 x)dx = (y - x^2 y)dy.$

Watch Video Solution

3. The solution of $\sec^2 x \tan y dx + \sec^2 y \tan x dy = 0$ is

Watch Video Solution

4. $e^x \tan y dx + (1 - e^x)\sec^2 y dy = 0$

Watch Video Solution

5. Solve the following differential equations: $\frac{dy}{dx} = 1 + x + y + xy$ (ii) $y - x\frac{dy}{dx} = a\left(y^2 + \frac{dy}{dx}\right)$

Watch Video Solution

6. Find a particular solution of the differential equation $(x - y)(dx + dy) = dx - dy$. Given that $y = -1$, when $x = 0$.

Watch Video Solution

7. Solve $\frac{dy}{dx} + yf'(x) = f(x)f'(x)$, where $f(x)$ is a given integrable function of x.

Watch Video Solution

8. Solve $\frac{dy}{dx} = \cos(x + y) - \sin(x + y)$.

Watch Video Solution

9. If a function 'f' satisfies the relation $f(x)f''(x) - f(x)f'(x) - f'(x)^2 = 0 \forall x \in R$ and $f(0) = 1 = f'(0)$. Then find $f(x)$.

Watch Video Solution

Exercise 10.4

1. Solve the following differential equation: $x\frac{dy}{dx} - y = 2\sqrt{y^2 - x^2}$

Watch Video Solution

2. Solve $\left[2\sqrt{xy} - x\right]dy + ydx = 0$

Watch Video Solution

3. Solve $x\left(\frac{dy}{dx}\right) = y(\log y - \log x + 1)$

Watch Video Solution

4. $\left[x\sin^2\left(\frac{y}{x}\right) - y\right]dx + xdy = 0, y = \frac{\pi}{4}$ when x = 1

Watch Video Solution

5. Show that the differential equation $y^3dy - \left(x + y^2\right)dx = 0$ can be reduced to a homogenous equation.

Watch Video Solution

6. Solve $\frac{dy}{dx} = \frac{2x - y + 1}{x + 2y - 3}$

Watch Video Solution

Exercise 10.5

1. The solution of $ydx - xdy + 3x^2y^2e^{x^3}$ dx = 0 is

Watch Video Solution

2. $\frac{dy}{dx} = \frac{2xy}{x^2 - 1 - 2y}$

Watch Video Solution

3. The solution of the differential equation $ydx + \left(x + x^2y\right)dy = 0$ is

Watch Video Solution

4. The solution of the differential equation $\left(xy^4 + y\right)dx - xdy = 0,$ is

Watch Video Solution

5. $y(x^2y + e^x)dx - e^x dy = 0$

Watch Video Solution

6. $\frac{dy}{dx} = -\frac{y + \sin x}{x}$ satisfying condition $y(0) = 1$

Watch Video Solution

7. $y(xy + 1)dx + x(1 + xy + x^2y^2)dy = 0$

Watch Video Solution

Exercise 10.6

1. The integrating factor of the fifferential equation $(1 - y^2)\frac{dy}{dx} + yx = ay(-1 < y' < 1)$ is

Watch Video Solution

2. Solve $\frac{dy}{dx} + y\cot x = \sin x$

Watch Video Solution

3. Solve the equation $(x + y + 1)\left(\frac{dy}{dx}\right) = 1$

Watch Video Solution

4. Solve $\left(1 - x^2\right)\frac{dy}{dx} + 2xy = x\sqrt{1 - x^2}$

Watch Video Solution

5. Solve the equation $\frac{dy}{dx} = \frac{y}{2y1ny + y - x}$

Watch Video Solution

6. Solve the equation $ydx + \left(x - y^2\right)dy = 0$

Watch Video Solution

7. Find the equation of a curve passing through $(0, 1)$ and having gradient $\frac{-\left(y + y^3\right)}{1 + x + xy} at(x, y)$

Watch Video Solution

Exercise 10.7

1. Solve the equation $\frac{dy}{dx} + \frac{1}{x} = \frac{e^y}{x^2}$

Watch Video Solution

2. Solve the equation $\frac{dy}{dx} = + x \sin 2y = x^3 \cos^2 y$

Watch Video Solution

3. Solve the equation $\frac{dy}{dx} + \frac{xy}{(1-x^2)} x\sqrt{y}$

Watch Video Solution

4. Solve the equation $\frac{dy}{dx} + \left(2x\tan^{-1}y - x^3\right)\left(1+y^2\right) = 0$

Watch Video Solution

5. $\frac{dy}{dx} - \frac{\tan x}{1+x} = (1+x)e^x \sec y$

Watch Video Solution

Exercise 10.8

1. Find the equation of the curve in which the subnormal varies as the square of the ordinate.

Watch Video Solution

2. The curve for which the length of the normal is equal to the length of the radius vector is/are (a) circles (b) rectangular hyperbola (c) ellipses (d) straight lines

Watch Video Solution

3. Find the curve for which the perpendicular from the foot of the ordinate to the tangent is of constant length.

Watch Video Solution

4. A curve $y = f(x)$ passes through the origin. Through any point (x, y) on the curve, lines are drawn parallel to the co-ordinate axes. If the curve divides the area formed by these lines and co-ordinates axes in the ratio $m : n$, find the curve.

Watch Video Solution

Watch Video Solution

5. A normal is drawn at a point $P(x, y)$ of a curve. It meets the x-axis at Q. If PQ has constant length k, then show that the differential equation describing such curves is $y\frac{dy}{dx} = \pm\sqrt{k^2 - y^2}$. Find the equation of such a curve passing through $(0, k)$.

Watch Video Solution

6. Find the orthogonal trajectories of family of curves $x^2 + y^2 = cx$

Watch Video Solution

7. A curve C has the property that if the tangent drawn at any point P on C meets the co-ordinate axis at A and B , then P is the mid-point of AB. The curve passes through the point (1,1). Determine the equation of the curve.

Watch Video Solution

Exercise 10.9

1. A person places Rs 500 in an account that interest compounded continuously. Assuming no additional deposits or withdrawals, how much will be in the account after seven years if the interest rate isa constant 8.5 percent for the first four year and a constant 9.25 percent for the last three years

View Text Solution

2. Find the time required for a cylindrical tank of radius 2.5 m and height 3 m to empty through a round hole of 2.5 cm with a velocity $2.5\sqrt{h}$ m/s, h being the depth of the water in the tank.

Watch Video Solution

3. If the population of country double in 50 years, in how many years will it triple under the assumption that the rate of increase is proportional to the number of inhabitants.

Watch Video Solution

4. The rate at which a substance cools in moving air is proportional to the difference between the temperatures of the substance and that of the air. If the temperature of the air is 290 K and the substance cools from 370 K to 330 K in 10 min, when will the temperature be 295 K?

Watch Video Solution

5. about to only mathematics

Watch Video Solution

Exercise (Single)

1. The degree of the differential equation satisfying

$\sqrt{1-x^2}+\sqrt{1-y^2}=a(x-y)$, is

A. 1

B. 2

C. 3

D. None of these

Answer: A

View Text Solution

2. Number of values of $m \in N$ for which $y=e^{mx}$ is a solution of the differential equation $\frac{d^3y}{dx^3}-3\frac{d^2y}{dx^2}-4\frac{dy}{dx}+12y=0$ (a) 0 (b) 1 (c) 2 (d) More than 2

A. 0

B. 1

C. 2

D. More than 2

Answer: C

Watch Video Solution

3. The order of differential equation of family of circles passing through intersection of $3x + 4y - 7 = 0$ and $S = -x^2 + y^2 - 2x + 1 = 0$ is

A. 1

B. 2

C. 3

D. 4

Answer: A

View Text Solution

4. The differential equation of the family of all non-horizontal lines in a plane is

A. $\frac{d^2y}{dx^2}$

B. $\frac{d^2x}{dy^2} = 0$

C. $\frac{dy}{dx} = 0$

D. $\frac{dx}{dy} = 0$

Answer: B

Watch Video Solution

5. The differential equation of the family of curves $y = e^x(A\cos x + B\sin x)$, where A and B are arbitrary constants is (a) $(b)(c)(d)\frac{(e)(f)d^{(g)2(h)}(i)y}{j}\Big((k)d(l)x^{(m)2(n)}(o)\Big)(p)(q) - 2(r)\frac{(s)dy}{t}((u$ (y) (z) *[Math Processing Error]* (xx) (yy) *[Math Processing Error]* (eeee) (ffff) *[Math Processing Error]* (ddddd)

A. $\frac{d^2y}{dx^2} - 2\frac{dy}{dx} + 2y = 0$

B. $\frac{d^2y}{dx^2} + 2\frac{dy}{dx} - 2y = 0$

C. $\frac{d^2y}{dx^2} + \left(\frac{dy}{dx}\right)^2 + y = 0$

D. $\frac{d^2y}{dx^2} - 7\frac{dy}{dx} + 2y = 0$

Answer: A

Watch Video Solution

6. Differential equation of the family of circles touching the line $y = 2$ at

$(0, 2)$ is (a)

$(b)(c)(d)x^{(e)2(f)}(g) + (h)(i)((j)(k)y - 2(l))^{(m)2(n)}(o) + (p)\frac{(q)dy}{r}((s)$

(z) (aa) *[Math Processing Error]* (uu) (vv)

$(ww)(\ \times\ )(yy)x^{(zz)2(aaa)}(bbb) + (ccc)(ddd)((eee)(fff)y - 2(ggg))^{(hhh)2}$

$- 2(vvv)\Big) = 0(www)$

(xxx) (yyy) None of these

A. $x^2 + (y-2)^2 + \frac{dy}{dx}(y-2) = 0$

B. $x^2 + (y-2)\left(2 - 2x\frac{dx}{dy} - y\right) = 0$

C. $x^2 + (y-2)^2 + \left(\frac{dx}{dy} + y - 2\right)(y-2) = 0$

D. None of these

Answer: B

Watch Video Solution

7. The order and degree of the differential equation of all tangent lines to the parabola $y = x^2$ is (a) 1,2 (b) 2,3 (c) 2,1 (d) 1,1

A. 1,2

B. 2,3

C. 2,1

D. 1,1

Answer: A

Watch Video Solution

8. The differential equation for the family of curve $x^2 + y^2 - 2ay = 0$, where a is an arbitrary constant, is (a) $(b)(c)2\Big((d)(e)(f)x^{(g)2(h)}(i) - (j)y^{(k)2(l)}(m)(n)\Big)(o)y^{(p)\ '(q)}(r) = xy($ (t) (u) $(v)(w)2\Big((x)(y)(z)x^{(aa)2(bb)}(cc) + (dd)y^{(ee)2(ff)}(gg)(hh)\Big)(ii)y^{(jj)\ '(kk)}$ (nn) (oo) *[Math Processing Error]* (hhh) (iii) $(jjj)(kkk)\Big((lll)(mmm)\Big(\bigcap\Big)x^{(ooo)2(ppp)}(qqq) + (rrr)y^{(sss)2(ttt)}(uuu)($ (bbbb)

A. $2\left(x^2 - y^2\right)y' = xy$

B. $2\left(x^2 + y^2\right)y' = xy$

C. $\left(x^2 - y^2\right)y' = 2xy$

D. $\left(x^2 + y^2\right)y' = 2xy$

Answer: C

Watch Video Solution

9. The differential equation whose general solution is given by $y = c_1 \cos(x + c_2) - c_3 e^{(-x+c4)} + (c_5 \sin x)$, where c_1, c_2, c_3, c_4, c_5 are arbitrary constants, is

Watch Video Solution

10. If $y = \frac{x}{In|cx|}$ (where c is an arbitary constant) is the general solution of the differential equation $\frac{dy}{dx} = \frac{y}{x} + \phi\left(\frac{x}{y}\right)$ then function $\phi\left(\frac{x}{y}\right)$ is:

A. x^2 / y^2

B. $-x^2 / y^2$

C. y^2 / x^2

D. $-y^2 / x^2$

Answer: D

Watch Video Solution

11. The differential equation of the curve $\frac{x}{c-1}+\frac{y}{c+1}=1$ is (a) *[Math Processing Error]* (cc) (dd)

$$(ee)(ff)\left((gg)(hh)(ii)\frac{(jj)dy}{kk}((ll)dx)(mm)(\cap)+1(oo)\right)\left((pp)(qq)y-x\right.$$

(fff) (ggg)

$$(hhh)(iii)\left((jjj)(kkk)(lll)\frac{(mmm)dy}{nnn}((ooo)dx)(ppp)(qqq)+1(rrr)\right)\left((ss\right.$$

$$=2(bbbb)\frac{(cccc)dy}{dddd}((eeee)dx)(ffff)(gggg)(hhhh)$$

(iiii)

A. $\frac{dy}{dx}-1\left(y+x\frac{dy}{dx}\right)=2\frac{dy}{dx}$

B. $\left(\frac{dy}{dx}+1\right)\left(y-x\frac{dy}{dx}\right)=\frac{dy}{dx}$

C. $\left(\frac{dy}{dx}+1\right)\left(y-x\frac{dy}{dx}\right)=2\frac{dy}{dx}$

D. y^2/x^2

Answer: C

Watch Video Solution

12. if $y = y(x)$ and $\frac{2+\sin x}{y+1}\left(\frac{dy}{dx}\right) = -\cos x, y(0) = 1,$ then $y\left(\frac{\pi}{2}\right) =$ (a) $(b)(c)(d)\frac{1}{e}3(f)(g)(h)$ (i) (b) $(j)(k)(l)\frac{2}{m}3(n)(o)(p)$ (q) (c) $(r)(s) - (t)\frac{1}{u}3(v)(w)(x)$ (y) (d) 1

A. $1/3$

B. $2/3$

C. $-1/3$

D. 1

Answer: A

Watch Video Solution

13. Find the equation of the curve whose slope is $\frac{y-1}{x^2+x}$ and which passes through the point (1,0).

A. $(y-1)(x+1) + 2x = 0$

B. $2x(y-1) + x + 1 = 0$

C. $x(y-1)(x+1)+2=0$

D. None of these

Answer: A

Watch Video Solution

14. The solution of the equation $\frac{dy}{dx}=\left(x\frac{2\log x+1}{\sin y+y\cos y}\right.$ is (a) $(b)(c)y\sin y=(d)x^{(e)2(f)}(g)\log x+(h)\frac{(i)(j)x^{(k)2(l)}(m)}{n}2(o)(p)+c(q)$ (r) (s) $(t)(u)y\cos y=(v)x^{(w)2(x)}(y)(\log x+1)+c(z)$ (aa) (bb) $(cc)(dd)y\cos y=(ee)x^{(ff)2(gg)}(hh)\log x+(ii)\frac{(jj)(kk)x^{(ll)2(mm)}(nn)}{oo}2$ (ss) (tt) $(uu)(\vee)y\sin y=(ww)x^{(xx)2(yy)}(zz)\log x+c(aaa)$ (bbb)

A. $y\sin y=x^2\log x+\frac{x^2}{2}+c$

B. $y\cos y=x^2(\log x+1)+c$

C. $y\cos y=x^2\log x+\frac{x^2}{2}+c$

D. $y\sin y=x^2\log x+c$

Answer: D

Watch Video Solution

15. The solution of the equation $(x^2y + x^2)dx + y^2(x-1)dy = 0$ is given by (a) $(b)(c)(d)x^{(e)2(f)}(g) + (h)y^{(i)2(j)}(k) + 2((l)(m)x - y(n)) + 21n(o)\frac{(p)(}{}$ (aa) (bb) $(cc)(dd)(ee)x^{(ff)2(gg)}(hh) + (ii)y^{(jj)2(kk)}(ll) + 2((mm)(\cap)x - y(\infty))$ (bbb) (ccc) $(ddd)(eee)(fff)x^{(ggg)2(hhh)}(iii) + (jjj)y^{(kkk)2(lll)}(mmm) + 2((nnn)(\circ$ $= 0(bbbb)$ (cccc) (dddd) None of these

A. $x^2 + y^2 + 2(x-y) + 2\ln\frac{(x-1)(y+1)}{c} = 0$

B. $x^2 + y^2 + 2(x-y) + \ln\frac{(x-1)(y+1)}{c} = 0$

C. $x^2 + y^2 + 2(x-y) - 2\ln\frac{(x-1)(y+1)}{c} = 0$

D. None of these

Answer: A

Watch Video Solution

16. Solve the following differential equations

$$\frac{dy}{dx} = \sin x \cdot \sin y$$

Watch Video Solution

17. The solution of $\frac{dv}{dt} + \frac{k}{m}v = -g$ is (a) $(b)(c)v = c(d)e^{(e)(f)(g)\frac{k}{h}g(i)(j)t(k)}(l) - (m)\frac{(n)mg}{o}k(p)(q)(r)$ (s) (b) *[Math Processing Error]* (kk) (c) $(d)(e)v(f)e^{(g)(h)(i)\frac{k}{j}m(k)(l)t(m)}(n) = c - (o)\frac{(p)mg}{q}k(r)(s)(t)$ (u) (d) *[Math Processing Error]* (mm)

A. $v = ce^{-\frac{k}{m}t} - \frac{mg}{k}$

B. $v = c - \frac{mg}{k}e^{-\frac{k}{m}t}$

C. $ve^{-\frac{k}{m}t} = c - \frac{mg}{k}$

D. $ve^{\frac{k}{m}t} = c - \frac{mg}{k}$

Answer: A

Watch Video Solution

18. The general solution of the differential equation $\frac{dy}{dx} + \frac{\sin(x+y)}{2} = \frac{\sin(x-y)}{2}$ is (a) $(b)(c)\log\tan\left((d)(e)(f)\frac{y}{g}2(h)(i)(j)\right) = c - 2\sin x(k)$ (l) (m) *[Math Processing Error]* (ee) (ff) *[Math Processing Error]* (uu) (vv) $(ww)(\times)\log\tan\left((yy)(zz)(aaa)\frac{y}{bbb}4(ccc)(ddd) + (eee)\frac{\pi}{fff}4(ggg)(hhh)\right.$ (rrr)

A. $\log\tan\left(\frac{y}{2}\right) = c - 2\sin x$

B. $\log\tan\left(\frac{y}{2}\right) = c - 2\sin\left(\frac{x}{2}\right)$

C. $\log\tan\left(\frac{y}{2} + \frac{\pi}{4}\right) = c - 2\sin x$

D. $\log\tan\left(\frac{y}{4} + \frac{\pi}{4}\right) = c - 2\sin\left(\frac{x}{2}\right)$

Answer: B

Watch Video Solution

19. if $y + x\frac{dy}{dx} = x\frac{\phi(xy)}{\phi'(xy)}$ then $\phi(xy)$ is

Watch Video Solution

20. Find the solution of differential equation

$$x^2 = 1 + \left(\frac{x}{y}\right)^{-1}\frac{dy}{dx} + \frac{\left(\frac{x}{y}\right)^{-2}\left(\frac{dy}{dx}\right)^2}{2!} + \ldots\ldots$$

Watch Video Solution

21. The solution of the differential equation

$$\frac{x + \frac{x^3}{3!} + \frac{x^5}{5!} +}{1 + \frac{x^2}{2!} + \frac{x^4}{4!} +} = \frac{dx - dy}{dx + dy} is$$ (a)

$(b)(c)2y(d)e^{(e)(f)2x(g)}(h) = C(i)e^{(j)(k)2x(l)}(m) + 1(n)$ (o) (p)

$(q)(r)2y(s)e^{(t)(u)2x(v)}(w) = C(x)e^{(y)(z)2x(aa)}(bb) - 1(cc)$ (dd) (ee)

$(ff)(gg)y(hh)e^{(ii)(jj)2x(kk)}(ll) = C(mm)e^{(nn)(\infty)2x(pp)}(qq) + 2(rr)$

(ss) (d) None of these

A. $2ye^{2x} = Ce^{2x} + 1$

B. $2ye^{2x} = Ce^{2x} - 1$

C. $ye^{2x} = Ce^{2x} + 2$

D. None of these

Answer: B

Watch Video Solution

22. The solution of the differential equation $x = 1 + xy\frac{dy}{dx} + \frac{x^2y^2}{2!}\left(\frac{dy}{d}\right)^2 + \frac{x^3y^3}{3!}\left(\frac{dy}{dx}\right)^3 + is$ (a) $(b)(c)y = 1n((d)x(e)) + c(f)$ (g) (b) $(h)(i)(j)y^{(k)2(l)}(m) = (n)(o)((p)(q)1nx(r))^{(s)2(t)}(u) + c(v)$ (w) (c) $(d)(e)y = \log x + xy(f)$ (g) (d) $(h)(i)xy = (j)x^{(k)y(l)}(m) + c(n)$ (o)

A. $y = \ln(x) + C$

B. $y^2 = (\ln\ x)^2 + c$

C. $y = \log x + xy$

D. $xy = x^y + c$

Answer: B

Watch Video Solution

23. A curve passing through $(2, 3)$ and satisfying the differential equation $\int_0^x ty(t)dt = x^2y(x), (x > 0)$ is (a) $(b)(c)(d)x^{(e)2(f)}(g) + (h)y^{(i)2(j)}(k) = 13(l)$ (m) (b) $(n)(o)(p)y^{(q)2(r)}(s) = (t)\frac{9}{u}2(v)(w)x(x)$ (y) (c) $(d)(e)(f)\frac{(g)(h)x^{(i)2(j)}(k)}{l}8(m)(n) + (o)\frac{(p)(q)y^{(r)2(s)}(t)}{u}((v)18)(w)(x)$ (z) (d) *[Math Processing Error]* (dd)

A. $x^2 + y^2 = 13$

B. $y^2 = \frac{9}{2}x$

C. $\frac{x^2}{8} + \frac{y^2}{18} = 1$

D. $xy = 6$

Answer: D

Watch Video Solution

24. The solution of the differential equation $\frac{d^2y}{dx^2} = \sin 3x + e^x + x^2$ when $y_1(0) = 1$ and $y(0) = 0$ is

A. $y = \frac{-\sin 3x}{9} + e^x + \frac{x^4}{12} + \frac{1}{3}x - 1$

B. $y = \frac{-\sin 3x}{9} + e^x + \frac{x^4}{12} + \frac{1}{3}x$

C. $y = \frac{-\cos 3x}{3} + e^x + \frac{x^4}{12} + \frac{1}{3}x + 1$

D. None of these

Answer: A

Watch Video Solution

25. Find the solution of the differential equation $y'y^{'''} = 3(y^{''})^2$ is

Watch Video Solution

26. The solution of the differential equation $y^{'''} - 8y^{''} = 0,$ where $y(0) = \frac{1}{8}, y'(0) = 0, y^{''}(0) = 1$, is

Watch Video Solution

27. The slope of the tangent at (x, y) to a curve passing through $\left(1, \frac{\pi}{4}\right)$ is given by $\frac{y}{x} - \cos^2\left(\frac{y}{x}\right),$ then the equation of the curve is (a) $(b)(c)y = (d)(e)\tan^{(f)(g)-1(h)}(i)\left((j)(k)\log\left((l)(m)(n)\frac{e}{o}x(p)(q)(r)\right)(s)\right.$ (u) (v) *[Math Processing Error]* (pp) (qq) *[Math Processing Error]* (kkk) (d) none of these

A. $y = \tan^{-1}\log\left(\frac{e}{x}\right)$

B. $y = x\tan^{-1}\log\left(\frac{x}{e}\right)$

C. $y = x\tan^{-1}\log\left(\frac{e}{x}\right)$

D. None of these

Answer: C

Watch Video Solution

28. Solve $x\left(\frac{dy}{dx}\right) = y(\log y - \log x + 1)$

A. $\frac{\log x}{y} = cy$

B. $\frac{\log y}{x} = cy$

C. $\frac{\log y}{x} = cx$

D. None of these

Answer: C

Watch Video Solution

29. The solution of differential equation $xy' = x\left(\frac{y^2}{x^2} + \frac{f\left(\frac{y^2}{x^2}\right)}{f'\left(\frac{y^2}{x^2}\right)}\right)$ is

(a)

$(b)(c)f\left((d)(e)(f)\frac{(g)(h)y^{(i)2(j)}(k)}{l}\left((m)(n)x^{(o)2(p)}(q)\right)(r)(s)(t)\right) = c($

(z) (b) *[Math Processing Error]* (ggg) (c)

$(d)(e)(f)x^{(g)2(h)}(i)f\left((j)(k)(l)\frac{(m)(n)y^{(o)2(p)}(q)}{r}\left((s)(t)x^{(u)2(v)}(w)\right)($

(bb) (d) *[Math Processing Error]* (bbb)

A. $f\left(y^2/x^2\right) = cx^2$

B. $x^2 f\left(y^2/x^2\right) = c^2y^2$

C. $x^2 f\left(y^2/x^2\right) = c$

D. $f\left(y^2/x^2\right) = cy/x$

Answer: A

Watch Video Solution

30. The solution of $(x^2 + xy)dy = (x^2 + y^2)dx$ is (a) $(b)(c)\log x = \log((d)(e)x - y(f)) + (g)\frac{y}{h}x(i)(j) + c(k)$ (l) (m) $(n)(o)\log x = 2\log((p)(q)x - y(r)) + (s)\frac{y}{t}x(u)(v) + c(w)$ (x) (y) *[Math Processing Error]* (jj) (kk) None of these

A. $\log x = \log(x - y) + \frac{y}{x} + c$

B. $\log x = 2\log(x - y) + \frac{y}{x} + c$

C. $\log x = \log(x - y) + \frac{x}{y} + c$

D. None of these

Answer: B

Watch Video Solution

31. The solution of $(y + x + 5)dy = (y - x + 1)dx$ is

A. $\log\left((y+3)^2 + (x+2)^2\right) + \frac{\tan^{-1}(y+3)}{y+2} + C$

B. $\log\left((y+3)^2 + (x-2)^2\right) + \frac{\tan^{-1}(y-3)}{x-2} = C$

C. $\log\left((y+3)^2+(x+2)^2\right)+2\frac{\tan^{-1}(y+3)}{x+2}=C$

D. $\log\left((y+3)^2+(x+2)^2\right)-2\frac{\tan^{-1}(y+3)}{x+2}=C$

Answer: A

View Text Solution

32. The slope of the tangent at (x, y) to a curve passing through a point $(2, 1)$ is $\frac{x^2+y^2}{2xy}$, then the equation of the curve is (a) $(b)(c)2\left((d)(e)(f)x^{(g)2(h)}(i)-(j)y^{(k)2(l)}(m)(n)\right)=3x(o)$ (p) (b) *[Math Processing Error]* (ee) (c) $(d)(e)x\left((f)(g)(h)x^{(i)2(j)}(k)-(l)y^{(m)2(n)}(o)(p)\right)=6(q)$ (r) (d) $(s)(t)x\left((u)(v)(w)x^{(x)2(y)}(z)+(aa)y^{(bb)2(cc)}(dd)(ee)\right)=10(ff)$ (gg)

A. $2\left(x^2-y^2\right)=3x$

B. $2\left(x^2-y^2\right)=6y$

C. $x\left(x^2-y^2\right)=6$

D. $x\left(x^2+y^2\right)=10$

Answer: A

Watch Video Solution

33. Solution of the differential equation $ydx-xdy+x\sqrt{xy}dy=0$ is

Watch Video Solution

34. The solution of $\frac{x^2dy}{dx}-xy=1+\frac{\cos y}{x}$ is (a) $(b)(c)\tan\left((d)(e)(f)\frac{y}{g}((h)2x)(i)(j)(k)\right)=c-(l)\frac{1}{m}\left((n)2(o)x^{(p)2(q)}(r\right.$ (v) (w) *[Math Processing Error]* (ii) (jj) $(kk)(ll)\cos\left((mm)(\cap)(\infty)\frac{y}{pp}x(qq)(rr)(ss)\right)=1+(tt)\frac{c}{uu}x(\vee)(ww)($ (yy) (d) *[Math Processing Error]* (rrr)

A. $\tan\left(\frac{y}{2x}\right)=c-\frac{1}{2x^2}$

B. $\frac{\tan y}{x}=c+\frac{1}{x}$

C. $\cos\left(\frac{y}{x}\right) = 1 + \frac{c}{x}$

D. $x^2 = \left(c + x^2\right)\frac{\tan y}{x}$

Answer: A

Watch Video Solution

35. The solution of the differential equation $2x^2y\frac{dy}{dx} = \tan\left(x^2y^2\right) - 2xy^2$, given $x = 1, y = \frac{\pi}{2}$, is

A. $\sin^2 y^2 = e^{x+1}$

B. $\sin\left(x^2y^2\right) = x$

C. $\cos x^2y^2 + x = 0$

D. $\sin\left(x^2y^2\right) = e^{x-1}$

Answer: D

Watch Video Solution

36. Solution of the differential equation $\left\{\frac{1}{x}-\frac{y^2}{(x-y)^2}\right\}dx+\left\{\frac{x^2}{(x-y)^2}-\frac{1}{y}\right\}dy=0$ is (a) $(b)(c)1n\left|(d)(e)\frac{x}{f}y(g)(h)\right|+(i)\frac{(j)dy}{k}((l)x-y)(m)(n)=c(o)$ (p) (b) *[Math Processing Error]* (ii) (c) $(d)(e)1n|(f)xy|=c+(g)\frac{(h)xy}{i}((j)x-y)(k)(l)(m)$ (n) (d) None of these

A. $\ln\left|\frac{x}{y}\right|+\frac{xy}{x-y}=c$

B. $\frac{xy}{x-y}=ce^{x/y}$

C. $\ln|xy|+\frac{x^4y^4}{4}=C$

D. None of these

Answer: A

Watch Video Solution

37. The solution of differential equation $(2y+xy^3)dx+(x+x^2y^2)dy=0$ is (a)

$$(b)(c)(d)x^{(e)2(f)}(g)y + (h)\frac{(i)(j)x^{(k)3(l)}(m)(n)y^{(o)3(p)}(q)}{r}3(s)(t) = c($$

(v) (b)

$$(w)(x)x(y)y^{(z)2(aa)}(bb) + (cc)\frac{(dd)(ee)x^{(ff)3(gg)}(hh)(ii)y^{(jj)3(kk)}(ll)}{mm}3($$

(qq) (c)

$$(d)(e)(f)x^{(g)2(h)}(i)y + (j)\frac{(k)(l)x^{(m)4(n)}(o)(p)y^{(q)4(r)}(s)}{t}4(u)(v) = c($$

(x) (d) None of these

A. $x^2y + \frac{x^3y^3}{3} = c$

B. $xy^2 + \frac{x^3y^3}{3} = c$

C. $x^2y + \frac{x^4y^4}{4} = c$

D. None of these

Answer: A

Watch Video Solution

38. Find the solution of $ye^{-\frac{x}{y}}dx - \left(xe^{\left(-\frac{x}{y}\right)} + y^3\right)dy = 0$ is

Watch Video Solution

39. Find the curve satisfying the equation $\frac{dy}{dx} = \frac{y(x+y^3)}{x(y^3-x)}$ and passing through the point $(4, -2)$ is

Watch Video Solution

40. Find the solution of differential equation

$\frac{x+y\frac{dy}{dx}}{y-x\frac{dy}{dx}} = \left(\frac{x}{y^3}\right)(\cos^2(x^2+y^2))$ is

Watch Video Solution

41. The solution of the differential equation $\frac{dy}{dx} = \frac{3x^2y^4+2xy}{x^2-2x^3y^3}$ is (a) $(b)(c)(d)\frac{(e)(f)y^{(g)2(h)}(i)}{j}x(k)(l)-(m)x^{(n)3(o)}(p)(q)y^{(r)2(s)}(t)=c(u$

(v) (w) *[Math Processing Error]* (ww) (xx) $(yy)(zz)(aaa)\frac{(bbb)(c)x^{(ddd)2(eee)}(fff)}{ggg}y(hhh)(iii)+(jjj)x^{(kkk)3(lll)}(m$

(sss) (d)

$(ttt)\left(\bigcup\right)\left(\bigvee\right)\frac{(www)(\times x)x^{(yyy)2(zzz)}(aaaa)}{bbbb}((cccc)3y)(dddd)(eeee)-$

(oooo)

A. $\frac{y^2}{x}-x^3y^2=c$

B. $\frac{x^2}{y^2}+x^3y^3=c$

C. $\frac{x^2}{y}+x^3y^2=c$

D. $\frac{x^2}{3y}-2x^3y^2=c$

Answer: C

Watch Video Solution

42. The solution of the differential equation $\left\{1+x\sqrt{(x^2+y^2)}\right\}dx+\left\{\sqrt{(x^2+y^2)}-1\right\}ydy=0$ is equal to

A. $x^2+\frac{y^2}{2}+\frac{1}{3}(x^2+y^2)^{3/2}=c$

B. $x-\frac{y^3}{3}+\frac{1}{2}(x^2+y^2)^{1/2}=c$

C. $x-\frac{y^2}{2}+\frac{1}{3}(x^2+y^2)^{3/2}=c$

D. None of these

Answer: C

Watch Video Solution

43. The solution of differential equation $\frac{y(2x^4+y)dy}{dx} = (1-4xy^2)x^2$ is given by (a) $(b)(c)3(d)(e)\left((f)(g)(h)x^{(i)2(j)}(k)y(l)\right)^{(m)2(n)}(o)+(p)y^{(q)3(r)}(s)-(t$

(y) (z) *[Math Processing Error]* (zz) (aaa) *[Math Processing Error]* (nnnn)

(d) None of these

A. $3\left(x^2y^2\right)^2 + y^3 - x^3 = c$

B. $xy^2 + \frac{y^3}{3} - \frac{x^3}{3} + c = 0$

C. $\frac{2}{5}yx^5 + \frac{y^3}{3} = \frac{x^3}{3} - \frac{4xy^3}{3} + c$

D. None of these

Answer: A

Watch Video Solution

Watch Video Solution

44. The solution of the differential equation $(x\cot y+\log\cos x)dy+(\log\sin y-y\tan x)dx=0$ is (a) $(b)(c)(d)(e)((f)(g)\sin x(h))^{(i)y(j)}(k)(l)(m)((n)(o)\cos y(p))^{(q)x(r)}(s)=$ (u) (v) *[Math Processing Error]* (pp) (qq) *[Math Processing Error]* (kkk) (d) None of these

A. $(\sin x)^y(\cos y)^x=c$

B. $(\sin y)^x(\cos x)^y=c$

C. $(\sin x)^x(\cos y)^y=c$

D. None of these

Answer: B

Watch Video Solution

45. If $= (e^y - x)^{-1}$, where $y(0) = 0$, then y is expressed explicitly as

(a) $(b)(c)(d)\frac{1}{e}2(f)(g)1n\left((h)(i)1 + (j)x^{(k)2(l)}(m)(n)\right)(o)$ (p) (b) $(q)(r)1n\left((s)(t)1 + (u)x^{(v)2(w)}(x)(y)\right)(z)$ (aa) (c) $(d)(e)1n\left((f)(g)x + \sqrt{(h)(i)1 + (j)x^{(k)2(l)}(m)(n)}(o)(p)\right)(q)$ (r) (d) *[Math Processing Error]* (gg)

A. $\frac{1}{2}\log_e\left(1 + x^2\right)$

B. $\log_e\left(1 + x^2\right)$

C. $\log_e\left(x + \sqrt{1 + x^2}\right) = c$

D. None of these

Answer: C

Watch Video Solution

46. The general solution of the differential equation, $y' + y\varphi'(x) - \varphi'(x)\varphi(x) = 0$, where $\varphi(x)$ is a known function, is

A. $y = ce^{-\phi(x)} + \phi(x) - 1$

B. $y = ce^{+\phi(x)} + \phi(x) - 1$

C. $y = ce^{-\phi(x)} - \phi(x) + 1$

D. $y = ce^{-\phi(x)} + \phi(x) + 1$

Answer: A

Watch Video Solution

47. The integrating factor of the differential equation $\frac{dy}{dx}(x(\log)x) + y = 2(\log)x$ is given by

A. x

B. e^x

C. $\log(x)$

D. $\log(\log(x))$

Answer: C

Watch Video Solution

48. The solution of the differential equation $x\left(x^2+1\right)\left(\frac{dy}{dx}\right)=y\left(1-x^2\right)+x^3\log x$ is

A. $y\left(x^2+1\right)/x=\frac{1}{4}x^2\log x+\frac{1}{2}x^2+c$

B. $y^2\left(x^2-1\right)/x=\frac{1}{2}x^2\log x-\frac{1}{4}x^2+c$

C. $y\left(x^2+1\right)x=\frac{1}{2}x^2\log x-\frac{1}{4}x^2+c$

D. None of these

Answer: C

Watch Video Solution

49. Integrating factor of the differential equation $\cos x\frac{dy}{dx}+y\sin x=1$ is

A. $\cos x$

B. $\tan x$

C. $\sec x$

D. $\sin x$

Answer: C

Watch Video Solution

50. Solution of the equation $\cos^2 x\left(\frac{dy}{dx}\right) - (\tan 2x)y = \cos^4 x, when$ y(pi/6)=(3sqrt(3))/8` is

A. $y = \tan 2x \cos^2 x$

B. $y = \cot 2x \cos^2 x$

C. $y = \frac{1}{2}\tan 2x \cos^2 x$

D. $y = \frac{1}{2}\cot 2x \cos^2 x$

Answer: C

Watch Video Solution

51. If integrating factor of $x(1-x^2)dy+(2x^2y-y-ax^3)dx=0$ is $e^{\int pdx}$, then P is equal to

A. $\dfrac{2x^2-ax^2}{x(1-x^2)}$

B. $2x^3-1$

C. $\dfrac{2x^2-a}{ax^3}$

D. $\dfrac{2x^2-1}{x(1-x^2)}$

Answer: D

Watch Video Solution

52. A function $y=f(x)$ satisfies $(x+1)f'(x)-2(x^2+x)f(x)=\dfrac{e^x\ \hat{}\ 2}{(x+1)}, \forall x>-1.$ If $f(0)=5,$ then $f(x)$ is

A. $\left(\dfrac{3x+5}{x+1}\right)e^{x^2}$

B. $\left(\frac{6x+5}{x+1}\right)e^{x^2}$

C. $\left(\frac{6x+5}{(x+1)^2}\right)e^{x^2}$

D. $\left(\frac{5-6x}{x+1}\right)e^{x^2}$

Answer: B

Watch Video Solution

53. The general solution of the equation $\frac{dy}{dx} = 1 + xy$ is (a) $(b)(c)y = c(d)e^e(f) - (g)\left((h)(i)\frac{x^{((j)2(k))(l)}}{m}2(n)(o)(p)\right)(q)(r)$ (s)

(b)

$(t)(u)y = c(v)e^w(x)(y)\left((z)(aa)\frac{x^{((bb)2(cc))(dd)}}{ee}2(ff)(gg)(hh)\right)(ii)(jj)$

(kk) (c)

$(d)(e)y = ((f)(g)x + c(h)), (i)e^j(k) - (l)\left((m)(n)\frac{x^{((o)2(p))(q)}}{r}2(s)(t)(\right.$

(x) (d) None of these

A. $y = ce^{-x^2/2}$

B. $y = ce^{x^2/2}$

C. $y = (x + c), e^{-x^2/2}$

D. None of these

Answer: D

Watch Video Solution

54. The solution of the differential equation $\left(x + 2y^3\right)\frac{dy}{dx} = y$ is

A. $\frac{x}{y^2} = y + c$

B. $\frac{x}{y} = y^2 + c$

C. $\frac{x^2}{y} = y^2 + c$

D. $\frac{y}{x} = x^2 + c$

Answer: B

Watch Video Solution

55. The solution of the differential equation $x^2 \frac{dy}{dx} \cos\left(\frac{1}{x}\right) - y \sin\left(\frac{1}{x}\right) = -1$, where $y \to -1$ as $x \to \infty$ is

A. $y = \sin\left(\frac{1}{x}\right) - \cos\left(\frac{1}{x}\right)$

B. $y = \frac{x+1}{x \sin\left(\frac{1}{x}\right)}$

C. $y = \cos\left(\frac{1}{x}\right) + \sin\left(\frac{1}{x}\right)$

D. $y = \frac{x+1}{x \cos(1/x)}$

Answer: A

Watch Video Solution

56. The solution of $\frac{dy}{dx} = \frac{x^2 + y^2 + 1}{2xy}$ satisfying $y(1) = 1$ is

A. a system of parabolas

B. a system of circles

C. $y^2 = x(1+x) - 1$

D. $(x-2)^2+(y-3)^2=5$

Answer: C

Watch Video Solution

57. The solution of the differential equation $\frac{dy}{dx}=\frac{1}{xy\left[x^2\sin y^2+1\right]}$ is

(a)

$(b)(c)(d)x^{(e)2(f)}(g)\left(\cos(h)y^{(i)2(j)}(k)-\sin(l)y^{(m)2(n)}(o)-2C(p)e^q(r\right.$

(z) (aa) *[Math Processing Error]* (zz) (aaa)

$(bbb)(c)(ddd)x^{(eee)2(fff)}(ggg)\left(\cos(hhh)y^{(iii)2(jjj)}(kkk)-\sin(lll)y^{(mmm}\right.$

(zzz) (aaaa) None of these

A. $x^2\left(\cos y^2-\sin y^2-2Ce^{-y^2}\right)=2$

B. $y^2\left(\cos x^2-\sin y^2-2Ce^{-y^2}\right)=4C$

C. None of these

D. a system of circles

Answer: A

Watch Video Solution

58. Find the equation of a curve passing through $\left(2, \frac{7}{2}\right)$ and having gradient $1 - \frac{1}{x^2}$ at (x, y) is

A. $y = x^2 + x + 1$

B. $xy = x^2 + x + 1$

C. $xy = x + 1$

D. None of these

Answer: B

Watch Video Solution

59. Which of the following is not the differential equation of family of curves whose tangent form an angle of $\frac{\pi}{4}$ with (a) $(b)(c)(d)\frac{(e)dy}{f}((g)dx)(h)(i) = (j)\frac{(k)x - y}{l}((m)x + y)(n)(o)(p)$ (q)

(b) $(r)(s)(t)\frac{(u)dy}{v}((w)dx)(x)(y) = (z)\frac{x}{aa}((bb)x - y)(cc)(dd)(ee)$ (ff)

(c) $(d)(e)(f)\frac{(g)dy}{h}((i)dx)(j)(k) = (l)\frac{(m)x + y}{n}((o)y - x)(p)(q)(r)$

(s) (d) None of these

A. $\frac{dy}{dx} = \frac{x - y}{x + y}$

B. $\frac{dy}{dx} = \frac{x}{x - y}$

C. $\frac{dy}{dx} = \frac{x + y}{y - x}$

D. None of these

Answer: B

Watch Video Solution

60. Tangent to a curve intercepts the y-axis at a point P. A line perpendicular to this tangent through P passes through another point (1,0). The differential equation of the curve is (a) $(b)(c)y(d)\frac{(e)dy}{f}((g)dx)(h)(i) - x(j)(k)\left((l)(m)(n)\frac{(o)dy}{p}((q)dx)(r)(s)(t\right.$

(y) (b) [Math Processing Error] (eee) (c) $(d)(e)y(f)\frac{(g)dx}{h}((i)dy)(j)(k)+x=1(l)$ (m) (d) None of these

A. $y\frac{dy}{dx}-x\left(\frac{dy}{dx}\right)^2=1$

B. $\frac{xd^2y}{dx^2}+\left(\frac{dy}{dx}\right)^2=0$

C. $y\frac{dy}{dx}+x=1$

D. None of these

Answer: A

Watch Video Solution

61. Orthogonal trajectories of family of the curve $x^{\frac{2}{3}}+y^{\frac{2}{3}}=a^{\left(\frac{2}{3}\right)}$, where a is any arbitrary constant, is

A. $x^{2/3}-y^{2/3}=c$

B. $x^{4/3}-y^{4/3}=c$

C. $x^{4/3}+y^{4/3}=c$

D. $x^{\frac{1}{3}} - y^{1/3} = c$

Answer: B

Watch Video Solution

62. The curve in the first quadrant for which the normal at any point (x, y) and the line joining the origin to that point form an isosceles triangle with the x-axis as base is (a) an ellipse (b) a rectangular hyperbola (c) a circle (d) None of these

A. an ellipse

B. a rectangular hyperbola

C. a circle

D. None of these

Answer: B

Watch Video Solution

63. The equation of the curve which is such that the portion of the axis of x cut off between the origin and tangent at any point is proportional to the ordinate of that point is (a) $(b)(c)x = y(a - b\log x)(d)$ (e) (f) $(g)(h)\log x = b(i)y^{(j)2(k)}(l) + a(m)$ (n) (o) $(p)(q)(r)x^{(s)2(t)}(u) = y(a - b\log y)(v)$ (w) (d) None of these

A. $x = y(a - b\log y)$

B. $\log_x = by^2 + a$

C. $x^2 = y(a - b\log y)$

D. None of these

Answer: A

Watch Video Solution

64. The family of curves represented by $\frac{dy}{dx} = \frac{x^2 + x + 1}{y^2 + y + 1}$ and the family represented by $\frac{dy}{dx} + \frac{y^2 + y + 1}{x^2 + x + 1} = 0$

A. Touch each other

B. Are orthogonal

C. Are one and the same

D. None of these

Answer: B

Watch Video Solution

65. A normal at $P(x, y)$ on a curve meets the x-axis at Q and N is the foot of the ordinate at P. If $NQ = \frac{x(1+y^2)}{1+x^2}$, then the equation of curve given that it passes through the point $(3, 1)$ is (a) $(b)(c)(d)x^{(e)2(f)}(g) - (h)y^{(i)2(j)}(k) = 8(l)$ (m) (b) $(n)(o)(p)x^{(q)2(r)}(s) + 2(t)y^{(u)2(v)}(w) = 11(x)$ (y) (c) $(d)(e)(f)x^{(g)2(h)}(i) - 5(j)y^{(k)2(l)}(m) = 4(n)$ (o) (d) None of these

A. $x^2 - y^2 = 8$

B. $x^2 + 2y^2 = 11$

C. $x^2 - 5y^2 = 4$

D. None of these

Answer: C

Watch Video Solution

66. A curve is such that the mid-point of the portion of the tangent intercepted between the point where the tangent is drawn and the point where the tangent meets the y-axis lies on the line $y = x$. If the curve passes through $(1, 0)$, then the curve is (a) $(b)(c)2y = (d)x^{(e)2(f)}(g) - x(h)$ (i) (b) $(j)(k)y = (l)x^{(m)2(n)}(o) - x(p)$ (q) (c) $(d)(e)y = x - (f)x^{(g)2(h)}(i)(j)$ (k) (d) $(l)(m)y = 2\Big((n)(o)x - (p)x^{(q)2(r)}(s)(t)\Big)(u)$ (v)

A. $2y = x^2 - x$

B. $y = x^2 - x$

C. $y = x - x^2$

D. $y = 2(x - x^2)$

Answer: C

Watch Video Solution

67. The normal to a curve at $P(x, y)$ meet the x-axis at G. If the distance of G from the origin is twice the abscissa of P , then the curve is a (a) parabola (b) circle (c) hyperbola (d) ellipse

A. parabola

B. circle

C. hyperbola

D. ellipse

Answer: C

Watch Video Solution

68. The x-intercept of the tangent to a curve is equal to the ordinate of the point of contact. The equation of the curve through the point (1,1) is

A. $ye^{x/y} = e$

B. $xe^{x/y} = e$

C. $xe^{y/x} = e$

D. $ye^{y/x} = e$

Answer: A

Watch Video Solution

69. The equation of a curve passing through (1,0) for which the product of the abscissa of a point P and the intercept made by a normal at P on the x-axis equal twice the square of the radius vector of the point P is (a) $(b)(c)(d)x^{(e)2(f)}(g) + (h)y^{(i)2(j)}(k) = (l)x^{(m)4(n)}(o)(p)$ (q) (b) $(r)(s)(t)x^{(u)2(v)}(w) + (x)y^{(y)2(z)}(aa) = 2(bb)x^{(cc)4(dd)}(ee)(ff)$ (gg) (c) $(d)(e)(f)x^{(g)2(h)}(i) + (j)y^{(k)2(l)}(m) = 4(n)x^{(o)4(p)}(q)(r)$ (s) (d) None of these

A. $x^2 + y^2 = x^4$

B. $x^2 + y^2 = 2x^4$

C. $x^2 + y^2 = 4x^4$

D. None of these

Answer: A

Watch Video Solution

70. The curve with the property that the projection of the ordinate on the normal is constant and has a length equal to a is (a) $(b)(c)a1n\left((d)(e)\sqrt{(f)(g)(h)y^{(i)2(j)}(k)-(l)a^{(m)2(n)}(o)(p)(q)+y(r)}\right)$ (t) (u) $(v)(w)x+\sqrt{(x)(y)(z)a^{(aa)2(bb)}(cc)-(dd)y^{(ee)2(ff)}(gg)(hh)(ii)}=c(j$ (kk) (ll) $(mm)(\cap)(\infty)(pp)((qq)(rr)y-a(ss))^{(tt)2(uu)}(vv)=cx(ww)$ (xx) (yy) $(zz)(aaa)ay=(bbb)(\mathrm{c})\tan^{(ddd)(eee)-1(fff)}(ggg)((hhh)(iii)x+c(jjj))($ (lll)

A. $a \ \ln \left(\sqrt{y^2 - a^2}\right) = x + c$

B. $x + \sqrt{a^2 - y^2} = c$

C. $(y - a)^2 = cx$

D. $ay = \tan^{-1}(x + c)$

Answer: A

Watch Video Solution

71. Spherical rain drop evaporates at a rate proportional to its surface area. The differential equation corresponding to the rate of change of the radius of the rain drop if the constant of proportionality is $K > 0$ is (a) $(b)(c)(d)\frac{(e)dy}{f}((g)dt)(h)(i) + K = 0(j)$ (k) (b) $(l)(m)(n)\frac{(o)dr}{p}((q)dt)(r)(s) - K = 0(t)$ (u) (c) $(d)(e)(f)\frac{(g)dr}{h}((i)dt)(j)(k) = Kr(l)$ (m) (d) None of these

A. $\frac{dr}{dt} + K = 0$

B. $\frac{dr}{dt} - K = 0$

C. $\frac{dr}{dt} = Kr$

D. None of these

Answer: A

Watch Video Solution

72. Water is drained from a vertical cylindrical tank by opening a valve at the base of the tank. It is known that the rate at which the water level drops is proportional to the square root of water depth y, where the constant of proportionality $k > 0$ depends on the acceleration due to gravity and the geometry of the hole. If t is measured in minutes and $k = \frac{1}{15}$, then the time to drain the tank if the water is 4 m deep to start with is (a) 30 min (b) 45 min (c) 60 min (d) 80 min

A. 30 min

B. 45 min

C. 60 min

D. 80 min

Answer: C

Watch Video Solution

73. The population of a country increases at a rate proportional to the number of inhabitants. f is the population which doubles in 30 years, then the population will triple in approximately. (a) 30 years (b) 45 years (c) 48 years (d) 54 years

A. 30 years

B. 45 years

C. 48 years

D. 54 years

Answer: C

Watch Video Solution

74. An object falling from rest in air is subject not only to the gravitational force but also to air resistance. Assume that the air resistance is proportional to the velocity with constant of proportionality as $k > 0$, and acts in a direction opposite to motion $\left(g = 9.8\frac{m}{s^2}\right)$. Then velocity cannot exceed. (c) $(d)(e)9.8/km/s(f)$ (g) (b) $(h)(i)98/km/s(j)$ (k) (c) $(d)(e)(f)\frac{k}{g}((h)9.8)(i)(j)m/s(k)$ (l) (d) None of these

A. 9.8/km/s

B. 98/k m/s

C. $\frac{k}{9.8}m/x$

D. None of these

Answer: A

Watch Video Solution

Exercise (Multiple)

1. Which one of the following function(s) is/are homogeneous?

A. $f(x, y) = \dfrac{x - y}{x^2 + y^2}$

B. $f(x, y) = x^{\frac{1}{3}} y^{-\frac{2}{3}} \dfrac{\tan^{-1} x}{y}$

C. $f(x, y) = x\left(\ln \sqrt{x}^2 + y^2\right) - \ln y + ye^{x/y}$

D. $f(x, y) = x\left[\ln \left(2x^2 + y^2\right)x - \ln (x + y)\right] + y^2 \dfrac{\tan(x + 2y)}{3x - y}$

Answer: A::B::C

Watch Video Solution

2. For the differential equation whose solution is $(x - h)^2 + (y - k)^2 = a^2$ (a is a constant), its (a) order is 2 (b) order is 3 (c) degree is 2 (d) degree is 3

A. order is 2

B. order is 3

C. degree is 2

D. degree is 3

Answer: A::C

Watch Video Solution

3. The equation of the curve satisfying the differential equation $y\left(\frac{dy}{dx}\right)^2 + (x-y)\frac{dy}{dx} - x = 0$ can be a (a) circle (b) Straight line (c) Parabola (d) Ellipse

A. Circle

B. Straight line

C. Parabola

D. Ellipse

Answer: A::B

Watch Video Solution

4. Which of the following equation(s) is/are linear?

A. $\frac{dy}{dx} + \frac{y}{x} = \log x$

B. $y\frac{dy}{dx} + 4x = 0$

C. $\left(2x + y^3\right)\frac{dy}{dx} = 3y$

D. None of these

Answer: A::C

Watch Video Solution

5. The solution of $\frac{dy}{dx} = \frac{ax + h}{by + k}$ represents a parabola when

A. $a = 0, b \neq 0$

B. $a \neq 0, b \neq 0$

C. $b = 0, a \neq 0$

D. $a = 0, b \in R$

Answer: A::C

Watch Video Solution

6. The equation of the curve satisfying the differential equation $y_2(x^2+1) = 2xy_1$ passing through the point (0,1) and having slope of tangent at $x = 0$ as 3 (where y_2 and y_1 represent 2nd and 1st order derivative), then (a) $(b)(c)y = f((d)x(e))(f)$ (g) is a strictly increasing function (h) $(i)(j)y = f((k)x(l))(m)$ (n) is a non-monotonic function (o) $(p)(q)y = f((r)x(s))(t)$ (u) has a three distinct real roots (v) $(w)(x)y = f((y)x(z))(aa)$ (bb) has only one negative root.

A. $y = f(x)$ is a strictly increasing function

B. $y = f(x)$ is a non-monoatomic function

C. $y = f(x)$ has three distinct real root

D. $y = f(x)$ has only one negative root

Answer: A::D

Watch Video Solution

7. Identify the statement(s) which is/are true.

A. $f(x, y) = e^{y/x} = e^{\frac{y}{x}} + \frac{\tan y}{x}$ is a homogeneous of degree zero.

B. $x \ \ln \ \frac{y}{x} dx + \frac{y^2}{x} \frac{\sin^{-1} y}{x} dx = 0$ is a homogenous differential equation.

C. $f(x, y) = x^2 + \sin x \cos y$ is a non-homogenous

D. $\left(x^2 + y^2\right) dx - \left(xy^2 - y^3\right) dy = 0$ is a homogenous differential equationn.

Answer: A::B::C

Watch Video Solution

8. The graph of the function y = f(x) passing through the point (0, 1) and satisfying the differential equation $\frac{dy}{dx} + y \cos x = \cos x$ is such that

A. It is constant function

B. It is periodic

C. it is neither an even nor an odd function.

D. it is continuous and differentiable for all x

Answer: A::B::D

Watch Video Solution

9. If f(x), g(x) be twice differentiable functions on [0,2] satisfying $f''(x) = g''(x)$,$f'(1) = 2g'(1) = 4$ and $f(2) = 3g(2) = 9$, then $f(x) - g(x)$ at x = 4 equals (A) 0 (B) 10 (C) 8 (D) 2

A. $f(4) - g(4) = 10$

B. $|f(x) - g(x)| < 2 \Rightarrow -2 < x < 0$

C. $f(2) = g(2) \Rightarrow x = -1$

D. $f(x) - g(x) = 2x$ has real root

Answer: A::B::C

Watch Video Solution

10. The solution of the differential equation $\left(x^2y^2-1\right)dy+2xy^3dx=0$ is (a) $(b)(c)1+(d)x^{(e)2(f)}(g)(h)y^{(i)2(j)}(k)=cx(l)$ (m) (b) $(n)(o)1+(p)x^{(q)2(r)}(s)(t)y^{(u)2(v)}(w)=cy(x)$ (y) (c) $(d)(e)y=0(f)$ (g) (d) $(h)(i)y=-(j)\frac{1}{k}\left((l)(m)x^{(n)2(o)}(p)\right)(q)(r)(s)$ (t)

A. $1+x^2y^2=cx$

B. $1+x^2y^2=cy$

C. $y=0$

D. $y=-\frac{1}{x^2}$

Answer: B

Watch Video Solution

11. $y = ae^{-\frac{1}{x}} + b$ is a solution of $\frac{dy}{dx} = \frac{y}{x^2}$, then (a) $(b)(c)a \in R(d)$ (e) (b) 0 (c) $(d)(e)b = 1(f)$ (g) (d) $(h)a(i)$ (j) takes finite number of values

A. $x \in R - \{0\}$

B. $b = 0$

C. $b = 1$

D. a takes finite number of values

Answer: A::B

Watch Video Solution

12. For equation of the curve whose subnormal is constant, then (a) its eccentricity is 1 (b) its eccentricity is $(c)(d)\sqrt{(e)2(f)}(g)(h)$ (i) (j) its axis is the x-axis (k) its axis is the y-axis.

A. its eccentricity is 1

B. its eccentricity is $\sqrt{2}$

C. its axis is the x-axis

D. its axis is the y-axis

Answer: B

Watch Video Solution

13. The solution of $\frac{xdx + ydy}{xdy - ydx} = \sqrt{\frac{1 - x^2 - y^2}{x^2 + y^2}}$ is

A. $\sqrt{x^2 + y^2} = \sin\{(\tan^{-1} y/x) + C\}$

B. $\sqrt{x^2 + y^2} = \cos\{(\tan^{-1} y/x) + C\}$

C. $\sqrt{x^2 + y^2} = (\tan(\sin^{-1} y/x) + C)$

D. $y = x \tan\left(c + \sin^{-1}\sqrt{x^2 + y}\right)$

Answer: A::D

Watch Video Solution

14. The curve for which the length of the normal is equal to the length of the radius vector is/are (a) circles (b) rectangular hyperbola (c) ellipses (d) straight lines

A. circles

B. rectangular hyperbola

C. ellipses

D. straight lines

Answer: A::B

Watch Video Solution

15. In which of the following differential equation degree is not defined?

A. $\frac{d^2y}{dx^2} + 3\left(\frac{dy}{dx}\right)^2 = x\log\left(\frac{d^2y}{dx^2}\right)$

B. $\frac{d^2y}{dx^2} + \left(\frac{dy}{dx}\right)^2 = x\sin\left(\frac{d^2y}{dx^2}\right)$

C. $x = \sin\left(\frac{dy}{dx} - 2y\right), |x| < 1$

D. $x - 2y = \log\left(\frac{dy}{dx}\right)$

Answer: A&B

Watch Video Solution

16. If $y = f(x)$ is the solution of equation $ydx + dy = -e^x y^2$dy, f(0)=1 and area bounded by the curve $y = f(x), y = e^x$ and x=1 is A, then

A. curve y=f(x) is passing through $(-2, e)$.

B. Curve $y = f(x)$ is passing through $(1, 1/e)$

C. curve $y = f(x)$ is passing through $(1, 1/3)$

D. $A = e + \frac{2}{\sqrt{e}} - 3$

Answer: A::D

Watch Video Solution

17. A particle falls in a medium whose resistance is propotional to the square of the velocity of the particles. If the differential equation of the free fall is $\frac{dv}{dt} = g - kv^2$ (k is constant) then

A. $v = 2\sqrt{\frac{g}{k}}\frac{e^{2t\sqrt{g/t}}+1}{e^{2r\sqrt{g/k}}-1}$

B. $v = \sqrt{\frac{g}{k}}\frac{e^{2t\sqrt{gk}}-1}{e^{2t\sqrt{gk}}+1}$

C. $v \to 0$ as $t \to \infty$

D. $v \to \sqrt{\frac{g}{k}}$ as $t \to \infty$

Answer: B::D

Watch Video Solution

Exercise (Comprehension)

1. For certain curves y= f(x) satisfying $\frac{d^2y}{dx^2} = 6x - 4$, f(x) has local minimum value 5 when x=1. find Number of critical point for y=f(x) for x â, [0,2] (a) 0 (b)1. c).2 d) 3

A. 0

B. 1

C. 2

D. 3

Answer: C

Watch Video Solution

2. For certain curves y= f(x) satisfying $\frac{d^2y}{dx^2} = 6x - 4$, f(x) has local minimum value 5 when x=1. 9. Number of critical point for y=f(x) for x â, [0,2] (a) 0 (b)1. c).2 d) 3 10. Global minimum value y = f(x) for x â, [0,2] is (a)5 (b)7 (c)8 d) 9 11 Global maximum value of y = f(x) for x â, [0,2] is (a) 5 (b) 7 (c) 8 (d) 9

A. 5

B. 7

C. 8

D. 9

Answer: A

Watch Video Solution

3. For certain curve $y = f(x)$ satisfying $\frac{d^2y}{dx^2} = 6x - 4$, $f(x)$ has local minimum value 5 when $x = 1$

Global minimum value of $y = f(x)$ for $x \in [0, 2]$ is

A. 5

B. 7

C. 8

D. 9

Answer: B

Watch Video Solution

4. The differential equation $y = px + f(p)$, ...(i) where $p = \frac{dy}{dx}$,is known as Clairout's equation. To solve equation i) differentiate it with respect to x, which gives either $\frac{dp}{dx} = 0 \Rightarrow p = c$.....(ii) or $x + f^{i}(p) = 0$.....(iii) Which of the following is true about solutions of differential equation $y = xy' + \sqrt{1 + y'^2}$?

A. the general solution of equation is family of parabolas

B. the general solution of equation is family of circles

C. the singular solution of equation is circle

D. the singular solution of equation is ellipse

Answer: C

Watch Video Solution

5. The differential equation $y = px + f(p)$, ...(i)

where $p = \frac{dy}{dx}$,is known as Clairout's equation. To solve equation i) differentiate it with respect to x, which gives either

$\frac{dp}{dx} = 0 \Rightarrow p = c$.....(ii)

or $x + f^{i}(p) = 0$.....(iii)

The number of solution of the equation $f(x) = -1$ and the singular solution of the equation $y = x\frac{dy}{dx} + \left(\frac{dy}{dx}\right)^2$ is

A. 1

B. 2

C. 4

D. 0

Answer: B

Watch Video Solution

6. The differential equation $y = px + f(p)$, ...(i)

where $p = \frac{dy}{dx}$,is known as Clairout's equation. To solve equation i) differentiate it with respect to x, which gives either

$\frac{dp}{dx} = 0 \Rightarrow p = c$.....(ii)

or $x + f^i(p) = 0$.....(iii)

The singular solution of the differential equation $y = mx + m - m^3$, where $m = \frac{dy}{dx}$, passes through the point.

A. (0,0)

B. (0,1)

C. (1,0)

D. (-1,0)

Answer: D

Watch Video Solution

7. Let $f(x)$ be a non-positive continuous function and $F(x) = \int_0^x f(t)dt \forall x \geq 0$ and $f(x) \geq cF(x)$ where $c < 0$ and let $g: [0, \infty) \to R$ be a function such that $\frac{dg(x)}{dx} < g(x) \forall x > 0$ and $g(0) = 0$

The total number of root(s) of the equation $f(x) = g(x)$ is/ are

A. ∞

B. 1

C. 2

D. 0

Answer: B

Watch Video Solution

8. Let $f(x)$ be a non-positive continuous function and $F(x) = \int_0^x f(t)dt \forall x \geq 0$ and $f(x) \geq cF(x)$ where $c < 0$ and let $g: [0, \infty) \to R$ be a function such that $\frac{dg(x)}{dx} < g(x) \forall x > 0$ and $g(0) = 0$

The number of solution(s) of the equation

$\left|x^2 + x - 6\right| = f(x) + g(x)$ is/are

A. 2

B. 1

C. 0

D. 3

Answer: C

Watch Video Solution

9. Let $f(x)$ be a non-positive continuous function and $F(x) = \int_0^x f(t)dt \, \forall x \geq 0$ and $f(x) \geq cF(x)$ where $c < 0$ and let $g: [0, \infty) \to R$ be a function such that $\frac{dg(x)}{dx} < g(x) \, \forall x > 0$ and $g(0) = 0$

The solution set of inequation $g(x)\left(\cos^{-1} x - \sin^{-1}\right) \leq 0$

A. $\left[-1, \frac{1}{\sqrt{2}}\right]$

B. $\left[\frac{1}{\sqrt{2}}, 1\right]$

C. $\left[0, \frac{1}{\sqrt{2}}\right]$

D. $\left[0, \frac{1}{\sqrt{2}}\right]$

Answer: A

Watch Video Solution

10. A curve 'C' with negative slope through the point(0,1) lies in the I Quadrant. The tangent at any point 'P' on it meets the x-axis at 'Q'. Such that $PQ = 1$. Then

The curve in parametric form is

A. $x = \cos\theta + \log_e \tan(\theta/2), y = \sin\theta$

B. $x = -\cos\theta + \log_e \tan(\theta/2), y = \sin\theta$

C. $x = -\cos\theta - \log_e \tan\theta/2, y = \sin\theta$

D. None of these

Answer: C

Watch Video Solution

11. A curve 'C' with negative slope through the point(0,1) lies in the I Quadrant. The tangent at any point 'P' on it meets the x-axis at 'Q'. Such that $PQ = 1$. Then

The area bounded by 'C' and the co-ordinate axes is

A. 1

B. $\log_e 2$

C. $\pi/4$

D. $\pi/2$

Answer: C

Watch Video Solution

12. A curve 'C' with negative slope through the point(0,1) lies in the I Quadrant. The tangent at any point 'P' on it meets the x-axis at 'Q'. Such that $PQ = 1$. Then

The orthogonal trajectories of 'C' are

A. Circles

B. Parabolas

C. Ellipses

D. Hyperbolas

Answer: A

Watch Video Solution

13. Let $y = f(x)$ satisfies the equation $f(x) = \left(e^{-x} + e^{x}\right)\cos x - 2x - \int_0^x (x-t)f'(t)dt$ y satisfies the differential equation

A. $\frac{dy}{dx} + y = e^{x}(\cos x - \sin x) - e^{-x}(\cos x + \sin x)$

B. $\frac{dy}{dx} - y = e^{x}(\cos x - \sin x) + e^{-x}(\cos x + \sin x)$

C. $\frac{dy}{dx} + y = e^{x}(\cos x + \sin x) - e^{-x}(\cos x - \sin x)$

D. $\frac{dy}{dx} - y = e^{x}(\cos x - \sin x) + e^{-x}(\cos x - \sin x)$

Answer: A

Watch Video Solution

14. Let $y = f(x)$ satisfies the equation

$$f(x) = \left(e^{-x} + e^{x}\right)\cos x - 2x + \int_0^x (x - t) f'(t) dt$$

The value of $f(0) + f'(0)$ equal

A. -1

B. 0

C. 1

D. 1

Answer: B

Watch Video Solution

15. Let $y = f(x)$ satisfies the equation

$$f(x) = \left(e^{-x} + e^{x}\right)\cos x - 2x + \int_0^x (x-t)f'(t)dt$$

y satisfies the differential equation

A. $e^{-x}(\cos x - \sin x) + \frac{e^x}{5}(3\cos x + \sin x) + \frac{2}{5}e^{-x}$

B. $e^{-x}(\cos x + \sin x) + \frac{e^x}{5}(3\cos x - \sin x) - \frac{2}{5}e^{-x}$

C. $e^{-x}(\cos x - \sin x) + \frac{e^x}{5}(3\cos x - \sin x) + \frac{2}{5}e^{-x}$

D. $e^{-x}(\cos x + \sin x) + \frac{e^x}{5}(3\cos x - \sin x) - \frac{2}{5}e^{-x}$

Answer: C

Watch Video Solution

16. A certain radioactive material is known to decay at a rate proportional to the amount present. If initially there is 50 kg of the material present and after two hours it is observed that the material has lost 10% of its original mass, find () and expression for the mass of the material remaining at any time t, (ii) the mass of the material after four hours and

(iii) the time at which the material has decayed to one half of its initial mass.

A. $N = 50e^{(1/2)(\ln 9)t}$

B. $50e^{(1/4)(\ln 9)t}$

C. $N = 50e^{-(\ln 0.9)t}$

D. None of these

Answer: A

Watch Video Solution

17. A certain radioactive material is known to decay at a rate proportional to the amount present. Initially there is 50 kg of the material present and after 2h it is observed that the material has lost 10 percent of its original mass. Based on these data answer the following questions.

The time at which the material has decayed to one half of its initial mass is

A. $50^{-0.5 \ \ln \ 9}$

B. $50e^{-2 \ \ln \ 9}$

C. $50e^{-2 \ \ln \ 0.9}$

D. None of these

Answer: C

Watch Video Solution

18. A certain radioactive material is known to decay at a rate proportional to the amount present. If initially there is 50 kg of the material present and after two hours it is observed that the material has lost 10% of its original mass, find () and expression for the mass of the material remaining at any time t, (ii) the mass of the material after four hours and (iii) the time at which the material has decayed to one half of its initial mass.

A. $\frac{\ln \ 0.25}{\ln \ 0.9} h$

B. $\frac{\ln\ 0.5}{\ln\ 0.81}h$

C. $\frac{\ln\ 0.25}{\ln\ 0.81}h$

D. None of these

Answer: C

Watch Video Solution

19. Consider a tank which initially holds V_0 liter of brine that contains a lb of salt. Another brine solution, containing b lb of salt per liter is poured into the tank at the rate of $eL/\min$. The problem is to find the amount of salt in the tank at any time t.

Let Q denote the amount of salt in the tank at any time. The time rate of change of Q, $\frac{dQ}{dt}$, equals the rate at which salt enters the tank at the rate at which salt leaves the tank. Salt enters the tank at the rate of be lb/min. To determine the rate at which salt leaves the tank, we first calculate the volume of brine in the tank at any time t, which is the initial volume V_0 plus the volume of brine added et minus the volume of brine removed ft.

Thus, the volume of brine at any time is

$V_0 + et - ft$

The concentration of salt in the tank at any time is $Q/(V_0 + et - ft)$, from which it follows that salt leaves the tank at the rate of $f\left(\frac{Q}{V_0 + et - ft}\right)$ lb/min. Thus,

$$\frac{dQ}{dt} = be - f\left(\frac{Q}{V_0 + et - ft}\right)Q = be$$

A tank initially holds 100 L of a brine solution containing 20 lb of salt. At t=0, fresh water is poured into the tank at the rate of 5 L/min, while the well-stirred mixture leaves the tank at the same rate. Then the amount of salt in the tank after 20 min.

A. 20/e

B. 10/e

C. $40/e^2$

D. 5/e L

Answer: A

Watch Video Solution

20. A 50 L tank initailly contains 10 L of fresh water, At t=0, a brine solution containing 1 lb of salt per gallon is poured into the tank at the rate of 4 L/min, while the well-stirred mixture leaves the tank at the rate of 2 L/min. Then the amount of time required for overflow to occur in

A. 30 min

B. 20 min

C. 10 min

D. 40 min

Answer: B

Watch Video Solution

21. A 50 L tank initailly contains 10 L of fresh water, At t=0, a brine solution containing 1 lb of salt per gallon is poured into the tank at the rate of 4 L/min, while the well-stirred mixture leaves the tank at the rate of 2 L/min. Then the amount of time required for overflow to occur in

A. 20 lb

B. 50 lb

C. 30 lb

D. None of these

Answer: D

Watch Video Solution

Matrix Match Type

1. A bag contains 15 balls, some are red and others are white. If a ball is drawn at random from the bag, the probability that it is red is $\frac{1}{5}$. Find the number of white balls in the bag.

Watch Video Solution

2. Find the derivative of $y = \log 3x$

Watch Video Solution

3. Find the derivative of $y = \ln x^3$

Watch Video Solution

Exercise (Numerical)

1. If $y = y(x)$ and it follows the relation $4xe^{xy} = y + 5\sin^2 x$, then $y'(0)$ is equal to_____

Watch Video Solution

2. If $x\frac{dy}{xt} = x^2 + y - 2, y(1) = 1,$ then $y(2)$ equal_____

Watch Video Solution

3. If the dependent variable y is changed to z by the substitution $y = \tan z$ and the differential equation $\frac{d^2y}{dx^2} = 1 + \frac{2(1+y)}{1+y^2}\left(\frac{dy}{dx}\right)^2$ is changed to $\frac{d^2z}{dx^2} = \cos^2 z + k\left(\frac{dz}{dx}\right)^2$, then the value of k equal to_____

Watch Video Solution

4. Let y=y(t) be a solution to the differential equation $y' + 2ty = t^2$, then 16 $\lim_{t \to \infty t} \frac{y}{t}$ is.....

Watch Video Solution

5. If the solution of the differential equation $\frac{dy}{dx} = \frac{1}{x\cos y + \sin 2y}$ is $x = ce^{\sin y} - k(1 + \sin y)$, then the value of k is_____

Watch Video Solution

6. If the independent variable x is changed to y, then the differential equation $x\frac{d^2y}{dx^2}+\left(\frac{dy}{dx}\right)^3-\frac{dy}{dx}=0$ is changed to $x\frac{d^2x}{dy^2}+\left(\frac{dx}{dy}\right)^2=k$ where k equals____

Watch Video Solution

7. Let y_1 and y_2 be two different solutions of the equation $\frac{dy}{dx}+P(x).y=Q(x)$. Then $\alpha y_1+\beta y_2$ will be solution of the given equation if $\alpha+\beta=\ldots\ldots\ldots\ldots\ldots\ldots$

Watch Video Solution

8. Tangent is drawn at the point (x_i, y_i) on the curve $y=f(x)$, which intersects the x-axis at $(x_{i+1}, 0)$. Now, again a tangent is drawn at (x_{i+1}, y_{i+1}) on the curve which intersect the x-axis at $(x_{i+2}, 0)$ and the process is repeated n times, i.e. $i=1, 2, 3, \ldots n$. If $x_1, x_2, x_3, \ldots x_n$ from an arithmetic progression with common difference equal to $(\log)_2 e$ and

curve passes through $(0, 2)$. Now if curve passes through the point $(-2, k)$, then the value of k is____

Watch Video Solution

9. The perpendicular from the origin to the tangent at any point on a curve is equal to the abscissa of the point of contact. Also curve passes through the point (1,1). Then the length of intercept of the curve on the x-axis is_____

Watch Video Solution

10. If the eccentricity of the curve for which tangent at point P intersects the y-axis at M such that the point of tangency is equidistant from M and the origin is e, then the value of $5e^2$ is___

Watch Video Solution

11. If the solution of the differential equation $\frac{dy}{dx} - y = 1 - e^{-x}$ and $y(0) = y_0$ has a finite value, when $x \overrightarrow{\infty}$, then the value of $\left|\frac{2}{y_0}\right|$ is__

Watch Video Solution

12. Let f be a function defined on the interval $[0, 2\pi]$ such that $\int_0^x (f'(t) - \sin 2t)dt = \int_x^0 f(t)\tan t dt$ and $f(0) = 1$. Then the maximum value of $f(x)$is.....

Watch Video Solution

13. Let $y(x)$ be a function satisfying $\frac{d^2y}{dx^2} - \frac{dy}{dx} + e^{2x} = 0$, y(0)= and $y'(0) = 1$. If maximum value of $y(x)$ is $y(\alpha)$, then integral part of 2α is.....

Watch Video Solution

14. if the differential equation of a curve, passing through $\left(0, -\frac{\pi}{4}\right)$ and $(t, 0)$ is $\cos y\left(\frac{dy}{dx} + e^{-x}\right) + \sin y\left(e^{-x} - \frac{dy}{dx}\right) = e^{e^{-x}}$ then find the value of t. $e^{e^{-1}}$

Watch Video Solution

15. Let f be a continuous function satisfying the equation $\int_0^x f(t)dt + \int_0^x tf(x-t)dt = e^{-x} - 1$, then find the value of $e^9 f(9)$ is equal to.....

Watch Video Solution

JEE Main Previous Year

1. The differential equaiotn which represents the family of curves $y = C_1 e^{C_2 x}$, where C_1 and C_2 are arbitrary constants, is

A. $y' = y^2$

B. $y'' = y'y$

C. $yy'' = y'$

D. $yy'' = (y')^2$

Answer: D

Watch Video Solution

2. Solution of the differential equation

$\cos x dy = y(\sin x - y)dx, 0 < x < \frac{\pi}{2}$ is

A. $\tan x = (\sec x + c)y$

B. $\sec x = (\tan x + c)y$

C. $y \sec x = \tan x + c$

D. $y \tan x = \sec x + c$

Answer: B

Watch Video Solution

3. Let I be the purchase value of an equipment and V(t) be the value after it has been used for t years. The value V(t) depreciates at a rate given by differential equation $\left(dV\frac{t}{dt} = -k(T-t)\right.$, where $k > 0$ is a constant and T is the total life in years of the equipment. Then the scrap value V(T) of the equipment is : (1) $T^2 - \frac{1}{k}$ (2) $I - \frac{kT^2}{2}$ (3) $I - \frac{k(T-t)^2}{2}$ (4) e^{-kT}

A. e^{-kT}

B. $T^2 - \frac{I}{k}$

C. $I - \frac{kT^2}{2}$

D. $I - \frac{k(T-t)^2}{2}$

Answer: C

Watch Video Solution

4. If $\frac{dy}{dx} = y + 3$ and $y(0) = 2$, then y(ln 2) is equal to

A. -2

B. 7

C. 5

D. 13

Answer: B

Watch Video Solution

5. A spherical balloon is filled with 4500p cubic meters of helium gas. If a leak in the balloon causes the gas to escape at the rate of 72π cubic meters per minute, then the rate (in meters per minute) at which the radius of the balloon decreases 49 minutes after the leakage began is (1) $\frac{9}{7}$ (2) $\frac{7}{9}$ (3) $\frac{2}{9}$ (4) $\frac{9}{2}$

A. $6/7$

B. $4/9$

C. $2/9$

D. None of these

Answer: C

Watch Video Solution

6. The population p(t) at time t of a certain mouse species satisfies the differential equation $\left(dp\frac{t}{dt} = 0.5p(t) - 450\right.$ If $p(0) = 850$, then the time at which the population becomes zero is (1) 2 ln 18 (2) ln 9 (3) $\frac{1}{2}$ ln 18 (4) ln 18

A. 2 ln 18

B. ln 9

C. $\frac{1}{2}$ ln 18

D. ln 18

Answer: A

Watch Video Solution

7. At present, a firm is manufacturing 2000 items. It is estimated that the rate of change of production P w.r.t. additional number of workers x is given by $\frac{dP}{dx} = 100 - 12\sqrt{x}.$ If the firm employs 25 more workers, then the new level of production of items is (1) 3000 (2) 3500 (3) 4500 (4) 2500

A. 2500

B. 3000

C. 3500

D. 4500

Answer: C

Watch Video Solution

8. Let the population of rabbits surviving at a time t be governed by the differential equation $\left(dp\frac{t}{dt} = \frac{1}{2}p(t) - 200.\right.$ If $p(0) = 100$, then p(t) equals (1) $400 - 300e^{t/2}$ (2) $300 - 200e^{-t/2}$ (3) $600 - 500e^{t/2}$ (4) $400 - 300e^{-t/2}$

A. $40 - 300e^{t/2}$

B. $200 - 200e^{-t/2}$

C. $600 - 500e^{t/2}$

D. $400 - 300e^{-t/2}$

Answer: A

Watch Video Solution

9. Let y(x) be the solution of the differential equation $(x \log x)\frac{dy}{dx} + y = 2x \log x, (x \geq 1)$, Then y(e) is equal to

A. e

B. 0

C. 2

D. 2e

Answer: C

Watch Video Solution

10. If a curve $y = f(x)$ passes through the point $(1, -1)$ and satisfies the differential equation , $y(1 + xy)dx = xdy$, then $f\left(-\frac{1}{2}\right)$ is equal to: (1) $-\frac{2}{5}$ (2) $-\frac{4}{5}$ (3) $\frac{2}{5}$ (4) $\frac{4}{5}$

A. $-\frac{4}{5}$

B. $\frac{2}{5}$

C. $\frac{4}{5}$

D. $-\frac{2}{5}$

Answer: C

Watch Video Solution

11. If $(2 + \sin x)\frac{dy}{dx} + (y + 1)\cos x = 0$ and $y(0) = 1$, then $y\left(\frac{\pi}{2}\right)$ is equal to

A. $\frac{4}{3}$

B. $\frac{1}{3}$

C. $-\frac{3}{8}$

D. $-\frac{1}{3}$

Answer: B

Watch Video Solution

12. Let $y = g(x)$ be the solution of the differential equation $\sin x\left(\frac{dy}{dx}\right) + y\cos x = 4x, If y\left(\frac{\pi}{2}\right) = 0$, then y(pi/6)` is equal to

A. $-\frac{4}{9}\pi^2$

B. $\frac{4}{9\sqrt{3}}\pi^2$

C. $-\frac{8}{9\sqrt{3}}\pi^2$

D. $-\frac{8}{9}\pi^2$

Answer: D

Watch Video Solution

JEE Advanced Previous Year

1. A curve passes through the point $\left(1, \frac{\pi}{6}\right)$. Let the slope of the curve at each point (x, y) be $\frac{y}{x} + \sec\left(\frac{y}{x}\right), x > 0$. Then the equation of the curve is

A. $\sin\left(\frac{y}{x}\right) = \log x + \frac{1}{2}$

B. $\operatorname{cosec}\left(\frac{y}{x}\right) = \log x + 2$

C. $\frac{\sec(2y)}{x} = \log x + 2$

D. $\frac{\cos(2y)}{x} = \log x + \frac{1}{2}$

Answer: A

Watch Video Solution

2. The function $y = f(x)$ is the solution of the differential equation $\frac{dy}{dx} + \frac{xy}{x^2 - 1} = \frac{x^4 + 2x}{\sqrt{1 - x^2}}$ in $(-1, 1)$ satisfying $f(0) = 0$. Then $\int_{\frac{\sqrt{3}}{2}}^{\frac{\sqrt{3}}{2}} f(x)dx$ is (a) $(b)(c)(d)\frac{\pi}{e}3(f)(g) - (h)\frac{(i)\sqrt{(j)3(k)}(l)}{m}2(n)(o)(p)$ (q) (b) $(r)(s)(t)\frac{\pi}{u}3(v)(w) - (x)\frac{(y)\sqrt{(z)3(aa)}(bb)}{cc}4(dd)(ee)(ff)$ (gg) (c) $(d)(e)(f)\frac{\pi}{g}6(h)(i) - (j)\frac{(k)\sqrt{(l)3(m)}(n)}{o}4(p)(q)(r)$ (s) (d) $(t)(u)(v)\frac{\pi}{w}6(x)(y) - (z)\frac{(aa)\sqrt{(bb)3(cc)}(dd)}{ee}2(ff)(gg)(hh)$ (ii)

A. $\frac{\pi}{3} - \frac{\sqrt{3}}{2}$

B. $\frac{\pi}{3} - \frac{\sqrt{3}}{4}$

C. $\frac{\pi}{6} - \frac{\sqrt{3}}{4}$

D. $\frac{\pi}{6} - \frac{\sqrt{3}}{2}$

Answer: B

Watch Video Solution

3. If $y = y(x)$ satisfies the differential equation $8\sqrt{x}\left(\sqrt{9+\sqrt{x}}\right)dy = \left(\sqrt{4+\sqrt{9+\sqrt{x}}}\right)^{-1} dx, x > 0 and y(0) = \sqrt{7},$ then $y(256) =$ 16 (b) 80 (c) 3 (d) 9

A. 3

B. 9

C. 16

D. 80

Answer: A

Watch Video Solution

4. If $y(x)$ satisfies the differential equation $y' - y\tan x = 2x sec x$ and $y(0) = 0$, then

A. $y\left(\frac{\pi}{4}\right) = \frac{\pi^2}{8\sqrt{2}}$

B. $y'\left(\frac{\pi}{4}\right) = \frac{\pi^2}{18}$

C. $y\left(\frac{\pi}{3}\right) = \frac{\pi^2}{9}$

D. $y'\left(\frac{\pi}{3}\right) = \frac{4\pi}{3} + \frac{2\pi^2}{3\sqrt{3}}$

Answer: A::D

Watch Video Solution

5. Consider the family of all circles whose centers lie on the straight line $y = x$. If this family of circles is represented by the differential equation $Py^{+}Qy' + 1 = 0,$ where P, Q are functions of x, y and $y'\left(herey' = \frac{dy}{dx}, y^{=}\frac{d^2y}{dx^2}\right),$ then which of the following statements is (are) true? (a) $(b)(c)P = y + x(d)$ (e) (b) $(f)(g)P = y - x(h)$ (i) (c) $(d)(e)P + Q = 1 - x + y + y + (f)(g)\left((h)(i)y^{(j)\ '(k)}(l)(m)\right)^{(n)2(o)}(p)$ (r) (s) $(t)(u)P - Q = x + y - y - (v)(w)\left((x)(y)y^{(z)\ '(aa)}(bb)(cc)\right)^{(dd)2(ee)}(f$ (hh)

A. $P = y + x$

B. $P = y - x$

C. $P + Q = 1 - x + y + y' + (y')^2$

D. $P - Q = x + y - y' - (y')^2$

Answer: B::C

Watch Video Solution

6. Let $y(x)$ be a solution of the differential equation $(1 + e^x)y' + ye^x = 1$. If $y(0) = 2$, then which of the following statements is (are) true? (a) $(b)(c)y((d)(e) - 4(f)) = 0(g)$ (h) (b) $(i)(j)y((k)(l) - 2(m)) = 0(n)$ (o) (c) $(d)(e)y((f)x(g))(h)$ (i) has a critical point in the interval $(j)(k)((l)(m) - 1, 0(n))(o)$ (p) (q) $(r)(s)y((t)x(u))(v)$ (w) has no critical point in the interval $(x)(y)((z)(aa) - 1, 0(bb))(cc)$ (dd)

A. $y(-4) = 0$

B. $y(-2) = 0$

C. $y(x)$ has a critical point in the interval $(-1, 0)$

D. $y(x)$ has no critical point in the interval $(-1, 0)$

Answer: A::C

Watch Video Solution

7. A solution curve of the differential equation $(x^2 + xy + 4x + 2y + 4)\left(\frac{dy}{dx}\right) - y^2 = 0$ passes through the point $(1, 3)$ Then the solution curve is

A. intersects $y = x + 2$ exactly at one point

B. intersects $y = x + 2$ exactly at two points

C. intersects $y = (x + 2)^2$

D. does NOT intersect $y = (x + 3)^2$

Answer: A::D

View Text Solution

8. Let $f: R \to R$ and $g: R \to R$ be two non-constant differentiable functions. If $f'(x) = \left(e^{(f(x)-g(x))}\right)g'(x)$ for all x $\in R$ and $f(1) = g(2) = 1$, then which of the following statement(s) is (are) TRUE?

A. $f(2) < 1 - \log_e 2$

B. $f(2) > 1 - \log_e(2)$

C. $g(1) < 1 - \log_e 2$

D. $g(1) < 1 - \log_e 2$

Answer: B::C

Watch Video Solution

9. Let f be a real-valued differentiable function on R (the set of all real numbers) such that $f(1) = 1$. If the $y - \in tercept$ of the tangent at any point $P(x, y)$ on the curve $y = f(x)$ is equal to the cube of the abscissa of P, then the value of $f(-3)$ is equal to_____

Watch Video Solution

Watch Video Solution

10. Let $y'(x) + y(x)g'(x) = g(x)g'(x), y(0), x \in R,$ where $f'(x)$ denotes $\frac{dy(x)}{dx}$, and $g(x)$ is a given non-constant differentiable function on R with $g(0) = g(2) = 0.$ Then the value of $y(2)$ is_____

Watch Video Solution

11. Let $f: [1, \infty]$ be a differentiable function such that $f(1) = 2.$ If $\int_1^x f(t)dt = 3xf(x) - x^3$ for all $x \geq 1,$ then the value of $f(2)$ is

Watch Video Solution

12. Let $f: R \to R$ be a differentiable function with $f(0) = 0.$ If $y = f(x)$ satisfies the differential equation

$\frac{dy}{dx} = (2 + 5y)(5y - 2),$ then the value of $\lim_{x \to \infty} f(x)$ is.....

View Text Solution

Single Correct Answer Type

1. The order of the differential equation whose general solution is $y = c_1 \cos 2x + c_2 \cos^2 x + c_3 \sin^2 x + c_4$ is

A. 2

B. 4

C. 3

D. None of these

Answer: A

View Text Solution

2. Order of the differential equation whose general solution is $y = \dfrac{ax}{bx + c}$, where a, b, c are arbitrary constants is

A. 1

B. 2

C. 3

D. None of these

Answer: B

View Text Solution

3. If p and q are order and degree of differential equation $y^2\left(\frac{d^2y}{dx^2}\right)^2+3x\left(\frac{dy}{dx}\right)^{\frac{1}{3}}+x^2y^2=\sin x, then$

A. $p>q$

B. $\frac{p}{2}=\frac{q}{2}$

C. $p=q$

D. $p<q$

Answer: D

Watch Video Solution

4. If m and n are the order and degree of the differential equation $(y'')^5 + 4.\frac{(y'')^3}{y'''} + y''' = \sin x, then$

A. m = 3, n = 5

B. m = 3, n = 1

C. m = 3, n = 3

D. m = 3, n = 2

Answer: D

Watch Video Solution

5. If the differenential equation $\frac{dx}{3y+f} + \frac{dy}{px+g} = 0$ represents a family of circle, then p=

A. g

B. f

C. 4

D. 3

Answer: D

Watch Video Solution

6. The general solution of $\frac{dy}{dx} = 1 - x^2 - y^2 + x^2y^2$ is

A. $2\sin^{-1} y = x\sqrt{1 - y^2} + c$

B. $\sin^{-1} y = \frac{1}{2}\sin^{-1} x + c$

C. $\cos^{-1} y = x\cos^{-1} x + c$

D. $\frac{1}{2}\log\left(\frac{1+y}{1-y}\right) = x - \frac{x^3}{3} + c$

Answer: D

Watch Video Solution

7. The solution of the differential equation $e^{-x}(y+1)dy + \left(\cos^2 x - \sin 2x\right)y(dx) = 0$ subjected to the condition that y = 1 when x = 0 is

A. $(y+1) + e^x \cos^2 x = 2$

B. $y + \log y = e^x \cos^2 x$

C. $\log(y+1) + e^x \cos^2 x = 1$

D. $y + \log y + e^x \cos^2 x = 2$

Answer: D

Watch Video Solution

8. The solutio of the differential equation $\left(x^2 - yx^2\right)\frac{dy}{dx} + y^2 + xy^2 = 0$ is

A. $\log\left(\frac{x}{y}\right) = \frac{1}{x} + \frac{1}{y} + c$

B. $\log\left(\frac{y}{x}\right) = \frac{1}{x} + \frac{1}{y} + c$

C. $\log(xy) = \frac{1}{x} + \frac{1}{y} + c$

D. $\log(xy) + \frac{1}{x} + \frac{1}{y} = c$

Answer: A

Watch Video Solution

9. The family of curves passing through $(0, 0)$ and satisfying the differential equation $\frac{y_2}{y_1} = 1 \left(\text{where, } y_n = \frac{d^n y}{dx^n}\right)$ is (A) $y = k$ (B) $y = kx$ (C) $y = k(e^x + 1)$ (C) $y = k(e^x - 1)$

A. y = k

B. y = kx

C. $y = k(e^x + 1)$

D. $y = k(e^x - 1)$

Answer: D

View Text Solution

10. The solution of the differential equation $y^2dx + (x^2 - xy + y^2)dy = 0$ is

A. $\tan^{-1}\left(\frac{x}{y}\right) + In \quad y + C = 0$

B. $2\tan^{-1}\left(\frac{x}{y}\right) + In \quad x + C = 0$

C. $In\left(y + \sqrt{x^2 + y^2}\right) + In \quad y + C = 0$

D. $In\left(x + \sqrt{x^2 + y^2} + C = 0\right.$

Answer: A

Watch Video Solution

11. The solution of differential equation $(1 - xy + x^2y^2)dx = x^2dy$ is

A. tan xy = log |cx|

B. tan (y/x) = tan log |cx|

C. xy = tan log |cx|

D. None of these

Answer: C

Watch Video Solution

12. If y(t) satisfies the differential equation $y'(t) + 2y(t) = 2e^{-2t}, y(0) = 2$ then y(1) equals

A. $\frac{3}{e}$

B. $\frac{3}{e^2}$

C. $\frac{4}{e}$

D. $\frac{4}{e^2}$

Answer: D

Watch Video Solution

13. If $\frac{dy}{dx} - y\log_e 2 = 2^{\sin x}(\cos x - 1)\log_e 2$, then y =

A. $2^{\sin x} + c2^x$

B. $2^{\cos x} + c2^x$

C. $2^{\sin x} + c2^{-x}$

D. $2^{\cos x} + c2^{-x}$

Answer: A

Watch Video Solution

14. If $ye^y dx = \left(y^3 + 2xe^y\right)dy$, $y(0) = 1$, then the value of x when y = 0 is

A. -1

B. 0

C. 1

D. 2

Answer: B

Watch Video Solution

15. If $y_1(x)$ is a solution of the differential equation $\frac{dy}{dx} - f(x)y = 0$, then a solution of the differential equation $\frac{dy}{dx} + f(x)y = r(x)$ is

A. $y = \frac{1}{y_1(x)} \int r(x) y_1(x) dx + \frac{c}{y_1(x)}$

B. $y = y_1(x) \int \frac{r(x)}{y_1(x)} dx + c$

C. $y = \int r(x) y_1(x) dx + c$

D. None of these

Answer: A

View Text Solution

16. The general solution of $x\left(\frac{dy}{dx}\right) + (\log x)y = x^{-\frac{1}{2}\log x}$ is

A. $y = x^{1-\frac{1}{2}\log x} + cx^{-\frac{1}{2}\log x}$

B. $y.\ x^{\frac{1}{2}\log x} = x^{\frac{1}{2}\log x} + c$

C. $y = e^{\frac{(\log x)^2}{2}}(x + c)$

D. $y = e^{\frac{1}{2}(\log x)^2}\left(x^{1-\frac{1}{2}(\log x)} - x^{-\frac{1}{2}\log x}\right) + c$

Answer: A

Watch Video Solution

17. Find the general solution of the differential equation $(1 + \tan y)(dx - dy) + 2xdy = 0$

A. $x(\sin y + \cos y) = \sin y + ce^{y}$

B. $x(\sin y + \cos y) = \sin y + ce^{-y}$

C. $y(\sin x + \cos x) = \sin x + ce^{x}$

D. None of these

Answer: B

Watch Video Solution

18. Solution of differential equation $x^2y - x^3\frac{dy}{dx} = y^4\cos x$ is

A. $x^2y^{-3} = 2\sin x + c$

B. $x^2y^{-3} = 3\cos x + c$

C. $x^3y^{-3} = 3\sin x + c$

D. $x^2y^3 = 3\sin x + cx^2y$

Answer: C

Watch Video Solution

19. Suppose a solutions of the differential equation $(xy^3 + x^2y^7)\frac{dy}{dx} = 1$ satisfies the initial conditions $y\left(\frac{1}{4}\right) = 1$. Then the value of $\frac{dy}{dx}$ when $y = -1$ is

A. $-\frac{3}{20}$

B. $-\frac{20}{3}$

C. $-\frac{5}{16}$

D. $-\frac{16}{5}$

Answer: D

View Text Solution

20. The general solution of the differential equation $\frac{dy}{dx} = y\tan x - y^2 \sec x$ is

A. $\tan x = (c + \sec x)y$

B. $\sec y = (c + \tan y)x$

C. $\sec x = (c + \tan x)y$

D. None of these

Answer: C

Watch Video Solution

21. The solution of differential equation $x^2(xdy + ydx) = (xy - 1)^2 dx$ is (where c is an arbitrary constant)

A. $xy - 1 = cx$

B. $xy - 1 = cx^2$

C. $\frac{1}{xy - 1} = \frac{1}{x} + c$

D. None of these

Answer: C

View Text Solution

22. Solution of the differential $(x + 2y^3) = \frac{dx}{dy} y$ is

A. $x = y^2(c + y^2)$

B. $x = y(c - y^2)$

C. $x = 2y(c - y^2)$

D. $x = y(c + y^2)$

Answer: D

View Text Solution

23. General solution of differential equation $x^2\left(x + y\frac{dy}{dx}\right) + \left(x\frac{dy}{dx} - y\right)\sqrt{x^2 + y^2} = 0$ is

A. $\frac{1}{\sqrt{x^2 + y^2}} + \frac{y}{x} = c$

B. $\sqrt{x^2 + y^2} - \frac{y}{x} = c$

C. $\sqrt{x^2 + y^2} + \frac{y}{x} = c$

D. $2\sqrt{x^2 + y^2} + \frac{y}{x} = c$

Answer: C

View Text Solution

24. Solution of the differential y' = $\frac{3yx^2}{x^3+2y^4}$ is

A. $x^3y^{-1} = \frac{2}{3}y^3 + c$

B. $x^2y^{-1} = \frac{2}{3}y^3 + c$

C. $xy^{-1} = \frac{2}{3}y^3 + c$

D. None of these

Answer: A

Watch Video Solution

25. For $y > 0$ and $x \in R$, $ydx + y^2dy = xdy$ where y = f(x). If f(1)=1, then the value of f(-3) is

A. 1

B. 2

C. 3

D. 4

Answer: C

Watch Video Solution

26. An equation of the curve satisfying $xdy - ydx = \sqrt{x^2 - y^2}dx$ and y(1) = 0 is

A. $y = x^2 \log|\sin x|$

B. $y = x \sin(\log|x|)$

C. $y^2 = x(x-1)^2$

D. $y = 2x^2(x-1)$

Answer: B

Watch Video Solution

27. The solution of $\left(y\left(1+x^{-1}\right)+\sin y\right)dx+(x+\log x+x\cos y)dy=0$ is

A. $\left(1+y^{-1}\sin y\right)+x^{-1}\log x=c$

B. $(y+\sin y)+xy\log x=C$

C. $xy+y\log x+x\sin y=C$

D. None of these

Answer: C

Watch Video Solution

28. The solution of $(1+x)\dfrac{dy}{dx}+1=e^{x-y}$ is

A. $e^{y}(x+1)=c$

B. $e^{y}(x+1)=e^{x}+c$

C. $e^{y}(x+1)=ce^{x}$

D. $(x+1) = e^x + c$

Answer: B

Watch Video Solution

29. The solution of differential equation $x\sec\left(\frac{y}{x}\right)(ydx + xdy) = \text{y cosec}\left(\frac{y}{x}\right)(xdy - ydx)$ is

A. $xy = \text{c cosec}\left(\frac{y}{x}\right)$

B. $xy^2\sin\frac{y}{x} = c$

C. $xy\text{cosec}\frac{y}{x} = c$

D. $xy = c\sin\left(\frac{x}{y}\right)$

Answer: C::D

Watch Video Solution

30. The general solution of the differential equation $\sqrt{1-x^2y^2}dx = ydx + xdy$ is

A. $\sin(xy) = x + c$

B. $\sin^{-1}(xy) + x = c$

C. $\sin(x + c) = xy$

D. $\sin(xy) + x = c$

Answer: C

Watch Video Solution

31. Solve $(1 + xy)ydx + (1 - xy)xdy = 0$

A. $\frac{x}{y} + \frac{1}{xy} = k$

B. $\log\left(\frac{x}{y}\right) = \frac{1}{xy} + k$

C. $\frac{x}{y} - \frac{1}{xy} = k$

D. $\log\left(\frac{y}{x}\right) = xy + k$

Answer: B

Watch Video Solution

32. Solution of the differential equation $\frac{dy}{dx} = \frac{y^3}{e^{2x} + y^2}$, is

A. $e^{-2x}y^2 + 2In|y| = c$

B. $e^{2x}y^2 = 2In|y| + c$

C. $e^x + In|y| = c$

D. None of these

Answer: A

Watch Video Solution

33. A popular grows at the rate of 10% of the population per year. How long does it take for the population to doble ?

A. 2 log 10 years

B. 20 log 2 years

C. 10 log 2 years

D. 5 log 2 years

Answer: C

View Text Solution

34. A tangent drawn to the curve y = f(x) at P(x, y) cuts the x and y axes at A and B, respectively, such that AP : PB = 1 : 3. If f(1) = 1 then the curve passes through $\left(k, \frac{1}{8}\right)$ where k is

A. 1

B. 2

C. 3

D. 4

Answer: B

View Text Solution

35. A curve 'C' with negative slope through the point(0,1) lies in the I Quadrant. The tangent at any point 'P' on it meets the x-axis at 'Q'. Such that $PQ = 1$. Then

The curve in parametric form is

A. $x = \cos\theta + In\tan(\theta/2), y = \sin\theta$

B. $x = -\cos\theta + In\tan(\theta/2), y = \sin\theta$

C. $x = -\cos\theta - In\tan(\theta/2), y = \sin\theta$

D. None of these

Answer: C

Watch Video Solution

36. Tangent to a curve intercepts the y-axis at a point P. A line perpendicular to this tangent through P passes through another point (1,0). The differential equation of the curve is (a) $(b)(c)y(d)\frac{(e)dy}{f}((g)dx)(h)(i) - x(j)(k)\left((l)(m)(n)\frac{(o)dy}{p}((q)dx)(r)(s)(t\right.$ (y) (b) *[Math Processing Error]* (eee) (c) $(d)(e)y(f)\frac{(g)dx}{h}((i)dy)(j)(k) + x = 1(l)$ (m) (d) None of these

A. $y.\ \frac{dy}{dx} - x\left(\frac{dy}{dx}\right)^2 = 1$

B. $x\frac{d^2y}{dx^2} + \left(\frac{dy}{dx}\right)^2 = 1$

C. $y.\ \frac{dx}{dy} + x = 1$

D. None of these

Answer: A

Watch Video Solution

37. The orthogonal trajectories of the family of curves an $a^{n-1}y = x^n$ are given by (A) $x^n + n^2y = cons\tan t$ (B) $ny^2 + x^2 = cons\tan t$ (C)

$n^2x + y^n = cons\tan t$ (D) $y = x$

A. $x^n + n^2y$ = const

B. $ny^2 + x^2$ = const

C. $n^2x + y^n$ = const

D. $n^2x - y^n$ = const

Answer: B

View Text Solution

Multiple Correct Answer Type

1. The differential equation for the family of curves $y = c\sin x$ can be given by

A. $\left(\frac{dy}{dx}\right)^2 = y^2\cot^2 x$

B. $\left(\frac{dy}{dx}\right)^2 - \left(\sec x\frac{dy}{dx}\right)^2 + y^2 = 0$

C. $\left(\frac{dy}{dx}\right)^2 = \tan^2 x$

D. $\frac{dy}{dx} = y \cot x$

Answer: A::B::D

Watch Video Solution

2. If the solution of the equation $\frac{d^2x}{dt^2} + 4\frac{dx}{dt} + 3x = 0$ given that for $t = 0, x = 0$ and $\frac{dx}{dt} = 12$ is in the form $x = Ae^{-3t} + Be^{-t}$, then

A. $A + B = 0$

B. $A + B = 12$

C. $|AB| = 36$

D. $|AB| = 49$

Answer: A::C

Watch Video Solution

3. The solution of $\left(\frac{dy}{dx}\right)^2 - 2\left(x + \frac{1}{4x}\right)\frac{dy}{dx} + 1 = 0$

A. $y = x^2 + c$

B. $y = \frac{1}{2}In(x) + c, x > 0$

C. $y = \frac{x}{2} + c$

D. $y = \frac{x^2}{2} + c$

Answer: A::B

Watch Video Solution

4. $\left(\frac{dy}{dx}\right)^2 + 2y\cot x\frac{dy}{dx} = y^2$ has the solution

A. $y + \frac{c}{1 + \cos x} = 0$

B. $y = \frac{c}{1 - \cos x}$

C. $x = \sin^{-1}\sqrt{\frac{c}{2y}}$

D. $x = \cos^{-1}\left(\frac{c}{2y}\right)$

Answer: A::B

Watch Video Solution

5. Let $\frac{dy}{dx} + y = f(x)$ where y is a continuous function of x with y(0) = 1 and $f(x) = \begin{cases} e^{-x} & \text{if } o \leq x \leq 2 \\ e^{-2} & \text{if } x > 2 \end{cases}$ Which of the following hold(s) good ?

A. $y(1) = 2e^{-1}$

B. $y'(1) = -e^{-1}$

C. $y(3) = -2e^{-3}$

D. $y'(3) = -2e^{-3}$

Answer: A::B::D

View Text Solution

6. A differentiable function satisfies $f(x) = \int_0^x (f(t)\cot t - \cos(t-x))dt.$

Which of the following hold(s) good?

A. f(x) has a minimum value 1 - e

B. f(x) has a maximum value 1 - e^{-1}

C. $f''\left(\frac{\pi}{2}\right) = e$

D. $f'(0) = 1$

Answer: A::B::C

View Text Solution

7. y = f(x) which has differential equation $y(2xy + e^x)dx - e^x dy = 0$ passing through the point (0,n 1). Then which of the following is/are true about the function?

A. $x = 1 + \sqrt{2}$ is point of local maxima

B. $x = 1 - \sqrt{2}$ is point of local minima

C. $\lim_{x \to \infty} f(x) = -\infty$

D. $\lim_{x \to -\infty} f(x) = 0$

Answer: A::B::C::D

View Text Solution

8. Suppose a curve whose sub tangent is n times the abscissa of the point of contact and passes through the point (2, 3). Then

A. for n = 1, equation of the curve is $2y = 3x$

B. for n = 1, equation of the curve is $2y^2 = 9x$

C. for n = 2, equation of the curve is $2y = 3x$

D. for n = 2, equation of the curve is $2y^2 = 9x$

Answer: A::D

View Text Solution

9. Let C be a curve such that the normal at any point P on it meets x-axis and y-axis at A and B respectively. If BP : PA = 1 : 2 (internally) and the curve passes through the point (0, 4), then which of the following alternative(s) is/are correct?

A. The curves passes through $\left(\sqrt{10},\ -6\right)$.

B. The equation of tangent at $\left(4,\ 4\sqrt{3}\right)$ is $2x + \sqrt{3}y = 20$.

C. The differential equation for the curve is yy' + 2x = 0.

D. The curve represents a hyperbola.

Answer: A::D

View Text Solution

10. The normal at a general point (a, b) on curve makes an angle θ with x-axis which satisfies $b\left(a^2 \tan\theta - \cot\theta\right) = a\left(b^2 + 1\right)$. The equation of curve can be

A. $y = e^{x^2/2} + c$

B. $\log ky^2 = x^2$

C. $y = ke^{x^2/2}$

D. $x^2 - y^2 = k$

Answer: B::C::D

View Text Solution

Comprehension Type

1. Tangent is drawn at the point (x_i, y_i) on the curve $y = f(x)$, which intersects the x-axis at $(x_{i+1}, 0)$. Now, again a tangent is drawn at (x_{i+1}, y_{i+1}) on the curve which intersect the x-axis at $(x_{i+2}, 0)$ and the process is repeated n times, i.e. $i = 1, 2, 3, \ldots n$. If $x_1, x_2, x_3, \ldots x_n$ from an arithmetic progression with common difference equal to $(\log)_2 e$ and curve passes through $(0, 2)$. Now if curve passes through the point $(-2, k)$, then the value of k is____

A. (1, 4)

B. (5, 1/16)

C. (2, 1/2)

D. None of these

Answer: B

Watch Video Solution

2. Tangent is drawn at the point (x_i, y_i) on the curve y = f(x), which intersects the x-axis at $(x_{i+1}, 0)$. Now again tangent is drawn at (x_{i+1}, y_{i+1}) on the curve which intersects the x-axis at $(x_{i+2}, 0)$ and the process is repeated n times i.e. i = 1, 2, 3,.....,n.

If $x_1, x_2, x_3, \ldots, x_n$ form a geometric progression with common ratio equal to 2 and the curve passes through (1, 2), then the curve is

A. circle

B. hyperbola

C. ellipse

D. parabola

Answer: B

View Text Solution

Question Bank

1. Find the real value of m for which the subsititution $y = u^m$ will transform the differential equation $2x^4 y \frac{dy}{dx} + y^4 = 4x^6$ in to a homogenous equation.

Watch Video Solution

2. A function $y = f(x)$ satisfies the differential equation $\frac{dy}{dx} + x^2 y = -2x, f(1) = 1.$ The value of $\left|f''(1)\right|$ is

Watch Video Solution

3. If the differential equation representing the family of curves $y = C_1 \cos 2x + C_2 \cos^2 x + C_3 \sin^2 x + C_4$ is $\lambda y' = y'' \tan 2x$, then λ is

Watch Video Solution

4. Given $y(0) = 2000$ and $\frac{dy}{dx} = 32000 - 20y^2$, then find the value of $\lim_{x \to \infty} y(x)$.

Watch Video Solution

5. Number of values of $m \in N$ for which $y = e^{mx}$ is a solution of the differential equation $\frac{d^3y}{dx^3} - 3\frac{d^2y}{dx^2} - 4\frac{dy}{dx} + 12y = 0$ (a) 0 (b) 1 (c) 2 (d) More than 2

Watch Video Solution

6. If $x(t)$ is a solution of $\frac{(1+t)dy}{dx} - ty = 1$ and $y(0) = -1$ then $y(1)$ is (a) $(b)(c) - (d)\frac{1}{e}2(f)(g)(h)$ (i) (b) $(j)(k)e + (l)\frac{1}{m}2(n)(o)(p)$ (q) (c) $(d)(e)e - (f)\frac{1}{g}2(h)(i)(j)$ (k) (d) $(l)(m)(n)\frac{1}{o}2(p)(q)(r)$ (s)

Watch Video Solution

7. Let $y = f(x)$ be a function satisfying the differential equation $\frac{xdy}{dx} + 2y = 4x^2$ and $f(1) = 1$. Then $f(-3)$ is equal to

Watch Video Solution