doubtnut
India's Number 1 Education App

BIOLOGY

BOOKS - TRUEMAN BIOLOGY

BIOTECHNOLOGY : PRINCIPLES AND PROCESSES

Multiple Choice Questions

1. Biotechnology utilizes new organisms developed from present organisms utilizing

A. mutations

B. recombinant DNA technology

C. both (1) and (2) correct

D. none of these

Answer: C

Watch Video Solution

2. Which of the following organelles is related to genetic engineering?

A. Plaastids

B. Plasmids

C. Mutations

D. Hybrid vigour

Answer: B

Watch Video Solution

3. Genetic engineering is possible because

A. the phenomenon of transduction in bacteria is well understood

B. restriction endonuclease purified from bacteria can be used in vitro

C. we can see DNA at specific sites by endonuclease like DNAase I

D. we can see DNA by electron microscope

Answer: B

Watch Video Solution

4. Two bacteria found to be very useful in genetic engineering experiments are

A. Nitrosomonas and Klebsiella

B. Nitrobacter and Azotobacter

C. Rhizobium and Diplococcus

D. Escherichia and Agrobacterium

Answer: D

Watch Video Solution

5. Noble prize of 1978 for restriction endonuclease technology was given to :

A. Temin and Baltimore

B. Milstein and Kohler

C. Arber, Nathans and Smith

D. Holley, Khorana and Nirenberg

Answer: C

Watch Video Solution

6. Which of the following scientists won the Nobel Prize for the development of polymerase chain reaction (PCR) in the year 1993?

A. Cesar Milstein

B. Philip Sharp

C. Susumu Tonegawa

D. Kary Mullis

Answer: D

Watch Video Solution

Watch Video Solution

7. The polymerase chain reaction (PCR) is a powerful technique

A. mutase genes

B. amplify genes

C. inhibit DNA synthesis

D. induce protein synthesis

Answer: B

Watch Video Solution

8. Advancement in genetic engineering has been possible due to :

A. oncogenes

B. exonucleases

C. transposons

D. endonucleases

Answer: D

Watch Video Solution

9. What is true of plasmids?

A. They are found in viruses

B. They are main parts of chromosomes

C. They are widely used in gene transfer

D. They contain genes for vital activities

Answer: C

Watch Video Solution

10. Genetic engineering is possible because

A. DNA polymerase

B. Reverse transcriptase

C. DNA ligase

D. RNA synthetase

Answer: C

Watch Video Solution

11. Artificial synthesis of DNA done by

A. Wilkinson

B. Kornberg

C. Franklin

D. Watson & Crick

Answer: B

Watch Video Solution

12. In the process of recombinant DNA technology, the isolated foreign DNA is inserted into another DNA molecule known as

A. DNA vector

B. RNA vector

C. protein vector

D. cloning vector

Answer: D

Watch Video Solution

13. The technique for breakage of DNA fragment and inserting it into another DNA molecule, is related to

A. gene splicing

B. gene cloning

C. gene typing

D. DNA finger printing

Answer: B

Watch Video Solution

14. Extrachromosomal self replicating double stranded circular DNA in bacterial cell is called

A. plasmid

B. cosmid

C. phasmid

D. all of these

Answer: D

Watch Video Solution

15. First succesful animal clone was

A. Molly (a sheep)

B. Polly (a sheep)

C. Chance (a bull)

D. Dolly (a sheep)

Answer: D

Watch Video Solution

16. Ligase helps in

A. removal of few genes

B. translation

C. inserting few genes in DNA

D. bringing transversion in chromosomes

Answer: C

Watch Video Solution

17. Construction of a recombinant, DNA involves

A. cleaving of a recombinant DNA involves with 'endonuclease' alone

B. cleaving DNA segments with 'endonuclease' and rejoining them with 'ligase'

C. cleavig DNA segments with 'ligase' and rejoining them with 'endonuclease'

D. cleaving and rejoining DNA segments with 'ligase' alone

Answer: B

Watch Video Solution

18. Who is regarded as 'father of Genetic engineering'?

A. Cohen

B. Boyer

C. Berg

D. Smith

Answer: C

Watch Video Solution

19. The term biotechnology was given in 1917 by

A. Arber

B. Nathans

C. Karl Ereky

D. Kornberg

Answer: C

Watch Video Solution

20. Cutting of DNA at specific location by restriction enzymes is populary called "moleculars scissors". The cut piece of DNA is linked with the plasmid DNA called

A. reactor

B. vector

C. invertor

D. protractor

Answer: B

Watch Video Solution

21. How many types of restriction endonucleases are found? Why they are called as molecular scissors?

A. Two types

B. Three types

C. Four types

D. Five types

Answer: C

Watch Video Solution

22. Why type ll restriction enzymes are used in recombinant DNA technology?

A. Type - I

B. Type II

C. Type -III

D. All of the above

Answer: B

Watch Video Solution

Watch Video Solution

23. The first restriction endonuclease was:

A. EcoRII

B. Hin d-II

C. Hin d-III

D. Ava I

Answer: B

Watch Video Solution

24. The restriction "nuclease inspects" the length of a DNA sequence special sequence in the DNA recognised by restriction endonuclease is called :

A. nucleotide sequence

B. nucleoside sequence

C. palindromic nucleotide sequence

D. both (1) and (2)

Answer: C

Watch Video Solution

25. Who is the father of biotechnology in India ?

A. Prof of V.L. Chopra

B. Dr. Lalji Singh

C. E.J. Butler

D. S.C. Maheshwari

Answer: A

Watch Video Solution

26. Taq polymerase enzyme is used in

A. restriction mapping

B. gene cloning

C. PCR

D. all of these

Answer: C

Watch Video Solution

27. Which of the following is a method of gene transfer ?

A. Microinjection

B. gene gun

C. Electroporation

D. All of these

Answer: D

Watch Video Solution

28. 'Lal Bahadur Shastri centre for Advanced Research in Biotechnology" is situated at

A. Delhi

B. Mumbai

C. Banglore

D. Chandigarh

Answer: A

Watch Video Solution

29. A gene carried by recombinant DNA is cloned when

A. its host bacterium divides by binary fission

B. it is transcribed

C. it is fragmented by restriction enzymes

D. it is hybridized

Answer: A

Watch Video Solution

30. In recombinant DNA technology, a plasmid vector must be cleaved by

A. four separate enzymes

B. modified DNA ligase

C. a heated alkaline solution

D. the same enzyme that cleaves the donor genes

Answer: D

Watch Video Solution

31. Becoming an expert on gel electrophoresis, you are asked to examine a gel for a colleague. Where would you find the smallest segments of DNA ?

A. Near the positive electrode, farthest away from the wells

B. Near the negative electrode, close to the wells.

C. Near the top, near the negative pole.

D. Near the middle, they tend to slow down after the first few minutes.

Answer: A

Watch Video Solution

32. Plasmids are used in genetic engineering because they are

A. easily available

B. able to replicate

C. able to integrate

D. inert

Answer: B

Watch Video Solution

33. Cloning is means to

A. replace original genotype

B. preserve genotype

C. production of high degree in Escherichia coli

D. none of the above.

Answer: B

Watch Video Solution

34. The palindromes are groups of letters that form the .....when read in both direction forward and backward

A. different words

B. same words

C. alternative words

D. both (1) and (2)

Answer: B

Watch Video Solution

35. Which of the following is a restriction endonuclease?

A. Lipase

B. Amylase

C. Alul

D. Anhydrase

Answer: C

Watch Video Solution

36. Alkaline phosphatase can be isolated from

A. bacteria

B. calf intestine

C. cat intestine

D. both (1) and (2)

Answer: D

Watch Video Solution

37. The DNA polymerase was investigated by

A. Boliver and Rodriguez

B. Korenberg

C. Stanley Cohen ad Herbert Boyer

D. Bert

Answer: B

Watch Video Solution

38. Separation and isolation of DNA fragments can be done by a technique called gel electrophoresis. This technique was developed by :

A. Chamberlain

B. Karl Mullis

C. Tiselius

D. Nathans

Answer: C

Watch Video Solution

39. The first artificial cloning vector was

A. pBR322

B. M13

C. phagemid vectors

D. cosmid Vectors

Answer: A

Watch Video Solution

40. Which one of the following bacteria has found extensive use in genetic engineering work in plants?

A. Clostridium species

B. Xanthomonas citri

C. Bacillus coagulants

D. Agrobacterium tumefaciens

Answer: D

Watch Video Solution

41. Polymerase chain reaction is most useful in

A. DNA synthesis

B. DNA amplication

C. Protein synthesis

D. Aminoacid synthesis

Answer: B

Watch Video Solution

42. Crown gall disease in plants is caused by :

A. Ti plasmid

B. Pi plasmid

C. Bacteria

D. Virus

Answer: A

Watch Video Solution

43. The tumour inducing capacity of Agrobacterium tumefaciens is located in large extrachromosomal plasmids called :

A. Ri plasmid

B. lambda phage

C. pBR 322

D. Ti plasmid

Answer: D

Watch Video Solution

44.

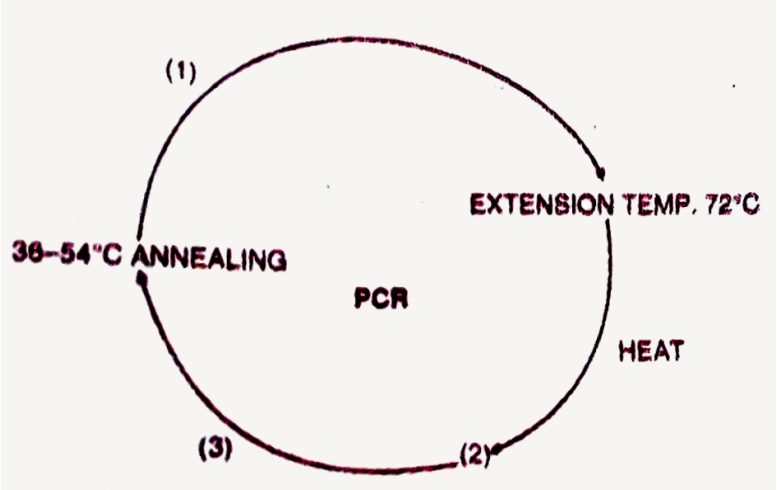

Name the factors or steps indicated with numbers (1), (2) and (3)

A. (1) Taq polymerase (2) Denaturation at $94^\circ C$ (3) Primer

B. (1) Denaturation at $94^\circ C$ (2) Taq polymerase (3) Primer

C. (1) Primer (2) Denaturation at $94^\circ C$ (3) Taq polymerase

D. (1) Taq polymerase (2) Extension (3) Ligation

Answer: A

Watch Video Solution

45. At which stage of meiosis, recombinant DNA is made?

A. Zygote

B. Diplotene

C. Metaphase I

D. Pachytene

Answer: D

Watch Video Solution

46. Large scale production of biotechnological products involves use of

A. bioreactor/fermenter

B. electrophoresis

C. RFLP

D. PCR

Answer: A

Watch Video Solution

47. The specific DNA sequence where EcoRI cuts is

A. GATTCG

B. GAATTC

C. GTTCAA

D. TTCCAA

Answer: B

Watch Video Solution

48. Cryopreservation is done at temperature

A. $-140^{\circ} C$

B. $-196^{\circ} C$

C. $-120^{\circ} C$

D. $-180^{\circ} C$

Answer: B

Watch Video Solution

49. First step in genetic engineering is

A. isolation of RNA

B. isolation of protein

C. isolation of genetic material

D. purification of protein

Answer: C

Watch Video Solution

50. Restriction enzymes are isolated chiefly from

A. Prokaryotes

B. protists

C. protozoans

D. fungi

Answer: A

Watch Video Solution

51. Which of the following recent techniques is used for separating fragments of DNA ?

A. northern bloting

B. southern bloting

C. eastern bloting

D. western bloting

Answer: B

Watch Video Solution

52. Synthetic seeds are

A. chemical seed

B. encapsulated somatic embryos

C. clone

D. none above

Answer: B

Watch Video Solution

53. Circular DNA is present in

A. chloroplast

B. mitochondria

C. plasmid

D. all the above

Answer: D

Watch Video Solution

54. ELISA test is used to

A. separate viral RNA

B. purify proteins

C. isolate DNA

D. identify specific proteins

Answer: D

Watch Video Solution

55. The enzymes used for separating the cells for protoplast culture are

A. cellulase and pectinase

B. protease and lipase

C. gyrase and helicase

D. endonuclease and ligase

Answer: A

Watch Video Solution

56. The vectorless gene transfer includes

A. Particle gun

B. microinjection

C. electroporation

D. all the above

Answer: D

Watch Video Solution

57. Electrophoresis and Southern blotting etchniques are used in

A. DNA fingerprinting

B. Gene synthesis

C. Gene cloning

D. All of these

Answer: A

Watch Video Solution

58. In plasmid pBR 322, 'BR' stands for

A. experiment number

B. plasmid number

C. name of scientists

D. name of animal

Answer: C

Watch Video Solution

59. Restriction endonuclease cuts

A. ds-DNA

B. ss-DNA

C. single strand of ds-DNA

D. both (2) and (3)

Answer: A

Watch Video Solution

60. Who first discovered the restriction endonuclease?

A. Smith

B. Jacob

C. Lwoff

D. Hounsfield

Answer: A

Watch Video Solution

61. Restriction endonucleases (Molecular Scissors) are utilised in genetic engineering technique as

A. molecular build up nucleotides in tandem

B. molecular scalpels for cutting DNA break up

C. molecular scalpels for cutting DNA at specific sites

D. molecular cement for combining DNA bits into long chains

Answer: C

Watch Video Solution

62. First restriction enzyme was isolated from

A. E. coli

B. Haemophilus influenzae

C. Pseudomonas

D. Xanthomonas

Answer: B

Watch Video Solution

63. Who first reported of restriction enzyme in bacterial cells?

A. Arber

B. Laderberg

C. Smith

D. Sanger

Answer: A

Watch Video Solution

64. Genetic engineering is :

A. Plastic surgery

B. Addition or removal of genes

C. Study of extranuclear genes

D. All the above

Answer: C

Watch Video Solution

65. Foreign DNA is alos called

A. vechicle DNA

B. passenger Dna

C. r-DNA

D. Vector DNA

Answer: B

Watch Video Solution

66. In rous sacroma virus, the flow of information is form

A. DNA $\rightarrow$ RNA $\rightarrow$ Proteins

B. RNA $\rightarrow$ RNA $\rightarrow$ Proteins

C. RNA $\rightarrow$ DNA $\rightarrow$ RNA $\rightarrow$ Proteins

D. RNA $\rightarrow$ DNA $\rightarrow$ Proteins

Answer: C

Watch Video Solution

67. What is unique to DNA alone

A. Denaturation and Renaturation

B. Polymer complex

C. Replication

D. Resistance to temperature changes

Answer: A

Watch Video Solution

68. Best cloning organism for genetic engineering and biotechnology is

A. Agrobacterium

B. Pseudomonas

C. E. coli

D. Lambda phage

Answer: C

Watch Video Solution

69. A bioreactor is

A. atomic reactor

B. large vessel to grow cells

C. BOD incubator

D. COD incubator

Answer: C

Watch Video Solution

70. The technique in which foregin DNA is precipitated over surface of metal particles for passing into target cells is

A. microinjection

B. chemical-mediated gene transfer

C. particle gun

D. electroporation

Answer: C

Watch Video Solution

71. Tm represents

A. temperature of evaporation

B. evaporation of essential oil

C. temperature of DNA denaturation

D. trade-mark of products

Answer: C

Watch Video Solution

72. Molecular markers are

A. Phenotypic trait in a crop

B. differences in essential oil content

C. molecular marks on a plant

D. parameters of molecular biology

Answer: D

Watch Video Solution

73. The process of reverse transcription was brougt to light by the work of :

A. Geroge Bendic and Edward Tatum

B. Garrod

C. H.W - Temin and D.Baltimore

D. R.W. Holy and Grover

Answer: C

Watch Video Solution

74. Who discovered recombinant DNA (rDNA) technology?

A. Har Gobind Khurana

B. James D Watson

C. Stanley Cohen and Herbert Boyer

D. Walter Sutton and Avery

Answer: C

Watch Video Solution

75. One of the key factors, which makes the plasmid the vector in genetic engineering is

A. It is resistant to antibiotics

B. It is resistant to restriction enzymes

C. Its ability to carry a foreign gene

D. Its ability to cause infection in the host

Answer: C

Watch Video Solution

76. Plasmids are suitable vectors for gene cloning because :

A. these are small circular DNA molecules, which can integrate with host chromosomal DNA

B. these are small circular DNA molecules with their own replication origin site

C. these can shuttle between prokaryotic and eukaryotic cells

D. these often carry antibiotic resistance genes

Answer: B

Watch Video Solution

77. Chemical knives of DNA are :

A. endonuclease

B. Polymerase

C. ligase

D. transcriptase

Answer: A

Watch Video Solution

78. Gel electrophoresis is used for

A. construction of r-DNA

B. isolation of DNA

C. cutting of DNA

D. separation of DNA fragments according to their size or length

Answer: D

Watch Video Solution

79. Bacteria protect themselves from viruses by fragmenting viral DNA with

A. Exonuclease

B. Endonuclease

C. DNA ligase

D. Gyrase

Answer: B

Watch Video Solution

80. Ti-plasmids used in genetic engineering is obtained from :

A. Bacillus thuringiensis

B. Agrobacterium rhizogenes

C. Agrobcterium tumefaciens

D. Pseudomonas syringae

Answer: C

Watch Video Solution

81. DNA content is doubled during

A. metaphase

B. interphase

C. prophase

D. telophase

Answer: B

Watch Video Solution

82. GAATTC is the recognization site for which of the following restriction endonuclease

A. Hin d III

B. Eco R 1

C. Bam I

D. Hae III

Answer: B

Watch Video Solution

83. Plants in comparison to animals are more rapidly manipulated by genetic engineering.Select out the most probable reason for this

A. totipotency shown by plant cells

B. single somatic cells can regenrate a whole plant body

C. genetic engineering is supplemented with plant tissue culture techniques

D. All of the above

Answer: D

Watch Video Solution

84. In recombinant DNA technique, the term vector refers to :

A. plasmids that can transfer foreign DNA into a living cell

B. cosmids that can cut DNA at specific base sequence

C. plasmids that can join different DNA fragments

D. cosmids that can degrade harmful proteins

Answer: A

Watch Video Solution

85. The mobile genetic element is

A. transposon

B. mutation

C. endonuclease

D. variation

Answer: A

Watch Video Solution

86. Which of the cell organelle lack membrane ?

A. mesosome

B. mitochondria

C. ribosome

D. liposome

Answer: C

Watch Video Solution

87. Which one of the following palindromic base sequences in DNA can be easily cut a about the middle by some particular restriction enzyme ?

A. 5' _____ CGTTCG _____3'

3' _____ ATGGTA _____ 5'

B. 5' _____ GATATG _____ 3'

3' _____ CTACTA _____ 5'

C. 5' _____ GAATTCC _____ 3'

3' _____CTTAAG _____ 5'

D. 5' _____ CACGTA _____ 3'

3' _____ CTCAGT _____ 5'

Answer: C

Watch Video Solution

88. Genetic engineering has been successfully used for producing:

A. transgenic mice for testing safety of polio vaccine before use in humans

B. transgenic models for studying new treatments for certain cardiac diseases

C. transgenic cow-Rosie which produces high fat milk for making ghee

D. animals like buls for farm work as they have super power

Answer: A

Watch Video Solution

89. In genetic engineering, a DNA segment (gene) of interest, is translated to the host cell through a vector. Consider the following four agents (A-D) in this regard and select the correct option about which one or more of

these can be used as a vector/vectors

Statement

(A) A bacterium (B) Plasmid

(C) Plasmodium (D) Bacteriophage

A. (i), (ii) & (iv)

B. (i) only

C. (i) & (iii)

D. (ii) & (iv)

Answer: D

Watch Video Solution

90. DNA or RNA segment tagged with a radioactive molcule is called

A. vector

B. probe

C. clone

D. plasmid

Answer: B

Watch Video Solution

91. The vector for T-DNA is :

A. Thermus aquaticus

B. Salmonella typhimurium

C. Agrobacterium tumefaciens

D. Escherichia coli

Answer: C

Watch Video Solution

92. Which of the following is a plasmid ?

A. pBR 322

B. Bam HI

C. Sal I

D. Eco RI

Answer: A

Watch Video Solution

93. There is a restriction endonuclease called Eco RI. What does 'co' part in it stand for ?

A. Coelom

B. Coenzyme

C. Coli

D. Colon

Answer: C

Watch Video Solution

94. Which of the following is correctly matched?

A. Agrobacterium tumefaciens - Tumour

B. Thermus aquaticus - Bt - gene

C. pBR322 - Enzyme

D. Ligase - Molecular scissors

Answer: A

Watch Video Solution

95. PCR proceeds in three distinct steps governed by temperature they are in order of :

A. denaturation, annealing, synthesis

B. synthesis, annealing, denaturation

C. annealing, synthesis, denaturation

D. denaturation, synthesis, annealing

Answer: A

Watch Video Solution

96. Restriction enzymes are used to cut

A. single standed RNA

B. double stranded DNA

C. single stranded DNA

D. double stranded RNA

Answer: B

Watch Video Solution

97. Which one of the following technique made it possible to genetically engineering living organisms

A. Hybridization

B. Recombinant DNA techniques

C. X-ray diffraction

D. Heavier isotope labelling

Answer: B

Watch Video Solution

98. Given below is a sample of a portion of DNA strand giving the base sequence on the opposite strands. What is so special shown in it

5'_____GAATTC_____3'
3'_____CTTAAG_____5'

A. replication completed

B. deletion mutaion

C. start codon at the 5' end

D. palindromic sequence of base pairs

Answer: D

Watch Video Solution

99. Agarose extracted from sea weeds finds use in

A. spectrophotometry

B. tissue culture

C. PCR

D. gel electrophoresis

Answer: D

Watch Video Solution

100. cDNA is

A. formed by reverse transcriptase

B. cloned by

C. circular DNA

D. recombinant DNA

Answer: A

Watch Video Solution

101. PCR and restriction Fragements length Polymorphism are the methods for

A. Study of enzymes

B. Genetic transformation

C. DNA sequencing

D. Genetic Fingerprinting

Answer: D

Watch Video Solution

Watch Video Solution

102.

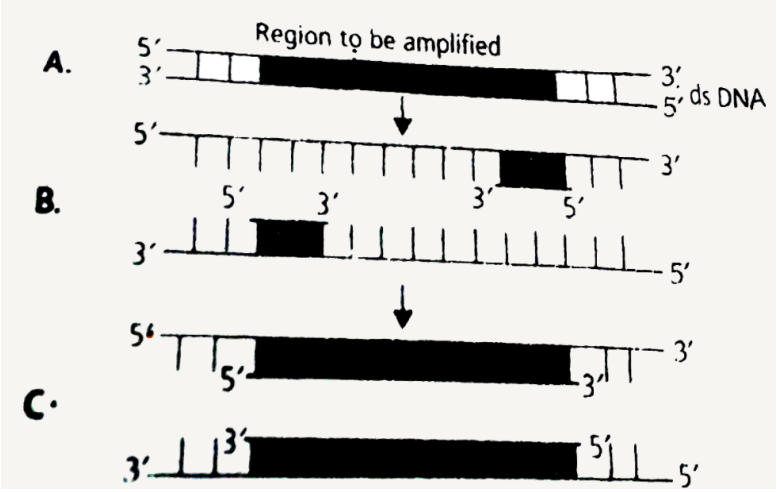

The figure below shown three steps (A, B, C) of Polymerase Chain Reaction (PCR). Select the option giving correct identification to gether with what it represents?

A. B - denaturation at a temperature of about $98^{\circ}C$ separating the two DNA strands

B. A - denaturation at a temperature of about $50^{\circ}C$

C. C - extension in the presence of heat stable DNA polymerase

D. A-annealing with two sets of primers

Answer: A

Watch Video Solution

103. The restriction enzyme(s) used in recombinant DNA technology that makes staggered cuts in DNA leaving sticky ends is/are

A. Eco R I

B. Hind III

C. Bam H I

D. all of these

Answer: D

Watch Video Solution

104. Which one is a true statement regarding DNA polymerase used in PCR

A. It is used to ligate introduced DNA in recipient cell

B. It serves as a selectable marker

C. It is isolated from a virus

D. It remains active at high temperature

Answer: D

Watch Video Solution

105. The usual source of restriction endonucleases used in gene clonning is

A. fungi

B. bacteria

C. plants

D. viruses

Answer: B

Watch Video Solution

106. Restriction enzyme Eco RI cuts the DNA between bases G and A only when the sequence in DNA is

A. GATATC

B. GAATTC

C. GATTCC

D. GAACTT

Answer: B

Watch Video Solution

107. Biolistics (gene-gun) is suitable for

A. disarming pathogen vectors

B. transformation of plant cells

C. constructing recombinant DNA by joining with vectors

D. DNA fingerprinting

Answer: B

Watch Video Solution

108. DNA parts which can switch their position are

A. cistrons

B. transposons

C. introns

D. none of these

Answer: B

Watch Video Solution

109. In a genetic engineering experiment restriction enzymes can be used for :

A. bacterial DNA only

B. viral DNA only

C. any DNA fragment

D. eukaryotic DNA only

Answer: C

Watch Video Solution

110.

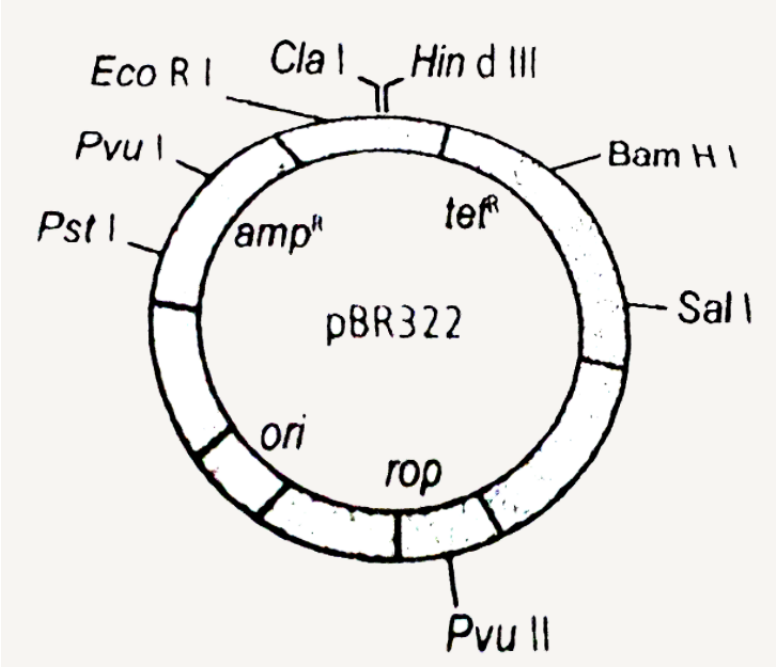

The given figure is the diagrammatic representation of the E. coli vector pBR 322. Which one of the given options correctly

identifies its certain component (s)?

A. ori - original restriction enzyme

B. rop-reduced osomotic pressure

C. Hin d III, Eco R I - selectable markers

D. amp^R, tet^R - antibiotic resistance genes

Answer: D

Watch Video Solution

111. which one of the following is a case of wrong matching?

A. Somatic - Fusion of two hybridization diverse cells

B. Vector DNA - Site for t RNA synthesis

C. Micropropagation - in vitro production of plants in large numbers

D. Callus - Unorganised mass of cells

Answer: B

Watch Video Solution

112. DNA polymerase can be obtained from

A. pBR 322

B. Thermus aquaticus

C. Agrobacterium tumefaciens

D. Retro virus

Answer: B

Watch Video Solution

113. Viruses were first Crystallised by

A. Leeuvenhock

B. Ivanowsky

C. Beijerinck

D. Stanley

Answer: D

Watch Video Solution

114. The colonies of recombinant bacteria appear white in contrast to blue colonies of non-recombinant bacteria because of

A. Insertional inactivation of alphagalactosidase in recombinant

bacteria

B. Inactivation of glycosidase enzyme in recombinant bacteria

C. Non-recombinant bacteria containing beta - galactosidase

D. Insertional inactivation of alphagalac-tosidase in non-recombinant bacteria

Answer: C

Watch Video Solution

115. DNA fragments generated by the restriction endonucleases in a chemical reaction can be separated by

A. Electrophoresis

B. Restriction mapping

C. Centrifugation

D. Polymerase chain reaction

Answer: A

Watch Video Solution

116. Which of the following is not correctly matched for the organism and its cell wall degrading enzyme

A. Algae - Methylase

B. Fungi - Chitinase

C. Bacteria - Lysozyme

D. Plant cells - Cellulase

Answer: A

Watch Video Solution

117. Which vector can clone only a small fragment of DNA?

A. Cosmid

B. Bacterial artificial chromosome

C. Yeast artificial chromosome

D. Plasmid

Answer: D

Watch Video Solution

118. Commonly used vectors for human genome sequencing are

A. T/C Cloning Vectors

B. T - DNA

C. BAC and YAC

D. Expression Vectors

Answer: C

Watch Video Solution

119. The cutting of DNA at specific locations became possible with the discovery of

A. restriction enzymes

B. probes

C. selectable markers

D. ligases

Answer: A

Watch Video Solution

120. The introduction of t-DNA into plants involves

A. altering the pH of the soil, then heat-shocking the plants

B. altering the pH of the soil, then heat - shocking the plants

C. exposing the plants to cold for a brief period

D. allowing the plant roots to stand in water

Answer: A

Watch Video Solution

121. The DNA molecule to which the gene of interest is integrated for cloning is called

A. transformer

B. vector

C. template

D. carrier

Answer: B

Watch Video Solution

122. The taq polymerase enzyme is obtained from

A. Thiobacillus ferroxidans

B. Bacillus subtilis

C. Pseudomonas putida

D. Thermus aquaticus

Answer: D

Watch Video Solution

123. Which of the following is restriction endonuclease ?

A. Protease

B. DNAase I

C. Rnase

D. Hind II

Answer: D

Watch Video Solution

124. Stirred-tank bioreactors have been designed for :

A. purification of product

B. addition of preservatives to the product

C. availability of oxygen throughout the process

D. ensuring anaerobic conditions in the culture vessel

Answer: C

Watch Video Solution

125. A foreign DNA and plasmid cut by the same restriction endonuclease can be joined to form a recombinant plasmid using

A. Eco R I

B. Taq polymerase

C. Polymerase III

D. Ligase

Answer: D

Watch Video Solution

126. Which of the following is not a component of downstream processing

A. Separation

B. Purification

C. Preservation

D. Expression

Answer: D

Watch Video Solution

127. Which of the following restriction enzymes produces blunt ends

A. Sall

B. Eco RV

C. Xhol

D. Hind III

Answer: B

Watch Video Solution

128. The process of separation and purification of expressed protein before marketing is called

A. Upstream processing

B. downstream processing

C. bioprocessing

D. postproduction processing

Answer: B

Watch Video Solution

129. What is the criterion for DNA fragments movement on agarose gel during gel electrophoresis ?

A. The larger the fragment size, the farther it moves

B. the smaller the fragment size, the farther it moves

C. positively charged fragments move to farther end

D. negatively charged fragments do not move

Answer: B

Watch Video Solution

130. A gene whose expression helps to identify transformed cell is known as

A. Selectable marker

B. Vector

C. Plasmid

D. Structural gene

Answer: B

Watch Video Solution

131. The DNA fragments separated on an agarose gel can be visualised after staining with

A. Bromophenol blue

B. Acetocarmine

C. Aniline blue

D. Ethidium bromide

Answer: A

Watch Video Solution

132. Which of the following is commonly used as a vector for introducing a DNA fragment in human lymphocytes ?

A. pBR 322

B. λ phage

C. Ti plasmid

D. Retrovirus

Answer: D

Watch Video Solution

133. The correct order of steps in polymerase chain reaction (PCR) is

A. Cenaturation, Annealing, Extension

B. Denaturation, Extension, Annealling

C. Annealing, Extension, Denaturation

D. Extension, Denaturation, Annealing

Answer: D

Watch Video Solution

134. Give an application of EEG.

Watch Video Solution