doubtnut
India's Number 1 Education App

BIOLOGY

BOOKS - MBD BIOLOGY (ODIA ENGLISH)

LIVING WORLD

Question Bank

1. _____is the highest taxonic category.

A. Species

B. Class

C. Phylum

D. Kingdom

Answer: D

Watch Video Solution

2. A place where dried plants are preserved in a sheet called_____.

A. Herbarium

B. Aquarium

C. Museum

D. Terrarium

Answer: A

Watch Video Solution

3. Scientific name of wheat is:

A. Mangifera indica

B. Triticum aestivum

C. Musca domestica

D. P. pardus

Answer: B

Watch Video Solution

4. All humans reproduce except:

A. Sterile couple

B. Fertile couple

C. Mature couple

D. None

Answer: A

Watch Video Solution

5. Identify the correct sequence of taxonomic categoey.

A. Species $\rightarrow$ Order $\rightarrow$ Phylum $\rightarrow$ Kingdom

B. Genus $\rightarrow$ Species $\rightarrow$ order $\rightarrow$ Kingdom

C. Species $\rightarrow$ Genus $\rightarrow$ Order $\rightarrow$ Phylum

D. Phylum $\rightarrow$ Kingdom $\rightarrow$ Order $\rightarrow$ Class

Answer: C

Watch Video Solution

6. _____is regarded as father of Zoology.

A. aristotle

B. mendel

C. theophrastus

D. leeuwenhoek

Answer: Aristote

Watch Video Solution

7. _____is regarded as father of Modern Taxonomy.

A. aristotle

B. mendel

C. linnaeus

D. carl woose

Answer: Carolous Linnaeus

Watch Video Solution

8. Scientific name of human being is_____.

Watch Video Solution

9. _____are a group of interbreeding natural population.

Watch Video Solution

10. Domain____contains membrane bound nucleus(p1-nuclei)in their cells

Watch Video Solution

11. What term is used for living things?

Watch Video Solution

12. What term is used for biochemical reactions in living cells?

Watch Video Solution

13. What term is used for number and variability of living organisms?

Watch Video Solution

14. Who introduced binomial nomenclature?

Watch Video Solution

15. What is the scientific name of cat?

Watch Video Solution

16. Who introduced the three domain system of classification?

Watch Video Solution

17. What is the unit of classification?

Watch Video Solution

18. Name a place where dried plant specimens are pressed and kept on sheet.

Watch Video Solution

19. Name a place where organisms are preserved using preservatives?

Watch Video Solution

20. Who is regarded as father of Microbiology?

Watch Video Solution

21. Binomial nomenclature includes three words.

Watch Video Solution

22. Worker bees are fertile.

Watch Video Solution

23. Naming of organisms is called biodiversity.

Watch Video Solution

24. Kingdom fungi are included in domain Bacteria.

Watch Video Solution

25. Live specimens are kept in museum.

Watch Video Solution

26. What are characteristics of living things?

Watch Video Solution

27. What are species?

Watch Video Solution

28. What are taxonomic aids?

Watch Video Solution

29. What is a herbarium?

Watch Video Solution

30. How is a key helpful in identification and classification of organisms?

Watch Video Solution

31. What is taxon? Give some examples of taxa at different hierarchical level?

Watch Video Solution

32. Write taxonomic hierarchy of man.

Watch Video Solution

33. Write taxonomic hierarchy of Mango plant.

Watch Video Solution

34. Define the following terms. (i) Genus (ii) Family (iii) Order (iv) Class(v) Phylum

Watch Video Solution