doubtnut
India's Number 1 Education App

BIOLOGY

BOOKS - JMD BIOLOGY (PUNJABI ENGLISH)

P.S.E.B SAMPLE PAPER-2021 (SOLVED)

Exercise

1. Name any two barriers used by human females for birth control.

Watch Video Solution

2. What are the advantages of using condoms ?

Watch Video Solution

3. Mention any two events that are inhibited by the intake of oral contraceptive pills to prevent pregnancy in humans.

Watch Video Solution

4. Name two sexually transmitted disease caused by bacteria.

Watch Video Solution

5. Name two STDs that are not curable.

Watch Video Solution

6. Difference between Mutualism and commensalism.

Watch Video Solution

7. List any three adaptive features evolved in parasites enabling them to live successfully on their hosts.

Watch Video Solution

8. Why is tubectomy considered a contraceptive method?

Watch Video Solution

9.

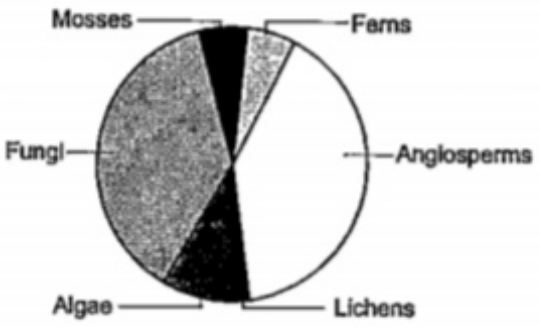

Observe the global biodiversity distribution of major plant taxa in the below diagram and answer the questions that follow:

(b)Why are mosses/ferns so few?Give reason.

Watch Video Solution

10.

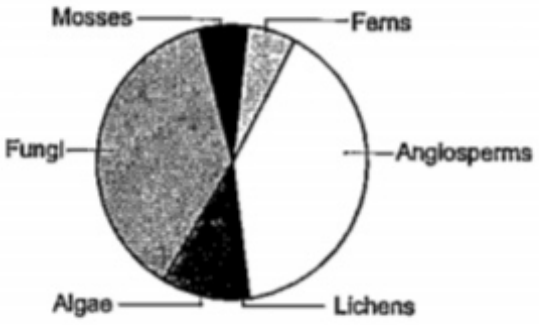

Observe the global biodiversity distribution of major plant taxa in the below diagram and answer the questions that follow:

(c)How do fungi that are heterotrophs sustain

themselves as a large population?

Watch Video Solution

11. what is MTP ?

Watch Video Solution