doubtnut
India's Number 1 Education App

PHYSICS

BOOKS - PSEB

ELECTROMAGNETIC WAVES

Exercise

1.

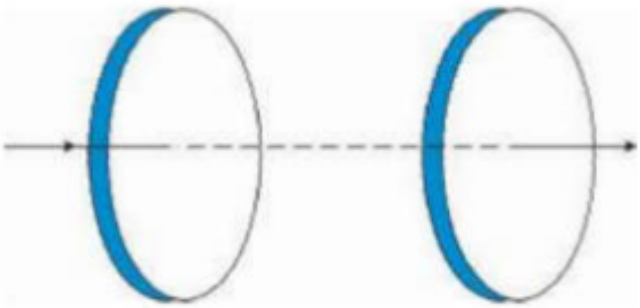

Figure 8.6 shows a capacitor made of two circular plates each of radius 12 cm, and separated by 5.0 cm. The capacitor is being

charged by an external source (not shown in the figure). The charging current is constant and equal to 0.15A. Calculate the capacitance and the rate of change of potential difference between the plates. :

Watch Video Solution

2.

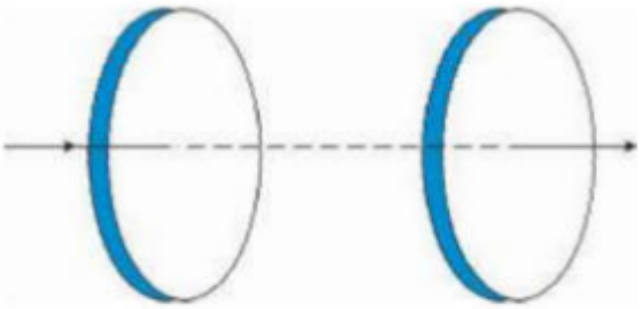

Figure shows a capacitor made of two circular plates each of radius 12 cm, and separated by 5.0 cm. The capacitor is being charged by an external source (not shown in the figure). The charging current is constant and equal to 0.15A. Obtain the displacement current across the plates. :

Watch Video Solution

3.

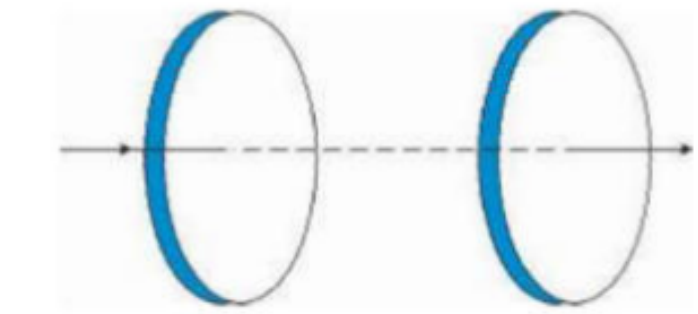

Figure 8.6 shows a capacitor made of two circular plates each of radius 12 cm, and separated by 5.0 cm. The capacitor is being charged by an external source (not shown in the figure). The charging current is constant and equal to 0.15A. Is Kirchhoffs first rule (junction rule) valid at each plate of the capacitor? Explain. :

Watch Video Solution

4.

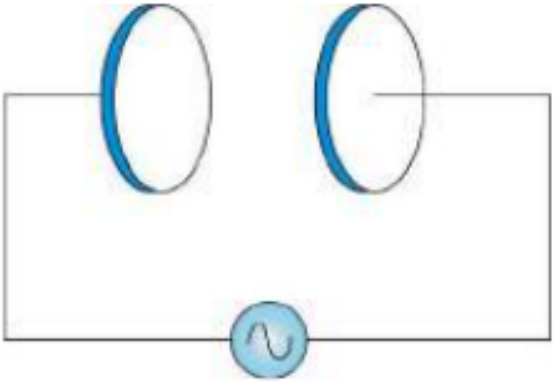

A parallel plate capacitor (Fig. 8.7) made of circular plates each of radius R = 6.0 cm has a capacitance C = 100 pF. The capacitor is connected to a 230 V ac supply with a (angular) frequency of $300 rad s^{-1}$. What is the rms value of the conduction current? :

Watch Video Solution

5.

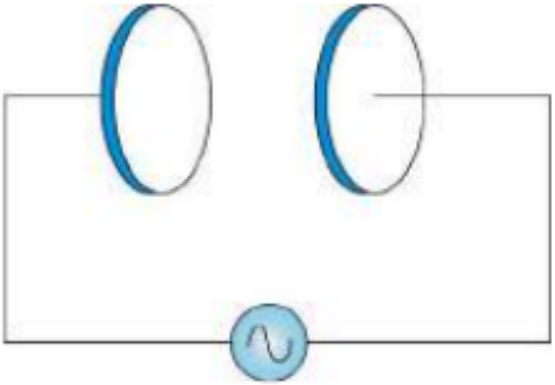

A parallel plate capacitor (Fig. 8.7) made of circular plates each of radius R = 6.0 cm has a capacitance C = 100 pF. The capacitor is connected to a 230 V ac supply with a (angular) frequency of $300 rad s^{-1}$. Is the conduction current equal to the displacement

current? :

Watch Video Solution

6.

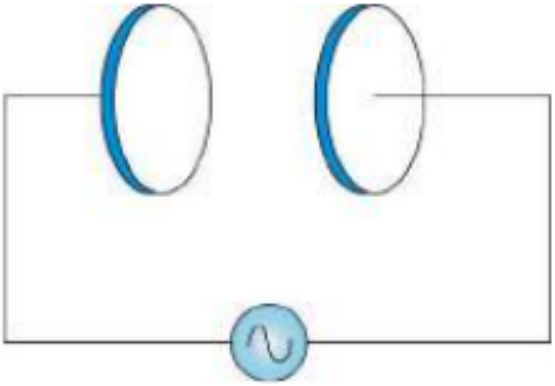

A parallel plate capacitor (Fig. 8.7) made of circular plates each of radius R = 6.0 cm has a capacitance C = 100 pF. The capacitor is connected to a 230 V ac supply with a

(angular) frequency of $300 rads^{-1}$. Determine the amplitude of B at a point 3.0 cm from the axis between the plates. :

Watch Video Solution

7. What physical quantity is the same for X-rays of wavelength 10^{-10} m, red light of

wavelength $6800\mathring{A}$ and radiowaves of wavelength 500 m?

Watch Video Solution

8. A plane electromagnetic wave travels in vacuum along z-direction. What can you sayabout the directions of its electric and magnetic field vectors? If the frequency of the wave is 30 MHz, what is its wavelength?

Watch Video Solution

9. A radio can tune in to any station in the 7.5 MHz to 12 MHz band. What is the corresponding wavelength band?

Watch Video Solution

10. A charged particle oscillates about its mean equilibrium position with a frequency of $10^9 Hz$. What is the frequency of the electromagnetic waves produced by the oscillator?

Watch Video Solution

11. The amplitude of the magnetic field part of a harmonic electromagnetic wave in vacuum is $B_0 = 510nT$. What is the amplitude of the electric field part of the wave?

Watch Video Solution

12. Suppose that the electric field amplitude of an electromagnetic wave is $E_0 = 120N/C$

and that its frequency is = 50.0 MHz. Determine, B_0, ω , k, and λ.

Watch Video Solution

13. Suppose that the electric field amplitude of an electromagnetic wave is $E_0 = 120N/C$ and that its frequency is = 50.0 MHz. Find expressions for E and B.

Watch Video Solution

14. The terminology of different parts of the electromagnetic spectrum is given in the text. Use the formula $E = hv$ (for energy of a quantum of radiation: photon) and obtain the photon energy in units of eV for different parts of the electromagnetic spectrum. In what way are the different scales of photon energies that you obtain related to the sources of electromagnetic radiation?

Watch Video Solution

15. In a plane e.m. wave the electric field oscillates sinusoidally at a frequency of 2×10^{10} Hz and amplitude $48Vm^{-1}$ Find wavelength of wave.

Watch Video Solution

16. In a plane e.m. wave the electric field oscillates sinusoidally at a frequency of 2×10^{10} Hz and amplitude $48Vm^{-1}$. What is the magnitude of oscillating magnetic field?

Watch Video Solution

17. In a plane electromagnetic wave, the electric field oscillates sinusoidally at a frequency of $2.0 \times 10^{10} Hz$ and amplitude $48 Vm^{-1}$. Show that the average energy density of the E field equals the average energy density of the B field, $[c = 3 \times 10^{8} ms^{-1}.]$

Watch Video Solution

18. Suppose that the electric field part of an electromagnetic wave in vacuum is E = $\{(3.1N/C)\cos[(1.8rad/m)y+$ $(5.4\times10^{6}rad/s)t]\}\hat{i}$. What is the direction of propagation?

Watch Video Solution

19. Suppose that the electric field part of an electromagnetic wave in vacuum is E = $\{(3.1N/C)\cos[(1.8rad/m)y+$

$(5.4 \times 10^6 rad/s)t]\}\hat{i}$. What is the wavelength ?

Watch Video Solution

20. Suppose that the electric field part of an electromagnetic wave in vacuum is E = $\{(3.1N/C)\cos[(1.8rad/m)y+$ $(5.4 \times 10^6 rad/s)t]\}\hat{i}$. What is the frequency ?

Watch Video Solution

21. Suppose that the electric field part of an electromagnetic wave in vacuum is E = $\{(3.1N/C)\cos[(1.8rad/m)y+(5.4\times10^6 rad/s)t]\}\hat{i}$. What is the amplitude of the magnetic field part of the wave?

Watch Video Solution

22. Suppose that the electric field part of an electromagnetic wave in vacuum is E = $\{(3.1N/C)\cos[(1.8rad/m)y+$

$(5.4 \times 10^6 rad/s)t]\}\hat{i}$. Write an expression for the magnetic field part of the wave.

Watch Video Solution

23. About 5% of the power of a 100 W light bulb is converted to visible radiation. What is the average intensity of visible radiation at a distance of lm from the bulb? Assume that the radiation is emitted isotropically and neglect reflection.

Watch Video Solution

24. About 5% of the power of a 100 W light bulb is converted to visible radiation. What is the average intensity of visible radiation at a distance of 10 m? Assume that the radiation is emitted isotropically and neglect reflection.

Watch Video Solution

25. Use the formula $\lambda_m T = 0.29cm$ K to obtain the characteristic temperature ranges for different parts of the electromagnetic

spectrum. What do the numbers that you obtain tell you?

Watch Video Solution

26. Given below are some famous numbers associated with electromagnetic radiations in different contexts in physics. State the part of the electromagnetic spectrum to which each belongs. 21 cm (wavelength emitted by atomic hydrogen in interstellar space).

Watch Video Solution

27. Given below is some famous number associated with electromagnetic radiations in different contexts in physics. State the part of the electromagnetic spectrum to which belongs. 1057 MHz (frequency of radiation arising from two close energy levels in hydrogen, known as Lamb shift).

Watch Video Solution

28. Given below is some famous number associated with electromagnetic radiations in different contexts in physics. State the part of the electromagnetic spectrum to which this number belongs. 2.7 K [temperature associated with the isotropic radiation filling all space-thought to be a relic of the 'big-bang' origin of the universe].

Watch Video Solution

29. Given below is some famous number associated with electromagnetic radiations in different contexts in physics. State the part of the electromagnetic spectrum to which this number belongs. $5890\overset{\circ}{A} - 5896\overset{\circ}{A}$ [double lines of sodium]

Watch Video Solution

30. Given below is some famous number associated with electromagnetic radiations in

different contexts in physics. State the part of the electromagnetic spectrum to which this number belongs. 14.4 keV [energy of a particular transition in ^{57}Fe nucleus associated with a famous high resolution spectroscopic method (Mossbauer spectroscopy)].

Watch Video Solution

31. Answer the following question: Long distance radio broadcasts use short-wave

bands. Why?

Watch Video Solution

32. Answer the following question: It is necessary to use satellites for long distance TV transmission. Why?

Watch Video Solution

33. Answer the following question: Optical and radio telescopes are built on the ground but

X-ray astronomy is possible only from satellites orbiting the earth. Why?

Watch Video Solution

34. Answer the following question: The small ozone layer on top of the stratosphere is crucial for human survival. Why?

Watch Video Solution

35. Answer the following question: If the earth did not have an atmosphere, would its average surface temperature be higher or lower than what it is now?

Watch Video Solution

36. Some scientists have predicted that a global nuclear war on the earth would be followed by a severe 'nuclear winter'with a

devastating effect on life on earth. What might be the basis of this prediction?

Watch Video Solution