doubtnut
India's Number 1 Education App

BIOLOGY

BOOKS - FULL MARKS BIOLOGY (TAMIL ENGLISH)

SAMPLE PAPER - 8 (SOLVED)

Bio Botany Part I

1. Identify the correct sequence regarding lytic cycle of viruses.

(A) Penetration (B) Adsorption (C) Assembly

(D) Synthesis

A. (ii), (i), (iv), (iii)

B. (iii), (i), (ii), (iv)

C. (ii), (iv), (i), (iii)

D. (i), (iv), (ii), (iii)

Answer: A

Watch Video Solution

2. Zygote meiosis is characteristic of .....

.

A. Marchantia

B. Fucus

C. Funaria

D. Chlamydomonas

Answer: D

Watch Video Solution

3. Pinus roots are in symbiotic relationship with ..... .

A. Blue green algae

B. Mycorrhiza

C. Euglena

D. Rhizobium

Answer: B

Watch Video Solution

4. Climbers are also called as .....

A. herbs

B. trees

C. vines

D. shrubs

Answer: C

Watch Video Solution

5. Arrangement of sepals and petals in flower bud is called .....

A. adhesion

B. aestivation

C. placentation

D. cohesion

Answer: B

Watch Video Solution

6. Cell cyle was discovered by

A. Singer & Nicholson

B. Prevost & Dumans

C. Schleider & Schwann

D. Boveri

Answer: B

Watch Video Solution

7. Parenchyma storing calcium carbonate crystals are called . . . . . .

A. Leucoplasts

B. Elaioplasts

C. idioblasts

D. Chromoplasts

Answer: C

Watch Video Solution

8. Which of the folloiwng is a free-living bacterium ?

A. Rhizobium

B. Clostridium

C. Escherichia

D. Cyanobacteria

Answer: B

Watch Video Solution

Bio Botany Part Ii

1. Distinguish between deoxyviruses and riboviruses.

Watch Video Solution

2. What is plant morphology ?

Watch Video Solution

3. What is continental flora?

Watch Video Solution

4. Define C-Value.

Watch Video Solution

5. Expand and Define TP.

Watch Video Solution

6. Mention the events of Photochemical phase of light reaction.

Watch Video Solution

Bio Botany Part Iii

1. Name some of the fossil rich sites of India.

Watch Video Solution

2. What is a liana ? Mention its importance.

Watch Video Solution

3. Enumerate the steps involved in herbarium preparation.

Watch Video Solution

4. Draw and label the open vascular bundle.

Watch Video Solution

5. When does an essential mineral is considered as a "toxic" ?

Watch Video Solution

Bio Botany Part Iv

1. Tabulate the economic importance of algae.

OR

Explain Datura metal in botanical terms. Draw floral diagram.

View Text Solution

2. What are the types of transpiration?

Watch Video Solution

Bio Zoology Part I

1. Entomology is concerned with the study of ..... .

A. Formation and properties of soil

B. Agricultural practices

C. Various aspects of human life

D. Various aspects of insect

Answer: D

Watch Video Solution

2. Which is the site of production of blood cells?

A. Cartilage

B. Bone marrow

C. Blood

D. plasma

Answer: B

Watch Video Solution

3. Match Column-I with Column-II and choose the correct option.

Column - I	Column - II
P. Lipase	(i) Starch
Q. Pepsin	(ii) Cassein
R. Rennin	(iii) Protein
S. Ptyalin	(iv) Lipid

A. 1 - (ii), 2 - (i), 3 - (iv), 4 - (iii)

B. I - (i), 2 - (ii), 3 - (iii), 4 - (iv)

C. 1 - (iv), 2 - (iii), 3 - (i), 4 - (ii)

D. 1 - (iii), 2 - (i), 3 - (iv), 4 - (ii)

Answer: A

Watch Video Solution

4. ESV stands for ..... .

A. Endocard Systolic Volume

B. End Systolic Volume

C. Endocard Sound Volume

D. Endocard Sinoatrial Volume

Answer: B

Watch Video Solution

5. Which of the following statement is correct?

A. The descending limb of loop of Henle is impermeable to water.

B. The ascending limb of loop of Henle is permeable to water.

C. The ascending limb of loop of Henle is impermeable to water

D. The descending limb of loop of Henle is permeable to electrolytes

Answer: C

Watch Video Solution

6. Which of the following statements are incorrect?

A. Basal epithelial cells are sensitive portions of the taste

B. Basal epithelial cells are stem cells which divide and differentiate into new

gustatory cell

C. Gustatory hairs project form the tip of the gustatory cells

D. Gustatory cells are sensory portion of the taste

Answer: A

Watch Video Solution

7. Serum Calcium level is regulated by .....

.

A. Thyroxine

B. FSH

C. Pancreas Assertion is true, but reason is false

D. Thyroid and Parathyroid

Answer: D

Watch Video Solution

8. Ca^{+} Metabolism is regulated by ..... .

A. ACTH

B. Thyroxin

C. Parathormone

D. Epinephrine

Answer: A

Watch Video Solution

9. What is Phylogenetic tree?

Watch Video Solution

Bio Zoology Part Ii

1. Write about Marbled cone snail.

Watch Video Solution

2. Differentiate the male and female cockroaches.

Watch Video Solution

3. Define Floating ribs.

Watch Video Solution

4. Write a note on Tetany.

Watch Video Solution

5. Explain the structure of the large intestine.

Watch Video Solution

Bio Zoology Part Iii

1. What is the need for classification?

Watch Video Solution

2. Distinguish between Diploblastic animals and triploblastic animals.

Watch Video Solution

3. Write a short note on connective tissue.

Watch Video Solution

4. Give the location of clitellum and spermathecal openings in Lampito mauritii.

Watch Video Solution

5. Define cross breeding.

Watch Video Solution

Bio Zoology Part Iv

1. Who proposed five kingdom classification? Mention the five kingdoms.

Watch Video Solution

2. What are the benefits of regular exercise?

Watch Video Solution