doubtnut
India's Number 1 Education App

MATHS

BOOKS - RD SHARMA MATHS (ENGLISH)

PERMUTATIONS

Others

1. Find the number of ways in which 5 boys and 5 girl be seated in a row so that (i)No two girls may sit together (ii)All the girls sit together (iii)all the boys sit together. (iv)All the girls are never together.

Watch Video Solution

2. Five boys and five girls form a line with the boys and girls alternating. Find the number of ways of making the line.

Watch Video Solution

3. How many even numbers are there with three digits such that if 5 is one of the digits, then 7is the next digit?

Watch Video Solution

4. How many four digit numbers divisible by 4 can be made with the digits 1, 2, 3, 4, 5 if the repetition of digits is not allowed?

Watch Video Solution

5. Find the number of arrangements of the letters of the BIRTH.

Watch Video Solution

6. (i) How many different words can be formed with letters of the word 'SUNDAY' ? (ii)How many of the words begin with N? (iii)How many begin with N and end Y?

Watch Video Solution

7. Find the number of arrangements of the letters of the EXAM

Watch Video Solution

8. A tea party is arranged for 16 persons along two sides of a long table with 8 chairs on each side. Four persons wish to sit on one particular and two on the other side. In how many ways can they be seated?

Watch Video Solution

9. In how many ways can the letters of the word PERMUTATIONS be arranged if the (i) words start with P and end with S, (ii) vowels are all together, (iii) there are always 4 letters between P and S?

Watch Video Solution

10. In how many ways can a lawn tennis mixed double be made up from seven married couples if no husband and wife play in the same set?

Watch Video Solution

11. The number of different of different ways in which 8 persons can stand in a row so that between two particular persons A and B there are always two persons, is

Watch Video Solution

12. Prove that 33! is divisible by 2^{15}. what is the largest integer n such that 33! is divisible by 2^n.

Watch Video Solution

13. Find the number of arrangements of the letters of the MISS.

Watch Video Solution

14. Prove that $(n! + 1)$ is not divisible by any natural number between 2 and n

Watch Video Solution

15. Prove that: $\frac{(2n)!}{n!} = \{1.\ 3.\ 5(2n-1)\}2^n.$

Watch Video Solution

16. If $\frac{n!}{2!(n-2)!}$ and $\frac{n!}{4!(n-4)!}$ are in the ratio $2:1$, find the value of n.

Watch Video Solution

17. Find n, if $(n+2)! = 2550 \times n!$

Watch Video Solution

18. If $\frac{1}{9!} + \frac{1}{10!} = \frac{x}{11!}$, find x.

Watch Video Solution

19. Prove that: $n(n-1)(n-2)....(n-r+1) = \frac{n!}{(n-r)!}$

Watch Video Solution

20. If $w_1 . w_2, w_3$ and w_4 are work done in isothermal, adiabatic, isobaric, and isochoric reversible expansion for an ideal gas, respectively, then

Watch Video Solution

21. How many permutations of the letters of the word MADHUBANI do not begin with M but end with I ?

Watch Video Solution

22. Find the probability that in a random arrangement of the letters of the word 'UNIVERSITY' the two I's come together.

Watch Video Solution

23. How many numbers can be formed with the digits 1, 2, 3, 4, 3, 2, 1 so that the odd digits always occupy the odd places?

Watch Video Solution

Watch Video Solution

24. If the letters of the word 'MOTHER' are written in all possible orders and these words are written out as in a dictionary, find rank of the word 'MOTHER'.

Watch Video Solution

25. In how many ways can the letters of the word PERMUTATIONS be arranged if the (i) words start with P and end with S, (ii) vowels are all together, (iii) there are always 4 letters between P and S?

Watch Video Solution

26. In how many ways can the letters of the word PERMUTATIONS be arranged if the (i) words start with P and end with S, (ii) vowels are all together, (iii) there are always 4 letters between P and S?

Watch Video Solution

27. (i) How many different words can be formed with letters of the word 'SUNDAY' ? (ii)How many of the words begin with N? (iii)How many begin with N and end Y?

Watch Video Solution

28. How many words can be formed using the letter A thrice, the letter B twice and the letter C thrice?

Watch Video Solution

29. How many 5 letters words can be formed using the letters of the words '$INEFFECTIVE$'

Watch Video Solution

30. m men and n women ae to be seated in a row so that no two women sit together. If $m > n$ then show that the number of ways n which they fan be seated as $\frac{m!(m+1)!}{(m-n+1)!}$.

Watch Video Solution

31. A gentle man wants to invite six friends. In how many ways he can send invitation cards to them, if he has three servants to carry the cards.

Watch Video Solution

32. How many three-digit numbers more than 600 can be formed by using the digits 2, 3, 4, 6, 7.

Watch Video Solution

33. How many numbers between 3000 and 4000 can be formed form the digits 3, 4, 5, 6, 7 and 8, no digit being repeated in any number?

Watch Video Solution

34. How many numbers divisible by 5 and lying between 4000 and 5000 can be formed from the digits 4, 5, 6, 7 and 8.

Watch Video Solution

35. A room has 6 doors. In how many ways can a man enter the room through one door and come out through a different door?

Watch Video Solution

36. How many numbers between 4000 and 5000 can be formed from the digits 4, 5, 6, 7 and 8.

Watch Video Solution

37. There are 6 multiple choice questions in an examination. How many sequence of answers are possible, if the first three questions have 4 choices each and the next three have 5 each?

Watch Video Solution

38. How many numbers are there between 100 and 1000 in which all the digits are distinct?

Watch Video Solution

39. How many 3-digit numbers can be formed from the digits 1, 2, 3, 4 and 5 assuming that (i) repetition of the digits is allowed? (ii) repetition of the digits is not allowed?

Watch Video Solution

40. How many numbers greater than 1000, but not greater than 4000 can be formed with the digits 0, 1, 2, 3, 4 if: (i) repetition of digits is allowed? (ii) repetition of digits is not allowed?

Watch Video Solution

41. How many different signals can be given using any number of flags from 5 flags of different colours?

Watch Video Solution

42. In how many ways can the letters of the word 'PHONE' be arranged

Watch Video Solution

43. Find the total number of ways in which six $'+'$ and four $'-'$ signs can be arranged in a line such that no two $'-'$ signs occur together.

Watch Video Solution

44. In how many ways can the letters of the word 'PIZZA' be arranged

Watch Video Solution

45. If the letters of the word 'MOTHER' are written in all possible orders and these words are written out as in a dictionary, find rank of the word 'MOTHER'.

Watch Video Solution

46. The remainder when $1! + 2! + 3! + 4! + ... + 1000!$ is divided by 10 is

Watch Video Solution

47. A biologist studying the genetic code is interested to know the number of possible arrangements of 12 molecules in a chain. The chain contains 4 different molecules represented by the initials A(for a Adenine), C (for Cytosine), G (for Guanine) and T (for Thymine) and 3 molecules of each kind. How many different such arrangements are possible?

Watch Video Solution

48. If the letters of the word 'LATE' be permuted and the words so performed be arranged as in a dictionary, find rank of the word LATE.

Watch Video Solution

49. If the letters of the word $MOTHER$ are written in all possible orders and these words are written out as in a dictionary, find rank of the word $MOTHER$.

A. 307

B. 261

C. 308

D. 309

Answer: A

Watch Video Solution

50. If the letters of the word 'LATE' be permuted and the words so performed be arranged as in a dictionary, find rank of the word LATE.

Watch Video Solution

51. Five persons entered the lift cabin on the ground floor of an 8-floor house. Suppose each of them can leave the cabin independently at any floor beginning with the first. Find the total number of ways in which each of the five persons can leave the cabin (i) at any one of the 7 floors (ii) at different floors.

Watch Video Solution

52. In how many ways first and second rank in mathematics, first and second rank in physics, first rank in chemistry, and first rank in English be given away to a class of 30 students.

Watch Video Solution

53. How many numbers are there between 100 and 1000. Repetation is allowed.

Watch Video Solution

54. For a set of five true/false questions, no student has written all correct answers, and no two students have given the same sequence of answers. What is the maximum number of students in the classes, for this to be possible?

Watch Video Solution

55. How many numbers are there between 100 and 1000 which will divisible by 10?

Watch Video Solution

56. In how many ways can 3 prizes be distributed among 4 boys, when

(i) no boy gets more than 1 prizes ,

(ii) a boy may get any number of prizes,

(iii) no boy gets all the prizes?

Watch Video Solution

Watch Video Solution

57. A telegraph has 5 arms and each arm is capable of 4 distinct positons, including the position of rest. What is the total number of signals that can be made?

Watch Video Solution

58. There are four parcels and five post-offices. In how many different ways can the parcels be sent by registered post?

Watch Video Solution

59. A mint prepares metallic calendars specifying months, dates and days in the form ofmonthly sheets (one plate for each month). How many types of February calendars should it prepare toserve for all the possibilities in the future year ?

Watch Video Solution

60. A die is tossed once. Find the probability of getting an odd number.

Watch Video Solution

61. Find the total number of ways in which 20 balls can be put into 5 boxes so that first box contains just one ball.

Watch Video Solution

62. Find the number of 4 digit numbers that can be formed using the digits 1,2,3,4,5 if no digit is repeated. How many of these will be even?

Watch Video Solution

63. How many four digit natural numbers not exceeding the number 4321 can be formed using the digits1,2,3,4, if repetition is allowed?

Watch Video Solution

64. How many different numbers of six digits each can be formed from the digits 4, 5, 6, 7, 8, 9 when repetition of digits is not allowed?

Watch Video Solution

65. Serial numbers for an item produced in a factory are to be made using two letters followed by four digits (0 to 9). If the letters are to be taken from twenty six letters of English alphabet without repetition and the digits are also not repeated in a serial number, how many serial numbers are possible?

Watch Video Solution

66. From among the 36 teachers in a college, one principal, one vice-principal and the teacher-incharge are to be appointed. In how many

ways can this be done?

Watch Video Solution

67. In how many ways can 6 persons stand in a queue?

Watch Video Solution

68. There are five books on Mathematics and 6 books on Physics in a book shop. In how many ways can a student buy : (i) a Mathematics book and a Physics book (ii) either a Mathematics book or a Physics book?

Watch Video Solution

69. Seven athletes are participating in a race. In how many ways can the first three prizes be won?

Watch Video Solution

70. If a group of n distinct objects, the number of arrangements of 4 object is 12 times the number of arrangements of 2 objects, then the number of objects is (a)10 (b) 8(c) 6(d) none of these

Watch Video Solution

71. If the letters of the word 'MOTHER' are written in all possible orders and these words are written out as in a dictionary, find rank of the word 'MOTHER'.

Watch Video Solution

72. In a room there are 12 bulbs of the same wattage, each having separate switch. The number of ways to light the room with different amounts of illumination is (a)$12^2 - 1$ (b) 2^{12} (c) $2^{12} - 1$ (d) none of these

Watch Video Solution

73. How many different signals cab be given using any number of flags from 5 flags of different colours?

Watch Video Solution

74. It is required to seat 8 men and 4 women in a row so that the women occupy the even places. How many such arrangements are possible?

Watch Video Solution

75. If $P(n, 4) = 20 \times P(n, 2)$, find n.

Watch Video Solution

76. If $P(n, 4) = 18 \times P(n, 3)$, find n`

Watch Video Solution

77. If $P(n, 4) = 20 \times P(n, 2), then f \in dthevalueofn$

Watch Video Solution

78. If P(n ,4)=20 x P(n ,2),find n.

Watch Video Solution

79. In how many ways can 6 persons stand in a queue?

Watch Video Solution

80. Seven athletes are participating in a race. In how many ways can the first three prizes be won?

Watch Video Solution

81. If $22P_{r+1}:^{20}P_{r+2} = 11:52$,find r

Watch Video Solution

82. If 2n+1P(n-1) : (2n-1)Pn =3:5,find n

Watch Video Solution

83. Find the number of arrangements of the letters of the INDEPENDENCE. In how many of these arrangements, (i) do the words start with P (ii) do all the vowels always occur together (iii) do the vowels never occur together (iv) do the words begin with I and end in P?

Watch Video Solution

84. In how many ways can the letters of the word PENCIL be arranged so that (i) N is always next to E ? (ii) $NandE$ are always together?

Watch Video Solution

85. How many 4-letter word, with or without meaning, can be formed out of the letters of the word, 'LOGARITHMS', if repetition of letters is not allowed?

Watch Video Solution

86. If P_m stands for $\hat{}\ mP_m$, then prove that: $1 + 1.\ P_1 + 2.\ P_2 + 3.\ P_3 + \ + n\dot{P}_n = (n + 1)!$

Watch Video Solution

87. In an examination hall there are four rows of chairs. Each row has 8 chairs one behind the other. There are two classes sitting for the examination with 16 students in each class. It is desired that i each row, all students belong to the same class and that no two adjacent row are allotted to the same class. In how many ways can these 32 students be seated?

Watch Video Solution

88. The sum of all four-digit numbers that can be formed by using the digits 2, 4, 6, 8 (when repetition of digits is not allowed) is a. 133320 b. 5333280 c. 53328 d. none of these

Watch Video Solution

89. If $P(15, r-1) : P(16, r-2) = 3:4$, find r.

Watch Video Solution

90. If ${}^{n+5}P_{n+1} = \frac{11(n-1)}{2} {}^{n+3}P_n$, find n.

Watch Video Solution

91. How many words, with or without meaning, can be formed by using the letters of the word 'TRIANGLE'?

Watch Video Solution

92. If a denotes the number of permutations of $(x+2)$ things taken all at a time, b the number of permutations of x things taken 11 at a time and c the number of permutations of $x-11$ things taken all at a time such that $a = 182bc,$ find the value of x.

Watch Video Solution

93. In how many ways can 9 examination papers arranged so the best and the worst papers are never together?

Watch Video Solution

94. How many words can be formed with the letters of the words 'ORDINATE' so the vowels occupy odd places?

Watch Video Solution

95. A code word is to consist of two distinct English alphabets followed by two distinct number from $1 \rightarrow 9$. for example, $CA23$ is a code word. How many such code words are there? How many of them end with an even integer?

Watch Video Solution

96. In how many ways can 5 children the arranged in a row such that two of them, Ram and Shyam, are always together? two of them, Ram and Shyam, are never together?

Watch Video Solution

97. How many words can be formed from the letters of the word, TRIANGLE? How many of these will begin with T and end with E?

Watch Video Solution

98. (i) How many different words can be formed with letters of the word 'SUNDAY' ? (ii)How many of the words begin with N? (iii)How many begin with N and end Y?

Watch Video Solution

99. In how many ways can 5 girls and 3 boys be seated in a row so that no two boys are together?

Watch Video Solution

100. How many words can be formed with the letters of the words 'ORDINATE' so the vowels occupy odd places?

Watch Video Solution

101. When a group photograph is taken, all the seven teachers should be in the first row and all the twenty students should be in the second row. If the two corners of the second row are reserved for the two tallest students, interchangeable only between them, and if the middle seat of the front row is reserved for the Principal, how many arrangements are possible?

Watch Video Solution

102. In a class of 10 students there are 3 girls A, B, C. In how many different ways can they be arranged in a row such that no two of the girls are consecutive.

Watch Video Solution

103. Compute: $\frac{20!}{18!}$

Watch Video Solution

104. Compute: $\frac{10!}{6!10!}$

Watch Video Solution

105. Convert the following products into factorial: 6.7.8.9.10

Watch Video Solution

106. Convert the following products into factorial: 2.4.6.8.10

Watch Video Solution

107. Find the LCM of 4! 5! and 6!

Watch Video Solution

108. Compute: $\frac{30!}{28!}$

Watch Video Solution

109. Compute: $\frac{11! - 10!}{9!}$

Watch Video Solution

110. Prove that: $\frac{1}{9!}+\frac{1}{10!}+\frac{1}{11!}=\frac{122}{11!}$

Watch Video Solution

111. Find x in each of the following: $\frac{1}{4!}+\frac{1}{5!}=\frac{x}{6!}$

Watch Video Solution

112. Find x in each of the following: $\frac{x}{10!}=\frac{1}{8!}+\frac{1}{9!}$

Watch Video Solution

113. Find x in each of the following: $\frac{1}{6!}+\frac{1}{7!}=\frac{x}{8!}$

Watch Video Solution

114. Convert the following products into factorial: 5. 6. 7. 8. 9. 10

Watch Video Solution

115. Convert the following products into factorial: 3.6.9.12.15.18

Watch Video Solution

116. Convert the following products into factorial: $(n+1)(n+2)(n+3)\ldots\ldots(2n)$

Watch Video Solution

117. Convert the following products into factorial: $1.\ 3.\ 5.\ 7.\ 9(2n-1)$

Watch Video Solution

118. Which of the following are true: $(2+3) \neq 2! + 3!$

Watch Video Solution

119. Which of the following are true: $(2 \times 3)! = 2! \times 3!$

Watch Video Solution

120. Prove that: $n!(n+2) = n! + (n+1)!$

Watch Video Solution

121. if$(n+2)! = 60[(n-1)]!$, find n

Watch Video Solution

122. If $(n+1)! = 90[(n-1)!]$, fin d n

Watch Video Solution

123. If $(n+3)! = 56[(n+1)!]$ find n

Watch Video Solution

124. Prove that $\frac{(2n+1)!}{n!} = 2^n\{1.\ 3.\ 5.....(2n-1)(2n+1)\}$

Watch Video Solution

125. There are 3 candidates for a classical, 5 for a Mathematical,, and 4 for a Natural science scholarship. In how many ways can these scholarships be awarded? In how many ways one of these scholarships be awarded?

Watch Video Solution

126. The flag of a newly formed forum is in the form of three blocks, each to be coloured differently. If there are six different colours on the whole

to choose from how man such designs are possible.

Watch Video Solution

127. Find the number of 4 letter words, with or without meaning which can be formed out of the letters the words ROSE, when The repetition of the letters is not allowed The repetition of the letters is allowed.

Watch Video Solution

128. Given 4 flags of different colours, how many different signals can be generated, if a signal requires the use of 2 flags one below the other?

Watch Video Solution

129. Find the number of different signals that can be generated by arranging at least 2 flags in order (one below the other) on a vertical staff, if five different flags are available.

Watch Video Solution

130. How many words (with or without meaning) of three distinct letters of the English alphabets are there?

Watch Video Solution

131. Find the total number of ways of answering 5 objective type questions, each question having 4 choices.

Watch Video Solution

132. How many three digit numbers can be formed without using the digits 0,2,3,4,5 and 6?

Watch Video Solution

133. How many numbers are there between 100 and 1000 consists such that every digit is either 2 or 9?

Watch Video Solution

134. How many numbers are there between 100 and 1000 such that 7 is the unit's place.

Watch Video Solution

135. How any three digit odd numbers can be formed by using the digits 1,2,3,4,5,6 if; The repetition of digits is not allowed? The repetition of digits is allowed?

Watch Video Solution

136. How many 3-digit even number can be formed form the digits 1,2,3,4,5,6 if the digits can be repeated?

Watch Video Solution

137. How many numbers of 3 digits can be formed with the digits 1,2,3,4,5 when digits may be repeated?

Watch Video Solution

138. Find the number of numbers of 5 digits than can be formed with the digits 0,1,2,3,4 if the digits can be repeated in the same number.

Watch Video Solution

139. How many 4-digit numbers are there when a digit may be repeated an number of times?

Watch Video Solution

140. How many three letter words can be formed using a, b, c, d, e if Repetition is not allowed ii. repetition is allowed?

Watch Video Solution

141. In how many ways 5 rings of different types can be worn in 4 fingers?

Watch Video Solution

142. In how many ways can 5 letters be posted in 4 letter boxes?

Watch Video Solution

143. A mint prepares metallic calendars specifying months, dates and days in the form of monthly sheets (one plate for each month). How many types of February calendars should it prepare to serve for all the possibilities in the future years?

Watch Video Solution

144. Find the total number of ways in which n distinct objects can be put into two different boxes.

Watch Video Solution

145. Find the total number of ways in which n distinct objects can be put into two different boxes.

Watch Video Solution

146. By using the digits 0,1,2,3,4 and 5 (repetitions not allowed) numbers are formed by using any number of digits. Find the total number of non-zero number that can be formed.

Watch Video Solution

147. In a class there are 27 boys and 14 girls. The teacher wants to select 1 boy and 1 girl to represent the class in a function. In how many ways can the teacher make this selection?

Watch Video Solution

148. A person wants to buy one fountain pen, one ball pen and one pencil from a stationery shop. If there are 10 fountain pen verities, 12 ball pen varieties and 5 pencil varieties in how many ways can he select these articles?

Watch Video Solution

149. From Goa to Bombay there are two roots; air, and sea. From Bombay to Delhi there are three routes air, rail and road. From Goa to Delhi via Bombay, how many kinds of routes are there?

Watch Video Solution

150. A coin is tossed three times and outcomes are recorded. How many possible outcomes are there?

Watch Video Solution

151. In how many ways can an examinee answer a set of ten true/false type questions?

Watch Video Solution

152. A letter lock consists of three rings each marked with 10 different letters. In how many ways it is possible to make an unsuccessful attempt to open the lock?

Watch Video Solution

153. There are 6 multiple choice questions in an examination. How many sequences of answers are possible, if the first three questions have 4 choices each and the next three he 2 each?

Watch Video Solution

154. Given 7 flags of different colours, how many different signals can be generated if a signal requires the use of two flags, one below the other?

Watch Video Solution

155. A team consists of 6 boys and 4 girls and other has 5 boys and 3 girls. How many single matches can be arranged between the two teams when a boy plays against a boy and a girl plays against a girl?

Watch Video Solution

156. How many A.P.'s with 10 terms are there whose first term is in the set {1,2,3} and whose common difference is in the set {1,2,3,4,5}?

Watch Video Solution

157. How many three digit numbers are there with no digit repeated?

Watch Video Solution

158. How many three –digit numbers are there?

Watch Video Solution

159. How many different five –digit number licence plates can be made if First digit cannot be zero and the repetition of digits is not allowed, The first digit cannot be zero, but the repetition of digits is allowed?

Watch Video Solution

160. How many four –digit numbers can be formed with the digits 3,5,7,8,9 which are greater than 7000, if repetition digits is not allowed?

Watch Video Solution

161. How many four digit numbers can be formed with the digits 3,5,7,8,9 which are greater than 8000, if repetition of digits is not allowed?

Watch Video Solution

162. How many 3 digit numbers are there, with distinct digits, with each digit odd?

Watch Video Solution

163. How many different numbers of six digits can be formed from the digits 3,1,7,0,9,5 when repetition of digits is not allowed?

Watch Video Solution

164. A number lock on a suitcase has three wheels each labelled with ten digits 0 to 9. If opening of the lock is a particular sequence of three digits with no repeats, how many such sequences will be possible? Also, find the number of unsuccessful attempts to open the lock.

Watch Video Solution

165. How many numbers of six digits can be formed from the digits 0,1,3,5,7 and 9 when no digit is repeated? How many of them are divisible by 10?

Watch Video Solution

166. If three six faced die each marked with numbers 1 to 6 on six faces, are thrown find the total number of possible outcomes.

Watch Video Solution

167. A coin is tossed three times and the outcomes are recorded. How many possible outcomes are there? How many possible outcomes if the coin is tossed four times? Five times? n times?

Watch Video Solution

168. How many numbers of four digits can be formed with the digits 1,2,3,4,5 if the digits can be repeated in the same number?

Watch Video Solution

169. How many three digits numbers can be formed by using the digits 0,1,3,5,7 while each digit may be repeated any number of times?

Watch Video Solution

170. How many natural numbers less than 1000 can be formed form the digits 0,1,2,3,4,5 when a digit may be repeated any number of times?

Watch Video Solution

171. How many five digit telephone numbers can be constructed using the digits 0 to 9. If each numbers starts with 67 and no digit a appears

more than once?

Watch Video Solution

172. Find the number of ways in which 8 distinct toys can be distributed among 5 children.

Watch Video Solution

173. Find the number of ways in which one can post 5 letters in 7letter boxes.

Watch Video Solution

174. In how many ways can 5 different balls be distributed among three boxes?

Watch Video Solution

175. In how many ways can 7 letters be posted in 4 letter boxes?

Watch Video Solution

176. In how many ways can 4 prizes be distributed among 5 students, when (1)No student gets more than one prize? (2)A student may get any number of prizes? (3)No student gets all the prizes?

Watch Video Solution

177. There are 10 lamps in a hall. Each one of them can be switched on independently. Find the number of ways in which the hall can be illuminated.

Watch Video Solution

178. Evaluate the following: ${}^5P_3$

Watch Video Solution

179. Evaluate the following: $P(15, 3)$

Watch Video Solution

180. Evaluate the following: $P(5, 5)$

Watch Video Solution

181. If $P(5, r) = 2. P(6, r - 1),$ find r.

Watch Video Solution

182. If $10P_r = 5040,$ find the value of r.

Watch Video Solution

183. If $9P_5 + 5^9P_4 =^{10} P_r$, find the value of r.

Watch Video Solution

184. Prove the following: $P(n, n) = 2P(n, n-2)$

Watch Video Solution

185. Prove the following: $P(n, r) = P(n-1, r) + r\dot{P}(n-1,\ r-1)$

Watch Video Solution

186. Prove the following: $P(n, n) = P(n, n-1)$

Watch Video Solution

187. Prove the following: $P(n, r) = n\dot{P}(n-1,\ r-1)$

Watch Video Solution

188. In how many ways three different rings can be worn in four fingers with at most one in each finger?

Watch Video Solution

189. How many different signals can be made by 5 flags from 8 flags of different colours?

Watch Video Solution

190. Three men have 4 coats, 5 waist coats and 6 caps. In how many ways can they wear them?

Watch Video Solution

191. How many numbers lying between 100 and 1000 can be formed with the digits 1,2,3,4,5 if the repetition of digits is not allowed?

Watch Video Solution

192. How many four digit numbers are there with distinct digits?

Watch Video Solution

193. In how many ways 7 pictures can be hung from 5 picture nails on a wall?

Watch Video Solution

194. The number of natural numbers smaller than 10^4 of which all digits are different, is

Watch Video Solution

195. How many words, with or without meaning, can be formed using all the letters of the word EQUATION, using each letter exactly once?

Watch Video Solution

196. Ten different letters of an alphabet are given. Words with five letters are formed from these given letters. Determine the number4 of words which have at least one letter repeated.

Watch Video Solution

197. Evaluate each of the following: ${}^{8}P_{3}$

Watch Video Solution

198. Evaluate each of the following: ${}^{10}P_{4}$

Watch Video Solution

199. Evaluate each of the following: $P(6, 4)$

Watch Video Solution

200. If P(5, r)=P(6, r-1) ,find r.

Watch Video Solution

201. If `5 P(n, 4)=6 P(n ,3) n?

Watch Video Solution

202. If ${}^{n}P_4 = 360,$ find the value of n.

Watch Video Solution

203. If $P(9, r) = 3024,$ find r.

Watch Video Solution

204. If $P(11, r) = P(12, r - 1)$ find n.

Watch Video Solution

205. If $P(n - 1,\ 3) : P(n, 4) = 1 : 9$ find n

Watch Video Solution

206. If ${}^{2n-1}P_n : {}^{2n+1}P_{n-1} = 22 : 7,$ find n.

Watch Video Solution

207. If $P(n, 5) : P(n, 3) = 2 : 1$ find n

Watch Video Solution

208. Prove that:

$$P(1,1)+2.\ P(2,2)+3.\ P(3,3)+\ +n\dot{P}(n,n)=P(n+1,\ n+1)-1.$$

Watch Video Solution

209. In how many ways can five children stand in a queue?

Watch Video Solution

210. From among the 36 teachers in a school, one principal and one vice principal are to be appointed. In how many ways can this be done?

Watch Video Solution

211. Four letters E, K, S an V, one in each, were purchased from a plastic warehouse. How many ordered pairs of letters, to be sued as initials, can be formed from them?

Watch Video Solution

212. Four books, one each in Chemistry, Physics, Biology and Mathematics, are to be arranged in a shelf. In how many ways can this be done?

Watch Video Solution

213. Find the number of different 4-leter words, with or without meaning, that can be formed from the letters of the word NUMBER.

Watch Video Solution

214. How many 3 digit numbers are there, with distinct digits, with each digit odd?

Watch Video Solution

215. How many words, with or without meaning, can be formed by using all the letters of the word DELHI using each letter exactly once?

Watch Video Solution

216. There are two works each of 3 volumes and two works each of 2 volumes; In how many ways can the 10 books be placed on a shelf so that the volumes of the same work are not separated?

Watch Video Solution

217. There are 6 items in column A and 6 items in column B. A student is asked to match each item in column A with an item in column B. How many possible, correct or incorrect, answer are there to this question?

Watch Video Solution

218. How many three digit numbers are there, with no digit repeated.

Watch Video Solution

219. How many 6-digit telephone numbers can be constructed with digits 0,1,2,3,4,5,6,7,8,9 if each number starts with 35 and no digit appears more than once?

Watch Video Solution

220. In how many ways can 6 boys and 5 girls be arranged for a group photograph if the girls are to sit on chairs in a row and the boys are to stand in a row behind them?

Watch Video Solution

221. How many 3-digit even numbers can be made using the digits 1,2,3,4,5,6,7 if no digits is repeated?

Watch Video Solution

222. How many 3-digit numbers can be formed by using the digits 1 to 9 if no digit is repeated?

Watch Video Solution

223. Find the numbers of 4-digit numbers that can be formed using the digits, 1,2,3,4,5 if no digit is repeated ? How many of these will be even?

Watch Video Solution

224. How many words can be formed form the letters of the word DAUGHTER so that The vowels always come together? The vowels never come together?

Watch Video Solution

225. The Principal wants to arrange 5 students on the platform such that the boy SALIM occupies the second position and such that the girl. SITA is always adjacent to the girl RITA. How many such arrangements are possible?

Watch Video Solution

226. How many numbers between 400 and 1000 can be formed with the digits 0,2,3,4,5,6 If no digit is repeated in the same number?

Watch Video Solution

227. In how many ways can the letters of the word FAILURE be arranged so that the consonants may occupy only odd positions?

Watch Video Solution

228. How many words can be formed from the letters of the word SUNDAY? How many of these begin with D?

Watch Video Solution

229. How many words can be formed out of the letters of the word, ORIENTAL, so that the vowels always occupy the odd places?

Watch Video Solution

230. How many words can be formed out of the letters of the word, ARTICLE, so that vowels occupy even places?

Watch Video Solution

231. How many words (with or without dictionary meaning) can be made from the letters in the word MONDAY, assuming that no letter is repeated 2) if4 letters are used at a time? 3) All letters are used at a time? All letters are used but first is vowel?

Watch Video Solution

232. How many three letter words can be made using the letters of the word ORIENTAL?

Watch Video Solution

233. How many different words can be formed with the letters o the word MISSISSIPPI? In how many of these permutations four I's do not come together?

Watch Video Solution

234. How many permutations of the letters so the word APPLE are there?

Watch Video Solution

235. Find the number of different permutations of the letters of the word BANANA?

Watch Video Solution

236. How many different words can be formed by using all the letters of the word ALLAHABAD? In how many of them vowels occupy the even positions? In how many of them both L do not come together?

Watch Video Solution

237. Find the numbers of arrangements of the letters of the word INDEPENDENCE. In how many of these arrangements. Do the words start with P? Do all the vowels never occur together? Do all the vowels always occur together? Do the words begin with I and end in P?

Watch Video Solution

238. How many numbers greater than a million casn be formed with the digits 2,3,0,3,4,2,3?

Watch Video Solution

239. There are six periods in each working day of the school. In how many ways can one arrange 5 subjects such that each subject is allowed at least one period?

Watch Video Solution

240. If all the letters of the word AGAIN be arranged as in a dictionary, what is the fiftieth word?

Watch Video Solution

241. If the different permutations of all the letter of the word EXAMINATION are listed as in a dictionary, how many words are there in this list before the first word starting with E?

Watch Video Solution

242. Find the number of words formed by permuting all the letters of the following word: INDEPENDENCE

Watch Video Solution

243. Find the number of words formed by permuting all the letters of the following word: INDIA

Watch Video Solution

244. Find the number of words formed by permuting all the letters of the following word: SERIES

Watch Video Solution

245. Find the number of words formed by permuting all the letters of the following word: INTERMEDIATE

Watch Video Solution

246. Find the number of words formed by permuting all the letters of the following word: PAKISTAN

Watch Video Solution

247. Find the number of words formed by permuting all the letters of the following word: EXERCISES

Watch Video Solution

248. Find the number of words formed by permuting all the letters of the following word: RUSSIA

Watch Video Solution

249. Find the number of words formed by permuting all the letters of the following word: CONSTANTINOPLE

Watch Video Solution

250. In how many ways can the letters of the word ALGEBRA be arranged without changing the relative order of the vowels and consonants?

Watch Video Solution

251. How many words can be formed with the letters of the word UNIVERSITY, the vowels remaining together?

Watch Video Solution

252. Find the total number of arrangements $x^3y^2z^4$ of the letters in the expression when written at full length.

Watch Video Solution

253. How many words can be formed with the letters of the word PARALLEL so that all L's do not come together?

Watch Video Solution

254. How many different signals can be made from 4 red, 2 white and 3 green flags by arranging all of them vertically on a flagstaff?

Watch Video Solution

255. How many number4 of four digits can be formed with the digits 1,3,3,0?

Watch Video Solution

256. How many different numbers, greater than 50000 can be formed with digits 0,1,1,5,9.

Watch Video Solution

257. How many words can be formed from the letters of the word SERIES, which start with S and end with S?

Watch Video Solution

258. Find the number of numbers, greater than a million, that can be formed with the digits 2,3,0,3,4,2,3.

Watch Video Solution

259. There are three copies each of 4 different books. In how many ways can they be arranged in a shelf?

Watch Video Solution

260. How many different arrangements can be made by using all the letters in the word MATHEMATICS. How many of them begin with C? How many of them begin with T?

Watch Video Solution

261. In how many ways can 4 red , 3 yellow and 2 green discs be arranged in a row if the discs of the same colour are indistinguishable?

Watch Video Solution

262. How many numbers greater than 1000000 can be formed by using the digits 1,2,0,2,4,2,4?

Watch Video Solution

263. In how many ways can the letters of the word ASSASSINATION be arranged so that all the S's are together?

Watch Video Solution

264. Find the total number of permutations of the letters of the word INSTITUTE.

Watch Video Solution

265. The letters of the word SURITI are written in all possible orders and these words are written out as in a dictionary. Find the rank of the word SURITI.

Watch Video Solution

266. In how many ways can 4 letters be posted in 5 letter boxes?

Watch Video Solution

267. Write the number of 5 digit numbers that can be formed using digits 0,1 and 2.

Watch Video Solution

268. In how many ways 4 women draw water from 4 taps, if no tap remains unused?

Watch Video Solution

269. Write the total number of possible outcomes in a throw of 3 dice in which at least one of the dice shows an even number.

Watch Video Solution

270. Write the number of arrangements of the word BANANA in which two N's come together.

Watch Video Solution

271. Write the number4 of ways in which 7 men and 7 women can sit on a round table such that no tow women sit together.

Watch Video Solution

272. Write the number of words that can be formed out of the letters of the word COMMITTEE.

Watch Video Solution

273. Write the number of all possible words that can be formed using the letters of the word MATHEMATICS.

Watch Video Solution

274. Write the number of ways in which 6 men and 5 women can dine at a round table if no tow women sit together.

Watch Video Solution

275. In how many ways can 5 boys and 3 girls be seated in a row so that each girl is between 2 boys?

Watch Video Solution

276. Write the number of numbers that can be formed using all for digits 1,2,3,4.

Watch Video Solution

277. The number of permutations of n different things taking r at a time when 3 particular things are to be included is

a. ${}^{n-3}P_{r-3}$

b. ${}^{n-3}P_r$

c. ${}^{n}P_{r-3}$

d. $r!{}^{n-3}C_{r-3}$

Watch Video Solution

278. The number of five digit telephone numbers having at least one of their digits repeated is 90000 b. 100000 c. 30240 d. 69760

Watch Video Solution

279. The number of words that can be formed out of the letters of the word ARTICLE so that vowels occupy even places is 574 b. 36 c. 754 d. 144

Watch Video Solution

280. How many numbers greater than 10 lacs be formed from 2,3,0,3,4,2,3? 420 b. 360 c. 400 d. 300

Watch Video Solution

281. The number of words from the letters of the word BHARAT in which B and H will never come together, is 360 b. 240 c. 120 d. none of these

Watch Video Solution

282. The number of six letter words that can be formed using the letters of the word ASSIST in which Ss alternate with other letters is 12 b. 24 c. 18 d. none of these

Watch Video Solution

283. The number of arrangements of the word DELHI in which E precedes I is a. 30 b. 60 c. 120 d. 59

Watch Video Solution

284. Number of all four digit numbers having different digits formed of the digits, 1,2,3,4 and 5 and divisible by 4 is 24 b. 30 c. 125 d. 100

Watch Video Solution

285. The number of ways in which 6 men can be arranged in a row so that three particular men are consecutive is $4! \times 3!$ b. $4!$ c. $3! \times 3!$ d. none of these

Watch Video Solution

286. A 5-digit number divisible by 3 is to be formed using the number 0,1,2,3,4 and 5 without repetiition. Find total of ways in whiich this can be done.

Watch Video Solution

287. The product of consecutive positive integers is divisible by a.$r!$ b. $r!+1$ c. $(r+1)!$ d. none of these

Watch Video Solution

288. If ${}^{k+5}P_{k+1} = \frac{11(k-1)}{2}.{}^{k+3}P_k\ P_k$ then the values of k are $7\ and\ 11$ b. $6\ and\ 7$ c. $2\ and\ 11$ d. $2\ and\ 6$

Watch Video Solution

289. The number of arrangements of the letters of the word BHARAT taking 3 at a time is a.72 b. 120 c. 14 d. none of these

Watch Video Solution

290. The number of words that can be made by re-arranging the letters of the word APURBA so that vowels and consonants are alternate is 18 b. 35 c. 36 d. none of these

Watch Video Solution

291. The number of ways in which the letters of the word ARTICLE can be arranged so that even places are always occupied by consonants is 576 b. ${}^4C_3 \times 4!$ c. $2 \times 4!$ d. none of these

Watch Video Solution