doubtnut
India's Number 1 Education App

MATHS

BOOKS - RD SHARMA MATHS (ENGLISH)

DATA HANDLING 2

Others

1. A batsman scored the following number of runs in six innings: 36, 35, 50, 46, 60, 55 Calculate the mean runs scored by him in an inning.

Watch Video Solution

2. If the heights of 5 persons are 144 cm, 152 cm, 151 cm, 158 cm and 155 cm respectively. Find the mean height.

Watch Video Solution

3. Find the arithmetic mean of first 6 natural numbers.

Watch Video Solution

4. Find the mean of the first five whole numbers

Watch Video Solution

5. The ages in years of 10 teachers of a school are: 32, 41, 28, 54, 35, 26, 23, 33, 38, 40

(i) What is the age of the oldest teacher and that of the youngest teacher?

(ii) What is the range of the ages of the teachers?

(iii) What is the mean age of these teachers?

Watch Video Solution

6. The heights of 10 girls were measured in cm and the results are as follows: 135, 150, 139, 128, 151, 132, 146, 149, 143, 141.

(i) What is the height of the tallest girl?

(ii) What is the height of the shortest girl?

(iii) What is the range of the data?

Watch Video Solution

7. If the mean of is , find the value of

Watch Video Solution

8. If the mean of $6, 4, 7, p$ and 10 is 8 Find the value of p.

A. 11

B. 12

C. 13

D. 14

Answer: C

Watch Video Solution

9. The mean of 10 numbers is 20. If 5 is subtracted from every number, what will be the new mean?

Watch Video Solution

10. The mean of 16 numbers is 8. If 2 is added to every number, what will be the new mean?

Watch Video Solution

11. If the mean of five observation $x, x+2, x+4, x+6, x+8$ is 11, find the mean of first three observations.

Watch Video Solution

12. The mean of 40 observation was 160. It was detected on re-checking that the value 165 wrongly copied as 125 for computation of mean. Find correct mean.

Watch Video Solution

13. Following table shows the points of scores each player plays:

Player	Game 1	Game 2	Game 3	Game 4
A	14	16	10	10
B	0	8	6	4
C	8	11	Did not play	13

Find the average scores of three players. Who is the best performer?

Watch Video Solution

14. Ashish studies for 4 hours, 5 hours and 3 hours respectively on three consecutive days. How many hours does he study daily on an average?

Watch Video Solution

15. A cricketer scores the following runs in eight innings: 58, 76, 40, 35, 46, 45, 0, 100. Find the mean score.

Watch Video Solution

16. The marks (out of 100) obtained by a group of students in a science test are 85, 76, 90, 85, 39, 48, 56, 95, 81 and 75. Find the: (i) Highest and the lowest marks obtained by the students. (ii) Range of the marks obtained. (iii) Mean marks obtain

Watch Video Solution

17. The enrolment in a school during six consecutive years was as follows: 1555, 1670, 1750, 2013, 2540, 2820 Find the mean enrolment of the school for this period

Watch Video Solution

18. The rainfall (in mm) in a city on 7 days of a certain week was recorded as follows: (i) Find the range of the rainfall in the above data. (ii) Find the mean rainfall for the week. (iii) On how many days was the rainfall less than the mean rainfal

Watch Video Solution

19. If the heights of 5 persons are 140 cm, 150 cm, 152 cm, 158 cm and 161 cm respectively, find the mean height.

Watch Video Solution

20. Find the mean of 994, 996, 998, 1002 and 1000

Watch Video Solution

21. Find the mean of first five natural numbers.

Watch Video Solution

22. Find the mean of all factors of 10.

Watch Video Solution

23. Find the mean of first 10 even natural numbers.

A. 10

B. 11

C. 12

D. 13

Answer: B

Watch Video Solution

24. Find the mean of $x,\ x+2,\ x+4,\ x+6,\ x+8$

Watch Video Solution

25. Find the mean of first five multiples of 3.

Watch Video Solution

26. Following are the weights (in kg) of 10 new born babies in a hospital on a particular day: 3.4, 3.6, 4.2, 4.5, 3.9, 4.1, 3.8, 4.5, 4.4, 3.6. Find the mean .

Watch Video Solution

27. The percentage of marks obtained by students of a class in mathematics are: 64, 36, 47, 23, 0, 19, 81, 93, 72, 35, 3, 1. Find their mean.

Watch Video Solution

28. The number of children in 10 families of a locality are 2,4,3,4,2,0,3,5,1,6. Find the mean number of children per family.

Watch Video Solution

29. The mean of marks scored by 100 students was found to be 40. Later on it was discovered that a score

of 53 was misread as 83. Find the correct mean.

Watch Video Solution

30. The mean of five numbers is 27. If one number is excluded, their mean is 25.Find the excluded number.

Watch Video Solution

31. The mean weight per student in a group of 7 students is 55 kg. The individual weights of 6 of them (in kg) are 52, 54, 53, 56 and 54. Find the weight of the seventh student.

Watch Video Solution

32. The mean weight of 8 numbers is 15. If each number is multiplied by 2, what will be the new mean?

Watch Video Solution

33. The mean of 5 numbers is 18. If one number is excluded, their mean is 16. Find the excluded number.

Watch Video Solution

34. The mean of 200 items was 50. Later on, it was discovered that the two items were misread as 92 and 8 instead of 192 and 88. Find the correct mean.

Watch Video Solution

35. The mean of five numbers is 27. If one number is excluded, their mean is 25. Find the excluded number.

Watch Video Solution

36. The mean of 75 numbers is 35. If each number is multiplied by 4, find the new mean.

Watch Video Solution

37. Organise the following marks in a class assessment, in a tabular form.](i) Which number is the highest? (ii) Which number is the lowest? (iii) What is the range of the data? (iv) Find the arithmetic mean.

Watch Video Solution

38. Given below are the ages of 25 students of class VIII in a school. Prepare a discrete frequency distribution.

15,16,16,14,17,17,16,15,15,16,17,15, 17

16,16,14,16,15,14,17,15,16,15,14,15.

Watch Video Solution

39. Find the mean of the following distribution:

4	6	9	10	15	5	10
10	7	8				

Watch Video Solution

40. Following table shows the weight of 12 students: Weight (in kgs) 67 70 72 73 75 Number of Students: 4 3 2 2 1 Find the mean weight of the students.

Watch Video Solution

41. Find the mean of the following distribution:

10	30	50	70	89

7 8 10 15 10

Watch Video Solution

42. If the mean of the following distribution is 6, find the value of x.

2 4 6 10 x 3 2

3 1 2

A. 27

B. 28

C. 29

D. 30

Answer: A

Watch Video Solution

43. Find the value of p if the mean of the following distribution is 7.5.

	3	5	7	9	11	13
f:	6	8	15	p	8	4

Watch Video Solution

44. A die was thrown 20 times and the following scores were recorded: 2, 1, 5, 2, 4, 3, 6, 1, 4, 2, 5, 1, 6, 2, 6, 3, 5, 4, 1 and 3. Prepare the frequency table of the scores on the upper face of the die

Watch Video Solution

Watch Video Solution

45. Following figures relate the weekly wages (in Rs.) of 15 workers in a factory: 300,250,200,250,200,150,350,200,250,200,150,300,150,200,250 Prepare a frequency table. What is the range in wages (in Rs.) How many workers are getting Rs. 350? How many workers are getting the minimum wages?

Watch Video Solution

46. The following table shows the weights (in kg) of 15 workers in a factory: Weight (in kg): 60 63 66 72 75 Numbers of workers: 4 5 3 1 2 Calculate the mean weight.

Watch Video Solution

47. The ages (in years) of 50 students of a class in a school are given below:

Age (in years):	14	15	16	17	18
Numbers of students:	15	14	10	8	3

Find the mean age.

Watch Video Solution

48. Calculate the mean for the following distribution:

	5	6	7	8	9		4	8	
14	11	3							

Watch Video Solution

Watch Video Solution

49. Find the mean of the following data: 19

21 23 25 27 29 31 13 15

16 18 16 15 13

Watch Video Solution

50. The mean of the following data is 20.6. Find the value

of 10 15 p 25 35 3 10

25 7 5

Watch Video Solution

51. If the mean of the following data is 15, find

Watch Video Solution

52. Find the value of p for the following distribution whose mean is 16.6 8 12 15 20

25 30 12 16 20 24 16 8

4

Watch Video Solution

53. Find the missing value of for the following distribution whose mean is 12.58 5 8

10 12 20 25 2 5 8

22 7 4 2

Watch Video Solution

54. Find the missing frequency for the following distribution whose mean is 7.68

x : 3	5	7	9	11	13
y : 6	8	15	p	8	4

Watch Video Solution

55. Find the value of p, if the mean of the following distribution is 20 15 17 19

23 2 3 4 5 6

Watch Video Solution

56. Find the median of the data : $25, 34, 31, 23, 22, 26, 35, 28, 20, 32.$

Watch Video Solution

57. The runs scored in a cricket match by 11 players is as follows: 6, 15, 120, 50, 100, 80, 10, 15, 8, 10, 15. Find the mean, mode and median of this data. Are the three same?

Watch Video Solution

58. Find the median of the data:

Watch Video Solution

59. Find the median of the values:

Watch Video Solution

60. The median of the observation arranged in ascending order is find the value of

Watch Video Solution

61. Find the median of the data: if is replaced by what will be the new median.

Watch Video Solution

62. Find the median of the following data

Watch Video Solution

63. Find the median of the following data

Watch Video Solution

64. Find the median of the following data

Watch Video Solution

65. Find the median of the following data

Watch Video Solution

66. Find the median of the following data

Watch Video Solution

67. Find the median of the following data.

Watch Video Solution

68. Find the median of the following data

Watch Video Solution

69. Find the median of the following data

Watch Video Solution

70. Numbers $50,\ 42,\ 35,\ 2x+10,\ 2x,\ 8,\ 12,\ 11,\ 8,\ 6$ are written in descending order and their median is 25, find x`.

A. 19

B. 20

C. 21

D. 22

Answer: C

Watch Video Solution

71. Find the median of the following observations: If 92 is replaced by 99 and 41 by 43 in the above data, find the new median?

Watch Video Solution

72. Find the median of the following data: 41, 43, 127, 99, 61, 92, 71, 58, 57 if 58 is replaced by 85, what will be the new median.

Watch Video Solution

73. The weights (in kg) of 15 students are: 31,35,27,29,32,43,37,41,34,28,36,44,45,42,30. Find the median. If the weight 44kg is replaced by 46 kg and 27kg by 25 kg, find the new median.

Watch Video Solution

74. The following observations have been arranged in ascending order. If the median of the data is 63, find the value of x. 29, 32, 48, 50, x, x + 2, 72, 78, 84, 95

Watch Video Solution

75. Find the mode of the following data $10, 5, 20, 25, 10, 13, 17, 13, 22, 13$

A. 10

B. 13

C. 17

D. 22

Answer: B

Watch Video Solution

76. Following are the margins of victory in the football matches of a league. 1, 3, 2, 5, 1, 4, 6, 2, 5, 2, 2, 2, 4, 1, 2, 3, 1, 1, 2, 3, 2, 6, 4, 3, 2, 1, 1, 4, 2, 1, 5, 3, 3, 2, 3, 2, 4, 2, 1, 2

Watch Video Solution

77. Find the mode of the data:

Watch Video Solution

78. The weight (in kg) of students of a class are: Find the mode and median of this data. Is there more than one mode?

Watch Video Solution

79. Find the mode and median of the following data:

Also, find the mean by using the empirical relation.

Watch Video Solution

80. Find the mode and median of the data: By using the empirical relation also find the mean.

Watch Video Solution

81. Find the median and mode of the data:

Watch Video Solution

82. Find the mode of the data:

Watch Video Solution

83. The runs scored in a cricket match by 11 players are as follows: Find the mean, mode and median of this data.

Watch Video Solution

84. Find the mode of the following data:

Watch Video Solution

85. Heights of 25 children (in cm) in a school are as given below:168, 165, 163, 160, 163, 161, 162, 164, 163, 162, 164, 163, 160, 163, 163, 164, 163, 160, 165, 163, 162 What is the mode of heights?

Watch Video Solution

86. The scores in mathematics test (out of 25) of 15 students are as follows: Find the mode and median of this data. Are they same?

Watch Video Solution

87. Calculate the mean and median for the following data:

Marks:	10	11	12	13	14	16	19	20
Number of students:	3	5	4	5	2	3	2	1

Using empirical formula, find its mode.

Watch Video Solution

88. The following table shows the weights of 12 persons.

Weight (in kg):	48	50	52	54	58
Number of persons:	4	3	2	2	1

Find the median and mean weights. Using empirical relation, calculate its mode.

Watch Video Solution

89. If the mean of observations and is then

10 (b) 15 12 (d) 13

Watch Video Solution

90. If the mean of observations is then

43 (b) 42 44 (d) 45

Watch Video Solution

91. Find the mean of first five natural numbers.

Watch Video Solution

92. The mean of first five prime numbers is

(a) 5.6

(b) 5.5

(c) 5.4

(d) 5.2

Watch Video Solution

93. The mean of first seven even natural numbers is

(a) 7

(b) 8

(c) 9

(d) 6

Watch Video Solution

94. The mean of first six multiples of 5 is

(a) 3.5

(b) 18.5

(c) 17.5

(d) 30

Watch Video Solution

95. The mean of 5 numbers is 4. If 1 is added to each number , then the new mean is

(a) 4

(b) 5

(c) 3

(d) 5.5

Watch Video Solution

96. If the sum of 10 observations is 95, then their mean is

A. 9.5

B. 10

C. 950

D. 95

Answer: A

Watch Video Solution

97. If the mean of observations is 12 and the sum of the observations is 132, then the value of number of terms is

(a) 9

(b) 10

(c)11

(d) 12

Watch Video Solution

98. The median of the data is 10 (b) 11

9 (d) None of these

Watch Video Solution

99. The median of the data is 7 (b) 9

11 (d) 10

Watch Video Solution

100. The mean of a data is 15 and the sum of the observations is 195. The number of observations is

A. 13

B. 19

C. 16

D. 17

Answer: A

Watch Video Solution

101. The median of 11 observations is 10. The number of possible observations in the data which are less than 10 is 5 (b) 6 3 (d) 10

Watch Video Solution

102. If the mode of $22,\ 21,\ 23,\ 24,\ 21,\ 20,\ 23,\ 26,\ x$ and 26 is 23, then $x =$

A. 20

B. 21

C. 23

D. 24

Answer: C

Watch Video Solution

103. If the mean of and 7 is 7, then

6 (b) 7 8 (d) 9

Watch Video Solution

104. The mean of is same as the mean of Then which of the following is correct? $p = q = r$ (b) $q = r = s$ $q = r$ (d) $p = r + s$

Watch Video Solution

105. The mean of and is Then the median is

19 (b) 43 30 (d)

None of these

Watch Video Solution

106. If the mean of 9, 10, 15, x, 6, 8 and 12 is 11 and is 11.

The median of the observations is

A. 4

B. 10

C. 13

D. 5

Answer: B

Watch Video Solution

107. The mode of the unimodular data and is 10. The value of is 10 (b) 9

8 (d) 11

Watch Video Solution

108. The mean weight of 21 students is 21 kg. If a student weighing 21 kg is removed from the group, then the mean of the remaining students is

(a) 20 kg

(b) 21 kg

(c) 19 kg

(d) 18 kg

Watch Video Solution

109. There are 7 observations in the data and their mean is 11. If each observation is multiplied by 2, then the mean of new observations is

(a) 11

(b) 13

(c) 22

(d) 5.5

Watch Video Solution

110. The mean of 10 observations is 15. If one observation 15 is added, then the new mean is

(a) 16

(b) 11

(c) 10

(d) 15

Watch Video Solution

111. If the median of 10, 12, x, 6, 18 is 10, then which of the following is correct. $6 \leq x \leq 10$ (b) $x < 6$ (c)$x > 18$ (d) Either (a) or (b)

Watch Video Solution

112. The mode of the data is 6. Which of the following cannot be the value of ? 8 (b) 7

6 (d) 9

Watch Video Solution

113. For a frequency distribution, mean, median and mode are connected by the relation

A. Mode = 3 Mean - 2 median

B. Mode = 2 Median - 3 Mean

C. Mode = 3 Median - 2 Mean

D. Mode = 3 Median + 2 Mean

Answer: C

Watch Video Solution